arihant

AGNIPATH SCHEME

INDIAN ARMY

AGNIVEER

GENERAL DUTY

PHASE I

Online Computer Based Written Exam (CEE)

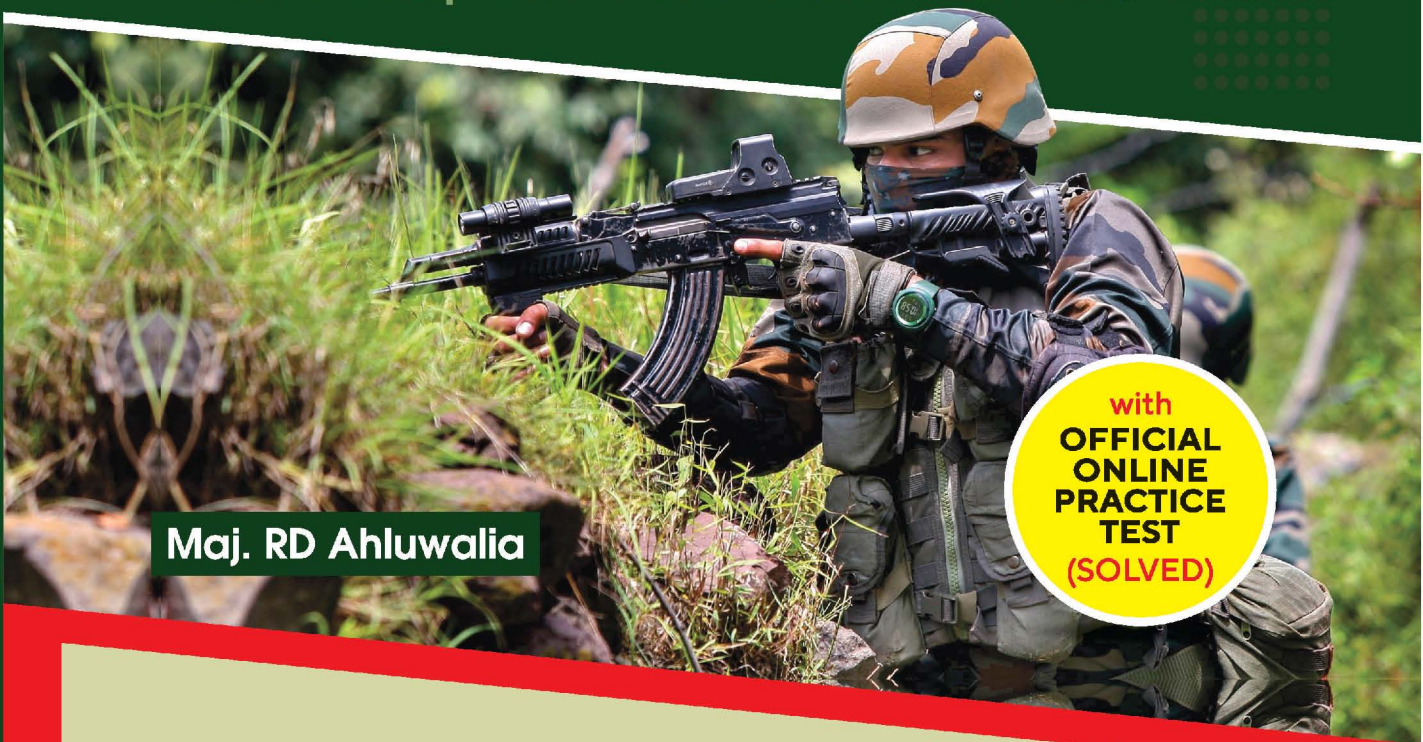

with OFFICIAL ONLINE PRACTICE TEST (SOLVED)

Maj. RD Ahluwalia

INDIAN ARMY

AGNIVEER

GENERAL DUTY

Phase I

Online Computer Based Written Exam (CEE)

AGNIPATH SCHEME

INDIAN ARMY

AGNIVEER

GENERAL DUTY

Phase I

Online Computer Based Written Exam (CEE)

Maj. RD Ahluwalia

arihant

Arihant Publications (India) Ltd.

ARIHANT PUBLICATIONS (INDIA) LIMITED

All Rights Reserved

© Publisher

No part of this publication may be re-produced, stored in a retrieval system or by any means, electronic, mechanical, photocopying, recording, scanning, web or otherwise without the written permission of the publisher. Arihant has obtained all the information in this book from the sources believed to be reliable and true. However, Arihant or its editors or authors or illustrators don't take any responsibility for the absolute accuracy of any information published and the damage or loss suffered thereupon.

All disputes subject to Meerut (UP) jurisdiction only.

卐 **Administrative & Production Offices**

Regd. Office

'Ramchhaya' 4577/15, Agarwal Road, Darya Ganj, New Delhi -110002
Tele: 011- 47630600, 43518550

卐 **Head Office**

Kalindi, TP Nagar, Meerut (UP) - 250002
Tel: 0121-7156203, 7156204

卐 **Sales & Support Offices**

Agra, Ahmedabad, Bengaluru, Bareilly, Chennai, Delhi, Guwahati, Hyderabad, Jaipur, Jhansi, Kolkata, Lucknow, Nagpur & Pune.

卐 **ISBN** 978-93-88127-09-7

卐 **PRICE** ₹ 185.00

PO No : TXT-XX-XXXXXXX-X-XX

Published by Arihant Publications (India) Ltd.

For further information about the books published by Arihant, log on to www.arihantbooks.com or e-mail at info@arihantbooks.com

Follow us on

CONTENTS

OFFICIAL ONLINE PRACTICE TEST **1-8**

GENERAL KNOWLEDGE **1-76**

1. History 3-24
2. Geography 25-42
3. Constitution and Political System in India 43-50
4. General Knowledge 51-67
5. Sports 68-71
6. Awards 72-76

GENERAL SCIENCE **1-92**

1. Units and Measurement 3-6
2. Mechanics : Motion and Its Laws 7-11
3. Work, Power and Energy 11-14
4. Gravitation and Properties of Matter 15-18
5. Heat and Temperature 19-21
6. Wave Motion and Sound 22-26
7. Light 26-30
8. Electricity 31-35
9. Magnetism 35-38
10. Matter and Its State 39-41
11. Atoms and Molecules 41-44
12. Periodic Classification of Elements 45-48
13. Chemical Reactions and Equations 48-52
14. Acids, Bases and Salts 52-56
15. Metals and Non-Metals 56-60
16. Carbon and Its Compounds 60-63

17. Environmental Chemistry 64-65
18. Introduction to Biology 66-69
19. Cell and Cell Organelles 69-74
20. Human Body and System 74-85
21. Nutrition, Health and Diseases 86-92

MATHEMATICS 1-92

1. Number System 3-5
2. Square and Cube Root 5-8
3. Indices and Surds 9-12
4. Fractions 13-16
5. HCF and LCM 17-20
6. Simplification 21-23
7. Average 24-27
8. Percentage 27-30
9. Profit, Loss and Discount 30-34
10. Simple and Compound Interest 35-39
11. Ratio and Proportion 39-41
12. Partnership 42-44
13. Time, Work and Unitary Method 44-48
14. Time, Speed and Distance 48-52
15. Problems Based on Ages 53-55
16. Mensuration 56-65
17. Algebra 66-74
18. Geometry 75-84
19. Measurement 85-88
20. Trigonometry 89-92

LOGICAL REASONING 1-18

PRACTICE SETS (1-4) 1-12

Indian Army

Agniveer General Duty

Official Online Practice Test

1. Who was the tenth and the last Guru of the Sikhs?
(a) Guru Hargobind Dev (b) Guru Gobind Singh
(c) Guru Arjan Dev (d) Guru Nanak Dev

2. Who wrote the Arthashastra?
(a) Chanakya (b) Banabhatta
(c) Aryabhatta (d) None of these

3. The famous book 'Geet Govind' was written by
(a) Kalidas (b) Banabhatta
(c) Jayadev (d) Mirabai

4. Where is the Headquarter of United Nations?
(a) London (b) New York
(c) Geneva (d) New Delhi

5. The National Aeronautical Laboratory is situated at ..... .
(a) Hyderabad (b) Bengaluru
(c) Kolkata (d) Delhi

6. The national award given to the distinguished sportsmen/women in India is known as
(a) Bharat Award (b) Nehru Award
(c) Urvashi Award (d) Arjuna Award

7. Who is presently the Foreign Minister of India?
(a) Smriti Irani (b) Arun Jaitley
(c) Sushma Swaraj (d) S. Jaishanker

8. Who was the first lady Sultan of India?
(a) Nur Jahan (b) Kohinoor
(c) Raziya Sultana (d) Mumtaz Mahal

9. ..... was the founder of Indian National Army.
(a) Bhagat Singh
(b) JL Nehru
(c) Cap. Gen. Mohan Singh
(d) Rash Behari Bose

10. Where is the headquarters of the International Court of Justice?
(a) Rome
(b) Paris
(c) The Hague (Netherlands)
(d) Washington

11. The Jallianwala Bagh is located in ..... .
(a) Phagwara (b) Amritsar
(c) Gandhinagar (d) Ferozepur

12. Ahmedabad is located on the banks of which river?
(a) Narmada river (b) Banas river
(c) Luni river (d) Sabarmati river

13. Which state amongst the following does not share land boundary with Tamil Nadu?
(a) Telangana (b) Andhra Pradesh
(c) Kerala (d) Karnataka

14. When did World War II held?
(a) 1939-43 (b) 1939-45
(c) 1934-36 (d) 1935-38

15. When did Quit India Movement begin?
(a) 1929 (b) 1942 (c) 1940 (d) 1929

16. Who discovered oxygen?
(a) Albert Einstein (b) John Emburey
(c) Graham Bell (d) Joseph Priestly

17. Formation of curd by milk is done by ..... .
(a) Lactobacillus (b) Yeast
(c) Moulds (d) None of these

18. Which gas is available in abundance in atmosphere?
(a) Carbon monoxide (b) Oxygen
(c) Argon (d) Nitrogen

19. What is Orion?
(a) Constellation (b) Meteor
(c) Galaxy (d) Planet

20. ..... is essential in soil for plant growth.
(a) Carbon dioxide (b) Oxygen
(c) Nitrogen (d) Hydrogen

21. Polio is caused by a type of
(a) bacteria (b) virus
(c) fungus (d) None of these

22. Which type of pollution is responsible for acid rain?
(a) Soil pollution (b) Air pollution
(c) Water pollution (d) Noise pollution

23. How many colours are there in a spectrum of light?
(a) 5 (b) 1 (c) 7 (d) 3

24. Urea fertiliser is
(a) nitrogenous (b) potassium based
(c) phosphoric (d) mixed

25. What is required for the process of photosynthesis?
(a) Chlorophyll
(b) Carbon dioxide and water
(c) Sunlight
(d) All of the above

26. In nuclear reactor, heavy water is used as
(a) moderator (b) atomic smasher
(c) coolant (d) fuel

27. What is the chemical formula of salt?
(a) ZnC (b) NaCl (c) NaOH (d) KCl

28. ..... is produced by the vibration of bodies.
(a) Electricity (b) Light
(c) Thunder (d) Sound

29. Which colour objects absorb the most heat?
(a) White (b) Black
(c) Green (d) None of these

30. Which disease is caused due to the deficiency of iodine?
(a) Goiter (b) Scurvy
(c) Berry-Berry (d) Rickets

31. Ravi bought 1 shirt for ₹ 800 and sold for ₹ 900, find his profit percentage.
(a) 9 (b) 2.5 (c) 8 (d) 12.5

32. If $x + y = 4$ and $\frac{1}{x} + \frac{1}{y} = 4$, then find the value of $x^3 + y^3$.
(a) 52 (b) 25
(c) 4 (d) 64

33. If 10 men can do a piece of work in 4 days, how many men will be required to get the same work done in 5 days?
(a) 8 (b) 6
(c) 12 (d) 10

34. The average of 3, 6, 9, 6 is .....
(a) 20 (b) 6
(c) 22 (d) 8

35. A batsman scores 80 runs in his sixth innings are thus increases his average by 5. What is his average after six innings?
(a) 65 (b) 60
(c) 50 (d) 55

36. What is 25% of 200?
(a) 55.5 (b) 50
(c) 100 (d) 150

37. Which among the following is the largest four digit number that is divisible by 88?
(a) 9944 (b) 9988
(c) 9966 (d) 6888

38. A man loses 10% by selling his watch for ₹ 450. Find the cost price of the watch.
(a) ₹ 500 (b) ₹ 140
(c) ₹ 600 (d) ₹ 400

39. The number 20% more than 80 is .....
(a) 96 (b) 30
(c) 90 (d) 36

40. $34.36 - 45.67 + 86.56 = ? + 37.96$
(a) 37.29 (b) 36.29
(c) 37.49 (d) 32.29

41. A number added to its two-thirds is equal to 35. Find the number?
(a) 21 (b) 22
(c) 24 (d) 23

42. The area of a circle is 154 cm^2 whose radius is ..... ?
(a) 7 (b) 8
(c) 6 (d) 5

43. The diagonal and one side of a rectangular field are 289 m and 161 m respectively. Find the other side.
(a) 220 m (b) 180 m
(c) 230 m (d) 240 m

44. A can do a piece of work in 8h while B alone can do in 16 h. In how many hours, both A and B working together can finish the work?
(a) $5\frac{1}{2}$ h (b) $5\frac{1}{4}$ h
(c) $5\frac{1}{3}$ h (d) $5\frac{2}{3}$ h

45. In equilateral triangle, angles are
(a) 60,60,60
(b) 60, 80, 60
(c) 90,30,60
(d) 90, 45, 45

46. Find the missing term in the series: 5760, 960, ?, 48, 16, 8
(a) 192 (b) 240 (c) 120 (d) 160

47. If TOM means 48 and DILB means 27, then HARRY stands for
(a) 50 (b) 60 (c) 67 (d) 70

48. Hat : Head : : Spectacles : ?
(a) Textiles (b) Eyes
(c) Mouth (d) Hat

49. In certain code word 'DELHI' is written in 'EFMIJ', then word 'BOMBAY' will be?
(a) MJXVSU (b) AIJMJX
(c) AMJWUR (d) CPNCBZ

50. 10, 16, 21, 25, ...
(a) 28 (b) 31
(c) 27 (d) 29

Answers

1 *(b)*	2 *(a)*	3 *(c)*	4 *(b)*	5 *(b)*	6 *(d)*	7 *(d)*	8 *(c)*	9 *(d)*	10 *(c)*
11 *(b)*	12 *(d)*	13 *(a)*	14 *(b)*	15 *(b)*	16 *(d)*	17 *(a)*	18 *(d)*	19 *(a)*	20 *(c)*
21 *(b)*	22 *(b)*	23 *(c)*	24 *(a)*	25 *(d)*	26 *(a)*	27 *(b)*	28 *(d)*	29 *(b)*	30 *(a)*
31 *(d)*	32 *(a)*	33 *(a)*	34 *(b)*	35 *(d)*	36 *(b)*	37 *(a)*	38 *(a)*	39 *(a)*	40 *(a)*
41 *(a)*	42 *(a)*	43 *(d)*	44 *(c)*	45 *(a)*	46 *(a)*	47 *(d)*	48 *(b)*	49 *(d)*	50 *(a)*

Solutions

1. (b) Guru Gobind Singh was the tenth Sikh Guru, a spiritual master, warrior, poet and philosopher. When his father, Guru Tegh Bahadur, was executed by the Mughal ruler Aurangzeb, Guru Gobind Singh was formally installed as the leader of the Sikhs at the age of nine, becoming the tenth and final human Sikh Guru. He founded the Sikh warrior community called Khalsa in 1699 and introduced the Five Ks, the five articles of faith that Khalsa Sikhs wear at all times. Guru Gobind Singh is credited with the Dasam Granth whose hymns are a sacred part of Sikh prayers and Khalsa rituals. He is also credited as the one who finalised and enshrined the Guru Granth Sahib as Sikhism's primary scripture and eternal Guru.

2. (a) Chanakya (375-283 BCE) was an ancient Indian polymath who was active as a teacher, author, strategist, philosopher, economist, jurist and royal advisor. He is traditionally identified as Kautilya or Vishnugupta, who authored the ancient Indian political treatise, the Arthashastra, a text dated to roughly between the fourth century BCE and the third century CE. He lived in the court of first Mauryan king Chandragupta Maurya.

3. (c) 'The Gita Govinda' is a work composed by the 12th-century Hindu poet, Jayadeva. It describes the relationship between Krishna, Radha and gopis of Vrindavan. The Gita Govinda is organised into twelve chapters. Each chapter is further sub-divided into one or more divisions called Prabandhas, totalling twenty-four in all.

4. (b) The United Nations (UN) is an intergovernmental organisation whose stated purposes are to maintain international peace and security, develop friendly relations among nations, achieve international cooperation, and be a centre for harmonising the actions of nations. It is the world's largest and most familiar international organisation. The United Nations is headquartered in Midtown Manhattan, New York City, United States.

5. (b) National Aeronautical Research Laboratory was setup in Delhi in 1959. In March 1960, it set up an office in the palace of Maharaja of Mysore, Bengaluru. It is India's first and largest aerospace research firm established by the CSIR. It concentrates on research in advanced topics in aerospace and related disciplines.

6. (d) 'Arjuna Awards' are given to distinguished sportspersons for Outstanding Performance in Sports and Games. It is the second-highest sporting honour of India, the highest being the Major Dhyan Chand Khel Ratna Award. The award is named after Arjuna, one of the characters of the Sanskrit epic 'Mahabharata' of ancient India. It is presented by Sports Authority of India.

7. (d) Subrahmanyam Jaishankar is an Indian diplomat and politician who is serving as the present Minister of External Affairs of the Government of India since 30th May, 2019. He is a member of the Bharatiya Janata Party and a Member of Parliament in the Rajya Sabha.

8. (c) Razia Sultana, was the first lady ruler of the Delhi Sultanate. She was the first female Muslim ruler of the subcontinent, and the only female Muslim ruler of Delhi. She belonged to the Slave dynasty and was the daughter of Iltutmish.

9. (d) The Indian National Army was first formed in 1942 under Rash Behari Bose by Indian Prisoners of War (PoW) of the British-Indian Army captured by Japan in the Malayan campaign and at Singapore.

This first INA, which had been handed over to Rash Behari Bose, collapsed and was disbanded in December that year after differences between the INA leadership and the Japanese military over its role in Japan's war in Asia. Rash Behari Bose handed over INA to Subhash Chandra Bose.

10. (c) The International Court of Justice is one of the six principal organs of the United Nations. It settles disputes between states in accordance with international law and gives advisory opinions on international legal issues.

It is headquartered in The Hague (Netherlands).

11. (b) The Jallianwala Bagh massacre took place on 13th April, 1919 on the day of Baisakhi. A large peaceful crowd had gathered at the Jallianwala Bagh in Amritsar, Punjab, to protest against the Rowlatt Act and arrest of pro-independence activists Saifuddin Kitchlew and Satyapal.

The crowd gathered was attacked on the order of General Dyer that led to a huge mass killing.

12. (d) Ahmedabad is located in Gujarat on the banks of Sabarmati river. It is also known as the Manchester of India and is the largest city in the state of Gujarat. Ahmedabad is famous for its textile industry, and is known as the textile hub of India.

13. (a) Telangana does not share the border with the state of Tamil Nadu. Tamil Nadu is a state in southern India and is tenth largest Indian state by area and the sixth largest by population, Tamil Nadu is the home of the Tamil people, whose Tamil language is one of the longest surviving classical languages in the world.

14. (b) World War II or the Second World War was a global conflict that lasted from 1939 to 1945. The vast majority of the world's countries, including all of the great powers, fought as part of two opposing military alliances: the Allies and the Axis. The war was by far the deadliest conflict in human history which resulted in 70 to 85 million fatalities, mostly among civilians.

15. (b) The Quit India Movement, also known as the August Kranti Movement, was launched at the Bombay session of the All India Congress Committee by Mahatma Gandhi on 8th August, 1942, during World War II, demanding an end to British rule in India. The Quit India Movement has rightly been described as the most massive anti-imperialist struggle on the eve of Partition and Independence.

16. (d) Oxygen is discovered by Joseph Priestly in 1774. Lavoisier recognised and named Oxygen in 1778. It is a highly reactive non-mental and an oxidizing agent. It's atomic number is 8.

17. (a) Formation of curd by milk is done by Lactobacillus. It produce lactic acid and reducing the pH of the milk. These bacteria convert the lactose into lactic acid.

18. (d) Nitrogen gas is available in abundance in atmosphere which makes up about 78% of air. It is a non-metal and the lightest element of group 15 of the Periodic Table.

19. (a) Orion is a prominent constellation located on the celestial equator and visible throughout the world. It is the most conspicuous and recognisable constellation in the night.

20. (c) Nitrogen is essential in soil for plant growth. It is a key component of amino acid which from the building blocks of plant proteins and enzymes.

21. (b) Polio is caused by a type of Virus which is also known as Poliomellatis. It infects your throat and intestines. It can also spread to your brain and spine causing paralysis.

22. (b) Acid rain is responsible for air pollution. This reaction begins when sulphur dioxide and nitrogen oxide are released into the air. These oxides are emitted by power plants and large industries.

23. (c) Spectrum of light has seven colours. When beam of light is passed through a glass prism the white light disperse into seven colours of light. The seven colours of spectrum of light are known as VIBGYOR. Violet has highest frequency and Red has lowest frequency.

24. (a) Urea fertilizer is nitrogenous because of its high content of 46% of nitrogen. Urea provide the plants with nitrogen to promote green leafy growth and make plant look lush.

25. (d) Photosynthesis process required all of these substances like carbon dioxide, water, sunlight and chlorophyll to create oxygen and energy in the form of sugar.

26. (a) In nuclear reactor, heavy water is used as moderator to slow down the neutrons produced during the fission reaction.

27. (b) Salt chemical formula is NaCl. It is called sodium chloride ions. Salt is present in vast quantities in seawater. It is a form of a natural crystalline mineral.

28. (d) Sound is produced by the vibration of bodies when it will be propagated through a medium from one point to another the energy produced in form of sound waves.

29. (b) Black colour object absorb the most heat because black colour object absorbs all wave length of light and reflected none.

30. (a) Goiter disease is caused due to deficiency of Iodine. It can lead thyroid gland that is generating too less hormone or too much hormone and it is a lump or swelling at the front of the neck caused by a swollen thyroid.

31. (d) Cost price (CP) of the shirt

$= ₹\ 800$

Seling price (SP) of the shirt

$= ₹\ 900$

Profit = SP − CP = ₹ (900 − 800)

$= ₹\ 100$

Profit percentage

$$= \frac{\text{Profit}}{\text{CP}} \times 100\%$$

$$= \frac{100}{800} \times 100\%$$

$$= 12.5\%$$

32. (a) Given, $x + y = 4$

$\Rightarrow \quad (x + y)^2 = 4^2$

$\Rightarrow \quad x^2 + y^2 + 2xy = 16$

Also, $\frac{1}{x} + \frac{1}{y} = 4 \Rightarrow \frac{x + y}{xy} = 4$

$\Rightarrow \quad \frac{4}{xy} = 4 \Rightarrow xy = \frac{4}{4} = 1 \qquad [\because x + y = 4]$

Now, $x^3 + y^3 = (x + y)$

$(x^2 - xy + y^2)$

$= (x + y)$

$= (x^2 - xy + y^2 + 2xy - 2xy)$

$= (x + y)(x^2 + y^2 + 2xy - 3xy)$

$= (x + y)[(x + y)^2 - 3xy]$

$[\because x + y = 4, xy = 1]$

$= (4)\,[(4)^2 - 3 \times 1]$
$= 4\,[16 - 3]$
$= 4 \times 13$
$= 52$

33. (a) Given, $M_1 = 10$, $D_1 = 4$,

$M_2 = ?$, $D_2 = 5$

We know that

$M_1D_1 = M_2D_2$

$\Rightarrow \quad 10 \times 4 = M_2 \times 5$

$\Rightarrow \quad M_2 = \dfrac{10 \times 4}{5} = 8$

So, required number of men $= M_2 = 8$

34. (b) Required average

$= \dfrac{3 + 6 + 9 + 6}{4} = \dfrac{24}{4} = 6$

35. (d) Let the batsman's average score after 5th inning $= x$

Total runs after 5th inning $= 5x$

Given, $\dfrac{5x + 80}{6} = x + 5$

$\Rightarrow \quad 5x + 80 = 6x + 30$

$\Rightarrow \quad 6x - 5x = 80 - 30$

$\Rightarrow \quad x = 50$

Bastsman's average after 6th inning $= x + 5$
$= 50 + 5 = 55$

36. (b) 25% of 200 $= \dfrac{25}{100} \times 200 = 50$

37. (a) Largest four digit number = 9999

Now,

```
88) 9999 (113
    - 88
      119
    - 88
      319
    - 264
       55
```

So, the largest four digit number divisible by

$88 = 9999 - 55 = 9944$

38. (a) Given, loss % = 10%,

Selling price (SP) = ₹ 450

Cost price (CP)

$= \dfrac{100}{100 - \text{Loss\%}} \times \text{SP}$

$= \dfrac{100}{100 - 10} \times 450$

$= \dfrac{100 \times 450}{90}$

$=$ ₹ 500

39. (a) The number 20% more than 80

$= (100 + 20)\%$ of 80

$= \dfrac{120}{100} \times 80 = 96$

40. (a) $34.36 - 45.67 + 86.56 = ?$

$+ 37.96$

$\Rightarrow \quad 120.92 - 45.67 - 37.96 = ?$

$\Rightarrow \quad ? = 75.25 - 37.96$

$= 37.29$

41. (a) Let the number be x.

Given, $x + \dfrac{2}{3} \times x = 35$

$\Rightarrow \quad \dfrac{3x + 2x}{3} = 35$

$\Rightarrow \quad 5x = 35 \times 3$

$\Rightarrow \quad x = \dfrac{35 \times 3}{5} = 21$

42. (a) Area of a circle $= \pi r^2$

$\Rightarrow \quad 154 = \dfrac{22}{7} \times r^2$

$\Rightarrow \quad r^2 = \dfrac{154 \times 7}{22} = 49$

$\Rightarrow \quad r = \sqrt{49} = 7$ cm

43.

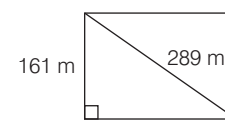

(d) In a rectangle, each angle is a right angle (90°).

By Pythagoras theorem,

Other side $= \sqrt{(289)^2 - (161)^2}$

$= \sqrt{83521 - 25921}$

$= \sqrt{57600}$

$= 240$ m

44. (c) A's one hour work $= \dfrac{1}{8}$

B's one hour work $= \dfrac{1}{16}$

$(A + B)$'s one hour work

$= \dfrac{1}{8} + \dfrac{1}{16}$

$= \dfrac{2 + 1}{16} = \dfrac{3}{16}$

So, A and B together can finish the work in

$\dfrac{16}{3} = 5\dfrac{1}{3}$ h.

45. (a) In equilateral triangle, all three angles are equal to 60°.

46. (a) The pattern of the series is as follows

5760 960 [192] 48 16 8

÷6 ÷5 ÷4 ÷3 ÷2

47. (d) Here, each word is coded as the sum of position of each letter of the word as in English alphabets.

$T_{20}\ O_{15}\ M_{13}$

$\Rightarrow \quad 20 + 15 + 13 = 48$

$D_4\ I_9\ L_{12}\ B_2$

$\Rightarrow \quad 4 + 9 + 12 + 2 = 27$

Similarly.

$H_8 A_1 R_{18} R_{18} Y_{25}$

$\Rightarrow \quad 8 + 1 + 18 + 18 + 25 = 70$

48. (b) A hat is used to cover head. Similarly, Spectacles are use to cover eyes.

49. (d) Here,

D E L H I

+1 +1 +1 +1 +1

E F M I J

Similary,

B O M B A Y

+1 +1 +1 +1 +1 +1

[C P N C B Z]

50. (a) The pattern of the series is as follows,

10 16 21 25 [28]

+6 +5 +4 +3

–1 –1 –1

INDIAN ARMY

AGNIVEER

GENERAL KNOWLEDGE

Chapter 01 History

Ancient India

Indus Valley Civilisation (2500 BC – 1750 BC)

- Indus valley civilisation is one of the earliest civilisations of the world and it was an urban civilisation.
- Harappan civilisation named by John Marshall after the first discovered site Harappa in 1921 by Dayaram Sahni.
- In this civilisation people were familiar with gold, silver, bronze, lead and copper, but iron was not know to them.
- Important features of this civilisation are systematic town planning, used burnt bricks to construct houses, well managed drainage system, Great Bath and Granaries (Mohenjodaro).
- Indus people first produced cotton which the Greeks termed as **Sindon**. They mainly produced wheat, barley, rai, peas, seausum, rice and mustard.
- Harappans looked on Earth as fertility Goddess and, phallic (lingum) and yoni worship was prevalent. Unicorn and pipal tree also were worshipped.
- It belongs to Bronze Age.

Major Indus Valley Sites

Name of Sites	Years	Excavators	Location
Harappa	1921	Dayaram Sahni	Pakistan
Mohenjodaro (Mound of Dead)	1922	RD Bannerjee	Pakistan
Chanhudaro	1931	N Gopal Majumdar	Pakistan
Kalibangan	1955	A Ghosh	India (Rajasthan)
Lothal	1955-1960	SR Rao	India (Gujarat)
Banawali	1974	RS Bisht	India (Haryana)
Dholavira	1990	RS Bisht	India (Gujarat)

Vedic Period (1500 BC – 600 BC)

- It was a rural civilisation and started with the arrival of Aryans in Indian subcontinent from Central Asia.
- They settled in Afghanistan, Pakistan and India. This region is known as the land of seven rivers or *Sapta Sindhu.*
- There are four Vedas in which Rig Veda is the oldest.

Four Vedas

Veda	Important Facts
Rig Veda (oldest Veda)	▪ Collection of Hymns ▪ Contains 10 Mandals and Gayatri Mantra
Sama Veda	▪ Book of Mantra related to music
Yajur Veda	▪ Book of sacrificial prayers
Atharva Veda	▪ Book of magical formulae

- There are 108 Upnishadas and Nation motto 'Satyameva Jayate' (Truth alone triumps) is taken from **Mundkopanishad**.

Buddhism

- Gautam Buddha founded Buddhism. He established eight fold path-'Ashtangika Marg'.
- Alara Kalama was his first teacher.
- 'Tripitakas' i.e. are the most important Buddhist texts-Sutta Pitaka, Vinaya Pitaka and Abhidhama Pitaka.

Gautam Buddha

▪ Birth (Symbol-Lotus and Elephant)	Borned in 563 BC at Lumbini (Nepal) in the Sakya Kshatriya clan on Vaisakha Purnima day
▪ Family Members	Father-Suddhodhana, Mother-Mahamaya (Kosala dynasty princess), Wife-Yashodhara, Son-Rahul
▪ Renunciation/Mahabhinish-kramana (Symbol-Horse)	At the age of 29 years
▪ Enlightment/Nirvana (Symbol-Bodhi tree)	At the age of 35 years at Uruvella (Bodh Gaya) under pipal tree on the bank of Niranjana river.
▪ First Sermon/Dharma Chakra Pravartana (Symbol-Wheel)	At Sarnath to his five disciples
▪ Death/Mahaparinirvana (Symbol-Stupa)	At the age of 80 years in 483 BC at Kushinagar

Jainism

There were 24 tirthankaras (Ford Makers/Teachers), Rishabhdev being the 1st and Mahavira being the last.

Mahavira

▪ Birth	Borned in 540 BC in a village Kundalgram near Vaishali in Bihar
▪ Family Members	Father-Siddhartha (Head of Jnatrika Clan) Mother Trishala (Lichchhavi Princess and sister of Chetak) Wife-Yashoda, Daughter-Priyadarshana
▪ Renunciation	At the age of 30
▪ Kaivalya (Supreme knowledge)	At the age of 42, under a sal tree at Jambhikagram on the bank of river Rijupalika
▪ First Sermon	At Pavapuri to his 11 disciples known as Gandharas
▪ Death	At the age of 72 in 436 BC at Pavapuri

Mahajanapadas

The Anguttara Nikaya (Buddhist Literature) and Bhagavi Sutta (Jain Literature) mention the list of 16 mahajanapadas. *These are given below*

Mahajanapada	Capital
Kashi	Varanasi
Anga	Champanagri
Vajji	Vaishali
Chedi	Suktimati
Kuru	Hastinapur
Matsya	Viratnagar
Assaka	Budanya
Gandhara	Taxila
Kosala	Shravasti
Magadh	Rajagriha
Malla	Kushinagar
Vatsa	Kaushambi
Panchala	Ahichhatra
Surasena	Mathura
Avanti	Ujjain
Kamboja	Rajpur

Magadha Empire

- Magadha was one of the most powerful mahajanapadas.
- **Bimbisara** was the founder of **Haryanka dynasty**. Magadha came into prominent under the leadership of Bimbisara.
- **Ajatashatru** was the son of Bimbisara and occupied the throne by killing his father.
- **Udayin**, son of Ajatashatru, founded the city of Pataliputra and shifted the capital of Magadha from Rajagriha to Pataliputra.
- **Naga Dasak** was the last ruler of Haryanka dynasty.
- **Shishunaga** was the founder of Shishunaga dynasty. He was succeeded by Kalashoka and Nandivarman.
- **Mahapadmananda** was the founder of the Nanda dynasty.
- The last Nanda king **Dhanananda** ruled Magadha during the Alexander's invasion of India.

Alexander's Invasion (326 BC)

- Alexander of Macedonia fought the 'Battle of Vitasta' or 'Battle of Hydaspes' with Porus (ruler of India) to conquer Indian territory.
- This battle was fought on the bank of river Jhelum.
- He failed to conquer India and died in 323 BC at Babylon.

Mauryan (Empire) (322–185 BC)

- **Chandragupta Maurya**, assisted by Chanakya overthrew Dhanananda to lay the foundation of Maurayan dynasty.
- He defeated Seleucus Nicator. Megasthenese, the Greek Ambassador of Seleucus, visited the court of Chandragupta Maurya.
- During his region Megasthenese wrote **Indica** and Kautilya (Vishnugupta, Chanakya) wrote **Arthashastra**.
- **Bindusara** son and successor of Chandragupta Maurya was famous as Amitroghata.
- **Ashoka** was a great ruler, he succeeded Bindusara. He fought Kalinga war in 261 BC. It was the last war fought by Ashoka.
- His Rock Edict XIII talked about Kalinga war. Ashoka is also called Devanampriya and Piyadasi.
- Sanchi stupa was built by Ashoka.
- **Brihadratha** was the last Mauryan ruler.

Post Mauryan Period

- Mauryas were succeeded by a number of dynasties from Central Asia in the North-West India and in the Eastern India, Central India and the Deccan.
- **Rudradaman I**, was the famous Saka ruler, issued the first ever longest inscription in Sanskrit.
- **Kanishka** was the famous ruler of Kushana empire who started a new era in AD 78 known as the **Saka era**.
- **Vikrama Samvat** or Vikrama Era was reckoned by BC 58 by King Vikramaditya.
- **Pushyamitra** was the founder of Sunga dynasty.

The Gupta Age (AD 319-AD 540)

- **Sri Gupta** was the founder of this dynasty who was succeeded by **Ghatotkachh.**
- **Chandra Gupta-I** was first Gupta ruler to assume the title of Maharajadhiraj.He started Gupta Era in AD 319-20.
- **Samudragupta** is also called 'Napoleon of India' by VA Smith. His court poet Harisena composed Prayag Prashasti (Allahabad Pillar Inscription).
- **Chandragupta-II** (Vikramaditya), Mehrauli Iron Pillar (Near Qutub Minar, Delhi) is dedicated to him. The famous poet Kalidasa (also known Shakespeare of India) lived in his court. Fa-hien, a chinese pilgrim, visited his court.
- **Kumaragupta-I** founded Nalanda Mahavihara.
- **Skandagupta** repaired Sudarshan lake. Gupta empire was attacked by Huns during his reign.
- After Guptas, the most powerful ruler was Harshavardhana of **Pushyabhuti dynasty**.
- His capital was Kannauj and Hieun Tsang visited during his reign.

Medieval India

Muslim Invasions in India

- **Mohammad Bin Qasim** was the first Muslim invader. He invaded India in AD 712.
- **Mahmud Ghaznavi** was the first Turkish invader. He invaded India in AD 998. He led 17 expeditions to India and destroyed Somnath temple in AD 1025.
- **Mohammad Ghori** was defeated by Prithviraj Chauhan III in first Battle of Tarain (1191) and defeated him in second Battle of Tarain (1192). After his death, his slave Qutubuddin Aibak established Delhi Sultanate.

Delhi Sultanate

Slave Dynasty (AD 1206-90)

- **Qutubuddin Aibak** founded Slave dynasty. He started the construction of Qutub Minar (Delhi). He died while playing Chaugan or Polo in 1206 at Lahore.
- **Iltutmish** was the slave of Aibak. He introduced silver coin (tanka) and copper coin (jittal), and completed the construction of Qutub Minar.
- **Razia Sultan** was the daughter of Iltutmish and the first woman emperor of India.
- **Ghiyasuddin Balban** took the title of Zil-i-Ilahi. He introduced Sijda and Pabos (forms of salutation).
- **Kaiqubad** was the last ruler of Slave dynasty.

Khilji Dynasty (AD 1290-1320)

- **Jalaluddin Khilji** was the founder of Khilji dynasty.
- **Alauddin Khilji** proclaimed 'Kingship knows to kinship'. He introduced Dagh (branding of horse) and Chehra (descriptive role of soldiers). He also introduced market reforms. He built Alai Darwaja (Delhi).
- Malik Kafur was the chief of Military under Alauddin Khilji and was given the title 'Hazar Dinari'.

Tughlaq Dynasty (AD 1320-1414)

- **Ghiyasuddin Tughlaq** was the founder of the Tughlaq dynasty.
- **Mohammad Bin Tughlaq** transferred capital from Delhi to Devagiri (later named Daulatabad). He also introduced tocken currency.
- **Firoz Shah Tughlaq** made Jaziya as a separate tax. He also imposed water tax (Hasil-i-Sharb). He built many canals and established a hospital (Dar-ul-Shifa) at Delhi.
- Timur, the lame, was a Turkish chief. He invaded India in AD 1398 during the reign of **Muhammad Shah Tughlaq**.

Lodhi Dynasty (AD 1451-1526)

- **Bahlol Lodhi** founded this dynasty. It was the first Afghan dynasty.
- **Sikandar Lodhi** introduced Gaz-i-Sikandari. He also shifted his capital from Delhi to Agra.
- **Ibrahim Lodhi** was the last king of Lodhi dynasty. and also last Sultan of Delhi.

Mughal Dynasty

- **Babur** laid the foundation of Mughal empire in India in AD 1526. His autobiography is Tuzuk-i-Baburi. He died at Agra and his tomb is at Kabul.
- **Humayun** was the son of Babur, he built Din Panah at Delhi as his second capital. His biography 'Humayunama' was written by his sister Gulbadan Begum. He was burried in Delhi after his death in AD 1556. His Tomb (Delhi) built by his wife Haji Begum.

Sher Shah Suri

- Sher Shah Suri was the founder of Sur dynasty.
- He issued coin called Rupia.
- He built the Grand Trunk Road (G.T. Road)

- **Akbar** ascended the throne under the title of Jalaluddin Muhammad Akbar Badshah Ghazi. He founded Fatehpur Sikri and proclaimed a new religion called, Din-i-Ilahi, and Birbal was the only hindu who joined it. He abolished Jaziya and built Agra Fort, Lahore Fort, Buland Darwaja, Allahabad Fort. His court had nine jewels (navaratnas). He was buried at Sikandra near Agra.

- **Jahangir** son of Akbar, established Zanzir-i-Adal (chain of justice). He wrote his memoirs Tuzuk-i-Jahangiri. He was buried in Lahore.
- **Shah Jahan** was the son of Jodhabai and Akbar. He built Moti Masjid (Agra), Taj Mahal (Agra), Jama Masjid (Delhi). He was buried at Taj Mahal (Agra).
- **Aurangzeb** adopted the title of Alamgir. He executed Guru Tegh Bahadur (9th Sikh Guru). He built Moti Masjid (in Red Fort, Delhi). He was called Zinda Pir and was buried at Daulatabad.

Marathas and Peshwas

- **Shivaji** was born at Shivneri fort in AD 1627. He was helped by Ashtapradhan (8 ministers). He introduced Chauth and Sardesh Mukhi taxes.
- **Balaji Viswanath** was the first Peshwa.
- **Baji Rao I** was greatest exponent of Guerrilla tactics.
- **Balaji Baji Rao** was popularly known as Nana Saheb.

Important Battles of Medieval India

Battles	Details
First Battle of Panipat (AD 1526)	Babur defeated Ibrahim Lodhi.
Battle of Khanwa (AD 1527)	Babur defeated Rana Sanga.
Battle of Chanderi (AD 1528)	Babur defeated Medini Rai.
Battle of Ghagra (AD 1529)	Babur defeated Muhammad Lodhi.
Battle of Chausa (AD 1539)	Humayun defeated by Sher Shah.
Battle of Kannauj (AD 1540)	Delhi was captured by Sher Shah Suri and Humayun escaped from India.
Second Battle of Panipat (AD 1556)	Hemu was defeated by Bairam Khan (regent of Akbar).
Battle of Haldighati (AD 1576)	Rana Pratap defeated by Akbar.
Third Battle of Panipat (AD 1761)	Fought between Ahmad Shah Abdali and Marathas. Ahmad Shah Abdali emerged victorious.

Sikh Gurus

Sikh Gurus	Details
Guru Nanak	Founded Sikh religion
Guru Angad	Invented Gurumukhi
Guru Amardas	Fought against sati and established 22 Gadiyans.
Guru Ramdas	Founded Amritsar
Guru Arjan	Founded Golden Temple and composed Adi Granth.
Guru Hargobind	Established Akal Takht.
Guru Har Rai	Supported Dara Shikoh
Guru Har Kishan	Died in early age
Guru Tegh Bahadur	Executed by Aurangzeb
Guru Gobind Singh	Last Sikh Guru and founded the Khalsa Pant

Modern India

Advent of European

- **Portugese East India Company** (AD 1498) Vasco-da-gama was the first European to reach India (at Calicut) in 1498. Francisco de Almeida was the first Portugese Governor in India.
- **English East India Company** (AD 1600) First factory was opened at Surat in 1613 and established Fort William of Calcutta in 1700.
- **Dutch East India Company** (AD 1602) Pulicat was their main centre till 1690. Defeated by British troops in Battle of Bedera (1759).
- **Danish East India Company** (AD 1616) established first factory at Tranquebar in Tamil Nadu (1620). Serampur in Bengal was their headquarters in India.
- **French East India Company** (AD 1664) It was founded by Colbert. First factory was established at Surat in 1668.

Supremacy of the British

The Carnatic wars, battle of Plassey and Buxar, Anglo-Mysore wars, Anglo-Maratha wars and Anglo-Sikh wars proved the supremacy of British in India.

Major Wars involving British

War	Outcome
First Carnatic War (1746-48)	▪ French defeated Nawab of Carnatic at St. Thome ▪ French captured Madras
Third Carnatic War (1758-63)	▪ French were defeated by Britishers at Wandiwash
Bengal Battle of Plassey (1757)	▪ Fought between Siraj-ud-Duala and Robert Clive ▪ Mir Jafar became the first Nawab of Bengal, Bihar and Odisha
Battle of Buxar (1764)	▪ Fought between Mir Qasim, Shuja-ud-Duala, Shah Alam and Robert Clive ▪ Dual government established in Bengal
First Anglo- Mysore War (1766-69)	▪ Haider Ali defeated the British Army
Fourth Anglo- Mysore War (1799)	▪ Tipu Sultan was killed and territories divided among British and Nizam of Hyderabad
Third Anglo-Maratha War (1817-18)	▪ Fought between Lord Hastings and Peshwa Baji Rao II. ▪ Peshwa was dethroned
First Anglo-Sikh War (1845-1846)	▪ Dalip Singh recognised as king. ▪ Sir Henry Lawrence appointed to assist the Sikh council of regency

Revolt of 1857

- The revolt of 1857 consists of series of revolts that took place in different parts of the country. It is considered as the **first war of Indian independence.**
- It began on 10th May, 1857, when the sepoys of 3rd native Regiment of Meerut raised the cry of 'Delhi Chalo'.
- They moved to Delhi, where Bahadur Shah Zafar (the last Mughal emperor) was declared as the leader of the revolt. He was given the title of 'Shahenshahi-e-Hindustan'.

List of Important Centres Revolt

Centre of Revolt	Leader
Delhi 11th May, 1857	Bahadur Shah Zafar and Bakht Khan (Commander)
Kanpur 4th June, 1857	Nana Sahib and Tantiya Tope (Commander), Azimullah
Lucknow 4th June 1857	Begum Hazarat Mahal
Jhansi 4th June, 1857	Rani Laxmi Bai
Allahabad 5th June, 1857	Liyaqat Ali
Faizabad June 1857	Maulvi Ahmadullah (Known as Danka Shah and Light house of Rebellion)

Socio-Religious Reform Movements

Religious Institutions	Founder	Ideas
Brahmo Samaj (1828)	Raja Rammohan Roy	Propagated monotheism, opposed sacrifices, idolatory, superstition and sati.
Young Bengal Movement (1826-31)	Henry Louis Vivian Derozio	Opposed the vices in society and believed in truth, freedom and right.
Wahabi Movement (1820), Rohilakhand	Syed Ahmed of Rai Bareilly	Popularised the teachings of Waliullah, stressed the role of individual conscience in religion.
Prarthana Samaj (1867), Bombay	Atmaram Pandurang	Monotheism, upliftment of women, abolition of caste discrimination.

Religious Institutions	Founder	Ideas
Arya Samaj (1875), Bombay	Dayanand Saraswati (original name Mulshankar)	Gave the slogan Go Back to the Vedas and within a revivalist framework denounced rites, idolatory, Brahmin's supremacy etc.
The Theosophical Society (1875)	Madam HP Blavatsky and Col. HS Olcott	Drew inspiration from Upanishads, philosophy of the Vedanta and transmigration of the souls.

Indian National Movement

Indian National Congress

- Indian National Congress (INC) was formed in 1885 by A.O. Hume.
- First session was held at Gokuldas Tejpal Sanskrit college, Bombay and presided over by W.C. Banerjee.

Swadeshi and Boycott Movement

- Partition of Bengal came into effect on 16th October, 1905. It was announced by Lord Curzon.
- The Congress leaders and nationalists of Bengal firmly opposed the partition of Bengal.
- INC took Swadeshi call in 1905 at Benaras session.
- Lala Lajpat Rai took the movement to Punjab. There was boycott of foreign goods and picketing of shops selling liquor.
- Rabindranath Tagore composed 'Amar Sonar Bangla' song.

Muslim League and Surat Split

- Muslim League was established in 1906 by Nawab Salimullah at Dhaka (then Dacca). In Surat splits, Congress got divided into two wings : Moderates and extremists.
- Moderates were led by Gopal Krishna Gokhale.
- Extremists were led by Lala Lajpat Rai (Lal), Bal Gangadhar Tilak (Bal) and Bipin Chandra Pal (Pal). Also famous for frio Lal, Bal, Pal.

Home Rule Movement

- It was started by Tilak on 28th April, 1916 and Annie Besant in September, 1916. The main objective of this movement was 'Swaraj'.

Gandhi's Arrival in India

- In 1915, Gandhiji arrived in Bombay from South Africa.
- In 1916, he founded Sabarmati Ashram on the banks of river Sabarmati in Gujarat. He led the three major struggles.
- **Champaran Satyagrah** was the first Civil Disobedience Movement in India by Gandhiji. He redressed the grievances of the Indigo cultivators of Champaran (Bihar) and fought against teen-kathia system.
- **Ahmedabad Satyagraha** Mahatma Gandhi supported the workers against mill owners, as workers demanded increase in wages. It was Gandhiji's first hunger strike and resulted in increase in wages.
- **Kheda Satyagraha** He supported the cause of peasants for remission of revenue demand, due to crop failure. It was first Non-cooperation movement led by Gandhiji.

Jallianwala Bagh Massacre

- The massacre took place on 13th April 1919, in Jallianwala Bagh, at Amritsar (Punjab) where people gathered to protest against the arrest of Satyapal and Dr. Kitchlu.
- General O'Dyer opened fire on the peaceful protesters. Sardar Udham Singh murdered General Dyer in London in 1940.

Non-cooperation Movement

- INC at its Calcutta Session (1920) passed Non-cooperation resolution.
- Non-cooperation movement launched by Gandhiji in August 1920.
- There was boycott of schools, colleges, courts, surrender of titles etc.

- Local police station was put on fire by a group of angry peasants it is known as Chauri-Chaura Incident (1922).
- Gandhiji called off the non-cooperation movement after this.

Swaraj Party and Kakori conspiracy

- Swaraj Party founded by Motilal Nehru, C.R. Das and N.C. Kelkar in 1923.
- A train robbery was took place at Kakori station on 9th August, 1925.
- The robbery conspiracy was executed by Ram Prasad Bismil, Ashfaqula Khan and others of Hindustan Republican Association (HRA).

Simon Commission

- It was constituted by John Simon to review the political situation in India and suggest constitutional reforms.
- Indian leaders opposed the commission as all the members were white and they raised the slogan of 'Go Back Simon'.

Lahore Session (1929)

- In this session, Jawaharlal Nehru became the President of INC and Poorna Swaraj was declared as ultimate goal of INC.
- 26th January, 1930 was adopted as the first independence day and tri-colour flag was unfurled.

Dandi March (1930)

- It was also called the Salt Satyagraha.
- Gandhiji started march from Sabarmati Ashram to Dandi on 12th March, 1930.
- The aims of the movement included non-payment of land revenue, boycott of courts of law, school, colleges, civil services etc.

Round Table Conference

- **First Round Table Conference** (1930) held in London between the British and Indians to discuss Simon Commission report, but failed due to the absence of INC.
- **Second Round Table Conference** (1931) held in London during Viceroyalty of Lord Willingdon.
- First time Indian National Congress participate in Round Table Conference.
- **Third Round Table Conference** (1932) This conference failed in achieving its target because all national leaders were in jail.

Gandhi-Irwin Pact (1931)

- It was signed between Lord Irwin and Gandhiji (representing INC).
- In this pact, INC agreed to called off Civil Disobedience Movement and join the Second Round Table Conference.

Poona Pact (1932)

- It was signed between Gandhiji and BR Ambedkar.
- In this joint electorate was accepted, but seats reserved for depressed class in provincial legislature were increased.

Cripps Mission (1942)

- This Mission was sent to get Indian cooperation in World War II.
- It was headed by Stafford Cripps and offered 'Dominion Status' for India.

Quit India Movement (1942)

- INC passed the Quit India Resolution at Gwoliya Tank, Bombay. In this movement Gandhiji gave the slogan of 'Do or Die'.
- Parallel governments were established like : Balia (UP) led by Chittu Pandey, Tamluk (Bengal) led by Satish Samanta, Satara (Maharashtra) led by YB Chavan and Talcher (Odisha).
- The slogan of 'Quit India' was given by Yusuf Meher Ali.

Indian National Army

- INA was founded by General Mohan Singh in 1942.
- In 1943, Rashbehari Bose handed over the leadership of INA to Subhash Chandra Bose.Subhash Chandra Bose set-up Indian League at Berlin around 1941.

Cabinet Mission Plan (1946)

- Members in Cabinet mission were Lord Pethick Lawrence, Stafford Cripps and AV Alexander. It provided that the Constituent Assembly would be elected by the members of Provincial Legislative Assembly.
- This was followed by 'Direct Action Day' on 16th August, 1946.

Attlee's Announcement and Mountbatten Plan

- British PM Attlee announced that the British would withdraw from India by 30th June, 1948.
- The Mountbatten plan was announced on 3rd June, 1947 which decided to India to be divided into two independent dominions of India and Pakistan.

Indian Independence Act (1947)

- It abolished the sovereignty of British Parliament and established dominions of India and Pakistan.
- Sardar Vallabhbhai Patel integrated all princely states by 15th August, 1947.

The Annexation of Hyderabad and Liberation of Goa

- Princely State of Hyderabad merged into Union of India after operation polo in November, 1949.
- Armed action carried out by the Indian armed forces in December 1961.
- Goa became incorporated the territory into Union of India.

Books, Journals and Newspapers

Book/Journal/Newspaper	Author/Writer/Editors
Ghulam Giri	Jyotiba Phule
Pather Panchali	B. Bhushan Bannerjee
Satyarth Prakash	Swami Dayanand
Anand Math	Bankim Chandra Chatterji
Unhappy India	Lala Lajpat Rai
India Divided	Rajendra Prasad
The Discovery of India	Jawaharlal Nehru
Neel Darpan	Dinbandhu Mitra
Mook Nayak	BR Ambedkar
Young India, Harijan, Indian Opinion	MK Gandhi
Bengal Gazette	JA Hicky
Kesari Maratha	BG Tilak
Vande Mataram, New Lamp for Old	Aurobindo Ghosh
Yugantar	Bhupendranath Datta and Barindra Kumar Ghosh
Darpan	Bal Shastri Jambekar
Indian Mirror	Devendranath Tagore
Indian Gazette	Henry Vivian Derozio

Subnames of Personalities

Subname	Personality	Subname	Personality
Andhra Kesari	T Prakasam	JP	Jayaprakash Narayan
Babuji	Jagjiwan Ram	Lady with the Lamp	Florence Nightingale
Bapu	Mahatma Gandhi	Lion of the Punjab	Lala Lajpat Rai
CR	C Rajagopalachari	Lokmanya	Bal Gangadhar Tilak
Desh Bandhu	Chitranjan Das	Jawan	Indian Soldier
Grand Old Man	Dadabhai Naoroji	Mahamanya	Pandit Madan Mohan Malaviya
Lal, Bal, Pal	Lala Lajpat Rai, Bal Gangadhar Tilak, Bipin Chandra Pal	Netaji	Subhash Chandra Bose
Guruji	MS Golvalkar	Nightingale of India	Sarojini Naidu
Gurudev	Rabindranath Tagore	Panditji	Jawaharlal Nehru
Iron Man	Vallabhbhai Patel	Shastriji	Lal Bahadur Shastri
Sparrow	Major Rajender Singh		

Important Sayings

Saying	Said by
'Dilli Chalo'	Subhash Chandra Bose
'Do or Die'	MK Gandhi
'Give Me Blood and I will give you freedom'	Subhash Chandra Bose
'Swaraj is my birthright and I will have it'	Bal Gangadhar Tilak

World History

Important Events in World History

Events	Description
Renaissance (16th Century)	▪ Italy practically became the home of Renaissance. ▪ Art and literature flourished with modern thought. ▪ Famous personalities of this period was Dante, Machiavelli, Michelangelo etc.
Reformation (17th Century)	▪ Started by Martin Luther in Wiltenberg (Germany) in 1517. ▪ This movement began to combat the effect of protestant reformation
Glorious Revolution of England (AD 1688)	▪ This event called as Bloodless Revolution. ▪ Resulted to establishment of Parliamentary supremacy and the Bill of Right (1689) passed.
Industrial Revolution (18th Century)	▪ It began in England about AD 1750 and latter spread to other countries. ▪ Agricultural economies got transformed into industrial economies.
American Revolution (1775-83)	▪ Also known as American was of independence. ▪ 13 colonies of England in America declared independence. ▪ 4th July, 1776 'Declaration of Independence' issued. ▪ George Washington became first President of USA in 1783.
French Revolution (1789)	▪ Abolition of the French monarchy. ▪ Establishment of a secular and democratic republic government. ▪ Rise of Napoleon Bonaparte.

Unification of Germany 1871	▪ Germany proclaimed its great sovereignty. ▪ Bismark was the leader of unification known as the man of Blood and Iron.
Chinese Revolution (1949)	▪ It is also called Communist Revolution which resulted the Proclamation of the people's Republic of China.

Important Wars of Modern World

Wars	Year	Description
Russia-Japanese War	1904-05	▪ Russia was forced to surrender Korea.
World War I	1914-18	▪ International conflict began between Austria and Serbia ▪ Two groups-Central powers and Triple Entente fought and central power lost the war.
World War II	1939-45	▪ This was the war between axis powers Germany, Italy and Japan, and power of Europe and USA. ▪ Atom bombs were dropped on Japan by USA on 6th and 9th August, 1945.
Korean War	1950-53	▪ Conflict between North-Korea and South Korea. ▪ Negotiations continued for two years before as truce was agree in July, 1953.
Gulf War	1991	▪ Military action by USA coalition to expel Iraqi forces from Kuwait.

Art and Culture

State and Folk Dances

▪ Andhra Pradesh	Kuchipudi, Ghantamardala, Ottam Thedal, Veedhi Natakam
▪ Asom	Satriya, Bihu, Bichhua, Natpuja, Maharas, Kaligopal, Bagurumba, Khel Gopal
▪ Bihar	Jata-Jatin, Panwariya, Sama-Chakwa, Bidesia
▪ Gujarat	Garba, Dandiya Ras, Tippani Juriun, Bhavai
▪ Haryana	Jhumar, Phag, Daph, Dhamal, Loor, Gugga, Khor, Gagor
▪ Himachal Pradesh	Jhora, Jhali, Chharhi, Dhaman, Chhapeli, Mahasu, Nati, Dangi
▪ Jammu and Kashmir	Rauf, Hikat, Mandjas, Kud Dandi Nach, Damali
▪ Karnataka	Yakshagan, Huttari, Suggi, Kunitha, Karga, Lambi
▪ Kerala	Kathakali, Ottam Thulal, Mohiniattam, Kaikottikali
▪ Maharashtra	Lavani, Nakata, Koli, Lezim, Gafa, Dahikala Dasavtar or Powada
▪ Odisha	Odissi, Savari, Ghumara, Painka, Munari
▪ Paschim Banga	Kathi, Gambhira, Dhali, Jatra, Baul, Marasia, Mahal, Keertan
▪ Punjab	Bhangra, Giddha, Daff, Dhaman, Bhand, Naqual
▪ Rajasthan	Ghumar, Ganagor, Jhuma, Suisini, Ghapal, Kalbeliya
▪ Tamil Nadu	Bharatanatyam, Kumi, Kolattam, Kavadi
▪ Uttar Pradesh	Nautanki, Raslila, Kajri, Jhora, Chappeli, Jaita
▪ Uttarakhand	Garhwali, Kumayuni, Kajari, Jhora, Raslila, Chappeli

Important Festivals and their State

Festival	State
Bihu	Asom
Onam	Kerala
Pongal	Tamil Nadu
Lusar	Arunachal Pradesh

Hornbill	Nagaland
Ganesh Chaturthi	Maharashtra
Lohri	Punjab
Navratri	West-Bengal
Saga Dawa	Sikkim
Dree Festival	Arunachal Pradesh
Gangaur	Rajasthan
Losoong	Sikkim

Indian Festivals

Festival	Information
Diwali	It is known as the 'festival of lights'. It falls on the 15th day of Kartik month.
Holi	It is known as the 'festival of colours'. It falls on the full moon day of Phagun month.
Dussehra	It symbolises the victory of good over evil. It falls on the 10th day of Ashwin month.
Eid-Ul-Fitr	It honours the Prophet Muhammad. It falls during the 9th month of Islamic calendar at the end of the month of Ramzan, when Muslims resort to fasting during the day to concentrate their minds on faith and devotion.
Christmas	It celebrates the birth of Jesus Christ, the founder of Christianity, on 25th December.
Raksha Bandhan	It honours the relationship between brothers and sisters.
Maha Shivratri	It is dedicated to Lord Shiva.
Bhai Dooj	It is celebrated to honour and cherish the bond between sisters and brothers.
Gurupurab	It marks the birth anniversary of Guru Nanak Dev, the first of the 10 Sikh Gurus.
Lohri	It is the harvest festival of the state.
Pongal	It is the harvest festival of the Tamil Nadu state.
Onam	It is celebrated to welcome their favourite king Mahabali in Kerala.
Bihu	It is the harvest festival of the Assam state. It is celebrated three times in a year and is known as Rangoli Bihu, Kongali Bihu and Bhogali Bihu
Ganesh Chaturthi	It celebrates the birth of Lord Ganesha.
Chhath Puja	It observes the worship of the Sun God, in which people seek his blessings for prosperity.
Durga Puja	It reveres the Goddess Durga. It is observed in the Ashwin month.

Famous Fairs in India

Name of Fair	Held at	Related Facts
Kumbh Mela	Haridwar, Prayagaraj, Nashik and Ujjain	It is the biggest fair held in India. Hindus from all over India gather to bathe in a sacred river.
Pushkar Mela	Pushkar (Rajasthan)	It is a 5 days long camel and domesticated animals fair held during November every year.
Surajkund Crafts Mela	Faridabad (Haryana)	It is held for 15 days in the beginning of February every year to display and sell handicrafts and food items from all over India and also from nearby countries.
Sonepur Cattle Fair	Sonepur (Bihar)	Animals are traded in this fair which goes on for 30 days during January- February every year.
Hemis Gompa Fair	Ladakh (Jammu and Kashmir)	It is a 2 day fair held in July every year at the Hemis Gompa in Ladakh where people can buy local handicrafts.
Gangasagar Mela	Sagardwip (West Bengal)	It is held on the day of Makar Sankranti every year. Devotees take a holy dip on this occasion.
Goa Carnival	Goa	It is held with various events spread over 3 to 4 days in February every year.
Cattle Fair of Nagaur	Nagaur (Rajasthan)	Animals are traded in this fair held in January or February every year and goes on for 8 days.

Exam Pattern Questions

Ancient History

1. Which among the following civilisation belongs to bronze age?
(a) Indus valley (b) Rig Vedic
(c) Sumerian (d) Mesopotamian

2. Which metal was not known to Indus valley people?
(a) Gold (b) Silver
(c) Bronze (d) Iron

3. Name the largest Indus valley site of India.
(a) Lothal (b) Rakhigarhi
(c) Mohenjodaro (d) Harappa

4. Who excavated the Indus site of Harappa in year 1921?
(a) Daya Ram Sahani (b) Rakhaldas Banerjee
(c) SR Rao (d) RS Bisht

5. Which among the following Indus valley site is situated in India?
(a) Harappa (b) Mohenjodaro
(c) Kalibangan (d) Chanhudaro

6. Identify the archeological findings discovered at Lothal.
(a) Dockyard (b) Bones of horse
(c) Ploughed field (d) Bullock cart

7. The Harappan seals are made up of which among the following materials?
(a) Granite (b) Steatite
(c) Chert (d) Terracotta

8. Identify the archeological findings discovered at Mohenjodaro?
(a) Bones of horse (b) Bullock cart
(c) Great Bath (d) Mother Goddess

9. Which of the sites of Indus valley civilisation is found near Sutlej river?
(a) Ropar (b) Lothal
(c) Rakhigarhi (d) Banawali

10. Which of the sites of Indus valley civilisation is found near Ravi river?
(a) Harappa (b) Mohenjodaro
(c) Ropar (d) Lothal

11. Identify the archeological findings discovered at Banawali?
(a) Bones of horse (b) Bullock cart
(c) Toy plough (d) Fire altars

12. How many Vedas are there?
(a) Five (b) Four
(c) Three (d) Six

13. Which among the following is the oldest Veda?
(a) Sam Veda (b) Yajur Veda
(c) Rig Veda (d) Atharva Veda

14. Identify the Veda which is called 'The Book of Chants'.
(a) Atharva Veda (b) Sam Veda
(c) Yajur Veda (d) Rig Veda

15. Atharva Veda deals with which among the following?
(a) Hymns (b) Charms and spells
(c) Songs (d) Rituals

16. Rig Veda contains how many mandals?
(a) Eleven (b) Twelve (c) Nine (d) Ten

17. Name the Veda which is important for Indian music.
(a) Rig Veda (b) Yajur Veda
(c) Atharva Veda (d) Sam Veda

18. 'Gayatri Mantra' is contained in which among the following Vedas?
(a) Rig Veda (b) Atharva Veda
(c) Sam Veda (d) Yajur Veda

19. The Purushasukta hymn is contained in which mandala?
(a) 10th mandala (b) 3rd mandala
(c) 1st mandala (d) 2nd mandala

20. Gautam Buddha was born at which place in year 563 BC?
(a) Lumbini (b) Kapilavastu
(c) Sarnath (d) Gaya

21. Buddha attained enlightenment (Nirvana) on the bank of which river?
(a) Sabarmati (b) Niranjana
(c) Penner (d) Ganga

22. 'Dharmachakrapravartan' is associated with which event of Buddha's life?
(a) Birth (b) Death
(c) First Sermon (d) Nirvana

23. Who was the first teacher of Buddha?
(a) Jamali (b) Alara Kalama
(c) Channa (d) Makkhali Gosala

24. The first Buddhist Council was held at which place?
(a) Rajagriha (b) Vaishali
(c) Pataliputra (d) Kundalvana

25. Who was the patron of third Buddhist Council?
(a) Ajatashatru (b) Ashoka
(c) Kanishka (d) Kalashoka

26. The first Buddhist council was held at which place?
(a) Pataliputra (b) Vaishali
(c) Rajagriha (d) Kundalvana

27. Who was the chairman of the last (fourth) Buddhist council?
(a) Sabakami (b) Vasumitra
(c) Mahakashyapa (d) Mogaliputta Tissa

28. Which Buddhist council was held during the reign of Ashoka?
(a) First (b) Second
(c) Third (d) Fourth

29. Which among the following is a Buddhist text?
(a) Tripitaka (b) Mahakavya
(c) Shad Darshan (d) Brahmanas

30. Abhidhama pitaka deals with which among the following?
(a) Buddha's Teachings
(b) Rules of Monks
(c) Buddha's Sermon
(d) Buddhist Philosophy

31. How many tirthankaras are there in Jainism?
(a) 24 (b) 25
(c) 20 (d) 30

32. Who was the founder of Jainism?
(a) Mahavira (b) Rishabhadeva
(c) Ajitnatha (d) Naminatha

33. The first Jain Council was held at which place?
(a) Rajagriha (b) Vaishali
(c) Pataliputra (d) Lumbini

34. Which was the most powerful Mahajanapada?
(a) Kashi (b) Kosala
(c) Avanti (d) Magadh

35. What was the capital of Avanti Mahajanapada?
(a) Ujjain (b) Raipur
(c) Kaushambi (d) Taxila

36. Who was the first ruler of Magadha empire?
(a) Bimbisara (b) Udayin
(c) Ajatashatru (d) Nanda

37. Who was the last ruler of Magadha empire?
(a) Ajatashatru
(b) Dhananand
(c) Bimbisara
(d) Udayin

38. Ajatashatru was the son of
(a) Udayin
(b) Dhananand
(c) Alexander
(d) Bimbisara

39. Who shifted the capital of Magadha from Rajagriha to Pataliputra?
(a) Ajatashatru (b) Dhananand
(c) Bimbisara (d) Udayin

40. Alexander fought the 'Battle of Vitasta' with which ruler?
(a) Ambhi (b) Porus
(c) Ashoka (d) Chandragupta

41. The "Battle of Hydaspes" was fought on the bank of which river?
(a) Jhelum (b) Ravi
(c) Beas (d) Ganga

42. Who wrote the book 'Indica'?
(a) Kautilya (b) Charak
(c) Panini (d) Megasthenese

43. Who sent Megasthenes as an ambassador to the court of Chandragupta Maurya?
(a) Darius (b) Seleucus Nicator
(c) Alexander (d) Ptolemy-II

44. Which ruler fought the Kalinga war in year 261 BC?
(a) Chandragupta Maurya
(b) Ashoka
(c) Bindusara
(d) Brihadratha

45. Which rock edict of king Ashoka contains information about the Kalinga war?
(a) X (b) XIII
(c) IX (d) IV

46. Who was the last Maurya ruler?
(a) Chandragupta II (b) Kalashoka
(c) Bimbisara (d) Brihadratha

47. Who was the first Gupta ruler to assume the title of 'Maharajadhiraja'?
(a) Chandragupta I (b) Samudragupta
(c) Chandragupta II (d) Kumaragupta

48. Which Gupta ruler is popularly known as 'Napolean of India'?
(a) Kumaragupta (b) Samudragupta
(c) Chandragupta
(d) Skandagupta

49. Prayag Prashasti in praise of Samudragupta was composed by whom?
(a) Kalidas (b) Amarsimha
(c) Harisena (d) Tulsidas

50. Mehrauli Iron Pillar is dedicated to which ruler?
(a) Chandragupta II (b) Chandragupta I
(c) Samudragupta (d) Skandagupta

51. Which Mahavihara was founded by Kumaragupta I ?
(a) Vikramashila
(b) Nalanda
(c) Taxila
(d) All of the above

52. Huns invaded India during the reign of which ruler?
(a) Kumargupta I (b) Skandagupta
(c) Chandragupta (d) Ashoka

53. Sanchi Stupa was built by which ruler?
(a) Chandragupta (b) Ashoka
(c) Kumargupta (d) Bindusara

54. Ellora caves are dedicated to which religion?
(a) Hinduism (b) Jainism
(c) Buddhism (d) All of these

55. The most ornate temple belonging to Gupta age is .....
(a) Dasavatara Temple
(b) Teli Ka Mandir
(c) Sun Temple
(d) Brihadeshvara Temple

56. Who is known as the 'Shakespeare of India'?
(a) Aryabhatta (b) Kalidasa
(c) Amarsimha (d) Galibh

57. Suryasindhanta was composed by which Indian Mathematician?
(a) Bhaskara (b) Varahamihira
(c) Aryabhatta (d) Brahmagupta

58. Vikram Samvat was started during which period?
(a) AD 78 (b) BC 58
(c) AD 28 (d) AD 17

59. Which Kushan ruler started the Saka era in AD 78?
(a) Kanishka (b) Rudradaman
(c) Vima Kadphises (d) Vasudeva I

Medieval History

60. Who was the first Muslim to invade India in AD 712?
(a) Mahmud Ghaznavi
(b) Qutubuddin Aibak
(c) Mohammad Bin Qasim
(d) Kaiqubad

61. Name the Turkish invader, who invaded India 17 times and destroyed Somnath temple.
(a) Iltutmish
(b) Alauddin Khilji
(c) Malik Kafur
(d) Mahmud Ghaznavi

62. Which ruler of Slave dynasty started the construction of Qutub Minar?
(a) Qutubuddin Aibak (b) Iltutmish
(c) Razia Sultan (d) Balban

63. What was the name of the copper coin introduced by Iltutmish?
(a) Rupiya (b) Tanka
(c) Jittal (d) None of these

64. Which ruler of Slave dynasty set up Chalisa?
(a) Razia Sultan
(b) Kaiqubad
(c) Iltutmish
(d) Qutubuddin Aibak

65. Who was the first woman ruler of India?
(a) Gulbadan Begum
(b) Razia Sultan
(c) Rani Lakshmi Bai
(d) Begum Hazarat Mehal

66. The power of Chalisa was broken by which Sultan of Delhi?
(a) Jalaluddin Khilji
(b) Ghiyasuddin Balban
(c) Kaiqubad
(d) Iltutmish

67. Which ruler of Khilji dynasty proclaimed "kingship knows no kinship"?
(a) Jalaluddin Khilji
(b) Alauddin Khilji
(c) Ghiyasuddin Tughlaq
(d) Ibrahim Lodhi

68. Which ruler was given the title of 'Hazar Dinari'?
(a) Malik Kafur (b) Sher Shah Suri
(c) Balban (d) Babur

69. Mohammad Bin Tughlaq transferred the capital from Delhi to which other city?
(a) Agra (b) Oudh
(c) Daulatabad (d) Sikandar

70. Which Muslim ruler of Delhi introduced token currency?
(a) Khizr Khan
(b) Kaiqubad
(c) Mohammad Bin Tughlaq
(d) Firoz Shah Tughlaq

71. What was 'Dar-ul-Shifa' established by Firoz Shah Tughlaq?
(a) Water tax (b) Hospital
(c) Market (d) Granary

72. The reign of Mohammad Bin Tughlaq witnessed the invasion of
(a) Alexander (b) Huns
(c) Chengiz Khan (d) Timur

73. Who was the founder of Lodhi dynasty?
(a) Bahlol Lodhi (b) Sikandar Lodhi
(c) Ibrahim Lodhi (d) Daulat Khan Lodhi

74. 'Gaz-i-Sikandari' was introduced by which ruler?
(a) Sikandar Lodhi
(b) Bahlol Lodhi
(c) Ghiyasuddin Tughlaq
(d) Ibrahim Lodhi

75. Which Mughal emperor wrote Tuzuk-i-Baburi?
(a) Humayun
(b) Babur
(c) Abul Fazal
(d) Abdul Rahim Khan-i-Khana

76. Humayun founded his second capital 'Din Panah' at which place?
(a) Ajmer (b) Agra
(c) Delhi (d) Fatehpur Sikri

77. Who wrote the biography of Humayun?
(a) Noor Mahal (b) Firdausi
(c) Gulbadan Begum (d) Abul Fazal

78. Which among the following is not related to Sher Shah Suri?
(a) Rupiah (b) Grand Trunk Road
(c) Patta (d) Tanka

79. Which among the following architectures does not belong to Akbar's reign?
(a) Agra Fort (b) Buland Darwaza
(c) Lahore Fort (d) Moti Masjid

80. Who was the only Hindu follower of 'Din-i-Ilahi'?
(a) Birbal (b) Todarmal
(c) Jai Singh (d) Tulsidas

81. Who founded Fatehpur Sikri?
(a) Babur (b) Humayun
(c) Jahangir (d) Akbar

82. Who established Zanzir-i-adal (Chain of Justice)?
(a) Jahangir (b) Dara Shikoh
(c) Shah Jahan
(d) Aurangzeb

83. What title was given to Mughal emperor Aurangzeb?
(a) Zil-i-Ilahi (b) Hazar Dinari
(c) Alamgir (d) Badshah Salamat

84. 'Chauth' and 'Sardeshmukhi' were introduced by which ruler?
(a) Shivaji (b) Sambhaji
(c) Baji Rao I (d) Baji Rao II

85. Who got the title of 'Sena Karte'?
(a) Balaji Vishwanath (b) Baji Rao I
(c) Balaji Baji Rao (d) Shivaji

86. In the first Battle of Panipat, Ibrahim Lodhi was defeated by whom?
(a) Babur (b) Rana Sanga
(c) Muhammad Lodhi (d) Akbar

87. Babur defeated Muhammad Lodhi at which battle?
(a) Battle of Khanwa
(b) Battle of Chanderi
(c) Battle of Ghaghra
(d) Battle of Panipat

88. When did the second battle of Panipat fought?
(a) 1556 (b) 1576
(c) 1520 (d) 1528

89. Who emerged victorious in the second battle of Panipat?
(a) Aurangzeb (b) Ahmad Shah Abdali
(c) Rana Pratap (d) Babur

90. Name the architecture built by Alauddin Khilji?
(a) Qutub Minar (b) Alai Darwaza
(c) Jama Masjid (d) Taj Mahal

91. Who was the founder of the Sikh religion?
(a) Guru Gobind Singh (b) Guru Angad
(c) Guru Nanak (d) Guru Ramdas

92. Which among the following can be contributed to Guru Arjan?
(a) Gurumukhi Script (b) Akal Takht
(c) Golden Temple (d) Amritsar

93. Khalsa Pant was discovered by which Sikh Guru?
(a) Guru Nanak (b) Guru Angad
(c) Guru Har Rai (d) Guru Gobind Singh

94. Which Mughal ruler executed Guru Tegh Bahadur?
(a) Babur (b) Humayun
(c) Akbar (d) Aurangzeb

Modern India

95. Name the European who discovered the sea route from Europe to India via Cape of Good Hope?
(a) Columbus (b) Vasco da Gama
(c) Francisco de Almeida (d) Thomas Roe

96. Who was the first Portuguese Governor in India?
(a) Nuno da Cunha
(b) Afonso de Albuquerque
(c) Francisco de Almeida
(d) Francis Xavier

97. The English East India Company opened their first factory in 1613 at which place?
(a) Surat (b) Bombay
(c) Calcutta (d) Madras

98. Captain William Hawkins obtained farman from which Mughal ruler?
(a) Akbar (b) Jahangir
(c) Aurangzeb (d) Babur

99. English East India Company established fort William at which place?
(a) Madras (b) Calcutta
(c) Bengal (d) Bombay

100. Dutch East India Company was defeated at which battle?
(a) Khanwa (b) Waterloo
(c) Bedera (d) Chanderi

101. During India's freedom struggle, the Sepoy Mutiny started from which one of the following places?
(a) Agra (b) Gwalior
(c) Jhansi (d) Meerut

102. Mangal Pandey fired the first shot of the Revolt of 1857 at
(a) Barrackpore (b) Meerut
(c) Kanpur (d) Jhansi

103. Kunwar Singh led the revolt of 1857 in
(a) Punjab (b) Bengal
(c) Bihar (d) Maharashtra

104. Which among the following rulers did not supported the British during Revolt of 1857?
(a) Scindias of Gwalior
(b) Holkars of Indore
(c) Rana of Nepal
(d) Lucknow

105. The first session of Indian National Congress was held at which place?
(a) Lucknow (b) Calcutta
(c) Bombay (d) Madras

106. Which Governor-General of British India announced the partition of Bengal in 1905?
(a) Lord Curzon (b) William Bentinck
(c) Lord Ripon (d) Lord Canning

107. Who was the leader of the Swadeshi and Boycott movement in Punjab?
(a) Ajit Singh
(b) Lala Lajpat Rai
(c) Dada Bhai Naoroji
(d) Madan Mohan Malviya

108. Who was the founder of Muslim League?
(a) Nawab Salimullah
(b) Mohammad Ali Jinnah
(c) Maulana Abul Kalam Azad
(d) Shaukat Ali

109. Who was the founder of Brahmo Samaj?
(a) Raja Ram Mohan Roy
(b) Ishwar Chandra Vidyasagar
(c) Keshab Chandra Sen
(d) Swami Dayananda

110. Which socio-religious organisation emerged to counter Brahmo Samaj?
(a) Tattvabodhini Sabha (b) Dharma Sabha
(c) Arya Samaj (d) Seva Sadan

111. Who gave the slogan of "Go back to the Vedas"?
(a) Swami Dayananda
(b) Annie Basant
(c) Atmaram Pandurang
(d) Raja Ram Mohan Roy

112. In India, the headquarters of Theosophical Society was set up at which place?
(a) Adyar (b) Pune
(c) Belur (d) Bombay

113. The Surat session of INC took place in which year?
(a) 1907 (b) 1921
(c) 1905 (d) 1916

114. The Congress got divided into two wings during which session?
(a) Haripur (b) Calcutta (c) Bombay (d) Surat

115. Separate electorate for Muslims was introduced for the first time by which Act?
(a) Government of India Act, 1935
(b) Government of India Act, 1858
(c) Morley Minto Reforms
(d) Montague Chelmsford Reforms

116. In which year, Gandhiji established Sabarmati Ashram?
(a) 1915 (b) 1914
(c) 1916 (d) 1917

117. During Champaran Satyagraha, Gandhiji fought for the cause of which among the following groups?
(a) Indigo Cultivators (b) Tea Planters
(c) Trade Union (d) Peasants

118. Which was the first non-cooperation movement led by Gandhiji?
(a) Kheda Satyagraha
(b) Ahmedabad Satyagraha
(c) Champaran Satyagraha
(d) Bardoli Satyagraha

119. Who among the following started the Home Rule Movement first?
(a) Annie Besant
(b) BG Tilak
(c) Firoz Shah Mehta
(d) Subramaniyam Swami

120. The Lucknow Session of the Congress was presided over by which among the following?
(a) Ambika Charan Mazumdar
(b) Maulana Abul Kalam Azad
(c) Shaukat Usmani
(d) Dadabhai Naoroji

121. 'Dyarchy' was introduced in 1919 through which initiative of the British Government?
(a) Morley Minto Reform
(b) Montague Chelmsford Reforms
(c) Government of India Act, 1935
(d) Government of India Act, 1858

122. Rowlatt Act of 1919 was passed during the viceroyalty of which Governor-General?
(a) Lord Chelmsford
(b) Lord Canning
(c) Lord Dalhousie
(d) William Bentinck

123. The Jallianwala Bagh Massacre took place at Amritsar in which year?
(a) 1919 (b) 1920
(c) 1921 (d) 1930

124. Which British official opens fired at a peaceful crowd gathered at Jallianwala Bagh?
(a) Lord Ripon
(b) Lord Lytton
(c) General O' Dyer
(d) Lord Curzon

125. Ali brothers organised which movement in 1920?
(a) Non-cooperation (b) Khilafat
(c) Civil Disobedience (d) Swadeshi

126. INC passed the non-cooperation resolution at which session?
(a) Calcutta (b) Bombay
(c) Madras (d) Haripur

127. The Chauri-Chaura incidence of 1922 was held at which place?
(a) Kolkata (b) Madras
(c) UP (d) Bombay

128. Which movement was called off by Gandhiji as a result of Chauri-Chaura incidence?
(a) Civil Disobedience Movement
(b) Non-cooperation Movement
(c) Swadeshi and Boycott Movement
(d) Quit India Movement

129. Swaraj Party was formed by Motilal Nehru, NC Kelkar and which other leader?
(a) CR Das
(b) Jawaharlal Nehru
(c) Dadabhai Naoroji
(d) Bal Gangadhar Tilak

130. Name the leaders who designed the Nehru Report.
(a) Tej Bahadur Sapru (b) Motilal Nehru
(c) Jawaharlal Nehru (d) Both (a) and (b)

131. At which INC session, 'Swaraj' was adopted as the ultimate goal?
(a) Lahore (b) Calcutta
(c) Bombay (d) Madras

132. Which leader died as a result of the brutal lathi charge?
(a) Bal Gangadhar Tilak (b) Bipin Chandra Pal
(c) Lala Lajpat Rai (d) Motilal Nehru

133. First independence day was celebrated on which date?
(a) 26th November, 1930
(b) 26th January, 1930
(c) 15th August, 1947
(d) 26th January, 1950

134. Gandhiji started 'Dandi March' to launch which movement?
(a) Civil Disobedience Movement
(b) Non-cooperation Movement
(c) Swadeshi Movement
(d) Quit India Movement

135. Who was the first nationalist to gave the idea of Pakistan?
(a) Shaukat Usmani
(b) Mohammad Ali Jinnah
(c) Chaudhary Rehmat Ali
(d) CR Das

136. Who among the following did not participate in First Round Table Conference?
(a) Muslim League
(b) INC
(c) BR Ambedkar
(d) Hindu Mahasabha

137. The demand for Pakistan was put forward during which session of Muslim League?
(a) Surat (b) Lahore
(c) Bombay (d) Calcutta

138. The objective of Cripps Mission; headed by Sir Stafford Cripps was
(a) to prevent Quit India Movement
(b) to secure the Indian Cooperation in World War II
(c) to set up a Constitution making body
(d) to convince the INC to attend to second Round Table Conference

139. Who laid the foundation of Indian National Army?
(a) Subhash Chandra Bose
(b) Rash Bihari Bose
(c) Mohan Singh
(d) Sohan Singh Bakhna

140. Name the female fighting brigade of INA?
(a) Rani of Jhansi (b) Sarojini
(c) Aruna (d) Indira

141. Who was the first individual Satyagrahi?
(a) Sarojini Naidu
(b) Jawaharlal Nehru
(c) Vallabhbhai Patel
(d) Vinoba Bhave

142. Which plan is also known as 3rd June Plan?
(a) Shimla Plan
(b) Wavell Plan
(c) Mountbatten Plan
(d) All of the above

143. Who was the first President of Constituent Assembly?
(a) Sir BN Rau
(b) Dr Sachidanand Sinha
(c) Jawaharlal Nehru
(d) BR Ambedkar

144. Who was the head of interim Government of India?
(a) CR Das
(b) Jawaharlal Nehru
(c) BR Ambedkar
(d) Gandhiji

145. Who was the first Muslim President of INC?
(a) Badrudin Tyabji
(b) Maulana Abul Kalam Azad
(c) Jinnah
(d) Muhammad Ali

146. Mahatma Gandhi presided which session of Congress?
(a) Calcutta (b) Belgaum
(c) Surat (d) Haripur

147. Who is the author of the 'Anandamath'?
(a) Aurobindo Ghosh
(b) Bankim Chandra Chatterjee
(c) MK Gandhi
(d) Rabindranath Tagore

148. Name the first newspaper of British India.
(a) Al-Hilal (b) National Herald
(c) Bengal Gazette (d) Rast Goftar

149. The famous slogan 'Delhi Chalo' was given by
(a) Subhash Chandra Bose
(b) Bal Gangadhar Tilak
(c) Mahatma Gandhi
(d) Jawaharlal Nehru

150. Who was captured during Chittagong Armory case?
(a) Surya Sen
(b) Bhagat Singh
(c) BK Dutt
(d) Chandra Shekhar Azad

World History

151. Renaissance was first started in which country?
(a) USA (b) Italy
(c) England (d) Russia

152. Who developed Printing Press during Renaissance period?
(a) Machiavelli (b) Gutenberg
(c) Cerventas (d) Raphael

153. Who started the Reformation Movement in 16th century Europe?
(a) Martin Luther (b) Voltaire
(c) Louis XVI (d) Giuseppe Mazzini

154. The discovery of sea route from Europe to India via Cape of Good Hope was made by
(a) Marco Polo (b) Colombus
(c) Vasco-da-Gama (d) Magellan

155. Who was placed on the Throne of England after the Glorious Revolution of 1688?
(a) James II (b) King Charles
(c) Louis XVI (d) William III

156. In which country, the Industrial Revolution first took place?
(a) Italy (b) England
(c) France (d) Germany

157. Who invented the Power Loom?
(a) Edmunt Cartwright (b) James Hargreaves
(c) Samuel Crompton (d) Richard Arkwright

158. Which year is associated with the 'Boston Tea Party'?
(a) 1770 (b) 1773
(c) 1776 (d) 1765

159. With which revolution was the slogan 'No Taxation Without Representation' associated?
(a) Russian Revolution (b) French Revolution
(c) American Revolution (d) Chinese Revolution

160. Who commanded the American forces during American War of Independence?
(a) Theodore Roosevelt
(b) Alexander Hamilton
(c) Thomas Jefferson
(d) George Washington

161. The fall of Bastille is related with which revolution?
(a) French Revolution
(b) American Revolution
(c) Industrial Revolution
(d) Unification of Italy

162. When was the French Revolution broke out?
(a) 1794 (b) 1776
(c) 1789 (d) 1786

163. Who played an important role in Independence and Unification of Italy?
(a) Bismarck (b) Giuseppe Mazzini
(c) Napoleon Bonaparte (d) Marco Polo

164. Which among the following was the most powerful kingdom of Italy on the eve of unification?
(a) Sardinia (b) Tuscany
(c) Sicily (d) Lombardy

165. Who described his policy of unification as one of 'Blood and Iron'?
(a) Napolean (b) Bismarck
(c) Voltaire (d) Mazzini

166. The Unification of Germany was completed as a result of war between
(a) Austria and Germany
(b) France and Austria
(c) Prussia and France
(d) England and Prussia

167. In which year, did the USA joined allied powers during the First World War?
(a) 1914 (b) 1915 (c) 1916 (d) 1917

168. Which of the following was not an allied power during the First World War?
(a) Japan (b) Russia
(c) Turkey (d) England

169. Who led the October Revolution of Russia in 1917?
(a) Czar Nicholas (b) Vladimir Lenin
(c) Joseph Stalin (d) Karl Marx

Art and Culture

170. Dance forms like Chodiya, Jagaus, Jhora, Pandav Nritya deals with which of the following state?
(a) Mizoram (b) Uttarakhand
(c) Meghalaya (d) Bihar

171. Lavani is one of the most popular forms of dance and music that is practised in which state?
(a) Maharashtra (b) Bihar
(c) Gujarat (d) Andhra Pradesh

172. Which festival of Karnataka is celebrated in veneration of the statue of Siddha Bahubali?
(a) Mahamastakabhisheka
(b) Brahmotsav
(c) Ugadi (d) Onam

173. Hindu festival of Makar Sankranti is celebrated in the month of January to worship which deity?
(a) Agni (b) Indra (c) Surya (d) Shiva

174. Which festival of Kerala is marked by the Parade of elephants ?
(a) Ban Yatra (b) Pooram
(c) Gudi Parva (d) Onam

175. Which fair takes place twice a year during the Navaratri of Chaitra and Assiy?
(a) Christian Mela (b) Pushkar Fair
(c) Jwalamukhi Mela (d) All of these

176. Name the fair which is also known as the 'Livestock Fair' and is held in the state of Rajasthan.
(a) Nagaur Fair (b) Pushkar Fair
(c) Baneshwar Fair (d) Kolayat Fair

177. Hemis Gompa Mela of Ladakh is held ..... to celebrate the birth anniversary of which of the following saints?
(a) Guru Padmasambhava
(b) Thyagaraj
(c) Madhavacharya
(d) Shankaradeva

178. Pongal festival is related to
(a) Tamil Nadu (b) North India
(c) Assam (d) None of these

179. Onam is the festival of
(a) Kerala (b) Assam
(c) Tamil Nadu (d) Punjab

Answers

1 *(a)*	2 *(d)*	3 *(b)*	4 *(a)*	5 *(c)*	6 *(a)*	7 *(b)*	8 *(c)*	9 *(a)*	10 *(a)*
11 *(c)*	12 *(b)*	13 *(c)*	14 *(b)*	15 *(b)*	16 *(d)*	17 *(d)*	18 *(a)*	19 *(a)*	20 *(a)*
21 *(b)*	22 *(c)*	23 *(b)*	24 *(a)*	25 *(b)*	26 *(a)*	27 *(b)*	28 *(c)*	29 *(a)*	30 *(d)*
31 *(a)*	32 *(b)*	33 *(c)*	34 *(d)*	35 *(a)*	36 *(a)*	37 *(b)*	38 *(d)*	39 *(d)*	40 *(b)*
41 *(a)*	42 *(d)*	43 *(b)*	44 *(b)*	45 *(b)*	46 *(c)*	47 *(a)*	48 *(b)*	49 *(c)*	50 *(a)*
51 *(b)*	52 *(b)*	53 *(b)*	54 *(d)*	55 *(a)*	56 *(b)*	57 *(c)*	58 *(b)*	59 *(a)*	60 *(c)*
61 *(d)*	62 *(a)*	63 *(c)*	64 *(c)*	65 *(b)*	66 *(b)*	67 *(b)*	68 *(a)*	69 *(c)*	70 *(c)*
71 *(b)*	72 *(d)*	73 *(a)*	74 *(a)*	75 *(b)*	76 *(c)*	77 *(c)*	78 *(d)*	79 *(b)*	80 *(a)*
81 *(d)*	82 *(a)*	83 *(c)*	84 *(a)*	85 *(a)*	86 *(a)*	87 *(c)*	88 *(a)*	89 *(b)*	90 *(b)*
91 *(c)*	92 *(c)*	93 *(d)*	94 *(d)*	95 *(b)*	96 *(c)*	97 *(a)*	98 *(b)*	99 *(b)*	100 *(c)*
101 *(d)*	102 *(a)*	103 *(c)*	104 *(d)*	105 *(c)*	106 *(a)*	107 *(b)*	108 *(a)*	109 *(a)*	110 *(b)*
111 *(a)*	112 *(a)*	113 *(a)*	114 *(d)*	115 *(c)*	116 *(c)*	117 *(a)*	118 *(d)*	119 *(b)*	120 *(a)*
121 *(b)*	122 *(a)*	123 *(a)*	124 *(c)*	125 *(b)*	126 *(a)*	127 *(c)*	128 *(b)*	129 *(a)*	130 *(d)*
131 *(a)*	132 *(c)*	133 *(a)*	134 *(a)*	135 *(c)*	136 *(b)*	137 *(b)*	138 *(b)*	139 *(c)*	140 *(a)*
141 *(d)*	142 *(c)*	143 *(b)*	144 *(b)*	145 *(a)*	146 *(b)*	147 *(b)*	148 *(c)*	149 *(a)*	150 *(a)*
151 *(b)*	152 *(b)*	153 *(a)*	154 *(c)*	155 *(d)*	156 *(d)*	157 *(a)*	158 *(b)*	159 *(c)*	160 *(d)*
161 *(a)*	162 *(c)*	163 *(b)*	164 *(a)*	165 *(b)*	166 *(c)*	167 *(d)*	168 *(c)*	169 *(b)*	170 *(b)*
171 *(a)*	172 *(a)*	173 *(c)*	174 *(b)*	175 *(c)*	176 *(b)*	177 *(a)*	178 *(a)*	179 *(a)*	

Chapter 02 Geography

World Geography

Universe

- The study of universe is known as **Cosmology**.
- The universe is commonly defined as the totality of everything that exists including all physical matter and energy, the planets, stars, galaxies and the contents of intergalactic space.
- A **galaxy** is a vast system of billions of stars, dust and gases bound by their own gravity.
- There are 100 billion galaxies in the universe and each galaxy has on average 100 billion stars.
- Our galaxy is **Milky Way Galaxy** (or the **Akash Ganga**) formed after the Big Bang.
- **Stars** are the heavenly bodies made up of hot burning gases and they shine by emitting their own light.
- **Satellites** are the heavenly bodies that revolve around the planets. Moon is the natural satellite of the Earth.

Solar System

- The solar system consists of the Sun, the eight planets and their satellites (or Moons) and thousands of other smaller heavenly bodies such as asteroids, comets and meteors.
- The **Sun** is at the centre of the solar system and all these bodies revolve around it. It is the nearest star to the Earth.
- Eight planets according to their distance from the Sun are **Mercury**, **Venus**, **Earth**, **Mars**, **Jupiter**, **Saturn**, **Uranus** and **Neptune**.
- The ninth planet 'Pluto' has just been removed from the family of the solar system in 2006.
- Mercury, Venus, Earth and Mars are called the **terrestrial planets** because their structure is similar to that of the Earth.
- In Solar System, four Jovian planets exist, these are -Jupiter, Saturn, Uranus and Neptune. These are gas gaint so designated as 'Jovian'.

Planets and their Characteristics

Planets	Characteristics
Mercury	Nearest planet to Sun and Smallest planet.
Venus	Known as evening star, It is brightest planet, Nearest planet to Earth, Hottest planet.
Earth	It is known as Blue planet due to presence of water. Life is possible only on Earth.
Mars	It is also known as Red planet.
Jupiter	It is Biggest Planet. Fastest revolution in solar system (9.8 hr only).
Saturn	Second biggest planet.
Uranus	It is Green planet.
Naptune	Slowest revolution in solar system. Farthest planet farm Sun.

Space Exploration

Space exploration is the discovery and exploration of celestial structures in outer space by means of evolving and growing space technology.

- The first telescope was invented in 1608 in the Netherlands by Hans Lippershey.

- The first successful orbital, Sputnik-1, was of Soviet Union launched on 4th October, 1957.
- The first artificial object to reach another celestial body was 'Luna 2' reaching the Moon in 1959.
- The first successful human spaceflight was Vostok-1, carrying 27, year old Russian cosmonaut Yuri Gagarin on 12th April, 1961.

Indian Space Programmes

- The Indian Space Research Organisation (ISRO) came into existence in 1969 and the department of space in 1972.
- The first Indian Satellite Aryabhatta was launched on 19th April, 1975 from Baikonur (USSR).
- The first communication Satellite of India, 'APPLE' was launched in 1981.
- The first Indian Remote Sensing Satellite was launched on 17th March, 1988.
- **Chandrayaan-1** was India's first lunar probe launched by ISRO on 22nd October, 2008 from Sriharikota (Andhra Pradesh).
- India launched its first Mars Mission Mangalyaan on 5th November, 2013. It was inserted into Mars orbit on 24th September, 2014.
- **Chandrayaan-2** is planned to be launched to the Moon scheduled in 2019. It will be the second mission for Moon by India.

Gaganyan Mission

- It is the first indigenous Human Space Mission developed by ISRO.
- It aimed at sending 3 Indians to space by 2022.
- The mission was announced on 72nd Independence Day, by PM Narendra Modi.
- It will make India fourth nation in the world, after US, Russia and China, to send astronauts in space.
- Indian astronauts will be called 'Vyomnauts'.

Earth

- The Earth is an **oblate spheroid**. It is almost spherical, flattened a little at the poles with a slight bulge at the centre (equator).
- Earth rotates on its axis from West to East once in every 24 hours. This rotation causes day and night on Earth.
- Earth revolves arround the Sun in a orbit once in every $365\frac{1}{4}$ days. The revolution is the cause of different seasons on Earth.
- **Perihelion** is the nearest position of the Earth to the Sun. It occures on 3rd January.
- **Aphelion** is the farthest position of the Earth from Sun. It occures on 4th July.
- The Earth's interior is composed of three major layers -the **crust** (SiAl), the **mantle** (SiMa) and the **core** (NiFe).

Composition of the Earth's Crust

Elements	Percentage in Crust
Oxygen	46.8
Silicon	27.4
Aluminium	8.1
Iron	5.0
Calcium	3.6
Sodium	2.8

Latitudes and Longitudes

- Our Earth is divided into regions by a network of imaginary lines called Latitudes and Longitudes.
- Latitudes are horizontal lines and Longitudes are vertical lines.
- Latitudes divide Earth into different temperature zones. Zero degree latitudes is called Equator.
- Longitudes divide the world into different time zones. Zero degree longitudes known as Prime Meridian.

Equinox and Solstice

- Equinox is when day and night are equal.
- Solstice is when either day or night is longest or shortest.

Date	Feature
21st March	Equal day and night (Vernal Equinox)
21st June	Longest day in Northern hemisphere (Summer Solstice)
23rd September	Equal day and night (Autumnal Equinox)
22nd December	Longest night in Northern hemisphere (Winter Solstice)

Eclipses

Generally, there are two types of eclipses i.e. Solar eclipse and Lunar eclipse.

- **Solar Eclipse** It is a situation when the Moon comes between Sun and Earth. It occurs only on a new Moon day.
- **Lunar Eclipse** It occurs when the Earth comes between Sun and Moon. It only occurs on a full Moon day.

Rocks

- The solid part of the Earth's crust is called 'Rock.'
- Rocks are made up of two or more minerals.
- *Rocks are classified into three main types*
  - (i) **Igneous Rocks** (Granite, Basalt, Gabbro)
  - (ii) **Sedimentary Rocks** (Sandstone, Gypsum, Limestone, Dolomite)
  - (iii) **Metamorphic Rocks** (Marble, Quartzite, Gneiss, Slate)

Volcano

A volcano is a vent or opening through which Lava comes out. *Types of volcanoes on the basis of periodicity of eruption*

- (i) **Active Volcano** A volcano is said to be active if it shows signs of unrest and have erupted in recent past. e.g. Mount Etna, Mount Stromboli etc.
- (ii) **Dormant Volcano** A volcano which has not erupted in near past but it is capable of erupting in future. e.g. Fujiyama.
- (iii) **Extinct Volcano** A volcano which shows no signs of eruption in future. e.g. Hawaiian Emperor, Kohala etc.

Major Mountain Ranges

Range	Location	Highest Peak
Andes	South-America	Mount Aconeagna (Argentina, 3962 m)
Himalayas	Asia	Mount-Everest (Nepal, 8848 m)
Rockies	North-America	Mount Elbert (Canada, 4401 m)
Atlas	North West Africa	Mount-Toubkal (Morocco, 4167 m)
Great- Dividing Range	Australia	Mount-Kosciiuszko (South Wales, 2228 m)
Alaska	USA	Mount Denali (USA, 6190 m)
Alps	Europe	Mount Blanc (France, 4804 m)
Western Ghat	India	Anamudi (Kerala, 2695 m)

Important Deserts of the World

Desert	Country/Region
Sahara (Libyan, Nubian)	North Africa
(Gibson, Simpson, Victorian, Great Sandy)	Australia
Arabian (Rub al Khali, An-Nafud)	Saudi Arabia
Dasht-e-Lut (Barren Desert)	Iran
Atacama	North Chile
Patagonia	Argentina
Kalahari	Botswana
Thar	India
Gobi	Central Asia
(Cold Desert)	China and Mangolia
Mojave Desert	USA
Namib	Southern Africa (Angola and Namibia)

Grasslands of the World

Grassland	Country
Steppe	Eurasia
Pustaz	Hungary
Prairie	USA
Pampas	Argentina and Uruguay
Veld	South Africa
Downs	Australia
Canterbury	New Zealand
Campos	Brazil
Llanos	Venezuela and Columbia
Savannah	Africa and Australia

Famous Plateaus of the World

Plateau	Situation
Tibetan Plateau	Between Himalayas and Kunlun Mountains
Deccan Plateau	Southern India
Arabian Plateau	South-West Asia
Plateau of Brazil	Central-Eastern South America
Plateau of Mexico	Mexico
Plateau of Columbia	USA
Plateau of Madagascar	Madagascar
Plateau of Alaska	North-West North America
Plateau of Bolivia	Andes Mountains
Great Basin Plateau	South of Columbia Plateau, USA
Colorado Plateau	South of Great Basin Plateau, USA

Atmosphere

The vast expanse of air, which envelops the Earth all around is called the atmosphere.

Structure of Atmosphere

Layers	Height	Feature
Troposphere	0-18 km	Contains 75% of the gases in the atmosphere. As height increases, temperature decreases (about 6.5°C per 1 km ascent).
Stratosphere	18-50 km	This layer contains the ozone layer. The temperature remains fairly constant. At upper layer temperature is almost 0°C.
Mesosphere	50-80 km	This is the coldest region of the atmosphere. The temperature drops to about −100°C.
Ionosphere (Thermosphere)	80-640 km	Due to the presence of ions in this layer, radio waves are reflected back to the Earth. This generally helps in radio communication.
Exosphere	Above 640 km	Upper part of exosphere is called Magnetosphere. The temperature keeps on rising constantly at high rate.

Cyclones

Cyclones are known by different names in different parts of the world.

Name	Region
Hurricane	Atlantic Ocean and Caribbean Sea
Typhoon	Western North Pacific and Philippines
Cyclone	Indian and South Pacific Ocean
Tornado	USA and Eastern Pacific
Willy Willy	Northern Australia

List of Local Winds

Wind	Nature of Wind
Chinook	Hot, dry wind in Rockies, also called 'Snow Eater'.
Fohn	Hot, dry wind in the Alps.
Khamsin	Hot, dry wind in Egypt.
Sirocco	Hot, moist wind from Sahara to Mediterranean Sea. It is also known as Blood rain.
Harmattan	Hot, dry wind blowing in Western Africa. Also called Guinea Doctor.
Bora	Cold, dry wind blowing outwards from Hungary to the North of Italy *(near Adriatic Sea).*
Mistral	Very cold wind, which blows from the Alps over France.
Blizzard	Very cold winds in Tundra region.
Purga	Cold wind in Russian Tundra.
Levanter	Cold wind in Spain.
Norwester	Hot wind in New Zealand.

Major Rivers of the World

River	Origin	Important facts
Nile	Victoria Lake	▪ Longest river of the world (6670 km) ▪ Egypt is also called Gift of Nile river.
Amazon	Andes (Peru)	▪ Largest river of the world.
Yangtze	Tibetan Kiang Plateau	▪ Deepest river in the world. ▪ Longest river in Asia.
Mississippi Missouri	Itaska Lake (USA)	▪ Longest river of North America.
Huang Ho	Kurlun mountains	▪ Also called Yellow river. ▪ Second largest river in China.
Mekong	Tibetan Highlands	▪ Connects six countries in Southeast Asia. ▪ Contributes immensely to the biodiversity.
Niger	Guinea	▪ Important river of Africa. ▪ The country Niger has been named after this river.

Important Canals of the World

Canal	Region
Panama	Pacific Ocean to Caribbean Sea
Suez	Mediterranean Sea to Red Sea
Erie	Atlantic Ocean to Great Lakes
Kiel	North Sea to Baltic Sea

Important Lakes

Lakes	Location
Caspian Sea Largest lake)	Kazakistan, Iran, Russia, Turkmenistan
Superior	Canada, USA
Victoria	Uganda, Kenya, Tanzania
Huron	Canada, USA
Michigan	USA
Tanganyika	Tanzania, Burundi
Baikal	Russia
Erie	Canada, USA
Winnipeg	Canada
Ontario	Canada, USA
Titicaca	Bolivia, Peru
Great Salt lake	USA

Important Waterfalls

Falls	Location
Angel Falls Highest in the world)	Venezuela
Tugela Falls	South Africa
Victoria Falls	Zambia
Kunchikal Falls	India
Hannoki	Japan
Niagara Falls	Canada
Yosemite Catarata	United States
Yumbilla	Peru

Major Islands of the World

Rank	Name	Country
1.	Greenland	Denmark
2.	New Guinea	Indonesia
3.	Borneo	Indonesia, Malaysia
4.	Madagascar	Madagascar
5.	Baffin Island	Canada
6.	Sumatra	Indonesia

Continents of the World

Features	Asia	Africa	North America	South America	Europe	Australia	Antarctica
Area	29.5%	20.2%	16.5%	11.8%	6.5%	5.3%	9.6%
Largest country	China	Algeria	Canada	Brazil	Russia	Australia	—
Smallest country	Maldives	Mayotte	Centre Pierre (Saint Kitts and Nevis)	Falkland Island	Vatican city	Nauru	—

Longest river	Yangtze	Nile	Mississippi Missouri	Amazon	Volga	Murray Darling	—
Highest Mountain peak	Mt. Everest (8848 m)	Mount Kilimanjaro (5895 m)	Mount Mckinley (6194 m)	Aconcagua (6960 m)	Mount Elbrus	Mount Kosciuszko	Vinson Massif
Longest lake	Caspian Sagar	Victoria	Superior	—	Ladoga	Eyre	—
Deepest point	Dead sea	Asia Lake	Death valley	Valdes Island	—	Eyre lake	Bentley Trench

The Largest, Longest, Highest in the World Geography

Largest Delta	Sundarbans (India)
Largest Desert	Sahara (Africa)
Largest Lake	Caspian Sea
Deepest Lake	Baikal (Siberia)
Highest Lake	Titicaca (Bolivia)
Largest Lake (Fresh water)	Lake Superior (USA)
Largest Coral Formation	The Great Barrier Reef (Australia)
Highest Country	Tibet (The Pamirs)
Largest Country (in population)	China
Largest Country (in area)	Russia
Highest Volcano	Ojos del Salado, Andes, Argentina-Chile (6893 m)
Largest Volcano	Mauna Loa (Hawaii Islands)
Highest Mountain Peak	Mount Everest (Nepal)
Highest Mountain Range	Himalayas
Longest Mountain Range	Andes Central (South America)
Deepest and Biggest Ocean	The Pacific
Coldest Place	Verkhoyansk (Siberia) Temperature (– 89.2°C)
Driest Place	McMurdo Dry Valleys (Antarctica)
Longest River	Nile (6690 km)
Largest Sea	Philippine Sea

Indian Geography

- India is the 7th largest country in the world, with an area of 32, 87, 263 km^2, it covers 2.42% of world area.
- It ranks second in the world in terms of population after China.
- India is located in Northern and Eastern hemisphere.
- The Latitudinal extent of India is 8°4′ North to 37°6′ North and Longitudinal extent of India is 68°7′ East to 97°25′ East.
- Its Southernmost point is Indira Point (Pygmalion Point) and Indira Col is Northernmost point whereas, Ghuar Mota is the Westernmost point and Kibithu is Easternmost point.
- The 82°30'E longitude is taken as the Standard Time Meridian of India.
- Rajasthan is the largest state in India (in terms of area) and Uttar Pradesh is the most populous state in India.
- Tropic of Cancer (23 ½ °N) divides the country into almost two equal halves. It passes through 8 states.
- Andaman & Nicobar and Lakshadweep Islands are parts of Indian Territory.

Indian States Situated on the Border

Country	Indian States on Border
Pakistan	Gujarat, Rajasthan, Punjab, Jammu and Kashmir
Afghanistan	Jammu and Kashmir
China	Jammu and Kashmir, Uttarakhand, Himachal Pradesh, Sikkim, Arunachal Pradesh

Country	Indian States on Border
Nepal	Uttar Pradesh, Uttarakhand, Bihar, West Bengal, Sikkim
Bhutan	Sikkim, West Bengal, Assam, Arunachal Pradesh
Bangladesh	West Bengal, Assam, Meghalaya, Tripura, Mizoram

Highest Peaks of India

Highest Peak	Height (m)	State
Mt K-2	8611	PoK (India)
Kanchenjunga	8586	Sikkim
Nanda Devi	7817	Uttarakhand
Saltoro Kangri	7742	Jammu and Kashmir
Kangto	7090	Arunachal Pradesh
Reo Purgyil	6816	Himachal Pradesh
Saramati	3841	Nagaland
Sandakphu	3636	West Bengal
Khayang	3114	Manipur
Anaimudi	2695	Kerala
Dodda Betta	2636	Tamil Nadu

Important Passes

Pass	Location	Connectivity
Karakoram Pass	Jammu and Kashmir	India to China
Zojila Pass	Jammu and Kashmir	Srinagar to Leh
Banihal Pass	Jammu and Kashmir	Jammu to Srinagar
Pirpanjal Pass	Jammu and Kashmir	Jammu to Srinagar
Shipki la Pass	Himachal Pradesh	Shimla to Gartok (Tibet)
Rohtang Pass	Himachal Pradesh	Kullu to Lahaul -Spiti
Nathu la Pass	Sikkim	India to China

Rivers

In India, the rivers are divided into two main groups

(i) Himalayan rivers (Northern India)
(ii) Peninsular rivers (Southern India)

Himalayan Rivers

River	Length (km)	Origin	Falls into
Indus	2880	Near Mansarovar Lake	Arabian Sea
Ganga	2525	Gangotri Glacier	Bay of Bengal
Brahmaputra	2900	Kailash Range	Bay of Bengal

Peninsular Rivers

River	Length (km)	Origin	Falls into
Mahanadi	857	Foothills of Dandakarnaya (Raipur)	Bay of Bengal
Godavari	1465	Nashik	Bay of Bengal
Krishna	1400	Mahabaleshwar	Bay of Bengal
Cauveri	800	Brahmgiri Range	Bay of Bengal
Mahi	583	Vindhyan Range	Arabian Sea
Narmada	1312	Amarkantak	Arabian Sea
Tapi	724	Betul District (MP)	Arabian Sea
Luni	495	Aravalies	Arabian Sea

Important Lakes of India

Name of Lake	State
Chilka Lake	Odisha
Kolleru Lake	Andhra Pradesh
Loktak Lake	Manipur
Lonar Lake	Maharashtra
Pangong Lake	Jammu and Kashmir
Sambhar Lake	Rajasthan

Name of Lake	State
Tso Moriri Lake	Jammu and Kashmir
Vembanad Lake	Kerala
Wular Lake, Dal Lake	Jammu and Kashmir

Water Falls in India

Water Falls	Location
Kunchikal Falls	Karnataka
Berehipani Falls	Odisha
Nohkalikai Falls	Meghalaya
Dudhsagar Falls	Goa
Jog Falls	Karnataka
Hundru Falls	Jharkhand

Important River Projects

Project	River
Bhakra Nangal	Sutlej
Damodar Valley	Damodar
Hirakud	Mahanadi
Nagarjunasagar	Krishna
Farakka	Ganga, Bhagirathi
Idukki	Periyar
Indira Gandhi Canal (Rajasthan Canal)	Sutlej, Beas and Ravi
Kakrapar	Tapti
Ukai	Tapti
Durgapur Barrage	Damodar
Ramganga Dam	Chisot stream near Kalagarh
Matatila	Betwa
Tehri Dam	Bhagirathi

Transportation in India

The most important means of Transport in India are following

Roadways

- It mainly consists of National Highways, State Highways and other district and rural roads.
- The longest National Highway in India is NH-44. It connects Srinagar to Kanyakumari.
- NH-548 & 118 is the smallest National Highway in India. Both length are 5-5 km.
- The Golden Quadrilateral projects connects four major metropolitan cities (Delhi, Mumbai, Chennai and Kolkata).
- Maharashtra has the maximum length of surfaced roads in India.
- Major initiatives undertaken by the government are
  - Pradhan Mantri Bharat Jodo Yojana (Linking of major cities to National Highways).
  - Pradhan Mantri Gram Sadak Yojana (PMGSY).

Railways

- India has the second largest railway network in Asia and fourth largest in the world.
- The first railway line in India was opened in 1853 between Bombay to Thane. It covered a distance of 34 km.
- The first electric train in India was started in 1929 between Bombay to Poona. Its name was 'Deccan Queen'.
- The longest railway platform in India is Gorakhpur with a stretch of around 1.3 km.
- Konkan railways has the fastest track in India. It has a track length of 738 km from Mangalore to Roha running between 3 states.
- The **Darjeeling Himalayan** railway is given the nickname 'The Toy Train'.
- Vande Bharat Express is also known as Train 18. It is India's first fully made-in-India train. It is fastest train of India, which runs between Delhi to Varanasi.
- There is 18 Railway Zones in India.

Railway Zones and their Headquarters

Railway Zone	Headquarters
Central	Mumbai (CST)
Eastern	Kolkata
Northern	New Delhi
North-Eastern	Gorakhpur
North-East Frontier	Maligaon-Guwahati
Southern	Chennai
South Central	Secunderabad

Railway Zone	Headquarters
South-Eastern	Kolkata
Western	Mumbai (Churchgate)
East Coast	Bhubaneswar
East Central	Hajipur
North Central	Pyayagraj
North-Western	Jaipur
South-Western	Hubli
West Central	Jabalpur
South-East Central	Bilaspur
Kolkata Metro	Kolkata
Southern Coast Railway	Visakhapatnum

Metro in India

- Metro is a modern rapid transit transportation network.
- The first metro which started in India is Kolkata Metro in 1984. Delhi Metro was started in 2002 between Shahdara to Tees Hazari.
- Currently, Metro is operational in 10 Indian cities. These are Kolkata, Delhi, Bengaluru, Gurugram, Mumbai, Chennai, Jaipur, Kochi, Hyderabad and Lucknow.

Air Transport

- JRD Tata was the first person to take a solo flight from Mumbai to Karachi in 1931.
- In 1935, the 'Tata Air Lines' started its operation between Mumbai to Thiruvananthapuram and in 1937 between Mumbai to Delhi.
- In 1953, Indian Airliness and Air India came into existence.
- Vayudoot Limited started in 1981 as a private carries.
- In 2007, both Air India and Indian Airlines have been murged in NACIL.

Major International Airports of India

International Airport	City
Rajiv Gandhi International Airport	Hyderabad
Calicut International Airport	Calicut
Chhatrapati Shivaji International Airport	Mumbai
Kempegowda International Airport	Bengaluru
Goa International Airport	Goa
Netaji Subhash Chandra Bose International Airport	Kolkata
Thiruvananthapuram International Airport	Thiruvananthapuram
Lokpriya Gopinath Bordoloi International Airport	Guwahati
Sardar Vallabhbhai Patel International Airport	Ahmedabad
Indira Gandhi International Airport	Delhi
Chennai International Airport	Chennai
Shri Guru Ram Dass Jee International Airport	Amritsar
Cochin International Airport	Kochi
Srinagar International Airport	Srinagar
Lal Bahadur Shastri International Airport	Varanasi
Ch. Charan Singh International Airport	Lucknow
Kushinagar International Airport	Kushinagar
Devi Ahilya Bai Holker International Airport	Indore

Inland Waterways

There are six officially notified Inland National Waterways in India, *which are given below*

Waterways Length (km)

NW 1	Allahabad to Haldia on Ganges river	1620
NW 2	Sadia to Dhubri on Brahmaputra river	891
NW 3	Kollam to Kottapuram on Champakara Kanal	205
NW 4	Kakinada to Marakkanam along Godavari and Krishna river	1095
NW 5	Mangalgarhi to Paradip and Talcher to Dhamra along Mahanadi and Brahmani	623
NW 6	Lakhipur to Bhanga along Barak river	121

Ports

- India has about 185 ports including 13 major ports.
- Largest container port of India is Jawaharlal Nehru (Nhava Sheva) port in Mumbai.
- The largest natural port is in Visakhapatnam.
- Kandla port in Gujarat is renamed as Deen Dayal port. It is a tidal port.
- Mumbai port is the busiest port of India.

Highest, Largest, Longest in India
(The Geographical)

The longest river	The Ganga (2525 km)
The longest river of Southern India	Godavari
The longest canal	Indira Gandhi Canal or Rajasthan Canal (Rajasthan)
The longest dam	Hirakud dam (Odisha)
The longest sea beach	Marina beach (Chennai)
The highest lake	Tso Lkamo lake (Chalamu lake), Sikkim
The highest dam	Bhakhra Nangal dam on Sutlej river (Punjab)
The largest fresh lake	Wular lake (Jammu and Kashmir)
The largest saline water lake	Chilka lake (Odisha)
The largest artificial lake	Govind Sagar (Rihand dam)
The largest river island	Majuli, Brahmaputra river (Assam)
The highest waterfall	Kunchikal falls (Shimoga, Karnataka)
The longest river bridge	Bhupen Hazarika Bridge on Lohit River (9.15 km, Asom)
The longest sea bridge	Bandra-Worli Sea link
The state with longest coastline	Gujarat
The longest river without delta	Narmada
The longest railway platform	Gorakhpur
The longest road	Grand Trunk Road (Kolkata to Delhi)
Longest Rail cum Road Bridge	Bogibeel Bridge (Assam)
The highest road	Road at Urmingla (in East Ladahq sector)
The longest rail-road bridge	Bogibeel Bridge (Brahmaputra river, Assam)
The highest airport	Leh Airport (Ladakh)
The Largest desert	Thar desert (Rajasthan)
The largest delta	Sunderbans (West Bengal)

Environment and Ecology

Environment

Environment includes all external conditions, factors, matter and energy of living and non-living that affect any living organism or other specified system.

Ecology and Ecosystem

- **Ecology** is a science, in which study of organism is undertaken in relation to their environment. The term ecology was coined by Ernst Haeckel in 1869.
- **Ecosystem** is a set of biotic (Living beings) and abiotic (Non-living beings) components connected by the exchange of matter and energy.

Function of Ecosystem

- The main function of an ecosystem includes transfer of energy and nutrients into environment mainly through Food web and Food chain.
- **Food Chain** is the flow of energy from one organisms to another in a sequence of food transfer.
- **Food Web** is a network of food chain by which energy and nutrients are passed from one species of living organism to another.

Pollution

- Environmental pollution is the effect of undesirable changes in our surroundings that has harmful effects on plants, animals and human beings.
- **Primary Pollutant** is the one which directly enters into environment e.g. So_2, CFC, CO_2 etc.
- **Secondary Pollutant** does not enter directly into environment but form when pollutant react with other pollutant e.g. O_3, Peroxyacetyl Nitrate, etc.

- Pollution is mainly divided into Air pollution, Water pollution, Noise pollution, Land pollution and Radioactive pollution.

Diseases Caused by Pollutants

Disease	Pollutant
Silicosis	inhalation of silica
Asbestosis	exposure to asbestos
Emphysema	smoke
Yokkainchi asthmo	SO_2
Minamata	mercury
Itai-Itai	cadmium
Cancer	arsenic
blue body syndrome	nitrate

Biodiversity

- Biodiversity refers to the variety of life on the Earth surface. It includes plants and animals. The term was coined by E O Wilson in 1986.
- Biodiversity is divided into three level : Genetic diversity, Species diversity and Ecosystem diversity.
- There are 3 hotspots in India, namely Eastern Himalaya, Indo-Burma and Western Ghats.

World Network Biosphere Reserves in India

Reserves	State
Nilgiri	Tamil Nadu, Kerala, Karnataka
Gulf of Mannar	Tamil Nadu
Sundarbans	West Bengal
Nanda Devi	Uttarakhand
Nokrek	Meghalaya
Panchmarhi	Madhya Pradesh
Simipal	Odisha
Great Nikobar	Andman & Nikobar
Achanakmar-Amarkantak	Chhattisgarh, Madya Pradesh
Kangchendzonga	Sikkim
Agasthyamala Panna	Kerla, Tamilnadu, Madhya Pradesh

Important Sanctuaries and National Parks

Name of Sanctuary/Park	Location	Reserve For
Achanakmar Sanctuary	Chhattisgarh	Tiger, boar, cheetal, sambhar and bison
Bandhavgarh National Park	Madhya Pradesh	Cheetal, sambhar, chinkara and wild birds
Bandipur Sanctuary	Karnataka	Elephant, tiger, panther, sambhar, deer and birds
Banerghatta National Park	Karnataka	Elephant, cheetalm, deer
Chandraprabha Sanctuary	Uttar Pradesh	Gir lions, cheetal and sambhar
Corbett National Park	Uttarakhand	Tiger, leopard, elephant
Dachigam Sanctuary	Jammu and Kashmir	Kashmiri stag, Long tailed marmot, Himalayan serow
Dudhwa National Park	Uttar Pradesh	Tiger, panther, sambar, cheetal, nilgai and barking deer
Ghana Bird Sanctuary	Rajasthan	Water birds, black buck, cheetal and sambar
Gir Forest	Gujarat	India's biggest wildlife sanctuary famous for Gir lions
Gautam Buddha Sanctuary	Bihar	Tiger, leopard, sambhar, cheetal. and barking deer
Jaldapara Sanctuary	West Bengal	Rhinoceros, Elephant
Kaziranga National Park	Asom	One-horned rhinoceros, gaur, elephant
Kanchenjunga National Park	Sikkim	Snow leopard, musk deer and Himalayan boar
Nagarhole National Park	Karnataka	Panther, cheetal, sloth bear and four-horned antelope
Namdapha Sanctuary	Arunachal Pradesh	Elephant, panther, sambhar, tiger, cheetal, and king cobra
Panchmarhi Sanctuary	Madhya Pradesh	Tiger, leopard, wild bear, cheetal, sambhar reshus maccaque
Simlipal Sanctuary	Odisha	Tiger, panther, cheetal, nilgai and wild boar
Sundarban Tiger Reserve	West Bengal	Tiger, deer, wild boar, crocodile and Gangetic dolphin
Sonai Rupa Sanctuary	Asom	Elephant, sambhar, wild boar and one-homed rhinoceros
Tungabhadra Sanctuary	Karnataka	Tiger, panther, elephant, cheetal, sambhar and wild boar

Exam Pattern Questions

World Geography

1. A group of stars is known as
(a) Galaxy (b) Universe
(c) Satellite (d) Planet

2. In which Galaxy our solar system located?
(a) Andromeda (b) Milky Way
(c) Orion (d) Ursa Major

3. What does the study of Universe called?
(a) Cosmology (b) Astrophysics
(c) Cosmography (d) Geophysics

4. Which among the following is not a terrestrial planet?
(a) Mercury (b) Jupiter
(c) Venus (d) Earth

5. Among the following which planet takes maximum time for one revolution around the Sun?
(a) Earth (b) Jupiter (c) Mars (d) Venus

6. Which planet looks reddish in the night sky?
(a) Mercury (b) Mars
(c) Jupiter (d) Saturn

7. The hottest planet is
(a) Mercury (b) Venus
(c) Jupiter (d) Saturn

8. Name of the planet having largest number of natural satellites or Moons?
(a) Jupiter (b) Mars
(c) Saturn (d) Venus

9. Which planet is known as the Earth's twin?
(a) Venus (b) Mars
(c) Uranus (d) Neptune

10. The nearest planet to Sun is
(a) Venus (b) Earth
(c) Mars (d) Mercury

11. The biggest planet is
(a) Earth (b) Saturn
(c) Uranus (d) Jupiter

12. Farthest planet from Sun is .....
(a) Naptune (b) Uranus (c) Saturn (d) Mars

13. Which planet is known as evening star?
(a) Venus (b) Mars
(c) Uranus (d) Saturn

14. Nearest planet to Earth is .....
(a) Mars (b) Venus
(c) Mercury (d) Jupiter

15. Height of troposphere is .....
(a) 0 to 5 km (b) 0-18 km
(c) 0-25 (d) 0-30

16. Which layer of atmosphere contains the ozone layer
(a) Troposphere (b) Stratosphere
(c) Mesosphere (d) Exosphere

17. Troposphere contains ..... % of the gases in the atmosphere
(a) 60 (b) 65 (c) 70 (d) 75

18. Upper part of exosphere is called .....
(a) Magnetosphere (b) Stratosphere
(c) Mesosphere (d) None of these

19. This is the coldest region of the atmosphere.
(a) Troposphere (b) Mesosphere
(c) Thermosphere (d) Exosphere

20. Due to the presence of ions in this layer, radio waves are reflected back to the Earth.
(a) Troposphere (b) Stratosphere
(c) Mesosphere (d) None of these

21. Maximum height of Mesosphere is
(a) 18 km (b) 50 km (c) 80 km (d) 200 km

22. The first telescope was invented in 1908 in the
(a) USA (b) China
(c) India (d) Netherlands

23. The first successful human spaceflight was
(a) Hans 1 (b) Sputnik 1
(c) East 1 (d) Luna 2

24. The first artificial object to reach another celestial body was
(a) Hans 1 (b) Luna 1
(c) Luna 2 (d) East 1

25. The first Indian space programme was launched in
(a) 1947 (b) 1952 (c) 1955 (d) 1962

26. ISRO came into existence in .....
(a) 1958 (b) 1969 (c) 1974 (d) 1982

27. The first Indian Satellite Aryabhatta was launched from
(a) USA (b) USSR (c) UK (d) Japan

28. The first Indian Remote sensing satellite was launched in
(a) 1970 (b) 1975 (c) 1969 (d) 1988

29. Aryabhatta was launched in
(a) 1970 (b) 1965 (c) 1975 (d) 1985

30. The first communication satellite of India was
(a) MANGO (b) APPLE
(c) Vostok 1 (d) Satellite 1

31. Gaganyan Mission is the first indigenous Human Space Mission developed by
(a) HAL (b) EARN (c) ISRO (d) BARC

32. Which one of the following country had not send astronauts in space till now?
(a) US (b) Russia
(c) China (d) UK

33. The latitude which divides the Earth into Northern and Southern hemisphere is
(a) Tropic of Cancer (b) Prime Meridian
(c) Equator (d) Tropic of Capricorn

34. Which divides the world into different time zones?
(a) Latitudes (b) Longitudes
(c) Equinox (d) Solstice

35. On which date Vernal Equinox is observed?
(a) 21st March (b) 21st June
(c) 23rd September (d) 22nd December

36. Longest day on Northern hemisphere is observed on
(a) 22nd June (b) 21st June
(c) 24th June (d) 25th June

37. Which among the following eclipse occurs when the Earth comes between Sun and Moon?
(a) Solar eclipse (b) Lunar eclipse
(c) Both 'a' and 'b' (d) None of these

38. Granite is an example of
(a) Sedimentary rock (b) Metamorphic rock
(c) Plutonic rock (d) Igneous rock

39. Kohala is an example of
(a) Active volcano (b) Inactive volcano
(c) Extinct volcano (d) Intrusive volcano

40. Mount Etna is an example of
(a) Active volcano (b) Dormant volcano
(c) Extinct volcano (d) Intrusive volcano

41. What are cyclones called in Northern Australia?
(a) Hurricanes (b) Typhoon
(c) Cyclones (d) Willy Willies

42. Toranadoes is the name of cyclone of .....
(a) USA (b) Australia
(c) Philippines (d) Indian

43. Willy willies is the name of .....
(a) Cyclones (b) Canals
(c) River (d) Deserts

44. Egypt is also called Gift of ..... river.
(a) Amazon (b) Kiel
(c) Nile (d) Fujiyama

45. Largest river of the world is
(a) Nile (b) Amazon
(c) Niger (d) Kiel

46. Hunag Ho is also known as
(a) Green river (b) Blue river
(c) Yellow river (d) Red river

47. The country has been named after this river
(a) Niger (b) Mekog
(c) Nile (d) Huang Ho

48. Deepest river in the world is .....
(a) Nile (b) Amazon
(c) Yangtze (d) Huang Ho

49. Which of the following deserts found in Iran .....
(a) Barren Desert (b) Sahara
(c) Thar (d) Kalahari

50. Alaska Mountain ranges found in .....
(a) USA (b) Europe
(c) Australia (d) Asia

51. Which mountain range found in Europe?
(a) Andes (b) Alps
(c) Atlal (d) Western Ghat

52. Pustaz grasslands found in .....
(a) Eurasia (b) USA
(c) Australia (d) Hungary

53. Name of grasslands found in Brazil .....
(a) Campos (b) Veld
(c) Steppe (d) Downs

54. One of the largest Island of the world 'New Guinea' is located in
(a) Denmark (b) Indonesia
(c) Canada (d) Madagascar

55. The longest mountain range of the world 'Andes' is located in which continent?
(a) South America
(b) North America
(c) Europe
(d) Africa

Indian Geography

56. What is the rank of India in terms of Area in world?
(a) Seventh (b) Sixth (c) Eighth (d) Fourth

57. India covers ..... % of world area.
(a) 2.42 (b) 2.1 (c) 4.22 (d) 22.4

58. It ranks second in term world in terms of population
(a) China (b) USA (c) India (d) USSR

59. India is located in …… hemisphere.
(a) Northern (b) Northern and Eastern
(c) Eastern (d) Eastern and Southern

60. With which among the following countries India shares its longest international border?
(a) Pakistan (b) Nepal
(c) Bangladesh (d) China

61. The latitude which divides the country into almost two equal halves is
(a) Tropic of Cancer (b) Tropic of Capricorn
(c) Equator (d) Arctic Circle

62. From how many states of India 'Tropic of Cancer' passes?
(a) Seven (b) Six (c) Four (d) Eight

63. The Southernmost point of India is
(a) Indira Point (b) Indira Col
(c) Kanyakumari (d) Leh

64. Which Longitude is taken as the Standard Time Meridian of India?
(a) 82°30' East (b) 82° East
(c) 82°30' West (d) 81°30' East

65. Which of the following Indian state is situated on the border of Nepal?
(a) Himachal Pradesh (b) Arunachal Pradesh
(c) Sikkim (d) Assam

66. Which of the following Indian state is not situated on the border of Pakistan?
(a) Gujarat (b) Rajasthan
(c) Punjab (d) Himachal Pradesh

67. Which of the following Indian state is not situated on the border of Bhutan?
(a) Sikkim (b) Assam
(c) West Bengal (d) Tripura

68. Which of the following Indian state is not situated on the border of Bangladesh?
(a) Assam (b) Meghalaya
(c) Tripura (d) Sikkim

69. Which state shares common boundaries with maximum number of other states?
(a) Madhya Pradesh (b) West Bengal
(c) Uttar Pradesh (d) Andhra Pradesh

70. Which country shares its border with maximum number of states in India?
(a) Nepal (b) Pakistan
(c) Afghanistan (d) Bhutan

71. India is politically divided into
(a) 29 States 7 Union Territories
(b) 28 States 7 Union Territories
(c) 27 States 7 Union Territories
(d) 29 States 6 Union Territories

72. Which among the following is the highest peak of India?
(a) Mount K2 (b) Kanchenjunga
(c) Nanda Devi (d) Anaimudi

73. Which among the following is the highest peak of Uttarkhand?
(a) Kanchenjunga (b) Kangro
(c) Saramati (d) Nanda Devi

74. Which among the following is the highest peak of Nagaland?
(a) Sandakphu (b) Saramati
(c) Kangto (d) Nanda Devi

75. Sandakphu is the highest peak of
(a) Sikkim (b) Arunachal Pradesh
(c) Nagaland (d) West Bengal

76. Reo Purgyil is the highest peak of
(a) Himachal Pradesh (b) Arunachal Pradesh
(c) Uttarakhand (d) Manipur

77. Which among the following is not a Himalayan river?
(a) Indus (b) Ganga
(c) Brahmaputra (d) Mahanadi

78. The river Brahmaputra originates from
(a) Mansarovar lake
(b) Kailash range
(c) Nashik
(d) Gangotri glacier

79. Which among the following is West flowing river in Peninsular India?
(a) Mahanadi (b) Krishna
(c) Godavari (d) Narmada

80. The longest river of Peninsular India is
(a) Tapi (b) Mahanadi
(c) Godavari (d) Mahi

81. From which place Narmada river originates?
(a) Amarkantak (b) Aravalies
(c) Betul (d) Nashik

82. Tapi river falls into
(a) Arabian sea (b) Bay of Bengal
(c) Hemavati (d) Mand

83. Amarkantak is the source of
(a) Cauveri (b) Mahi (c) Narmada (d) Tapi

84. Amaravati is the tributaries of
(a) Mahi river (b) Narmada river
(c) Tapi river (d) Cauveri river

85. Which of the following is not a river?
(a) Luni (b) Mahi (c) Indus (d) Aravalies

86. Which among the following dam is located on Periyar river?
(a) Farakka (b) Hirakud (c) Ukai (d) Idukki

87. Which major dam is located on Betwa river?
(a) Tehri dam (b) Matatila
(c) Ukai (d) Indukki

88. Tehri Dam is located on
(a) Betwa (b) Krishna
(c) Bhagirathi (d) Tapi

89. India Gandhi Canal is located on
(a) Sutlej (b) Tapi (c) Damodar (d) Betwa

90. Kakrapar is located on ..... river.
(a) Tapti (b) Betwa (c) Sutlej (d) Ravi

91. Bhakra Nangal Dam is located on river……
(a) Sutlej (b) Damodar (c) Krishna (d) Ganga

92. Which major dam is located on Krishna river?
(a) Hirakud (b) Nagarjunasagar
(c) Idukki (d) Tehri

93. What per cent of land area of India is under forest and tree cover as per Indian State Forest Report 2017?
(a) 21.7% (b) 21.4% (c) 23.6% (d) 24.4%

94. Which state of India has the largest forest cover?
(a) Uttar Pradesh (b) Uttarakhand
(c) Madhya Pradesh (d) Chhattisgarh

95. With respect to total Geographical area, which state has the highest forest cover?
(a) Sikkim (b) Mizoram
(c) Uttar Pradesh (d) Nagaland

96. The largest producer of natural rubber is
(a) Tamil Nadu (b) Kerala
(c) Assam (d) Andhra Pradesh

97. In which state largest coal reserves of India are found?
(a) Chhattisgarh (b) Jharkhand
(c) Madhya Pradesh (d) Odisha

98. The longest National Highway of India is
(a) NH 7 (b) NH 44
(c) NH 74 (d) NH 47

99. Which two places are connected by NH 44?
(a) Varanasi to Kanyakumari
(b) Leh to Srinagar
(c) Srinagar to Kanyakumari
(d) Allahabad to Varanasi

100. Which among the following is the smallest National Highway in India?
(a) NH 44 (b) NH966B
(c) NH 8 (d) NH1

101. The transport which provides door to door connectivity is
(a) road transport (b) railways
(c) metro (d) water transport

102. The largest ongoing expressway in India is
(a) North-South and East-West Corridor
(b) East-West Corridor
(c) North-South Corridor
(d) None of the above

103. Which project connects four major metropolitan cities (Delhi, Mumbai, Chennai and Kolkata)?
(a) NS-EW Corridor
(b) Golden Quadrilateral
(c) Pradhan Mantri Bharat Jodo Yojana
(d) East-West Corridor

104. What is the position of Indian Railway in Asia?
(a) Second (b) Third
(c) Fouth (d) First

105. When was first railway line opened in India?
(a) 1851 (b) 1852 (c) 1853 (d) 1854

106. The first railway line was opened between
(a) Bombay and Thane (b) Pune and Bombay
(c) Goa and Pune (d) Delhi and Agra

107. The first electric train in India started was known by the name
(a) Deccan Queen (b) Deccan Odissi
(c) Shatabdi (d) Maharaja Express

108. Which among the following is the longest railway platform in India?
(a) Gorakhpur (b) Kolkata
(c) Khadakpur (d) New Delhi

109. What is the mascot of Indian Railway?
(a) Misha
(b) Bholu-The guard elephant
(c) Dragon
(d) Waldi

110. Where is the headquarter of Central Railway zone?
(a) Mumbai (b) Jaipur
(c) Kolkata (d) Lucknow

111. Hajipur is the headquarters of which Railway zone?
(a) South-Western (b) Western
(c) East-Central (d) Eastern

112. Which among the following is the busiest railway junction of India?
(a) New Delhi (b) Anand Vihar
(c) Mumbai Central (d) Kolkata

113. The longest train route in India connects
(a) Dibrugarh and Kanyakumari
(b) Srinagar and Chennai
(c) Gujarat and Silchar
(d) Kanyakumari and Bhopal

114. Name the fastest train in India.
(a) Bhopal Shatabdi Express (b) Vande-Bharat
(c) Shatabdi (d) Double Decker

115. Which among the following railway has the fastest track in India?
(a) Darjeeling Himalayan Railway
(b) Gatimaan Express
(c) Konkan Railways
(d) Maharaja Express

116. The first metro which started in India in 1984 is
(a) Delhi Metro (b) Mumbai Metro
(c) Kolkata Metro (d) Jaipur Metro

117. In which among the following year Delhi Metro started operating?
(a) 2001 (b) 1998
(c) 2005 (d) 2002

118. In 1937, the 'Tata Air Lines' started its operation between
(a) Mumbai and Delhi
(b) Mumbai and Goa
(c) Goa and Kanyakumari
(d) Mumbai and Thiruvannathapuram

119. Who was the first person to take a solo flight from Mumbai to Karachi in India?
(a) Dhirubhai Ambani (b) JRD Tata
(c) Laxmi Mittal (d) Naresh Goyal

120. Where is Chhatrapati Shivaji International Airport located?
(a) Mumbai (b) Kolkata
(c) Goa (d) Delhi

121. Sardar Vallabhbhai Patel International Airport is in
(a) Guwahati (b) Chennai
(c) Ahmedabad (d) Amritsar

122. How many officially notified Inland National Waterways are there in India?
(a) 120 (b) 85
(c) 135 (d) 111

123. National Waterway 1 runs between
(a) Allahabad to Haldia (b) Kollam to Kottapuram
(c) Lakhipur to Bhanga (d) Sadia to Dhubri

124. Which among the following is the longest container port of India?
(a) Vishakhapatnam Port (b) Mumbai Port
(c) Jawaharlal Nehru Port (d) Kandla Port

125. Name the port which has been renamed as Deen Dayal Port?
(a) Kandla port (b) Mumbai port
(c) Chennai port (d) Vishakhapatnam port

126. The 13th major port of India is
(a) Paradip (b) Enayam
(c) Port Blair (d) Cochin

127. Which is the largest natural port of India?
(a) Paradip (b) Tuticorin
(c) Port Blair (d) Vishakhapatnam

128. Which is the busiest port of India?
(a) Mumbai (b) Kandla
(c) Mangalore (d) Cochin

129. Largest volcano of the world is
(a) Etna (b) Fujiyama
(c) Mauna Loa (d) Krakatoa

130. Highest lake of the world is
(a) Caspian (b) Baikal (c) Titicaca (d) Superior

131. Largest lake of the world is
(a) Titicaca (b) Baikal
(c) Superior lake (d) Caspian

132. Largest country (in area) in the world is
(a) China (b) Russia
(c) USA (d) UK

133. Coldest place of the world is
(a) The great Barrier (b) Philipines
(c) Verkhoyansk (d) Andes Central

134. Longest Mountain Range Andes Central is located in
(a) UK (b) Nepal
(c) South America (d) Australia

135. The Great Barrier reef located in
(a) USA (b) Africa
(c) South America (d) Australia

136. Longest River of the world is
(a) Loa (b) Amazon
(c) Ob (d) Nile

137. Longest river of Southern India is
(a) Krishna (b) Godavari
(c) Cauveri (d) Mahi

138. Indira Gandhi Canal is known as
(a) Indian Canal (b) Rajasthan Canal
(c) State Canal (d) Uri Canal

139. The longest sea beach of India is Marina beach, located in
(a) Sikkim (b) Odisha (c) Gujarat (d) Chennai

140. The largest fresh lake of India is
(a) Chilka lake (b) Wular lake
(c) Govind sagar (d) None of the above

141. The largest artificial lake of India is
(a) Chilka lake (b) Rihand dam
(c) Wular lake (d) Baikal

142. Chilka lake of India is located in
(a) Rajasthan (b) Odisha
(c) Asom (d) Gujarat

143. The largest river island of India is located at
(a) Ganga (b) Krishna
(c) Brahmaputra (d) Narmada

144. The state of India with longest coastline
(a) Jammu and Kashmir (b) Odisha
(c) Chennai (d) Gujarat

145. The longest rail-road bridge Bogibeel bridge is located on which river
(a) Krishna (b) Brahmaputra
(c) Narmada (d) Ganga

146. The highest airport of India is
(a) Goa Airport
(b) IGI Airport
(c) Leh Airport
(d) Calicut International Airport

147. The longest river with of India without delta is
(a) Narmada (b) Ganga
(c) Brahmaputra (d) Krishna

148. Kunchikal falls situated in
(a) Karnataka (b) Assam
(c) Gujarat (d) Bihar

149. Bogibeel bridge is situated in
(a) Assam (b) Delhi
(c) Odisha (d) Sikkim

150. Which of the following lake found in India?
(a) Baikal (b) Titicaca
(c) Tso Lkamo (d) None of these

151. Bhupen Hazarikal bridge is the longest river bridge situated on
(a) Ganga river (b) Narmada river
(c) Lohit river (d) Lao river

Environment and Ecology

152. Who coined the term Ecology?
(a) E Haeckel (b) E Davis
(c) K Richard (d) R Johnsen

153. Ecosystem is the smalles unit of
(a) Ionosphere (b) Lithosphere
(c) Biosphere (d) Mesosphere

154. Each step of Food chain represents
(a) Food web (b) Sere
(c) Trophic level (d) Consumers

155. Which is a human made environment?
(a) Mountain (b) Sea
(c) Road (d) Lagoon

156. Which is an example of Terrestrial ecosystem?
(a) Tropical rain forest (b) River
(c) Streams (d) All of these

157. The most toxic ogranisms in any Ecosystem will be the
(a) Producers (b) Primary consumers
(c) Secondary consumers (d) Soils

158. Which gas is responsible for green house effect?
(a) Hydrogen (b) Carbon dioxide
(c) Neon (d) Sulphur dioxide

159. which fuel causes minimum air pollution?
(a) Coal (b) Hydrogen
(c) Diesel (d) Kerosene

160. Acid rain is cuased by
(a) Hydro carbon
(b) Carbon dioxide
(c) Carbon monoxide
(d) Nitrogen oxide and Sulphur dioxide

Answers

1 (a)	2 (b)	3 (a)	4 (b)	5 (b)	6 (b)	7 (b)	8 (a)	9 (a)	10 (d)
11 (d)	12 (a)	13 (a)	14 (b)	15 (b)	16 (a)	17 (d)	18 (a)	19 (b)	20 (d)
21 (c)	22 (d)	23 (c)	24 (c)	25 (d)	26 (b)	27 (b)	28 (d)	29 (c)	30 (b)
31 (c)	32 (d)	33 (c)	34 (b)	35 (a)	36 (b)	37 (b)	38 (d)	39 (c)	40 (a)
41 (d)	42 (a)	43 (d)	44 (c)	45 (b)	46 (c)	47 (a)	48 (c)	49 (a)	50 (a)
51 (b)	52 (d)	53 (a)	54 (b)	55 (a)	56 (a)	57 (a)	58 (c)	59 (b)	60 (c)
61 (a)	62 (d)	63 (a)	64 (a)	65 (c)	66 (d)	67 (d)	68 (d)	69 (c)	70 (a)
71 (a)	72 (a)	73 (d)	74 (b)	75 (d)	76 (a)	77 (d)	78 (b)	79 (d)	80 (c)
81 (a)	82 (a)	83 (c)	84 (d)	85 (d)	86 (d)	87 (b)	88 (c)	89 (a)	90 (a)
91 (a)	92 (b)	93 (d)	94 (c)	95 (b)	96 (b)	97 (b)	98 (b)	99 (c)	100 (b)
101 (a)	102 (a)	103 (b)	104 (a)	105 (c)	106 (a)	107 (a)	108 (a)	109 (b)	110 (a)
111 (c)	112 (c)	113 (a)	114 (b)	115 (c)	116 (c)	117 (d)	118 (a)	119 (b)	120 (a)
121 (c)	122 (d)	123 (a)	124 (c)	125 (a)	126 (b)	127 (d)	128 (a)	129 (c)	130 (c)
131 (c)	132 (b)	133 (c)	134 (c)	135 (d)	136 (d)	137 (b)	138 (b)	139 (d)	140 (b)
141 (b)	142 (b)	143 (c)	144 (d)	145 (d)	146 (c)	147 (a)	148 (a)	149 (a)	150 (c)
151 (c)	152 (a)	153 (c)	154 (c)	155 (c)	156 (a)	157 (c)	158 (b)	159 (b)	160 (d)

Chapter 03 Constitution and Political System in India

Constitution Making

- The idea to have a Constitution was given by **MN Roy** (A pioneer of Communist Movement in India) in 1934.
- The Constitution was framed by the **Constituent Assembly** of India, set-up on 16th May, 1946 in accordance with the Cabinet Mission Plan.
- The first meeting of Constituent Assembly was held on 9th September, 1946. Under the chairmanship of Sachchidananda Sinha.
- **Dr Rajendra Prasad** and HC Mukherjee were elected as the President and Vice-President respectively on 11th December, 1946.
- BN Rau was appointed as the Constitutional Advisor.
- The Chairman of the Drafting Committee was **Dr BR Ambedkar**, also known as the Father of the Indian Constitution.
- The Constituent Assembly took **2 years, 11 months** and **18 days** to complete the Constitution.
- The Constitution, is adopted on 26th November, 1949, contained a Preamble, 395 Articles divided into 22 Parts and 8 Schedules (Presently 12 Schedules).
- The Constitution came into force on 26th January, 1950, known as Republic Day of India.

Sources of the Indian Constitution

UK	▪ Rule of Law, Cabinet System, Prerogative Writs, Parliamentary Government, Bicameral Parliament, CAG Office, Single Citizenship, Law making Procedures,
USA	▪ Written Constitution, Vice-President as the Ex-officio Chairman of Upper House, Fundamental Rights, Supreme Court, Provision of States, Independence of Judiciary and Judicial Review, Preamble
Erstwhile USSR	▪ Fundamental Duties
Australia	▪ Concurrent List, Joint sitting in the Preamble
Japan	▪ Procedure established by law
Germany	▪ Suspension of Fundamental Rights during the Emergency
Canada	▪ Scheme of federation with a strong Centre, Distribution of powers between the Centre and the States and placing Residuary Powers with the Centre
Ireland	▪ Concept of Directive Principles of State Policy, Method of election of the President
South Africa	▪ Procedure for amendment of the Constitution and election of member of Rajya Sabha
France	▪ Republic and the ideals of liberty, equality and fraternity in the preamble

List of Schedules

First Schedule	Name of States and UTs and their Territorial Extent
Second Schedule	Salaries and emoluments of President, Governor, Chief Judges and Auditor General
Third Schedule	Forms of oath and affirmation of Members of Legislatures, Ministers, Judges and Auditor General
Fourth Schedule	Allocation of seats in the Rajya Sabha
Fifth Schedule	Administration and control of Scheduled Areas and Scheduled Tribes
Sixth Schedule	Administration of Tribal Areas in the state of Assam, Meghalaya, Tripura and Mizoram

Seventh Schedule	Distribution of power between the Union and the State Government (Union List, State List and Concurrent List)
Eighth Schedule	Languages recognised by Constitution
Ninth Schedule	Validation of certain Acts and Regulations
Tenth Schedule	Anti-Defection Law
Eleventh Schedule	Panchayats (Rural Local Government)
Twelfth Schedule	Municipalities (Urban Local Government)

Fundamental Rights

- The Fundamental Rights are provided in part III (Articles 12-35) of the Indian Constitution.
- Originally, there were seven, Fundamental rights but after depletion of right to property, their number reduced to six.

  The six Fundamental Rights are given as follows

  1. Right to equality (Articles 14-18)
  2. Right to liberty (Articles 19-22)
  3. Right against exploitation (Articles 23-24)
  4. Right to freedom of religion (Articles 25-28)
  5. Cultural and educational rights (Articles 29-30)
  6. Right to constitutional remedies (Article 32)

Fundamental Duties

- There are 11 Fundamental duties (Earlier 10 fundamental duties) in our Indian Constitution, which are incorporated in Article 51A in Part IVA of Indian Constitution.
- These were included on the recommendations of Swarna Singh Committee (42nd Amendment Act) in 1976.

Parliament

The Indian Parliament consist of Lok Sabha, Rajya Sabha and President (Article 79).

The Constitution of India has provided for the Parliamentary form of government.

Rajya Sabha (Article 80)

- It is the Upper House of the Parliament.
- Its maximum strength is 250, out of which 12 members are nominated by President from the fields of science, art, literature and social service.
- Its members are indirectly elected by state legislatures.
- 1/3rd of its members retire every second year (their tenure is of 6 years).
- It is a permanent body and is not subject to dissolution.
- Chairman is the presiding officer of Rajya Sabha. Venkaiah Naidu is the current Vice-President of India and chairman of Rajya Sabha.

Lok Sabha (Article 81)

- It is the Lower House of the Parliament.
- Its maximum strength is 552, of which 530 represents States, 20 represents Union Territories and 2 are nominated by President from Anglo Indian community.
- It is not a permanent body and is subject to dissolution.
- Members hold the office for the period of 5 year.

Qualifications

For Members of the Parliament Article 84 provides for the eligibility for membership of the Parliament.

The conditions are

(a) citizen of India;

(b) atleast 25 years of age for the Lok Sabha and 30 years of age for the Rajya Sabha; and

(c) possess such other qualifications as may be prescribed by the Parliament.

President

- He is the head of the Union Executive and the first citizen of India.
- President of India is the executive head of Union Government and Supreme Commander of the Armed forces.
- The President is elected indirectly through electoral college consisting of the elected members of both Houses of Parliament and that of state legislative assemblies.
- The oath to the office of President is administered by Chief Justice of India.

Qualifications

- Must be a citizen of India. Have completed the age of 35 years.
- Be qualified for election as a member of Lok Sabha.

- Must not hold any office of profit.
- President can resign from his office by addressing his resignation letter to the Vice-President.
- He can be removed through the process of impeachment on the ground of violation of the Constitution.
- Vice-President acts as a President in case of latter's absence.

Presidents of India

Name	Years
Dr Rajendra Prasad	1950-62
Dr S Radhakrishnan	1962-67
Dr Zakir Hussain	967-69
VV Giri	969
Justice M Hidayat-ul-lah	1969
VV Giri	1969-74
F Ali Ahmed	1974-77
BD Jatti	1977
N Sanjeeva Reddy	1977-82
Giani Zail Singh	1982-87
R Venkataraman	1982-92
Dr SD Sharma	1992-97
KR Narayanan	1997-02
Dr APJ Abdul Kalam	2002-07
Mrs Pratibha Patil	2007-12
Pranab Mukherjee	2012-17
Ramnath Kovind	2017 till now

Prime Minister

- The Prime Minister elected by Lok Sabha. He is the leader of Lok Sabha.
- As per Article 75 of the Indian Constitution, the Prime Minister shall be appointed by President.
- The term of the Prime Minister's office is not fixed.
- He remain in office during the pleasure of the President.
- He is administered Oath of the office by President of India.

Prime Ministers of India

Name	Years
Pandit Jawaharlal Nehru	1947-1964
Gulzarilal Nanda	1964
Lal Bahadur Shastri	1964-66
Gulzarilal Nanda	1966
Indira Gandhi	1966-77
Morarji Desai	1977-79
Charan Singh	1979-80
Indira Gandhi	1980-84
Rajiv Gandhi	1984-89
VP Singh	1989-90
Chandra Shekhar	1990-91
PV Narsimha Rao	1991-96
Atal Bihari Vajpayee	1996
HD Deve Gowda	1996-97
IK Gujral	1997-98
Atal Bihari Vajpayee	1998-99
Atal Bihari Vajpayee	1999-04
Dr Manmohan Singh	2004-14
Narendra Modi	2014- Till Date

Judicial System

Supreme Court of India

- The Supreme Court (SC) stands at the apex of 'The Judicial System of India'.
- Article 124 of the Constitution, deals with the establishment of Supreme Court.
- Under Article 130, the Constitution declares Delhi as the seat of the Supreme Court.
- At present, the Supreme Court consists of 34 judges (including Chief Justice of India).
- Chief Justice of India (CJI) is appointed by the President and other judges of SC are appointed by President after consultation with CJI. Judges holds the office until he attains the age of 6 years.

Qualifications of the Judges

- He should be a citizen of India.
- Must have been a judge of HC for 5 years; or

- Must have been an advocate of a HC for 10 years; or should be distinguished jurist.
- Oath to the judges of Supreme Court is administered by President or some person appointed by him for this purpose.

High Court

- The Constitution of India provides a High Court for each state, but Parliament can establish a common High Court for two or more or a state and a Union Territory. There are 25 High Courts in India this time.
- The judges of the High Court are appointed by the President (Article 217).

Qualification of Judges

- He should be a citizen of India. He should have held judicial office in the Territory of India for 10 years; or
- He should have been an advocate of a High Court (or High Courts in succession) for 10 years.
- Governor of a state administers the oath of the office to the judges of High Court.
- A judge of HC holds the office until he attains the age of 62 years.

Local Self Government

Panchayats
[73rd Amendment Act, 1992]

- Panchayats are local self government at rural level.
- Part IX of the Indian Constitution provides for three tier system of Panchayats, namely :
  (i) Gram Panchayat (village level)
  (ii) Panchayat Samiti (intermediate level)
  (iii) Zila Parishad (district level)
- All the seats in Panchayats are filled by direct elections and the electorate is called 'Gram Sabha'.
- State Election Commission looks after the elections to the Panchayats.
- Rajasthan is the first state in India to implement Panchayati Raj.

Municipalities
[74th Amendment Act]

- Part IXA provides for local self government in urban areas.
- It deals with the following levels of local self governments.
- Nagar Panchayat (for transformed area from rural to urban).
- Municipal Council (for smaller urban area).
- Municipal Corporation (for larger urban area).
- Provisions like reserved seats, age eligibility, functions are similar to that of Panchayats.

Some Important Articles

- **Article 315** deals with public service Commission for the Union and for the state.
- **Article 324 to 326** of Indian Constitution deals with election commission and the process of elections in India.
- **Article 352 to Article 360** is deals with emergency.
- **Article 360** is deals with financial emergency.
- **Article 365** is related with presidential rule in States.
- **Article 368** of the Constitution related with its amendment process in Constitution of India.

National Symbols of India

National Flag

- Also called 'Tiranga', horizontal tricolour with equally sized. There colours are-deep saffron, white and green.
- In the centre of National Flag is a navy blue wheel with 24 spokes known as Ashoka Chakra.
- It was designed by Pingli Venkayya adopted on 22nd July, 1947.

National Emblem

- Lion capital of Ashoka at Sarnath was adopted as the National Emblem of India on 24th January, 1950.
- Devanagari Script-'Satyameva Jayate', a quote taken from Mundaka Upanishad inscribed below the abacus of Lion capital.

National Calendar

- Saka Calendar was introduced by the Calendar committee in 1957.
- It way officially started on 22nd March, 1957.

National Anthem

- 'Jana Gana Mana' was written by Rabindranath Tagore and officially adopted by Constituent Assembly as the Indian National Anthem on 24th January, 1950.

Other Symbols

National Flower	**Lotus**
National Tree	Banyan
National Animal	Royal Bengal Tiger
National Aquatic Animal	Ganges River dolphin
National Bird	Indian peacock

Exam Pattern Questions

1. The idea to have a Constitution was given by
(a) Rajendra Prasad (b) M N Roy
(c) Dr BR Ambedkar (d) H C Mukherjee

2. The Constitution was framed by the Constituent Assembly of India, set up on
(a) 16th May, 1946 (b) 20th August, 1950
(c) 28th August, 1950 (d) 30th December, 1952

3. Who is known as the father of the Indian Constitution?
(a) Dr B R Ambedkar (b) H C Mukherjee
(c) Dr Rajendra Prasad (d) Sardar Patel

4. The Constituent Assembly took 2 years, 11 months and …… days to complete the Constitution.
(a) 12 (b) 16
(c) 18 (d) 22

5. The Constitution is adopted in India on 26th November, ……
(a) 1946 (b) 1947
(c) 1948 (d) 1949

6. National Flag was designed by
(a) H C Mukherjee (b) Dr B R Ambedkar
(c) Pingali Venkayya (d) Dr John Mathai

7. How many articles and schedules were present in the original Constitution of India?
(a) 395 and 10 (b) 395 and 8
(c) 404 and 10 (d) 404 and 8

8. The concept of single citizenship has been adopted from the Constitution of
(a) Britain (UK) (b) America
(c) Canada (d) USSR

9. Which of the following features of Indian Constitution has been borrowed from American Constitution?
(a) Concurrent List (b) Fundamental Duties
(c) Fundamental Rights (d) Directive Principles

10. The Constitution of India borrowed the procedure of Constitutional Amendment from the Constitution of
(a) South Africa (b) France
(c) Ireland (d) Canada

11. Which of the following terms was not inserted into the preambly by 42nd Amendment Act of 1976?
(a) Socialist (b) Secular
(c) Integrity (d) Fraternity

12. Who said that the preamble is an 'identity' card of our Constitution?
(a) KM Munshi (b) NA Palkhivala
(c) DD Basu (d) Ernest Barker

13. The Indian Constitution has borrowed the idea of preamble from the Constitution of
(a) France (b) Weimar Germany
(c) USA (d) Australia

14. Which of the following was originally a Fundamental Right but now its only a legal right?
(a) Right to property
(b) Right to vote
(c) Right to contest election
(d) None of the above

15. The Fundamental Rights are enshrined in which part of the Indian Constitution?
(a) Part II (b) Part III
(c) Part IV (d) Part IVA

16. Under which articles of the Constitution are the cultural and educational rights granted?
(a) Article 29 and 30 (b) Article 25 and 26
(c) Article 31 and 32 (d) Article 23 and 24

17. Right to Constitutional Remedies is a
(a) Fundamental Right
(b) Legal Right only
(c) Constitutional Right only
(d) Natural Right

18. Untouchability is abolished under which article of the Constitution?
(a) Article 17 (b) Article 18
(c) Article 14 (d) Article 15

19. The power to issue writs by the Supreme Court has been envisaged under which article?
(a) Article 226 (b) Article 25
(c) Article 32 (d) Article 14

20. The fundamental duties were incorporated in the Constitution on the recommendations of which committee?
(a) Swarna Singh Committee
(b) Shah Committee
(c) Ashok Mehta Committee
(d) None of the above

21. Which of the following is not a part of Indian Parliament?
(a) Lok Sabha (b) Rajya Sabha
(c) President of India (d) Making of Pakistan

22. Who acts as the ex-officio chairman of Rajya Sabha?
(a) President (b) Vice-President
(c) Leader of Opposition (d) Seniormost Member

23. It is a permanent body and is not subject to dissolution
(a) Rajya Sabha (b) Lok Sabha
(c) Both (a) and (b) (d) None of these

24. What is the term for a member of Rajya Sabha?
(a) 5 years (b) 4 years
(c) 2 years (d) 6 years

25. What is the maximum strength of Rajya Sabha in India?
(a) 200 (b) 205 (c) 502 (d) 250

26. How many members are nominated to Lok Sabha by the President from Anglo-Indian Community?
(a) 1 (b) 2 (c) 3 (d) 4

27. What is the maximum strength of the Lower House of Indian Parliament?
(a) 530 (b) 545 (c) 550 (d) 552

28. What is minimum age required to contest in elections to the Lok Sabha?
(a) 25 (b) 30 (c) 35 (d) 40

29. What can be the maximum gap between two consecutive sessions of Parliament?
(a) 3 months (b) 6 months
(c) 9 months (d) 12 months

30. Who has the final authority to decide whether a bill is a money bill or not?
(a) Prime Minister (b) President
(c) Finance Minister (d) Speaker of Lok Sabha

31. Which among the following are not included in the electoral college for electing the President of India?
(a) Elected members of Rajya Sabha
(b) Elected members of Lok Sabha
(c) Elected members of state legislative assemblies
(d) Elected members of state legislative councils

32. If the President wants to resign from office, he may do so by writing to the
(a) Prime Minister
(b) Speaker of Lok Sabha
(c) Vice-President
(d) Chief Justice of India

33. Which emergency has never been operated in India?
(a) National Emergency
(b) Constitutional Emergency
(c) Financial Emergency
(d) None of the above

34. Who is the only President of India to be elected twice?
(a) S Radhakrishanan (b) KR Narayana
(c) Rajendra Prasad (d) R Venkataraman

35. What is minimum age for President of India?
(a) 25 (b) 30 (c) 35 (d) 45

36. The oath to the office of President is administered by
(a) Vice-President of India
(b) Chief Justice of India
(c) Chairman of Lok Sabha
(d) Chairman of Rajya Sabha

37. Who is the Supreme Commander of the Armed Forces?
(a) Chief Justice of Supreme Court
(b) Speaker of Lok Sabha
(c) President of India
(d) None of the above

38. Who was the first Vice-President in India?
(a) Dr S Radhakrishnan (b) Vv Giri
(c) BD Jatti (d) Dr SD Sharma

39. Who was India's first Vice-President to die in office?
(a) VV Giri
(b) Krishan Kant
(c) Zakir Hussain
(d) Bhairon Singh Shekhawat

40. Under which article of Indian Constitution, the Prime Minister is appointed by the President?
(a) Article 73 (b) Article 74
(c) Article 75 (d) Article 76

41. The Prime Minister holds office during the pleasure of the
(a) Chief Justice of India (b) Lok Sabha
(c) President (d) Vice-President

42. Who distributes portfolio among the ministers of Union Cabinet?
(a) Cabinet Secretary (b) Lok Sabha Speaker
(c) Prime Minister (d) Vice-President

43. Who was the first acting Prime Minister of India?
(a) Lal Bahadur Shastri (b) Gulzari Lal Nanda
(c) IK Gujral (d) Charan Singh

44. Who was the first Prime Minister of India to born after Independence?
(a) Atal Bihari Vajpayee (b) Rajiv Gandhi
(c) Manmohan Singh (d) Narendra Modi

45. Which article of Indian Constitution deals with the establishment of Supreme Court?
(a) Article 121 (b) Article 124
(c) Article 127 (d) Article 130

46. The power to increase the number of judges in the Supreme Court lies with whom?
(a) President of India
(b) Chief Justice of India
(c) Union Ministry of Law
(d) The Parliament

47. A judge of the Supreme Court of India holds office until be attains the age of
(a) 58 years (b) 60 years (c) 62 years (d) 65 years

48. Which of the following despotes is covered under the original Jurisdiction of Supreme Court?
(a) Relating to civil matters
(b) Relating to criminal cases
(c) Between two states of the Indian Union
(d) Between two citizens of India

49. The total number of High Courts in India at present is
(a) 21 (b) 24 (c) 25 (d) 26

50. Who administers the oath of office to a High Court Judge?
(a) President
(b) Governor
(c) Chief Justice of India
(d) Chief Justice of that High Court

51. Who decides the number of judges in a High Court?
(a) State Government (b) President
(c) Governor of State (d) Parliament

52. To be appointed as judge of a High Court, a person should have been advocate of a High Court for
(a) 5 years (b) 10 years (c) 15 years (d) 20 years

53. The Union Territory of Puducherry falls under the jurisdiction of which state High Court?
(a) Kerala (b) Karnataka
(c) Tamil Nadu (d) Andhra Pradesh

54. In which year, were the High Courts at Bombay, Calcutta and Madras established?
(a) 1856 (b) 1860 (c) 1862 (d) 1866

55. Which Constitutional Amendment act provided Constitutional status to the Panchayati Raj Institutions?
(a) 69th Amendment (b) 73rd Amendment
(c) 74th Amendment (d) 92nd Amendment

56. Panchayats are local …… government to rural level.
(a) State (b) Semi
(c) Self (d) None of these

57. The Indian Constitution provides for …… tier system of Panchayats.
(a) 2 (b) 3 (c) 4 (d) 5

58. Which one is not related to Municipalities?
(a) Municipal Council (b) Municipal Corporation
(c) Zila Parishad (d) Nagar Panchayat

59. Which part of the Constitution of India is entitled 'The Panchayats'?
(a) Part IXA (b) Part IX
(c) Part XIV (d) Part XIV A

60. Which was the first state to implement Panchayati Raj System in India?
(a) Maharashtra (b) Rajasthan
(c) Andhra Pradesh (d) Tamil Nadu

61. What is the minimum age required to contest in elections to the Panchayats?
(a) 18 years (b) 21 years
(c) 25 years (d) 30 years

62. Part IXA of the Constitution of India contains provisions related to
(a) Panchayats (b) Municipalities
(c) Cooperative Societies (d) Tribunals

63. Schedule that deals with official languages of India
(a) 9th (b) 11th
(c) 8th (d) None of these

64. How many seat(s) is/are reserved for women and SC/STs at all levels of Panchyats?
(a) 50% seats (b) 25% seats
(c) $\frac{1}{3}$ rd seats (d) $\frac{3}{4}$th seats

65. 74th Amendment Act is related to
(a) Judicial review (b) Panchayats
(c) Muncipalities (d) State commission

66. Which year is related to 73rd Amendment Act of Indian Constitution?
(a) 1962 (b) 1972 (c) 1982 (d) 1992

67. Which of the following is not a local self government?
(a) Panchayats (b) Municipalities
(c) Both (a) and (b) (d) Judicial

68. Municipal council is related to
(a) Luger urban area (b) village area
(c) rural area (d) smaller urban area

69. Which of the following is related for transformed area from rural to urban?
(a) Nagar Panchayat
(b) Municipal Council
(c) Municipal Corporation
(d) All of the above

70. What is the minimum of required to contest in elections to the panchayats?
(a) 16 (b) 17 (c) 20 (d) 21

71. When was the National Flag adopted?
(a) 22nd July, 1947 (b) 24th January, 1950
(c) 26th January, 1950 (d) 22nd March, 1957

72. When was National Calendar adopted?
(a) 22nd July, 1947 (b) 26th January, 1950
(c) 26th April, 1957 (d) 22th March, 1957

73. Who composed the song Vande Mataram?
(a) Auribindo Ghosh
(b) Bankim Chandra Chatterji
(c) Rabindranath Tagore
(d) Satyajit Ray

74. Which is the National Aquatic Animal of India?
(a) Gangetic Dolphine (b) Turtle
(c) Black Cobra (d) None of these

75. What is the name of National calendar of India?
(a) Vikrama Calendar (b) Hizri Calendar
(c) Saka Calendar (d) None of these

Answers

1 (b)	2 (a)	3 (a)	4 (c)	5 (d)	6 (c)	7 (b)	8 (a)	9 (c)	10 (a)
11 (d)	12 (b)	13 (c)	14 (a)	15 (b)	16 (a)	17 (a)	18 (a)	19 (c)	20 (a)
21 (d)	22 (b)	23 (a)	24 (d)	25 (d)	26 (b)	27 (d)	28 (a)	29 (b)	30 (d)
31 (d)	32 (c)	33 (c)	34 (c)	35 (c)	36 (b)	37 (c)	38 (a)	39 (b)	40 (c)
41 (c)	42 (c)	43 (b)	44 (d)	45 (b)	46 (d)	47 (d)	48 (c)	49 (c)	50 (b)
51 (b)	52 (b)	53 (c)	54 (c)	55 (b)	56 (c)	57 (b)	58 (c)	59 (b)	60 (b)
61 (b)	62 (b)	63 (c)	64 (c)	65 (c)	66 (d)	67 (d)	68 (d)	69 (a)	70 (d)
71 (a)	72 (d)	73 (b)	74 (a)	75 (c)					

Chapter 04 General Knowledge

First in World

The first person to reach Mount Everest	Sherpa Tenzing
The first country to issue paper currency	China
The first country to prepare a Constitution	USA
The first country to send man to the Moon	USA
The first person to land on the Moon	Neil Armstrong
The first person to reach in space	Yuri Gagarin (Russia)
The first shuttle to go in space	Columbia
The first spacecraft to reach on Mars	Viking-I
The first woman Prime Minister of a country	S. Bandarnaike (Sri Lanka)
The first man to compile Encyclopedia	Aspheosis (Athens)
The first woman to climb Mount Everest	Mrs. Junko Tabei (Japan)
The first woman cosmonaut of the world	Velentina Tereshkova (Russia)
The first woman Chairperson of the UN General Assembly	Vijaya Lakshmi Pandit

First in India (Male)

The first President of Republic of India	Dr. Rajendra Prasad
The first Prime Minister of free India	Pt. Jawaharlal Nehru
The first Indian to win Nobel Prize	Rabindranath Tagore
The first President of Indian National Congress	W.C. Banerjee
The first British Governor General of India	Warren Hastings
The first British Viceroy of India	Lord Canning
The first Governor General of free India	Lord Mountbatten
The first and the last Indian to be Governor General of free India	C. Rajgopalachari
The first Indian to join the ICS	Satyendra Nath Tagore
India's first man in space	Rakesh Sharma
The first Indian Commander-in-Chief of India	General Cariappa
The President of India who died while in office	Dr. Zakir Hussain
The first Field Marshal of India	S.H.F. Manekshaw
The first Indian Air Chief Marshal	S. Mukherjee
The first Indian Naval Chief	Vice Admiral R.D. Katari
The first judge of International Court of Justice	Dr. Nagendra Singh
The first Speaker of the Lok Sabha	GV Mavalankar
The first Vice-President of India	Dr. Radhakrishnan
First Atomic Reactor	Apsara
The first person to receive Paramveer Chakra	Major Somnath Sharma
The first Chief Election Commissioner	Sukumar Sen
The first person to receive Magsaysay Award	Acharya Vinoba Bhave

The first foreigner to receive Bharat Ratna	Khan Abdul Ghaffar Khan
The first Chief Justice of Supreme Court	Justice Hiralal J. Kania

First in India (Female)

The first woman Governor of a State in free India	Sarojini Naidu
The first woman Prime Minister	Indira Gandhi
The first woman to climb Mount Everest	Bachhendri Pal
The first woman to climb Mount Everest twice	Santosh Yadav
The first woman President of Indian National Congress	Annie Besant
The first woman Chief Justice of High Court	Leela Seth
The first woman pilot in Indian Air Force	Harita Kaur Dayal
The first lady to become Miss World	Reita Faria
The first woman Judge in Supreme Court	Fatima Bibi
The first woman IPS Officer	Kiran Bedi
The first woman to cross English channel	Aarti Saha
First female fighter pilot in Indian Navy	Shivangi Singh
First female excavation engineer in India	Shivani Meena

Important Date/Days

9th January	Pravasi Bhartiya Diwas
12th January	National Youth Day (Birthday of Swami Vivekanand)
15th January	Army Day
24th January	Rashtriya Balika (Girl Child) Day
30th January	Martyr's Day (Mahatma Gandhi's Martyrdom Day)
28th February	National Science Day
3rd March	National Defence Day, World Wildlife Day
8th March	International Women's Day
22nd March	World Water Day
7th April	World Health Day
22nd April	World Earth Day
1st May	International Labour Day
31st May	World Anti-Tobacco Day
21st June	World Yoga Day
29th July	International Tiger Day
26th July	Kargil Victory Day
15th August	Independence Day
20th August	Sadbhavana Diwas
29th August	National Sports Day
5th September	Teacher's Day
14th September	Hindi Divas
27th September	World Tourism Day
2nd October	Gandhi Jayanti
8th October	Indian Air Force Day
14th November	Children Day
1st December	World AIDS Day
7th December	Armed Forces Flag Day
10th December	Human Right Day
16th December	Vijay Diwas
23rd December	Kisan Diwas
25th December	Good Governance Day

Important Countries with Capitals and Currencies

Country	Capital	Currency
Afghanistan	Kabul	Afghani
Algeria	Algiers	Algerian Dinar
Angola	Luanda	New Kwanza
Argentina	Buenos Aires	Peso
Australia	Canberra	Australian Dollar
Austria	Vienna	Euro
Bangladesh	Dhaka	Taka
Belgium	Brussels	Euro
Bhutan	Thimphu	Ngultrum
Bostwana	Gaborone	Pula
Brazil	Brasilia	Brazilian Real
Cambodia	Phnom-Penh	Riel
Canada	Ottawa	Canadian Dollar
Chile	Santiago	Peso
China	Beijing	Yuan, Renminbi
Colombia	Bogota	Peso
Denmark	Copenhagen	Krone
Egypt	Cairo	Egyption Pound

Country	Capital	Currency
Ethiopia	Adis Ababa	Birr
Finland	Helsinki	Euro (Formerly Morka)
France	Paris	Euro (Formerly French Franc)
Georgia	Tbilisi	Lari
Germany	Berlin	Euro
Greece	Athens	Euro
Iceland	Reykjavik	Krona
India	New Delhi	Rupee
Indonesia	Jakarta	Rupiah
Iran	Tehran	Toman
Iraq	Baghdad	Dinar
Israel	Jerusalem	Israeli New Shekel
Italy	Rome	Euro
Jamaica	Kingston	Jamaican dollar
Japan	Tokyo	Yen
Kazakhstan	Astana	Tenge
Kenya	Nairobi	Shilling
Kuwait	Kuwait City	Kuwait Dinar
Latvia	Riga	Euro
Liberia	Monrovia	Liberian Dollar
Libya	Tripoli	Libyan Dinar
Mauritius	Port Louis	Rupee
Mongolia	Ulaanbaatar	Togrog
Morocco	Rabat	Dirham
Mozambique	Maputo	Metical
Myanmar	Naypyidaw	Kyat
Namibia	Windhoek	Namibian Dollar
Nepal	Kathmandu	Rupee
Netherlands	Amsterdam	Euro
Nigeria	Abuja	Naira
North Korea	Pyongyang	Won (WPW)
Norway	Oslo	Krone
Pakistan	Islamabad	Rupee
Philippines	Manila	Peso
Poland	Warsaw	Zloty
Portugal	Lisbon	Euro
Qatar	Doha	Riyal
Russia	Moscow	Ruble
Saudi Arabia	Riyadh	Riyal
Singapore	Singapore	Dollar
Somalia	Mogadishu	Somali Shilling
South Africa	Pretoria/Cape town/Bloemfontein	South African Rand
South Korea	Seoul	Won (KRW)
South Sudan	Juba	Sudanese Pound
Spain	Madrid	Euro
Sri Lanka	Colombo/Sri Jayawadenepura Kotte	Rupee
Sudan	Khartoum	Pound
Sweden	Stockholm	Krona
Switzerland	Bern	Swiss Franc
Taiwan	Taipei	Taiwan New Dollar
Thailand	Bangkok	Baht
Turkey	Ankara	Lira
Uganda	Kampala	Uganda Shilling
UK	London	Pound Sterling
Ukraine	Kiev	Hryvnia
USA	Washington DC	Dollar
Zimbabwe	Harare	Dollar

State and UTs with their Capitals and Languages

State or Union Territory	Capitals	Languages
Andaman and Nicobar Islands	Port Blair	Tamil, Hindi, English
Andhra Pradesh	Amaravati	Telugu, Urdu
Arunachal Pradesh	Itanagar	Monpa, Miji
Asom	Dispur	Assamese, Bengali
Bihar	Patna	Hindi
Chandigarh	Chandigarh	Hindi
Chhattisgarh	Atal Nagar	Hindi
Dadra and Nagar Haveli and Daman and Diu	Daman	Hindi, Gujarati
Delhi (National Capital Territory)	New Delhi	Hindi
Goa	Panaji	Konkani, Marathi
Gujarat	Gandhinagar	Gujarati
Haryana	Chandigarh	Hindi
Himachal Pradesh	Shimla (Summer) Dharmshala (Winter)	Hindi, Pahari
Jammu and Kashmir	Srinagar (Summer) Jammu (Winter)	Urdu, Kashmiri

State or Union Territory	Capitals	Languages
Jharkhand	Ranchi	Hindi
Karnataka	Bengaluru	Kannada
Kerala	Thiruvanant-h apuram	Malyalam
Ladakh	Leh	Ladakhi, Hindi, English
Lakshadweep	Kavaratti	Malyalam, French
Madhya Pradesh	Bhopal	Hindi
Maharashtra	Mumbai	Marathhi
Manipur	Imphal	Manipuri
Meghalaya	Shillong	Khasi, Garo, English
Mizoram	Aizawl	Mizo

State or Union Territory	Capitals	Languages
Nagaland	Kohima	Angami, English
Odisha	Bhubaneswar	Odiya
Puducherry	Puducherry	French, English
Punjab	Chandigarh	Punjabi
Rajasthan	Jaipur	Hindi, Rajasthani
Sikkim	Gangtok	Bhutia, Nepali
Tamil Nadu	Chennai	Tamil
Telangana	Hyderabad	Telugu, Urdu
Tripura	Agartala	Bengali, Manipuri
Uttar Pradesh	Lucknow	Hindi, Urdu
Uttarakhand	Dehradun	Hindi
West Bengal	Kolkata	Bengali

State Animals, Birds, Trees and Flowers of India

State/UT	Animal	Bird	Tree	Flower
Andhra Pradesh	Blackbuck	Rose ring Parakeet	Neem	Jasmine
Arunachal Pradesh	Mithun	Great hornbill	Hollong	Lady slipper orchid
Assam	One-horned rhinoceros	White-winged wood duck	Hollong	Foxtail orchids
Bihar	Ox	House sparrow	Peepal	Merigold
Chhattisgarh	Wild buffalo	Hill myna	Sal	—
Delhi	Nilgai	House sparrow	—	—
Goa	Gaur	Flame throated bulbul	Matti	—
Gujarat	Asiatic lion	Greater flamingo	Mango	Marigold
Haryana	Blackbuck	Black francolin	Peepal	Lotus
Himachal Pradesh	Snow leopard	Western tragopan	Deodar	Rhododendron
Jammu and Kashmir	Hangul	Black necked crane	Chinar	Lotus
Jharkhand	Elephant	Koel	Sal	Palash
Karnataka	Elephant	Indian roller	Sandal	Lotus
Kerala	Elephant	Great hornbill	Coconut	Golden shower tree
Madhya Pradesh	Swamp deer	Asian paradise flycatcher	Banyan	Parrot tree
Maharashtra	Giant squirrel	Yellow-footed green pigeon	Mango	Jarul
Manipur	Sangai	Mrs. Hume's pheasant	Toon	Shirui lily
Meghalaya	Clouded leopard	Hill myna	White teak	Lady slipper orchid
Mizoram	Serow	Mrs. Hume's pheasant	Iron wood	Red vanda
Nagaland	Mithun	Blyth's tragopan	Alder	Rhododendron
Odisha	Sambar	Indian roller	Banyan	Louts
Puducherry	Squirrel	Asian koel	Vilva tree	Cannonball

State/UT	Animal	Bird	Tree	Flower
Punjab	Blackbuck	Northern goshawk	Sheesham	—
Rajasthan	Camel	Great Indian bustard	Khejri	Rohira
Sikkim	Red panda	Blood pheasant	Rhododendron	Noble orchid
Tamil Nadu	Nilgiri tahr	Emerald dove	Palmyra palm	Kandhal
Telangana	Jinka	Indian roller	Jammi	Tangedu
Tripura	Phayre's langur	Green imperial pigeon	Agar	Nageshwar
Uttarakhand	Musk deer	Himalayan monal	Burans	Brahm kamal
Uttar Pradesh	Swamp deer	Sarus crane	Ashok	Brahm kamal
West Bengal	Fishing cat	White-breasted kingfisher	Chatian	Shephali

Crematoriums of Famous Persons

Crematorium	Famous Person (s)
Raj Ghat	Mahatma Gandhi
Vijay Ghat	Lal Bahadur Shastri
Kisan Ghat	Chaudhary Charan Singh
Veer Bhumi	Rajiv Gandhi
Ekta Sthal	Giani Zail Singh, Chandra Shekhar, PV Narasimha
Uday Bhoomi	KR Narayanan
Shanti Van	Jawaharlal Nehru
Shakti Sthal	Indira Gandhi
Abhay Ghat	Morarji Desai
Samata Sthal	Jagjeevan Ram
Karma Bhumi	Dr. Shankar Dayal Sharma
Mahaprayan Ghat	Dr. Rajendra Prasad
Sadaiv Atal	Atal Bihari Vajpayee

Books and their Authors

Books	Authors
A Bend in the River	V.S. Naipaul
A Village by the Sea	Anita Desai
An Equal Music	Vikram Seth
Bhagwad Gita, Mahabharat	Ved Vyas
Chandrakanta	Devkinandan Khatri
Changing India	Manmohan Singh
Chitra, Gitanjali, Post Office	Rabindranath Tagore
Das Capital (The Capital)	Karl Marx
Devdas	Sharat Chandra Chatterjee
Discovery of India	Pt. Jawaharlal Nehru
Durgesh Nandini	Bankim Chandra Chatterjee
Exam Warriors	Narendra Modi
Godan, Rangbhoomi	Munshi Premchand
Goldan Threshold, The Songs of India	Sarojini Naidu
Guide, Malgudi Days	R.K. Narayan
Gulliver's Travels	Janathan Swift
India Divided	Rajendra Prasad
Jungle Book	Rudyard Kipling
Midnight's Children	Salman Rushdie
My Truth	Indira Gandhi
Madhushala	Harvansh Rai Bachchan
Meghdoot, Raghuvansham, Shakuntalam	Kalidasa
Meri Ekyavan Kavitayen	Atal Bihari Vajpayee
Panchatantra	Vishnu Sharma
The God of Small Things	Arundhati Roy
The Golden Gate	Vikram Seth
The Judgement	Kuldip Nayyar
The Accidental Prime Minister	Sanjay Baru
The Story of My Experiments with Truth	Mahatma Gandhi
Train to Pakistan	Khushwant Singh
Why I am Hindu	Shashi Tharor
Wings of Fire	A.P.J. Abdul Kalam
You Can Win	Shiv Khera

Major News Agencies

Name of Agency	Headquarter	Established
Press Trust of India (PTI)	New Delhi	1947
Hindustan Samachar	Noida	1948
United News of India	New Delhi	1959
Samachar Bharti	Bhopal	1967
Asian News International	New Delhi	1971
Indo-Asian News Service	Noida	1986

Major Newspapers in India

Newspaper	Published From	Language
Economic Times	Mumbai, Delhi	English
Hindustan Times	Delhi, Patna	English
Deccan Chronical	Hyderabad	English
Mid Day	Mumbai	English
National Herald	Lucknow, Delhi, Kolkata	English
Pioneer	Lucknow, Delhi, Kanpur	English
Search Light	Patna	English
The Hindu	Bengaluru, Chennai, Coimbatore	English
The India Express	Delhi, Mumbai, Chennai, Lucknow, Madhurai, Ahmedabad	English
The Statesman	Kolkata, New Delhi	English
The Times of India	New Delhi/Mumbai/ Ahmedabad	English
The Tribune	Ambala, Chandigarh	English
Amar Ujala	Allahabad/Agra/Jhansi /Meerut	Hindi
Hindustan	Delhi/Patna	Hindi
Nav Bharat Times	New Delhi/Mumbai	Hindi
Amrit Bazar Patrika	Kolkata	Bengali
Anand Bazar Patrika	Kolkata	Bengali
Yugantar	Kolkata	Bengali
Matrabhoomi	Cuttack	Odiya
Akali Patrika	Jallandhar	Punjabi
Dinamani	Madurai	Tamil

Important Towns on Rivers (World)

Towns	Rivers	Towns	Rivers
Baghdad	Tigris	Moscow	Moskva
Berlin	Spree	New York	Hudson
Budapest	Denube	Vienna	Denube
Cairo	Nile	Yangon	Irrawaddy
Karachi	Indus	Paris	Seine
London	Thames		

Important Towns on Rivers (India)

Town	River
Prayagaraj	At the confluence of the Ganga, Yamuna
Patna	Ganga
Varanasi	Ganga
Kanpur	Ganga
Badrinath	Alaknanda
Agra	Yamuna
Delhi	Yamuna
Mathura	Yamuna
Ludhiana	Sutlej
Srinagar	Jhelum
Lucknow	Gomti
Ahmedabad	Sabarmati
Kota	Chambal
Jabalpur	Narmada
Panji	Mandavi
Ujjain	Shipra
Surat	Tapti
Guwahati	Brahmaputra
Kolkata	Hugli
Cuttack	Mahanadi
Hyderabad	Musi
Nasik	Godavari
Vijayvada	Krishna
Tiruchirapalli	Cauvery

Sobriquets and Original Names (World)

Sobriquets	Places
Dark Continent	Africa
Land of Golden Fleece	Australia
Island of peals	Bahrain
Land of Lilies	Canada
Sugar Bowl of world	Cuba
Emerald island	lreland
Land of Rising Sun	Japan
Hermit Kingdom	South Korea
Land of Midnight Sun	Norway
City of Seven Hills	Rome (Italy)
Land of Lakes	Scotland
Sickman of Europe	Turkey

Sobriquets and Original Names (India)

Sobriquets	Original Name
City of Palaces	Kolkata
Golden City	Amritsar
Science City of India	Bengaluru
Silicon Valley of India	Bengaluru
The Silk City of India	Bhagalpur
Textile City of India	Coimbatore
Pink City	Jaipur
Queen of Arabian Sea	Kochi
Queen of Mountains	Mussoorie
Diamond City of India	Surat
The City of Ghats	Varanasi

Invention and Discoveries

Invention	Inventory
Telescope	Galileo
Steam Engine	James Watt
Elevator	Elisha Otis
Light Bulb	Thomas Edison
Radio	Guglielmo Marconi
Car	Henry Ford
Aeroplane	Wright Brothers
Barometer	Evanglista Torrecelli
Electronic Computer	Dr. Alam M Turing
Gamophone	Thomas Alva Edison
Machine Gun	James Puckle
Printing Press	Johan Gutenberg
Steam Engines	James Watt
Telegraph	M. Lammond

Nuclear and Space Research Centres (World)

Research Centre	Location
China National Space Administration	Haidian, Beijing (China)
European Organisation for Nuclear Research (CERN)	Switzerland
European Space Research Organisation (ESRO)	Paris, France
International Space Science Institute (ISSI)	Bern, Switzerland
Korea Aerospace Research Institute	Daejeon, South Korea
National Aeronautics and Space Administration (NASA)	Washington, D.C., United States
Japan Aerospace Exploration Agency (JAXA)	Chofu, Tokyo, Japan
Roscosoms State Corporation for Space Activities	Moscow, Russia
Space X-Aerospace Company	California, USA

Nuclear and Space Research Centres (India)

Centres	Locations
Atomic Energy Commission	Mumbai
Bhabha Atomic Research Centre (BARC)	Trombay, Mumbai
College of Satellite Communication Technology	Ahmedabad
Indian Space Research Organisation (ISRO)	Bangalore
Nuclear Fuel Complex	Hyderabad
Saha Institute of Nuclear Physics	Kolkata
Space Commission	Bangalore
Tata Institute of Fundamental Research	Mumbai
Thumba Equatorial Rocket Launching Station	Thumba, Kerala
Uranium Corporation of India	Jaduguda
Vikram Sarabhai Space Centre	Thiruvananthapuram

Indian Armed Forces

- The Indian Armed forces are the military forces of the republic of India. It consist of Army, Navy and Air Force.
- The Indian army is placed at number 4 in all over performance of the world following United States, Russia and China.
- The Indian Navy is placed at number 7 among world's most powerful navies. United States, Russia, China, Japan, United Kingdom and France are ahead of India in the List.
- Indian Air Force stands at number 4 in the list of strongest Air Force in the world following US, Russia and Israel at top 3 position.

Indian Army Commands

Command	HQ Location
Central	Lucknow
Eastern	Kolkata
Northern	Udhampur
Southern	Pune
South-Western	Jaipur
Western	Chandigarh
Training	Shimla

Indian Air Force Commands

Command	HQ Location
Central	Prayagraj
Eastern	Shillong
Southern	Thiruvananthapuram
South-Western	Gandhinagar
Western	New Delhi
Training	Bengaluru

Indian Navy Commands

Command	HQ Location
Western Naval	Mumbai
Eastern Naval	Vishakhapatnam
Southern Naval	Kochi
Andaman and Nicobar	Port Blair

Rank System in Armed Forces

Rank in Army	Rank in Navy	Rank in Air Force
Field Marshal	Admiral of the Fleet	Marshal of the IAF
General	Admiral	Air Chief Marshal
Lt General	Vice Admiral	Air Marshal
Major General	Rear Admiral	Air Vice Marshal
Brigadier	Commodore	Air Commodore
Colonel	Captain	Group Captain
Lt Colonel	Commander	Wing Commander
Major	Lt Commander	Squadron Leader
Captain	Lieutenant	Flight Lieutenant
Lieutenant	Sub-Lieutenant	Flying Officer

Indian Defence Training Institutions

Training Institution	Place	Estd in
Rashtriya Indian Military College (RIMC)	Dehradun	1922
Army Cadet College (ACC)	Dehradun	1929
Indian Military Academy (IMA)	Dehradun	1932
National Defence Academy (NDA)	Khadakwasla, Pune	1941
High Altitude Warfare School (HAWS)	Gulmarg	1948
National Defence College (NDC)	New Delhi	1960
Officers Training Academy (OTA)	Chennai	1963
Counter Insurgency and Jungle Warfare School	Vairengte (Mizoram)	1970
College of Defence Management	Secunderabad	1970
College of Combat/Army War College	Mhow (Madhya Pradesh)	1971
Army School of Physical Training (ASPT)	Pune	1978
Army Air Defence College (AADC)	Gopalpur (Odisha)	1989
Officers Training Academy (OTA)	Gaya	2011
Indian National Defence University (INDU)	Gurgaon (Haryana)	2013

Paramilitary and Reserve Forces

Assam Rifles	▪ It was established in 1835 and is the oldest paramilitary force in the country.
Intelligence Bureau (IB)	▪ It was set-up in 1920.
Central Reserve Police Force (CRPF)	▪ It was set-up in 1939.
Territorial Army (TA)	▪ It was established in 1948.
Home Guard	▪ It was established in 1962.
Indo-Tibetan Border Police (ITBP)	▪ It was established in 1962, after the Chinese attack.
Central Bureau of Investigation (CBI)	▪ It was established in 1963.
Border Security Force (BSF)	▪ It was established in 1965.
Central Industrial Security Force (CISF)	▪ It was set-up in 1969 after the recommendations of Justice B Mukherji.

Important Indian Missiles

Name	Class	Range (km)
Pralya	SRBM	150-500 km
Agni I	SRBM	750-1250
Agni II	MRBM	2500-3000
Agni III	IRBM	3500-5500
Agni IV or Agni II Prime	IRBM	4000
Agni V	ICBM	5000-8000
Agni VI	ICBM	8000-12000
Surya	ICBM	12000-16000
Prahaar	TBM	150
Dhanush	SRBM	350
Nirbhay	Subsonic Cruise Missile	1000
Brahmos	Supersonic Cruise Missile	290
Brahmos 2	Hypersonic Cruise Missile	290
Prithvi I	SRBM	150
Prithvi II	SRBM	250-350
Prithvi III	SRBM	350-600
Sagarika	SLBM	700
Shaurya	TBM	700
Astra	Air to Air Missile	80-100
Nag	Anti-Tank	7-10
ASAT	Anti-satellite missile	283 km in LEO

Types of Missile

SRBH-Short Range Ballistic Missile
MRBH-Medium Range Ballistic Missile
IRBH-Intermediate Range Ballistic Missile
SLBH-Submarine Launched Ballistic Missile
TBM-Tactical Ballistic Missile

Submarines of the Indian Navy

Submarines	Description
INS Vagir	It has superior stealth features such as advanced acoustic absorption techniques, low radiated noise levels, and hydro-dynamically optimised shape.
INS Vela	It is the fourth of the six submarines of scorpene class.
INS Vibhuti	It was India's first indigenously built missile boat launched at Mazgaon Docks in Mumbai.
INS Savitri	It was India's first warship fabricated at Hindustan shipyard Limited in 1990.
INS Shakti	It was India's first indigenously but submarine.
INS Kalvari	It is the first of the Indian Navy's six Kalvari-class submarine being built in India.
INS Arihant	It is a class of nuclear-powered balistic missile submarines built for the Indian Navy.
INS Khanderi	It is the second of the Indian Navy's six Kalvari-class submarines being built in India in 2017.
INS Karanj	It is the third of the six Kalvari-class submarine launched in January, 2018.
INS Arighat	It is second Arihant class Submarine, to be commissioned in 2019.

Warships/Base of the Indian Navy

Warship	Description
INS Vikrant	The first Aircraft carrier of Indian Navy was INS Vikrant.
INS Viraat	INS Viraat is a centaur class aircraft carrier currently in service with the Indian Navy.
INS Prahar	It is world's fastest missile ship commissioned in 1997.

Warship	Description
INS Tarkash	Built by Russia, INS Tarkash F50 entered service with the Indian Navy on 9th November, 2012 and maintains an active status today.
INS Vikramaditya	It is a kiev class aircraft carrier. On 14th June, 2014 inducted into Indian Navy.
INS Visakhapatnam	It is the leadship of the Visakhapatnam-class stealth guided-missile destroyers of the Indian navy.
INS Kavaratti	It is an anti-submarine warfare corvette of the Indian Navy.
INS Kochi	It is the second ship of the Kolkata-class destroyers built of the Indian Navy.
INS Astradharani	It is first totally indigenously-designed and built torpedo launch and recovery vessel, commissioned on 6th October, 2015.
INS Imphal	It is third guided missile destroyer and designed by the Indian Navy. It is launched in April, 2019.

Important Organisation

United Nations (UN)

- The United Nations (UN) is a world level organisation formed in 1945.
- It came into existence after World War II to create a world level organisation that would help to ensure peace.
- Headquartered in New York City, the UN also has regional office in Geneva, Vienna and Nairobi.
- UN comprised of 193 member countries. The 193rd member being the newley created South Sudan.

Important United Nation Agencies

Name of Agency	Headquarter	Objective
International Labour Organisation (ILO) (1919)	Geneva	To improve conditions and living standards of workers.
International Monetary Fund (IMF) (1945)	Washington DC	To promotes international monetary cooperation.
Food and Agricultural Organisation (FAO) (1945)	Rome	To improve living conditions of rural population.
International Bank for Reconstruction and Development (IBRD) (1944)	Washington DC	To provide funds from different sources.
United Nations International Children's Emergency Fund (UNICEF) (1946)	New York	To promote children's welfare all over the world.

International Organisation

Name of Agency	Headquarters	Member
World Trade Organisation (WTO)	Geneva (Switzerland)	164
World Health Organisation (WHO)	Geneva	194
South Asian Association for Regional Cooperation (SAARC)	Kathmandu (Nepal)	8
Asia Pacific Economic Cooperation (APEC)	Singapore	21
Organisation of the Petroleum Exporting Countries (OPEC)	Vienna (Austria)	13
United Nations Development Programme (UNDP)	New York	170
United Nations Educational, Scientific and Cultural Organisation (UNESCO)	Paris	193

ABBREVIATIONS

A

ABM	Anti Ballistic Missiles
ADB	Asian Development Bank
AIDS	Acquired Immuno Deficiency Syndrome
AIIMS	All India Institute of Medical Sciences
ALH	Advanced Light Helicopter
APEC	Asia-Pacific Economic Cooperation

ASAT	Anti-Satellite Weapon
ASIAN	Association of Southeast Asian Nations
ASLV	Augmented Satellite Launch Vehicle
ATM	Automated Teller Machine
B	
BARC	Bhabha Atomic Research Centre
BBC	British Broadcasting Corporation
BMD	Ballistic Missile Defence System
BHIM	Bharat Interface for Monday
BSF	Border Security Force
C	
CBI	Central Bureau of Investigation
CID	Criminal Investigation Department
CISF	Central Industrial Security Force
CNG	Compressed Natural Gas
CRR	Cash Reserve Ratio
CSIR	Council of Scientific and Industrial Research
D	
DNA	De-oxyribonucleic Acid
DRDO	Defence Research and Development Organisation
E	
ECG	Electrocardiogram
EVM	Electronic Voting Machine
F	
FAO	Food and Agriculture Organisation
FDI	Foreign Direct Investment
FBI	Federal Bureau of Investigation
FIR	First Information Report
G	
GDP	Gross Domestic Product
GNP	Gross National Product
GPO	General Post Office
GPS	Global Positioning System
GSLV	Global Positioning Satellite Launch Vehicle
GST	Goods and Services Tax
H	
HAL	Hindustan Aeronautics Limited
HIV	Human Immunodeficiency Virus
HYV	High Yielding Variety
I	
IAS	Indian Administrative Service
IAEA	International Atomic Energy Agency
INS	Indian Naval Ship
ILO	International Labour Organisation
IPC	Indian Penal Code
IRBM	Intermediate Range Ballistic Missile
IRSS	Indian Remote Sensing Satellite
ISRO	Indian Space Research Organisation
J,K,L	
JAM	Jandhan Aadhar Mobile
KCC	Kisan Credit Card/Kisan Call Centre
KYC	Know Your Customer
LCA	Light Combat Aircraft
LOC	Line of Control
LPG	Liquified Petroleum Gas
M	
MSS	Multimedia Message Service
MTCR	Missile Technology Control Regime
N	
NAA	National Airport Authority
NABARD	National Bank for Agriculture and Rural Development
NASA	National Aeronautics and Space Administration
NITI Aayog	National Institution for Transformation India Aayog
O	
OCI	Overseas Citizenship of India
OPEC	Organisation of the Petroleum Exporting Countries
ONGC	Oil and Natural Gas Corporation
P	
PAN	Permanent Account Number
PIN	Postal Index Number

POTA	Prevention of Terrorism Act
PSLV	Polar Satellite Launch Vehicle
PTI	Press Trust of India
	R
RBI	Reserve Bank of India
RTI	Right to Information
	S
SAARC	South Asian Association for Regional Cooperation
SBI	State Bank of India
SAIL	Steel Authority of India Limited
SCO	Shanghai Cooperation Organisation
SEBI	Securities and Exchange Board of India
STARS	SatelliteTracking and Ranging Station
	T
TIN	Tax Identification Number
TRAI	Telecom Regulatory Authority of India
	U
UAV	Unmanned Aerial Vehicle
UNDP	United Nations Development Programme
UPS	Uninterruptible Power Supply
	W
WADA	World Anti-Doping Agency
WFP	World Food Programme
WHO	World Health Organisation
WWW	World Wide Web

Terminologies

Geographical Terms

- **Cartography** The art and science of making maps.
- **Census** An investigation or count of a population.
- **Climate** The long-term trends in weather conditions for an area.
- **Demography** The study of population statistics and trends, such as births, deaths and disease.
- **Floodplain** A flat, low-lying area near a river or stream which is subject to flooding.
- **Epicenter** The point on the Earth's surface directly above the hypocenter, where the energy of an earthquake is first released.
- **Erosion** Forces that shape the Earth's surface. Includes water, wind and ice.
- **Estuary** The wide end of a river when it meets the sea; salty tidal water mixes with the fresh water of the river here.
- **Hemisphere** Half of the Earth's surface. There are four hemispheres, Northern and Southern (divided by the equator) and the Eastern and Western (divided by the Prime Meridian and 180°).
- **Humidity** The amount of water vapour in the air.
- **Magma** Molten rock that lies beneath the surface of the Earth; once exposed, magma becomes lava.
- **Lithosphere** The soil and rock layer of the Earth.
- **Map** A graphic representation of the Earth's surface.
- **Meteorology** The scientific study of the atmosphere.
- **Monsoon** A wind system in South-East Asia which changes direction seasonally, creating wet and dry seasons.
- **Precipitation** Any form of water that falls from the atmosphere to the surface of the Earth (e.g. rain, snow, sleet and hail).

Economic Terms

- **Bank** A bank is a financial institution that accept deposits from the public and creates credit.
- **Gross Domestic Product** (GDP) is a monetary measure of the market value of all final goods and services produced in a period of time, often annually.
- **Production** It is the creation of a good or service that has value to another individual.
- **Distribution** It is the method of getting the goods to the individuals who will use them.
- **GST** An indirect tax which is a comprehensive multi-stage, destination based tax is levied on every value addition.
- **Consumption** The actual use of the goods that are produced is what is known as consumption. Often times, consumption produces some form of waste.
- **Services** These are the processes that are desired by individuals.
- **Consumer** is the individual who will use the goods or services.

- **Producer** is the individual who will create the goods or services.
- **A government** is a formal body which is in charge of creating and enforcing laws within a state.
- **Developed nations** are those which meet certain criteria of economic measurement including Gross Domestic Product (GDP) per capita, industrialisation, etc.
- **Money** Anything customarily used as a medium of exchange, a unit of accounting and a store of value.

Legal Terms

- **Counsel** A lawyer or attorney.
- **Defendant** A person, company, etc. who is accused of something and taken to court.
- **Prosecution** The legal team who presents the case in a criminal trial against an individual suspected of breaking the law (the defendant).
- **Testimony** The statement or declaration of a witness under oath.
- **Circumstantial Evidence** Evidence that is implied it.
- **Premeditated Homicide/Murder** A murder that was done on purpose (not accidental) or one that was planned in advance is considered 'premeditated.'
- **Deliberate** To consider carefully.
- **Verdict** The Jury's final decision; the verdict is either 'not guilty' or 'guilty'.
- **Acquitted** Declared 'not guilty' (found innocent).
- **Hung Jury** A jury that cannot agree on a verdict.

Astronomical Terms

- **Asteroid** A rock or Minor Planet orbiting the Sun.
- **Astrology** A belief that links the positions of the stars and planets to human destinies. It has no scientific background.
- **Astronomical Unit** The distance from the Earth to the Sun. Usually written AU.
- **Aurora** Beautiful lights seen over the polar regions which are caused when energised particles from the Sun react with the Earth's magnetic field.
- **Black Hole** A region of space around a very small and extremely massive object within which the gravitational field is so strong that not even light can escape.
- **Chromosphere** Part of the Sun's atmosphere, it is visible during a total solar eclipse.
- **Comet** A small, frozen mass of dust and gas revolving, around the Sun.
- **Cosmic Rays** High-speed particles that reach the Earth from Outer Space.
- **Ecliptic** The path the Sun, Moon and planets all follow in the sky.
- **Ecosphere** The area around a star where it is just the right temperature for life to exist.
- **Exosphere** The outermost part of the Earth's atmosphere.
- **Light Year** The distance which a ray of light would travel in one year. This is about (6,000,000,000,000 (6 trillion) miles.
- **Magnetosphere** Region around an object where the influence of the object's magnetic field can be felt.
- **Meteor** A shooting star, observed when a particle of dust enters into the Earth's atmosphere.
- **Meteorite** An object from outer space, such as a rock, that falls into the Earth and lands on its surface.
- **Meteoroids** Any small object in Outer Space such a dust or a rock.
- **Nebula** A cloud of gas and dust.
- **Orbit** The path one object takes around another.
- **Ozone** An area in the Earth's upper atmosphere which absorbs many of the lethal radiations coming from space.
- **Perigee** The point in an object's orbit around the Earth when it is closest to the Earth.
- **Shooting Star** A light in the atmosphere caused by a meteor falling towards the Earth.
- **Supernova** A super bright explosion of a star. A supernova can produce the same amount of energy in one second as an entire galaxy.
- **Syzygy** The position of the Moon in its orbit when at new or full phase.

Exam Pattern Questions

1. The first person to reach South pole
(a) Robert Peary (b) Amundsen
(c) Sherpa Tenzing (d) Helmer Hanssen

2. First country to issue paper currency is
(a) China (b) USA (c) UK (d) Egypt

3. First country to launch artificial satellite in the space
(a) USA (b) UK
(c) Germany (d) Russia

4. The first spacecraft to reach on Mars is
(a) Columbia (b) Voyager
(c) New Horizons (d) Viking-I

5. The first Indian to join the ICS was
(a) Romesh Dutt
(b) Surendranath Banerjee
(c) Behari Lal Gupta
(d) Satyendranath Tagore

6. Who was the first person to receive Jnanpith Award?
(a) G. Shankar Kurup
(b) Rabindranath Tagore
(c) Munsi Premchand
(d) Ashapoorna Devi

7. The first Indian to get Nobel prize
(a) Dr. C.V. Raman (b) Rabindranath Tagore
(c) Amartya Sen (d) Mahatma Gandhi

8. Who was the first speaker of the Lok Sabha?
(a) Dr. S. Radhakrishnan
(b) G. V. Mavalankar
(c) Sukumar Sen
(d) Abul Kalam Azad

9. First Atomic Reactor of India was named as
(a) Aryabhatta (b) Tara
(c) Apsara (d) Dhruv

10. The first foreigner to receive Bharat Ratna Award?
(a) Nelson Mandela
(b) Khan Abdul Ghaffar Khan
(c) Mother Teresa
(d) Martin Luther King

11. First woman judge of Supreme Court of India was
(a) R. Bhanumati (b) M.S. Fatima Bibi
(c) Sujata Manohar (d) Gyan Sudha Misra

12. Who was the first woman Chairperson of Union Public Service Commission?
(a) Roze Millian Bethew
(b) Sushma Chawla
(c) Leela Seth
(d) C.B. Muthamma

13. Who was the first woman to receive Jnanpith Award?
(a) Ashapurna Devi (b) Amrita Pritam
(c) Mahadevi Varma (d) Mahasweta Devi

14. The first Lady Governor of Independent India was
(a) Vijayalaxmi Pandit (b) Shanti Devi
(c) Sarojini Naidu (d) None of these

15. Who was the first Indian to be appointed President of the international Court of Justice.
(a) Nagendra Singh (b) Bhagat Singh
(c) Dr. Hardayal (d) None of these

16. Which is the highest located airport in the world?
(a) Bangda Airport, Tibet
(b) Daocheng Yading, Tibet
(c) EL Alto, Bolivia
(d) Shigatse Peace Airport, China

17. The name of world's tallest statue is
(a) Spring Temple Buddha
(b) Laykyun Sekkya
(c) Sendai Daikannon
(d) Statue of Unity

18. Which is the deepest ocean in the world?
(a) Indian ocean (b) Atlantic ocean
(c) Pacific ocean (d) Arabian sea

19. On which date, National Science Day is celebrated?
(a) 30th January (b) 28th February
(c) 31st May (d) 5th June

20. Which day is observed as Human Right Day?
(a) 24th October (b) 4th July
(c) 10th December (d) None of these

21. World Health Day is celebrated
(a) 7th April (b) 7th May
(c) 1st April (d) 1st May

22. Which of the following is celebrated on 10th of December every year?
(a) Vijay Divas
(b) Good Governance Day
(c) Human Rights Day
(d) World Population Day

23. National Sports Day' celebrated on
(a) 9th February (b) 14th April
(c) 29th August (d) 27th September

24. 'Amman' is the capital city of
(a) Lebanon (b) Jordan
(c) Yemen (d) Bahrain

25. The currency of Myanmar is known as
(a) Rufiyaa (b) Kyat (c) Peso (d) Rupiah

26. Lira is the currency of which European country?
(a) Italy (b) Greece (c) Finland (d) Austria

27. Lima is the capital of
(a) Peru (b) Sudan (c) Libya (d) Italy

28. Largest country of Asia
(a) Canada (b) Brazil (c) China (d) India

29. Largest river of Africa is
(a) Amazon (b) Nile (c) Volga (d) Eyre

30. Currency of Saudi Arabia is
(a) Dinar (b) Lira
(c) Riyal (d) None of these

31. Land of Rising Sun is
(a) Japan (b) China (c) India (d) Sri Lanka

32. Longest Lake of Europe is
(a) Superior (b) Ladoge
(c) Eyre (d) Victoria

33. Baffin Island is located in which country?
(a) Denmark (b) Indonesia
(c) Canada (d) Malaysia

34. 'Dispur' is the capital of
(a) Assam (b) Arunachal Pradesh
(c) Goa (d) Manipur

35. 'Aizawl' is the capital of
(a) Manipur (b) Mizoram
(c) Odisha (d) Punjab

36. Kochi is the High Court bench of
(a) Kerala (b) Lakshadweep
(c) Both 'a' and 'b (d) Goa

37. Nainital is the judiciary capitals of
(a) Telangana (b) Tripura
(c) Uttarakhand (d) Sikkim

38. Satyameva Jayate has been taken from
(a) Mundaka Upanishad (b) Rigveda
(c) Natyashastra (d) Samveda

39. Blackbuck is the state animal of
(a) Andhra Pradesh (b) Assam
(c) Goa (d) Kerala

40. Koel is the state bird of
(a) Kerala (b) Assam
(c) Bihar (d) Jharkhand

41. Mango is the state tree of
(a) Manipur (b) Maharashtra
(c) Bihar (d) Jharkhand

42. Merigold is the state flower of
(a) Bihar (b) Jharkhand
(c) Kerala (d) Tripura

43. 'Smriti Sthal' is the crematorium of which famous personality?
(a) Jagjivan Ram (b) Lal Bahadur Shastri
(c) K R Narayanan (d) Atal Bihari Vajpayee

44. The Ashok Stambh (Lion pillar) of which place adopted as national emblem of India?
(a) Sanchi (b) Sarnath
(c) Gaya (d) Meerut

45. Capital of Mizoram is
(a) Aizawl (b) Shillong
(c) Imphal (d) None of these

46. 'Samtha Sthal' is the memorial of which famous personality?
(a) Jagjivan Ram (b) Morarji Desai
(c) Mahatma Gandhi (d) Rajiv Gandhi

47. Headquarter of Press Trust of India is
(a) New Delhi (b) Bhopal
(c) Noida (d) Patna

48. Second oldest News agencies Hindusthan Samachar was established in
(a) 1947 (b) 1948
(c) 1970 (d) 1990

49. Hindustan Times published from
(a) Patna (b) Kolkata
(c) Ambala (d) Mumbai

50. Language of Amrit Bazar Patrika is
(a) Hindi (b) English
(c) Bengali (d) Urdu

51. 'A Bend in the River' is the renowned book written by
(a) Charles Dickens (b) R.K. Narayan
(c) V.S. Naipaul (d) Khuswant Singh

52. Which of the following book was written by Dr. Rajendra Prasad?
(a) India Wins Freedom (b) India Divided
(c) India of Our Dreams (d) Discovery of India

53. 'The Accidental Prime Minister', a book written by
(a) Martin Luther King
(b) Sanjay Baru
(c) Mahatma Gandhi
(d) Kuldip Nayyar

54. Who wrote the book 'Anand Math?
(a) Bankim Chandra Chattopadhyay
(b) Abul Fazal
(c) Kalidas
(d) Sarat Chand Chatterjee

55. .....is the outhor of Meghdoot ?
(a) Kalidas (b) Tulsidas
(c) Kautilya (d) Vedvyas

56. Which is known as the land of midnight Sun?
(a) Japan (b) Switzerland
(c) Norway (d) None of these

57. Who is the author of the book 'Guide'?
(a) VS Naipaul (b) RK Narayan
(c) Rabindranath Tagore (d) Chales Dickens

58. 'Nasik' is located on the banks of river
(a) Krishna (b) Bhima
(c) Wainganga (d) Godavari

59. Which city in Madhya Pradesh is located on the banks of river Shipra?
(a) Ujjain (b) Jabalpur
(c) Satna (d) Bhopal

60. The main city of Kashmir valley is
(a) Pathankot (b) Srinagar
(c) Kupwara (d) None of these

61. In which state Kudankulam Nuclear plant is located?
(a) Andhra Pradesh (b) Karnataka
(c) Kerala (d) Tamil Nadu

62. In which state 'Khasi' is the Principle language?
(a) Meghalaya (b) Manipur
(c)Assam (d) Tripura

63. Surajkund craft fair, takes place at which place?
(a) Bikaner (b) Faridabad
(c) Jodhpur (d) Haridwar

64. Who invented Elevator?
(a) Elisha Otis (b) Henry Fard
(c) Nikola Tesla (d) Robert Fulton

65. Machu Picchu is situated in
(a) Peru (b) Maxico (c) China (d) Brazil

66. CERN is located in
(a) Switzerland (b) US
(c) France (d) Korea

67. Training command to Indian Army is located at
(a) Pune (b) Jaipur
(c) Shimla (d) Lucknow

68. Central command of Indian Air Force is located at
(a) Allahabad (b) Shillong
(c) New Delhi (d) Patna

69. Tri Service Theatre command of Indian Armed Forces is located at
(a) Goa (b) Andaman and Nicobar
(c) Lakshadweep (d) Mumbai

70. What is the equivalent rank of Lt. Colonel (Army) in Indian Air Force?
(a) Group Captain
(b) Wing Commander
(c) Air Commodore
(d) Squadron Leader

71. Jabalpur is situated on the bank of which river?
(a) Krishna (b) Narmada
(c) Godavarj (d) None of these

72. Headquarter of United Nation is located in
(a) New York (b) Geneva
(c) Rome (d) Nairobi

73. International Monetary Fund was established in which year?
(a) 1940 (b) 1945
(c) 1948 (d) 1970

74. UNICEF was established in which year?
(a) 1946 (b) 1948
(c) 1950 (d) 195

75. Headquarter of World Health Organisation is located in
(a) London (b) Kathmandu
(c) New York (d) Geneva

76. APEC stands for
(a) Atlantic and Pacific Economic Community
(b) Asia-Pacific Economic Cooperation
(c) Australia-Panama Economic Cooperation
(d) Pan African Economic Community

77. FAO is the abbreviation of
(a) Fibre and Agricultural Organisation
(b) Food and Agricultural Organisation
(c) Free Arbitration Organisation
(d) Free and Allowed Open Software

78. VAT stands for
(a) Value Added Tax (b) Very Added Tax
(c) Very Average Tax (d) Very AverageTerm

79. An investigation of count of a population is known as
(a) Climate (b) Equator
(c) Census (d) Desert

80. Animal life present in particular region is known as
(a) Flora (b) Fauna
(c) Fault (d) Globe

81. The amount of water vapour in the air is known as
(a) Humidity (b) Globe
(c) Fault (d) Ecology

82. The scientific study of the atmosphere is
(a) Magma (b) Lava
(c) Pangea (d) Meteorology

83. A line of latitude is known as
(a) Producer (b) Pangea
(c) Parallel (d) Latitude

Answers

1 (b)	2 (a)	3 (d)	4 (d)	5 (d)	6 (a)	7 (b)	8 (a)	9 (c)	10 (b)
11 (b)	12 (a)	13 (a)	14 (c)	15 (a)	16 (b)	17 (d)	18 (c)	19 (b)	20 (c)
21 (a)	22 (b)	23 (c)	24 (b)	25 (b)	26 (a)	27 (a)	28 (c)	29 (b)	30 (c)
31 (a)	32 (b)	33 (c)	34 (a)	35 (b)	36 (c)	37 (c)	38 (a)	39 (a)	40 (d)
41 (b)	42 (a)	43 (d)	44 (b)	45 (a)	46 (a)	47 (a)	48 (b)	49 (a)	50 (c)
51 (c)	52 (b)	53 (b)	54 (a)	55 (a)	56 (c)	57 (b)	58 (d)	59 (a)	60 (b)
61 (d)	62 (a)	63 (c)	64 (b)	65 (a)	66 (a)	67 (a)	68 (b)	69 (a)	70 (c)
71 (c)	72 (b)	73 (a)	74 (b)	75 (a)	76 (d)	77 (b)	78 (b)	79 (a)	80 (c)
81 (b)	82 (a)	83 (d)							

Chapter 05 Sports

Brief History of Indian Sports

- Post-Independence, Indian hockey team emerge as the golden champions in various events.
- In 1958, Mihir Sen became the first Indian to cross the English Channel in fastest time 14 hrs and 45 min.
- The 1950s and 1960s are considered as golden years of Indian football team. In 1951 and 1962 Asian games, Indian football team won gold.
- In 1960, Milkha Singh known as 'Flying Sikh' ran incredibly and created a new record in 400m race.
- In 1983, India won the cricket world cup first time and team was led by Kapil Dev.
- Prakash Padukone became the first Indian to win the All England Open Badminton Championship in 1980.
- PT Usha claimed 4 golds and one silver at Asian Games in 1986 held at Seoul (South Korea).
- Indian Men's Kabaddi team won the gold at Beijing Asian Games in 1990.
- In 2005, Narain Karthikeyan became the first Indian to drive in the formula one.
- India won the cricket T-20 world cup in 2007 and ODI world cup in 2011.
- In 2012, Sachin Tendulkar was the first cricketer in the world, who score 100 International centuries.
- In 2018 Mary Kom won gold medal at World Women's Boxing Championships. It was her six medal in World Boxing.

Olympics

- Olympic games were started in 776 BC on Mount Olympia in the honour of Greek God, 'Zeus'.
- The modern Olympic Games were started in Athens, the capital of Greece on 6th April, 1896 with great efforts made by French nobleman, Baron Pierre de Coubertin.
- The Olympic Games are organised after every 4 years with the summer and winter games alternative of 2 years.
- The Olympic Flag is made up of white silk and contains five interwined rings as the Olympic Emblem.
- The five interlaced rings coloured blue, yellow, black, green and red represents five continents. Blue for Europe, Black for Africa, Red for Americas (North and South America), Yellow for Asia and Green for Oceania (Australia and New Zealand).
- The official Olympic Motto is Citius, Altius, Fortius, a Latin phrase meaning Swifter, Higher, Stronger.
- Summer Olympics 2020 were scheduled to be held in Tokyo (Japan) during July-August 2020, but postponed to July-August 2021 due to COVID-19 pandemic.
- Summer Olympics, 2024 will be scheduled in Paris (France)

India in Olympics

- India first sent a team to the summer Olympic Games in 1920. Indian athlety have won a total 28 medals so far.
- Indian Hockey team won eleven medals in twelve olympics between 1920 to 1980.
- First Individual medal in olympics for India was won by KD Jadhav as a bronze in 1952 Helsinki olympics in wrestling.
- In 2004, Athens olympics Rajyavardhan Singh Rathore won silver medal in shooting.
- In 2008, Beijing Olympics India won first individual gold in shooting by Abhinav Bindra.
- In 2016, Reo Olympics, PV Sindhu won silver medal in Badminton and Sakshi Malik became first Indian woman wrestler to win an Olympic medal (Bronze).

- In 2020, Tokyo Olympics, Neeraj Chopra won gold medal in Javelin Throw, Meerabai Chanu won silver medal in weight lifting, Luvlena Bargohen won bronze medal in female boxing, P.V. Sindhu won bronze medal in Badminton, Ravi Dahaiya and Bajrang Punia won silver and bronze medal in wrestling respectively and Indian Male Hockey team won bronze medal in hockey.

Winter Olympics

- The first winter olympic games were held in 1924 in Chamonix (France). India has competed in winter olympics first time in 1964.
- Winter Olympics 2022 was held in Beijing (China).
- Winter olympics, 2026 will be held in Italy.

Paralympic Games

- The Paralympic games is a major international multi-sport event. First such games were played in 1948 in Stock Mandeville, England.
- There are winter and summer Paralympic games, which started since 1988 summer games in Seoul (South Korea).
- All Paralympic Games are governed by the International Paralympic Committee (IPC). 2018 winter Paralympics was held in South Korea.
- Paralympic Games 2020 (in 2021) were held in Tokyo (Japan).

Commonwealth Games

- The first Commonwealth Games were held in 1930 in Hamilton, Canada.
- Since 1930, the games have been conducted every 4 years except for 1942 and 1946 due to World War II.
- The Commonwealth Games Federation (CGF) is the organisation which is responsible for the direction and control of the Commonwealth Games.
- 21st Commonwealth Games 2018 was held in Cold Coast City, Queensland, Australia.
- India finished third in the medals tally at the Commonwealth Game 2018, behind Australia (1st) and England (2nd).
- The 2022 commonwealth Games will be held in Birmingham (United Kingdom).

Asian Games

- The Asian Games, also called Asiad, are a multi-sport event held every 4 years among athletes from all over Asia.
- The games are regulated by the olympic council of Asia.
- The first Asian games were held in 1951 in New Delhi (India).
- 19th Asian Games of 2022 were be held in Hangzhou (China).
- 20th Asian Games of 2026 will be held in Nagoya (Japan).

List of Cups and Trophies

Sport	Trophy
Cricket	Deodhar Trophy, Duleep Trophy, ICC World Cup, Irani Trophy, Ranji Trophy, Vijay Hazare Trophy
Hockey	Sultan Azlan Shah Cup, Aga Khan Cup, Dhyanchand Trophy, Nehru Trophy, Wellington Cup
Football	Durand Cup, Rovers Cup, FIFA World Cup, Kalinga Cup, Santosh Trophy, Subroto Cup
Badminton	European Cup, Malaysian Open, Thomas Cup (Men), Uber Cup (Women)
Table Tennis	Travancore Cup (Women), Swathling Cup (Men), Bama Belleck Cup, Jaylaxmi Cup
Law Tennis	Davis Cup, Australian Open, French Open, Wimbledon, US Open
Golf	Augusta Masters, British Open, US Maters, Ryder Cup, Walker Cup
Horse Racing	Derby
Rowing	Wellington Trophy
Basketball	Federation Cup, Nehru Cup, FIFA Basketball World Cup

Important Sport Terms

Sport	Term
Cricket	Bye, Draw, Over throw, Duck
Football	Free Kick, Header, Red Card
Hockey	Bully, Striking

Sport	Term
Chess	Castle, Promote
Boxing	Laying on knock, Upper cut
Badminton	Drop, Love
Polo	Chuker, Bunker
Rifle Shooting	Target, Bulls eye
Wrestling	Half, Nelson
Golf	T, Put, Hole
Billiards	Jigger, Pot, Bolting
Swimming	Breast stroke, Butterfly

Famous Stadiums and Related Sports

Stadium	Place	Sport
Sardar Patel Stadium	Ahmedabad	Cricket
Netaji Stadium	Kolkata	Football
Shivaji Stadium	Delhi	Hockey
Jawaharlal Nehru Stadium	Delhi	Athletics
Lal Bahadur Shastri	Hyderabad	Cricket
Indraprastha Stadium	Delhi	Indoor Game
Sahara Stadium	Pune	Cricket
White City Stadium	England	Dog Racing
Bang Bandhu Stadium	Dhaka	Cricket
Maddison Square Garden	America	Boxing
Arun Jaitley Stadium	Delhi	Cricket
Eden Garden	Kolkata	Cricket
Wankhede Stadium	Mumbai	Cricket
Green Park Stadium	Kanpur	Cricket
Keenan Stadium	Jamshedpur	Cricket
Nehru Stadium (Chepak)	Chennai	Cricket
Chinnaswamy Stadium	Bengaluru	Cricket
Brabourne Stadium	Mumbai	Cricket
Lords	London	Cricket
Forest Hills Flashing Meadows	America	Law Tennis
Oval, Leeds	England	Cricket
Wembley Stadium	England	Football

Exam Pattern Questions

1 To which God the Greeks dedicated Olympic Games?
(a) Zeus (b) Hera
(c) Demeter (d) Apollo

2 When was the first modern Olympic Games held?
(a) 1888 (b) 1896 (c) 1996 (d) 1998

3 How many players are there in each team in a Water Polo team?
(a) 6 (b) 7 (c) 9 (d) 11

4 How many players are there in each team in the game of Netball?
(a) 10 (b) 11 (c) 6 (d) 7

5 Winter Olympics 2018 was held in
(a) India (b) South Korea
(c) England (d) South America

6 First Paralympic Games were played in
(a) 1920 (b) 1930
(c) 1948 (d) 1958

7 21st Commonwealth Games were held in
(a) 2016 (b) 2017
(c) 2018 (d) 2020

8 Kalinga Cup is related to which sports?
(a) Football (b) Golf
(c) Hockey (d) Badminton

9 Santosh Trophy is related with
(a) Cricket (b) Football
(c) Golf (d) Hockey

10 Which of the following trophy is related to badminton?
(a) Davis Cup (b) Ryder Cup
(c) Uber Cup (d) Durand Cup

11 Nehru trophy is associated with
(a) Cricket (b) Football
(c) Hockey (d) Baseball

12 'Dunk' a sport term is used in
(a) Basketball (b) Volleyball
(c) Bridge (d) Golf

13 'Jigger' term is used in which sports?
(a) Volleyball (b) Lawn Tennis
(c) Table Tennis (d) Billiards

14 'Libero' term is used in
(a) Basket ball
(b) Rifle Shooting
(c) Baseball
(d) Volleyball

15 The term 'Smash' is related to
(a) Table Tennis
(b) Lawn Tennis
(c) Volley Ball
(d) Billiards

16 Which of the following term is not related to football?
(a) Free kick (b) Header
(c) Red card (d) Bully

17 The term 'Butterfly Stroke' is related with which sport?
(a) Swimming (b) Boxing
(c) Wrestling (d) Kabaddi

18 P Kashyap is related to which sport
(a) Boxing (b) Athletes
(c) Badminton (d) Cricket

19 Which player is related to Swimming
(a) Jwala Gutta (b) Atanu Das
(c) Jitu Rai (d) Sajan Prakash

20 Which player is related to hockey?
(a) Shikhar Dhawan
(b) PV Sindhu
(c) Rani Devi
(d) Sunil Chettri

21 'Brabourne Stadium' is located at
(a) Mumbai (b) Delhi
(c) Bengaluru (d) Chennai

22 'Wimbledon' is located in which country?
(a) USA (b) France
(c) Spain (d) UK

23 Where is Wembley Stadium of Football located?
(a) USA (b) London
(c) New York (d) Jamshedpur

24 Where is Feroz Shah Kotla Stadium located?
(a) Mumbai (b) Kolkata
(c) Delhi (d) Ahmedabad

25 PCA Stadium is located in which place?
(a) Mumbai (b) Mohali
(c) Cuttack (d) Indore

Answers

1 *(a)*	2 *(b)*	3 *(b)*	4 *(d)*	5 *(b)*	6 *(c)*	7 *(c)*	8 *(a)*	9 *(b)*	10 *(c)*
11 *(c)*	12 *(a)*	13 *(d)*	14 *(d)*	15 *(b)*	16 *(d)*	17 *(a)*	18 *(c)*	19 *(d)*	20 *(c)*
21 *(a)*	22 *(d)*	23 *(b)*	24 *(c)*	25 *(b)*					

Chapter 06 Awards

NATIONAL AWARDS

Bharat Ratna

- Bharat Ratna is India's highest Civilian Award. It was first awarded in 1954. The first recipients of Bharat Ratna were C Rajgopalachari, S Radhakrishnan and CV Raman.
- The actual award is designed in the shape of a peepal leaf with Bharat Ratna inscribed in Devanagri script in the Sun figure.
- The reverse side of the decoration 'Satyameva Jayate' has been written in Hindi with an inscription of state emblem.
- Bharat Ratna recipients rank seventh in the Indian order of precedence.
- On 25th January, 2019 Nanaji Deshmukh, Bhupen, Hazarika and Pranab Mukherjee honoured with Bharat Ratna.

Padma Awards

Padma Awards were instituted in 1954, and announced every year on the occasion of Republic Day. The award is given in three categories-Padma Vibhushan, Padma Bhushan and Padma Shri. The awards fall in line after the Bharat Ratna.

There are three Padma Awards

- **Padma Vibhushan** is the second highest National Award given for exceptional and distinguished service in any field including service rendered by government employees.
- **Padma Bhushan** is the third highest National Award given for distinguished service in any field.
- **Padma Shri** is the fourth highest award given for distinguished service in any field.

Gallantry Awards

- **Param Vir Chakra** is the highest decoration of valour award established in 1950. It is the most conspicuous act of bravery or some act of valour or self-sacrifice ill the presence of the enemy, whether on land, at sea or in the air. The medal is made of bronze.
- **Mahavir Chakra** is the second highest gallantry award for acts of conspicuous gallantry in the presence of the enemy whether on land, at sea or in the air. The medal is made of standard silver.
- **Vir Chakra** is awarded for acts of gallantry in the presence of enemy, whether on land, at sea or in the air. The medal is made of standard silver.
- **Ashok Chakra** This is awarded for valour, courageous action or sacrifice, away from the battlefield. It is highest military award during peace time.
- **Kirti Chakra** The decoration is awarded for conspicuous gallantry. It is made of standard silver and is circular in shape. The obverse and the reverse are exactly the same as in Ashoka Chakra.
- **Shaurya Chakra** The decoration is awarded for an act of gallantry during peace time.

Dadasaheb Phalke Award

- **Dadasaheb Phalke** is known as the Father of Indian Cinema. The highest National Film Award is named after him in 1969.
- **Devika Rani** was the first recipient of Dadasaheb Phalke Award.
- This award is given by the Ministry of Information and Broadcasting.

Sahitya Akademi Award

- This award is a literary honour in India, given by Sahitya Akademi.
- Annually, confers to the writers of the most outstanding books published in 24 languages, including the 22 listed in 8th Schedule of the constitution of India along with English and Rajasthani.
- Sahitya Akademi award was first given in 1954.

Bharatiya Jnanpith Award

- It is instituted in 22nd May, 1961, carries a cash prize of ₹ 11 lakh, a citation and a bronze replica of Vagdevi (Saraswati).
- This award is given for the best literary writing by an Indian citizen in a language listed in 8th Schedule of the Indian Constitution.

Sports Awards

Rajiv Gandhi Khel Ratna

- It is instituted in 1991-92 with the objective of honouring most outstanding sportsperson to enhance their general status.
- It is the highest award bestowed to a sports person in India. The amount of prize money is ₹ 25 lakh.

Arjuna Award

- It was instituted in 1961 by the Government of India to recognise outstanding achievement in National Sports.
- The award carries a cash prize of ₹ 15 lakh, a bronze statue of Arjuna and a scroll of honour.

Dronacharya Award

- It was instituted in 1985 by the Government of India to recognise excellence in sports coaching.
- The award carries a cash prize of ₹ 15 lakh, a bronze statue of Dronacharya and a scroll of honour.

Dhyanchand Award

- It was instituted in 2002, carries a cash prize of ₹ 10 lakh, a plaque and a scroll of honour.
- This honour is given to those sportspersons who have contributed to sportspersons, and sports by their performance and continue to contribute their promotion for sports even after their retirement from active sporting career.

INTERNATIONAL AWARDS

Nobel Prize

- The most prestigious award of the sweden in the world. It was set-up in 1900 under the will of **Alfred Bernhard Nobel**.
- The Nobel Prizes are presented annually on 10th December (The death anniversary of the founder).
- It is given in the fields of Peace, Literature, Physics, Chemistry, Physiology or Medicine (from 1901) and Economics (from 1969).
- Nobel prize in literature was not given in 2018.

Winners of Nobel Prize from India

Winner	Field	Year
Abhijeet Banerjee	Economics	2019
Kailash Satyarthi	Peace	2014
Venkatraman Ramakrishnan	Chemistry	2009
Amartya Sen	Economics	1998
Subrahmanyan Chandrasekhar	Physics	1983
Mother Teresa	Peace	1979
Hargobind Khurana	Medicine	1968
CV Raman	Physics	1930
Rabindranath Tagore	Literature	1913

Grammy Awards

- It is awarded for the outstanding achievements in the music industry by National Academy for Recording Arts and Sciences, America.
- It was started in 1959 and Pt. Ravi Shankar got this award five times.

Oscar Awards

- It was instituted in 1929, these awards are conferred annually by the Academy of Motion Pictures, Arts and Sciences (USA) in recognition of outstanding contribution in the various fields of film making.
- The Indian films nominated for Oscars are Mother India (1957), Salaam Bombay (1988) and Lagaan (2001).

- Bhanu Athaiya was the first Indian to win Oscar Award in 1982 for costume design in 'Gandhi' movie.

Pulitzer Prize

- It was instituted in 1917 and named after US publisher Joseph Pulitzer.
- It is conferred annually in the United States for the accomplishments in journalism, literature and music.

Ramon Magsaysay Awards

- This award was instituted in 1957 named after Ramon Magsaysay, the former President of Philippines.
- The award is given annually on 31st August, the birth anniversary of Magsaysay, for outstanding contributions in public service, community leadership, journalism, literature and creative arts and international understanding.

Man Booker Prize

- It is the highest literary award of the world.
- It was instituted in 1968 set-up by the Booker Company and the British Pulishers Association along the lines of the Pulitzer Prize of USA.

Gandhi Peace Prize

- It was established in 2nd October, 1994, on the occasion of the 125th birthday anniversary of Mahatma Gandhi, carries a cash prize of ₹ 1 crore.
- Indian Government instituted this annual prize to encourage and promote the significance of Gandhian values over the world.

Exam Pattern Questions

1. Bharat Ratna Award was first awarded in
(a) 1920 (b) 1940 (c) 1950 (d) 1954

2. The first recipient of Bharat Ratna was
(a) CV Raman (b) Rajgopalachari
(c) S. Radhakrishnan (d) All of these

3. Padma Vibhushan is the..... highest National award.
(a) first (b) second (c) third (d) fourth

4. Who is not a recipient of Bharat Ratna 2019?
(a) Nanaji Deshmukh
(b) Bhupen Hazarika
(c) Pranab Mukherjee
(d) APJ Abdul Kalam

5. Who was not the first awardee of Padma Vibhushan in 1954?
(a) Nandlal Bose (b) Zakir Hussain
(c) VK Krishna Menon (d) Abul Kalam Azad

6. Who was not given Padma Vibhushan 2019?
(a) Teejan Bai (b) BM Purandare
(c) AM Naik (d) LC Jain

7. Param Vir Chakra medal is made of
(a) silver (b) gold
(c) bronze (d) steel

8. When was the Param Vir Chakra established?
(a) 1949 (b) 1950
(c) 1952 (d) 1954

9. Who was the first recipient of Param Vir Chakra?
(a) Somnath Sharma (b) Prashan Goyal
(c) MN Singh (d) Ramsunder Das

10. Which is the highest Military award during peace time?
(a) Ashok Chakra (b) Kirti Chakra
(c) Shaurya Chakra (d) None of these

11. Oscar Award is given in the field of
(a) Cinema (b) Science
(c) Literature (d) Music

12. The first recipient of Dadashaheb Phalke award was
(a) Ashok Kumar (b) Devika Rani
(c) Nirupama Rai (d) Guru Dutta

13. Rajiv Gandhi Khel Ratna Award was instituted in
(a) 1960-61 (b) 1970-71
(c) 1980-81 (d) 1991-92

14. Dronacharya Award is given for
(a) Sports (b) Cinema
(c) Literary work (d) Science

15. Arjuna Award is given to
(a) Outstanding sportspersons
(b) Poets
(c) Scientists
(d) Actors

16. The first recipient of Rajiv Gandhi Khel Ratna Award was
(a) K Malleshwari
(b) Viswanathan Anand
(c) Aparna Ghosh
(d) Salim Durrani

17. The first recipient of Dhyan chand lifetime Achievement Award das
(a) Aparna Ghosh (b) Mahavir Singh
(c) A Srinivas Rao (d) Clarence Lobo

18. First Sahitya Akademi Award for Hindi language was given to
(a) Makhanlal Chaturvedi
(b) Rahul Sankrityayan
(c) Narendra Dev
(d) Shiv Pujan Sahai

19. Bharatiya Jnanpith Award was instituted in
(a) 1945 (b) 1951
(c) 1961 (d) 1970

20. What is the cash prize for Jnanpith Award?
(a) ₹ 13 lakh (b) ₹ 12 Lakh
(c) ₹ 10 Lakh (d) ₹ 8 Lakh

21. Maximum Number of Jnanpith Awards are given to which language?
(a) Hindi (b) English
(c) Bengali (d) Malyalam

22. Winner of Nobel Prize of Peace in 2014 from India is
(a) Kailash Satyarthi (b) Amartya Sen
(c) CV Raman (d) V Rama Krishana

23. Who was the first recipient of Noble Prize from India?
(a) CV Raman (b) Rabindranath Tagore
(c) Hargobind Khurana (d) Mother Teresa

24. Man Booker Prize is given by institution of which country?
(a) UK (b) USA
(c) India (d) France

25. Institution of which country gives Ramon Magsaysay Awards annually?
(a) China (b) Philippines
(c) UK (d) USA

Answers

1 *(d)*	2 *(d)*	3 *(b)*	4 *(d)*	5 *(d)*	6 *(d)*	7 *(c)*	8 *(b)*	9 *(a)*	10 *(a)*
11 *(a)*	12 *(b)*	13 *(d)*	14 *(a)*	15 *(a)*	16 *(b)*	17 *(a)*	18 *(a)*	19 *(c)*	20 *(b)*
21 *(a)*	22 *(a)*	23 *(b)*	24 *(a)*	25 *(b)*					

INDIAN ARMY

AGNIVEER

GENERAL SCIENCE

Chapter 01 Units and Measurement

Unit

A fixed amount or number used as a standard of measurement is known as unit.

System of Units

- **MKS** (Metre, Kilogram, Second) Metre is the unit of length, kilogram is the unit of mass and second is the unit of time.

  e.g. Force = mass × acceleration = $kg \times \frac{m}{s^2} = N$

- **CGS** (Centimetre, Gram, Second) Centimetre is the unit of length, gram is the unit of mass and second is the unit of time.

  e.g. Force = mass × acceleration = $g \times \frac{cm}{s^2} = \text{Dyne}$

- **FPS** (Foot, Pound, Second) Foot is the unit of length, pound is the unit of mass and second is the unit of time.

  e.g. Force = mass × acceleration

  $= \text{Pound} \times \frac{\text{Foot}}{s^2} = \text{Poundal}$

- **SI** (System of International Unit) SI system is extended and modified form of MKS system. In this seven fundamental and two complementary units are included.

Units of Some Important Physical Quantities

Units	Physical Quantity
Newton (MKS)	Force
Dyne (CGS)	Force
Poundal (FPS)	Force
Joule (MKS)	Work and Energy
Erg (CGS)	Work and Energy
Foot Poundal (FPS)	Work and Energy
Horse Power	Power
Litre/Gallon	Volume of liquid
Bar	Atmospheric pressure
Light Year	Solar distance
Candela	Luminous intensity
Poise (MKS)	Viscosity
Ohm	Resistance
Ohm metre	Resistivity
Kilowatt or watt	Electric power
Kilowatt hour	Electric energy
Kilogram (MKS)	Mass
Gram (CGS)	Mass
Pound (FPS)	Mass
Metre (MKS)	Length
Centimetre (CGS)	Length
Foot (FPS)	Length
Second (MKS)	Time
Second (CGS)	Time
Second (FPS)	Time
Centigrade	Temperature
Fahrenheit	Temperature
Reaumur	Temperature
Kelvin	Temperature
Volt	Electric potential or potential difference (electromotive force)
Weber	Magnetic flux

Units	Physical Quantity
Oersted	Magnetic intensity
Ampere hour/ Coulomb	Charge
Farad	Electric capacitance
Gauss (CGS)/ Tesla (SI)	Magnetic induction
Henry	Inductance
Electron volt	Energy
Ampere/Coulomb per second	Electric current
Joule and Calorie	Heat

Some Practical Units

1 light year (ly) $= 9.46 \times 10^{15}$ m

1 astronomical unit (AU) $= 1.5 \times 10^{11}$ m

1 fermi (F) $= 10^{-15}$ m

1 angstrom (Å) $= 10^{-10}$ m

1 micron (μ) $= 10^{-6}$ m

1 leap year = 366 days

1 yard = 0.9144 m

Physical Quantities

Anything which can be expressed in numbers is called quantity. A physical quantity is a physical property that can be quantified. On the basis of direction and magnitude physical quantities are of two types

- **Scalar Quantity** A physical quantity which has only its magnitude but no direction is called a scalar quantity.
  e.g. Distance, energy, speed, volume, power, etc.
- **Vector Quantity** A physical quantity which has magnitude as well as direction is called a vector quantity.
  e.g. Displacement, velocity, acceleration, force, etc.

Dimensions of Physical Quantities

- The dimensions of a physical quantity are the power to which the units of base quantities are raised to represent a derived unit of that quantity.
- Dimensional formula of a quantity is expressed in terms of fundamental quantities, mass [M], length [L] and time [T].
  e.g. Force = Mass × Acceleration = $[MLT^{-2}]$.

Some Physical Quantities and Their Dimensional Formula

Physical Quantities	Dimensional Formula
Length	$[M^0][L][T^0] = [M^0LT^0]$
Area = Length × Breadth	$[L \times L] = [L]^2 = [M^0L^2T^0]$
Volume = Length × Breadth × Height	$[L \times L \times L] = [L]^3 = [M^0L^3T^0]$
Velocity = Displacement/Time	$\frac{[L]}{[T]} = [M^0LT^{-1}]$
Acceleration = Velocity/Time	$[LT^{-1}]/[T] = [M^0LT^{-2}]$
Force = Mass × Acceleration	$[M][LT^{-2}] = [MLT^{-2}]$
Work = Force × Displacement	$[MLT^{-2}][L] = [ML^2T^{-2}]$
Kinetic energy = $\frac{1}{2}$ × Mass × (Speed)^2	$[M][LT^{-1}]^2 = [ML^2T^{-2}]$
Potential energy = Mass × Acceleration due to gravity × Height	$[M][LT^{-2}]\ [L] = [ML^2T^{-2}]$
Momentum = Mass × Velocity	$[M]\ [LT^{-1}] = [MLT^{-1}]$

Scientific Instruments

- **Actinometer** It measures intensity of radiation.
- **Ammeter** It measures current.
- **Anemometer** It measures wind velocity.
- **Audiometer** It measures intensity of sound.
- **Altimeter** It measures altitudes in aircraft.
- **Barometer** It measures atmospheric pressure.
- **Calorimeter** It records quantities of heat.
- **Cardiograph** It measures movements of heart.

- **Chronometer** It measures accurate time.
- **Dynamo** It is used to convert mechanical energy into electrical energy.
- **Electrometer** It measures statical electricity by induction.
- **Fathometer** It measures depth of ocean.
- **Galvanometer** It detect presence of current.
- **Hygrometer** It measures humidity in air.
- **Hydrophone** It records sound under water.
- **Lectometer** It measures purity of milk.
- **Microscope** It magnifies objects by lens system.
- **Monometer** It determine the pressure of gas.
- **Microphone** It measures intensity of sound.
- **Micrometer** It measures length upto 10^{-6} m.
- **Radar** It can be used to detect aircrafts, ships, spacecraft, guided missiles, weather information etc.
- **Seismograph** It measures earthquake (seismic) waves.
- **Photometer** It measures intensity of light.
- **Periscope** It is used in the submarines to see water surface.
- **Potentiometer** It is used for measuring internal resistance of a cell or comparing electrical potentials of two cells.
- **Spherometer** It measures small thickness.
- **Stethoscope** It is used for listening the sound produced by heart and lungs.
- **Thermocouple** It is used for measuring temperature.
- **Transformer** It is used to decrease or increase the voltage of an alternating current.
- **Thermometer** It measures temperature.
- **Viscometer** It measures viscosity of liquids.
- **Vernier Callipers** It measures length.
- **Voltmeter** It measures potential difference/voltage.

Exam Pattern Questions

1 Newton is the unit of
(a) force (b) energy
(c) distance (d) displacement

2 MKS stands for
(a) mass- kilogram -second
(b) mass- kelvin- second
(c) metre- kilogram- second
(d) metre- kelvin- second

3 Unit of work in CGS system is
(a) newton (b) joule
(c) foot poundal (d) erg

4 1 pound is equal to
(a) 25.72 g (b) 454 g
(c) 175.32 g (d) 100 g

5 Unit of temperature is/are
(a) centigrade (b) fahrenheit
(c) reaumur (d) All of these

6 1 angstrom (Å) is equal to
(a) 10^{-10} m (b) 10^{-8} m
(c) 10^{+10} m (d) 10^{+8} m

7 1 joule is equal to
(a) 10^{7} erg (b) 10^{5} erg
(c) 10^{3} erg (d) 10^{2} erg

8 SI unit of potential difference is
(a) ampere (b) volt (c) ohm (d) watt

9 SI unit of measurement of frequency is
(a) hertz (b) second
(c) pascal (d) None of these

10 Kilowatt-hour is the unit of
(a) energy (b) potential difference
(c) power (d) time

11 SI unit of frequency is
(a) N (newton) (b) lx (lux)
(c) Hz (hertz) (d) V (volt)

12 $kgms^{-2}$ is the SI unit of
(a) momentum (b) energy
(c) force (d) inertia

13 SI unit used to measure temperature is
(a) fahrenheit (b) centigrade
(c) reaumur (d) kelvin

14 A gold ring weighs 4 carat. In unit of milligram, it is expressed as
(a) 200 mg (b) 800 mg
(c) 400 mg (d) 1000 mg

15 Expression for 10 m/s^2 in terms of km/h^2 will be
(a) 1.30×10^5 km/h^2 (b) 1.30×10^5 km/h^2
(c) 1.30×10^6 km/h^2 (d) 1.30×10^4 km/h^2

16 How many liters are present in one Gallon?
(a) 3.5 (b) 4.54 (c) 1.25 (d) 3.75

17 A light year is the
(a) distance travelled by light in one year
(b) mean distance between earth and sun
(c) year in which light would be maximum
(d) None of the above

18 Which of the following is a scalar quantity?
(a) Displacement (b) Distance
(c) Force (d) Velocity

19 Which of the following is a vector quantity?
(a) Time
(b) Work
(c) Temperature
(d) Momentum

20 Dimension of energy is
(a) $[M^0LT^{-2}]$ (b) $[ML^2T^{-2}]$
(c) $[ML^2T^2]$ (d) $[ML^2T^{-3}]$

21 Dimensional formula of power is
(a) $[M^2L^2T^{-3}]$ (b) $[M^0L^2T^{-2}]$
(c) $[MLT^{-1}]$ (d) $[ML^2T^{-3}]$

22 Which of the following instrument is used to measure intensity of radiation?
(a) Hygrometer (b) Actinometer
(c) Barometer (d) Voltmeter

23 Which instrument is used for recording winds velocity?
(a) Ammeter (b) Altimeter
(c) Anemometer (d) Ainometer

24 Depth of ocean is measured by an instrument called
(a) fathometer (b) lectometer
(c) monometer (d) photometer

Answers

1 *(a)*	2 *(c)*	3 *(d)*	4 *(b)*	5 *(d)*	6 *(a)*	7 *(a)*	8 *(b)*	9 *(a)*	10 *(a)*
11 *(c)*	12 *(c)*	13 *(d)*	14 *(b)*	15 *(a)*	16 *(b)*	17 *(a)*	18 *(b)*	19 *(d)*	20 *(b)*
21 *(d)*	22 *(b)*	23 *(c)*	24 *(a)*						

Chapter 02 Mechanics : Motion and Its Laws

Mechanics

The branch of Physics dealing with the study of motion of an object is called mechanics.

Rest

If an object does not change its position with respect to time, then it is said to be at rest.

Motion

If an object changes its position with respect to time, then it is said to be in motion.

- **One Dimensional Motion** A particle is said to be in one dimensional motion when the motion is linear along a line. In this motion only one of the three position co-ordinates (x, y, z) changes with time. e.g. A bus moving on a road.
- **Two Dimensional Motion** 2 D motion is a study of motion where the position needs to be specified by two independent parameters. In this motion only two of three position co-ordinates changes with time.
  e.g. Planets revolving around the sun.
- **Three Dimensional Motion** 3D motion is the study of motion where the position is specified by three independent parameters. In this motion all three position coordinates changes with time.
  e.g. Flying kite, an aeroplane in the sky.

Basic Terms Related to Motion

- **Distance** The total length of the path covered by a moving object is called distance.
- **Displacement** The shortest distance between the initial and final position of the moving object is called the displacement of the object.
  If x_1 and x_2 be the initial and final positions of object, then displacement, $s = x_2 - x_1$
- **Speed** The distance travelled by an object per unit time is called speed of the object.
  $$\text{Speed} = \frac{\text{Distance}}{\text{Time}}$$
- **Velocity** The displacement of an object per unit time is called velocity.
  $$\text{Velocity } (v) = \frac{\text{Displacement}}{\text{Time}}$$
- **Acceleration** The change in velocity per unit time is called the acceleration.
  $$\text{Acceleration } (a) = \frac{\text{Change in velocity}}{\text{Time taken}} = \frac{\Delta v}{\Delta t}$$
- **Retardation** Negative rate of change in velocity is called retardation (negative acceleration).

Uniform and Non-uniform Motion

- If an object covers equal distance in equal intervals of time, then its motion is said to be uniform motion.
- If an object covers an equal distance in equal interval of time, then its motion is said to be non-uniform motion.

Equations of Motion

When an object moves along a straight line with uniform acceleration, then its velocity, acceleration and distance covered in given time can be related by a set of equations called equations of motion.

(i) $v = u + at$ (ii) $s = ut + \frac{1}{2}at^2$

(iii) $v^2 = u^2 + 2as$

Circular Motion

If an object moves around a fixed point in circular path, then its motion is called circular motion.

- **Angular Displacement** It is defined as the angle through which an object moves on a circular path. It is the anlge in Radian, between the initial and final position. $\theta = \Delta s/r$,

  where Δs = length of arc and r = radius of circular path.
- **Angular Velocity** The time rate of change of angular displacement is called angular velocity.

  Its unit is rads^{-1}.

$$\omega = \frac{\Delta\theta \text{ (Angular displacement)}}{\Delta t \text{ (Time)}}$$

- **Angular Acceleration** Rate of change of angular velocity is called angular acceleration.

Force

- Force is a push or pull which can change the position or direction of a body.
- In circular motion, a force is directed towards the centre of the circle is called **centripetal force**.

$$F_c = \frac{mv^2}{r}$$

- **Centrifugal force** is a pseudo force. It is always equal and opposite to centripetal force.

Inertia

The property of an object to resist any change in its state of motion or rest is called inertia. It is the friction force arising out of inertial reaction.

Newton's Laws of Motion

- **First Law** If a body is in rest or in uniform motion along a straight line, then it will remain in same state until and unless an external force is applied on it. This law is also called law of inertia.
- **Second Law** The rate of change of momentum of an object is directly proportional to the force applied on it. This law defined as

  Force, $F = ma$

  The unit of force is kg-ms^{-2} or Newton.
- **Third Law** Every action have equal and opposite reaction and they act on two different bodies.

  Action = – Reaction

Momentum

- The product of the mass and velocity of a body is called the linear momentum of the body. Its SI unit is kg-ms^{-1}.

  Momentum (p) = Mass × Velocity

$$p = mv$$

- Direction of momentum is same as that of velocity.

Law of Conservation of Momentum

It states that 'the total momentum of a system remains constant, till an external force is applied on it'.

Momentum of system, p = constant, if $F = 0$.

Impulse

If a force acts on a body for a very short time Δt, then the product of force and time is called the impulse.

Unit of impulse is N-s.

$$I = F \times t$$

Friction

It is a force which opposes the relative motion of the two bodies when one body actually moves or tries to move over the surface of another body.

Rotational Motion

A motion of a body is said to be rotational motion when it rotates in circular path.

Torque

The turning effect of a force on a body is known as the moment of force or torque.

$$\text{Torque} = Fd$$

where, F = Force

and d = Perpendicular distance of force from the axis of rotation.

Moment of Inertia

A quantity that measures the inertia to rotational motion of the body is called rotational inertia or moment of inertia of the body.

Moment of inertia, $I = \Sigma mr^2$

where, m = mass of body and r = perpendicular distance from axis of rotation.

Exam Pattern Questions

1 The branch of Physics which deals with the study of motion of an object is called
(a) mechanics (b) electronics
(c) thermodynamics (d) None of these

2 If a person is sitting on a chair for 1 h, then what is the state of that person during that 1 h?
(a) Motion (b) Vibration
(c) Rest (d) Circular

3 A person standing at ground on earth with respect to mars it is in
(a) motion (b) rest
(c) oscillation (d) None of these

4 A billiard ball moving over the billiard table is an example of
(a) motion in a straight line
(b) motion in a plane
(c) motion in a space
(d) None of the above

5 An object travels 15m in 2 s and then another 15m in 3s. What is the total distance covered by the object?
(a) 15m (b) 30m
(c) 5m (d) 10m

6 The distance travelled by a body cannot be
(a) positive (b) negative
(c) zero (d) Both (b) and (c)

7 An insect starts moving on a ring from a point A and after 10 s, it complete a circle and reaches at A. Then, displacement covered by that insect is
(a) zero (b) πr
(c) $2\pi r$ (d) None of these

8 Displacement can be
(a) zero (b) positive
(c) negative (d) All of these

9 Change in position in a particular direction of an object is called
(a) acceleration (b) displacement
(c) velocity (d) force

10 The distance travelled and the magnitude of displacement are equal, when body moves in
(a) a straight line (b) a circle
(c) a square (d) projectile

11 Speed of an object can always be
(a) zero (b) negative
(c) positive (d) one

12 Which of the following is correct?
(a) $\text{Speed} = \dfrac{\text{Distance}}{\text{Time}}$
(b) $\text{Speed} = \text{Distance} \times \text{Time}$
(c) $\text{Speed} = \dfrac{\text{Time}}{\text{Distance}}$
(d) $\text{Speed} = \dfrac{\text{Distance}}{(\text{Time})^2}$

13 If an object covers equal distance in equal interval of time, then its speed is said to be
(a) zero speed (b) uniform speed
(c) non-uniform speed (d) fix speed

14 How does the path of an object look like when it is in uniform motion?
(a) Circular (b) Rectangular
(c) Straight (d) *Zig-zag*

15 An object travels 25 m in 4 s and then another15 m in 1 s, what is the average speed of the object?
(a) 5 ms^{-1} (b) 6 ms^{-1}
(c) 7 ms^{-1} (d) 8 ms^{-1}

16 If u is the initial velocity and v is the final velocity of an object, then average velocity of the object is
(a) $\frac{v}{2}$ (b) $\frac{u}{2}$
(c) $\frac{v+u}{2}$ (d) zero

17 The rate of change of velocity is
(a) speed (b) acceleration
(c) power (d) momentum

18 What is the acceleration of a body moving with uniform velocity?
(a) Positive (b) Negative
(c) Zero (d) None of these

19 The acceleration of a car that speeds up from 12m/s to 30 m/s in 15 s is
(a) 2.4 m/s^2 (b) 1.2 m/s^2
(c) 2 m/s^2 (d) 5.2 m/s^2

20 Negative acceleration of a body is called
(a) momentum (b) force
(c) displacement (d) retardation

21 The relation between initial velocity u, final velocity v and acceleration a is
(a) $v-u=at$ (b) $v+u=at$
(c) $v^2-u^2=at$ (d) $v^2+u^2=at$

22 Which one of the following is the set of equation of motion?
(a) $v=u+at,\ s=ut-\frac{1}{2}at^2,\ v^2=u^2-2as$
(b) $v=u+at,\ s=ut+\frac{1}{2}at^2,\ v^2=u^2+2as$
(c) $v=u-at,\ s=ut+\frac{1}{2}at^2,\ v^2=u^2+2as$
(d) $v=u-at,\ s=ut-\frac{1}{2}at^2,\ v^2=u^2+2as$

23 The working of washing machine is based on
(a) frictional force (b) weak force
(c) nuclear force (d) centrifugal force

24 When a ball of stone is whirled around at the end of a string and is rotated, then what is pull force of string called?
(a) Friction force (b) Centrifugal force
(c) Gravitational force (d) None of these

25 The centrifugal force on a body moving in a circle of radius r is
(a) $F=mv$ (b) $F=\frac{mr}{v^2}$
(c) $F=mr^2$ (d) $F=\frac{mv^2}{r}$

26 The measure of inertia is
(a) density (b) pressure
(c) mass (d) force

27 The inertia of an object tends to cause the object
(a) to increase its speed
(b) to decrease its speed
(c) to resist any change in its state of motion
(d) to decelerate due to friction

28 The Newton's first law is also called
(a) law of energy (b) law of momentum
(c) law of force (d) law of inertia

29 Second law of motion gives the definition of
(a) velocity (b) force
(c) acceleration (d) mass

30 A body of mass 3 kg moves with acceleration of 5 ms^{-1} when a force (F) is applied on it. The value of F is
(a) 15 N (b) $\frac{3}{5}$ N
(c) $\frac{5}{3}$ N (d) 8 N

31 Rocket works on the principle of conservation of
(a) conservation of mass
(b) conservation of energy
(c) conservation of momentum
(d) conservation of velocity

32 According to the third law of motion, action and reaction
(a) always act on the same body
(b) always act on different bodies in opposite directions
(c) have same magnitude and direction
(d) act on either body at normal to each other

33 The momentum of an object is
(a) $p = mv$ (b) $p = mv^2$
(c) $p = \frac{m}{v}$ (d) $p = \frac{m^2}{v}$

34 The direction of momentum is same as that of
(a) mass (b) displacement
(c) velocity (d) None of these

35 The product of force and time is called
(a) momentum (b) inertia
(c) work (d) impulse

36 The SI unit of torque is
(a) N (b) N-m
(c) $\frac{\text{N}}{\text{m}}$ (d) $\frac{\text{m}}{\text{N}}$

37 Moment of inertia of a body is given by
(a) $I = Mr$
(b) $I = Mr^2$
(c) $I = M^2r$
(d) $I = M^2r^2$

Answers

1 *(a)*	2 *(c)*	3 *(a)*	4 *(b)*	5 *(b)*	6 *(d)*	7 *(a)*	8 *(d)*	9 *(b)*	10 *(a)*
11 *(c)*	12 *(a)*	13 *(b)*	14 *(c)*	15 *(d)*	16 *(c)*	17 *(b)*	18 *(c)*	19 *(b)*	20 *(d)*
21 *(a)*	22 *(b)*	23 *(d)*	24 *(b)*	25 *(d)*	26 *(c)*	27 *(c)*	28 *(d)*	29 *(b)*	30 *(a)*
31 *(c)*	32 *(b)*	33 *(a)*	34 *(c)*	35 *(d)*	36 *(b)*	37 *(b)*			

Chapter 03 Work, Power and Energy

Work

- When a body is displaced by applying a force on it in the direction of applied force, then work is said to be done.

  Work = Force × Displacement
- If there is an angle θ between the direction of force and direction of displacement, then

  Work, $W = Fs\cos\theta$
- The SI unit of work is newton-meter or joule and CGS unit is erg. It is a scalar quantity.
- Work can be positive, negative or zero.

Power

- The rate of doing work by a body is called power.

$$\text{Power} = \frac{\text{Work done}}{\text{Time}}$$

- The SI unit of power is watt (W) or joule per second. It is a scalar quantity. Another unit of power is horse power (HP).

$$1\ \text{HP} = 746\ \text{watt},\quad 1\ \text{kW} = 10^3\ \text{watt}$$

$$1\ \text{MW} = 10^6\ \text{watt}$$

Note kWh is a unit of energy; not of power.

Energy

- The capacity of doing work is called energy.
- Its SI unit is joule and CGS unit is erg.

  A larger unit of energy is kilo joule,

  i.e. $1 \text{ kJ} = 10^3 \text{ J}$.
- **Kinetic Energy** The energy which is possessed by an object due to its motion is called kinetic energy (KE). Its SI unit is joule (J).

$$\text{KE} = \frac{1}{2}mv^2.$$

  (where, m is the mass of the body moving with uniform velocity v)
- **Potential Energy** The energy possessed by a body due to its position, state configuration or shape is called potential energy (PE).

$$\text{PE} = mgh$$

Law of Conservation of Energy

It states that, energy can neither be created nor be destroyed. It can only be transformed from one form to another. The total energy before and after the transformation always remains constant.

$$\text{PE} + \text{KE} = \text{constant} \quad \text{i.e. } mgh + \frac{1}{2}mv^2 = k$$

Einstein 's Mass–Energy Relation

According to Einstein, neither mass nor energy of the universe is conserved but they are interconvertible. The conversion is expressed by the equation,

$E = mc^2$, where $c = 3 \times 10^8$ m/s (speed of light).

Commercial Unit of Energy

The unit joule is too small, so it is inconvenient to express large quantity of energy in joule. A bigger unit called kWh is used to express large quantity of energies. It is called commercial unit of energy.

Some Practical Units of Energy

Unit	Symbol	Equivalence (in joule)
Erg	erg	10^{-7}
Calorie	cal	4.2
Kilowatt hour	kWh	3.6×10^6
Electron volt	eV	1.6×10^{-19}

Transformation of Energy

- In a heat engine, heat energy changes into mechanical energy.
- In the electric bulb, the electric energy is converted into light energy.
- In burning coal, oil etc., the chemical energy changes into heat energy.
- In solar cell, solar energy changes into electrical energy.
- In playing sitar, mechanical energy changes into sound energy.
- In microphone, sound energy changes into electrical energy.
- In loudspeaker, electrical energy changes into sound energy.
- In battery, chemical energy changes into mechanical energy.
- In electric motor, electrical energy changes into mechanical energy.
- In a photocell, light energy is converted into electrical energy.
- In dynamo, mechanical energy is converted into electrical energy.

Exam Pattern Questions

1 Which of the following is correct?
(a) Work = Force × Displacement
(b) Work = Force / Displacement
(c) Work = Displacement / Force
(d) None of the above

2 What is the unit of work?
(a) Newton (b) Pascal
(c) Newton-meter (d) Watt

3 The work of an object can be
(a) positive (b) negative
(c) zero (d) All of these

4 The work done on an object does not depend upon the
(a) displacement
(b) applied force
(c) angle between force and displacement
(d) initial velocity of an object

5 Work done against gravity is
(a) positive (b) zero
(c) maximum (d) negative

6 The unit of work is joule. The other physical quantity that has same unit is
(a) power (b) velocity (c) energy (d) force

7 In case of negative work, the angle between the force and displacement is
(a) 0° (b) 45° (c) 90° (d) 180°

8 The work done by a girl carrying a school bag of 3 kg on her back and moving 200 m on levelled road will be
(a) 6×10^3 J (b) 6 J
(c) 0.6 J (d) 0

9 1 Joule is equal to
(a) 10^5 erg (b) 10^7 erg
(c) 10^{10} erg (d) 10^2 erg

10 The rate of doing work is called
(a) power (b) energy
(c) momentum (d) time

11 Which one of the following is unit of power?
(a) Watt (b) Horse power
(c) Joule per second (d) All of these

12 One horse power is equal to
(a) 10^3 W (b) 746 W (c) 674 W (d) 10^2 W

13 A lamp consumes 1000 J of electrical energy in 10 s. The power is given by
(a) 100 W (b) 10 W
(c) 1000 W (d) 10000 W

14 What is the smallest unit of power?
(a) Watt (b) Kilowatt
(c) Megawatt (d) Horse power

15 The capacity of doing work is called
(a) energy (b) force
(c) momentum (d) power

16 The CGS unit of energy is
(a) joule (b) erg
(c) watt (d) None of these

17 1 kilo joule energy equals to
(a) 10 J (b) 10^2 J (c) 10^3 J (d) 10^4 J

18 The energy stored in a watch spring is
(a) kinetic energy (b) potential energy
(c) heat energy (d) chemical energy

19 Energy that is produced commercially from coal is called
(a) light energy (b) kinetic energy
(c) thermal energy (d) potential energy

20 Potential energy and kinetic energy are types of
(a) electrical energy (b) magnetic energy
(c) thermal energy (d) mechanical energy

21 In order to do work, energy is
(a) transferred or converted
(b) lost
(c) used up (d) lost or transferred

22 When a body falls freely towards the earth, then its total energy
(a) increases (b) decreases
(c) remains constant
(d) first increase and then decreases

23 Which one of the following is not a unit of energy?
(a) Joule (b) Newton-metre
(c) Kilowatt (d) Kilowatt-hour

24 Water stored in a dam possesses
(a) no energy (b) electrical energy
(c) kinetic energy (d) potential energy

25 A stone is dropped from the roof of a house towards ground. When will be the kinetic energy of stone maximum?
(a) Just after it drops
(b) Just before reaching the ground
(c) Just after touching the ground
(d) After covering the half distance

26 Which of the following is the cleanest source of energy?
(a) Bio fuel (b) Fossil fuel
(c) Nuclear power (d) Wind energy

27 Which of the following is correct?
(a) 1 kWh = 3.6×10^6 J (b) 1 kWh = 3.6×10^5 J
(c) 1 kWh = 3.6×10^4 J (d) 1 kWh = 3.6×10^3 J

28 A body is falling from a height h. After it has fallen a height $\frac{h}{2}$, it will possess
(a) only potential energy
(b) only kinetic energy
(c) half potential and half kinetic energy
(d) more kinetic and less potential energy

29 Name the type of energy stored in spring.
(a) Kinetic energy
(b) Nuclear energy
(c) Potential energy
(d) Gravitational energy

30 The ratio of kinetic energy of a car and a truck having the same speed of 60 ms^{-1} and masses in the ratio 1 : 4 will be
(a) 1 : 2 (b) 4 : 1
(c) 1 : 4 (d) 2 : 1

31 A heat engine converts
(a) mechanical energy into electrical energy
(b) heat energy into mechanical energy
(c) light energy into sound energy
(d) sound energy into electrical energy

32 A photoelectric cell converts
(a) mechanical energy into electrical energy
(b) heat energy into mechanical energy
(c) light energy into chemical energy
(d) light energy into electrical energy

33 A dynamo is used to convert
(a) mechanical energy into electrical energy
(b) electrical energy into mechanical energy
(c) electrical energy into magnetic energy
(d) magnetic energy into mechanical energy

Answers

1 *(a)*	2 *(c)*	3 *(d)*	4 *(d)*	5 *(d)*	6. *(c)*	7 *(d)*	8 *(d)*	9 *(b)*	10 *(a)*
11 *(d)*	12 *(b)*	13 *(a)*	14 *(a)*	15 *(a)*	16. *(b)*	17 *(c)*	18 *(b)*	19 *(c)*	20 *(d)*
21 *(a)*	22 *(c)*	23 *(c)*	24 *(d)*	25 *(b)*	26. *(d)*	27 *(a)*	28 *(c)*	29 *(c)*	30 *(c)*
31 *(b)*	32 *(d)*	33 *(a)*							

Chapter 04 Gravitation and Properties of Matter

Gravitation

Every body in the universe attracts other bodies by a force called force of **Gravitation**. The gravitational force of the earth is called **gravity**.

Universal Law of Gravitation

The force of attraction between two objects is directly proportional to the product of their masses and inversely proportional to the square of distance between them.

$$F \propto \frac{m_1 m_2}{r^2} \Rightarrow F = \frac{G m_1 m_2}{r^2}$$

where, G = universal gravitational constant
$= 6.67 \times 10^{-11} \text{Nm}^2/\text{kg}^2$

Free Fall

Whenever objects fall towards the earth under the earth's gravitational force alone,then these are called freely falling objects and such fall is called free fall.

Acceleration Due to Gravity (g)

- Acceleration produced in a body due to force of gravity is called acceleration due to gravity (g) and its value is 9.8 m/s^2.

  $$g = GM/R^2$$

  where, G = gravitation constant, M = mass of earth

  and R = radius of earth.
- Acceleration due to gravity is independent of shape, size and mass of the body.
- The value of g on the moon is (1/6)th of that on the earth surface.
- The value of g is maximum at pole and minimum at equator.

Equations of Motion Under Gravity

Equations of motion for the object moving under the influence of gravitational force of the earth are

(i) $v = u + gt$ (ii) $h = ut + \frac{1}{2}gt^2$

(iii) $v^2 = u^2 + 2gh$

where, u = initial velocity, v = final velocity
and h = height of the object

Kepler's Laws of Planetary Motion

- All planets move around the sun in elliptical orbits having the sun at one foci of the orbit.
- The areal speed of a planet around the sun is constant.
- The square of the period of revolution (T) of any planet around the sun is directly propor- tional to the cube of its mean distance (a) from the sun.
  i.e. $T^2 \propto a^3$

Mass and Weight

- The total amount of matter contained in an object is called mass.
- The weight (w) of an object is the force with which it is attracted towards the earth, i.e. $w = mg$.
  Its SI unit is Newton (N) and it acts in vertically downward direction.

General Properties of Matter

- **Elasticity** It is the property of material of a body by virtue of which the body acquires its original shape and size after the removal of deforming force.

- A force, which changes the configuration of a body is called a deforming force. Steel is more elastic than rubber.

- **Stress** The internal restoring force acting per unit area of cross-section of the deformed body is called stress. Its SI unit is N/m^2 or pascal.
- **Strains** The change is length, volume, shape of the body per unit of the original value under the application of the deforming force is called strain. Strain is unitless quantity.

  i.e. $\text{Strain} = \dfrac{\text{Change in length}}{\text{Original length}}$
- **Fluid** The substances which can flow when an external force is applied on it, is called fluid. e.g. Liquids and gases.
- **Pressure** Pressure (p) is defined as force (F) acting normally on unit area (A) of the surface $p = F/A$.

  Its unit is N/m^2 also called pascal.
- **Atmospheric Pressure** The gaseous envelope surrounding the earth is called atmosphere and the pressure exerted by atmosphere is called atmospheric pressure.
  - It is maximum at the surface of earth and goes on decreasing as we move up into earth's atmosphere.
  - The value of atmospheric pressure on the surface of earth at sea level is called one atmosphere (1 atm) and is nearly equal to $1.013 \times 10^5\ Nm^{-2}$.
  - SI unit of atmospheric pressure is Nm^{-2} or pascal and CGS unit is $Dyne/cm^2$.
  - Atmospheric pressure is also measured in mm or in cm of mercury column. It is also measured in torr.

    where 1 torr = 1 mm of mercury
  - The unit of atmospheric pressure used for metreological purpose is called bar.

    1 bar = 10 Pa

    and 1 millibar $= 10^{-3}$ bar $= 100$ Pa
- **Density** Mass (m) per unit volume (V) is known as density (d). i.e. $d = \dfrac{m}{V}$.

  It is a scalar quantity having SI unit kg/m^3.
- The relative density of a substance is the ratio of its density to that of water at 4°C.

  $\text{Relative density} = \dfrac{\text{Density of substance}}{\text{Density of water at } 4°C}$

Note Density of water at 4°C is $1 \times 10^3\ kg/m^3$ and density of ice is $0.9\ g/cm^3$.

Pascal's Law

It states that a pressure applied to fluid in a closed container is transmitted equally to every point of the fluid and the walls of the container.

Buoyancy

The upward force exerted by the liquid on the objects immersed in it, is called upthrust or buoyant force and this phenomena is called buoyancy.

Archimedes' Principle

When an object is fully or partially immersed in a liquid, it experiences an upward force that is equal to the weight of the fluid displaced by it.

Weight of displaced fluid =

Weight of object in air – Weight of object in fluid

Floating or Sinking

Objects having density less than that of the liquid in which they are immersed, float on the surface of the liquid. If the density of the object is more than the density of the object in which it is immersed, then it sinks in the liquid.

Volume of sinking part of the body

$$= \frac{\text{Mass of solid}}{\text{Density of liquid}}$$

Surface Tension

- It is the tendency of liquid surfaces to shrink into the minimum surface area possible.
- Its SI unit is N/m or J/m^2. It is a scalar quantity.

- It is measured as the force acting per unit length of imaginary line drawn on the free surface of liquid.
  Surface tension $= \frac{\text{Force}}{\text{Length}}$
- Small liquid drops are spherical due to the property of surface tension.

Viscosity

It is the property of liquid by virtue of which it opposes the relative motion between its adjacent layers. Viscosity of an ideal gluid is zero.

Exam Pattern Questions

1 The gravitational force of the earth is called
(a) gravitational acceleration
(b) gravity
(c) buoyancy
(d) thrust

2 Who defined the law of gravitation?
(a) Newton (b) Archimedes
(c) Galileo (d) Faraday

3 The gravitational force for two objects having masses m_1, m_2 respectively and distance r is
(a) $F = \frac{G\, m_1 m_2}{r^2}$ (b) $F = \frac{G\, m_1^2 m_2^2}{r}$
(c) $F = \frac{G\, m_1 m_2}{r}$ (d) $F = \frac{G\, m_1^2 m^2{}_2}{r^2}$

4 What is the numerical value of G?
(a) $4.67 \times 10^{-11}\,\text{Nm}^2/\text{kg}^2$
(b) $5.67 \times 10^{-11}\,\text{Nm}^2/\text{kg}^2$
(c) $6.67 \times 10^{-11}\,\text{Nm}^2/\text{kg}^2$
(d) $7.67 \times 10^{-11}\,\text{Nm}^2/\text{kg}^2$

5 The law of gravitation is applicable to bodies which are
(a) only big (b) only small
(c) only medium size (d) big or small

6 Planets are bind to sun, because of
(a) nuclear force
(b) gravitational force
(c) electric force
(d) All of the above

7 All freely falling bodies in vacuum have the same
(a) velocity (b) speed
(c) acceleration (d) force

8 The value of acceleration due to gravity (g) is
(a) $9\ \text{m/s}^2$ (b) $8\ \text{m/s}^2$
(c) $9.8\ \text{m/s}^2$ (d) $8.8\ \text{m/s}^2$

9 Which one of the following is correct for gravitational acceleration (g)?
(a) $g = \frac{GM^2}{R}$ (b) $g = \frac{R}{GM}$
(c) $g = \frac{G^2M}{R}$ (d) $g = \frac{GM}{R^2}$

10 Acceleration due to gravity of a body is independent of
(a) shape (b) size
(c) mass (d) All of these

11 Intensity of gravitational field of the earth is maximum at
(a) poles (b) equator
(c) centre of the earth (d) surface

12 The value of g is minimum at
(a) poles (b) equator
(c) surface of the earth (d) centre of the earth

13 The value of g is zero at
(a) poles
(b) equator
(c) surface of the earth
(d) centre of the earth

14 Who gave laws of planetary motion?
(a) Kepler (b) Newton
(c) Galileo (d) Archimedes

15 According to Kepler's law, which one of the following is correct?
(a) $r \propto T$ (b) $r^2 \propto T^2$
(c) $r^2 \propto T^3$ (d) $r^3 \propto T^2$

16 A ball is dropped from a height (h) with some initial speed (u), then the second equation of motion becomes

(a) $h = ut + \frac{1}{2}gt^2$ (b) $h = \frac{1}{2}gt^2$

(c) $h = ut$ (d) $h = \frac{1}{2}ut$

17 A stone is released from the top of a tower of height 19.6 m. Calculate its final velocity just before touching the ground.

(a) 9.8 m/s (b) 19. 6 m/s
(c) 39.2 m/s (d) 4.9 m/s

18 The weight of a person in freely falling lift under action of gravity is

(a) zero (b) becomes higher
(c) becomes lower (d) None of these

19 The weight of an object in gravitational field is

(a) $w = mg$ (b) $w = m^2 g$

(c) $w = mg^2$ (d) $w = mg^{-1}$

20 A glass ball and a solid steel ball are droped simultaneously from the 5th floor of a building. The one which reaches the ground first will be

(a) glass ball
(b) steel ball
(c) Both reach simultaneously
(d) Cannot say anything

21 The common name for all liquids and gases is

(a) solid (b) fluid
(c) matter (d) None of these

22 Unit of pressure is

(a) newton (b) pascal (c) volt (d) watt

23 Pins and nails are made to have pointed end because

(a) it transmits very small pressure
(b) it transmits a large pressure
(c) it provide a large area
(d) None of the above

24 Which one of the following is correct relation for density (d) and volume (V)?

(a) $d \propto V$ (b) $d \propto \frac{1}{V}$

(c) $d \propto V^2$ (d) $d \propto \frac{1}{V^2}$

25 Increase in pressure at one point of the enclosed liquid in equilibrium at rest is transmitted equally to all other points. This is as per

(a) impulse
(b) conservation of momentum
(c) Ohm's law
(d) Pascal's law

26 Which of the following is unit of atmospheric pressure?

(a) Bar (b) Torr (c) Nm^{-2} (d) All of these

27 Buoyancy depends on

(a) density (b) volume (c) weight (d) force

28 An object weighs 10 N in air, when immersed fully in water, it weighs only 8N. The weight of the liquid displaced by the object will be

(a) 2N (b) 8N (c) 10N (d) 12 N

29 When a piece of ice floating on surface of water in a glass melts completely, then the level of water

(a) increases (b) decreases
(c) remains the same (d) None of these

30 A boat floating in a water tank is carrying a number of stones, if the stones were unloaded into water, then the water level

(a) increases (b) decreases
(c) remains same (d) data is insufficient

31 Small liquid drops are spherical due to

(a) pressure (b) density
(c) surface tension (d) force

32 Poise is the unit of

(a) pressure (b) surface tension
(c) viscosity (d) None of these

Answers

1 *(b)*	2 *(a)*	3 *(a)*	4 *(c)*	5 *(d)*	6 *(b)*	7 *(b)*	8 *(c)*	9 *(d)*	10 *(d)*
11 *(a)*	12 *(b)*	13 *(d)*	14 *(a)*	15 *(d)*	16 *(a)*	17 *(b)*	18 *(a)*	19 *(a)*	20 *(c)*
21 *(b)*	22 *(b)*	23 *(b)*	24 *(b)*	25 *(d)*	26 *(d)*	27 *(a)*	28 *(a)*	29 *(c)*	30 *(b)*
31 *(c)*	32 *(c)*								

Chapter 05

Heat and Temperature

Heat

It is a form of energy, also known by thermal energy, which flows from a higher temperature body to a lower temperature body when they are placed in contact.

- Its SI unit is joule and practical unit is calorie.

  1 calorie = 4.18 joule

- 1 calorie is the quantity of heat required to raise the temperature of 1 g of water by 1°C.

Methods of Heat Transmission

There are three methods of heat transmission

- **Conduction** It is the transfer of heat energy without actual movement of the particles of medium.
- **Convection** It is the transfer of heat energy by movement of a mass of substance from one place to another by actual movement of molecules.
- **Radiation** It is the transfer of heat energy that comes from the sun and travels in the form of electromagnetic waves.

Temperature

It is a quantity that expresses the degree of hotness and coldness of a body. The flow of heat from one body to another body is due to their temperature difference.

Measurement of Temperature

The device which measures the temperature of the body is called thermometer.

Different scales for measuring temperature

Name of Scales	Lower point	Upper Point	No. of Division
Celsius or centigrade scale	0°C	100°C	100
Fahrenheit scale	32°F	212°F	180
Reaumur scale	0°R	80°R	80
Kelvin scale	273K	373 K	100
Rankin scale	492°Ra	672°Ra	180

Relation Between Various Temperature Scales

$$\frac{C}{100} = \frac{F-32}{180} = \frac{K-273}{100}$$

$$= \frac{R}{80} = \frac{Ra-492}{180}$$

- – 40° is the temperature at which Celsius and Fahrenheit thermometers read same.
- The normal temperature of human body is 98.6°F or 37° C.
- At 574.25°, the Fahrenheit and Kelvin Scales read the same.

Note The measurement of temperature closed to 0 K, is known as cryogenics, while dealing with the measurement of very high temperature is called Pyrometry.

Latent Heat

Latent heat is the amount of heat used to change the state of matter, without changing its temperature.

Specific Heat

- Specific heat is the amount of heat required to raise the temperature of a unit mass of the substance by 1°C.
- Its unit is J/kg-°C. Specific heat capacity of water is 4200 J/kg °C.

Black Body

A body which can absorb all Radiations of each wavelength at any temperature, which are incident on it is known as a black body.

Newton's Law of Cooling

The rate of cooling of a body is directly proportional to the temperature difference of body and its surrounding.

Heat Engine

- Heat engine is a device which converts heat into mechanical work.
- A heat engine consists of three parts
  - Source of heat at higher temperature
  - Working substance
  - Sink of heat at lower temperature

Efficiency of Heat Engine

The efficiency of heat engine is defined as the ratio of net work done per cycle by the engine to the total amount of heat absorbed per cycle by the working substance from the source.

Exam Pattern Questions

1 Heat is a form of
(a) temperature (b) collision
(c) average velocity (d) energy

2 1 calorie is equal to
(a) 4J (b) 5J
(c) 4.18J (d) 5.18J

3 'Cryogenics' is a science dealing with
(a) high temperature (b) low temperature
(c) friction and water (d) growth of crystals

4 The normal temperature of human body is
(a) 30°C (b) 35°C (c) 37°C (d) 40°C

5 The celsius temperature is a/an
(a) relative temperature
(b) absolute temperature
(c) specific temperature
(d) approximate temperature

6 Which one of the following is correct?
(a) $\frac{C}{5} = \frac{F-32}{9}$ (b) $\frac{C}{9} = \frac{F-32}{5}$
(c) $\frac{F}{5} = \frac{C-32}{9}$ (d) $\frac{F}{9} = \frac{C-32}{5}$

7 The temperature which has the same reading on both fahrenheit and celsius scales is
(a) 40°C (b) – 40°C (c) 35°C (d) – 35°C

8 Pure water freezes at
(a) 0°F (b) 30°F (c) 32°F (d) None of these

9 At what temperature the fahrenheit or kelvin scale would be same?
(a) 574.25° (b) 475.25° (c) 754.25° (d) 254.75°

10 On which of the following scales of temperature, the temperature is never negative ?
(a) Celsius (b)Fahrenhiet (c) Reaumur (d) Kelvin

11 The temperature of a room is 77°F. What would it be on the celsius scale?
(a) 25° C (b) 75° C (c) 32° C (d) 45° C

12 Metal tea pots have wooden handles because
(a) wood is a bad conductor of heat
(b) it prevents electric shock
(c) it give beauty to the pots
(d) it is hygienic

13 The spreading of air freshner in a room follows the law of
(a) conduction (b) convection
(c) radiation (d) discharge

14 Tea in a cattle when put on fire gets hot as a whole, due to
(a) conduction (b) radiation
(c) convection (d) None of these

15 Energy travels from sun to earth through
(a) conduction (b) convection
(c) radiation (d) All of these

16 Heat is transmitted from higher temperature to lower temperature through the actual motion of the molecules in
(a) conduction (b) convection
(c) radiation (d) None of the above

17 The atmosphere is heated mainly by
(a) insolation (b) conduction
(c) radiation (d) convection

18 Woolen clothes keep the body warm because
(a) wool is a bad conductor
(b) wool increases the temperature of the body
(c) wool absorbs radiant heat from other object
(d) wool rejects heat from the outer objects

19 What is the natural and largest source of heat?
(a) Sun (b) Coal
(c) Moon (d) Wood

20 Which of the following is a good conductor of heat?
(a) Mica (b) Asbestos
(c) Celluloid (d) Paraffin wax

21 What changes will happen to a bowl of ice and water kept at exactly zero degree celsius?
(a) All ice will melt
(b) All water will become ice
(c) No change will happen
(d) Only some ice will melt

22 The heat energy absorbed or released at constant temperature per unit mass for change of state is
(a) specific heat
(b) latent heat
(c) Both specific heat and latent heat
(d) None of the above

23 Specific heat of water is
(a) 24000 J/kg-°C (b) 4200 J/kg-°C
(c) 5200J/kg-°C (d) 3500 J/kg-°C

24 If specific heat of a substance is infinite, it means
(a) heat is given out
(b) heat is taken in
(c) no change in temperature takes place whether heat is taken in or given out
(d) All of the above

25 Water is used to cool radiators of engine because
(a) of its lower density
(b) it is easily available
(c) it is cheap
(d) it has high specific heat

26 A perfectly black body
(a) absorbs all the incident radiation
(b) allow all the incident radiation to pass through it
(c) reflects all the incident radiation
(d) has its surface coated with lamp black or graphite.

27 Heat engine converts
(a) heat energy into mechanical work
(b) mechanical work into heat energy
(c) heat energy into thermal energy
(d) None of the above

Answers

1 *(d)*	2 *(c)*	3 *(b)*	4 *(c)*	5 *(c)*	6 *(a)*	7 *(b)*	8 *(c)*	9 *(a)*	10 *(d)*
11 *(a)*	12 *(a)*	13 *(b)*	14 *(c)*	15 *(c)*	16 *(b)*	17 *(c)*	18 *(a)*	19 *(a)*	20 *(a)*
21 *(c)*	22 *(b)*	23 *(b)*	24 *(c)*	25 *(d)*	26 *(a)*	27 *(a)*			

Chapter 06 Wave Motion and Sound

Wave

A wave is a disturbance which propagates energy from one place to the other place without the transport of matter.

Types of Waves

Waves are of two types, i.e. mechanical wave and electromagnetic wave

- **Mechanical Waves** The waves which require material medium (solid, liquid or gas) for their propagation are called mechanical waves or elastic waves. e.g. Sound wave, water wave, jump rope wave etc.
- **Electromagnetic Waves** The waves which do not require medium for their propagation, i.e. which can propagate even through the vacuum are called electromagnetic wave. e.g. Radio wave, light wave, X-ray, gamma (γ) rays, etc.

Note

- Transverse waves are mechanical waves in which movement of particles is in perpendicular direction to the wave motion.
- Longitudinal waves are the mechanical waves in which particles move in the direction of wave motion.

Terms Related to Waves

- **Amplitude** The maximum displacement of a vibrating particles of medium from its mean position is called amplitude.
- **Wavelength** The distance between any two nearest particles of the medium, vibrating in the same phase is called wavelength.
- **Time Period** It is defined as the time taken by the wave to travel a distance equal to one complete wave (or oscillation).
- **Frequency** The number of vibrations completed by the particle in one second is known as frequency, i.e. $f = \dfrac{1}{\text{Time period } (T)}$.

  SI unit of frequency is Hertz.

Sound

Sound is a form of energy which produces the sensation of hearing in our ears. It is a mechanical wave. It need a medium to propagate. It can not travel through vacuum. It is measured in decibel.

The speed of sound is maximum in solids and minimum in gases.

Medium	Speed of Sound
Air	332 m/s
Water	1483 m/s
Iron	5130 m/s

Compression and Rarefaction

- Compressions are the regions, where the particles of sound are crowded together.
- Rarefactions are the regions of low pressure, where particles of sound are spread apart.

Characteristics of Sound

- **Pitch** Pitch is the characteristic of a sound that depends on the frequency received by a human ear.

  A sound wave of high frequency has high pitch and a sound wave of low frequency has low pitch.
- **Loudness** Loudness of a sound depends on the amplitude of the vibrating body producing sound. It depends on the sensitivity of human ear.

- **Quality or Timbre** The quality of sound is that characteristics of sound which enables us to distinguish one sound from another having the same pitch and loudness.
- **Echo** Echo is a repetition of sound due to the reflection of original sound by a large obstacle. The minimum distance between the source and obstacle for echo is 17 m.
- **Reverberation** The persistence of a sound in a big hall due to repeated reflection from the walls, ceiling and floor of the hall is known as reverberation.

Range of Hearing

- The **audible range** of sound to human beings is 20 Hz to 20000 Hz .
- The sound having frequency lesser than 20 Hz is called **infrasonic sound**. It can not be heard by human beings. Earthquake and some animals; like whales, elephants and rhinoceroses produce infrasonic sound of frequency 5 Hz.
- The sound having frequency higher than 20000 Hz is called **ultrasonic sound**. It cannot be heard by human beings. Dog can hear ultrasonic sound of frequency up to 50,000 Hz.

Beats

- When two sound waves of equal amplitudes and nearly equal frequencies are produced simultaneously, then the intensity of resultant sound wave increases and decreases with time. This change in the intensity of sound is called phenomenon of beats.
- Beat frequency is equal to the difference in frequencies of two sound sources.

SONAR

- SONAR stands for Sound Navigation and Ranging.
- It is a device using ultrasonic waves to measure the distance, direction and speed of under water objects.

Doppler's Effect in Sound

- Whenever there is a relative motion between a source of sound and listener; the apparent frequency of sound heard by the listener is different from the actual frequency of sound. This phenomenon is called doppler's effect.
- It is observed both in mechanical and electromagnetic waves.

Electromagnetic Spectrum

The orderly arrangement of electromagnetic waves in increasing or decreasing order of wavelength or frequency is called electromagnetic spectrum.

Spectrum of Electromagnetic Waves

Name of Waves	Frequency (in Hz)	Discoverer	Source	Uses
Gamma rays	10^{21}-10^{19}	Becquerel and Curie	Nuclear changes in the radioactive nuclides such as U, Th etc.	In food industry to kill micro-organisms, for the treatment of tumour and cancer, to produce nuclear reaction
X-rays	10^{19}-10^{16}	Roentgen	When highly energetic electrons are stopped by a heavy metal target of high melting point	In surgery to detect fracture, diseased organs, stones in body, etc, in engineering to detect fault and crack on bridges, at metro station to detect metal or explosive material, in scientific research

Name of Waves	Frequency (in Hz)	Discoverer	Source	Uses
Ultraviolet rays	10^{16}-7.5×10^{14}	Ritter	Sunlight, arc lamp or spark	To kill the bacteria of many diseases, in burglar alarm, to sterilise surgical instruments
Visible light waves	7.5×10^{14} -3.7×10^{14}	Newton	Sunlight, white hot bodies	In electric bulbs, sodium lamp, fluorescent tube, etc, to find stuff to eat
Infrared waves	3.7×10^{14}-10^{11}	Herschel	Lamp with thoriated filament	In satellite for army purpose, weather forecasting, solar cells, solar cooker, therapeutic purpose by doctors
Micro waves	10^{11}-10^{7}	Hertz	Electric circuit	In radar and long distance communication, for cooking purpose, to measure the speed of vehicle, cricket ball etc.
Radio waves	below 10^{7}	Marconi	Electric circuit	Transmitter, TV waves

Exam Pattern Questions

1 Which one of the following is/are type/types of wave?
(a) Mechanical wave (b) Electromagnetic wave
(c) Both (a) and (b) (d) None of these

2 The waves which require material medium for their propagation are called
(a) microwaves (b) electromagnetic waves
(c) mechanical waves (d) None of these

3 The waves which do not require material medium for their propagation are called
(a) electromagnetic waves (b) sound waves
(c) mechanical waves (d) longitudinal waves

4 The maximum displacement of a vibrating body from its mean position is called
(a) amplitude (b) frequency
(c) time period (d) None of the above

5 The movement of membrane of a table is a
(a) transverse wave (b) longitudinal wave
(c) electromagnetic wave (d) pressure wave

6 Vibrations in a body produce
(a) current (b) sound (c) density (d) pressure

7 Longitudinal wave cannot travel through
(a) vacuum (b) solid (c) liquid (d) gas

8 In which medium velocity of sound is maximum?
(a) Metals (b) Air (c) Water (d) Polymer

9 Sound cannot pass through
(a) water (b) steel (c) air (d) vacuum

10 Among the following materials sound travel fastest in
(a) steel (b) air (c) vacuum (d) water

11 The speed of sound in air is
(a) 232 m/s (b) 332 m/s (c) 143 m/s (d) 0 m/s

12 On which scale loudness of sound is measured?
(a) Decibel (b) Hertz
(c) Volt (d) Watt

13 Note is a sound
(a) of mixture of several frequencies
(b) of mixture of two frequencies only
(c) of a single frequency
(d) always unpleasent to listen

14 Sound travels in air, if
(a) particles of medium travel from one place to another
(b) there is no moisture in the atmosphere
(c) disturbance moves
(d) Both particles as well as disturbance travel from one place to another

15 In which one of the following, we measured amplitude of a sound wave?
(a) Hertz (b) Decibel
(c) Metre (d) None of these

16 The distance between two consecutive compressions is called
(a) wavelength (b) frequency
(c) intensity (d) pitch

17 Pitch of sound is determined by its
(a) speed (b) amplitude
(c) frequency (d) loudness

18 Which one of the following is correct for the frequency of a sound wave?
(a) Frequency $\propto$ Time period
(b) Frequency $\propto$ (Time period)^2
(c) Frequency $\propto \frac{1}{\text{Time period}}$
(d) Frequency $\propto \frac{1}{(\text{Time period})^2}$

19 The frequency of sound wave is measured in
(a) metre (b) second (c) hertz (d) mega

20 A key of a mechanical piano struck gently and then struck again but much harder this time. In the second case
(a) sound will be louder but pitch will not be different
(b) sound will be louder and pitch will also be higher
(c) sound will be louder but pitch will be lower
(d) Both loudness and pitch will remain unaffected

21 Loudness of sound is depend on
(a) frequency (b) amplitude
(c) velocity (d) wavelength

22 Voice of which of the following is likely to have minimum frequency?
(a) A man (b) A woman
(c) Baby girl (d) Baby boy

23 The minimum distance between the source and obstacle for echo is
(a) 15 m (b) 16 m (c) 17 m (d) 18 m

24 The persistence of a sound in a big hall due to repeated reflection from walls, ceiling, floor is known as
(a) echo (b) ultrasound
(c) reverberation (d) superposition

25 The hearing range of human ears
(a) 20 Hz to 20 kHz (b) less than 20 Hz
(c) more than 20 kHz (d) 20 Hz to 25000 Hz

26 What are the sound waves of frequencies less than 20 Hz?
(a) SONAR
(b) audible sound
(c) infrasonic sound
(d) ultrasonic sound

27 An object moving with a speed greater than that of sound, is said to have
(a) infrasonic speed
(b) ultrasonic speed
(c) supersonic speed
(d) None of these

28 Earthquake produces which kind of sound before the main shock wave begins?
(a) ultrasound (b) infrasound
(c) audible sound (d) None of these

29 Infrasound can be heard by
(a) dog (b) bat
(c) rhinoceros (d) human beings

30 Ultrasound can be heard by
(a) elephant (b) bat
(c) rhinoceros (d) human beings

31 Elephants can communicate to many kilometers due to large ears, which receives sound of
(a) short wavelength
(b) long wavelength
(c) high frequency
(d) low speed

32 In SONAR, we use
(a) audible wave (b) infrasonic wave
(c) ultrasonic wave (d) radio wave

33 Full form of SONAR is
(a) Sound Navigation and Ranging
(b) Sound Near and Ranging
(c) Sound Normal and Rear
(d) None of the above

34 Doppler's effect is the motion related to change in
(a) frequency of sound
(b) wavelength of sound
(c) velocity of sound
(d) time period of sound

35 When a motorist approaches the policeman, the pitch of the horn of motor car
(a) increases (b) decreases
(c) remains same (d) become zero

36 The Doppler's effect is effective in
(a) mechanical wave (b) electromagnetic wave
(c) Both (a) and (b) (d) None of the above

37 Match the following

	List I (Medium)		List II (Speed of sound)
A.	Air	(i)	1483 m/s
B.	Water	(ii)	5130 m/s
C.	Iron	(iii)	316 m/s
D.	Oxygen	(iv)	332 m/s

Codes

	A	B	C	D
(a)	(i)	(ii)	(iii)	(iv)
(b)	(ii)	(iii)	(iv)	(i)
(c)	(iii)	(iv)	(i)	(ii)
(d)	(iv)	(i)	(ii)	(iii)

38 Green house effect is the heating up of the earth's atmosphere which is due to
(a) the ultraviolet rays
(b) γ-rays
(c) the infrared rays
(d) X-rays

Answers

1 *(c)*	2 *(c)*	3 *(a)*	4 *(a)*	5 *(a)*	6 *(b)*	7 *(a)*	8 *(a)*	9 *(d)*	10 *(a)*
11 *(b)*	12 *(a)*	13 *(a)*	14 *(a)*	15 *(c)*	16 *(a)*	17 *(c)*	18 *(c)*	19 *(c)*	20 *(c)*
21 *(b)*	22 *(a)*	23 *(c)*	24 *(c)*	25 *(a)*	26 *(c)*	27 *(c)*	28 *(b)*	29 *(c)*	30 *(b)*
31 *(b)*	32 *(c)*	33 *(a)*	34 *(a)*	35 *(a)*	36 *(c)*	37 *(d)*	38 *(c)*		

Chapter 07 Light

Light
Light is a form of energy which produces sensation of sight and makes the surrounding objects visible to us. The speed of light is maximum in vacuum i.e. 3×10^8 m/s.

Ray of Light
The path of light energy from one point to another point is known as a **ray of light**.

Reflection of Light
The phenomenon of bouncing back of light rays in the same medium on striking the smooth surface is known as **reflection of light**.

Laws of Reflection
- The incident ray, the reflected ray and the normal at the point of incidence all lie in the same plane.
- The angle of incidence is equal to the angle of reflection, i.e. $\angle i = \angle r$.

Note Silver metal is one of the best reflectors of light.

Refraction of Light
The bending of the ray of light while passing from one medium to other medium is called refraction.

Laws of Refraction
- The incident ray, the refracted ray and normal all lies in the same plane.

- The ratio of $\sin\angle i$ and $\sin\angle r$ remains constant for a pair of media.

$$\frac{\sin\angle i}{\sin\angle r} = \mu \text{ (constant)}$$

This law is known as Snell's law. The constant μ is known as refractive index.

Critical Angle

The angle of incidence in a denser medium for which the angle of refraction in rarer medium becomes 90° is called the critical angle.

Critical angle of glass is 41.1°.

Total Internal Reflection (TIR)

- The phenomenon due to which a ray of light, while travelling from optical denser medium to rarer medium, gets reflected into the same medium at the surface of separation is called total internal reflection.
- The working of optical fibre, endoscopy, optical illusion of water (mirage), sparkling of diamond, all are based on total internal reflection.

Scattering of Light

- The reflection of light from an object in all direction is called scattering of light. Blue colour of sky occur due to scattering of light.
- The path of a beam of light while passing through a colloidal solution is called Tyndall effect. It is due to scattering of light.

Atmospheric Refraction

- The refraction of light due to the layers present in the atmosphere is known as atmospheric refraction.
- Twinkling of stars, advance sunrise and delayed sunset, stars seems higher than they actually are, all are based on atmospheric refraction.

Mirror

Mirror is a polished surface like glass, which reflects almost all the light that is incident on it. Mirrors are of two types

- **Plane Mirror** If the reflecting surface of a mirror is plane, then it is called a plane mirror.
- **Spherical Mirror** If the reflecting surface of the mirror is curved inwards or outwards, then it is called a spherical mirror. Spherical mirror are of two types
  - **Concave Mirror** A spherical mirror whose reflecting surface is inwards and outer surface is polished is called concave mirror or converging mirror. Image formed by concave mirror is usually real and inverted, virtual and erect.
  - **Convex Mirror** A spherical mirror whose outer surface is reflecting and inner surface is polished is called convex mirror or diverging mirror. Image formed by convex mirror is always erect and virtual.

Mirror Formula $\Rightarrow \frac{1}{v} + \frac{1}{u} = \frac{1}{f}$

Here, v = distance of image

u = distance of object

and f = focal length.

Focal length, $f = \frac{\text{Radius of curvature } (R)}{2}$

Terms Related to Spherical Mirrors

- **Centre of Curvature** Centre of curvature of a spherical mirror is the centre of the imaginary sphere of which the mirror is a part, It is marked by *C*.
- **Radius of Curvature** Radius of curvature of a spherical mirror is the radius of imaginary sphere of which the mirror is a part.
- **Pole** Pole of the spherical mirror is the mid-point of its reflecting surface.
- **Principal Axis** The principal axis of a spherical mirror is the line joining the pole and centre of curvature.
- **Principal Focus of a Spherical Mirror** It is a point on the principal axis of the mirror at which the light rays coming parallel to principal axis, after reflection actually meet.

It is represented by F. For a concave mirror, the focus is in front of the mirror, while for a convex mirror, the focus is behind the mirror.

Focal Length The distance between pole and principal focus of a spherical mirror is called its focal length. It is represented by f.

Lens

Lens is a transparent medium bounded by two surface in which one or both surfaces are spherical.

- **Convex lens** It is thicker at the centre and thinner at its end. A convex lens is also known as converging lens.
- **Concave lens** It is thinner at the centre and thicker at its end. A concave lens is also known as diverging lens.

Lens Formula, $\frac{1}{v} - \frac{1}{u} = \frac{1}{f}$

Magnification

- The ratio of height of image (h_i) to height of object (h_o) is called linear magnification.

i.e. $m = \frac{h_i}{h_o}$.

- Linear magnification is positive, when image formed is virtual and linear magnification is negative, when image formed is real.

Power of Lens

- The ability of a lens to converge or diverge light ray is known as power of lens (P). Its unit is Diopter (D). i.e. $P = \frac{100}{\text{Focal length (cm)}}$
- Power and focal length are negative for concave lens.
- Power and focal length are positive for convex lens.

Human Eye

- It consist of a convex lens of focal length of approximately 2.5 cm.
- Ciliary muscles hold the lens in position and helps to adjust the focal length of lens.
- Retina is the light sensitive surface on which image is formed.
- Accommodation is the ability of the eye to focus near and far objects.
- Least distance of distinct vision for normal eye is 25 cm.
- In **myopia** or **short sightedness**, nearby objects are seen clearly but far object cannot be seen.
- **Myopia** is corrected by concave lens.
- **Hypermetropia** or long sightedness eye can see far objects clearly but not nearby objects.
- Hypermetropia is corrected by convex lens.
- In **presbyopia** our eyes gradually lose the ability to see things clearly up close with age.
- Sometimes a person may suffer from both myopia and hypermetropia. This can be corrected by using both convex or concave lenses.
- **Cataract** is a condition in which crystalline lens of eye becomes milky and cloudy due to growth of membrane over it. It generally occurs among people at old age. This causes partial or complete loss of vision. It is possible to restore vision through cataract surgery.

Exam Pattern Questions

1 The value of speed of light is
(a) 3×10^5 m/s
(b) 3×10^8 m/s
(c) 3×10^3 m/s
(d) 3×10^6 m/s

2 The phenomenon of bouncing back of light rays in the same medium is called
(a) refraction
(b) deviation
(c) reflection
(d) diffraction

3 Which one of the following is best reflector of light?
(a) Glass (b) Water (c) Paper (d) Silver

4 A periscope works on the principle of
(a) reflection
(b) refraction
(c) total internal reflection
(d) diffraction

5 The bending of the ray of light passing from one medium to other medium is called
(a) refraction (b) reflection
(c) scattering (d) None of these

6 Light can travel in
(a) air only (b) vacuum only
(c) Both air and vacuum (d) None of these

7 Rainbow formation is due to
(a) absorption of sunlight by water droplets
(b) diffusion of sunlight through water droplets
(c) ionisation of water droplets
(d) refraction and reflection of sunlight by water droplets

8 Light travels slower in glass than in air because
(a) refractive index of air is less than that of glass
(b) refractive index of air is greater than that of glass
(c) density of glass is greater than that of air
(d) density of glass is less than that of air

9 An object in a pond seems raised due to
(a) reflection (b) refraction
(c) polarisation (d) total internal reflection

10 At critical condition the angle of refraction is
(a) 45° (b) 30° (c) 60° (d) 90°

11 The phenomenon of reflection back of incident light in the denser medium is called
(a) scattering (b) total internal reflection
(c) diffraction (d) dispersion

12 Optical fibres are based on the phenomenon of
(a) interference
(b) dispersion
(c) diffraction
(d) total internal reflection

13 What is the reason for formation of mirage in desert?
(a) Refraction of light
(b) Reflection of light
(c) Total internal reflection of light
(d) None of the above

14 The phenomenon of light associated with the appearance of blue colour of the sky is
(a) interference (b) reflection
(c) refraction (d) scattering

15 When a strong beam of light is passed through a colloidal solution, the light will
(a) be scattered (b) pass unchanged
(c) be absorbed (d) be reflected

16 A star appears twinkling in the sky because of
(a) diffraction of light by atmosphere
(b) refraction of light by atmosphere
(c) scattering of light by atmosphere
(d) None of the above

17 Which of the following is not caused by atmospheric refraction of light?
(a) Twinkling of stars at night
(b) Sun appearing higher in the sky that it is actually
(c) Sun becoming visible two or three minutes before actual sunrise
(d) Sun appearing red at sunset

18 Red is used as an emergency or danger signal as
(a) it is a striking colour
(b) its wavelength is the longest
(c) it is scattered
(d) it has very high energy

19 The splitting of different colours of light in a prism is
(a) reflection of light (b) dispersion of light
(c) diffraction of light (d) refraction of light

20 The spread in colours in a rainbow on sky is primarily due to
(a) dispersion of sunlight
(b) reflection of sunlight
(c) refraction of sunlight
(d) total internal reflection of sunlight

21 No matter how far you stand from a mirror, your image appears erect. The mirror is likely to be
(a) plane (b) concave
(c) convex
(d) Either plane or convex

22 Convex mirror are used as a rear view mirror in motorcycle because
(a) it forms real image
(b) it forms erect image
(c) it forms smaller image as compared with object
(d) All of the above

23 Shaving mirror is
(a) convex (b) concave
(c) plane (d) parabolic

24 Which type of mirror is used in the headlights of vehicles?
(a) Plane mirror (b) Concave mirror
(c) Convex mirror (d) Parabolic mirror

25 An object is placed at a distance of 10 cm from a convex mirror of focal length 15 cm. Find the position.
(a) 5 cm (b) 6 cm
(c) 10 cm (d) 20 cm

26 The focal length (f) of spherical mirror is related to radius of currvature (R) as
(a) $f = R$ (b) $f = 2R$
(c) $f = \frac{R}{2}$ (d) $f = R^2$

27 Which one of the following materials cannot be used to make a lens?
(a) Water (b) Glass (c) Plastic (d) Clay

28 A concave lens always forms
(a) a real image
(b) a virtual image
(c) an image type which depends on object characteristics
(d) an image type which depends on lens curvature

29 Which of the following has a diverging properties?
(a) Convex lens (b) Concave lens
(c) Plane mirror (d) Concave mirror

30 A convex lens of focal length of 20 cm form an image at 30 cm, then the distance of object is
(a) 60 cm (b) 40 cm
(c) −60 cm (d) −40 cm

31 Linear magnification is
(a) $\frac{\text{height of image}}{\text{height of object}}$ (b) $\frac{\text{height of object}}{\text{height of image}}$
(c) $\frac{\text{distance of image}}{\text{distance of object}}$ (d) $\frac{\text{distance of object}}{\text{distance of image}}$

32 Human eye has a focal length of
(a) 2 cm (b) 2.5 cm (c) 25 cm (d) 20 cm

33 The least distance of distinct vision for eye is
(a) 25 cm (b) 20 cm (c) 50 cm (d) 25 cm

34 A person suffering from myopia are advised to use
(a) convex lens (b) concave lens
(c) plano-conve lens (d) plano-concave lens

35 The human eye can focus objects at different distances by adjusting the focal length of eye lens. This is due to
(a) Presbyopia (b) accommodation
(c) near sightedness (d) far sightedness

36 The change of focal length of eye lens is caused by action of
(a) pupil (b) retina (c) ciliary muscles (d) iris

37 Hypermetropia or long sightedness can be corrected by using
(a) Bi-focal lens (b) cylindrical lens
(c) concave lens (d) convex lens

38 Myopia is the same as
(a) near sightedness (b) astigmatism
(c) presbyopia (d) long sightedness

39 A person cannot see distinctly objects kept beyond 2m. This defect can be corrected by using a lens of power
(a) +0.5 D (b) −0.5 D
(c) + 0.2 D (d) −0.2 D

Answers

1 *(b)*	2 *(c)*	3 *(d)*	4 *(a)*	5 *(a)*	6 *(c)*	7 *(d)*	8 *(a)*	9 *(b)*	10 *(d)*
11 *(b)*	12 *(d)*	13 *(c)*	14 *(d)*	15 *(a)*	16 *(b)*	17 *(d)*	18 *(b)*	19 *(b)*	20 *(a)*
21 *(d)*	22 *(c)*	23 *(b)*	24 *(b)*	25 *(b)*	26 *(c)*	27 *(d)*	28 *(b)*	29 *(b)*	30 *(c)*
31 *(a)*	32 *(b)*	33 *(a)*	34 *(b)*	35 *(b)*	36 *(c)*	37 *(d)*	38 *(a)*	39 *(b)*	

Chapter 08 Electricity

Electric Charge

Electric charge is a physical quantity which is defined by excess or deficiency of electrons on a body. Its SI unit is coulomb (C). Charge of one electron is -1.6×10^{-19} C.

Coulomb's Law

The force of attraction or repulsion between two stationary point charge is directly proportional to the product of their charges and inversely proportional to the square of distance between them, $F = \frac{Kq_1 q_2}{r^2}$

Electric Field

The space in the surrounding of any charge in which its influence can be experienced by other charge is called electric field.

Electric Current

Electric current is defined as the rate of flow of electric charge.

$$I = \frac{\text{Charge}(q)}{\text{Time}(t)}$$

The SI unit of electric current is ampere (A).

Direct and Alternating Current

- An electric current whose magnitude and direction do not change with time, is called direct current (DC).
- An electric current whose magnitude changes continuously and direction changes periodically is called alternating current (AC).

Note Electric current is measured by a device called ammeter. It is a low resistance device which is always connected in series.

Electric Potential and Potential Difference

- **Electric potential** is defined as the amount of work done when a unit positive charge is moved from infinity to a point in an electric field. Its SI unit is volt (V).

  i.e. $V = W / q$
- **Potential difference** is defined as the work done per unit charge in moving a unit positive charge from one point (V_1) to other point (V_2).

  $$\Delta V = V_2 - V_1$$

EMF

- It is equivalent to the potential difference between the terminals of a electric battery when no current is drawn from the cell.

Ohm's Law

- According to Ohm's law, the potential difference across an ideal conductor is proportional to the current through it.
- The constant of proportionality is called the resistance R. Ohm's law is given by $V = IR$ where, V is the potential difference between two points which include a resistance R and I is the current flowing through the resistance.

Electrical Resistance

- The obstruction offered by any conductor in the path of flow of current is called its electrical resistance.

$$R = \frac{V}{I}$$

- The SI unit of resistance R is ohm (Ω).
- At a given temperature resistance of a conductor depends on its (i) length (l) (ii) cross-section area (A) (iii) nature of the material of the conductor.

i.e. $$R \propto \frac{l}{A} \Rightarrow R = \frac{\rho l}{A}$$

Resistivity

- Resistivity (ρ) of a conductor is the resistance of a conductor of unit length and unit area of cross-section. Its unit is ohm-meter.
- Resistivity of a substance does not depend upon its length or thickness. It depends only on the nature of substance.

Combinations of Resistors

In an electric circuit, resistors may be connected in **series arrangement**, in which total resistance $R_S = R_1 + R_2 + R_3 + \ldots$

and in **parallel arrangement** total resistance will be

$$\frac{1}{R_P} = \frac{1}{R_1} + \frac{1}{R_2} + \frac{1}{R_3} + \ldots$$

Note Electrical appliances in household circuits are connected in parallel combination.

Heating Effect of Electric Current

- When an electric current is passed through a high resistance wire like nichrome wire, then the wire becomes very hot and produces heat.
  This is called the heating effect of current.
- The heating effect is obtained by the transformation of electrical energy into heat energy.

where, V is voltage, I is current and t is time.

$$H = I^2 Rt = \frac{V^2}{R} t = VIt$$

Electric Energy

The work done by the source of electricity in maintaining the flow of current through the circuit is called electric energy.

i.e. $$E = VIt = I^2 Rt = \frac{V^2}{R} t$$

Electrical energy is measured in kWh.

[1 kWh $= 3.6 \times 10^6$ J]

Electric Power

The rate at which electric energy is consumed is called electrical power,

i.e. $$P = VI = \frac{V^2}{R} = I^2 R$$

SI unit of power is watt (W). Kilowatt, Megawatt and Horse power are other units of power.

Electric Fuse

Fuse is used as a safety device in household circuits and is based on heating effect of current. It is connected in series with the mains supply.

A fuse consists of an alloy of lead and tin which has appropriate melting point.

Fuse helps to protect the electric elements (appliances) from hazards caused by heavy current.

Electric Bulb

It is an electric device based on heating effect of electric current. An electric bulb has a filament made of tungsten. Tungsten has a high resistivity and a high melting point (3380°C).

Conductors

Those materials which allow electricity to pass through them are called conductors. e.g. Silver, iron, copper, etc.

Insulator

A material which offers very high resistance to the flow of electrons or electric current in an electric circuit is known as insulator. These material do not allow electricity to pass through them. e.g. Rubber, dry wood and plastic.

Domestic Electric Circuit

The domestic supply circuit consists of three types of wires

- live wire having red insulation,
- neutral wire having black insulation and
- earth wire having green insulation.

If the live wire and neutral wire come in contact either directly or *via* conducting wire, then the situation is called short circuiting.

Superconductivity

Superconductivity is the phenomenon in which electrical resistance of certain materials become zero at very low temperatures.

Mercury will acts as superconductor at a temperature of 4.2 K.

Earthing

To avoid risk of electrical shock, the metal body of appliances is earthed. In earthing connection, the metal case of the appliance is connected to the earth (i.e. zero potential) by means of a metal wire called earth wire.

Exam Pattern Questions

1 The rate of flow of electric charge is called
(a) electric current (b) potential
(c) voltage (d) resistance

2 Ampere (A) is the SI unit of
(a) voltage (b) current
(c) charge (d) resistance

3 A closed path is required for the flow of
(a) electron (b) charge
(c) current (d) All of these

4 Electric potential of a charge (q) is defined as
(a) $V = qW$ (b) $V = \frac{q}{W}$
(c) $V = \frac{W}{q}$ (d) None of these

5 How much work is done in moving a charge of 3 C across two points having a potential difference of15 V?
(a) 15 J (b) 3 J
(c) 45 J (d) 50 J

6 The work done per unit charge in moving a unit positive charge from one point to other point is called
(a) work (b) potential difference
(c) current (d) None of these

7 Name the physical quantity whose unit is J/C.
(a) Electric potential (b) Current
(c) Voltage (d) Resistance

8 Calculate the potential difference between two terminals of a battery, if 100 J of work is required to transfer the charge of 20 C from one terminal of the battery to the other.
(a) 10 V (b) 20 V
(c) 5 V (d) 2.5 V

9 A device that helps to maintain a potential difference across a conductor is given by
(a) battery (b) ammeter
(c) voltmeter (d) resistor

10 Ohm's law stated that
(a) $I = VR$ (b) $V = IR$
(c) $R = VI$ (d) $VIR =$ constant

11 Ohm's law defines
(a) resistance
(b) current only
(c) voltage only
(d) Both current and voltage

12 Electrical resistivity of a given metallic wire depends upon
(a) its length (b) its thickness
(c) its shape (d) nature of the material

13 The resistivity does not change, if
(a) the material is changed
(b) the temperature is changed
(c) the shape of the resistor is changed
(d) Both material and temperature are changed

14 A wire of resistivity ρ is pulled to double its length. Its new resistivity will be
(a) doubled (b) tripled
(c) half (d) remain same

15 A battery of 9 V is connected in series with resistors of 0.2 Ω, 0.3 Ω, 0.4 Ω, 0.5 Ω and 12 Ω, respectively. Then, how much current will flow through 12 Ω resistor?
(a) 6.7 A (b) 0.67 A
(c) 7.6 A (d) 0.76 A

16 A galvanometer is used to
(a) measure potential difference
(b) measure amount of current flowing
(c) measure electric power of the current
(d) detect direction of current

17 On which of the following no 'plus' or 'minus' sign is marked?
(a) A battery (b) An ammeter
(c) A resistor (d) A voltmeter

18 The cord of an electric heater does not glow, while heating element does, because
(a) cord has lesser resistance than heating element.
(b) cord has higher resistance than heating element.
(c) cord is light weight than heating element.
(d) cord is of longer length than heating element.

19 320 J of heat is produced in 10s in a 2 Ω resistor. The amount of current flowing through the resistor is
(a) 3 A (b) 4 A
(c) 0.5 A (d) 2 A

20 An electric quantity, which determine the rate at which energy is delivered by current, is given by
(a) heat (b) power
(c) potential (d) resistance

21 Amount of energy delivered by a power of one kilowatt in one hour
(a) kilogram second (b) kilowatt hour
(c) kilowatt second (d) watt hour

22 Unit of electric power may also be expressed as
(a) volt-ampere (b) kilowatt-hour
(c) watt-second (d) joule-second

23 Safety fuse wire used in domestic electrical appliances is made of metal of low
(a) resistance (b) melting point
(c) specific gravity (d) conductance

24 A fuse wire is made of
(a) an alloy of tin and lead
(b) an alloy of tin and copper
(c) an alloy of tin and aluminium
(d) an alloy of nickel and chromium

25 The nature of fuse wire is
(a) high resistance and low melting point
(b) high resistance and high melting point
(c) low resistance and high melting point
(d) low resistance and low melting point

26 A good conductor while carrying current is
(a) negatively charged (b) positively charged
(c) electrically neutral
(d) alternately charge positive and negative

27 The one that is a good conductor of electricity in the following list of solids is
(a) graphite (b) diamond
(c) sodium fluoride (d) sodium chloride

28 Which of the following material is the best conductor ?
(a) Copper (b) Aluminium
(c) Iron (d) Silver

29 Insulations around wire are damaged due to
(a) less current (b) less voltage
(c) high current (d) high voltage

30 The earth wire of a cable is connected to
(a) the outer metallic body of the appliance
(b) the fuse of the appliance
(c) the filament of the appliance
(d) short circuitry of the appliance

31 In all the electric appliances, the switches are put in the
(a) live wire (b) earth wire
(c) neutral wire (d) All of these

32 All electric wire are well insulated for purpose of safety with some
(a) iron cover (b) glass cover
(c) plastic cover (d) wood cover

33 Wire maintained at zero potential by connecting it to earth at power station itself is called
(a) earth/ground wire (b) live wire
(c) neutral wire (d) delta wire

34 Electrical resistance of certain material become zero at very low temperature is called
(a) conduction (b) charging
(c) superconductivity (d) None of these

Answers

1 *(a)*	2 *(b)*	3 *(d)*	4 *(c)*	5 *(c)*	6 *(b)*	7 *(a)*	8 *(c)*	9 *(a)*	10 *(b)*
11 *(d)*	12 *(d)*	13 *(c)*	14 *(d)*	15 *(b)*	16 *(d)*	17 *(c)*	18 *(a)*	19 *(b)*	20 *(b)*
21 *(b)*	22 *(a)*	23 *(b)*	24 *(a)*	25 *(a)*	26 *(c)*	27 *(a)*	28 *(d)*	29 *(c)*	30 *(b)*
31 *(a)*	32 *(c)*	33 *(c)*	34 *(c)*						

Chapter 09 Magnetism

Magnet

- A naturally occuring ore of iron (magnetite) attracts small pieces of iron, steel, cobalt, nickel towards it is called magnetism.
- Magnet is a material which attracts substance containing iron, nickel, cobalt and their alloys, by producing magnetic field. When a magnet is suspended freely it rests in a particular direction (North-South).
- A magnet has two poles–North pole and South pole.
- Magnetic substances are the substances that are attracted by magnet. e.g. Iron, nickel, etc.
- Non-magnetic substances are the substances that are not attracted by magnet. e.g. Wood, paper, aluminium, etc.

Permanent Magnet

- The magnets which do not lose their magnetism with normal treatment are called permanent magnets. Permanent magnet is made of steel.
- The materials which retain their magnetism for a long time are called hard magnetic materials.

Poles of Magnet

- A bar magnet suspended freely pointing towards North-South directions have two parts in two directions, which are called poles of magnet.
- When poles of two magnets are brought close together, they exert force on each other.
- Similar poles (South-South or North-North) repel each other and dissimilar poles attract each other.
- The imaginary line joining the two poles of a magnet is defined as the magnetic axis.
- The strength of a pole to attract magnetic materials towards it, is known as pole strength.

Magnetic Field

- The area surrounding the magnet in which another magnet experience a force on it, is called magnetic field.
- The unit of magnetic field is newton/ampere-metre or weber/metre^2 or tesla.
- The smaller unit of magnetic field is gauss. 1 Tesla $= 10^4$ gauss.

Direction of Magnetic Field

Direction of the magnetic field produced by a current carrying conductor is given by Maxwell's right hand thumb rule.

Direction of force acting on a current carrying conductor is given by Fleming's left hand rule.

Magnetic Field Lines

- Magnetic lines of force are imaginary lines in the magnetic field, which shows the direction of magnetic field.
- The magnetic lines of force outside the magnet always travel from North pole to South pole and inside the magnet from South pole to North pole.

Note The magnetic line of force due to a straight wire, are the concentric circles with their common centre on the conductor.

Magnetic Materials

- Materials can be classified on the basis of susceptibility, i.e. how easily a substance is magnetised in a magnetic field.
  Magnetic material are classified into three types
- **Diamagnetic Substance** Substances which get feeble magnetism opposite to the direction of magnetic field. e.g. Bismith, copper, gold, silver, zinc etc.
- **Paramagnetic Substance** Substances which gets feeble magnetism in the direction of the magnetic field. e.g. Aluminium, sodium, platinum, chromium etc.
- **Ferromagnetic Substance** Substances which are strongly magnetised when placed in an external magnetic field. e.g. Iron, nickel, cobalt etc.

Curie Temperature As temperature increases, the magnetic property of ferromagnetic substance decreases and above a certain temperature the substance changes into paramagnetic substances. This temperature is called curie temperature.

For soft iron, curie temperature is 1000 K.

Solenoid

- The solenoid is a long coil containing a large number of close turns of insulated conducting wire (copper wire).
- The magnetic field inside a solenoid is $B = \mu_0 nI$, here I is current, n is number of turns in solenoid and μ_0 is absolute magnetic permeability of free space.

Force on a Moving Charge

When a charged particle q moves with velocity v inside a uniform magnetic field (B), then magnetic force acting on a charge moving in uniform magnetic field is $F = Bqv\sin\theta$

where, B = magnetic field, q = charge, v = speed and θ = angle between the direction of motion and magnetic field.

Electromagnet

An electromagnet is a solenoid that gets magnetised, i.e. it becomes a magnet due to flow of current. It consists of a long insulated copper wire wound around a soft iron core. The magnetic effect remains only till the current is flowing through the solenoid.

An electromagnet is used in electric bells, electric motors, loudspeaker, etc.

Note Giant electromagnet are used in cranes to lift machinery and other parts.

Electromagnetic Induction

The phenomenon of generation of current or emf by changing the magnetic field is known as electromagnetic induction.

Electric Motor

It is a device which converts the electrical energy into the mechanical energy. We can use electric motor in electric fans for cooling and ventillations, for pumping water. Electric motor is important component of appliances; like washing machine, mixer, refrigerators, record players etc.

Generator

It is a device which converts the mechanical energy into the electrical energy using the principle of electromagnetic induction. There are two types of generator; AC generator and DC generator.

AC generator is easy and economical. It is converted in DC with the help of rectifier.

Transformer

It is a device which can change a low voltage of high current into a high voltage of low current and *vice-versa*. Its working is based on mutual induction. Transformers are of two types

(i) Step-up transformer

(ii) Step-down transformer

Exam Pattern Questions

1 Which of the following is not a permanent magnet?

(a) Magnetic needle (b) Bar magnet
(c) Electromagnet (d) Horse shoe magnet

2 The direction of magnetic field lines in the region outside the bar magnet is

(a) from North pole to South pole
(b) from South pole to North pole
(c) in the direction coming out from both the poles of the magnet
(d) in the direction entering both the poles of the magnet

3

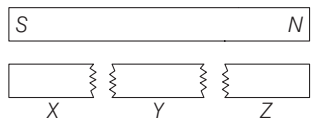

A bar magnet is broken into three parts X, Y and Z.

Which diagram show the poles in X, Y and Z?

(a) 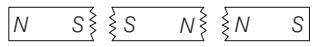

(b) 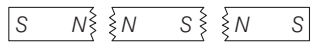

(c) 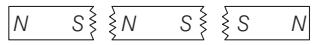

(d) 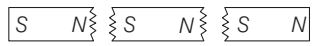

4 The magnet which do not lose its magnetism with normal treatment is called

(a) bar magnet (b) permanent magnet
(c) coil magnet (d) soft magnet

5 When a magnet is suspended freely it always aligns itself in ..... direction.

(a) North (b) South
(c) North-South (d) East-West

6 Which of the following substance have tendency to move from stronger to weaker part of the external magnetic field?

(a) paramagnetic (b) diamagnetic
(c) ferromagnetic (d) electromagnet

7 Fleming's left hand rule is used to find

(a) direction of magnetic field due to current carrying conductor
(b) direction of flux in solenoid
(c) direction of force on a current carrying conductor in a magnetic field
(d) polarity of a magnetic pole

8 The left hand rule correlates to

(a) current, induced emf and direction of force on a conductor
(b) magnetic field, electric field and direction of force on a conductor
(c) self-induction, mutual induction and direction of force on a conductor
(d) current, magnetic field and direction of force on a conductor

9 In the left hand rule, forefinger always represents

(a) voltage (b) current
(c) magnetic field
(d) direction of force on the conductor

10 Who has stated the right hand thumb rule?

(a) Oersted (b) Fleming
(c) Einstein (d) Maxwell

11 The magnetic field produced in a straight conducting wire on passing current through it is
(a) in the direction of current
(b) in the direction opposite to the current
(c) circular around the wire
(d) in the direction parallel to the wire

12 Which of the following has magnetic field like that of a bar magnet?
(a) Current carrying wire
(b) Current carrying ring
(c) Current carrying solenoid
(d) Current carrying rectangular loop

13 The magnetic field inside a solenoid is
(a) zero
(b) strong at North pole and weak at South pole
(c) strong at South pole and weak at North pole
(d) uniform throughout

14 Force on a current carrying conductor in a magnetic field depends on
(a) length of the conductor
(b) current in the conductor
(c) magnetic field
(d) All of the above

15 The magnitude and direction of magnetic field produced by a straight current carrying wire at a given point depends on
(a) current in the wire
(b) direction of the current
(c) distance of the point from the wire
(d) All of the above

16 Which of these will not experience force in magnetic field?
(a) Moving charge
(b) Bar magnet
(c) Stationary charge
(d) Current carrying conductor

17 If a charge particle q is moving in a magnetic field B with velocity v, then force on charge will be
(a) $F = Bq\sin\theta$
(b) $F = qv\sin\theta$
(c) $F = Bv\sin\theta$
(d) $F = Bqv\sin\theta$

18 What should be the core of an electromagnet?
(a) Soft iron (b) Hard iron
(c) Rusted iron (d) None of these

19 The phenomenon where electric current is generated by varying magnetic field is called
(a) electromagnetic wave
(b) electromagnetic flux
(c) electromagnetic induction
(d) displacement of insulator

20 In a practical electric motor, coil is called
(a) armature (b) ammeter
(c) pole (d) split

21 A dynamo is a device which used to convert
(a) mechanical energy into light energy
(b) mechanical energy into electrical energy
(c) electrical energy into mechanical energy
(d) None of the above

22 The device used for producing electric current is called
(a) generator (b) galvanometer
(c) ammeter (d) motor

23 Generator produce electric current due to the movement of wires near
(a) metals (b) small magnets
(c) very large magnets (d) gases

24 Transformer only works with
(a) DC (b) AC
(c) charges (d) radioactive substance

Answers

1 *(c)*	2 *(a)*	3 *(d)*	4 *(b)*	5 *(c)*	6 *(b)*	7 *(c)*	8 *(d)*	9 *(c)*	10 *(b)*
11 *(c)*	12 *(c)*	13 *(d)*	14 *(d)*	15 *(d)*	16 *(c)*	17 *(d)*	18 *(a)*	19 *(c)*	20 *(a)*
21 *(b)*	22 *(a)*	23 *(c)*	24 *(b)*						

Chapter 10

Matter and Its State

Matter Around Us

- Anything that has mass and occupies space is called matter.
- There are five states in which matter exists, namely solid, liquid, gas, plasma and Bose-Einstein Condensate (BEC). Out of these, first three are most prominent.
- In solid state, shape and volume of matter is fixed, e.g. ice, wood block, etc.
- In liquid state, volume of matter is fixed but have no definite shape. e.g. Water, oil, etc.
- In gaseous state, neither shape nor volume of matter is fixed. e.g. Water vapour, air, etc.
- According to kinetic theory of gases, the gaseous molecules are always in constant random motion.
- At absolute zero ($T = 0$K), the gas molecules have negligible movement.
- At 100°C or 212F water starts boiling.
- Plasma state and BEC are achieved only under certain conditions.
- The sun and other stars exist in plasma state.

Conversion of Matter

- Conversion of solid into liquid is called **melting** and its reverse is called **solidification**.
- Conversion of liquid to gas is called **evaporation** and its reverse is called **condensation**.
- Direct conversion of solid into gas is called **sublimation** while its reverse is called **deposition**.
- Camphor, naphthalene, dry ice, iodine etc., are known to sublimate.
- Iodine is separated from sand by sublimation.
- Distillation is used for desalination of sea water.

Classification of Matter

Matter can be classified according to physical and chemical properties. Most matter consist of mixtures of pure substances, which can be homogeneous and heterogeneous. Pure substances can be either chemical compounds or elements.

Pure Substance

- A substance that consists of only a single type of constituent particles is called pure substance, e.g. gold, water, etc.
- **Element** is made up of only one kind of atoms. e.g. Sodium (Na), carbon (C), oxygen (O), etc. On the basis of variation in properties, elements can be broadly classified as **metals**, **non-metals** and **metalloids**.
- **Compound** is made up two or more elements, chemically combined with one another in fixed proportion.
  e.g. Water (H_2O), carbon dioxide (CO_2).

Mixtures

- Mixtures are constituted by more than one kind of pure form, known as a **substance**. Most of the matter around us exist as mixtures of two or more pure components, e.g. sea water, minerals, soil, etc, are all mixtures.
- **Homogeneous mixture** is the one that has uniform composition through out the mixture.
  e.g. Salt in water solution, clean air (gas in gas), etc.

- **Heterogeneous mixture** does not have uniform composition through out the mixture.
  e.g. Mud water, polluted air (dust in air), mixture of two powders, colloidal solution (like milk), etc.
- **True solutions** (or simply solutions) are homogeneous mixtures of one or more substances called solute (in less quantity) or dissolved solvent (in large quantity).
  e.g. salt in water, sugar in water, alcohol in water, etc.
- **Suspension** is a heterogeneous mixture in which solute particles of a substance is dispersed in liquid and can be seen with naked eyes.
  e.g. Mud-water, chalk-water mixture, etc.
- **Colloidal solutions** are heterogeneous mixture in which size of dispersed particles is between those in true solutions and suspensions.
  The particles of a colloid are uniformly spread throughout the solution.

Types of Colloidal Solutions

Dispersed phase	Dispersion medium	Type of colloid	Examples
Liquid	Gas	Aerosol	Fog, clouds and mist
Solid	Gas	Aerosol (solid)	Smoke, automobile exhaust
Gas	Liquid	Foam	Shaving cream
Liquid	Liquid	Emulsion	Milk, butter and face-cream
Solid	Liquid	Sol	Milk of magnesia and mud
Gas	Solid	Solid foam	Foam, rubber, sponge and pumice
Liquid	Solid	Gel	Jelly, cheese and butter
Solid	Solid	Solid sol	Coloured gemstone and milky glass

Exam Pattern Questions

1 Which of the following is the latest discovered state of matter ?
(a) Solid (b) Gas (c) Plasma (d) BEC

2 Matter can change from one physical state to another on
(a) heating (b) colouring
(c) swapping (d) crushing

3 In the gaseous state, particles can move
(a) only in one direction
(b) only in a fixed path
(c) randomly in all directions
(d) upward and downward only

4 Gases have
(a) high compressibility but less than solids
(b) low compressibility
(c) no compressiblity
(d) high compressibility more than solids

5 Which of the following set of substance can be classified as fluids?
(a) Water, ice and vapours
(b) Air, water and carbon dioxides
(c) Mercury, copper and gold
(d) Carbon dioxide, oxygen and carbon

6 Which of the following is/are in the plasma state ?
(a) Mars (b) Jupiter
(c) Sun (d) All of these

7 The space between particles of matter is called
(a) internuclear space (b) interelectronic space
(c) intermolecular space (d) interprotonic space

8 Which of the following substances will have strongest intermolecular forces ?
(a) Water (b) Paper
(c) Mercury metal (d) Air

9 The substance containing same type of of atoms is
(a) elements (b) compound
(c) mixture (d) None of these

10 Clean air is the example of
(a) element
(b) compound
(c) homogeneous mixture
(d) heterogeneous mixture

11 Brass, an alloy of copper and zinc is a
(a) compound (b) homogeneous mixture
(c) heterogeneous mixture (d) element

12 Which of the following is not an element?
(a) Diamond (b) Graphite (c) Silica (d) Silicon

13 Carbon when burns, produces carbon dioxide gas which is a/an
(a) element
(b) compound
(c) homogeneous mixture
(d) heterogeneous mixture

14 Water is a
(a) compound (b) mixture
(c) true solution (d) All of these

15 Which of the following is an example of sublimate?
(a) milk (b) camphor
(c) iodine (d) Both (b) and (c)

16 Petroleum and kerosene oils are examples of
(a) mixture (b) compound
(c) elements (d) None of these

17 Fog is an example of which of the following type of colloid
(a) Emulsion (b) Aerosol
(c) Gel (d) Foam

18 The dispersed phase and dispersion medium in shaving cream are respectively
(a) solid and gas (b) liquid and gas
(c) Gas and liquid (d) Gas and solid

19 Which of the following is an example of emulsion?
(a) Smoke (b) Milk
(c) Milk of magnesia (d) Clouds

20 Mayonnaise represents
(a) a sol (b) an aerosol
(c) a foam (d) an emulsion

Answers

1 (d)	2 (c)	3 (c)	4 (d)	5 (b)	6 (c)	7 (c)	8 (b)	9 (a)	10 (c)
11 (c)	12 (c)	13 (b)	14 (a)	15 (d)	16 (a)	17 (b)	18 (c)	19 (b)	20 (d)

Chapter 11 Atoms and Molecules

Atom

- It is the smallest particle of an element which may have or may not have independent existence but take part in a chemical reaction.
- Dalton assumed that atom is indivisible.
- Atoms usually, does not exist in free state. An atom is made up of tiny particles protons, neutrons and electrons.

Molecule

- It is the smallest particle of an element or compound which is capable of independent existence.

Atomicity

- It is defined as the number of atoms present in a molecule of an element or a compound.

  e.g. Monoatomic : He, Ne, diatomic : H_2, HCl, triatomic : O_3, H_2O, polyatomic : P_4, S_8
- **Ions** are the charged species and can be positively or negatively charged.
- **Valency** It is the combining capacity of an element and it is equal to charge in case of ions.

Atomic Models

- Different atomic models were proposed to explain the structure of an atom.

- First significant attempt was made by **J. J. Thomson,** who discovered the electrons but was unaware of other particles. He proposed an atomic model called plum pudding model or the watermelon model.
- With discovery of proton, Rutherford through his "gold-foil experiment" suggested that protons are present in the nucleus and electron revolves around it. This was called **Rutherford's model.**
- Neils Bohr further elaborated the model of an atom by suggesting that electrons revolve in discrete orbits called **energy shells** or **energy levels.** This model is called **Bohr's Model.**
- After the formulation of various theories, it is now accepted that protons and neutrons are found in nucleus while electrons revolve around the nucleus in different orbits (also called shells or energy levels) associated with certain amount of energy.
- Electromagnetic forces tends to bind electrons with the nucleus.
- Nuclear forces are short range attractive forces that bind proton with nucleus.
- According to modern atomic theory, 'atom is made up of three fundamental particles called electrons, protons and neutrons'.

Particle	Discovery	Charge	Mass	Position
Electron ($_1e^0$)	J.J. Thomson	-1.6×10^{-19}	9.1×10^{-31}	Around the nucleus
Proton ($_1P^1$)	Goldstein	$+1.6 \times 10^{-19}$	1.65×10^{-27}	Inside nucleus
Neutron ($_0n^1$)	Chadwick	0	1.67×10^{-27}	Inside nucleus

Characteristics of an Atom

- **Atomic number** is defined as the number of protons present in the nucleus of an atom.
- **Mass number** is defined as the sum of number of protons and neutrons present in the nucleus of an atom.
- Protons and neutrons together are called as **nucleons**.
- **Atomic weight** is the mass of an individual atom.

Atomic Species

- **Isotopes** They have same atomic number but different mass number or same number of protons but different number of neutrons. e.g. $_1H^1$, $_1H^2$ $_1H^3$. Their chemical properties are same due to same atomic number.
- **Isobars** They have different atomic number but same mass number. Their physical and chemical properties are different.
  e.g. $^{40}_{18}Ar$ and $^{40}_{20}Ca$
- **Isotones** They have same numbers of neutron. e.g. $^{14}_{6}C$ and $^{16}_{8}O$

Electronic Configuration

- It is the arrangement of electrons in various shells, subshells and orbitals in an atom.
- It is written as 2, 8, 8, 18, 18, 32
- Number of electrons in n shell $= 2n^2$.
  e.g. In second shell, the number of electrons $= 2 \times 2^2 = 8$ exceptions of normal rule.

Electronic configuration of some elements are tabulated below :

Element	2,8,8.... type	Configuration nl^x type
Sodium ($_{11}$Na)	2,8,1	$1s^2, 2s^2, 2p^6, 3s^1$
Chromium ($_{24}$Cr)	2,8,13,1	$1s^2, 2s^2, 2p^6, 3s^2, 3p^6, 3d^5, 4s^1$
Iron ($_{26}$Fe)	2,8,14,2	$1s^2, 2s^2, 2p^6, 3s^2, 3p^6, 3d^6, 4s^2$
Copper ($_{29}$Cu)	2, 8, 18, 1	$1s^2, 2s^2, 2p^6, 3s^2, 3p^6, 3d^{10}, 4s^1$

Exam Pattern Questions

1 Atomic theory of atom was given by
(a) Avogadro (b) Dalton
(c) Newton (d) Pascal

2 Discovery of subatomic particle, electrons discarded the
(a) Dalton's atomic theory
(b) Thomson's model
(c) Bohr's atomic model
(d) All of the above

3 Which of the following is a monoatomic gas?
(a) Oxygen (b) Neon
(c) Nitrogen (d) Fluorine

4 The three basic components of an atom are
(a) protons, neutrons and ions
(b) protons, neutrons and electrons
(c) protium, deuterium and tritium
(d) protons, neutrinos and ions

5 Lightest particle among the following is
(a) hydrogen atom (b) electron
(c) proton (d) neutron

6 The particle which has no charge is
(a) electron (b) proton
(c) neutron (d) nucleus

7 Which particle moves around the nucleus of an atom and are negatively charged?
(a) Electrons (b) Protons
(c) Positrons (d) Neutrons

8 Proton is
(a) neutral (b) positively charged
(c) negatively charged (d) None of these

9 Electron was discovered by
(a) J. J. Thomson (b) Rutherford
(c) E. Goldstein (d) Chadwick

10 Neutron was discovered by
(a) Rutherford (b) Dalton
(c) Chadwick (d) J. J. Thomson

11 Which of the following pairs is not correctly matched?
(a) Electron : Dalton (b) Proton : Goldstein
(c) Neutron : Chadwick (d) Nucleus : Rutherford

12 Nucleus of an atom consists of
(a) proton
(b) neutron
(c) proton and neutron
(d) electron, proton and neutron

13 Nucleons are
(a) particles found in atom
(b) particles found orbiting around nucleus
(c) nuclei when present outside atoms
(d) particles found in nucleus

14 Which of the following is not a part of nucleon?
(a) Proton
(b) Neutron
(c) Electron
(d) All of above are the part of nucleons

15 The positively charged part of (the centre of an atom) is called
(a) proton (b) electron
(c) neutron (d) nucleus

16 The charge on the proton
(a) is equal to the charge of electron
(b) is opposite to the charge of electron
(c) Both (a) and (b)
(d) None of the above

17 Which of the following elements does not contain neutrons?
(a) Oxygen (b) Nitrogen
(c) Hydrogen (d) Copper

18 Which of the following is called nucleons?
(a) Electron
(b) Protons and neutrons
(c) Neutron
(d) Electrons and protons

19 Rutherford's α-particle scattering experiment responsible for the discovery of
(a) atomic nucleus (b) electron
(c) proton (d) neutron

20 Gold foil experiment of determine structure of atom was performed by
(a) Dalton (b) Thomson
(c) Rutherford (d) Bohr

21 Which metal was bombarded with α-rays in Rutherford's experiment?
(a) Copper (b) Silver
(c) Gold (d) Iron

22 Rutherford's scattering experiment proved the presence of
(a) atoms in all matter
(b) electrons in atoms
(c) neutrons in atoms
(d) nucleus in atoms

23 Rutherford model could not explain the
(a) electronic structure of an atom
(b) stability of an atom
(c) Both (a) and (b)
(d) None of the above

24 Mass number of an atom (A) is equal to
(a) total number of nucleons
(b) total number of neutrons
(c) total number of protons and electrons
(d) total number of protons, electrons and neutrons

25 Isotopes of an element have
(a) the same physical properties
(b) different chemical properties
(c) different number of neutrons
(d) different atomic numbers

26 Which of the following is an isotope of hydrogen?
(a) Tritium
(b) α-hydrogen
(c) Magnesium
(d) Plutonium

27 Atoms with same mass number but different atomic numbers are called
(a) isotopes (b) isobars
(c) isochores (d) None of these

28 The atomic number of carbon is 6 and its atomic mass in 12. How many protons are there in the nucleus of carbon?
(a) 6 (b) 12
(c) 18 (d) Zero

29 ${}^{14}_{6}C$ and ${}^{14}_{7}N$ are the examples of
(a) isobars (b) isotopes
(c) isotones (d) None of these

30 ${}^{12}_{6}C$, ${}^{13}_{6}C$, ${}^{14}_{6}C$ and ${}^{35}_{17}Cl$, ${}^{37}_{17}Cl$ are the examples of
(a) isotopes
(b) isobars
(c) isotopes and isobars respectively
(d) isobars and isotopes respectively

31 Isotones have same numbers of
(a) electrons (b) protons
(c) positrons (d) neutrons

32 What is the correct electronic configuration of sodium?
(a) 2, 4, 4, 1 (b) 2, 8, 1
(c) 2 ,8, 8, 1 (d) 2, 2, 6, 1

33 Which of the following represents the correct electronic configuration of copper?
(a) 2, 8, 18, 1 (b) 2, 8, 10, 8, 1
(c) 2, 8, 8, 2, 1 (d) 2, 8, 13, 1

Answers

1 *(b)*	2 *(a)*	3 *(b)*	4 *(b)*	5 *(b)*	6 *(c)*	7 *(a)*	8 *(b)*	9 *(a)*	10 *(c)*
11 *(a)*	12 *(c)*	13 *(d)*	14 *(c)*	15 *(d)*	16 *(c)*	17 *(c)*	18 *(b)*	19 *(a)*	20 *(c)*
21 *(c)*	22 *(d)*	23 *(c)*	24 *(a)*	25 *(c)*	26 *(a)*	27 *(b)*	28 *(a)*	29 *(a)*	30 *(a)*
31 *(d)*	32 *(b)*	33 *(a)*							

Chapter 12 Periodic Classification of Elements

Periodic Table

- There are 118 elements known at present, out of which 98 are naturally occurring.
- The arrangement of elements in a such a way, that elements having similar properties reappear at a regular interval is called periodic classification.
- Periodic table is a tabular display of the elements, organised on the basis of their properties.
- It contains horizontal rows called **periods** and vertical columns called **groups**.

Mendeleev's Periodic Law

- According to Mendeleev's periodic law, ''properties of the elements are a periodic function of their atomic masses.''
- Mendeleev published a table of elements and arranged them in the increasing order of their atomic masses.
- There were seven periods (horizontal rows) and eight groups (vertical columns) in the original periodic table of Mendeleev.
- Mendeleev's periodic table could not explain the positions of certain elements, like rare earth metals and isotopes of element.

Modern Periodic Table and Periodic Law

- Henry Moseley put forward the modern periodic law. According to modern periodic law, "the physical and chemical properties of the elements are the periodic functions of their atomic number."
- According to IUPAC, the groups are numbered from 1 to 18.

Features of Groups

- Group 1 elements are called **alkali metals**.
- Group 2 elements are called **alkaline earth metals**.
- Group 13 elements are known as **boron family**.
- Group 14 elements are known as **carbon family**.
- Group 15 elements are known as **nitrogen family**.
- Group 16 elements are known as **oxygen or chalcogen family**.
- Group 17 elements are called **halogen family**.
- Group 18 (zero group) elements are called **noble gases or inert gases**.

Features of Periods

- The number of shells present in an atom determines its period.
- First period is the shortest period containing only two elements. i.e. Hydrogen and helium.
- Sixth period is a longest period containing, 32 elements (atomic number 55-86).
- Seventh period is an incomplete period.

Classifications of Elements

On the basis of atomic orbitals, periodic table is divided in four blocks.

- **s-block elements** It includes group 1 (alkali metals) and group 2 (alkaline earth metals) elements.

  These are reactive metals and reactivity increases as we go down the group.

  These elements are ionic in nature.

- ***p*-block elements** It includes group 13 to 18 elements.
- ***d*-block elements** It includes group 3 to group 12. These are also called transition elements (in between *s*-block and *p*-block elements).
  Scandium is considered as transition metal.
- ***f*-block elements** It includes 14 elements after lanthanum (La-57) called **lanthanoides** and 14 elements after actinium (Ac-89) called **actinoides**.
- Lanthanoides and actinoides are kept at the bottom of the periodic table because they resemble each other but do not resemble with other group elements.

Ionic and Covalent Bonds

Ionic bond is formed when there is transfer of electrons from metal to non-metals.
Covalent bond is formed when there is sharing of electrons between two non-metals.

Periodicity

The properties which shows a gradual variation, (i.e. increase or decrease) at regular intervals are called periodic properties and the phenomenon is called periodicity.

Periodic Properties

Atomic Size

- It is the distance between the centre of the nucleus of an atom and outermost shell.
- Atomic size increases on moving down a group, i.e. from top to bottom.
- Atomic size decreases from left to right across a period.

Metallic Character

- It is the tendency of a metal to lose their valence electrons to form a cation (positive ion).
- Metallic character increases down a group.
- Metallic character decreases across a period, i.e. on moving from left to right.

Non–metallic Character

- It refers to the tendency of a non-metal to gain electrons to form an anion (negative ion).
- Non-metallic character decreases down the group.
- Non-metallic character increases across a period (left to right).

Ionisation Energy

- The energy required to remove an electron from an isolated gaseous atom and convert it into gaseous ion is called ionisation energy.
- Ionisation energy decreases down a group.
- Ionisation energy tends to increase across a period.

Electron Affinity

- The amount of energy released by addition of electron to the outermost shell of an atom in its gaseous state is called electron affinity.
- Down a group, electron affinity decreases.
- Across a period, electron affinity increases.

Electronegativity

- It is the tendency of an atom in a molecule to attract the shared pair of electrons towards itself.
- Electronegativity decreases down a group.
- Electronegativity increases from left to right in a period.

Exam Pattern Questions

1 At present, how many elements are there in modern periodic table?
(a) 118 (b) 108
(c) 126 (d) 127

2 Horizontal rows in periodic table are called
(a) group (b) period
(c) subgroup (d) subshells

3 Vertical rows in periodic table are called
(a) period (b) orbital
(c) orbit (d) group

4 According to Mendeleev's periodic law the properties of elements are periodic function of their
(a) atomic number
(b) atomic masses
(c) mass number
(d) electronic configuration

5 According to IUPAC, total number of groups and periods in the periodic table respectively are
(a) 16, 9 (b) 18, 7
(c) 18, 9 (d) 13, 7

6 Elements having similar outer shell configuration in their atoms are arranged in
(a) groups (b) vertical columns
(c) families (d) All of these

7 The periodic repetitions of elements having same properties is termed as
(a) atomicity (b) periodicity
(c) regularity (d) None of these

8 Elements are classified into four blocks, like *s*-block, *p*-block, *d*-block and *f*-block on the basis of
(a) atomic number
(b) atomic masses
(c) atomic orbitals
(d) All of the above

9 *s*-block elements includes
(a) group-1 (b) group-2
(c) group-3 (d) group-1 and 2

10 *s*-block elements are reactive metals. The reactivity, as we go down the group
(a) increases (b) decreases
(c) remains same (d) None of these

11 The compounds of the *s*-block elements, with the exception of lithium and beryllium are predominantly
(a) ionic (b) covalent
(c) complex (d) Both (a) and (b)

12 Group I elements are known as
(a) alkali (b) alkaline (c) acidic (d) halogens

13 Group II elements with exceptions of beryllium are known as
(a) halogens (b) alkali
(c) alkaline (d) None of these

14 Group 13 to 18 elements comes under
(a) *s*-block (b) *p*-block
(c) *d*-block (d) *f*-block

15 Halogens are elements of
(a) *s*-block (b) *p*-block
(c) *d*-block (d) *d* and *f*-block

16 Representative elements are elements of
(a) *s*-block (b) *s* and *p*-block
(c) *d*-block (d) *d* and *f*-block

17 *d*-block elements in the periodic table numbering from
(a) 3-13 (b) 3-16 (c) 3-12 (d) 3-14

18 *d*-block elements are also known as
(a) lathanoides element (b) actinoides element
(c) transition element (d) alkali

19 The metal which is considered as transition metal is
(a) zinc (b) cadmium
(c) mercury (d) scandium

20 14 elements of 6th period and 14 elements in 7th period in the periodic table are termed as respectively
(a) lanthanoids, actinoids
(b) actinoids, lanthanoids
(c) actinoids, halogens
(d) halogens, actinoids

21 Ionic bond is formed when there is transfer of electrons from
(a) non-metal to metal
(b) metal to non-metal
(c) metal to metalloids
(d) metal to metal

22 Covalent bond is formed when there is sharing of electrons between
(a) two metals (b) two metalloids
(c) two non-metals (d) non-metal to metal

23 The atomic size
(a) decreases across a period
(b) increases across a period
(c) remains the same across a period
(d) sometimes increases and sometimes decreases across a peirod

24 Across the period non-metallic character of the elements
(a) decreases (b) increases
(c) remains the same (d) depends on the period

25 The electron affinity of the elements in groups 1 to 7
(a) goes up and then down
(b) decreases and then increases
(c) increases
(d) decreases

26 Across a period the ionisation energy
(a) goes up and down (b) decreases
(c) increases (d) remains the same

27 Down a group the electronegativity
(a) depends on the number of valence electrons
(b) remains the same
(c) decreases
(d) increases

Answers

1 *(a)*	2 *(b)*	3 *(d)*	4 *(b)*	5 *(b)*	6 *(d)*	7 *(b)*	8 *(c)*	9 *(d)*	10 *(a)*
11 *(a)*	12 *(a)*	13 *(c)*	14 *(b)*	15 *(b)*	16 *(b)*	17 *(c)*	18 *(c)*	19 *(d)*	20 *(a)*
21 *(b)*	22 *(c)*	23 *(a)*	24 *(b)*	25 *(c)*	26 *(c)*	27 *(c)*			

Chapter 13 Chemical Reactions and Equations

Physical Change

- In a physical change, a substance undergoes a change in its physical properties such as shape, size, colour and state.
- It is generally reversible, i.e. the original substance is further obtained by reversing the reaction conditions.
- Conversion of matter from one state to another like evaporation of water, melting of ice, freezing of water, boiling of water, formation of clouds, stretching of spring, rubber, etc., are the examples of physical change.

Chemical Change

- A change in which one or more new substances are formed, called chemical change.
- In a chemical change, the internal molecular composition of original substance is deformed.
- Most of the chemical changes are irreversible.
- Burning of magnesium ribbon, coal, wood or leaves, ripening of fruits, rusting of iron, curdling of milk, etc., are the examples of chemical change.
- During burning of a candle, both physical and chemical changes take place.

Chemical Reactions

- A chemical reaction is a change in which one or more substance(s) or reactant(s) react(s) to form new substance(s) with entirely different properties.
- Breaking of the old bonds and formation of the new bonds is responsible for the occurrence of a chemical reaction.
- The reacting species (molecule, atom, ion) are known as **reactants** and the new species formed as a result of reaction are called **products**.
- A chemical reaction can be identified by either of the following observations.
  - Change in state
  - Change in colour
  - Evolution of a gas
  - Change in temperature
  - Formation of a precipitate
- Hydrogen gas combines with nitrogen to form ammonia (NH_3), hydrogen sulphide gas burns in air to give water and sulphur dioxide, etc., are the examples of chemical reactions.

Types of Chemical Reactions

- **Combination reaction** A reaction in which two or more reactants combine to form a single product is called combination reaction.

  Calcium hydroxide used for white washing walls is the product of combination reaction.
- **Decomposition reaction** A reaction in which a single reactant breaks down to form two or more products is known as decomposition reaction.

  Silver used in black and white photography is the product of decomposition reaction.
- **Displacement reaction** A reaction in which a more active elements displaces a less active elements from its compound is known as displacement reaction.

  Zinc being more reactive than copper, displaces copper from $CuSO_4$ solution and forms zinc sulphate and copper.
- **Redox reactions** Those reactions in which oxidation and reduction takes place simultaneously are called redox reactions.
- **Oxidation** is the process of addition of oxygen to a substance or removal of hydrogen from a substance.
- **Reduction** is the process of removal of oxygen from a substance or addition of hydrogen to a substance.
- **Exothermic reaction** The reactions which are accompanied by the evolution of heat are called exothermic reaction, e.g. respiration.
- **Endothermic reaction** The reactions which occurs by the absorption of heat/energy are called endothermic reaction, e.g. photosynthesis.

Chemical Equation

- The symbolic representation of a chemical reaction with the help of symbols of elements or formula of compound is called chemical equation.
- A balanced chemical equation is that in which the total number of atoms of each element are equal on both sides of the equation.

Corrosion

- It is the process of oxidative deterioration of a metal surface by the action of substances present in environment to form unwanted products.
- Conversion of iron into rust [$Fe_2O_3 . xH_2O$], tarnishing of silver (due to formation Ag_2S), development of green coating on copper [$Cu(OH)_2 \cdot CuCO_3$] are examples of corrosion.
- It is prevented by electroplating, paint, galvanisation of iron, coating of surface with oil, grease, etc.

Rancidity

- The process of slow oxidation of oil and fat present in the food materials resulting in the production of foul odour and taste in them, is called **rancidity.**
- It can be prevented by adding antioxidants, such as BHA (Butylated Hydroxy Anisole) and BHT (Butylated Hydroxy Toluene).

Industrial Names of Some Important Compounds

Industrial Name	Chemical Name and Formula
Alum	Potassium aluminium sulphate ($K_2SO_4 \cdot Al_2(SO_4)_3 \cdot 24\ H_2O$)
Alcohol	Ethyl alcohol (C_2H_5OH)
Baking powder	Sodium bicarbonate ($NaHCO_3$)
Blue vitriol	Copper sulphate ($CuSO_4 \cdot 5H_2O$)
Bleaching powder	Calcium hypochlorite ($CaOCl_2$)
Borax	Sodium tetraborate decahydrate ($Na_2B_4O_7 \cdot 10H_2O$)
Brine or salt	Sodium chloride (NaCl)
Calomel	Mercurous chloride (Hg_2Cl_2 or HgCl)
Caustic potash	Potassium hydroxide (KOH)
Caustic soda	Sodium hydroxide (NaOH)
Chile salt petre	Sodium nitrate ($NaNO_3$)
Chloroform	Trichloromethane ($CHCl_3$)
Dry ice	Solid carbon dioxide (CO_2)
Epsum	Magnesium sulphate ($MgSO_4 \cdot 7H_2O$)
Glauber's salt	Sodium sulphate decahydrate ($Na_2SO_4 \cdot 10H_2O$)
Green vitriol	Ferrous sulphate ($FeSO_4 \cdot 7H_2O$)
Gypsum	Calcium sulphate ($CaSO_4 \cdot 2H_2O$)
Hypo	Sodium thiosulphate pentahydrate ($Na_2S_2O_3 \cdot 5H_2O$)
Laughing gas	Nitrous oxide (N_2O)
Litharge	Lead oxide (PbO)

Industrial Name	Chemical Name and Formula
Lunar caustic	Silver nitrate ($AgNO_3$)
Magnesia	Magnesium oxide (MgO)
Marble or chalk or pearl	Calcium carbonate ($CaCO_3$)
Marsh gas	Methane (CH_4)
Mohr's salt	Ferrous ammonium sulphate, $(NH_4)_2SO_4 \cdot FeSO_4 \cdot 6H_2O$
Mosaic gold	Stannous sulphide (SnS_2)
Muriatic acid	Hydrogen chloride (HCl)
Pearl ash	Potassium carbonate (K_2CO_3)
Plaster of Paris	Calcium sulphate hemihydrate $\left(CaSO_4 \cdot \frac{1}{2} H_2O\right)$
Quicklime	Calcium oxide (CaO)
Red lead	Lead peroxide (Pb_3O_4)
Rock salt	Sodium chloride (NaCl)
Ruby or sapphire	Aluminium oxide, (Al_2O_3)
Sand	Silicon dioxide (SiO_2)
Sal ammoniac	Ammonium chloride (NH_4Cl)
Slaked lime	Calcium hydroxide [$Ca(OH)_2$]
Spirit	Methyl alcohol (CH_3OH)
Soda ash	Sodium carbonate (Na_2CO_3)
Vinegar	Acetic acid (CH_3COOH)
Vermilion	Mercuric sulphide (HgS)
Washing soda	Sodium carbonate decahydrate ($Na_2CO_3 \cdot 10H_2O$)

Exam Pattern Questions

1 Which of the following is an example of physical change?
(a) Rusting of iron (b) Digestion of food
(c) Respiration (d) Evaporation of water

2 Physical change is generally
(a) reversible
(b) irreversible
(c) neither reversible nor irreversible
(d) oxidation reaction

3 Which of following is/are the example(s) of chemical change?
(a) Burning of magnesium ribbon
(b) Curdling of milk
(c) Ripening of fruits
(d) All of the above

4 Which of the following is not a chemical change?
(a) Burning of wood
(b) Melting of ice
(c) Burning of leaves
(d) Photosynthesis

5 Which of the following represent a chemical change?
(a) Magnetisation of iron (b) Burning of fuel
(c) Rusting of iron (d) Both (b) and (c)

6 Which of the following is always accompanied during a chemical change?
(a) Evolution of light
(b) Evolution or absorption of heat
(c) Change of phase
(d) Absorption of light only

7 Burning of a candle is an example of
(a) chemical change
(b) physical change
(c) chemical as well as physical changes
(d) None of the above

8 In which one of the following situations a chemical reaction does not occur?
(a) Common salt is exposed to air
(b) Coal is burnt in air
(c) Sodium is placed in water
(d) Iron is kept in moist air

9 Which of the following information is conveyed by a chemical reaction?
(a) Evolution of heat
(b) Absorption of heat
(c) Symbol and formulae of compound
(d) All of the above

10 Chemical reaction occurring in nature is generally
(a) reversible (b) irreversible
(c) oxidative (d) None of these

11 The reacting species in a chemical reactions are known as
(a) reactants (b) products
(c) reagents (d) None of these

12 Which of the following causes the rusting of iron?
(a) Oxidation (b) Reduction
(c) Redox reaction (d) Both (a) and (c)

13 Compound formed by the rusting of iron is
(a) hydrated iron oxide (b) iron sulphide
(c) hydrated iron sulphate (d) None of these

14 Corrosion is a
(a) slow oxidation (b) fast oxidation
(c) reduction (d) None of these

15 Silver article turns blacks when kept in the open for a few days due to formation of
(a) H_2S (b) AgS (c) $AgSO_4$ (d) Ag_2S

16 Rust is basically
(a) $Fe_2O_3 . 2H_2O$ (b) Fe_2S
(c) Fe_2O_3 (d) None of these

17 Which of the following condition is necessary for rusting?
(a) Oxygen (b) Moisture
(c) CO_2 (d) Both (a) and (b)

18 Fatty foods become rancid due to the process of
(a) oxidation (b) corrosion
(c) reduction (d) hydrogenation

19 Rancidity can be prevented by
(a) adding antioxidants
(b) storing food away from light
(c) keeping food in refrigerator
(d) All of the above

20 Which of the following is an example of antioxidant?
(a) Butylated Hydroxy Anisole (BHA)
(b) Butylated Hydroxy Toluene (BHT)
(c) Nitrogen gas
(d) All of the above

21 Chemical name of baking soda is
(a) sodium carbonate (b) sodium bicarbonate
(c) sodium hydroxide (d) calcium hydroxide

22 The chemical formula of soda ash is
(a) Na_2CO_3 (b) $NaHCO_3$ (c) NaOH (d) NaO

23 Sodium hydroxide is also known as
(a) caustic soda (b) hypo
(c) quick lime (d) slaked lime

24 The acid present in vinegar is
(a) acetic acid (b) formic acid
(c) butyric acid (d) None of these

25 Spirit is
(a) propyl alcohol (b) ethyl alcohol
(c) methyl alcohol (d) None of these

26 The chemical formula of chalk is
(a) $CaCO_3$ (b) $Ca(OH)_2$ (c) CaO (d) $CaHCO_3$

27 Marsh gas is
(a) CH_4 (b) CH_2OH
(c) HCHO (d) CH_3COOH

28 The chemical formula of ammonium chloride is
(a) NH_2Cl (b) NH_2Cl_2 (c) NH_4Cl (d) NH_3Cl

Answers

1 *(d)*	2 *(a)*	3 *(d)*	4 *(b)*	5 *(d)*	6 *(b)*	7 *(c)*	8 *(a)*	9 *(d)*	10 *(b)*
11 *(a)*	12 *(a)*	13 *(a)*	14 *(a)*	15 *(d)*	16 *(a)*	17 *(d)*	18 *(a)*	19 *(d)*	20 *(d)*
21 *(b)*	22 *(a)*	23 *(a)*	24 *(a)*	25 *(c)*	26 *(a)*	27 *(a)*	28 *(c)*		

Chapter 14 Acids, Bases and Salts

Acids

- Acids are those chemical substances which have a sour taste and change the colour of the blue litmus to red.
- Some common fruits such as unripe mango, lemon, orange, tamarind, etc., are sour in taste which suggests that these fruits contain acids.

Some Naturally Occurring Acids and their Uses

Organic acid	Found in	Uses
Acetic acid	Vinegar	In preservation of pickle and chinese foods
Formic acid	Ant's sting	Leather industry, in making insecticides
Citric acid	Citrus fruits such as oranges, lemons, etc.	In cloth industry, in washing metals
Lactic acid	Curd	In setting of milk to curd
Oxalic acid	Spinach	In removing ink, photography
Maleic acid	Apple	In polymers and medicines
Benzoic acid	Balsam tree	Food preservation

Chemical Properties of Acids

- Acids like dil. HCl and H_2SO_4 react with certain active metals *viz* zinc (Zn) and iron (Fe) to form salts and evolve hydrogen gas.
- Acid react with metal carbonates and hydrogen carbonates to produce salt, CO_2 and water.
- Acids react with certain metal oxides to form salt and water.
- Acids react with metal to liberate hydrogen gas.
- (Hydrochloric acid) HCl present in the stomach helps in the digestion of food.
- Insects like honey bee, ant, etc., inject formic acid into the skin.
- Acidity is the number of replaceable OH^- ions.

Bases

- Bases are those chemical substances which are bitter in taste, soapy to touch and turn red litmus solution to blue.
- Sodium hydroxide [NaOH], calcium hydroxide [$Ca(OH)_2$], etc., are the examples of bases.
- Some strong bases react with active metals to produce hydrogen gas.
- Acids react with bases to produce salt and water.
- All bases do not dissolve in water.

Some Bases and their Uses

Bases	Uses
Calcium hydroxide [$Ca(OH)_2$], calcium oxide [CaO]	Manufacturing of bleaching powder
Magnesium hydroxide [$Mg(OH)_2$]	Antacid, in sugar industries
Sodium hydroxide [NaOH]	Manufacture of hard soaps and drugs, paper and textile industry, petroleum refining
Potassium hydroxide [KOH]	Manufacture of soft soaps

Chemical Properties of Bases

- Bases should be kept in metal container (active metals).
- Bases react with non-metallic oxides to produce salt and water.
- All bases do not dissolves in water.
- An alkali is a base that dissolves in water.
- Basicity is the number of replaceable H^+ ions.

Indicators

- Indicators are the substances that change the colour or odour when added into an acid or an alkaline solution.
- Litmus solution is a purple dye, which is extracted from lichen.
- Litmus is an example of natural indicator.
- It changes to red in acidic medium and blue is basic medium.
- Synthetic indicators are synthesised in the laboratory or industry.
- Methyl orange, phenolphthalein, methylene blue, methyl red, etc., are synthetic indicators.
- Phenolphthalein becomes colourless in acidic and neutral medium but pink in basic medium.
- Olfactory indicators changes odour in acidic or basic medium.
- Vanilla extract and onion can be used as olfactory indicators.

pH-Scale

- pH is a number which indicates the acidic or basic nature of a solution.
- It has values ranging from 0(very acidic) to 14 (very basic).
- It is 7 for neutral solution, greater than 7 for basic solution and less than 7 for acidic solution.
- Pure water is neutral because of the absence of free ions.
- When milk turns sour, it pH becomes less than 6.
- When pH of rain water goes below 5.6, it is called **acid rain**.

pH of some common substances

Substance	pH	Substance	pH
Gastric juice	1.0-3.0	Rain water	6.0
Soft drinks	2.0-4.0	Tears	7.4
Lemon	2.2-2.4	Sea-water	8.5
Vinegar	2.4-3.4	Milk of magnesia	10.5
Urine (human)	4.8-8.4	Milk (cow)	6.3-6.6
Saliva (human)	6.5-7.5	Blood plasma (human)	7.30-7.42

Salts

- Salts are produced by the neutralisation reaction between acid and base.
- Common salt [sodium chloride, NaCl] is formed by the combination of hydrochloric acid and sodium hydroxide.
- It is the major component in our food. Sea-water contains many salts dissolved in it.

Bleaching Powder

- Bleaching powder is produced by the action of chlorine on dry slaked lime [$Ca(OH)_2$].
- The chemical name of bleaching powder is calcium oxychloride.
- It is used as a disinfectant for water to make it free of germs.

Caustic Soda

- Caustic soda is chemically sodium hydroxide, [NaOH].
- It is used in household bleaches, bleaching fabric, etc.

Baking Soda

- Baking soda is sodium hydrogen carbonate [$NaHCO_3$].
- It is used in soda–acid fire extinguishers, as mild antiseptics for skin, etc.

Washing Soda

- Washing soda is chemically sodium carbonate decahydrate [$Na_2CO_3 . 10 H_2O$].
- It is used in glass, soap and water industries and also for removing permanent hardness of water.

Plaster of Paris

- Plaster of Paris [$CaSO_4 .1/2 H_2O$] is obtained by heating gypsum [$CaSO_4 \cdot 2H_2O$] at 373 K.
- Chemically, it is calcium sulphate hemihydrate.
- It is used by doctors for joining the fractured bones at right position.

Exam Pattern Questions

1 Acids change the colour of blue litmus to
(a) white (b) red (c) green (d) purple

2 Vinegar contains which of the following acid?
(a) Oxalic acid (b) Lactic acid
(c) Citric acid (d) Acetic acid

3 Which of the following is an acid?
(a) Lime (b) Quick lime
(c) HCl (d) NaOH

4 Acetic acid is also known as
(a) formic acid
(b) methanoic acid
(c) ethanoic acid
(d) tartaric acid

5 Acid reacts with metal to liberate which of the following gas?
(a) Nitrogen (b) Hydrogen
(c) Carbon dioxide (d) Oxygen

6 In our stomach, which one of the following acid is present?
(a) Sulphuric acid
(b) Hydrochloric acid
(c) Methanoic acid
(d) None of the above

7 Ant-stings contains which acid
(a) formic acid (b) lactic acid
(c) oxalic acid (d) None of these

8 Which of the following acid do not contain oxygen?
(a) Nitric acid (b) Hydrochloric acid
(c) Sulphuric acid (d) All of these

9 The acid in gastric juice is
(a) acetic acid (b) nitric acid
(c) hydrochloric acid (d) sulphuric acid

10 Bases turn red litmus solution into
(a) green (b) blue
(c) colourless (d) yellow

11 Which one of the following is an example of a base?
(a) Sodium hydroxide (b) Sodium chloride
(c) Magnesium chloride (d) All of these

12 Acids react with bases to produce
(a) salt (b) water
(c) base (d) Both (a) and (b)

13 Which one of the following is a major component of a soap?
(a) Potassium hydroxide (b) Calcium oxide
(c) Sodium carbonate (d) Hydrochloric acid

14 The chemical name of lime stone is
(a) calcium chloride (b) calcium oxide
(c) calcium carbonate (d) calcium sulphate

15 Basicity represents the number of replaceable?
(a) H^+ ions (b) OH^- ions
(c) H^- ions (d) None of these

16 Antacids are
(a) base (b) acid (c) salt (d) buffer

17 Litmus is extracted from
(a) lichen (b) tamarind
(c) neem (d) mango tree

18 Which one of the following is an example of natural indicator?
(a) Methyl orange (b) Litmus
(c) Methyl red (d) Phenolphthalein

19 In acidic medium, phenolphthalein becomes
(a) red (b) blue
(c) purple (d) colourless

20 Which one of the following is used as olfactory indicator?
(a) Vanilla extract (b) Carrot
(c) Onion (d) Both (a) and (c)

21 Which of the following has pH value7?
(a) Pure water (b) Rain water
(c) Basic solution (d) Lemon

22 pH value of gastric juice is
(a) 1.0-3.0 (b) 6.0 (c) 6.5-7.5 (d) 7.4

23 The pH of fresh milk is 6, when it turns sour, the pH
(a) becomes <6
(b) remains the same, i.e. 6
(c) becomes >6
(d) becomes neutral, i.e. 7

24 pH value of milk of magnesia is
(a) 10.5 (b) 9.5
(c) 8.4 (d) 10.9

25 Which of the following is maximum present in acid rain?
(a) HCl (b) HNO_3
(c) H_2SO_4 (d) H_2CO_3

26 Common salt is chemically
(a) sodium hydroxide
(b) sodium chloride
(c) magnesium hydroxide
(d) magnesium chloride

27 Table salt is
(a) sodium chloride (b) sodium hydroxide
(c) calcium hydroxide (d) calcium oxide

28 Bleaching powder is manufactured through a reaction between
(a) slaked lime and chlorine
(b) quick lime and chlorine
(c) washing soda and ammonia
(d) baking soda and iodine

29 Bleaching powder is used as a/an
(a) antiseptic (b) disinfectant
(c) antibiotic (d) antipyretic

30 The chemical name of baking soda is
(a) sodium hydroxide
(b) sodium hydrogen carbonate
(c) sodium chloride
(d) calcium chloride

31 Which one of the following chemical is used in fire-extinguishers?
(a) Washing soda (b) Baking soda
(c) Plaster of Paris (d) None of these

32 Permanent hardness of water can be removed by using
(a) washing soda
(b) baking soda
(c) caustic soda
(d) bleaching powder

33 Chemical formula of washing soda is
(a) $CaSO_4 \cdot 2H_2O$ (b) $CaSO_4 \cdot \frac{1}{2}H_2O$
(c) $Na_2CO_3 \cdot 10\ H_2O$ (d) $NaHCO_3$

34 Detergent used for cleaning clothes are
(a) carbonate (b) bicarbonate
(c) sulphonate (d) sulphate

35 The chemical formula of plaster of Paris is
(a) $CaSO_4 \cdot 5H_2O$ (b) $2CaSO_4 \cdot H_2O$
(c) $(CaSO)_2 \cdot 2H_2O$ (d) $CaSO_4 \cdot MgO$

36 Plaster of Paris is obtained by heating
(a) washing soda
(b) gypsum
(c) sodium chloride
(d) sodium hydroxide

37 Plaster of Paris is used to protect broken bones chemically, it is
(a) slaked lime
(b) calcium carbonate
(c) calcium oxide
(d) gypsum

Answers

1 *(b)*	2 *(d)*	3 *(c)*	4 *(c)*	5 *(b)*	6 *(b)*	7 *(a)*	8 *(b)*	9 *(c)*	10 *(b)*
11 *(a)*	12 *(a)*	13 *(a)*	14 *(c)*	15 *(a)*	16 *(a)*	17 *(a)*	18 *(b)*	19 *(d)*	20 *(d)*
21 *(a)*	22 *(a)*	23 *(a)*	24 *(a)*	25 *(c)*	26 *(b)*	27 *(a)*	28 *(a)*	29 *(b)*	30 *(b)*
31 *(b)*	32 *(a)*	33 *(c)*	34 *(a)*	35 *(b)*	36 *(b)*	37 *(d)*			

Chapter 15 Metals and Non-metals

Metals

- Elements which form positive ions by losing electrons are called metals.
- The first metal used by man was copper.
- Metals are lustrous, ductile, malleable and good conductors of heat and electricity.
- They are solid at room temperature except mercury which is a liquid.

Characteristics of Metals

- Almost all the metals combine with oxygen (or air) to form metal oxides that are basic in nature.
- Aluminium oxide and zinc oxide are amphoteric in nature, i.e. acidic as well as basic.
- Metals react with water to produce a metal hydroxide and hydrogen gas.
- Metals like potassium and sodium reacts violently with cold water.
- Sodium (Na) and potassium (K) are kept in 'kerosene' in order to avoid contact with both air and water.
- Metals like aluminium, iron and zinc do not react either with cold or hot water. They react with steam.

- Lead, copper, silver and gold do not react with water at all.
- Except a few less reactive metals (such as Cu, Hg, Ag, Pt, etc.), all metals react with dil. sulphuric acid, hydrochloric acid to produce salt and hydrogen gas.
- *Aqua-regia* is a freshly prepared mixture of concentrated hydrochloric acid in the ratio of 3 : 1. Reactive metal can displace a comparatively less reactive metal from its compounds in aqueous salt solution in molten form.

Non-metals

- Non-metals are those which form negative ions by gaining electrons.
- These are poor conductors of heat and electricity.
- Carbon, iodine, sulphur, oxygen, hydrogen, etc., are the examples of non-metals.
- Except bromine which is a liquid, non-metals are either solids or gases.

Characteristics of Non-metals

- Non-metals do not react with water or steam to evolve hydrogen gas.
- Non-metals do not react with dilute acids to release hydrogen gas.
- Non-metals also show displacement reaction like metals.

Noble Gases

- Examples of noble gases are helium (He), neon (Ne), argon (Ar), krypton (Kr), xenon (Xe) and radon (Rn).
- Helium is used for filling balloons, aircraft tyres, etc.
- It is also used as a heat transferring agent in gas cooled nuclear reactors.
- Neon is used as sign bulb in indicators.
- Argon is used to generate inert atmosphere for welding and to fill incandescent light bulbs.
- A mixture of mercury vapours and argon gas is filled in tube lights.
- Xenon is known as **stranger gas**. Xenon mixed with krypton is used in high intensity, short exposure photographic flash tubes.

Colours in Fireworks

Elements/Compounds	Colour
Barium	Green
Calcium salts	Orange
Copper	Blue-green
Magnesium	Brilliance white
Strontium salt	Red
Sodium compounds	Yellow
Aluminium, titanium	Silver
Cesium	Indigo

Metalloids

- Metalloids have properties between metals and non-metals.
- Arsenic, antimony, germanium, telurium, silicon, boron and polonium are the examples of metalloids.
- Gallium arsenide (GaAs) is the cheapest semiconductor.

Metallurgy

- It is the process of extraction of metal from its ores.
- **Minerals** are the substance in the form of which metal is found in nature. The minerals from which metal can be obtained conveniently and beneficially, are called **ores**.
- All ores are minerals but all minerals are not ores.
- The impurities associated with the ore are called gangue or matrix.
- In electrolytic refining anode is made up of impure metal and cathode is made by thin strip of pure metal.

Ores of Some Important Metals

Metal	Ores
Sodium (Na)	Chile salt petre ($NaNO_3$)
	Common salt or brine (NaCl)
Aluminium (Al)	Bauxite ($Al_2O_3 \cdot 2H_2O$)
	Corundum (Al_2O_3)
	Cryolite (Na_3AlF_6)
	Feldspar ($KAlSi_3O_8$)
Potassium (K)	Nitre (KNO_3)
	Carnallite ($KCl \cdot MgCl_2 \cdot 6H_2O$)
Magnesium (Mg)	Dolomite ($MgCO_3 \cdot CaCO_3$)
	Epsom salt ($MgSO_4 \cdot 7H_2O$)
Calcium (Ca)	Calcite ($CaCO_3$)
	Fluorspar (CaF_2)
Copper (Cu)	Copper glance (Cu_2S)
	Copper pyrites ($CuFeS_2$)

Metal	Ores
Silver (Ag)	Ruby silver ($Ag_2S \cdot Sb_2S_3$)
	Horn silver (AgCl)
Zinc (Zn)	Zinc blende (ZnS)
	Calamine ($ZnCO_3$)
Mercury (Hg)	Cinnabar (HgS)
Tin (Sn)	Cassiterite (SnO_2)
Lead (Pb)	Galena (PbS)
	Cerrusite ($PbCO_3$)
Iron (Fe)	Haemetite (Fe_2O_3)
	Magnetite (Fe_3O_4)
	Siderite ($FeCO_3$)
Uranium (U)	Pitch blende (kernatite) (U_3O_8)
Thorium (Th)	Monazite

Alloys

- Alloys are mixtures of two metals or a metal and a non-metal.
- They have different properties from the main metal. An alloy of mercury is called amalgam.

Alloys their Composition and Uses

Alloy	Composition	Uses
Brass	Copper (70%) + Zinc (30%)	In making utensils
Bronze	Copper (90%) + Tin (10%)	In making coins, bell, utensils
Gun-metal	Copper (88%) + Tin (10%) + Zinc (2%)	In making gun, barrels, gears and bearings
German silver	Copper (60%) + Zinc (20%) + Nickel (20%)	In making utensils
Solder	Lead (50%) + Tin (50%)	For soldering
Bell metal	Copper (80%) + Tin (20%)	For casting bells, statues
Muntz metal	Copper (60%) + Zinc (40%) + Traces of iron	In making coins
Magnalium	Aluminium (95%) + Magnesium (5%)	For frame of aeroplane
Duralumin	Aluminium (94%) + Copper + Magnesium and manganese	For making automobile parts
Type metal	Lead (80%) + Antimony (15%) + Tin (5%)	In printing industry
Stainless steel	Iron (75%) + Chromium (15%), Nickel (10%) + Carbon (0.5%)	For making utensils and surgical cutlery
Babbitt metal	Tin (89%) + Antimony (9%) + Copper (2%) (Nickel + Chromium)	In making heater coil

Exam Pattern Questions

1 The first metal used by man was
(a) gold (b) silver (c) copper (d) iron

2 The most abundant metal in the Earth's crust is
(a) Si (b) Fe (c) Al (d) Cu

3 Which one of the following metals occur in nature in free state?
(a) Gold (b) Sodium (c) Aluminium (d) Copper

4 The lustre of the metals is because of
(a) high density, due to closed packing of atoms
(b) high polish
(c) reflection of light due to the presence of free electrons
(d) absorption of light due to the presence of cavities

5 Which one of the following is the softest?
(a) Sodium (b) Aluminium
(c) Iron (d) Copper

6 The ability of metals to be drawn into thin wire is known as
(a) ductility (b) malleability
(c) sonorousity (d) conductivity

7 The best and the poorest conductors of heat are respectively
(a) silver (Ag) and lead (Pb)
(b) copper (Cu) and aluminium (Al)
(c) silver (Ag) and gold (Au)
(d) copper (Cu) and gold (Au)

8 Which of the following properties is generally not shown by metals?
(a) Electrical conduction (b) Sonorous in nature
(c) Dullness (d) Ductility

9 Which of the following metals has least melting point?
(a) Gold (b) Mercury (c) Silver (d) Copper

10 NaOH cannot be stored in
(a) Al vessel (b) Zn vessel
(c) Both 'a' and 'b' (d) None of these

11 Gold and silver are called noble metals because
(a) they do not normally, react in their natural environment
(b) ladies of royalty wear them as jewellery
(c) they are worn by noblemen
(d) even acids cannot dissolve them without strong heat

12 Which metal burns in air with golden flame?
(a) Zn (b) K (c) Mg (d) Na

13 Which one of the following metals does not react with cold as well as hot water?
(a) Na (b) Ca (c) Mg (d) Fe

14 Which one of the following elements cannot displace hydrogen gas from a dilute acid?
(a) Zinc (b) Copper
(c) Magnesium (d) Iron

15 Which one of the following metals does not react with water to produce hydrogen?
(a) Potassium (b) Cadmium
(c) Sodium (d) Lithium

16 When an alkali metal reacts with water, which one of the following gases is produced?
(a) Hydrogen (b) Oxygen
(c) Hydrogen peroxide (d) Ozone

17 Which among the following liquid is non-metal?
(a) Mercury (b) Bromine
(c) Water (d) Alcohol

18 The gas used to dilute oxygen for breathing by deep sea divers is
(a) neon (b) argon (c) nitrogen (d) helium

19 Which of the inert gases can form compounds?
(a) Helium (b) Xenon (c) Krypton (d) Argon

20 The noble gas used in radiotherapy is
(a) neon (b) argon (c) radon (d) xenon

21 Which one of the following element is an example of noble gas?
(a) Nitrogen (b) Hydrogen (c) Chlorine (d) Helium

22 Electric bulbs are filled with
(a) nitrogen (b) carbon dioxide
(c) argon (d) oxygen

23 An inert gas mixed with oxygen given to patients suffering from restricted breathing is
(a) helium (b) krypton (c) radon (d) argon

24 Metalloids are
(a) alloys of alkali metals with other metals
(b) colloids of metals
(c) elements having some properties of both metals and non-metals
(d) metals heavier than lead

25 Amalgam is a mixture of
(a) any non-metal with chlorine
(b) any non-metal with fluorine
(c) any non-metal with lead
(d) any metal with mercury

26 Which of the following metals does not form amalgam?
(a) Zinc (b) Copper
(c) Magnesium (d) Iron

27 Brass is made of
(a) copper and tin (b) tin and lead
(c) copper and zinc (d) copper, tin and zinc

28 Bronze statues and articles of copper slowly tarnish in air and turn green. This green colour is due to the formation of
(a) basic copper carbonate (b) an oxalate
(c) copper sulphate (d) copper oxide

29 German silver is an alloy of
(a) gold and silver (b) copper and silver
(c) copper, zinc and silver (d) copper, zinc and nickel

30 Magnalium is an alloy of
(a) aluminium and magnesium
(b) magnesium and zinc
(c) manganese and magnesium
(d) aluminium and zinc

31 Stainless steel is an alloy of
(a) chromium and carbon
(b) chromium, carbon, nickel and iron
(c) chromium and iron
(d) carbon and iron

32 Which of the following element is not present in stainless steel?
(a) Iron (b) Tungsten
(c) Chromium (d) Nickel

Answers

1 *(c)*	2 *(c)*	3 *(a)*	4 *(c)*	5 *(a)*	6 *(a)*	7 *(a)*	8 *(c)*	9 *(b)*	10 *(c)*
11 *(a)*	12 *(d)*	13 *(d)*	14 *(b)*	15 *(b)*	16 *(a)*	17 *(d)*	18 *(d)*	19 *(b)*	20 *(c)*
21 *(d)*	22 *(c)*	23 *(a)*	24 *(c)*	25 *(d)*	26 *(d)*	27 *(c)*	28 *(a)*	29 *(d)*	30 *(a)*
31 *(b)*	32 *(b)*								

Chapter 16 Carbon and its Compounds

Earth's crust has only 0.02% carbon in the form of minerals (like carbonate, hydrogen carbonates, coal and petroleum) and the atmosphere has 0.03% of carbon dioxide.

Carbon

Carbon (C) is a member of group-14 in the periodic table.

Allotropes of Carbon

Carbon exists in different allotropic forms (exist in two or more different forms). These are as follows

- **Crystalline form** e.g. diamond, graphite and fullerene.
- **Micro-crystalline form or amorphous form**, e.g. coal, coke, lamp black and charcoal.

Diamond

- Diamond is a colourless transparent substance with extra ordinary brilliance due to its high refractive index.
- In diamond, each carbon atom is linked to four other carbon atoms by strong covalent bond.

It is used as knives for cutting marble, granite and glass.

Graphite

- Graphite is a greyish black, opaque substance.
- It is a good conductor of electricity (due to the presence of free electrons) but bad conductor of heat.
- In graphite, each carbon atom is linked with three other carbon atoms by strong covalent bonds.
- Graphite is used as a powdered lubricant for the parts of machinery.
- It is used for making electrodes of cells and lead for pencils as it can mark paper black.

Hydrocarbon

- The organic compounds containing only carbon and hydrogen are called hydrocarbons. e.g. CH_4, C_2H_6, C_2H_4 and C_2H_2.
- Hydrocarbon can be classified as
  (i) Saturated hydrocarbons
  (ii) Unsaturated hydrocarbons

Saturated Hydrocarbons

- The hydrocarbon in which all the carbon atoms are linked by only single bonds are called saturated hydrocarbons.

Alkanes

- An alkane is a hydrocarbon in which the carbon atoms are connected by only single covalent bonds.
- The general formula of saturated hydrocarbon or alkane is C_nH_{2n+2}, where n is number of carbon atom.

Unsaturated Hydrocarbons

- The hydrocarbon in which atleast one double or triple bond (or multiple bond) is present alongwith single bond are called unsaturated hydrocarbons.
- Alkenes and alkynes are unsaturated hydrocarbons.

Alkenes

- Alkenes are unsaturated hydrocarbons, which contain double bond (—C═C—).
- It is called olefins (oil forming).
- Alkene form a homologous series having formula C_nH_{2n}.
- Ethylene (C_2H_4) is the first member of alkene series.

Alkynes

- Alkynes are unsaturated hydrocarbons which contain a triple bond (— C ≡ C —).
- Alkynes forms a homologous series with formula C_nH_{2n-2}.
- Most common example of alkynes is ethyne (C_2H_2).

Functional Group

- An 'atom' or 'a group of atoms' which makes a carbon compound (or organic compound) reactive and decides its properties (or function) is called a functional group.
- Alcoholic group '— OH' present in ethanol (C_2H_5OH) is an example of a functional group.
- Organic compounds containing same functional group have similar chemical properties.
- The physical and chemical properties of the compounds of different functional groups are different.

Isomerism

- The organic compound having the same molecular formula but different properties are known as isomers and the phenomenon is called isomerism.
- There are mainly two types of isomerism : structural and stereoisomerism.
- Structural isomerism is due to the difference in the mode of linking of atoms.
- Stereoisomerism is due to the difference in the arrangement of atoms or groups in space or in 3-D structure.

Exam Pattern Questions

1 In all biological compounds, the most fundamental element is
(a) nitrogen (b) oxygen
(c) carbon (d) sulphur

2 Carbon exists in the atmosphere in the form of
(a) carbon monoxide
(b) carbon monoxide in traces and carbon dioxide
(c) carbon dioxide
(d) coal

3 Which of the following do not contain carbon?
(a) Diamond (b) Graphite
(c) Coal (d) sand

4 Which one of the following is not an allotrope of carbon?
(a) Soot (b) Graphite
(c) Diamond (d) Carborundum

5 The pure form of carbon is
(a) diamond (d) graphite
(c) charcoal (d) fullerene

6 Which allotropy of carbon is in rigid three dimensional structures?
(a) Graphite (b) Fullerene
(c) Diamond (d) Carbon black

7 The nature of chemical bonding in diamond is
(a) ionic (b) covalent
(c) coordinate (d) metallic

8 Diamonds are glittering and attractive because light incident on them undergoes
(a) highest refraction
(b) multiple internal reflections
(c) multiple surface reflections
(d) hundred per cent transmission

9 Diamond used is jewellery is
(a) a compound
(b) a mixture of compounds
(c) a metal
(c) an element

10 The percentage of lead in lead pencil is
(a) 0 (b) 100
(c) 77 (d) 65

11 Graphite is used in nuclear reactor
(a) as a lubricant
(b) for reducing velocity of neutrons
(c) for lining the inside of the reactor as an insulator
(d) as a fuel

12 Which of the following allotrope of carbon is electrical conductor?
(a) diamond (b) graphite
(c) Both (a) and (b) (d) None of these

13 Pencil lead is
(a) graphite (b) charcoal
(c) lamp black (d) coal

14 Diamond and graphite are examples of
(a) metal and non-metal (b) elements
(c) compounds (d) mixture

15 Buckminster fullerene is an allotropic form of
(a) phosphorus (b) sulphur
(c) carbon (d) tin

16 Which of the following statement is correct?
(a) Fullerenes have only six-membered carbon rings
(b) Fullerenes are cage-like molecules
(c) Diamond is thermodynamically the most stable allotrope of carbon
(d) Graphite is slippery and hard and is therefore used as a dry lubricant in machines

17 The number of carbon atoms joined in a spherical molecule of Buckminster fullerene is
(a) fifty (b) sixty
(c) seventy (d) ninety

18 Olefins are
(a) alkene (b) alkyne
(c) alkane (d) None of these

19 C_2H_4 is a/an
(a) alkane (b) alkene
(c) alkyne (d) None of these

20 Which of the following compounds is unsaturated?
(a) C_8H_{18} (b) C_7H_{16}
(c) C_9H_{20} (d) $C_{10}H_{18}$

21 If different carbon atoms are joined together to form open chain of carbon atoms with single bond only in a compound then such compounds are termed as
(a) alkenes (b) alkynes
(c) benzene (d) alkanes

22 Alkanes are inert under normal conditions. They do not react with
(a) acids (b) bases
(c) Both (a) and (b) (d) None of these

23 The natural source of alkanes is
(a) petroleum (b) natural gas
(c) Both (a) and (b) (d) Neither (a) nor (b)

24 Alkynes have the general formula
(a) C_nH_{2n} (b) C_nH_{2n+4}
(c) C_nH_{2n-2} (d) C_nH_{2n}

25 Which of the following compound is an alkyne?
(a) C_2H_6 (b) C_2H_4
(c) C_3H_4 (d) C_3H_6

26 Which of the following hydrocarbons have only one structure?
(a) Methane (b) Ethane
(c) Propane (d) All of these

27 The gas used for artificial ripening of green fruit is
(a) acetylene (b) ethylene
(c) ethane (d) carbon dioxide

28 Which of the following gases is found in coal mines?
(a) Methane (b) Propane
(c) Ethane (d) Butane

29 Which of the following molecule contain alcohol group?
(a) CH_3OH (b) CH_3CHO
(c) CH_3COOH (d) CH_3CH_3

30 Alkanes having difference in properties due to difference in their structures are known as
(a) chain isomers (b) position isomers
(c) structural isomers (d) functional isomers

Answers

1 (c)	2 (b)	3 (d)	4 (d)	5 (a)	6 (c)	7 (b)	8 (b)	9 (c)	10 (a)
11 (b)	12 (b)	13 (a)	14 (b)	15 (c)	16 (d)	17 (b)	18 (a)	19 (b)	20 (d)
21 (d)	22 (c)	23 (c)	24 (c)	25 (c)	26 (d)	27 (b)	28 (a)	29 (a)	30 (c)

Chapter 17 Environmental Chemistry

The branch of chemistry that deals with the study of chemical composition of environment and chemical changes occurring is called the environmental chemistry.

Atmosphere

Earth is surrounded by a covering of various gases, called atmosphere.

Composition of Atmosphere

Gases	Composition percent
Nitrogen	78.08%
Oxygen	20.95%
Argon	0.93%
Carbon dioxide	0.033%
Other gases	0.007%

Pollutants

- The substance that contaminate the environment is called pollutants.
- *On the basis of its state pollutants are classified as:*
  - **Solid pollutants** Ashes sludges , pesticides, insecticides, etc.
  - **Liquid pollutants** Wastes containing faecal matter, urine, sewage, etc.
  - **Gaseous pollutants** CO, NO, CO_2, SO_3, NO_2, etc.
  - **Invisible pollutants** Radiation, noise, heat, etc.

Types of Pollution

Air Pollution

- It is a mixture of solid particle and gases in air.
- Car emissions, chemical, dust, pollen spores may be suspended as particles.

Water Pollution

- It is due to the presence of foreign substances in water.
- It can also be due to metals. e.g.,

Element	Disease
Chromium and arsenic	Cancer
Cadmium	Itai-itai disease
Mercury	Minamata disease

Soil Pollution

It is alteration in soil. It is caused by pesticides like insecticides (e.g. DDT, BHC etc.), herbicides (e.g. sodium chlorate, sodium arsenate benzipam) and fungicides
(e.g. organomercury compounds bordeaux mixture).

Greenhouse Effect

It is the heating of Earth and its objects because of the trapping of IR radiations by carbon dioxide (CO_2), methane (CH_4), Nitrogen oxide NO ozone (O_3), CFC's and water vapours.

Global Warming

- It is a result of increased concentration of greenhouse gases.
- It may result in melting of ice caps and glaciers, spreading of several infections diseases like malaria, sleeping sickness, etc.

Acid Rain

- It has pH less than 5. It is due to oxides of nitrogen and sulphur.
- It damages the buildings and other structures made up of limestone as marble, corrodes metal pipes, results in several diseases.
- pH of normal rain water is 5.6.

Exam Pattern Questions

1 Environmental chemistry deals with the study of the
(a) origin of chemical species in environment
(b) effect of chemical species in environment
(c) reactions of chemical species in environment
(d) All of the above

2 Pollutants can be found in the form of
(a) solid (b) liquid
(c) gas (d) All of these

3 Which of the following pollutant(s) catalyse(s) the oxidation of sulphur dioxide to sulphur trioxide?
(a) Particulate matter (b) CO_2
(c) NO_2 (d) All of these

4 In an automobile engine, (at high temperature) when fossil fuel is burnt, N_2 and O_2 combine to yield
(a) NO (b) NO_2
(c) HNO_3 (d) Both (a) and (b)

5 Carbon monoxide is mainly released into air by
(a) automobile exhaust
(b) incomplete combustion of coal
(c) incomplete combustion of firewood
(d) All of the above

6 Which of the following gases does not cause global warming?
(a) CO_2 (b) O_3
(c) CO (d) Chlorofluorocarbons

7 Which of the following greenhouse gas is released in paddy field?
(a) CFCs (b) CH_4
(c) SO_2 (d) All of these

8 Among the following gases which one is damaging the ozone layer?
(a) CFCs (b) CO_2 (c) CH_4 (d) SO_2

9 Which of the following chemicals increases when chemical fertilizers are used in excess?
(a) Nitrogen oxide (b) Carbon dioxide
(c) Carbon monoxide (d) Methane

10 pH of normal rain water is
(a) 3 (b) 7 (c) 5.6 (d) 10

11 Which among the following oxides deposit(s) as acid in atmosphere?
(a) Oxide of sulphur (b) Oxide of phosphorus
(c) Oxide of nitrogen (d) Both (a) and (c)

12 Which type of activity is not a cause of acid rain?
(a) Emission from motor vehicles
(b) Generation of electricity in thermal power stations
(c) Production of carbon monoxide during combustion of wood
(d) Use of fossil fuel in furnaces

13 The main constituent(s) of acid rain is/are
(a) H_2SO_4 (b) HNO_3
(c) HCl (d) Both (a) and (b)

14 CFCs are also known as
(a) pyrenes (b) freons
(c) acroleins (d) PAN

15 The depletion of ozone leads to the formation of
(a) ozone hole (b) ozone centre
(c) ozone point (d) All of these

16 Which of the following pesticide cause severe nerve toxicity?
(a) DDT (b) Carbamate
(c) Aldrin (d) None of these

17 Which of the following is/are example(s) of herbicides?
(a) Sodium chlorate (b) Sodium arsenite
(c) $KMnO_4$ (d) Both (a) and (b)

Answers

1 *(d)*	2 *(d)*	3 *(a)*	4 *(d)*	5 *(a)*	6 *(c)*	7 *(b)*	8 *(a)*	9 *(a)*	10 *(c)*
11 *(d)*	12 *(c)*	13 *(d)*	14 *(b)*	15 *(a)*	16. *(b)*	17 *(d)*			

Chapter 18 Introduction to Biology

- Biology is the branch of science that deals with the study of living organisms, i.e. plants and animals.
- It has two major parts, *viz*. Botany (study of plants) and Zoology (study of animals).
- The study of biology incorporates several branches. Some of the major ones are enlisted in the table below

Living and Non-Living

- The living and non-living both type of things are found in biological world. Both the things are made up of different elements. The body of living beings are made up of organic and inorganic compounds.
- Besides this living beings show certain special features like growth, reproduction, metabolism, response to stimuli which is not found in non-living things.

Protoplasm

- It is a complex, granular elastic viscous and colourless substance which constitutes the living part of the cell.

Growth

- It is defined as irreversible permanent increase in size of an organ or its parts or in individual as a whole. It is limited in animals but unlimited in plants.

Differences between Living and Non-living things

Characteristic feature	Living things	Non-living things
Cellular structure	Living organisms are made up of cells.	Non-living things lack cellular structure.
Growth	They grow in height, weight, size or volume.	No growth occurs.
Nutrition	Food is needed for energy and performing life activities.	They do not require any nutrition.
Respiration	Living things breathe and respire to obtain energy.	They do not breathe or respire.
Movement	They are able to move their body parts or body as a whole.	They cannot move unless some external force is applied.
Response	Show response to various stimuli.	Show no response.
Reproduction	Give birth to more of their kind.	Do not reproduce.
Excretion	Waste or unwanted materials, are excreted from the body.	Excretion does not occur in them.
Lifespan	Living organisms have a definite lifespan.	No definite lifespan.

Branches of Biology

Name of Branch	Concerned Field
Agriculture	Study of producing crops from the land
Anatomy	Study of the animal forms with an emphasis on human bodies
Anthology	Study of flowers
Anthropology	Study of apes and man
Apiculture	Honey industry (Beekeeping)
Cardiology	Study of heart
Cryogenics	Study concerning with the application and uses of very low temperature
Cytology	Study of cells
Dermatology	Study of skin
Entomology	Study of insects
Floriculture	Study of flower yielding plants

Name of Branch	Concerned Field
Genetics	Study of heredity and variations
Horticulture	Study of garden cultivation
Herpetology	Study of reptiles
Ichthyology	Study of fishes
Mycology	Study of fungus
Myology	Study of muscles
Nephrology	Study of kidneys
Ornithology	Study of birds
Phycology	Study of algae
Palaentology	Study of fossils
Pedology	Study of soil
Pathology	Study of disease causing organisms
Physiology	Science dealing with the study of functions of various parts of organisms
Sericulture	Silk industry
Serpentology	Study of snakes
Taxonomy	Study of classification of organisms
Virology	Study of virus

Important Scientists in Biology

Father of Biology	Aristotle
Father of Zoology	Aristotle
Father of Botany	Theophrastus
Father of Genetics	GJ Mendel
Father of Medicine	Hippocrates
Father of Modern Surgery	Joseph Lister
Father of Taxonomy	Carolus Linnaeus
Father of Palaentology	Leonardo da Vinci

Some Important Inventions/Discoveries

Inventions/Discoveries	Scientists
Antibiotic/Penicillin	Alexander Fleming
Antiseptic	Joseph Lister
Artificial Kidney	William Lister
Blood Circulation	William Harvey
Blood Transfusion	Jean-Baptiste Denys
Blood Groups	Karl Landsteiner
DNA Structure (Double Helix)	Watson and Crick
DNA Fingerprinting	Alec Jaffreys
Electrocardiogram (ECG)	Willem Einthoven
Insulin	Banting and MacLeod
Malarial Parasite	Laveran
Mitosis	Fleming
Pasteurisation	Louis Pasteur
Polio Vaccine	Salk and Sabin
Stethoscope	Rene Laennec
Tuberculosis Germs	Robert Koch
Vaccination	Edward Jenner
X–ray	WC Roentgen

Diagnostic Imaging

- **X-Rays** It create images of the insides of our body and mainly used for checking broken bones.
- **CT Scan** Computerised tomography is mainly used to look for broken bones, cancers, blood clots, signs for heart disease, internal bleedings, etc.
- **Magnetic Resonance Imaging** (MRI) It diagnoses a variety of conditions like torn, ligaments, tumours, etc.
- **Ultrasound** It is used look at organs and structures inside the body. It also helps in observing the heart, blood vessels, kidneys, liver and other organs.

Some Medical Terms

- **Allergy** A misguided reaction to foreign substance by the immune system.
- **Angiography** A procedure performed to new blood vessels after injecting them with a radioopaque dye that outlines them on X-ray. It can be usefully used to look at arteries including the brain, neck, heart, aorta, chest etc.
- **Biopsy** The removal of a sample of tissue for examination under a microscope to check for cancer cells or other abnormalities.
- **ICU** (Intensive Care Unit) It is designated as the area of a hospital facility that is dedicated to the care of patient who are seriously ill.
- **Infertility** Diminished or absent ability to conceive and bear offsprings.
- **Intravenous** Phenomenon of injecting into a vein.
- **Artificial kidney** A device containing tubes of chambers of a special membrane immersed in a bath of dialysing solution used to remove waste material from the blood of patients whose kidneys do not function properly.

Medical Equipments

- **CAT Scanner** Computerised Axial Tomography (CAT) scanner, a machine for photographing a selected plane of the human body using X-ray.
- **Electrocardiogram (ECG)** Graphically records the variations in the electrical potential produced by the rhythmic contractions of the heart used to check heat ailments.
- **Electroencephalography** (EEG) Records changes in the electric potential in various areas of the brain by means of electrodes placed on the scalp or on the brain itself.
- **Endoscope** Used for internal examination by direct vision through a lighted tube fitted with a system of lenses.
- **Glucometer** A device used to determine the approximate concentration of glucose in the blood.
- **Laproscope** Used for the examination of abdominal cavity.
- **Microscope** A device used to see objects that are too small to be seen with the naked eye. In medical field, it help in pathology for diagnostic purposes.
- **Sphygmomanometer** Device used to measure blood pressure.
- **Stethoscope** It is an acoustic medical device for auscultation or listening to the internal soundes of an animal or human body.
- **Thermometers** It is a device that measures temperatures or temperature gradient using a variety of different principles.
- **Ventilator** It is a machine designed to mechnically more breathable air into and out of the lung to provide the mechanism of breathing for a patient who is physically unable to breathe.

Exam Pattern Questions

1 The branch of science that deals with the study of apes and man is
(a) Anthology (b) Anthropology
(c) Anatomy (d) Palaentology

2 Herpetology is the study of
(a) reptiles (b) fishes (c) insects (d) soil

3 The morphology and physiology of algae would be studied in
(a) Phycology (b) Mycology
(c) Gerontology (d) Anthology

4 Which of the following studies would be useful for the scientists studying evolution ?
(a) Cardiology (b) Dermatology
(c) Obstetrics (d) Palaentology

5 Dr. Salim Ali is often called as the 'Birdman of India'. Which of the following fields was he related to ?
(a) Entomology (b) Herpetology
(c) Conchology (d) Ornithology

6 Agriculture is closely related to the knowledge of soils, which is dealt in
(a) Floriculture (b) Horticulture
(c) Pedology (d) Pathology

7 Nobel Prize winner Dr. Hargobind Khorana was related to the field of
(a) Biochemistry (b) Genetics
(c) Gerontology (d) Virology

8 To be proficient in the silk industry, one has to have knowledge of
(a) Sericulture (b) Apiculture
(c) Pisciculture (d) None of these

9 A patient suffering from kidney ailment would approach a specialist in
(a) Obstetrics
(b) Neurology
(c) Nephrology
(d) Gerontology

10 'Taxonomy' deals with
(a) tax structure of the country
(b) protection of trees and forests
(c) pollution types
(d) classification of organisms

11 Aristotle is known as Father of
(a) Biology
(b) Zoology
(c) Botany
(d) Both (a) and (b)

12 Joseph Lister used carboxylic acid to clean wounds and is known as
(a) Father of Medicine
(b) Father of Modern Surgery
(c) Father of Fertilisation
(d) Father of Drugs

13 The pioneer for the classification of various organisms was
(a) Carolus Linnaeus (b) Aristotle
(c) Darwin (d) Haeckel

14 Creator of world's first test tube baby was
(a) Marie Brown
(b) Subhash Mukhopadhyay
(c) Robert Edward
(d) Rachel Gurevich

15 The various laws of inheritance were given by
(a) Darwin
(b) Mendel
(c) Lamarck
(d) Morgan

16 The first antibiotic discovered by Alexander Fleming was
(a) Streptomycin (b) Ampicillin
(c) Penicillin (d) Terramycin

17 The parental disputes are effectively sorted by DNA fingerprinting by
(a) Willem Kolff (b) Nirenberg
(c) Ronald Ross (d) Alec Jeffreys

18 Tuberculosis was caused by a bacteria was discovered by
(a) Robert Koch (b) F Pacini
(c) Louis Pasteur (d) Edward Jenner

19 Watson and Crick described the
(a) DNA structure (b) Blood groups
(c) Mitosis (d) Blood transfusion

20 Polio vaccine was invented by
(a) Banting and MacLeod
(b) Salk and Sabin
(c) Watson and Crick
(d) Avery and McCarty

Answers

1 (b)	2 (a)	3 (a)	4 (d)	5 (d)	6 (c)	7 (b)	8 (a)	9 (c)	10 (d)
11 (d)	12 (b)	13 (a)	14 (c)	15 (b)	16. (c)	17. (d)	18. (a)	19. (a)	20. (b)

Chapter 19 Cell and Cell Organelles

Cell and its Discovery

- Cell is the structural and functional unit of an organism.
- It was discovered by **Robert Hooke**.
- Cell theory was given by **Schleiden** and **Schwann** and further explained by **Virchow**, who said that all cells arise from pre-existing cells.

Structural Organisation of Cell

- With the discovery of light and electron microscope, it is possible to observe and understand the complex structure of the cell.
- Structurally, the cell constitutes the following three basic components
  (i) Cell membrane or Plasma membrane
  (ii) Nucleus (iii) Cytoplasm

Various Cell Organelles and their Functions

Cell Organelles	Salient Features/Discoveres	Functions
Cell membrane	Also called plasma membrane. It is selectively permeable.	Transport of molecules occur across it.
Cell wall	Found in plants, fungi, bacteria, algae and some archae animals, made up of cellulose.	Provides shape structural support and protection to the cells.
Nucleus	Also called as 'Brain of the cell'. It contains genetic material in the form of chromosomes. First described by Robert Brown.	Play central role in cellular reproduction.
Cytoplasm	Liquid part between cell membrane and nucleus.	Many subcellular structures are present here site of important biological reactions.
Chromosomes	Term coined by 'Waldeyer'. Diploid number of chromosomes in humans is 46. Always contact for a particular species.	Contains information for inheritance in the form of DNA. Gene is the functional segment of DNA.
Endoplasmic reticulum	These are of 2 types (i) Rough Endoplasmic Reticulum (RER) (contains ribosomes which are site of protein synthesis). (ii) Smooth Endoplasmic Reticulum (SER) (help in manufacture of fat molecules).	Provides surface for the biochemical activites in the cell and serves as channel for transport of materials between cytoplasm and nucleus.
Golgi apparatus	Discovered by Camillo Golgi.	Packaging of substances and secretion. Also involved in the formation of lysosomes.
Lysosomes	Discovered by de Duve. Also called 'suicidal bags'. Contain acid hydrolases.	Digestion of worn-out part of cell.
Mitochondria	First observed by 'Altmann'. Also called 'Powerhouse of the cell' . It has its own DNA and ribosomes.	They produce cellular energy in the form of ATP.
Plastids	Present in all plant cells. These are of following types; chromoplast (coloured), leucoplast (white) and chloroplast (green).	Chromoplasts give colour to flowers and fruits. Leucoplast store nutrients (e.g. amyloplast store starch in potatoes). Chloroplast traps light essential for photosynthesis.

Some Important Facts About Cell

- The cell of prokaryotes lack a well-defined nucleus and cell organelles.
- The biggest cell is the ostrich egg.
- The smallest cell is the PPLO (Pleuro Pneumonia Like Organisms).
- The branch of science that deals with the study of cells is known as **cytology**.
- The longest cell in human body is neuron (nerve cell).
- Unicellular organisms are made up of only one cell, e.g. bacteria, *Paramecium*, etc.
- Multicellular organisms are made up of many cells, e.g. plants and animals.

Tissues

- It can be defined as a group of cells more or less similar in size, shape, performing the same function and having a common origin.
- Tissues are further classified into plant tissue and animal tissue. This is because the structural and functional organisation is different in both, i.e. plants remain stationary while animals move as per their needs, each pursue different feeding methods and are differently adapted.

Plant Tissues

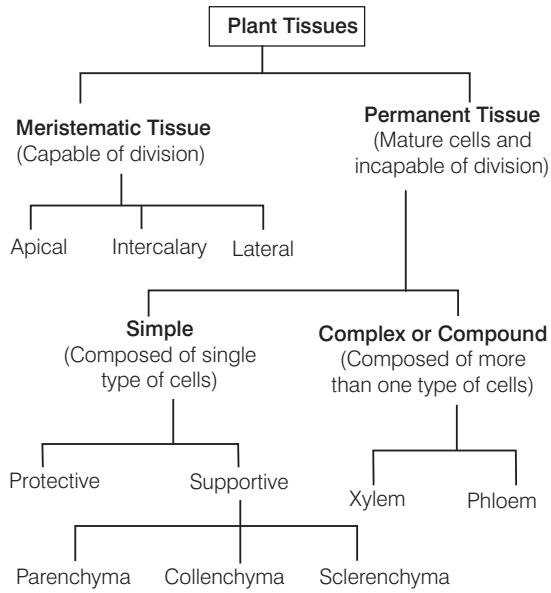

There are different types of plant tissues which perform different functions-like photosynthesis, transport of food, absorption of water from soil, etc. Based upon the dividing capacity plant tissues can be classified into two fundamental types as follows

- Growth in plants is restricted to region of active cell division called **meristems**. Meristems of plant are of three types, i.e. apical meristem present at root and shoot apex, intercalary meristem present between the mature tissues and lateral or secondary meristem that occurs in the mature regions of plant. Apical and intercalary meristems form the primary plant body.
- **Parenchyma** It performs functions like photosynthesis storage and secretion.
- **Collenchyma** These assimilate food and provide mechanical support.
- **Sclerenchyma** These are dead and lack protoplast, they provide mechanical support.
- **Xylem** is a complex tissue that conduct water and minerals.
- **Phloem** It conducts food from the source to all parts of plant.

Animal Tissues

On the basis of their structure and functions, animal tissues are classified into four basic types such as epithelial, connective, muscular and nervous tissue.

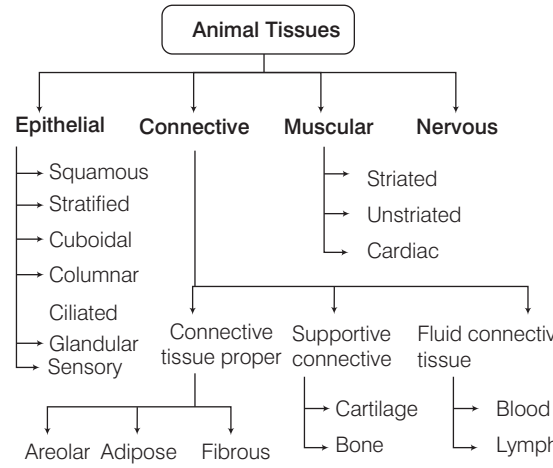

These tissues are further categorised as given below

- **Epithelial tissues** have little intercellular substance between cells and line body's surface facing lumen, cavities, ducts, etc. It is the protective tissue of the animal body, which covers most organs of the body.
- **Connective tissue** aims at binding, supporting and protecting other tissues in the body. Blood is the only type of connective tissue that lacks fibres.
- **Muscular tissue** is responsible for movement and locomotion comprises of cells that exhibit excitability, contractility and extensibility.
- **Nervous tissue** exerts control over body's response to various stimuli. While, neurons are excitable cells that show conductivity too, it is the neuroglial cells that support the neurons structurally.

Exam Pattern Questions

1 The basic unit of an organism is
(a) cell (b) nucleus (c) tissue (d) cytoplasm

2 Cell theory was given by
(a) Schleiden and Schwann
(b) Purkinje
(c) Camillo Golgi
(d) Robert Hooke

3 Cells exists from pre-existing cells. This was suggested by
(a) Schleiden and Schwann
(b) Watson and Crick
(c) Virchow
(d) Robert Brown

4 Nature of the cell membrane is
(a) permeable (b) semi-permeable
(c) selectively permeable (d) impermeable

5 If an animal cell is kept in a concentrated sugar solution then
(a) cell will be swollen
(b) cell will shrink
(c) cell size will remain the same
(d) cell will first shrink and then swell

6 Which of the following organelles are found both in apple tree and an elephant ?
(a) Centriole (b) Chloroplast
(c) Cell wall (d) Cell membrane

7 Membrane that covers the vacuole in a plant cell is called
(a) tonoplast (b) tonoplasm
(c) jacket (d) cell membrane

8 When a plant cell is placed in a honey solution for some time, the cytoplasm tends to move away from the cell wall. This process is called
(a) diffusion (b) pinocytosis
(c) endocytosis (d) plasmolysis

9 The main constituent of cell wall is
(a) cellulose (b) starch
(c) polysaccharide (d) polypeptide

10 Middle lamella of cell wall is composed of
(a) carbohydrate (b) calcium pectate
(c) protein (d) peptidoglycan

11 Network of chromosomes occurs in which cell organelles ?
(a) Endoplasmic reticulum
(b) Nucleus
(c) Mitochondria
(d) Lysosomes

12 Nuclear membrane in continuous with
(a) rough endoplasmic reticulum
(b) smooth endoplasmic reticulum
(c) cell membrane
(d) Golgi bodies

13 Waldeyer gave the term
(a) plastid (b) mitochondria
(c) chromosome (d) nucleus

14 Structural element of chromatin is
(a) histone
(b) acid protein and DNA
(c) nuclear matrix
(d) nucleosomes

15 The cellular structure which constitutes the 'gene' is
(a) ribosome
(b) plastid
(c) DNA
(d) endoplasmic reticulum

16 The organelle that serves as a channel between cytoplasm and nucleus is
(a) Golgi bodies
(b) peroxisomes
(c) endoplasmic reticulum
(d) mitochondria

17 The cell organelle that is not membrane bounded is
(a) ribosome (b) lysosome
(c) peroxisome (d) leucoplast

18 Protein factories of the cell are
(a) endoplasmic reticulum (b) ribosome
(c) nucleus (d) mitochondria

19 Ribosomes are found in
(a) cytoplasm and nucleus
(b) Golgi complex and nucleus
(c) mitochondria and bacterial cell
(d) endoplasmic reticulum and Golgi complex

20 Mitochondria are semi-autonomous as they possess
(a) DNA
(b) DNA and RNA
(c) DNA, RNA and ribosomes
(d) Protein

21 The cell organelle responsible for packaging of substances is
(a) nucleus (b) cell wall
(c) chromoplast (d) Golgi bodies

22 Which of the following is responsible for the origin of lysosome ?
(a) Chloroplast (b) Mitochondria
(c) Golgi body (d) Ribosome

23 The Rough Endoplasmic Reticulum (RER) in the cells are because of the presence of
(a) mitochondria associated with ER
(b) ribosomes on the surface of ER
(c) volutin granules on the surface of ER
(d) sulphur granules on the surface of ER

24 Precursors of lysosomes are
(a) cell wall
(b) cell membrane
(c) Golgi bodies
(d) endoplasmic reticulum

25 Acid hydrolase enzyme is secreted by
(a) lysosome (b) ribosome
(c) peroxisome (d) centriole

26 The cell organelle that can make some of their own enzymes are
(a) plasma membrane (b) mitochondria
(c) centriole (d) ribosomes

27 The powerhouse of the cell is
(a) nucleus (b) DNA
(c) chromosome (d) mitochondria

28 Amyloplast are an example of
(a) chromoplast (b) chloroplast
(c) leucoplast (d) None of these

29 The colour on the flower petals is due to the presence of
(a) chlorophyll (b) xanthophyll
(c) chloroplast (d) chromoplast

30 Important site for formation of glycoproteins and glycolipids is
(a) Golgi apparatus (b) plastid
(c) lysosome (d) vacuole

31 The cells in which the nuclear material is not membrane bound is called
(a) unicellular cell (b) prokaryotic cell
(c) multicellular cell (d) eukaryotic cell

32 Which one of the following has its own DNA ?
(a) Mitochondria (b) Dictyosome
(c) Lysosome (d) Peroxisome

33 The largest known animal cell is
(a) elephant blood cell (b) ostrich egg
(c) eagle egg (d) human egg

34 The branch of biology that deals with the study of cells is called
(a) Microbiology (b) Mycology
(c) Cytology (d) Osteology

35 Which of the following are unicellular organism?
(a) Starfish (b) Tapeworm (c) Sponge (d) Bacteria

36 The tissue which helps aquatic plants to float in water
(a) chlorenchyma (b) aerenchyma
(c) sieve tubes (d) sieve elements

37 The only living component of xylem
(a) tracheids (b) vessels
(c) xylem parenchyma (d) xylem sclerenchyma

38 Which is not a function of epidermis?
(a) Protection from adverse condition
(b) Gaseous exchange
(c) Conduction of water
(d) Transpiration

39 Hair-like projections present in the respiratory tract are
(a) cilia
(b) squamous epithelium
(c) mucus
(d) neuron

40 Which of the following helps in repair of tissue and fills up the space inside the organ?
(a) Tendon (b) Adipose tissue
(c) Areolar (d) Cartilage

41 Apart from storing fat globules, adipose tissue also acts as an
(a) muscle (b) cartilage
(c) covering tissue (d) insulator

42 Cartilage is not found in
(a) nose (b) ear (c) kidney (d) larynx

43 'Cardiac' is a term related to the
(a) intestine (b) heart (c) nose (d) brain

44 The cytoplasmic projections arising from the cyton
(a) axon (b) dendrons
(c) cilia (d) flagella

Answers

1 *(a)*	2 *(a)*	3 *(c)*	4 *(b)*	5 *(b)*	6 *(d)*	7 *(a)*	8 *(d)*	9 *(a)*	10 *(b)*
11 *(b)*	12 *(a)*	13 *(c)*	14 *(a)*	15 *(c)*	16 *(c)*	17 *(a)*	18 *(b)*	19 *(c)*	20 *(c)*
21 *(d)*	22 *(c)*	23 *(b)*	24 *(c)*	25 *(a)*	26 *(b)*	27 *(d)*	28 *(c)*	29 *(d)*	30 *(a)*
31 *(b)*	32 *(a)*	33 *(b)*	34 *(c)*	35 *(d)*	36 *(b)*	37 *(c)*	38 *(c)*	39 *(a)*	40 *(c)*
41 *(d)*	42 *(c)*	43 *(b)*	44 *(b)*						

Chapter 20 Human Body and System

- Various organs in the body specialised to perform specific functions, work together in coordination to maintain the body.
- These systems include digestive system, respiratory system, circulatory system, excretory system, skeletal system, nervous system, endocrine and reproductive system.

Digestive System

The human digestive system consists of alimentary canal and digestive glands. The alimentary canal consists of mouth (having teeth and tongue), oesophagus, stomach, small intestine and large intestine.

Dentition

- The oral or buccal cavity of vertebrates contains masticatory organs called **teeth**. Mammal contains two sets of teeth.
- The first set is called **milk teeth** and second set is called **permanent teeth**.
- These are of following four types
  (i) **Incisors** (for cutting) four in each jaw.
  (ii) **Canines** (for tearing) two in each jaw.
  (iii) **Premolars** (for grinding) four in each jaw.
  (iv) **Molars** (for grinding) six in each jaw.
- The number of teeth are different in different animals.
  Dental Formula
  in adults $I\frac{2}{2}, C\frac{1}{1}, Pm\frac{2}{2}, M\frac{3}{3} = \frac{8}{8} \times 2 = 32$
- Tooth has three regions, i.e. crown, neck and root. Enamel covering the outer part of teeth is the hardest substance in the body.
  In elephants, tusks are the incisors of the upper jaw.

Digestive Glands

Various glands are associated with alimentary canal, serving the process of digestion of food. These are given below

- **Salivary Glands** These glands secrete saliva containing an enzyme called **salivary amylase** (ptyalin). Three pairs of salivary glands that secrete saliva are parotid (present below the pinna) submaxillary (present on inner side of lower jaw) and sublingual (present below the tongue).
- **Gastric Glands** These are found in the wall of the stomach. The gastric glands release digestive juice containing HCl, pepsin, mucous, etc.
- **Liver** It is known as the largest gland of the body, which secretes bile juices. They act on large fat molecules to form smaller globules thus, increasing the efficiency of enzyme action. Gall bladder stores bile juice for the further use.
- **Intestinal Glands** Walls of small intestine contain numerous glands that secrete intestinal juice containing **amylolytic, proteolytic** and **lipolytic** enzymes.
- **Pancreas** It secretes **pancreatic juice**, which contains enzymes like **amylase, trypsin** and **lipase.** It is connected to the small intestine through its main duct called **pancreatic duct.**

Mechanism of Digestion

In human beings, the digestion of food starts in the buccal cavity and continues till the anus present at the end of large intestine. The mechanism of digestion continues in the following steps

- **Digestion in Buccal or Oral Cavity** Digestion starts in oral cavity by the chemical hydrolytic action of the carbohydrates splitting enzyme, salivary amylase (ptyalin).
- **Digestion in Stomach** The food mixes thoroughly with the acidic gastric juice secreted in the stomach by the **churning movements** of its muscles and becomes semi-digested, acidic, pulpy mass called **chyme**. The enzymes of stomach and their actions are given below
  - **Pepsin** converts proteins into proteases and peptones (peptides).
  - **Rennin** Its secretion helps in the digestion of milk proteins.
  - **Gastric lipases** It acts on emulsified fats and also helps in digesting around 25% of milk fat (in infants).
- **Digestion in Small Intestine** The contractions of muscles in the small intestine allow the further churning and kneading of the chyme and finally pushing it into the large intestine.
- **Digestion in Large Intestine** The last stage of digestion of food occurs in large intestine. This is carried out by bacterial action. Glands of this region tend to secrete mucus, i.e. enzymes are not secreted into this part of the digestive system.

Respiratory System

It is an oxidising and energy liberating process, during which nutrient molecules in tissues are broken down to form CO_2 and H_2O and release energy (ATP).

It is brought about by respiratory organs. Respiratory organs are different in different animals

(i) **Lungs** In man, frog, birds, lizards, camel and cattles, etc.
(ii) **Skin** In frog, earthworm.
(iii) **Gills** In fishes, prawn.
(iv) **Trachea** In insects.
(v) **General body surface** In *Amoeba, Euglena, Spirogyra* and *Chlamydomonas*.

Types of Respiration

Respiration is of two types based on the presence or absence of O_2.

- **Anaerobic Respiration** It is the process in which the respiratory substrates are incompletely oxidised into CO_2 and alcohol.

It occurs in the absence of oxygen. It is also called as **fermentation**.

$$C_6H_{12}O_6 \xrightarrow{\text{Yeast}} 2CO_2 + 2C_2H_5OH + 56 \text{ kcal}$$

It occurs in lower organisms such as bacteria and fungi and in higher organisms under the condition when O_2 is limiting.

- **Aerobic Respiration** It is the process in which respiratory substrates are oxidised into CO_2, water and energy, in the presence of oxygen. This is common in higher organisms.

$$C_6H_{12}O_6 + 6O_2 \rightarrow 6CO_2 + 6H_2O + 2870 \text{ kJ}$$

The aerobic respiration involves the following two steps

- **External Respiration** It involves exchange of oxygen from the atmosphere with CO_2 produced in the cells. This process is also called **breathing**. It gets accomplished in the following steps
  - **Inhalation** The process of taking in oxygen from the atmosphere.
  - **Exchange of Oxygen and Carbon Dioxide in Alveoli** The walls of alveoli contain an extensive network of blood vessels. The squence of exchange of oxygen and carbon dioxide, which occurs between blood vessels and alveoli.
  - **Exhalation** The process of giving out carbon dioxide from lungs to the atmosphere.
- **Internal or Cellular Respiration** It is a basic biological process of stepwise burning of food substrate.

Human Respiratory System

It consists of two parts, i.e. conducting and exchanging portion. The conducting portion consists of nostrils, pharynx, larynx, trachea and bronchi, while exchanging portion consists of lungs in which numerous alveoli are present. These are primary sites of exchange of gases.

- In human beings, air is taken in through nostrils through the throat reaches the lungs. Rings of cartilage are present in the trachea in the throat to prevent it from collapsing.
- Within the lungs, the respiratory tract finally terminates into balloon-like structures called **alveoli** which provides large surface area for gaseous exchange.
- When we breath in (inhalation), the ribs get raised and diaphragm flattens to increase the chest cavity and air is drawn in.
- When we breath out (exhalation), the ribs and diaphragm return to normal position reducing the thoracic cavity and the air is thrown out.
- The lungs always contain certain volume of air, i.e. residual volume.
- Respiratory pigment haemoglobin present in the blood takes up oxygen from air in the lungs and carries it to the tissues.
- Carbon dioxide from the tissues is mostly transported in dissolved form in our blood.

Circulatory System

- It is a transport system that supplecs the useful material and removes the waste from the body cells.
- Blood circulation was discovered by **William Harvey**.

Blood

- Blood is a fluid connective tissue and composed of blood corpuscles and plasma.
- It is slightly alkaline in nature (pH 7.2).
- Its volume in an adult is 5.8 L.
- Plasma consists of albumin, globulin, fibrinogen and prothrombin proteins.

Blood corpuscles are as follows

- **Erythrocytes** (RBCs) Red blood cells contain the respiratory pigment called **haemoglobin**, which distributes oxygen. At the foetal stage, RBC is formed in the liver and after birth it is formed in the bone marrow. The average lifespan of RBC is 120 days.
- **Leucocytes** (WBCs) These are part of the body's immune system, attack infectious agents and foreign substances.
- **Thrombocytes** (Platelets) It is responsible for blood clotting (coagulation). It changes fibrinogen into fibrin.

During blood clotting, fibrinogen changes into fibrin by thrombin which is obtained from thromboplastin in the presence of Ca^{2+}.

Blood Groups

- Father of blood groups : **Karl Landsteiner.**
- He discovered A, B and O blood groups.
- **Decastello** and **Sturle** discovered AB blood group.
- Blood transfusion technique was developed by **James Blundell.**

Blood Group	Can donate to	Can receive from
A	A, AB	A, O
B	B, AB	B, O
AB	AB	A, B, AB, O
O	A, B, AB, O	O

Heart

- This is a thick, muscular, contractile, automatic pumping organ of blood vascular system.
- Human heart is four-chambered. The chambers which receive the blood from body tissues are called **auricles** and the chambers of heart which pump blood to body tissues are called **ventricles**.
- There is a thin two-layered sac around the heart known as **pericardium**, filled with a watery fluid called **pericardial fluid**, which allows frictionless movements of heart and protects it from mechanical shocks.
- To pump out blood, the heart chamber undergoes alternate contraction called **systole** and relaxation called **diastole**.
  The regular sequence of these systole and diastole causes the heart sound **lubb** and **dupp**.
- Human heartbeat is myogenic in nature, i.e. initiated by a patch of modified heart muscles itself without requiring an external stimulation. This patch is called **SA node** (Sino-Auricular node) or **pacemaker.**
- The normal rate of heartbeat at rest is about 70-72 times per minute. In a newly born baby heartbeat rate is about 140 per minute.

Blood Vessels

These are of three types

- **Arteries** These are thick-walled blood vessels, which carry the blood away from the heart to various body parts.
- **Veins** These are thin-walled blood vessels and carry blood away from various body parts towards the heart.
- **Capillaries** These are the thinnest blood vessels and connect arteries to the veins.

Lymph

- It is another types of tissue fluid that is formed by plasma and blood cells that escape into intercellular spaces.
- Lymph carries digested food from the intestine.

Excretory System

- It is composed of organs that are involved in the removal of nitrogenous wastes generated by the metabolic activities.
- In human beings, the nitrogenous waste is in the form of urea, hence they are **ureotelic**.
- The animals that excrete the wastes in the form of ammonia are called **ammonotelic**, e.g. fish, etc., and those which excrete the nitrogenous wastes in the form of uric acid are called **uricotelic** animals.

Human Excretory System

It consists of the following parts

- A pair of **kidney** is present on either side of vertebral column. Every kidney contains numerous tubular functional units called **nephrons** or uriniferous tubule which form urine by removing waste materials from the blood. A nephron consists of
  - A cup-like Bowman's capsule , enclosing a bunch of capillaries, formed by afferent arteriole called **glomerulus**.
  - A Proximal Convoluted Tubule (PCT).
  - U-shaped loop of Henle.
  - A Distal Convoluted Tubule (DCT).
  - A collecting tubule.
    Collecting tubules of many nephrons open into a large collecting duct. Several adjacent collecting tubules converge to open into a short and thick structure called duct of Bellini.

- A pair of **ureter** arising from each kidney and takes urine to urinary bladder.
- **Urinary bladder** is a muscular bag where urine is stored temporarily.
- **Urethra** is the opening by which urine is thrown out.

In case of kidney failure, artificial kidney is used to remove nitrogenous waste products. This process is called **dialysis.**

Skeletal System

Skeletal system is of two types

- **Exoskeleton** It is found on the surface of the body, e.g. nails, hair, etc.
- **Endoskeleton** It is found inside the body and provides structural framework of the body. It is made up of bones and cartilages.
  - Human body consists of 206 bones. In childhood, the number of bones is 213.
  - The skull consists of 29 bones (cranium 8, facial 14, 3 pairs of auditory bone and 1 hyoid bone) of ear ossicles.
  - The number of bones in the vertebral column of an adult is 26 and the ribs contain 24 bones.
  - **Tendons** join the muscles and bones.
  - The muscles which join bone to bone are called **ligaments.**

Muscular System

- Human body has about 639 types of muscles.
- Muscles specialised to contraction are of three types, i.e. striated, unstriated and cardiac.
  - **Striated muscles** These are also called skeletal muscles or voluntary muscles. They are present in limbs, tongue, pharynx, etc.
  - **Unstriated muscles** These are involuntary muscles and present in urinary bladder, in the walls of large blood vessels and alimentary canal.
  - **Cardiac muscles** These are involuntary, striated and non-fatigued fibres which are found in the wall of heart.

Nervous System

The nervous system provides the fastest means of communication within the body, so that suitable response to stimuli can be made at once.

Nervous system is found only in animals and absent in plants. Nervous system controls the body by using a series of tissues throughout the body formed by a network of electrically conducting cells called **neurons** or **nerve cells**.

Neuron

It is the structural and functional unit of nervous system. Neurons are of three types

- **Motor** conducts messages from central nervous system to effector organs.
- **Sensory** conducts information from sensory organ to central nervous system.
- **Mixed** works both as sensory and motor neurons.

Human Neural System

It is derived from embryonic ectoderm. It is composed of

Central Nervous System (CNS)

It includes

(a) Brain (b) Spinal cord

Brain

- Brain lies in the cranium of skull.
- **Cerebrum** governs consciousness, storage of memory having information. It is a site of intelligence speech sight, smell and taste.
- **Thalamus** deals with touch, visual system, sleep wakefulness, temperature, water balance in body, behavioural patterns of sex, sleep, stress, emotions, etc.
- Midbrain deals with visual and auditory, analysis.
- **Cerebellum** controls coordination of accurate movements and balancing.
- **Medulla oblongata** is long connecting part of brain to spinal cord. It deals with control of heartbeats, blood vessels, breathing, salivary secretion and mostly reflex and involuntary (uncontrolled) movements like blood pressure, salivation and vomitting.

Spinal Cord

An elongated cylindrical structure forming the posterior part of CNS. It is made up of two types of nervous tissue, i.e. grey matter and white matter. It conducts impulses to and fro from the brain. It controls most of the reflex activities of the brain. It also acts as a means of communication between the spinal nerves and the brain.

Reflex Action and Reflex Arc

It is the involuntary functioning or movement of any organ or part of the body to a stimulus.

The nervous pathway taken by nerve impulses in a reflex action is called **reflex arc**.

Peripheral Nervous System (PNS)

The peripheral nervous system is one of two components that make up the nervous system of bilateral animals with the other part being the central nervous system. It consists of

1. **Somatic Nervous System** (SNS) It transmits impulse from CNS to skeletal muscle *via* the cranial (12 pairs) and spinal nerves (31 pairs).
2. **Autonomic Nervous System** (ANS) It transmits impulse from CNS to skeletal muscle or organs under involuntary control.

Endocrine System

It is formed by ductless glands which secrete hormones to regulate the activities of the body. Various
endocrine glands in human body are as follows

- **Pituitary Gland** It is also called master gland as it control the secretion of various other endocrine glands. Growth hormone is secreted by the pituitary which is involved in the body growth. Its deficiency causes dwarfism and if released in excess it causes gigantism.
- **Thyroid Gland** It releases hormone thyroxine. Due to the deficiency of this hormone, the person suffers from goitre.
- **Parathyroid Gland** It influences calcium and phosphorus metabolism.
- **Pancreas** It has both exocrine and endocrine glands. Endocrine part contains islets of Langerhans, which produce hormones insulin (beta cells) and glucagon (alpha cells). Insulin controls the amount of sugar in the blood. Deficiency of insulin causes diabetes mellitus in the person.
- **Adrenal Glands** It contain two parts cortex and medulla.
  - **Adrenal medulla** secretes the hormones adrenalin and nor-adrenalin which are the hormones of emergency.
  - **Adrenal cortex** secretes mineralocorticoids and glucocorticoids.
- **Testis and Ovaries** It produces gametes, sperms in males and ova in females. Testis produces male sex hormone testosterone and females produce hormones oestrogen and progesterone.

Human Body (At a Glance)

Total number of muscles in the body	639
Total number of bones in the human body	206
Longest bone	Femur (thigh bone)
Smallest bone	Ear ossicle–stapes
Largest organ of human body	Skin
Number of cells in body	75 trillion
Weight of brain	1424 g
Blood volume	6.8 L (in 70 kg body)
Normal BP	120/80 mm Hg
Hb content in body	500-700 gm
Blood platelets	200000-400000 per cubic mm
Universal blood donor	O Blood Group
Universal blood recipient	AB Blood Group
Blood clotting time	2-5 minutes
Normal body temperature	98.4° F or 37°C
Breathing rate	16-20/minute
Dental formula	Adult : 2123/2123 = 32 Child : 2120/2120 = 20 milk teeth
Largest endocrine gland	Thyroid
Largest muscle in the body	Gluteus maximus (Buttock muscle)
Greatest regeneration power	In liver
Minimum regeneration power	In brain cells
Minimum distance for proper vision	25 cm
Pulse rate	72/minute

Reproductive System

The various organs which constitute the male and female reproductive system and their functions are tabulated below

Male Reproductive Organs

Reproductive Organ	Number	Function
Testes	2	Produce sperm and testosterone
Sperm duct	2	Conduct the sperm from the testes to urethra
Seminal vesicles	2	Secrete seminal plasma
Prostate gland	2	Secrete an alkaline fluid to neutralise the acidity of urethra and make the spermactive
Penis (urethra) (have rich blood supply	2	Pass urine and deposite sperm in female genital tract.

Female Reproductive Organs

Reproductive Organ	Number	Function
Ovaries	2	To produce ova and hormones (Estrogen and progesterone).
Oviducts	2	To move the ovum towards uterus.
Uterus	1	To provide space for developing child.
Vagina	1	To receive the sperms

Reproduction in Plants and Animals

- **Reproduction** is a vital biological process by which living organisms produce new individuals of their own species. It enables continuity of species. Reproduction is of two types asexual and sexual.

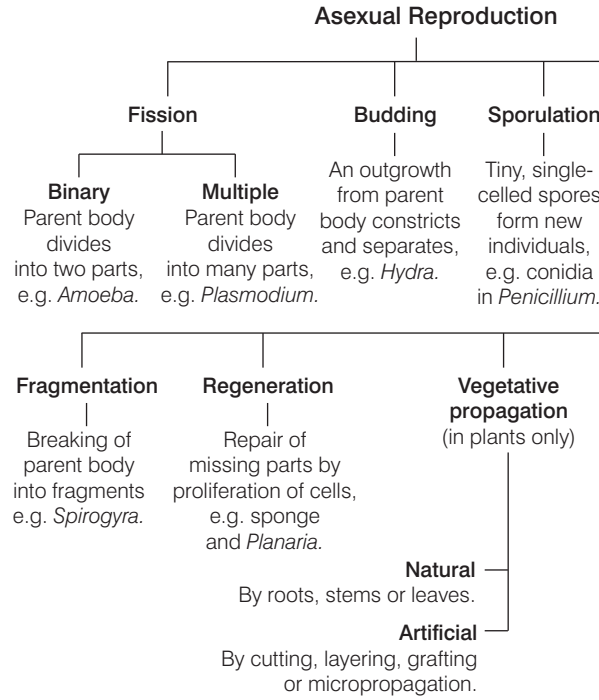

- In **asexual reproduction**, only one parent is involved and sex cells are not involved. It is more common in lower animals and lower plants. It may take place by following methods

- In **sexual reproduction**, there is formation of male and female gametes either by same individual or by different individuals of opposite sex. These gametes fuse to form a new cell called zygote, e.g. all flowering plants, humans, etc.
- The period of growth between the birth upto the reproductive maturity in an organism is called the **juvenile phase**.
  In plants, this period of growth between seed germination upto initiation of flowering is called **vegetative phase**. The later part, when the organisms start reproducing sexually, is called **reproductive phase**.
- In non-primate mammals like cows, sheep, rats, deers, dogs, tigers, etc., the cyclical changes during reproduction are called **oestrus cycle** whereas in primates (monkeys, apes and humans) it is called as **menstrual cycle**.
- **Events in sexual reproduction** The events of sexual reproduction may be grouped into three distinct stages namely, the **pre-fertilisation, fertilisation** and the **post-fertilisation events**.

- **Pre-fertilisation** events are the events of sexual reproduction which take place before the fusion of gametes. These include gametogenesis and gamete transfer.
- **Gametogenesis** The process of formation of gametes is known as gametogenesis. The reproductive units in sexual reproduction are specialised cells called gametes. Depending upon morphological similarity gametes can be classified into homogametes (in *Cladophora*) and heterogametes (in human). The gametes are generally of two kinds, i.e. male and female.
- **Gamete transfer** In most organisms, male gamete is motile and the female gamete is non-motile. A medium is needed through which male gametes move towards the female gamete. In algae, bryophytes and pteridophytes, water serves as the medium through which gamete transfer takes place. In flowering plants, **pollination** facilitates transfer of pollen grains (having male gametes) to stigma.
- **Fertilisation** is the complete and permanent fusion of two gametes from different parents or from the same parent to form a diploid zygote. This process is also called as **syngamy**.
- Syngamy is of two types depending upon where it occurs. When fertilisation occurs outside the body of the organism, it is called **external fertilisation** or **external syngamy**, e.g. algae, fishes and amphibians. When egg is retained inside the female body where it fuses with the male gamete, the process is called **internal fertilisation** or **internal syngamy**, e.g. reptilies, birds, mammals, etc.

Post fertilisation events can be described as follows

(i) **Formation of zygote** After fertilisation, a diploid zygote is formed in almost all sexually reproducing organisms.

(ii) **Embryogenesis** Embryo develops from zygote by a process called embryogenesis. During embryogenesis, zygote undergoes mitotic cell division and cell differentiation. Cell division increases the number of cells in the developing embryo while cell differentiation helps to form specialised tissues and organs of an organism.

- The oviparous animals such as reptiles and birds lay eggs. In viviparous animals such as majority of mammals including human beings, the zygote develops into a young one inside the body of the female individual. In ovoviviparous animals, the female retains the eggs inside its body after fertilisation and allows the development of the embryo inside the body without providing extra nourishment to the developing embryo as the placenta is absent, e.g. sharks and rattle snakes.

Exam Pattern Questions

1 Digestive system
(a) gives message to the body
(b) helps to burn food
(c) makes the food into simple form
(d) None of the above

2 Saliva helps in the digestion of
(a) fats (b) proteins
(c) fibres (d) starch

3 Which of the following is called the complete food?
(a) Cereal (b) Milk
(c) Vegetables (d) Chapati

4 Which one of the following organs does not secrete digestive juices?
(a) Oesophagus (b) Small intestine
(c) Liver (d) Stomach

5 Gastric juice contains
(a) hydrochloric acid and pepsin
(b) bicarbonates
(c) sucrose
(d) lipids and sucrose

6 Ram wants to bite into an apple. Which type of teeth will he use?
(a) Incisors (b) Canines
(c) Premolars (d) Molars

7 Hardest part in human body is
(a) dentine (b) enamel
(c) keratin (d) chitin

8 Maximum absorption of food takes place in
(a) stomach (b) small intestine
(c) large intestine (d) oesophagus

9 All of the following molecules are carbohydrates except
(a) lactose (b) haemoglobin
(c) cellulose (d) glycogen

10 For immediate energy production in cells, which should be supplied?
(a) Fatty acid (b) Ammonia acid
(c) Vitamin-C (d) Glucose

11 While cooking food, the compounds lost to the maximum are
(a) vitamins (b) carbohydrates
(c) proteins (d) fats

12 What should be given to an athlete for instant energy?
(a) Protein (b) Vitamin
(c) Carbohydrate (d) None of these

13 Milk teeth are
(a) teeth which are permanent
(b) teeth which do not grow at all
(c) teeth which grow twice in life
(d) the teeth which are temporary

14 Which of the following does not contain carbohydrates?
(a) Wax (b) Cellulose
(c) Wheat flour (d) Starch

15 Oxygen (O) is utilised by an organism to
(a) directly breakdown the nutrient molecules
(b) indirectly breakdown the nutrient molecules
(c) obtain nourishment from the food
(d) burn the organic compounds indirectly

16 Larynx is present in between
(a) epiglottis and glottis
(b) trachea and bronchiole
(c) epiglottis and trachea
(d) bronchus and epiglottis

17 Which portion of the human respiratory system is called sound box?
(a) Larynx (b) Trachea
(c) Nasopharynx (d) Glottis

18 Friction on the lungs surface is reduced by
(a) double layered pleura
(b) single layered pleura
(c) epiglottis upto trachea
(d) mucous membrane surrounding the lungs

19 Inspiration is initiated by the
(a) extension of diaphragm
(b) contraction of diaphragm
(c) extension of lungs
(d) contraction of lungs

20 During expiration, the diaphragm becomes
(a) normal (b) flattened
(c) dome-shaped (d) oblique

21 Which one of the following types of blood cells is responsible for clotting of blood?
(a) Erythrocytes (b) Lymphocytes
(c) Monocytes (d) Thrombocytes

22 Haemoglobin is dissolved in the plasma of
(a) man (b) fish
(c) frog (d) earthworm

23 Which of the following proteins, is present in human blood?
(a) Myosin (b) Insulin
(c) Haemoglobin (d) Trypsin

24 Blood plasma has a pH of
(a)7.2 (b) 7.8 (c) 6.9 (d) 6.3

25 Mast cells secrete
(a) hippurin (b) myoglobin
(c) histamine (d) haemoglobin

26 Which of the following organs is called graveyard of RBC?
(a) Kidney (b) Spleen
(c) Liver (d) Pancreas

27 Smallest blood vessel in the body is
(a) capillary (b) artery
(c) vein (d) vena cava

28 The normal blood pressure of human beings is in one of the following ranges
(a) 140/80 mm (b) 110/70 mm
(c) 120/80 mm (d) 110/75 mm

29 The body organ which is not present in pair is
(a) kidney (b) testis
(c) ovary (d) heart

30 Blood is formed in the human adult by the
(a) heart (b) spleen
(c) red bone marrow (d) yellow bone marrow

31 What is Rh in blood?
(a) Hormone in body (b) Antibody
(c) Antigen (d) Gene

32 Circulatory system
(a) gives oxygen to the body
(b) helps to burn food
(c) makes the food into simple form
(d) None of the above

33 Veins carry blood
(a) away from the heart (b) towards the heart
(c) towards the brain (d) None of these

34 Which of the following is made up of muscular walls?
(a) Blood (b) Bone (c) Heart (d) Skin

35 In one minute, heartbeats
(a) 60 times (b) 62 times
(c) 72 times (d) 82 times

36 Pacemaker of heart is
(a) auricles (b) SA node
(c) ventricles (d) AV node

37 The process of excretion involves the
(a) removal of useful substances from the body
(b) removal of metabolic wastes from the body
(c) removal of the substances which have never been used by the body
(d) byproducts removal formed during useful activities in the body

38 In ureotelic animals, ammonia produced by metabolism is converted into urea in
(a) kidney (b) liver (c) spleen (d) lungs

39 Excretion of nitrogenous products in the semisolid form is performed by
(a) ammonotelic organisms
(b) ureotelic organisms
(c) uricotelic organisms
(d) All of the above

40 Structural and functional unit of the kidney is
(a) medulla (b) nephridia
(c) nephron (d) hilum

41 Kidney is a part of
(a) digestive system (b) skeleton system
(c) nervous system (d) excretory system

42 In which of the following parts largest muscle is found in human body?
(a) In hand (b) In nitambh
(c) In neck (d) In legs

43 Which of the following is not an element of the bone?
(a) Carbon (b) Phosphorus
(c) Calcium (d) Oxygen

44 Tendons are made up of
(a) collagen (b) elastin
(c) keratin (d) All of these

45 Muscular tissue is differentiated into
(a) striped and cardiac
(b) unstriped, striated and cardiac
(c) cardiac and unstriped
(d) striped and unstriped

46 Bifocal lenses are used by people suffering from
(a) myopia and hypermetropia
(b) hypermetropia but not myopia
(c) myopia but not hypermetropia
(d) myopia or hypermetropia

47 Which of the following is not correct for cerebellum?
(a) It controls movements, speech, sight, smell, taste, hearing and intelligence
(b) It maintains equilibrium of the body
(c) It lies in the posterior region of the brain
(d) It is a part of hindbrain

48 ..... fills the space inside the organs and supports the internal organs and helps in repair of tissue.
(a) Adipose (b) Tendons
(c) Areolar (d) Ligament

49 Our body has many organs. Which of the following organs is the largest?
(a) The brain (b) The stomach
(c) The kidneys (d) The skin

50 Involuntary actions including blood pressure, salivation and vomiting are controlled by the … .
(a) spinal cord (b) pons
(c) cerebellum (d) medulla

51 The brain
(a) pumps blood to all parts of the body
(b) is the main control centre of the body
(c) helps to breath in air
(d) None of the above

52 The unit of nervous system is
(a) nephron (b) neuron
(c) neuroglia (d) axon

53 Nervous system
(a) helps to produce babies
(b) helps us to breathe
(c) controls our actions
(d) None of these

54 Which of the following is the correct group of sense organs?
(a) Eyes, nose, lips, ear, tongue
(b) Nose, ear, teeth, hair, eyes
(c) Nose, ear, eyes, skin, tongue
(d) Ear, eyes, nose, lips, teeth

55 Memory is the responsibility of
(a) grey matter (b) white matter
(c) cerebrum (d) cerebellum

56 The master control centre of the human body in
(a) brain (b) heart
(c) stomach (d) liver

57 The working of the human eye is like that of a
(a) camera (b) telescope
(c) microscope (d) periscope

58 What is the outermost layer of the skin called?
(a) Epidermis (b) Mucus
(c) Fibre (d) None of these

59 The skin is
(a) excretory organ (b) sense organ
(c) breathing organ (d) None of these

60 Which of the following is not the part of nervous system?
(a) Brain (b) Nerves
(c) Blood (d) Spinal cord

61 Of the following human organs, which one is least susceptible to harmful radiations?
(a) Brain (b) Heart
(c) Eyes (d) Lungs

62 The colour of the human skin is due to
(a) keratin (b) melanin
(c) myelin (d) myoglobin

63 The sensory organ that has reached its highest level of evolution in birds is the
(a) ear (b) skin
(c) nose (d) eye

64 Which of the following hormones brings about changes in appearance seen in boys at the time of puberty?
(a) Testosterone (b) Thyroxin
(c) Insulin (d) Animal hormone

65 Endocrine gland is also called ..... .
(a) liver gland (b) ductless gland
(c) pituitary gland (d) thyroid gland

66 Which of the following hormones is secreted by the pituitary to start the ovulation process?
(a) Luteinizing hormone (b) Thyroid
(c) Progesterone (d) Oestrogen

67 Human insulin is being commercially produced from a transgenic species of
(a) *Mycobacterium* (b) *Rhizobium*
(c) *Saccharomyces* (d) *Escherichia*

68 Which hormone is produced by the testes of male?
(a) Testosterone (b) Progesterone
(c) Melatonin (d) Thyroxine

69 The hormone which is not directly associated with reproduction is
(a) testosterone (b) oestrogen
(c) progesterone (d) parathormone

70 Goitre or abnormal enlargement of the thyroid gland is caused by the deficiency of
(a) iodine (b) iron
(c) calcium (d) potassium

71 Which gland secretes the most kinds of hormones?
(a) Adrenal (b) Pineal
(c) Pituitary (d) Thyroid

72 The process of dialysis is used when there is malfunctioning of
(a) heart (b) kidney
(c) stomach (d) lungs

73 The number of bones present in human body is
(a) 206 (b) 200
(c) 205 (d) 220

74 The basic frame work of human body is formed by
(a) bones (b) cartilages
(c) Both (a) and (b) (d) None of these

75 The number of bones in the vertebral column is
(a) 24 (b) 28
(c) 31 (d) 33

76 Cardiac muscles are present in
(a) digestive tract (b) limbs
(c) heart (d) respiratory tract

77 The master gland is
(a) pancreas (b) parathyroid gland
(c) pituitary gland (d) ovaries

78 Dwarfism is caused to the deficiency of
(a) growth hormone (b) thyroxine
(c) insulin (d) adrenalin

79 Male reproductive system does not have
(a) testes (b) vas deferens
(c) penis (d) Fallopian tube

80 Female reproductive system comprises of a pair of
(a) ovaries (b) uterus
(c) vagina (d) testes

81 Male germ cell are produced a/an
(a) testes (b) epididymis
(c) ovary (d) prostrate

82 In human, the development of fertilised egg takes place in the
(a) ovary (b) testis (c) oviduct (d) uterus

83 After fertilisation, the resulting cell which gives rise to a new individual is the
(a) embryo (b) ovum
(c) foetus (d) zygote

84 The multicellular organism which reproduces by budding is
(a) *Amoeba* (b) Yeast
(c) *Paramecium* (d) *Hydra*

85 The production of an exact copy of an animal by asexual reproduction is known as
(a) budding (b) mating
(c) cloning (d) hatching

86 The male gamete in plants is
(a) anther (b) stamen
(c) pollen grain (d) pollen sac

87 Conidia are asexual structures found in
(a) Algae (b) Fungi
(c) Lichen (d) Protozoa

88 Budding is found in
(a) *Hydra* (b) yeast
(c) Both (a) and (b) (d) *Paramecium*

Answers

1 (c)	2 (d)	3 (b)	4 (a)	5 (a)	6 (a)	7 (b)	8 (b)	9 (b)	10 (d)
11 (a)	12 (c)	13 (d)	14 (a)	15 (b)	16 (c)	17 (a)	18 (a)	19 (b)	20 (c)
21 (d)	22 (d)	23 (c)	24 (a)	25 (c)	26 (b)	27 (a)	28 (c)	29 (d)	30 (c)
31 (c)	32 (a)	33 (b)	34 (c)	35 (c)	36 (b)	37 (b)	38 (b)	39 (c)	40 (c)
41 (d)	42 (d)	43 (a)	44 (a)	45 (b)	46 (a)	47 (a)	48 (c)	49 (d)	50 (d)
51 (b)	52 (b)	53 (c)	54 (c)	55 (c)	56 (a)	57 (a)	58 (a)	59 (b)	60 (c)
61 (a)	62 (b)	63 (d)	64 (a)	65 (b)	66 (a)	67 (d)	68 (a)	69 (d)	70 (a)
71 (c)	72 (b)	73 (a)	74 (c)	75 (d)	76 (c)	77 (c)	78 (a)	79 (d)	80 (a)
81 (a)	82 (d)	83 (d)	84 (d)	85 (c)	86 (c)	87 (b)	88 (c)		

Chapter 21 Nutrition, Health and Diseases

Nutrition

- The substances that provide nourishment essential for the maintenance of life and for growth. The process by which body obtains and uses these nutrients is called **nutrition**. The substances of nourishment are called **nutrients**.

Balanced Diet

- It is a combination of all the essential constituents of food, in proper proportion, necessary for the growth and maintenance of the body.
- The various components of food are carbohydrates, fats, proteins, minerals, vitamins, water and roughage.

Carbohydrates

- One gram of carbohydrate gives 17 kJ of energy. They are better source of energy than proteins and fats.
- They are made up of carbon (C), oxygen (O) and hydrogen (H).
- They are of three types–monosaccharides, disaccharides and polysaccharides.
- Monosaccharides are simplest sugars such as glucose, fructose and galactose.
- Disaccharide consists of two units of monosaccharides, e.g. sucrose, lactose and maltose.
- Polysaccharides consist of more than three units of monosaccharides, e.g. glycogen, starch, cellulose, etc.

Proteins

- These are made up of carbon, hydrogen, oxygen, nitrogen and sulphur.
- It is important for growth, development and repair of the body.
- Proteins are made of basic units called **amino acids**.
- Out of 20 amino acids, some are synthesised in our body are called **non-essential amino acids**, e.g. alanine, etc.
- Rest are not synthesised in our body and have to be supplemented by food. These are essential amino acids, e.g. isoleucine, methionine, valine, etc.
- Proteins liberate energy in the absence of fats and carbohydrates.
- Due to the deficiency of protein in children, diseases such as **kwashiorkor** and **marasmus** occur.
- Some important food sources of proteins are milk, egg, meat, pulses, soybean, etc.

Fats

- These are also called lipids, they are made up of carbon, hydrogen and oxygen.
- These provide much more energy (about twice) than carbohydrates.
- These are saturated fatty acids, which are solid at room temperature and unsaturated fatty acids, that are liquid at room temperature.
- Excess of saturated fatty acids is bad for health and can cause heart attack.
- The chief sources of fats are butter, ghee, cooking oil, etc.
- The process by which unsaturated fatty acids are converted into saturated fatty acid by the addition of hydrogen is called hydrogenation.

Vitamins

- Vitamin term was coined by **Funk**. They are not the sources of energy but are required to regulate various metabolic activities.

- Vitamins are fat-soluble like vitamin–A D, E and K or water-soluble like vitamin–B and C.
- Some of the sources of various vitamins and the diseases caused due to their deficiency is given below

Vitamins, their sources and deficiency symptoms

Vitamins	Sources	Effect of Deficiency
(i) **Fat-Soluble Vitamins**		
A (Retinol)	Milk, butter, egg yolk, liver	Xerophthalmia, Night blindness
D (Cholecalciferol)	Synthesised in skin cells	Rickets, osteomalacia
E (Tocopherol)	Green vegetables	Causes sterility, muscular dystrophy
K (Phylloquinone)	Carrots, lettuce	Haemorrhages, delayed blood clotting
(ii) **Water - Soluble Vitamins**		
B_1 (Thiamine)	Rice bran, whole wheat flour	Beri-beri
B_2 (Riboflavin)	Cheese, eggs, yeast	Cheilosis keratitis of cornea
B_3 (Nicotinic acid)	Fresh meat, liver, fish	Pellagra, muscle atrophy
B_6 (Pyridoxine)	Milk, cereals, fish, meat, liver	Dermatitis, convulsions, nausea, mental disorders
B_5 (Pantothenic acid)	Yeast, liver, kidneys, eggs, meat	Dermatitis, anaemia, fatigue, nausea
B_7 (Biotin)	Yeast, vegetables, fruits, eggs	Skin lesions, loss of appetite, hair fall
B_{12} (Cyanocobalamin)	Meat, fish, liver, Eggs	Pernicious anaemia
C (Ascorbic acid)	Lemon, orange	Scurvy (bleeding of gums)

Minerals

- These are inorganic substances required for many metabolic functions in our body. Most of them are required in minute quantities.
- Some of the important minerals, their sources, functions and deficiency diseases are given below

Minerals	Sources	Functions	Deficiency
Macroelements			
Calcium	Milk, cheese, green vegetables, eggs, fish, etc.	Formation of teeth and bones, muscle contraction	Weak teeth and bones
Sodium	Table salt, milk, eggs, meat, seafood, etc.	Maintains body fluid balance, transmission of nerve impulses	Low blood pressure, loss of appetite
Potassium	Most vegetables, fruits, meat, etc.	Body fluid balance, muscle contraction transmission of nerve impulses	Weak muscles, risk of paralysis
Phosphorus	Milk, meat, etc.	Component of bones and teeth, nucleic acids, etc.	Weak teeth, bones, retarded growth
Iron	Spinach, liver, banana, jaggery, etc.	Important component of haemoglobin	Anaemia, weakness, etc.
Iodine	Seafood, green leafy vegetables, iodised salt, etc.	Essential for synthesis of thyroxine hormone	Goitre, cretinism
Sulphur	Proteins of food	Component of amino acids	Disturbed protein metabolism
Chlorine	Table salt	Acid-base balance	Loss of appetite, muscle cramps
Microelements			
Flourine	Drinking water, pea, seafood	Maintenance of bones and teeth	Weak teeth
Manganese	Dry fruits, cereals	Cofactor of some enzymes	Irregular growth of bones, cartilages

Health

- According to World Health Organisation or WHO (1948) health is a state of complete mental, physical and social well-being and not merely absence of disease.
- There are some basic factors which contribute to our good health. Balance diet is one of them.

Diseases

- Any change in the normal functioning of body causing discomfort or disability is called disease. It is a condition of the body or some organs of the body in which their normal functions are disturbed or dearranged.
- The disease may be congenital, i.e. present in organism since birth or it could be acquired, i.e. present in organism after birth.
- The acquired diseases can be of two types
  - **Non-communicable or non-infectious diseases** These diseases cannot be transferred from an affected person to a normal healthy person.
  - **Communicable diseases or infectious diseases** These are transmitted from infected person to a healthy person. They are caused by some infectious agents like virus, bacteria, fungi, protozoan, worm, etc. These are called **pathogens**.

Viral Diseases

Diseases (caused by)	Symptoms	Prevention and Control	Body Part Affected
AIDS (HIV) (Epidemic disease)	• Weight loss and loss of breathe • Cough, headache • Shaking chills • Soaking night sweats	• Use of condom • Safe sex • AIDS vaccine	Damage immune system
Hepatitis (Hepatitis virus)	• Jaundice • Anorexia acute malaise • Body and headache • Chills and fatigue	• Avoid infection transmission from infected to healthy persons. • Vaccines are available for hepatitis 'A', 'B' and 'C'.	—
Influenza or **Flu** (Influenza viruses A and B)	Fever, chill, muscular aches, uneasiness, etc.	• Vaccination with live attenuated virus vaccines. • Antibiotics such as terramycine, etc.	—
Smallpox (Variola virus) (Epidemic disease)	High fever, headache, backache, skin rashes on the third day passing through bright red spots, pustules, papules and vesicles scabs which fall off from skin leaving pitted pock marks.	• Vaccination • Diseased person should remain isolated from healthy person.	—
Swine flu (H1N1, fluvirus) (Epidemic disease)	Headache, tiredness sore throat, vomiting, breathing problems.	Frequently washing hands with soap fearly flu, vaccination	Whole body (muscles)
Rabies (Rabies virus)	• Severe headache, high fever with alternating stages of excitement and depression. • Difficulty in swallowing, paralysis, convulsions, etc.	• Use of antirabies vaccine invented by Louis Pasteur. • Series of antibiotics are followed. • Cleaning of wound with pure carbolic acid or nitric acid.	—
Dengue or Break bone fever	• High fever, rashes on face and head. • Severe pain in eyes, muscle and joint pain.	• Use of mosquito repellents, bed rest. • Hygiene to control mosquitoes.	—

Diseases (caused by)	Symptoms	Prevention and Control	Body Part Affected
Mumps (Paramyxovirus)	• Fever, swelling in glands particularly salivary gland, parotid gland or organs. • Severe pain when mouth is opened.	• Vaccination with live attenuated virus like MMR vaccine. • Mouth wash with a soft warm water relaxes the suffering in people up to a great extent.	—
Measles (Rubella virus)	Fever, inflammation of respiratory mucous membranes, sensitive to light, loss of appetite, vomiting, rashes on the skin.	• Inoculation of gamma globulin. • Light intake of food. • Drinking boiled, filtered water.	—

Bacterial Diseases

Diseases (caused by)	**Symptoms**	**Prevention and Control**	**Body Part Affected**
Tuberculosis (*Mycobacterium tuberculosis*)	• Low grade fever • Coughing • Lethargy/weakness • Weight loss	• BCG vaccination. • Personal and domestic hygiene. • Keeping patient in isolation.	Lungs
Typhoid (*Salmonella typhii*)	• High fever • Weakness • Stomach pain, etc.	Maintaining personal/domestic food hygiene habits.	Intestines
Tetanus/ Lockjaw (*Clostridium tetani*)	• Muscular tetany. • Body arched because of muscle malfunction.	Can be easily prevented through vaccination.	Heart failure
Cholera (*Vibrio cholerae*)	• Vomiting, acute diarrhoea, muscular cramps, etc. • Slow down of blood circulation.	• Drink pure water or boiled water, eat light food and careful disposal of wastes. • Vaccine is available for immunisation.	
Diphtheria (*Corynebacterium diphtheriae*)	Mild fever, sore throat, patches on false membrane in the throat.	Immunisation vaccine or to take the injection of antitoxin diphtheria within 12-24 hours of its appearance in the system.	Throat
Plague (*Yersinia* or *Bacillus pestis*) (Epidemic disease)	Acute body pain, reddish eyes, increase in body temperature, inflammation of glands in the neck, armpit and thigh.	• Exit of infected rats from the diseased zone. • Proper vaccination. • Usage of sulphur drugs and streptomycin.	Swelling of lymph node.
Pneumonia (*Streptococcus pneumoniae*)	Chills, chest pain, production of sputum, breathing problems, abdominal pain, etc.	• Protection from excessive cold must be taken. • Antibiotic drugs must be used.	Rapid shallow breathing.

Protozoan Diseases

Diseases (Caused by)	Symptoms	Prevention and Control	Body Part Affected
Kala-azar (*Leishmania donovini*)	• Enlargement of organs like spleen, liver. • Fever, jaundice and skin pigmentation.	Control of sandfly by using pesticides.	Weight loss, darkeing of skin, infection.
Sleeping sickness (*Trypanosoma brucei*)	• Fever, headache. • Enlargement of glands at the back of the neck, rashes on the back and chest, pain in the joints, swelling in ankles and hands, mental disturbance, lethargy, etc.	No specified drug recommended.	Loss of appetite, anaemia.
Amoebic dysentery or **Amoebiasis** (*Entamoeba histolytica*)	• Mild diarrhoea, in severe cases, mucosa and blood appears in the stools.	• Drink filtered water. • No immunisation is available.	
Pyorrhoea (*Entamoeba gingivalis*)	• Pus in teeth emerges through the gums of the teeth. • Sometimes wounds also occur in the roots of the teeth.	Regular dental checkup, regular cleaning of teeth gums, flossing and brushing, use of antiseptic mouthwashes.	

Organ Related Diseases

Organs	Diseases
Teeth and gums	Scurvy, Pyorrhea.
Liver	Jaundice
Stomach	Gastritis, Bloating
Intestine	Constipation, Colitis
Nasal chambers	Rhinites
Larynx	Laryngitis
Bronchioles	Bronchitis, Asthma
Lungs	Emphysema, Tuberculosis
Blood	Anaemia, Leukemia.
Heart	Coronary artery disease, Myocardial Infarction (MI)
Kidney	Kidney failure, Renal-Calculi (Kidney stone), Uremia.
Bone	Arthritis, Rickets, Paget's disease, Tuberculosis.
Muscle	Muscular dystrophy, Myasthenia gravis, Tetany
Nerves	Paralysis, Polio
Brain	Meningitis, Encephalitis
Skin	Ringworm, Dermatitis, Eczema
Eyes	Hypermetropia, Myopia, Presbyopia, Astigmatism, Glaucoma, Xeropthalmia, Night blindness.
Ears	Tinnitus, Meniere's disease.

Epidemic Diseases

Amongst the diseases described above when an infectious disease spreads in large population in short period of time (usually two weeks or less) then it is called epidemic disease. Some examples of epidemics in India are given below

- Small pox epidemic (1974) all over India
- Plague epidemic (1994) all over India
- Flu pandemic (2009) in Hyderabad
- Hepatitis out break in 2009 in Gujarat
- Joundice out break 2014 in Odisha
- Nipah virus out break in 2018 in Kerala

Exam Pattern Questions

1 Daily food intake with adequate quantity of all nutrient substances is called
(a) nutrition (b) health food
(c) junk food (d) balanced diet

2 What are the best source of fuel in our body ?
(a) Fats (b) Carbohydrates
(c) Proteins (d) Minerals

3 Which of the following is the best source of carbohydrates ?
(a) Carrot (b) Apple
(c) Strawberry (d) Rice

4 Which of the following pairs are both monosaccharides ?
(a) Glucose, sucrose (b) Maltose, lactose
(c) Fructose, galactose (d) Glucose, lactose

5 The sugar found in the milk is
(a) glucose (b) fructose
(c) lactose (d) maltose

6 Which of the following should be in the highest quantity in your plate ?
(a) Pulses (b) Eggs (c) Fish (d) Rice

7 Sweetest sugar is
(a) D-fructose (b) glucose
(c) D-maltose (d) D-sucrose

8 In which form is the sugar stored for future use of energy in animals ?
(a) Starch (b) Glycogen
(c) Glucose (d) Glucagon

9 Typical honey mostly consists of
(a) galactose (b) maltose (c) fructose (d) sucrose

10 Which form of sugar is present in germinating seeds ?
(a) Glucose (b) Maltose (c) Sucrose (d) Fructose

11 Carbohydrate found in the cell wall of plants is
(a) starch (b) cellulose
(c) glycogen (d) None of these

12 The monomer of proteins is
(a) amino acid (b) monosaccharides
(c) glycerol (d) disaccharides

13 Which substances are present in proteins besides carbon(C), hydrogen (H) and oxygen(O) ?
(a) Ca and Mb (b) Na and K
(c) N and S (d) Ca and P

14 Essential amino acids are
(a) synthesised in our body
(b) not synthesised in our body
(c) only required in children
(d) the ones that form proteins

15 A body builder requires to eat lots of
(a) proteins (b) fats (c) vitamins (d) minerals

16 A child suffering from kwashiorkor disease should eat lots of
(a) rice (b) green vegetables
(c) pulses (d) apples

17 Richest source of protein is
(a) pulse (b) peas
(c) mushroom (d) soybean

18 Highest amount of energy is released by
(a) carbohydrates (b) fats
(c) proteins (d) minerals

19 Form of food which is dangerous for health is
(a) saturated fatty acids (b) unsaturated fatty acids
(c) mineral salt (d) mannose sugar

20 Unsaturated fatty acids are
(a) solid at room temperature
(b) liquid at room temperature
(c) sometimes solid
(d) can be either solid or liquid

21 Term vitamin was first given by
(a) Funk (b) Leeuwenhoek
(c) C Benda (d) Altmann

22 Which of the following is not a fat soluble vitamins ?
(a) A (b) B
(c) E (d) K

23 Xerophthalmia is caused due to the deficiency of
(a) Vitamin-B (b) Vitamin-C
(c) Biotin (d) Vitamin-A

24 The deficiency of vitamin-B_1 causes
(a) cheilosis (b) beri-beri
(c) pellagra (d) anaemia

25 Which of the following pair of diseases and cause of deficiency is wrong ?
(a) Night blindness– Vitamin-A
(b) Beri-beri– Vitamin-B
(c) Scurvy– Vitamin-C
(d) Sterility– Vitamin-B_5

26 It is important to eat iodised salt because it
(a) improves sight
(b) improves digestion
(c) controls thyroid gland
(d) increases fertility

27 Which of the following are important components of bone ?
(a) Calcium and sodium
(b) Calcium and potassium
(c) Iron and phosphorus
(d) Calcium and phosphorus

28 Disease causing biological agents are called
(a) agents (b) pathogens
(c) source (d) vectors

29 Which amongst the following pair represents the disease caused by bacteria ?
(a) Tuberculosis and cholera
(b) Cholera and smallpox
(c) Smallpox and dengue
(d) Smallpox and kala-azar

30 Diphtheria is caused by
(a) poisons released by living bacterial cells into the host tissues
(b) poisons released from dead bacterial cells into the host tissues
(c) poisons released by virus into the host tissues
(d) excessive immune response by the host's body

31 *Salmonella* is related with
(a) typhoid (b) polio
(c) TB (d) tetanus

32 BCG vaccine is used against
(a) TB (b) leprosy
(c) food poisoning (d) None of these

33 Letter 'B' in BCG vaccine represents
(a) bacteria (b) brown
(c) bacillus (d) big

34 Dengue spread by mosquito bite is caused by
(a) virus (b) bacteria
(c) fungi (d) helminth

35 The vector for malaria is
(a) male *Anopheles* (b) female *Culex*
(c) female *Aedes* (d) female *Anopheles*

36 Which of the following is a bacterial disease transmitted by sexual contact ?
(a) Mumps (b) Syphilis
(c) Myelitis (d) Rabies

37 Who discovered the malarial parasite?
(a) Salk and Sabin (b) Ronald Ross
(c) Robert Hooke (d) Funk

38 Which one of the following is a protozoan disease ?
(a) Polio (b) AIDS
(c) Taeniasis (d) Malaria

39 African sleeping sickness in caused by
(a) *Trypanosoma* (b) *Leishmania*
(c) *Latimeria* (d) *Plasmodium*

40 Polio vaccine was invented by
(a) Dr. Salk (b) Jenner
(c) Fleming (d) Bohr

Answers

1 (d)	2 (b)	3 (d)	4 (c)	5 (c)	6 (d)	7 (a)	8 (b)	9 (c)	10 (b)
11 (b)	12 (a)	13 (c)	14 (b)	15 (a)	16 (c)	17 (d)	18 (b)	19 (a)	20 (b)
21 (a)	22 (b)	23 (d)	24 (b)	25 (d)	26 (c)	27 (d)	28 (b)	29 (a)	30 (a)
31 (a)	32 (a)	33 (c)	34 (a)	35 (d)	36 (b)	37 (b)	38 (d)	39 (a)	40 (a)

INDIAN ARMY

AGNIVEER

MATHEMATICS

Chapter 01 Number System

A system in which we study different types of number, is called number system.

Face Value (Real Value)

In a number, the face value of a digit is the value of the digit itself. *e.g.,* In the number 43857, the face value of 4 is 4.

Place Value (Local Value)

In a number, the place value of a digit changes according to the change of its place. e.g., In the number 48379, the place value of 4 is 4×10000.

EXAMPLE 1 Find the difference of place value and face value of 7 in 7380.

(a) 6997 (b) 6993 (c) 6999 (d) 6979

Sol. (b) Place value of 7 in 7380 = $7 \times 1000 = 7000$

Face value of 7 in 7380 = 7

$\therefore$ Required difference = $7000 - 7 = 6993$

Type of Numbers

1. **Natural Numbers** Counting number is known as natural number.

   e.g. 1, 2, 3, 4, ..., ∞

2. **Whole Numbers** Natural number including zero (0) is known as whole numbers.

   e.g. 0, 1, 2, 3, ..., ∞

3. **Even Numbers** The number, which is multiple of or divisible by 2, is called even number. e.g. 2, 4, 6, 8, ...

4. **Odd Numbers** The number, which is neither multiple of 2 nor divisible by 2, is called odd number. e.g. 1, 3, 5, 7, ...

5. **Prime Numbers** The number, which has only two factors *i.e.*, 1 and itself, is called prime number.

   e.g. 2, 3, 5, 7, 11, 13, ... 2 is only even number which is prime.

EXAMPLE 2 How many prime numbers between 1 to 100?

(a) 23 (b) 25 (c) 27 (d) 31

Sol. (b) The prime number between 1 to 100 are

2, 3, 5, 7, 11, 13, 17, 19, 23, 29, 31, 37, 41, 43, 47, 53, 59, 61, 67, 71, 73, 79, 83, 89, 97

Hence, 25 prime numbers between 1 to 100.

Important Formulae

- Sum of the first n natural numbers $= \dfrac{n(n+1)}{2}$
- Sum of the first n even natural numbers $= n(n+1)$
- Sum of the first n odd natural numbers $= n^2$
- Sum of the squares of first n natural numbers $= \dfrac{n(n+1)(2n+1)}{6}$
- Dividend = (Divisor × Quotient) + Remainder
- The sum of first n multiple of $P = \dfrac{Pn(n+1)}{2}$

EXAMPLE 3 What is the sum of first 50 natural numbers?

(a) 5050 (b) 2505 (c) 1275 (d) 1005

Sol. (c) Sum of first n natural numbers $= \dfrac{n(n+1)}{2}$

$\therefore$ Sum of first 50 natural numbers

$$= \frac{50(50+1)}{2} = 25 \times 51 = 1275$$

EXAMPLE 4 Find the sum of first 20 even natural numbers.

(a) 420 (b) 440

(c) 500 (d) 290

Sol. (a) Here, $n = 20$

$\therefore$ Required sum $= 20(20 + 1) = 20 \times 21 = 420$

EXAMPLE 5 Find the sum of first 37 odd numbers.

(a) 1200 (b) 1369 (c) 1295 (d) 1125

Sol. (b) Here, $n = 37$

$\therefore$ Required sum $= 37^2 = 1369$

EXAMPLE 6 Find the sum of squares of first 10 natural numbers.

(a) 784 (b) 385 (c) 455 (d) 259

Sol. (b) Here, $n = 10$

$\therefore$ Required sum $= \frac{10(10+1)(20+1)}{6} = \frac{10 \times 11 \times 21}{6}$

$= 385$

EXAMPLE 7 Find the dividend when divisor is 13, quotient is 30 and remainder is 12.

(a) 402 (b) 543 (c) 436 (d) 455

Sol. (a) Given, Divisor = 13, Quotient = 30, Remainder = 12 and Dividend = ?

$\therefore$ Dividend $= 13 \times 30 + 12 = 390 + 12 = 402$

EXAMPLE 8 Find the sum of first 20 multiple of 9.

(a) 1890 (b) 2000 (c) 1900 (d) 1800

Sol. (a) Sum of first n multiple of $P = \frac{Pn(n+1)}{2}$

$= \frac{9 \times 20(20+1)}{2}$

$= 9 \times 10 \times 21 = 1890$

Exam Pattern Questions

1. What is the face value of 2 in 93207?
(a) 2 (b) 200 (c) 20 (d) 2000

2. The smallest odd prime number is
(a) 0 (b) 1 (c) 2 (d) 3

3. The difference between the largest 3 digit number and the smallest 2 digit number is
(a) 989 (b) 899 (c) 998 (d) 988

4. What is the smallest whole number?
(a) 0 (b) 1 (c) 2 (d) – 1

5. The face value of 5 in number 55037 is
(a) 5000 (b) 50000 (c) 0 (d) 5

6. The difference between the largest 4 digit number and the smallest 3 digit number is
(a) 9899 (b) 8999 (c) 9989 (d) 9889

7. When a number is divided by 121, the remainder is 25. If the same number is divided by 11, the remainder will be
(a) 3 (b) 4 (c) 6 (d) 25

8. In a division problem, the divisor is 4 times the quotient and 3 times the remainder. If the remainder is 4, the dividend is
(a) 36 (b) 40 (c) 12 (d) 30

9. The sum of first 10 multiple of 3 is
(a) 160 (b) 170 (c) 175 (d) 165

10. On dividing a certain number by 357, the remainder is 39. On dividing the same number by 17, what will be the remainder?
(a) 5 (b) 3 (c) 7 (d) 6

11. The unit digit of the product $123 \times 457 \times 121$ is
(a) 7 (b) 1 (c) 2 (d) 3

12. What is the product of first three prime numbers?
(a) 10 (b) 20
(c) 30 (d) None of these

13. Find the sum of first 1000 natural numbers.
(a) 500500 (b) 50500 (c) 50050 (d) 505000

14. Find the sum of first 27 odd numbers.
(a) 929 (b) 879 (c) 729 (d) 869

15. Find the sum of square of first 15 natural numbers.
(a) 1240 (b) 1400 (c) 1460 (d) 1404

16. The sum of odd numbers from 10 to 60 is
(a) 775 (b) 468
(c) 921 (d) 875

Answers

1 *(a)*	2 *(d)*	3 *(a)*	4 *(a)*	5 *(d)*	6 *(a)*	7 *(a)*	8 *(b)*	9 *(d)*	10 *(a)*
11 *(b)*	12 *(c)*	13 *(a)*	14 *(c)*	15 *(a)*	16 *(d)*				

Solutions

1 (a) Face value of 2 in 93207 is 2.

2 (d) The smallest prime number is 2 which is even but smallest odd prime number is 3.

3 (a) Largest 3 digit's number = 999

Smallest 2 digit's number = 10

Difference = 999 – 10 = 989

4 (a) 0 is the smallest whole number.

5 (d) Face of any digit in a number is itself. So, face value of 5 in 55037 is 5.

6 (a) Largest 4 digit's number

= 9999

Smallest 3 digit's number

= 100

Difference = 9999 – 100 = 9899

7 (a) $25 \div 11$ gives 3 as remainder.

8 (b) Let divisor = d,

then $d = 4q = 3r$

Since, $r = 4$, then $d = 3 \times 4 = 12$

and $q = \frac{4 \times 3}{4} = 3$

$\therefore \quad N = dq + r = 12 \times 3 + 4$

$= 40$

9 (d) The sum of first n multiple of P

$= \frac{Pn(n+1)}{2}$

$= \frac{3 \times 10(10+1)}{2}$

$= 3 \times 5 \times 11 = 165$

10 (a) Let the given number be $357k + 39$.

Then, $(357k + 39)$

$= (17 \times 21k) + (17 \times 2) + 5$

$= 17 \times (21k + 2) + 5$

$\therefore$ Required remainder = 5

11 (b) Unit digit of given expression

= Unit digit of $3 \times 7 \times 1 = 1$

12 (c) First three prime numbers are, 2, 3, 5

$\therefore$ Product of first three prime numbers = $2 \times 3 \times 5 = 30$

13 (a) Sum of first n natural numbers

$= \frac{n(n+1)}{2}$

$= \frac{1000(1000+1)}{2}$ $[\because n = 1000]$

$= 500 \times 1001 = 500500$

14 (c) Sum of first n odd numbers

$= n^2$

$= (27)^2$ $[\because n = 27]$

$= 729$

15 (a) Sum of square of first n natural numbers

$= \frac{n(n+1)(2n+1)}{6}$

$= \frac{15(15+1)(30+1)}{6}$

$= 1240$

16 (d) Sum to first n odd numbers

$= \left(\frac{59+1}{2}\right)^2$

{Last odd number = 59}

$= (30)^2 = 900$

and sum of odd numbers from 1 to 10

$= \left(\frac{9+1}{2}\right)^2 = \left(\frac{10}{2}\right)^2 = (5)^2 = 25$

$\therefore$ The required odd numbers

$= 900 - 25 = 875$

Chapter 02

Square and Cube Root

Square

The square of any number is the number multiplied by itself. e.g. $2^2, 3^2, 4^2, \ldots, n^2$

$\Rightarrow \quad 2^2 = 2 \times 2 = 4$

$4^2 = 4 \times 4 = 16 \Rightarrow n^2 = n \times n$

Square Root

The square root of a number is that factor of the number which when multiplied by itself, will give that number.

EXAMPLE 1 Find the square root of 1089.

(a) 33 (b) 23 (c) 27 (d) 43

Sol. (a) For prime factor 1089

3	1089
3	363
11	121
11	11
	1

$\therefore \sqrt{1089} = \sqrt{3 \times 3 \times 11 \times 11} = 3 \times 11 = 33$

EXAMPLE 2 Find the smallest number which should be multiplied by 512, so that the product is a perfect square?

(a) 7 (b) 5 (c) 3 (d) 2

Sol. (d) Prime factor of 512

$512 = \underline{2 \times 2} \times \underline{2 \times 2} \times \underline{2 \times 2} \times \underline{2 \times 2} \times 2$

Here, four pair are complete and one 2 is alone.

$\therefore$ Required number = 2

EXAMPLE 3 Find the value of $\frac{\sqrt{288}}{\sqrt{128}}$.

(a) $\frac{2}{3}$ (b) $\frac{3}{2}$ (c) $\frac{1}{2}$ (d) 2

Sol. (b) $\frac{\sqrt{288}}{\sqrt{128}} = \sqrt{\frac{288}{128}} = \sqrt{\frac{144}{64}} = \frac{12}{8} = \frac{3}{2}$

EXAMPLE 4 There are 2116 students in a school. They stands in rows if the number of students as much as the rows. How many rows are there?

(a) 43 (b) 53 (c) 46 (d) 56

Sol. (c) Let numbers of rows is x.

$\therefore$ Number of students in one row = x

According to the question, $x \cdot x = 2116$

$\Rightarrow \quad x^2 = 2116$

$\Rightarrow \quad x = \sqrt{2116} = \sqrt{2 \times 2 \times 23 \times 23}$

$= 2 \times 23 = 46$

Cube

The cube of any number is the number multiplied by itself and by itself again.

e.g. the cube of 5 is $5 \times 5 \times 5 = 125$

Cube Root

The cube root of a number multiplied by itself and by itself again gives the number. A natural number m is the cube root of a number n if $n = m^3$.

e.g. 125 is the cube of 5 and therefore 5 is the cube root of 125.

EXAMPLE 5 Find $\sqrt[3]{1 - \frac{91}{216}}$.

(a) $\frac{4}{5}$ (b) $\frac{5}{6}$ (c) $\frac{7}{8}$ (d) $\frac{3}{4}$

Sol. (b) $\sqrt[3]{\frac{216 - 91}{216}} = \sqrt[3]{\frac{125}{216}} = \sqrt[3]{\frac{5 \times 5 \times 5}{6 \times 6 \times 6}} = \frac{5}{6}$

EXAMPLE 6 Evaluate $\sqrt[3]{0.064} + \sqrt{1.21}$.

(a) 1.8 (b) 1.3 (c) 1.5 (d) 2.2

Sol. (c) $\sqrt[3]{0.064} + \sqrt{1.21}$

$= \sqrt[3]{\frac{64}{1000}} + \sqrt{\frac{121}{100}} = \frac{\sqrt[3]{64}}{\sqrt[3]{1000}} + \frac{\sqrt{121}}{\sqrt{100}}$

$= \frac{4}{10} + \frac{11}{10} = 0.4 + 1.1 = 1.5$

Exam Pattern Questions

1. $\sqrt{14161} = ?$

(a) 129 (b) 119
(c) 121 (d) None of these

2. $\sqrt{0.04} = ?$

(a) 0.002 (b) 0.02
(c) 0.2 (d) None of these

3. $\sqrt{\frac{0.441}{0.625}} = ?$

(a) 0.048 (b) 0.084
(c) 0.48 (d) 0.84

4. The value of $\sqrt{\frac{1.21 \times 0.9}{1.1 \times 0.11}}$ is

(a) 2 (b) 3
(c) 9 (d) 11

5. The value of $\sqrt{248 + \sqrt{52 + \sqrt{144}}}$ is

(a) 14 (b) 16 (c) 16.6 (d) 18.2

6. If $\sqrt{1 + \frac{x}{144}} = \frac{13}{12}$, then x is equal to

(a) 1 (b) 12 (c) 13 (d) 25

7. Given that $\sqrt{1225} = 35$, then the value of $\sqrt{12.25} + \sqrt{0.1225} + \sqrt{0.001225}$ is

(a) 0.3885 (b) 388.5
(c) 38.85 (d) 3.885

8. If $\sqrt{5} = 2.24$ and $\sqrt{6} = 2.45$, then the value of $\sqrt{\frac{2}{3}} + \sqrt{\frac{5}{6}}$ is

(a) 1.37 (b) 1.57 (c) 1.73 (d) 1.75

9. If $\frac{\sqrt{1296}}{x} = \frac{x}{2.25}$, then find the value of x.
(a) 10 (b) 9 (c) 8 (d) 6

10. The least number to be added to 269 to make it a perfect square is
(a) 31 (b) 16 (c) 7 (d) 20

11. Find the least number which when subtracted from 1850 makes it a perfect square.
(a) 5 (b) 7 (c) 1 (d) 11

12. Find the value of $\sqrt{36} - \sqrt{0.36}$
(a) 5.4 (b) 3.6 (c) 6.6 (d) 6.0

13. $\sqrt{\frac{0.25}{0.5}} = ?$
(a) 0.502 (b) 0.707 (c) 0.437 (d) 0.632

14. $\sqrt{121} - 11 = ?$
(a) 1 (b) 11 (c) 22 (d) 0

15. Find the value of $(\sqrt{324} - \sqrt{441})^2$.
(a) 10 (b) – 3 (c) – 9 (d) 9

16. Find the value of $\sqrt{1\frac{91}{2025}}$.
(a) $\frac{46}{45}$ (b) $\frac{44}{45}$
(c) $\frac{40}{43}$ (d) $\frac{45}{46}$

17. By what least number, 3600 be divided to get a perfect cube?
(a) 9 (b) 50 (c) 300 (d) 450

18. By what least number, 675 be multiplied to obtain a number which is a perfect cube?
(a) 5 (b) 6 (c) 7 (d) 8

19. The value of $\sqrt[3]{21 + \sqrt{16} + \sqrt[3]{8}}$ is
(a) 8 (b) 5 (c) 4 (d) 3

20. The value of $\sqrt[3]{4\frac{12}{125}}$ is
(a) $1\frac{3}{5}$ (b) $1\frac{2}{5}$
(c) $1\frac{4}{5}$ (d) $2\frac{2}{5}$

21. Which of the following is wrong?
(a) $\sqrt[3]{343} = 7$ (b) $\sqrt{5184} = 72$
(c) $\sqrt{1331} = 121$ (d) $\sqrt[3]{512} = 8$

22. If $\sqrt{7^2 + 8^2 + 31} = \sqrt[3]{x}$, then the value of x is
(a) 1612 (b) 1728
(c) 12 (d) $(12)^{1/3}$

23. The product of three equal number is 2197. Find the number.
(a) 13 (b) 17
(c) 18 (d) 21

Answers

1 (b)	2 (c)	3 (d)	4 (b)	5 (b)	6 (d)	7 (d)	8 (c)	9 (b)	10 (d)
11 (c)	12 (a)	13 (b)	14 (d)	15 (d)	16 (a)	17 (d)	18 (a)	19 (d)	20 (a)
21 (c)	22 (b)	23 (a)							

Solutions

1 (b)

	119
1	$1\overline{41}\ \overline{61}$
	1
21	41
	21
229	2061
	2061
	×

$\therefore \quad ? = \sqrt{14161} = 119$

2 (c) $? = \sqrt{0.04}$

$\Rightarrow ? = \sqrt{\frac{4}{100}} = \frac{2}{10} = 0.2$

3 (d) $? = \sqrt{\frac{0.441}{0.625}} \Rightarrow ? = \sqrt{\frac{441}{625}}$

$\Rightarrow \quad ? = \sqrt{\frac{21 \times 21}{25 \times 25}} = \frac{21}{25}$

$\Rightarrow \quad ? = 0.84$

4 (b)

$\frac{\sqrt{1.21 \times 0.9}}{\sqrt{1.1 \times 0.11}} = \sqrt{\frac{121 \times 9}{11 \times 11}} = \sqrt{9} = 3$

5 (b) $\sqrt{248 + \sqrt{52 + \sqrt{144}}}$

$= \sqrt{248 + \sqrt{52 + 12}}$

$= \sqrt{248 + \sqrt{64}}$

$= \sqrt{248 + 8} = \sqrt{256} = 16$

6. (d) $\sqrt{1+\frac{x}{144}}=\frac{13}{12}$

Squaring both sides,

$\Rightarrow 1+\frac{x}{144}=\frac{169}{144}$

$\Rightarrow \frac{x}{144}=\frac{169}{144}-1=\frac{25}{144}$

$\Rightarrow \quad x=\frac{25}{144}\times 144=25$

7. (d)

$\sqrt{12.25}+\sqrt{0.1225}+\sqrt{0.001225}$

$=\sqrt{\frac{1225}{100}}+\sqrt{\frac{1225}{10000}}+\sqrt{\frac{1225}{1000000}}$

$=\frac{35}{10}+\frac{35}{100}+\frac{35}{1000}$

$=3.5+0.35+0.035=3.885$

8. (c) $\sqrt{\frac{2}{3}}+\sqrt{\frac{5}{6}}=\frac{\sqrt{2}}{\sqrt{3}}+\frac{\sqrt{5}}{\sqrt{6}}$

$=\frac{\sqrt{2}\times\sqrt{2}}{\sqrt{3}\times\sqrt{2}}+\frac{\sqrt{5}}{\sqrt{6}}$

$=\frac{2+\sqrt{5}}{\sqrt{6}}=\frac{2+2.24}{2.45}=\frac{4.24}{2.45}=1.73$

9. (b) $\frac{\sqrt{1296}}{x}=\frac{x}{2.25}$

$\Rightarrow x^2=2.25\times\sqrt{1296}$

$\Rightarrow x^2=2.25$

$\times\sqrt{2\times2\times2\times2\times3\times3\times3\times3}$

$\Rightarrow \quad x^2=2.25\times2\times2\times3\times3$

$\Rightarrow \quad x^2=2.25\times36$

$\Rightarrow \quad x=\sqrt{2.25\times36}$

$\Rightarrow \quad x=1.5\times6\Rightarrow \quad x=9$

10. (d) As we know that $16^2=256$ and $17^2=289$

Hence, 289 – 269 (given number) = 20. So, 20 is the required number to be added to make given number a perfect square.

11. (c)

	43
4	1850
	16
83	250
	249
	1

$\because (43)^2=43\times43=1849$

$\therefore$ Required number

$=1850-1849$

$=1$

12. (a) $\sqrt{36}-\sqrt{0.36}$

$=6-0.6=5.4$

13. (b) $\sqrt{\frac{0.25}{0.5}}=\sqrt{\frac{0.25}{0.50}}=\sqrt{\frac{25}{50}}$

$=\sqrt{\frac{25}{50}\times\frac{2}{2}}=\sqrt{\frac{25\times2}{100}}$

$=\frac{5\sqrt{2}}{10}$

$=\frac{1}{2}\times1.414$

$=0.707$

14. (d) $\sqrt{121}-11=?$

$\Rightarrow ?=\sqrt{11\times11}-11$

$=11-11=0$

15. (d) $(\sqrt{324}-\sqrt{441})^2$

$=(\sqrt{18\times18}-\sqrt{21\times21})^2$

$=(18-21)^2=(-3)^2=9$

16. (a) $\sqrt{1\frac{91}{2025}}=\sqrt{\frac{2025+91}{2025}}$

$=\sqrt{\frac{2116}{2025}}$

$=\sqrt{\frac{2\times2\times23\times23}{3\times3\times3\times3\times5\times5}}$

$=\frac{2\times23}{3\times3\times5}=\frac{46}{45}$

17. (d)

2	3600
2	1800
2	900
2	450
3	225
3	75
5	25
5	5
	1

$\therefore \quad 3600=2^3\times2\times3^2\times5^2$

To get perfect cube, it must be divided by $2\times3^2\times5^2=450$

18. (a)

5	675
5	135
3	27
3	9
3	3
	1

$\therefore \quad 675=5^2\times3^3$

To get perfect cube, it must be multiplied by 5.

19. (d) $\sqrt[3]{21+\sqrt{16}+\sqrt[3]{8}}$

$=\sqrt[3]{21+4+\sqrt[3]{2^3}}$

$=\sqrt[3]{21+4+2}$

$=\sqrt[3]{27}=\sqrt[3]{3\times3\times3}$

$=3$

20. (a) $\sqrt[3]{4\frac{12}{125}}=\sqrt[3]{\frac{512}{125}}$

$=\sqrt[3]{\frac{2^3\times2^3\times2^3}{5\times5\times5}}$

$=\frac{2^3}{5}=\frac{8}{5}$

$=1\frac{3}{5}$

21. (c) $\because \sqrt{1331}\neq121$

So, it is wrong.

22. (b) $\sqrt{7^2+8^2+31}=\sqrt[3]{x}$

$\Rightarrow \sqrt{49+64+31}=\sqrt[3]{x}$

$\Rightarrow \quad \sqrt{144}=\sqrt[3]{x}$

$\Rightarrow \quad 12=\sqrt[3]{x}$

$\Rightarrow \quad x=(12)^3$

$\Rightarrow \quad x=1728$

23. (a) Let one number is x.

So, second and third number are x.

According to the question

$x\times x\times x=2197$

$\Rightarrow \quad x^3=2197$

$\Rightarrow \quad x=\sqrt[3]{2197}$

$=13.$

Chapter 03 Indices and Surds

Indices

If a is multiplied n time, i.e. $a \times a \times a \times .....n$ times, i.e. a^n. Then, a is called the base and n is called the index of a.

e.g. $3^5, 4^8, 10^2$ etc are indices.

Law of Indices

If a and b are two real numbers and m and n are two positive integers, then

1. $a^0 = 1$
2. $a^m \times a^n = a^{m+n}$
3. $a^m \div a^n = \dfrac{a^m}{a^n} = a^{m-n}$
4. $(a^m)^n = a^{mn}$
5. $(ab)^m = a^m b^m$
6. $\left(\dfrac{a}{b}\right)^m = \dfrac{a^m}{b^m}$
7. $a^{-m} = \dfrac{1}{a^m}$

EXAMPLE 1 Simplify $4^2 \times 2^4 \times 8$.

(a) 2^4 (b) 2^{11} (c) 2^{10} (d) 2^{12}

Sol. (b) $4^2 \times 2^4 \times 8$

$= (2^2)^2 \times 2^4 \times 2^3$ $[\because 8 = 2^3 \text{ and } 4 = 2^2]$

$= 2^4 \times 2^4 \times 2^3$ $[\because (a^m)^n = a^{mn}]$

$= 2^{4+4+3}$ $[\because a^m \times a^n = a^{m+n}]$

$= 2^{11}$

EXAMPLE 2 Simplify $512 \div (8)^2 \times 8^0$.

(a) 724 (b) 64

(c) 52 (d) 8

Sol. (d) $512 \div 8^2 \times 8^0$

$= (8)^3 \div 8^2 \times 1$ $(\because a^0 = 1)$

$= \dfrac{8^3}{8^2} \times 1 = 8^{3-2}$ $\left(\because \dfrac{a^m}{a^n} = a^{m-n}\right)$

$= 8^1 = 8$

EXAMPLE 3 Find the value of k, if $3^{k+8} = 27^{2k+1}$.

(a) 1 (b) 0 (c) 1/2 (d) 2

Sol. (a) $3^{k+8} = 27^{2k+1}$

$\Rightarrow$ $3^{k+8} = (3^3)^{2k+1}$

$\Rightarrow$ $3^{k+8} = 3^{3(2k+1)}$ $[\because (a^m)^n = a^{mn}]$

Comparing the indices of both sides, we get

$k + 8 = 3(2k + 1)$

$\Rightarrow$ $k + 8 = 6k + 3 \Rightarrow 6k - k = 8 - 3$

$\Rightarrow$ $5k = 5 \Rightarrow k = 1$

Surds

If $a^n = b$ and it is written as $a = \sqrt[n]{b}$, which is an irrational number, then it is called the surd of power n.

e.g. $\sqrt{2}, \sqrt[4]{4}, \sqrt[3]{10}$ etc. are surds.

Laws of Surds

Let a and b be two rational numbers and m and n be two positive integers. Then,

- $\sqrt[n]{ab} = \sqrt[n]{a} \cdot \sqrt[n]{b}$
- $\sqrt[n]{\dfrac{a}{b}} = \dfrac{\sqrt[n]{a}}{\sqrt[n]{b}}$
- $(\sqrt[n]{a})^n = (a^{1/n})^n = a$
- $(\sqrt[m]{a})^n = \sqrt[m]{a^n}$
- $\sqrt[m]{\sqrt[n]{a}} = \sqrt[mn]{a}$
- $\sqrt{a\sqrt{a\sqrt{a\ldots\ldots\ldots}}}$ n times $= (a)^{\frac{2^n - 1}{2^n}}$

EXAMPLE 4 Find the value of $\sqrt{625} - \sqrt{256}$.

(a) 9 (b) 24 (c) 35 (d) 15

Sol. (a) $\sqrt{625} - \sqrt{256} = \sqrt{25 \times 25} - \sqrt{16 \times 16}$

$= \sqrt{25} \times \sqrt{25} - \sqrt{16} \times \sqrt{16}$ (by law 1)

$= 5 \times 5 - 4 \times 4 = 25 - 16 = 9$

EXAMPLE 5 If $\sqrt[3]{a} = 12$, then find the value of a.

(a) 1331 (b) 1002
(c) 1728 (d) 1928

Sol. (c) $\sqrt[3]{a} = 12 \Rightarrow a^{1/3} = 12$

On cubing both side, we get

$(a^{1/3})^3 = (12)^3$ (by law 3)

$\Rightarrow \quad a^{\frac{1}{3}\times 3} = (12)^3$

$\therefore \quad a = 1728$

EXAMPLE 6 Find the value of $\sqrt{2\sqrt{2\sqrt{2\sqrt{2\sqrt{2}}}}}$.

(a) $2^{31/32}$ (b) $2^{32/31}$
(c) 2^5 (d) $2^{5/2}$

Sol. (a) $\sqrt{2\sqrt{2\sqrt{2\sqrt{2\sqrt{2}}}}} = (2)^{\frac{2^5-1}{2^5}} = (2)^{\frac{32-1}{32}} = 2^{31/32}$

Rationalisation

By multiplying a surd with an another surd to get a rational number is called rationalisation.

For it, we multiply the surd by the conjugate of it.

- Conjugate of $\sqrt{a} + \sqrt{b} = \sqrt{a} - \sqrt{b}$
- Conjugate of $\sqrt{a} - \sqrt{b} = \sqrt{a} + \sqrt{b}$
- Conjugate of $a + \sqrt{b} = a - \sqrt{b}$
- Conjugate of $a - \sqrt{b} = a + \sqrt{b}$

EXAMPLE 7 Find the value of $\frac{5}{2-\sqrt{3}}$.

(a) 5 (b) –5 (c) $2 + \sqrt{3}$ (d) $5(2 + \sqrt{3})$

Sol. (d) $\frac{5}{2-\sqrt{3}} = \frac{5}{2-\sqrt{3}} \times \frac{2+\sqrt{3}}{2+\sqrt{3}}$

[rationalising the denominator]

$= \frac{5(2+\sqrt{3})}{(2)^2 - (\sqrt{3})^2} = \frac{5(2+\sqrt{3})}{4-3} = 5(2+\sqrt{3})$

$[\because (a-b)(a+b) = a^2 - b^2]$

Comparison of Surds

Suppose the given surds are $\sqrt[a]{p}, \sqrt[b]{q}, \sqrt[c]{r}$. First we take the LCM of power of surds a, b, c and make the same power of each surds, then the number of surd is greater, it surd is greater.

EXAMPLE 8 Which of the following surds is greatest?

$\sqrt[3]{2}, \sqrt{3}, \sqrt[4]{5}, \sqrt[6]{7}$

(a) $\sqrt[3]{2}$ (b) $\sqrt{3}$ (c) $\sqrt[4]{5}$ (d) $\sqrt[6]{7}$

Sol. (b) LCM of 3, 2, 4, 6 = 12

$\therefore \quad \sqrt[3]{2} = \sqrt[12]{(2)^4} = \sqrt[12]{16}$

$\sqrt{3} = \sqrt[12]{(3)^6} = \sqrt[12]{729}$

$\sqrt[4]{5} = \sqrt[12]{(5)^3} = \sqrt[12]{125}$

$\sqrt[6]{7} = \sqrt[12]{(7)^2} = \sqrt[12]{49}$

It is clear that $\sqrt{3}$ is the greatest surd in given surds.

Exam Pattern Questions

1. Evaluate $(3)^5$.

(a) 243 (b) 81 (c) 729 (d) 27

2. Simplify $[(2^3)^4]^5$.

(a) 2^{30} (b) 2^{60}
(c) 2^{12} (d) None of these

3. Simplify $8^2 \div 2^3$.

(a) 2 (b) 4 (c) 8 (d) 16

4. If $5^a = 3125$, find the value of a.

(a) 5 (b) 4 (c) 6 (d) 3

5. Simplify $\frac{2^{-3} \times 3^{-2} \times 2^6}{6^2 \times 9 \times 3^{-5}}$.

(a) 2 (b) $\frac{2}{3}$ (c) 3 (d) $\frac{3}{2}$

6. Find the value of x in the following expression.

$$\left(\frac{2}{3}\right)^{-6} \times \left(\frac{2}{3}\right)^3 = \left(\frac{2}{3}\right)^{2x-3}$$

(a) 0 (b) 1 (c) $\frac{2}{3}$ (d) $\frac{3}{2}$

7. Simplify the following expression.

$$9^{3/2} - 3(7)^0 - \left(\frac{1}{81}\right)^{-1/2}$$

(a) 15 (b) 12 (c) 18 (d) 16

8. Find the value of k, if $\left(\frac{a}{b}\right)^{k-5} = \left(\frac{b}{a}\right)^{3k-5}$

(a) 4 (b) 8 (c) $\frac{3}{2}$ (d) $\frac{5}{2}$

9. What is the value of

$$\frac{(225)^{0.2} \times (225)^{0.3}}{(225)^{0.7} \times (225)^{0.3}} = ?$$

(a) 15 (b) 225
(c) $\frac{1}{15}$ (d) $\frac{1}{225}$

10. What is the value of $(0.0001)^{0.25}$?
(a) 10 (b) 0.1 (c) 1 (d) 100

11. Find the value of $(64)^{-2/3} \times \left(\frac{1}{4}\right)^{-2}$.
(a) 4 (b) 2
(c) 1 (d) 8

12. Simplify $(2)^{(2)^{(-2)}}$.
(a) $\sqrt{2}$ (b) 2^4
(c) $\sqrt[4]{2}$ (d) $\frac{1}{2}$

13. Simplify

$$(mn)^{x-y} \times (mn)^{y-z} \times (mn)^{z-x}.$$

(a) mn (b) $(mn)^{x+y+z}$
(c) 1 (d) 0

14. Find the value of question mark in the following expression?

$$8^7 \times 2^6 \div 8^{2.4} = 8^?$$

(a) 3.6 (b) 5.2
(c) 6.6 (d) 4.8

15. If $\left(\frac{3}{5}\right)^3 \left(\frac{5}{3}\right)^6 = \left(\frac{3}{5}\right)^{2x-1}$, what will be the value of x?
(a) 1 (b) 0
(c) −1 (d) 3

16. What will be the value of x^2. if $3^x - 3^{x-1} = 486$?
(a) 36 (b) 49
(c) 16 (d) 64

17. Find the value of k in the following expression ?

$$\frac{k^{1.7}}{2} = \frac{8}{k^{2.3}}$$

(a) 1 (b) 2 (c) 16 (d) 4

18. Find the simplified value of $\frac{\sqrt{5}+\sqrt{3}}{\sqrt{5}-\sqrt{3}}$.
(a) $4 + \sqrt{15}$ (b) $2 + \sqrt{15}$
(c) $8 + \sqrt{15}$ (d) $3 + \sqrt{15}$

19. If $\frac{5+2\sqrt{3}}{7+4\sqrt{3}} = x + y\sqrt{3}$, find the value of $x + y$.
(a) 16 (b) 17 (c) 5 (d) 11

20. Find the value of $\left(\frac{x^a}{x^b}\right)^{\frac{1}{ab}} \cdot \left(\frac{x^b}{x^c}\right)^{\frac{1}{bc}} \cdot \left(\frac{x^c}{x^a}\right)^{\frac{1}{ca}}$.
(a) 0 (b) x^{abc}
(c) abc (d) 1

21. If $\sqrt{5+\sqrt[3]{x}} = 3$, find x.
(a) 4 (b) 9 (c) 64 (d) 27

22. Simplify

$$\left(\frac{a^p}{a^q}\right)^{p+q-r} \cdot \left(\frac{a^r}{a^p}\right)^{r+p-q} \cdot \left(\frac{a^q}{a^r}\right)^{q+r-p}$$

(a) 1 (b) a^{pqr}
(c) a^{p+q+r} (d) $a^{pq+qr+rp}$

23. $\sqrt{72+\sqrt{72+\sqrt{72+\ldots}}}$ is equal to
(a) 8 (b) 12 (c) 9 (d) 18

24. Find the value of $\sqrt{20-\sqrt{20-\sqrt{20\ldots}}}$
(a) 2 (b) 3 (c) 4 (d) 5

25. Which of the following surds is lowest?

$$\sqrt[4]{3},\ \sqrt[3]{2},\ \sqrt[6]{5},\ \sqrt{2}$$

(a) $\sqrt[3]{2}$ (b) $\sqrt[4]{3}$
(c) $\sqrt[6]{5}$ (d) $\sqrt{2}$

Answers

1 (a)	2 (b)	3 (c)	4 (a)	5 (b)	6 (a)	7 (a)	8 (d)	9 (c)	10 (b)
11 (c)	12 (c)	13 (c)	14 (c)	15 (c)	16 (a)	17 (b)	18 (a)	19 (c)	20 (d)
21 (c)	22 (a)	23 (c)	24 (c)	25 (a)					

Solutions

1. (a) $3^5 = 3 \times 3 \times 3 \times 3 \times 3 = 243$

2. (b) $[(2^3)^4]^5 = 2^{3 \times 4 \times 5} = 2^{60}$

$[\because (a^m)^n = a^{mn}]$

3. (c) $8^2 \div 2^3 =$

$(2^3)^2 \div 2^3 = 2^6 \div 2^3 = 2^{6-3}$

$= 2^3 = 8 (\because a^m \div a^n = a^{m-n})$

4. (a) $5^a = 3125 \Rightarrow 5^a = 5^5 \Rightarrow a = 5$

[comparing the indices]

5. (b) $\dfrac{2^{-3} \times 3^{-2} \times 2^6}{6^2 \times 9 \times 3^{-5}}$

$= \dfrac{2^{-3} \times 3^{-2} \times 2^6}{(2 \times 3)^2 \times 3^2 \times 3^{-5}}$

$= \dfrac{2^{-3} \times 3^{-2} \times 2^6}{2^2 \times 3^2 \times 3^2 \times 3^{-5}}$

$= \dfrac{2^{-3+6} \times 3^{-2}}{2^2 \times 3^{2+2-5}} = \dfrac{2^3 \times 3^{-2}}{2^2 \times 3^{-1}}$

$= 2^{3-2} \times 3^{-2+1} = 2^1 \times 3^{-1} = \dfrac{2}{3}$

6. (a) $\left(\dfrac{2}{3}\right)^{-6} \times \left(\dfrac{2}{3}\right)^3 = \left(\dfrac{2}{3}\right)^{2x-3}$

$\Rightarrow \left(\dfrac{2}{3}\right)^{-6+3} = \left(\dfrac{2}{3}\right)^{2x-3}$

$\Rightarrow \left(\dfrac{2}{3}\right)^{-3} = \left(\dfrac{2}{3}\right)^{2x-3}$

Comparing the indices of both sides $-3 = 2x - 3 \Rightarrow 2x = 0$

$\Rightarrow x = 0$

7. (a) $9^{3/2} - 3(7)^0 - \left(\dfrac{1}{81}\right)^{-1/2}$

$= (3^2)^{3/2} - 3 \times 1 - (81)^{1/2}$ $[\because a^o = 1]$

$= 3^{2 \times \frac{3}{2}} - 3 - (9^2)^{1/2}$

$= 3^3 - 3 - 9^{2 \times \frac{1}{2}}$

$= 27 - 3 - 9 = 27 - 12 = 15$

10. (b) $(0.0001)^{0.25} = \left(\dfrac{1}{10000}\right)^{\frac{1}{4}}$

$\left[\because 0.25 = \dfrac{1}{4}\right]$

$\Rightarrow \left[\left(\dfrac{1}{10}\right)^4\right]^{1/4} = \left(\dfrac{1}{10}\right)^{4 \times \frac{1}{4}}$

$= \left(\dfrac{1}{10}\right)^1 = \dfrac{1}{10} = 0.1$

11. (c) $(64)^{-2/3} \times \left(\dfrac{1}{4}\right)^{-2}$

$= (4^3)^{-2/3} \times (4)^2$

$= (4)^{3 \times -\frac{2}{3}} \times 4^2$ $[\because (a^m)^n = a^{mn}]$

$= 4^{-2} \times 4^2$ $[\because a^m \times a^n = a^{m+n}]$

$= 4^{-2+2} = 4^0 = 1$

12. (c) $2^{-2} = \left(\dfrac{1}{2}\right)^2 = \dfrac{1}{4}$

$\therefore (2)^{(2)^{(-2)}} = 2^{\frac{1}{4}} = \sqrt[4]{2}$

13. (c) $(mn)^{x-y} \times (mn)^{y-z} \times (mn)^{z-x}$

$= (mn)^{x-y+y-z+z-x}$

$[\because a^m \times a^n = a^{m+n}]$

$= (mn)^0 = 1$ $[\because a^0 = 1]$

14. (c) $8^7 \times 2^6 \div 8^{24} = 8^?$

$\Rightarrow (2^3)^7 \times 2^6 \div (2^3)^{2.4} = 2^{3 \times ?}$

$\Rightarrow 2^{21} \times 2^6 \div 2^{7.2} = 2^{3 \times ?}$

$\Rightarrow 2^{21+6-7.2} = 2^{3 \times ?}$

$\Rightarrow 2^{19.8} = 2^{3 \times ?}$

Comparing the indices of both sides

$19.8 = 3 \times ?$

$\Rightarrow ? = \dfrac{19.8}{3} = 6.6$

16. (a) $3^x - 3^{x-1} = 486$

$\Rightarrow 3^x - \dfrac{3^x}{3} = 486 \left[\because a^{m-n} = \dfrac{a^m}{a^n}\right]$

$\Rightarrow 3^x \left(1 - \dfrac{1}{3}\right) = 486$

$\Rightarrow 3^x \times \dfrac{2}{3} = 486$

$\Rightarrow 3^x = 486 \times \dfrac{3}{2} = 729$

$\Rightarrow 3^x = 3^6$

$x = 6$

$\therefore x^2 = 6^2 = 36$

17. (b) $\dfrac{k^{1.7}}{2} = \dfrac{8}{k^{2.3}}$

$\Rightarrow k^{1.7} \times k^{2.3} = 2 \times 8$

$\Rightarrow k^{1.7+2.3} = 16$

$\Rightarrow k^4 = 2^4$

$\therefore k = 2$

(On comparing both sides)

18. (a) $\dfrac{\sqrt{5}+\sqrt{3}}{\sqrt{5}-\sqrt{3}} = \dfrac{\sqrt{5}+\sqrt{3}}{\sqrt{5}-\sqrt{3}} \times \dfrac{\sqrt{5}+\sqrt{3}}{\sqrt{5}+\sqrt{3}}$

[rationalising the denominator]

$= \dfrac{5+3+2\sqrt{15}}{5-3} = \dfrac{8+2\sqrt{15}}{2}$

$= 4 + \sqrt{15}$

20. (d) $\left(\dfrac{x^a}{x^b}\right)^{\frac{1}{ab}} \cdot \left(\dfrac{x^b}{x^c}\right)^{\frac{1}{bc}} \cdot \left(\dfrac{x^c}{x^a}\right)^{\frac{1}{ca}}$

$= (x^{a-b})^{\frac{1}{ab}} \cdot (x^{b-c})^{\frac{1}{bc}} \cdot (x^{c-a})^{\frac{1}{ca}}$

$[\because a^m \div a^n = a^{m-n}]$

$= x^{\frac{a-b}{ab}} \cdot x^{\frac{b-c}{bc}} \cdot x^{\frac{c-a}{ca}}$

$[\because (a^m)^n = a^{mn}]$

$= x^{\frac{a-b}{ab} + \frac{b-c}{bc} + \frac{c-a}{ca}}$

$= x^{\frac{ac-bc+ab-ac+bc-ab}{abc}}$

$= x^0 = 1$ $[\because a^0 = 1]$

21. (c) $\sqrt{5 + \sqrt[3]{x}} = 3$

$\Rightarrow 5 + \sqrt[3]{x} = (3)^2$

[squaring both sides]

$\Rightarrow \sqrt[3]{x} = 9 - 5 = 4$

$\Rightarrow x = (4)^3$ [cubing both sides]

$\Rightarrow x = 64$

22. (a) $\left(\dfrac{a^p}{a^q}\right)^{p+q-r} \cdot \left(\dfrac{a^r}{a^p}\right)^{r+p-q} \left(\dfrac{a^q}{a^r}\right)^{q+r-p} = (a^{p-q})^{p+q-r} (a^{r-p})^{r+p-q} (a^{q-r})^{q+r-p}$

$= a^{(p-q)(p+q-r)} a^{(r-p)(r+p-q)} a^{(q-r)(q+r-p)}$

$= a^{p^2+pq-pr-pq-q^2+qr+r^2+rp-qr-pr-p^2+pq+q^2+qr-pq-qr-r^2+pr}$

$= a^0 = 1$

25. (a) LCM of 4, 3, 6, 2 = 12

$\therefore \sqrt[4]{3} = \sqrt[12]{(3)^3} = \sqrt[12]{27}$

$\sqrt[3]{2} = \sqrt[12]{(2)^4} = \sqrt[12]{16}$

$\sqrt[6]{5} = \sqrt[12]{(5)^2} = \sqrt[12]{25}$

$\sqrt{2} = \sqrt[12]{(2)^6} = \sqrt[12]{64}$

It is clear that $\sqrt[3]{2}$ is the lowest surd in given surds.

Chapter 04 Fractions

Fractions

A number which can be expressed in the form of $\frac{p}{q}$ where $q \neq 0$, is known as fraction. Here, p and q are respectively known as numerator and denominator of fraction. e.g. $\frac{3}{5}, \frac{4}{10}$, etc.

Fraction are of two types

Simple Fraction

A fraction, which has denominator other than power of 10 is called simple fraction. e.g. $\frac{2}{7}, \frac{3}{5}$ etc.

Decimal Fraction

A fraction which has 10 or any power of 10 as its denominator is known as decimal fraction and it is expressed in the decimal system of notation. e.g. 0.437 is a decimal fraction.

Operations on Fractions

All mathematical operations applied to the given examples

EXAMPLE 1 Find the value of $\frac{1}{3} + \frac{1}{4}$.

(a) $\frac{7}{12}$ (b) $\frac{3}{7}$ (c) $\frac{2}{5}$ (d) $\frac{8}{9}$

Sol. (a) $\frac{1}{3} + \frac{1}{4} = \frac{1 \times 4 + 1 \times 3}{3 \times 4} = \frac{4+3}{12} = \frac{7}{12}$

EXAMPLE 2 Find the value of $\frac{2}{3} - \frac{1}{6}$.

(a) $\frac{1}{4}$ (b) $\frac{3}{5}$ (c) $\frac{1}{2}$ (d) $\frac{1}{6}$

Sol. (c) $\frac{2}{3} - \frac{1}{6} = \frac{2 \times 2 - 1 \times 1}{6} = \frac{4-1}{6} = \frac{3}{6} = \frac{1}{2}$

EXAMPLE 3 What is the value of $\frac{5}{7}$ of 35?

(a) 20 (b) 15 (c) 30 (d) 25

Sol. (d) $\frac{5}{7}$ of $35 = \frac{5}{7} \times 35 = 5 \times 5 = 25$

Comparison of Fraction

Following methods are used to compare the fractions

By Converting Fraction into Decimal Form

When two or more fractions are to be compared, then by converting them into decimal they can be compared.

e.g. Which is greater? $\frac{1}{7}$ or $\frac{2}{9}$

Sol. $\because \frac{1}{7} = 0.14$ and $\frac{2}{9} = 0.22$

$\therefore$ It is clear that 0.22 is greater than 0.14.

Hence, $\frac{2}{9} > \frac{1}{7}$.

By Making the Denominators of Fractions Equal

By taking LCM of denominators of all given fractions and making their denominators same, their numerators are compared, largest fraction is of largest numerator.

By Making the Numerators of Fractions Equal

If two or more fractions with different numerators are to be compared, they must be reduced to equivalent fractions whose numerators are equal to LCM of the numerators of the given fractions. Now, the greater is that which has the smaller denominator.

EXAMPLE 4 Write the fractions, $\frac{2}{3}, \frac{2}{5}, \frac{1}{2}, \frac{1}{3}$ in ascending order.

(a) $\frac{1}{3} < \frac{2}{3} < \frac{1}{2} < \frac{2}{5}$

(b) $\frac{1}{3} < \frac{2}{5} < \frac{1}{2} < \frac{2}{3}$

(c) $\frac{2}{5} < \frac{1}{2} < \frac{2}{3} < \frac{1}{5}$

(d) None of the above

Sol. (b) $\frac{2}{3} = \frac{2 \times 10}{3 \times 10} = \frac{20}{30}, \frac{2}{5} = \frac{2 \times 6}{5 \times 6} = \frac{12}{30}$

$\frac{1}{2} = \frac{1 \times 15}{2 \times 15} = \frac{15}{30}, \frac{1}{3} = \frac{1 \times 10}{3 \times 10} = \frac{10}{30}$

[$\because$ LCM of 3, 5, 2 is 30]

Now, the fractions are $\frac{20}{30}, \frac{12}{30}, \frac{15}{30}, \frac{10}{30}$.

Ascending order is $\frac{10}{30} < \frac{12}{30} < \frac{15}{30} < \frac{20}{30}$

i.e. $\frac{1}{3} < \frac{2}{5} < \frac{1}{2} < \frac{2}{3}$

Convert Decimal Fraction into Simple Fraction

To Convert Non-Recurring Decimal Fraction into Simple Fraction

Firstly, place 1 in the denominator under the decimal point. After removing the decimal point, place as many zeroes after 1 as the number of digits after decimal point.

For example

(i) $0.23 = \frac{23}{100}$

(ii) $0.0035 = \frac{35}{10000} = \frac{7}{2000}$

To Convert a Pure Recurring Decimal Fraction into Simple Fraction

Firstly, write down the repeated digits only once in numerator and then place as many nines in the denominator as the number of digits repeating.

For example,

(i) $0.3 = \frac{3}{9} = \frac{1}{3}$ (ii) $0.57 = \frac{57}{99} = \frac{19}{33}$

To Convert Mixed Recurring Decimal Fraction into Simple Fraction

In the numerator, take the difference between the number formed by all the digits after decimal point (repeated digits will be taken only once) and the number formed by non-repeating digits. In the denominator, place as many nines as there are repeating digits and after nine, put as many zeroes as the number of non-repeating digits.

For example,

(i) $0.3\overline{6} = \frac{36-3}{90} = \frac{33}{90} = \frac{11}{30}$

(ii) $0.42\overline{67} = \frac{4267-42}{9900} = \frac{4225}{9900} = \frac{169}{396}$

EXAMPLE 5 What is the fractional value of 6.49?

(a) $\frac{649}{100}$ (b) $\frac{649}{1000}$ (c) $\frac{649}{10}$ (d) $\frac{549}{100}$

Sol. (a) $6.49 = \frac{649}{100}$

EXAMPLE 6 $0.\overline{5} + 0.4\overline{5} = ?$

(a) $\frac{80}{90}$ (b) $\frac{91}{90}$ (c) $\frac{100}{90}$ (d) $\frac{101}{90}$

Sol. (b) $0.\overline{5} + 0.4\overline{5} = \frac{5}{9} + \frac{45-4}{90} = \frac{5}{9} + \frac{41}{90}$

$= \frac{50+41}{90} = \frac{91}{90}$

Exam Pattern Questions

1. What is the simplest form of $\frac{98}{238}$?

(a) $\frac{49}{119}$ (b) $\frac{7}{17}$ (c) $\frac{14}{34}$ (d) $\frac{2}{17}$

2. What will be difference of $6\frac{3}{4}$ and $2\frac{2}{3}$?

(a) $4\frac{1}{12}$ (b) $5\frac{3}{5}$ (c) 3 (d) $3\frac{1}{5}$

3. $1\frac{2}{3} \times 1\frac{3}{5}$ is equal to

(a) $2\frac{2}{3}$ (b) $1\frac{2}{5}$ (c) $2\frac{2}{5}$ (d) $1\frac{5}{8}$

4. The product of two numbers is $\frac{5}{4}$. If one number is $\frac{5}{6}$, what is the other number?

(a) 2 (b) 1/2 (c) 3/2 (d) 2/3

5. The sum of the fraction $\frac{2}{9}, \frac{4}{3}$ and $\frac{6}{18}$ is

(a) $\frac{17}{9}$ (b) $\frac{16}{9}$ (c) $\frac{2}{5}$ (d) $\frac{11}{18}$

6. $\frac{8}{1000} + \frac{7}{100} + \frac{5}{10}$ is equal to

(a) 0.0578 (b) 0.875
(c) 0.578 (d) 0.0875

7. What is subtracted from $\frac{3}{4}$ to get left $\frac{2}{3}$?

(a) 1/2 (b) 2/12 (c) 1/3 (d) 1/12

8. $0.07 \times 0.001 = ?$

(a) 0.007 (b) 0.0007 (c) 0.00007 (d) 0.000007

9. $\frac{2}{7}$th part of a certain sum was donated and $\frac{1}{4}$th was spent on education. The balance amount will be

(a) $\frac{13}{28}$ (b) $\frac{11}{28}$ (c) $\frac{5}{28}$ (d) $\frac{14}{28}$

10. 2.25 can be changed into fraction as

(a) $\frac{9}{40}$ (b) $22\frac{1}{2}$ (c) $2\frac{1}{2}$ (d) $2\frac{1}{4}$

11. Between $\frac{4}{7}$ and $\frac{3}{8}$, which fraction is larger?

(a) $\frac{4}{7}$ (b) $\frac{3}{8}$
(c) Both equal (d) None of these

12. The value of $\frac{0.5 + 0.7 + 0.3}{5}$ is equal to

(a) 0.3 (b) 3.1 (c) 0.03 (d) 1.3

13. What is the simple fractional value of $0.22\overline{54}$?

(a) $\frac{30}{275}$ (b) $\frac{38}{375}$ (c) $\frac{62}{275}$ (d) $\frac{55}{297}$

14. What is the fractional value of 7.79?

(a) $\frac{779}{500}$ (b) $\frac{679}{1000}$ (c) $\frac{709}{1000}$ (d) $\frac{779}{100}$

15. Which of the following numbers are in ascending order?

(a) $\frac{12}{19}, \frac{12}{25}, \frac{12}{29}, \frac{12}{37}$ (b) $\frac{12}{29}, \frac{12}{37}, \frac{12}{19}, \frac{12}{25}$
(c) $\frac{12}{37}, \frac{12}{29}, \frac{12}{19}, \frac{12}{25}$ (d) $\frac{12}{37}, \frac{12}{29}, \frac{12}{25}, \frac{12}{19}$

16. In decimal system, $7\frac{5}{8}$ may be represented as

(a) 8.125 (b) 7.10 (c) 9.125 (d) 7.625

17. What is the value of $0.\overline{7} + 0.3\overline{75} = ?$

(a) $\frac{419}{450}$ (b) $\frac{519}{450}$
(c) $\frac{719}{900}$ (d) $\frac{819}{900}$

18. The sum of $\frac{1}{5}, \frac{1}{2}, \frac{1}{3}$ and $\frac{7}{50}$ of a number is 880. The number is

(a) 750 (b) 500 (c) 550 (d) 1050

19. Find the value of $0.00033 \div 0.11$

(a) 0.003 (b) 0.03 (c) 0.0003 (d) 0.3

20. 1/8 part of a pencil is black and 1/2 part of the remaining is white. If the remaining part is blue and length of this blue part is $3\frac{1}{2}$ cm, then find the length of the pencil.

(a) 6 cm (b) 7 cm
(c) 8 cm (d) 9 cm

Answers

1 (b)	2 (a)	3 (a)	4 (c)	5 (a)	6 (c)	7 (d)	8 (c)	9 (a)	10 (d)
11 (a)	12 (a)	13 (c)	14 (d)	15 (d)	16 (d)	17 (b)	18 (a)	19 (a)	20 (c)

Solutions

1. (b) $\frac{98}{238} = \frac{2 \times 7 \times 7}{2 \times 7 \times 17} = \frac{7}{17}$

2. (a) We have, $6\frac{3}{4} - 2\frac{2}{3}$

$= (6-2) + \left(\frac{3}{4} - \frac{2}{3}\right)$

$= 4 + \left(\frac{9-8}{12}\right)$

$= 4 + \frac{1}{12} = 4\frac{1}{12}$

3. (a) We have, $1\frac{2}{3} \times 1\frac{3}{5}$

$= \frac{(3 \times 1) + 2}{3} \times \frac{(5 \times 1) + 3}{5}$

$= \frac{5}{3} \times \frac{8}{5} = \frac{8}{3} = 2\frac{2}{3}$

4. (c) Let the number be x. Then,

$x \times \frac{5}{6} = \frac{5}{4}$

$\Rightarrow \quad x = \frac{5}{4} \times \frac{6}{5} = \frac{6}{4} = \frac{3}{2}$

$\therefore \quad x = \frac{3}{2}$

5. (a)

$\frac{2}{9} = \frac{2 \times 2}{9 \times 2} = \frac{4}{18}, \frac{4}{3} = \frac{4 \times 6}{3 \times 6} = \frac{24}{18}$

and $\frac{6}{18} = \frac{6}{18}$

Now,

$\frac{2}{9} + \frac{4}{3} + \frac{6}{18} = \frac{4}{18} + \frac{24}{18} + \frac{6}{18}$

$= \frac{4 + 24 + 6}{18}$

$= \frac{34}{18} = \frac{17}{9}$

6. (c) We have, $\frac{8}{1000} + \frac{7}{100} + \frac{5}{10}$

$= \frac{8 + 70 + 500}{1000} = \frac{578}{1000}$

$= 0.578$

7. (d) Let x is subtracted from 3/4.

Then, $\frac{3}{4} - x = \frac{2}{3}$

$\therefore \quad x = \frac{3}{4} - \frac{2}{3}$

$= \frac{9-8}{4 \times 3} = \frac{1}{12}$

8. (c) 0.07×0.001

$= \frac{7}{100} \times \frac{1}{1000} = \frac{7}{100000}$

$= 0.00007$

9. (a) Let total amount be ₹ 1.

Then, balance amount

$= \left[1 - \left(\frac{2}{7} + \frac{1}{4}\right)\right]$

$= \frac{1}{1} - \left(\frac{4 \times 2 + 1 \times 7}{7 \times 4}\right)$

$= \frac{1}{1} - \left(\frac{8+7}{28}\right)$

$= \frac{28 - 15}{28} = \frac{13}{28}$

10. (d) We have,

$2.25 = \frac{225}{100} = \frac{9}{4}$ or $2\frac{1}{4}$

11. (a) $\frac{4}{7} = 0.5714 \ldots$

$\frac{3}{8} = 0.375$

$\therefore \frac{4}{7}$ is larger between $\frac{4}{7}$ and $\frac{3}{8}$.

12. (a) We have,

$\frac{0.5 + 0.7 + 0.3}{5} = \frac{1.5}{5} = 0.3$

13. (c) $0.22\overline{54} = \frac{2254 - 22}{9900} = \frac{2232}{9900}$

$= \frac{62}{275}$

14. (d) $7.79 = \frac{779}{100}$

15. (d) Given numbers are

$\frac{12}{19}, \frac{12}{25}, \frac{12}{37}$ and $\frac{12}{29}$.

Since, numerator are same.

$\therefore$ Ascending order is

$\frac{12}{37} < \frac{12}{29} < \frac{12}{25} < \frac{12}{19}$.

16. (d) $7\frac{5}{8} \Rightarrow \frac{61}{8} = 7.625$

17. (b) $0.\overline{7} + 0.37\overline{5}$

$= \frac{7}{9} + \frac{375 - 37}{900}$

$= \frac{7}{9} + \frac{338}{900} = \frac{700 + 338}{900}$

$= \frac{1038}{900} = \frac{519}{450}$

18. (a) Let the number be x.

$\therefore \quad x \times \frac{1}{5} + x \times \frac{1}{2} + x \times \frac{1}{3} + x \times \frac{7}{50} = 880$

$\Rightarrow \quad \frac{x}{5} + \frac{x}{2} + \frac{x}{3} + \frac{7x}{50} = 880$

$\Rightarrow \quad \frac{30x + 75x + 50x + 21x}{150} = 880$

$\Rightarrow \quad \frac{176x}{150} = 880$

$\Rightarrow \quad x = \frac{880 \times 150}{176}$

$\therefore \quad x = 750$

19. (a) $0.00033 \div 0.11$

$= \frac{0.00033}{0.11} = \frac{0.00033}{0.11000}$

$= \frac{33}{11000} = \frac{33}{11 \times 1000}$

$= \frac{3}{1000} = 0.003$

20. (c) Let total length of pencil be x cm.

Then, black part $= \frac{x}{8}$

Remaining part $= x - \frac{x}{8} = \frac{7x}{8}$

White part $= \frac{1}{2}\left(\frac{7x}{8}\right) = \frac{7x}{16}$

Remaining part

$= x - \left(\frac{x}{8} + \frac{7x}{16}\right) = \frac{7x}{16}$

$\therefore$ Length of blue part $= \frac{7x}{16}$

According to the question,

$\frac{7x}{16} = 3\frac{1}{2} \Rightarrow \frac{7x}{16} = \frac{7}{2}$

$\therefore \quad x = 8$ cm

Chapter 05 HCF and LCM

HCF (Highest Common Factor)

A greatest common factor of two or more numbers which divides each of them exactly.

EXAMPLE 1 Find the HCF of 24, 45 and 60.

(a) 4 (b) 3 (c) 6 (d) 15

Sol. (b) Applying factorisation method,

$$24 = 2 \times 2 \times 2 \times 3$$
$$45 = 3 \times 3 \times 5;\ 60 = 2 \times 2 \times 3 \times 5$$

HCF of 24, 45, 60 = 3 (take common factor)

EXAMPLE 2 Among how many children may 429 mangoes and also 715 oranges be equally divided?

(a) 143 (b) 123 (c) 152 (d) 160

Sol. (a) HCF (429, 715)

Applying division method,

```
429 )715( 1
     429
     286 )429( 1
          286
          143 )286( 2
               286
                ×
```

∴ The number of children must be 143.

[Last divisor 143 is HCF]

LCM (Least Common Multiple)

The least number which is exactly divisible by each one of the given numbers is called their LCM.

EXAMPLE 3 Find the LCM of 24, 45 and 60.

(a) 240 (b) 260

(c) 360 (d) 280

Sol. (c) Applying factorisation method

$$24 = 2 \times 2 \times 2 \times 3 = 2^3 \times 3$$
$$45 = 3 \times 3 \times 5 = 3^2 \times 5$$
$$60 = 2 \times 2 \times 3 \times 5 = 2^2 \times 3 \times 5$$
$$\text{LCM} = 2^3 \times 3^2 \times 5 = 8 \times 9 \times 5 = 360$$

[take maximum power of each factor]

EXAMPLE 4 Find the LCM of 48, 72 and 84.

(a) 1008 (b) 1109 (c) 3105 (d) 1801

Sol. (a) Applying division method,

2	48, 72, 84
2	24, 36, 42
2	12, 18, 21
2	6, 9, 21
3	3, 9, 21
3	1, 3, 7
7	1, 1, 7
	1, 1, 1

∴ LCM of 48, 72, 84 = 2×2×2×2×3×3×7 = 1008

HCF and LCM of Fractions

- $\text{HCF} = \dfrac{\text{HCF of numerators}}{\text{LCM of denominators}}$
- $\text{LCM} = \dfrac{\text{LCM of numerators}}{\text{HCF of denominators}}$

EXAMPLE 5 Find the HCF of $\frac{35}{12}, \frac{49}{30}$ and $\frac{21}{40}$.

(a) $\frac{4}{38}$ (b) $\frac{7}{120}$ (c) $\frac{5}{132}$ (d) $\frac{7}{142}$

Sol. (b) HCF of $\frac{35}{12}, \frac{49}{30}$ and $\frac{21}{40}$

$$= \frac{\text{HCF of 35, 49 and 21}}{\text{LCM of 12, 30 and 40}}$$

2	12, 30, 40
2	6, 15, 20
3	3, 15, 10
5	1, 5, 10
2	1, 1, 2
	1, 1, 1

$$\text{LCM} = 2 \times 2 \times 3 \times 5 \times 2 = 120$$
$$35 = 5 \times 7,\ 49 = 7 \times 7,\ 21 = 3 \times 7$$

∴ HCF = 7

Required HCF $= \dfrac{7}{120}$

Relation between Two Numbers and their HCF and LCM

Product of two numbers

= (their HCF) × (their LCM)

EXAMPLE 6 The LCM of two numbers is 2079 and their HCF is 27. If the 1st number is 189, find the 2nd number.

(a) 299 (b) 297 (c) 289 (d) 189

Sol. (b) According to the formula,

Product of two numbers = HCF × LCM

$189 \times$ 2nd number $= 2079 \times 27$

$\therefore$ 2nd number $= \dfrac{2079 \times 27}{189} = 297$

EXAMPLE 7 LCM of two numbers is 3 times of their HCF The sum of HCF and LCM is 640. If one number is 120, then other number is

(a) 600 (b) 480 (c) 160 (d) 640

Sol. (d) Let HCF is x,

$\therefore$ LCM $= 3x$

According to the question,

$x + 3x = 640$

$\Rightarrow$ $4x = 640 \Rightarrow x = \dfrac{640}{4} = 160$

$\therefore$ HCF $= 160$, LCM $= 3 \times 160 = 480$

Now, other number

$= \dfrac{\text{HCF} \times \text{LCM}}{\text{First number}} = \dfrac{160 \times 480}{120} = 640$

Some question Based on Application of HCF and LCM

EXAMPLE 8 Find the least number which when divided by 12, 16 and 18 leaves 5 remainder in each case.

(a) 139 (b) 144 (c) 149 (d) 154

Sol. (c) $12 = 2 \times 2 \times 3$, $16 = 2 \times 2 \times 2 \times 2$

$18 = 2 \times 3 \times 3$

$\therefore$ LCM of 12, 16 and 18 $= 2 \times 2 \times 2 \times 2 \times 3 \times 3 = 144$

Now, required number

= LCM of (12, 16, 18) + remainder

$= 144 + 5 = 149$.

EXAMPLE 9 Find the least number which when divided by 16, 24 and 36 leaves the remainders 7, 15 and 27 respectively.

(a) 140 (b) 125 (c) 130 (d) 135

Sol. (d) Here $16 - 7, 24 - 15, 36 - 27 = 9, 9, 9$

Required number = LCM of (16, 24, 36) − 9

2	16, 24, 36
2	8, 12, 18
3	4, 6, 9
2	4, 2, 3
2	2, 1, 3
3	1, 1, 3
	1, 1, 1

$= 144 - 9 = 135$

Exam Pattern Questions

1. HCF of 221 and 437.
(a) 0 (b) 221 (c) 1 (d) Not find

2. Which of the following number has the highest divisor?
(a) 99 (b) 101 (c) 176 (d) 182

3. The HCF of 1056, 1584, 2178 is
(a) 66 (b) 56 (c) 62 (d) 64

4. Find out the HCF of $3^8, 3^5, 3^9$ and 3^{14}.
(a) 3^{14} (b) 3^8 (c) 3^5 (d) 3^9

5. HCF of ₹1.20, ₹3.40, ₹4.80.
(a) 80 paise (b) 60 paise
(c) 40 paise (d) 20 paise

6. In a morning walk, three persons step off together. Their steps measure 80 cm, 85 cm and 90 cm respectively. What is the minimum distance each should walk so that all can cover the same distance in complete steps?
(a) 12220 cm (b) 12230 cm
(c) 12240 cm (d) 12250 cm

7. Mayank, Manoj and Ankit begin to jog around a circular stadium. They complete their revolutions in 42s, 56s and 63s respectively. After how many seconds will they be together at the starting point?
(a) 520 s (b) 504 s (c) 380 s (d) 480 s

8. The LCM of 22, 54, 108, 135 is
(a) 5940 (b) 5490 (c) 5405 (d) 5095

9. Find out the LCM of $4^5, 4^{-81}, 4^{12}$ and 4^7.
(a) 4^{-81} (b) 4^5 (c) 4^7 (d) 4^{12}

10. Five bells first begin to toll together and then at intervals of 3, 5, 7, 8 and 10 s. Find after what interval they will again toll together. How many times does they toll together in one hour?
(a) 14 min, 3 times (b) 12 min, 4 times
(c) 14 min, 4 times (d) 12 min, 3 times

11. The HCF and LCM of two numbers are 18 and 3780 respectively. If one of them is 540, then the second one is
(a) 142 (b) 126 (c) 118 (d) 112

12. The two numbers are in the ratio of 2 : 3 and the product of their HCF and LCM is 33750, then sum of the numbers is
(a) 250 (b) 425 (c) 325 (d) 375

13. Find the ratio between LCM and HCF of 5, 15 and 20.
(a) 8 : 1 (b) 14 : 3 (c) 12 : 2 (d) 12 :1

14. The HCF of $\frac{5}{6}, \frac{10}{18}, \frac{25}{36}$ is
(a) $\frac{5}{36}$ (b) $\frac{25}{6}$ (c) $\frac{25}{36}$ (d) $\frac{5}{18}$

15. The LCM of $\frac{1}{3}, \frac{5}{6}, \frac{2}{9}, \frac{4}{27}$ is
(a) $\frac{1}{54}$ (b) $\frac{10}{27}$ (c) $\frac{20}{3}$ (d) $\frac{11}{23}$

16. The least number which exactly divisible by 11 and 13 is
(a) 143 (b) 0 (c) 11/13 (d) 1

17. The HCF of $\frac{9}{10}, \frac{12}{25}, \frac{18}{35}$ and $\frac{21}{40}$ is
(a) $\frac{3}{5}$ (b) $\frac{252}{5}$ (c) $\frac{3}{1400}$ (d) $\frac{52}{140}$

18. The LCM of $\frac{2}{3}, \frac{3}{5}, \frac{4}{7}, \frac{9}{13}$ is
(a) 36 (b) $\frac{1}{36}$ (c) $\frac{1}{1365}$ (d) $\frac{12}{455}$

19. The least number which when divided by 20, 25, 35 and 40 leaves the remainder 14, 19, 29 and 34 respectively, is
(a) 1664 (b) 1406 (c) 1404 (d) 1394

20. The largest number which divides 25, 73 and 97 to leave the same remainder in each case is
(a) 24 (b) 23 (c) 21 (d) 6

21. The least number of square tiles required to pave the ceiling of a room 15 m 17 cm long and 9 m 2 cm broad is
(a) 656 (b) 814 (c) 902 (d) 738

22. What is the largest number which can divide 1356, 1868 and 2764 leaving 12 as remainder in each case ?
(a) 64 (b) 124 (c) 156 (d) 260

23. HCF of 2.3, 4.7 and 5.9 is
(a) 0.1 (b) 0.01
(c) 1.0 (d) None of these

24. The product of the LCM and HCF of two numbers is 24. The difference of the two numbers is 2. Find the numbers.
(a) 8 and 6 (b) 8 and 10
(c) 12 and 4 (d) 6 and 4

25. Three numbers are in the ratio of 1 : 2 : 3 and their HCF is 24, then the numbers are
(a) 24, 48, 72 (b) 4, 8, 12
(c) 12, 24, 36 (d) 48, 96, 108

26. Find the largest number which divides 62, 132 and 237 to leave the same remainder in each case.
(a) 21 (b) 30 (c) 35 (d) 40

27. The LCM of three different numbers is 120. Which of the following cannot be their HCF?
(a) 8 (b) 12 (c) 24 (d) 35

28. The HCF and LCM of two numbers are 12 and 924, respectively. Then, the number of such pairs is
(a) 0 (b) 1 (c) 2 (d) 3

29. The LCM of $2^3 \times 3^2 \times 5 \times 11$, $2^4 \times 3^4 \times 5^2 \times 7$ and $2^5 \times 3^3 \times 5^3 \times 7^2 \times 11$ is
(a) $2^5 \times 3^4 \times 5^3$
(b) $2^3 \times 3^2 \times 5$
(c) $2^5 \times 3^4 \times 5^3 \times 7^2 \times 11$
(d) $2^3 \times 3^2 \times 5 \times 7 \times 11$

30. HCF of $2^3 \times 3^2 \times 5^7 \times 11$, $2^5 \times 3^3 \times 5^2 \times 7^2$ and $2^4 \times 3^4 \times 11^2 \times 13$ is
(a) $2^5 \times 3^4 \times 5^7$
(b) $3^4 \times 11^2 \times 13$
(c) $2^3 \times 3^4 \times 5^7 \times 11^2 \times 13$
(d) $2^3 \times 3^2$

Answers

1 (c)	2 (c)	3 (a)	4 (c)	5 (d)	6 (c)	7 (b)	8 (a)	9 (d)	10 (c)
11 (b)	12 (d)	13 (d)	14 (a)	15 (c)	16 (a)	17 (c)	18 (a)	19 (d)	20 (a)
21 (b)	22 (a)	23 (a)	24 (d)	25 (a)	26 (c)	27 (d)	28 (c)	29 (c)	30 (d)

Solutions

1. (c) Applying factorisation method

$221 = 1 \times 13 \times 17$

$437 = 1 \times 19 \times 23$

$\therefore$ HCF = 1

2. (c) $99 = 3 \times 3 \times 11$; $101 = 101$

$176 = 2 \times 2 \times 2 \times 2 \times 11$

$182 = 2 \times 7 \times 13$

Hence, 176 has the highest divisors.

3. (a)

```
1056) 2178 (2
      2112
      ----
        66) 1056(16
            66
            ---
            396
            396
            ---
              ×
```

```
66) 1584 (24
    132
    ---
     264
     264
     ---
       ×
```

Hence, HCF of 1056, 2178, 1584 is 66.

4. (c) 3^5 is the highest common factor of 3^8, 3^5, 3^9, 3^{14}.

Hence, required HCF = 3^5

5. (d) ₹ 1.20 = 120 paise

₹3.40 = 340 paise

₹4.80 = 480 paise

So, HCF of 120, 340, 480

$= 20 \times 6, 20 \times 17, 20 \times 24$

= 20 paise

(highest common factor)

8. (a) The LCM of 22, 54, 108, 135

2	22, 54, 108, 135
3	11, 27, 54, 135
9	11, 9, 18, 45
	11, 1, 2, 5

$= 2 \times 3 \times 9 \times 11 \times 5 \times 2 = 5940$

9. (d) 4^{12} is least common factor in 4^5, 4^{-81}, 4^{12} and 7.

Hence, required LCM = 4^{12}

10. (c) Required time interval

= LCM of 3, 5, 7, 8 and 10

= 840 s = 14 min

Number of times they will toll together in one hour $= \frac{60}{14} = 4$ times. (ignoring the fraction part)

11. (b) 1st number × 2nd number

= HCF × LCM

$\Rightarrow$ 540 × 2nd number

$= 18 \times 3780$

$\Rightarrow$ 2nd number

$= \frac{18 \times 3780}{540} = 126$

13. (d) LCM of 5, 15, 20 = 60

HCF of 5, 15, 20 = 5

The required ratio $= \frac{60}{5} = 12 : 1$

14. (a) HCF of $\frac{5}{6}, \frac{10}{18}, \frac{25}{36}$

$= \frac{\text{HCF of } 5, 10, 25}{\text{LCM of } 6, 18, 36} = \frac{5}{36}$

15. (c) The LCM of $\frac{1}{3}, \frac{5}{6}, \frac{2}{9}, \frac{4}{27}$

$= \frac{\text{LCM of } 1, 5, 2, 4}{\text{HCF of } 3, 6, 9, 27} = \frac{20}{3}$

16. (a) Least number divisible by 11 and 13

= LCM of 11 and 13 = 143

18. (a) LCM of $\frac{2}{3}, \frac{3}{5}, \frac{4}{7}, \frac{9}{13}$

$= \frac{\text{LCM of } (2, 3, 4, 9)}{\text{HCF of } (3, 5, 7, 13)}$

$= \frac{36}{1} = 36$

20. (a) Required number

= HCF of (73 – 25), (97 – 73), (97 – 25)

= HCF of 48, 24 and 72 = 24

21. (b) Side of the each square tiles

= HCF of 1517 cm and 902 cm

= 41 cm

Required number of tiles

$= \frac{\text{Area of room}}{\text{Area of tile}}$

$= \frac{1517 \times 902}{41 \times 41} = 814$

23. (a) HCF of 2.3, 4.7 and 5.9

$= \text{HCF of } \frac{23}{10}, \frac{47}{10}, \frac{59}{10}$

$= \frac{\text{HCF of } 23, 47, 59}{\text{LCM of } 10, 10, 10} = \frac{1}{10} = 0.1$

25. (a) Let the numbers are $x, 2x$ and $3x$.

$\therefore$ HCF of $x, 2x, 3x = x$

According to the question,

$x = 24$

$\therefore$ Numbers are 24, 48 and 72.

26. (c) Required number

= HCF of (132 – 62), (237 – 132) and (237 – 62)

= HCF of 70, 105 and 175 = 35

27. (d) Number 120 is factor of all numbers except 35.

$\therefore$ Number 35 is not the HCF of 120.

29. (c) First number

$= 2^3 \times 3^2 \times 5 \times 11$

Second number

$= 2^4 \times 3^4 \times 5^2 \times 7$

Third number

$= 2^5 \times 3^3 \times 5^3 \times 7^2 \times 11$

$\therefore$ Required LCM

$= 2^5 \times 3^4 \times 5^3 \times 7^2 \times 11$

30. (d) Ist expression

$= 2^3 \times 3^2 \times 5^7 \times 11$

IInd expression

$= 2^5 \times 3^3 \times 5^2 \times 7^2$

IIIrd expression

$= 2^4 \times 3^4 \times 11^2 \times 13$

$\therefore$ HCF $= 2^3 \times 3^2$ [take lowest power of each factor].

Chapter 06 Simplification

Simplification is the process to solve an expression, all the given operations (addition, subtraction, multiplication, division etc) are solved in a particular manner which is known as BODMAS.

Rule of BODMAS

BODMAS is the sequence of operations in which they are to be solved.

Meaning of each letter of BODMAS is as follow.

B - Brackets ($\overline{\ }$, (), {}, [])
O - Of
D - Division (÷)
M - Multiplication (×)
A - Addition (+)
S - Subtraction (–)

Note that while solving brackets, first solve bar brackets $\overline{\ }$, small brackets (), then curly brackets {} and at last square brackets [ ].

EXAMPLE 1 Solve the following expression

$$81 \times 64 \div 72 + \frac{1}{8} \text{ of } 960 \div 10$$

(a) 84 (b) 92.6 (c) 73 (d) 66.5

Sol. (a) $81 \times 64 \div 72 + \frac{1}{8} \text{ of } 960 \div 10$

$$= \frac{81 \times 64}{72} + \frac{1}{8} \text{ of } \frac{960}{10}$$

$$= 72 + \frac{1}{8} \text{ of } 96 = 72 + 12 = 84$$

EXAMPLE 2 $8 - [7 - \{12 - (8 - \overline{7 - 6})\}]$ is equal to

(a) 5 (b) 0 (c) 6 (d) 2

Sol. (c) $8 - [7 - \{12 - (8 - \overline{7 - 6})\}]$

$= 8 - [7 - \{12 - (8 - 1)\}]$ (solving bar brackets)

$= 8 - [7 - \{12 - 7\}]$ (solving small brackets)

$= 8 - [7 - 5]$ (solving curly brackets)

$= 8 - 2$ (solving square brackets) $= 6$

Algebraic Formulae

Algebraic formulae are useful in simplifying expressions.

These are given below

- $(a+b)^2 = a^2 + 2ab + b^2$
- $(a-b)^2 = a^2 - 2ab + b^2$
- $(a^2 - b^2) = (a+b)(a-b)$
- $(a+b)^3 = a^3 + b^3 + 3ab(a+b)$
- $(a-b)^3 = a^3 - b^3 - 3ab(a-b)$
- $(a^3 + b^3) = (a+b)(a^2 - ab + b^2)$
- $(a^3 - b^3) = (a-b)(a^2 + ab + b^2)$

EXAMPLE 3 Find the value of $\frac{(75.8)^2 - (35.8)^2}{40}$.

(a) 111.6 (b) 121.6
(c) 40 (d) 160

Sol. (a) $\frac{(75.8)^2 - (35.8)^2}{40}$

$$= \frac{(75.8 + 35.8)(75.8 - 35.8)}{40}$$

$[\because a^2 - b^2 = (a+b)(a-b)]$

$$= \frac{111.6 \times 40}{40} = 111.6$$

Exam Pattern Questions

1. The value of $3-(3)$ is
(a) 0 (b) 6
(c) 9 (d) None of these

2. Simplify $20-[5-\{6+2(5-\overline{8-5})\}]$.
(a) 20 (b) 18 (c) 15 (d) 25

3. Solve the expression
$$9870 \div 30 \div 329 + 399.$$
(a) 600 (b) 400
(c) 500 (d) 800

4. Find the value of $\dfrac{54 \div 3 \times 16 \div 2}{180 \div 5 \times 6 \div 3}$.
(a) 1 (b) 1/2
(c) 2 (d) 4

5. What is the value of $\frac{1}{2}$ of $\frac{1}{2} \div \frac{1}{2}$?
(a) 1/2 (b) 2
(c) 1/4 (d) 4

6. $5437 \times 189 + 5437 \times 811$ is equal to
(a) 5437000 (b) 543700
(c) 54370000 (d) None of these

7. What is the value of $289 \times 289 - 2 \times 289 \times 265 + 265 \times 265$?
(a) 554 (b) 24 (c) 576 (d) None of these

8. $\dfrac{(842+476)^2 + (842-476)^2}{842 \times 842 + 476 \times 476}$ is equal to
(a) 4 (b) 1318 (c) 366 (d) 2

9. $\dfrac{(376+284)^2 - (376-284)^2}{376 \times 284}$ is equal to
(a) 4 (b) 92 (c) 2 (d) 1

10. What is the value of
$$\frac{685 \times 685 \times 685 + 432 \times 432 \times 432}{(685)^2 + (432)^2 - (685)(432)}$$
(a) 1 (b) 1117 (c) 2 (d) 253

11. Simplify the following expression
$$\frac{576 \times 576 \times 576 - 239 \times 239 \times 239}{576 \times 576 + 576 \times 239 + 239 \times 239}$$
(a) 815 (b) 337 (c) 1 (d) 2

12. Simplify $\left[3\frac{1}{4} \div \left\{1\frac{1}{4} - 0.5\left(2\frac{1}{2} - \overline{\frac{1}{4} - \frac{1}{6}}\right)\right\}\right] \div 4$ of $\frac{1}{12}$
(a) 234 (b) 245 (c) 233 (d) 299

13. The value of $1+[1 \div \{5 \div 4 - 1 \div (13 \div 3 - 1 \div 3)\}]$ is
(a) 1 (b) 1/2 (c) 2 (d) 3/9

14. Simplify $\left(1-\frac{1}{2}\right)\left(1-\frac{1}{3}\right)\left(1-\frac{1}{4}\right)\ldots\left(1-\frac{1}{200}\right)$
(a) $\frac{199}{200}$ (b) 1 (c) $\frac{1}{200}$ (d) 200

15. The value of $99\frac{99}{99}$ is
(a) 1 (b) $(99)^2$ (c) $(99)^3$ (d) 100

16. $\left(\frac{5}{3}+\frac{7}{3}\right)\left(\frac{35}{4}-\frac{27}{4}+\frac{11}{4}\right) = ?$
(a) 19 (b) 37 (c) 34 (d) 39

17. Find the value of $3+\cfrac{1}{3+\cfrac{2}{3+\cfrac{4}{3}}}$.
(a) $\frac{148}{45}$ (b) $\frac{33}{14}$ (c) $\frac{38}{15}$ (d) $\frac{143}{30}$

18. If $x+\cfrac{1}{1+\cfrac{1}{4+\cfrac{1}{2}}} = 2$, then find the value of x.
(a) $\frac{13}{11}$ (b) 1 (c) 0 (d) $\frac{8}{13}$

19. $\dfrac{48 - 12 \times 3 + 9}{12 - 9 \div 3}$ is equal to
(a) 117 (b) $\frac{7}{3}$ (c) 13 (d) None of these

20. $\dfrac{3+(3 \times 3) \div 3}{4+(4+4) \div 4}$ is equal to
(a) $\frac{1}{3}$ (b) 1 (c) $\frac{7}{9}$ (d) None of these

Answers

1 *(a)*	2 *(d)*	3 *(b)*	4 *(c)*	5 *(a)*	6 *(a)*	7 *(c)*	8 *(d)*	9 *(a)*	10 *(b)*
11 *(b)*	12 *(a)*	13 *(c)*	14 *(c)*	15 *(d)*	16 *(a)*	17 *(a)*	18 *(a)*	19 *(b)*	20 *(b)*

Solutions

1. (a) $3-(3) = 3-3 = 0$

2. (d) $20 - [5 - \{6 + 2(5 - \overline{8-5})\}]$

$= 20 - [5 - \{6 + 2(5-3)\}]$

$= 20 - [5 - \{6 + 2 \times 2\}]$

$= 20 - [5 - \{6 + 4\}]$

$= 20 - [5 - 10] = 20 - [-5]$

$= 20 + 5 = 25$

3. (b) $9870 \div 30 \div 329 + 399$

$= \dfrac{9870}{30 \times 329} + 399 = 1 + 399 = 400$

4. (c) $\dfrac{54 \div 3 \times 16 \div 2}{180 \div 5 \times 6 \div 3} = \dfrac{18 \times 8}{36 \times 2} = 2$

5. (a) $\dfrac{1}{2}$ of $\dfrac{1}{2} \div \dfrac{1}{2} = \left(\dfrac{1}{2} \times \dfrac{1}{2}\right) \div \dfrac{1}{2}$

$= \dfrac{1}{4} \div \dfrac{1}{2} = \dfrac{1}{4} \times \dfrac{2}{1} = \dfrac{1}{2}$

6. (a) $5437 \times 189 + 5437 \times 811$

$= 5437(189 + 811)$

$= 5437 \times 1000 = 5437000$

7. (c) Let $289 = a$ and $265 = b$

Then, given expression

$= a^2 - 2ab + b^2$

$= (a-b)^2 = (289 - 265)^2$

$= 24^2 = 576$

8. (d) Let $842 = a$ and $476 = b$

Then, given expression

$= \dfrac{(a+b)^2 + (a-b)^2}{a^2 + b^2}$

$= \dfrac{a^2 + 2ab + b^2 + a^2 - 2ab + b^2}{a^2 + b^2}$

$= \dfrac{2(a^2 + b^2)}{a^2 + b^2} = 2$

9. (a) Let $376 = a$ and $284 = b$

Then, given expression

$= \dfrac{(a+b)^2 - (a-b)^2}{ab}$

$= \dfrac{(a^2 + 2ab + b^2) - (a^2 - 2ab + b^2)}{ab}$

$= \dfrac{4ab}{ab} = 4$

10. (b) Let $685 = a$ and $432 = b$

Then, given expression

$= \dfrac{a^3 + b^3}{a^2 + b^2 - ab}$

$= \dfrac{(a+b)(a^2 - ab + b^2)}{a^2 + b^2 - ab}$

$= a + b$

$= 685 + 432 = 1117$

11. (b) Let $576 = a$ and $239 = b$

Then, given expression

$= \dfrac{a^3 - b^3}{a^2 + ab + b^2}$

$= \dfrac{(a-b)(a^2 + ab + b^2)}{a^2 + ab + b^2}$

$= a - b = 576 - 239$

$= 337$

12. (a) Given expression

$= \left[\dfrac{13}{4} \div \left\{\dfrac{5}{4} - 0.5\left(\dfrac{5}{2} - \dfrac{3-2}{12}\right)\right\}\right] \div \left(4 \times \dfrac{1}{12}\right)$

$= \left[\dfrac{13}{4} \div \left\{\dfrac{5}{4} - 0.5\left(\dfrac{30-1}{12}\right)\right\}\right] \div \dfrac{1}{3}$

$= \left[\dfrac{13}{4} \div \left\{\dfrac{5}{4} - \dfrac{29}{24}\right\}\right] \div \dfrac{1}{3}$

$= \left[\dfrac{13}{4} \div \left\{\dfrac{30-29}{24}\right\}\right] \div \dfrac{1}{3}$

$= \left[\dfrac{13}{4} \times \dfrac{24}{1}\right] \times 3$

$= 13 \times 6 \times 3 = 234$

13. (c)

$1 + [1 \div \{5 \div 4 - 1 \div (13 \div 3 - 1 \div 3)\}]$

$= 1 + \left[1 \div \left\{5 \div 4 - 1 \div \left(\dfrac{13}{3} - \dfrac{1}{3}\right)\right\}\right]$

$= 1 + [1 \div \{5 \div 4 - 1 \div 4\}]$

$= 1 + \left[1 \div \left\{\dfrac{5}{4} - \dfrac{1}{4}\right\}\right]$

$= 1 + [1 \div 1]$

$= 1 + 1 = 2$

14. (c)

$\left(1 - \dfrac{1}{2}\right)\left(1 - \dfrac{1}{3}\right)\left(1 - \dfrac{1}{4}\right)\ldots\left(1 - \dfrac{1}{200}\right)$

$= \dfrac{1}{2} \times \dfrac{2}{3} \times \dfrac{3}{4} \times \ldots \times \dfrac{199}{200} = \dfrac{1}{200}$

15. (d) $99\dfrac{99}{99} = \dfrac{(99)^2 + 99}{99}$

$= \dfrac{99(99+1)}{99} = 100$

16. (a) $? = \left(\dfrac{5}{3} + \dfrac{7}{3}\right)\left(\dfrac{35}{4} - \dfrac{27}{4} + \dfrac{11}{4}\right)$

$= \left(\dfrac{5+7}{3}\right)\left(\dfrac{35 - 27 + 11}{4}\right)$

$= \dfrac{12}{3} \times \left(\dfrac{46-27}{4}\right) = 4 \times \dfrac{19}{4} = 19$

17. (a) $3 + \cfrac{1}{3 + \cfrac{2}{3 + \cfrac{4}{3}}} = 3 + \cfrac{1}{3 + \cfrac{2}{\cfrac{13}{3}}}$

$= 3 + \cfrac{1}{3 + \cfrac{6}{13}} = 3 + \dfrac{13}{45} = \dfrac{148}{45}$

18. (a) $x + \cfrac{1}{1 + \cfrac{1}{4 + \cfrac{1}{2}}} = 2$

$\Rightarrow \quad x + \cfrac{1}{1 + \cfrac{2}{9}} = 2$

$\Rightarrow \quad x + \dfrac{9}{11} = 2$

$\Rightarrow \quad x = 2 - \dfrac{9}{11}$

$\Rightarrow \quad x = \dfrac{22 - 9}{11} = \dfrac{13}{11}$

19. (b) $\dfrac{48 - 12 \times 3 + 9}{12 - 9 \div 3}$

$= \dfrac{48 - 36 + 9}{12 - 9 \times \dfrac{1}{3}}$

$= \dfrac{57 - 36}{12 - 3} = \dfrac{21}{9} = \dfrac{7}{3}$

Chapter 07 Average

Average of two or more than same nature quantities is equal to the sum of those quantities divided by the number of quantities.

$$\text{Average} = \frac{\text{Sum of quantities}}{\text{Number of quantities}}$$

EXAMPLE 1 Find the average of 1, 3, 5, 7, 9, 11 and 13.

(a) 7 (b) 8

(c) 6 (d) 9

Sol. (a) Average of given numbers

$$= \frac{1+3+5+7+9+11+13}{7}$$

$$= \frac{49}{7} = 7$$

EXAMPLE 2 Marks of 6 students are 30, 72, 87, 68, 53 and x. If average marks of these students be 60, find the value of x.

(a) 100 (b) 50

(c) 60 (d) 40

Sol. (b) $\text{Average Marks} = \frac{\text{Sum of marks}}{\text{Number of students}}$

$$60 = \frac{30+72+87+68+53+x}{6}$$

$\Rightarrow \quad 310 + x = 360$

$\Rightarrow \quad x = 50$

EXAMPLE 3 Average of 13 numbers is 40. If average of first 7 numbers be 42 and that of last 7 be 35, find the 7th number.

(a) 10 (b) 20 (c) 15 (d) 19

Sol. (d) $\because$ Sum of numbers

= Average × Number of numbers

$\therefore$ Sum of 13 numbers $= 40 \times 13 = 520$

Similarly, sum of first 7 numbers $= 42 \times 7 = 294$

and sum of last 7 numbers $= 35 \times 7 = 245$

Now, 7th number = Sum of first 7 numbers + Sum of last 7 numbers – Sum of 13 numbers

$$= 294 + 245 - 520 = 539 - 520 = 19$$

EXAMPLE 4 The average of first 30 natural numbers is

(a) 30.5 (b) 60.5

(c) 15.5 (d) 16.2

Sol. (c) Sum of first 30 natural numbers

$$\left[= \frac{30(30+1)}{2} = 15 \times 31\right]$$

$\left[\because \text{ sum of first } n \text{ natural number} = \frac{n(n+1)}{2}\right]$

$\therefore$ Average of first 30 natural numbers

$$= \frac{15 \times 31}{30}$$

$$= 15.5$$

EXAMPLE 5 The average of the squares of first 11 natural numbers is

(a) 46 (b) 32

(c) 54 (d) 28

Sol. (a) Sum of the squares of first 11 natural numbers $= \frac{11(11+1)(22+1)}{6}$

$$= 11 \times 2 \times 23$$

$\left[\because \text{ sum of the squares of first } n \text{ natural numbers} = \frac{n(n+1)(2n+1)}{6}\right]$

$\therefore$ Average of the squares of first 11 natural numbers

$$= \frac{11 \times 2 \times 23}{11} = 46$$

Exam Pattern Questions

1. Find the average of following numbers.

75, 64, 70, 66, 85 and 48

(a) 68 (b) 70 (c) 69 (d) 72

2. Find the average of first 50 natural numbers.

(a) 50 (b) 25.5 (c) 25 (d) 26

3. Find the average of squares of first 10 numbers.

(a) 36 (b) 48.5 (c) 38.5 (d) 46

4. If $12x + 12y = 108$, find the average of x and y.

(a) 9 (b) 13.5 (c) 12 (d) 4.5

5. Average of six numbers is 66. If five of the numbers be 54, 64, 75, 67 and 45, find the sixth number.

(a) 60 (b) 58
(c) 42 (d) None of these

6. Average expenditure of four days of a boy is ₹63. If first day he spent ₹110, second day he spent ₹95, third day, he spent ₹25, how much did he spend on fourth day?

(a) ₹22 (b) ₹20 (c) ₹24 (d) ₹28

7. Average of three numbers is 28. If the first number be the half of the second number and the third number be the double of the second number. Find the third number.

(a) 12 (b) 24 (c) 36 (d) 48

8. Average of five numbers is 27. If one of the numbers is removed. The average becomes 25. What is the value of the removed number.

(a) 42 (b) 37 (c) 46 (d) 35

9. The average of the height of five students having height 30, 40, 50, 60, 70.

(a) 40 (b) 45 (c) 55 (d) 50

10. Average cost of 10 pens is ₹ 200 and average cost of 10 pencils is ₹ 100. Find the average cost of all pens and pencils.

(a) ₹ 15 (b) ₹ 150
(c) ₹ 115 (d) None of these

11. Of the three numbers, second is twice the first and is also thrice the third. If the average of three numbers be 44, find the smallest number.

(a) 12 (b) 8 (c) 24 (d) 16

12. The average age of a class of 39 students is 15 yr. If the age of the teacher is included, then the average increases by 3 months. Find the age of the teacher.

(a) 40 yr (b) 45 yr
(c) 36 yr (d) 25 yr

13. The average salary of workers of a factory is ₹ 6000. The average salary of 15 technicians is ₹ 12000 and that of non-technicians is ₹ 3750. Find the total number of workers in the factory.

(a) 40 (b) 25
(c) 35 (d) None of these

14. A batsman makes a score of 87 runs in the 17th inning and thus increases his average by 3. Find his average after 17th innings.

(a) 33 (b) 36 (c) 39 (d) 42

15. Average temperature on Sunday, Monday and Tuesday was 37° and that on Monday, Tuesday and Wednesday was 39°. What was the temperature of Sunday, if on Wednesday it was 42°?

(a) 38° (b) 36° (c) 35° (d) 41°

16. The average of 13 numbers is 40. If the average of first 7 numbers be 42 and that of last 7 numbers be 35, find the 7th number.

(a) 19 (b) 17 (c) 21 (d) 23

17. The average of A and B is 20, average of B and C is 19 and average of C and A is 21. Find the value of A.

(a) 22 (b) 20 (c) 18 (d) 24

18. The average of five consecutive numbers is 48. Find the largest number.

(a) 46 (b) 44 (c) 48 (d) 50

19. Find the average of first 10 multiples of 4.

(a) 40 (b) 20 (c) 22 (d) 18

20. Find the average of first ten prime numbers.

(a) 13 (b) 11 (c) 11.5 (d) 12.9

21. The average of 12 numbers is 15. If each number is increased by 1, find the new average.

(a) 14 (b) 15 (c) 16 (d) 17

22. The average of 24 numbers is 73. If each number is decreased by 4, what will be the new average?

(a) 77 (b) 73
(c) 69 (d) None of these

Answers

1 *(a)*	2 *(b)*	3 *(c)*	4 *(d)*	5 *(d)*	6 *(a)*	7 *(d)*	8 *(d)*	9 *(d)*	10 *(b)*
11 *(c)*	12 *(d)*	13 *(d)*	14 *(c)*	15 *(b)*	16 *(a)*	17 *(a)*	18 *(d)*	19 *(c)*	20 *(d)*
21 *(c)*	22 *(c)*								

Solutions

1. (a) Required average

$$= \frac{\text{Sum of numbers}}{\text{Number of numbers}}$$

$$= \frac{75 + 64 + 70 + 66 + 85 + 48}{6}$$

$$= \frac{408}{6} = 68$$

2. (b) Average of first 50 natural numbers

$$= \frac{50 + 1}{2}$$

$$= \frac{51}{2} = 25.5$$

3. (c) Required average

$$= \frac{1^2 + 2^2 + 3^2 + \ldots\ldots + 10^2}{10}$$

$$= \frac{10 \times (10 + 1)(2 \times 10 + 1)}{10 \times 6}$$

$$\left[\because \Sigma n^2 = \frac{n(n + 1)(2n + 1)}{6}\right]$$

$$= \frac{11 \times 21}{6} = 38.5$$

4. (d) $\because 12x + 12y = 108$

$\therefore \quad 12(x + y) = 108$

$\Rightarrow \quad x + y = \frac{108}{12} = 9$

$\therefore$ Average of x and y

$$= \frac{x + y}{2} = \frac{9}{2} = 4.5$$

5. (d) Let the sixth number be x.

Then, according to the question,

$$\frac{54 + 64 + 75 + 67 + 45 + x}{6} = 66$$

$\Rightarrow 305 + x = 396 \Rightarrow x = 91$

6. (a) Let the boy spent be ₹x on fourth day.

Then, according to the question,

$$\frac{110 + 95 + 25 + x}{4} = 63$$

$\Rightarrow \quad 230 + x = 252 \Rightarrow x =$ ₹ 22

7. (d) Let the second number be x.

Then, first number $= \frac{x}{2}$

and third number $= 2x$

According to the question,

$$\frac{\frac{x}{2} + x + 2x}{3} = 28$$

$\Rightarrow \quad \frac{x}{2} + 3x = 84 \Rightarrow \frac{7}{2}x = 84$

$\Rightarrow \quad x = 24$

Thus, third number

$= 2x = 2 \times 24 = 48$

8. (d) $\because$ Average of five numbers $= 27$

$\therefore$ Sum of five numbers

$= 5 \times 27 = 135$

After removing a number,

Average of four numbers $= 25$

$\therefore$ Sum of four numbers

$= 4 \times 25 = 100$

Thus, value of removed number

$= 135 - 100 = 35$

9. (d) Average height of five students

$$= \frac{30 + 40 + 50 + 60 + 70}{5}$$

$$= \frac{250}{5} = 50$$

10. (b) According to the question,

Total cost of 10 pens

$= 10 \times 200 =$ ₹ 2000

Total cost of 10 pencils

$= 10 \times 100 =$ ₹1000

$\therefore$ Average cost of all pens and pencils

$$= \frac{2000 + 1000}{10 + 10}$$

$$= \frac{3000}{20} = ₹\ 150$$

11. (c) Let the second number be $6x$.

Then, first number $= 3x$

and third number $= 2x$

According to the question,

$$\frac{6x + 3x + 2x}{3} = 44$$

$\Rightarrow \quad \frac{11x}{3} = 44 \Rightarrow x = 12$

Thus, the smallest number

$= 2x = 2 \times 12 = 24$

12. (d) According to the question,

Total age of 39 students

$= 39 \times 15 = 585$ yr

When the teacher is also included, then average age of 40 people (39 students + 1 teacher) $= 40 \times \left(15 + \frac{1}{4}\right)$

$= 610$ yr

Therefore, age of teacher

$= 610 - 585 = 25$ yr

13. (d) Let there are x non-technicians in the factory.

Then, according to the question,

$(15 \times 12000 + x \times 3750)$

$= (15 + x) \times 6000$

$\Rightarrow \quad 180000 + 3750x$

$= 90000 + 6000x$

$\Rightarrow \quad 2250x = 90000 \Rightarrow x = 40$

Thus, total number of workers in the factory is

$40 + 15$, i.e. 55

14. (c) Let average score of batsman after 16th innings $= x$

Then, $16 \times x + 87 = (x + 3) \times 17$

$\Rightarrow 16x + 87 = 17x + 51$

$\Rightarrow x = 36$

Thus, average after 17th innings

$= 36 + 3 = 39$

15. (b) Total temperature on Sunday, Monday and Tuesday

$= 3 \times 37^\circ = 111^\circ$

Total temperature on Monday, Tuesday and Wednesday

$= 3 \times 39^\circ = 117^\circ$

Temperature on Wednesday

$= 42^\circ$

$\therefore$ Temperature on Monday, Tuesday $= 117^\circ - 42^\circ = 75^\circ$

$\therefore$ Temperature on Sunday

$= 111^\circ - 75^\circ = 36^\circ$

16. (a) Seventh number = (Sum of first 7 numbers + Sum of last 7 numbers) – (Sum of 13 numbers)

$= (7 \times 42 + 7 \times 35) - (13 \times 40)$

$= (294 + 245) - 520$

$= 539 - 520 = 19$

17. (a) According to the question,

$A + B = 20 \times 2 = 40$ ...(i)

$B + C = 19 \times 2 = 38$ ...(ii)

$C + A = 21 \times 2 = 42$ ...(iii)

Adding all the three equations,

$2(A + B + C)$

$= 40 + 38 + 42 = 120$

$\Rightarrow A + B + C = 60$ ...(iv)

On subtracting Eq. (ii) from Eq. (iv), we get

$A = (A + B + C) = -(B + C)$

$= 60 - 38 = 22$

18. (d) Let the five consecutive numbers are

$x, (x + 1), (x + 2), (x + 3)$ and $(x + 4)$, respectively.

Then, according to the question,

$$\frac{x + (x+1) + (x+2) + (x+3) + (x+4)}{5} = 48$$

$\Rightarrow 5x + 10 = 240$

$\Rightarrow 5x = 230 \Rightarrow x = 46$

Thus, the largest number

$= x + 4 = 46 + 4 = 50$

19. (c) Average of first ten multiples of 4.

$$= \frac{4 + 8 + 12 + 16 + 20 + 24 + 28 + 32 + 36 + 40}{10}$$

$$= \frac{4(1 + 2 + 3 + \ldots + 10)}{10}$$

$$= \frac{4 \times 10 \times 11}{10 \times 2} = 22$$

$$\left[\because \Sigma n = \frac{n(n+1)}{2}\right]$$

20. (d) Average of first ten prime numbers

$$= \frac{2 + 3 + 5 + 7 + 11 + 13 + 17 + 19 + 23 + 29}{10}$$

$$= \frac{129}{10} = 12.9$$

21. (c) By increasing each number by 1, the average will also be increased by 1.

Thus, new average

$= 15 + 1$

$= 16$

22. (c) If each number is decreased by 4, the average will also be decreased by 4.

Thus, new average

$= 73 - 4$

$= 69$

Chapter 08 Percentage

Per cent

The meaning of term per cent is per hundred or hundredth part.

"Per cent is a fraction whose denominator is 100 and numerator of the fraction is called the rate per cent". Per cent is denoted by the symbol '%'.

e.g., Meaning of 45% is $\frac{45}{100}$ i.e., 45 parts out of 100 parts.

Conversion of Fraction into Percentage

To convert a fraction into percentage, first multiply it by 100 and put the percentage (%) sign.

EXAMPLE 1 Express $2\frac{1}{4}$ in per cent.

(a) 225% (b) 125%

(c) 200% (d) 250%

Sol. (a) Required percentage

$$= \left(2\frac{1}{4} \times 100\right)\%$$

$$= \left(\frac{9}{4} \times 100\right)\%$$

$= 225\%$

Conversion of Percentage into Fraction

To convert the given percentage into fraction, remove the sign % and divide the quantity by 100.

EXAMPLE 2 Express 84% in fraction.

(a) $\frac{15}{17}$ (b) $\frac{21}{25}$

(c) $\frac{39}{40}$ (d) $\frac{41}{45}$

Sol. (b) $84\% = \frac{84}{100} = \frac{21}{25}$

To Find Per cent If we are given total amount and percentage amount, then

$$\text{Per cent} = \frac{\text{Percentage amount}}{\text{Total amount}} \times 100$$

EXAMPLE 3 60 km is what per cent of 240 km?

(a) 25% (b) 30%

(c) 20% (d) 35%

Sol. (a) According to the formula,

Required percentage

$$= \frac{\text{First quantity}}{\text{Second quantity}} \times 100\%$$

$$= \frac{60}{240} \times 100\% = 25\%$$

Important Formulae

- If the price is increased by R% on the same expenses the deduction consumption, then Decreasing in the consumption
$$= \frac{R}{100 + R} \times 100\%$$
- If the price is reduced by x% on the same expenses the increase in consumption, then
Increasing in the consumption $= \frac{R}{100 - R} \times 100\%$.

EXAMPLE 4 A reduction of 25% in the price of wheat enables a purchaser to obtain for 5 kilo more for ₹ 150. What was the price per kilo before reduction?

(a) ₹ 20 (b) ₹ 10 (c) ₹ 28 (d) ₹ 18

Sol. (b) Let price per kilo before reduction is x.

Price after reduction

$$= x \times \frac{(100 - 25)}{100} = x \times \frac{75}{100} = \frac{3x}{4}$$

According to the question,

$$\frac{150}{3x/4} - \frac{150}{x} = 5 \Rightarrow \frac{150 \times 4}{3x} - \frac{150}{x} = 5$$

$$\Rightarrow \frac{150}{x}\left[\frac{4}{3} - 1\right] = 5 \Rightarrow \frac{150}{x} \times \frac{1}{3} = 5$$

$$\Rightarrow x = \frac{150}{3 \times 5} = ₹10$$

Exam Pattern Questions

1 If 20% of $x = 90$, find x.
(a) 350 (b) 450 (c) 250 (d) 550

2 What is 5% of 50% of 500?
(a) 12.5 (b) 25 (c) 1.25 (d) 6.25

3 50 kg is what per cent of 250 kg?
(a) 26% (b) 15%
(c) 20% (d) 18%

4 30% of 160 = x% of 960, then x is
(a) 15 (b) 10 (c) 6 (d) 5

5 What is 32% of 3/8 th of 5000?
(a) 606 (b) 610 (c) 580 (d) 600

6 In 600 students of a school there are 150 students are girls. Then, find the percentage of girls.
(a) 30% (b) 40% (c) 25% (d) 20%

7 The population of a town is 86720. Out of these 55% are men. Then, women are
(a) 40525 (b) 38930 (c) 39925 (d) 39024

8 In an election a candidate gets 45% votes and defeated 295 votes, then the total poll votes are
(a) 3050 (b) 2995 (c) 2950 (d) 3025

9 In an examination 560 boys and 440 girls appeared. If 65% of boys and 85% of girls passed the examination, then the percentage of failed candidates is
(a) 26.2% (b) 25.7% (c) 32.8% (d) 27.5%

10 My income is ₹1200 per month. If I save 20% of it every month, how much I shall save in a year?
(a) ₹ 240 (b) ₹ 2880 (c) ₹ 1440 (d) ₹ 120

11 In a company, there are 724 employees. 25% employees left the job. Find the number of rest of employees.
(a) 543 (b) 550 (c) 578 (d) 565

12 Ram's income is 25% more than Madhu's income. How much less percentage is Madhu's income than Ram's?
(a) 20% (b) 10%
(c) 50% (d) 15%

13 60% students failed in an examination. If 400 students passed, then find the total number of students is
(a) 500 (b) 1000
(c) 750 (d) 650

14 A fruit seller had some apples. He sells 40% apples and still has 420 apples. Originally, he had
(a) 588 apples (b) 600 apples
(c) 672 apples (d) 700 apples

15 The monthly income of a person is ₹ 5000. If his income is increased by 30%, then what is his monthly income now?
(a) ₹ 7000 (b) ₹ 5500 (c) ₹ 4500 (d) ₹ 6500

16 Out of total population of 5000 people in a village the men increase 10% and women by 15%. Thus, the total population became 5600 in a year. How many men were there in the village?
(a) 2000 (b) 3000 (c) 4000 (d) 2500

17 A student gets 25% marks and failed by 50 marks. Another student gets 42% marks and his marks are 52 more than pass marks. Find the maximum number of marks.
(a) 600 (b) 400 (c) 500 (d) 800

18 If the price of the cooking gas increased by 15%, by how many per cent should a family reduce its consumption so as not to exceed its budget on cooking gas?
(a) 14% (b) 13% (c) 17% (d) $13\frac{1}{23}\%$

19 In an examination, 80% of the students passed in English, 85% in Mathematics and 75% in both English and Mathematics. If 40 students failed in both the subject. Find the total number of students.
(a) 400 (b) 450 (c) 500 (d) 600

Answers

1 *(b)*	2 *(a)*	3 *(c)*	4 *(d)*	5 *(d)*	6 *(c)*	7 *(d)*	8 *(c)*	9 *(a)*	10 *(b)*
11 *(a)*	12 *(a)*	13 *(b)*	14 *(d)*	15 *(d)*	16 *(b)*	17 *(a)*	18 *(d)*	19 *(a)*	

Solutions

1 (b) 20% of $x = 90$

$\Rightarrow \quad x \times \frac{20}{100} = 90$

$\Rightarrow \quad x = 90 \times 5 = 450$

2 (a) 5% of 50% of 500

$= \frac{5}{100} \times \frac{50}{100} \times 500 = 12.5$

3 (c) Required percentage

$= \frac{50}{250} \times 100\% = 20\%$

4 (d) 30% of 160 = x % of 960

$\Rightarrow \frac{30}{100} \times 160 = \frac{x}{100} \times 960$

$\Rightarrow x = \frac{30 \times 160}{960} = 5$

5 (d) 32% of $\frac{3}{8}$ of 5000

$= \frac{32}{100} \times \frac{3}{8} \times 5000$

$= 4 \times 3 \times 50 = 600$

6 (c) Percentage of girls

$= \frac{\text{Number of girls}}{\text{Total number of students}} \times 100\%$

$= \frac{150}{600} \times 100 = 25\%$

7 (d) Percentage of men = 55%

$\therefore$ Percentage of women

$= (100 - 55)\% = 45\%$

$\therefore$ Number of women = Total population $\times \frac{45}{100}$

$= 86720 \times \frac{45}{100} = 39024.$

8 (c) Votes gets defeater candidate

$= 45\%$

$\therefore$ Votes winner candidate

$= (100 - 45)\% = 55\%$

Let total votes in poll = x

$\therefore$ According to the question,

$\frac{55x}{100} - \frac{45x}{100} = 295$

$\Rightarrow \quad \frac{10x}{100} = 295$

$\Rightarrow x = 295 \times 10 = 2950$

9 (a) Passed boys = 65%, and passed girls = 85%

$\therefore$ Failed boys = (100 – 65)%

= 35% and failed girls

= (100 – 85)% = 15%

$\therefore$ Total failed students

$= 560 \times \frac{35}{100} + 440 \times \frac{15}{100}$

$= 196 + 66 = 262$

Percentage of failed candidates

$= \frac{262}{560 + 440} \times 100$

$= \frac{262}{1000} \times 100 = 26.2\%$

10 (b) Saving in a month

$= \frac{1200 \times 20}{100} = ₹\ 240$

Saving in a year

$= 240 \times 12 = ₹\ 2880$

11 (a) Number of employees leaving job = 25% of 724 = $\frac{1}{4} \times 724 = 181$

$\therefore$ Number of rest of the employees = 724 − 181 = 543

12 (a) If Ram's income is 25 % more than Madhu's Income is less

$= \frac{R \times 100}{R + 100} = \frac{25 \times 100}{100 + 25} = 20\%$

13 (b) If failed students are 60%, then passed students are = 40%

Let total number of students is x.

According to the question,

40% of x = 400

$\Rightarrow \frac{40}{100} \times x = 400$

$\Rightarrow \quad x = \frac{400 \times 100}{40} = 1000$

14 (d) After selling 40% apples, remaining apples = 60%

Let total number of apples is x.

According to the question,

60% of $x = 420 \Rightarrow \frac{60}{100} \times x = 420$

$\Rightarrow \quad x = \frac{420 \times 100}{60} = 700$

15 (d) Here, x = ₹ 5000 and y = 30%

According to the formula,

$\therefore$ Required new income

$= \frac{100 + y}{100} \times x$

$= \frac{100 + 30}{100} \times 5000$

$= \frac{130}{100} \times 5000 = ₹\ 6500$

16 (b) Let men = x

women = 5000 − x

$\frac{x \times 110}{100} + \frac{(5000 - x) \times 115}{100} = 5600$

$\Rightarrow 22x + 5000 \times 23 - 23x = 5600 \times 20$

$x = 5000 \times 23 - 5600 \times 20$

$= 1000\,[115 - 112] = 3000$

17 (a) Let maximum number of marks is x.

According to the question,

$x \times \frac{25}{100} + 50 = x \times \frac{42}{100} - 52$

$\Rightarrow \frac{42x}{100} - \frac{25x}{100} = 52 + 50$

$\Rightarrow \frac{17x}{100} = 102$

$\Rightarrow \quad x = \frac{102 \times 100}{17} = 600.$

18 (d) Reduction percentage in consumption

$= \left\{\frac{R}{(100 + R)} \times 100\right\}\%$

$= \frac{15}{115} \times 100 = 13\frac{1}{23}\%$

19

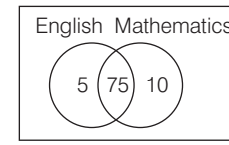

(a) Venn diagram for passed students

By Venn diagram, total passed students = 5 + 75 + 10 = 90%.

$\therefore$ Failed students

= 100 − 90 = 10%.

Let total students is x.

$\therefore x \times \frac{10}{100} = 40$

$\Rightarrow \quad x = \frac{40 \times 100}{10} = 400\%$

Chapter 09 Profit, Loss and Discount

- **Cost Price** (CP) The cost price of an article is the price at which the article is bought.
- **Selling Price** (SP) The selling price of an article is the price at which the article is sold.
- **Marked Price** (MP) The list price of an item is known as its marked price or print price. It is appears on the item's tag.
- **Profit or Gain** If selling price of an article is more than its cost price, there is profit or gain.

$\therefore$ Profit = SP − CP; i.e. (SP > CP)

and Profit percentage

$= \frac{\text{Profit}}{\text{CP}} \times 100 = \frac{\text{SP} - \text{CP}}{\text{CP}} \times 100$

- **Loss** If selling price of an article is less than its cost price (CP), there is loss.

$\therefore$ Loss = CP − SP, i.e. (CP > SP)

and Loss percentage

$= \frac{\text{Loss}}{\text{CP}} \times 100 = \frac{\text{CP} - \text{SP}}{\text{CP}} \times 100$

Profit and loss per cent is always calculated on CP.

EXAMPLE 1 A person buys a cycle for ₹ 450 but because of certain urgency, he sells it for ₹ 350. Find his loss per cent.

(a) $22\frac{2}{9}\%$ (b) $23\frac{3}{5}\%$

(c) $28\frac{1}{2}\%$ (d) $31\frac{1}{9}\%$

Sol. (a) Given, CP = ₹ 450 and SP = ₹ 350

Loss = CP − SP = 450 − 350 = ₹ 100

By formula, $\text{loss\%} = \frac{\text{Loss}}{\text{CP}} \times 100\%$

$= \frac{100}{450} \times 100\% = \frac{200}{9}\%$

$= 22\frac{2}{9}\%$

Some Important Formulae

- (i) $\text{CP} = \frac{\text{SP} \times 100}{(100 + \text{P\%})}$ or $\frac{\text{SP} \times 100}{(100 - \text{L\%})}$

  (P =Profit, L=Loss)

  (ii) $\text{SP} = \frac{\text{CP}\ (100 + \text{P\%})}{100}$ or $\frac{\text{CP}(100 - \text{L\%})}{100}$

- (i) If CP of x articles is equal to SP of y articles where $x > y$.

  Then, profit % $= \frac{x - y}{y} \times 100$

  (ii) If CP of x articles is equal to SP of y articles where $x < y$.

  Then, loss % $= \frac{y - x}{y} \times 100$

- If a person sells two similar articles, one at a gain of a% and another at a loss of a%, then the seller always incurrs a loss which is given by Loss %

  $= \left(\frac{a}{10}\right)^2 \%$

  In this case, SP is immaterial.

EXAMPLE 2 Find the SP, when CP is ₹ 80 and gain is 20%.

(a) ₹ 95 (b) ₹ 96 (c) ₹ 100 (d) ₹ 120

Sol. (b) Given, CP = ₹ 80 and gain = 20%

$\text{SP} = \left(\frac{100 + \text{Gain\%}}{100}\right) \times \text{CP}$

$\text{SP} = \left(\frac{100 + 20}{100}\right) \times 80 = \frac{120}{100} \times 80 = ₹\ 96$

EXAMPLE 3 If the cost price of 9 pens is equal to the selling price of 11 pens, then what is gain or loss percentage?

(a) 19% (b) $17\frac{8}{3}\%$ (c) $18\frac{2}{11}\%$ (d) $19\frac{2}{3}\%$

Sol. (c) CP of 9 pens (x) = SP of 11 pens (y)

Clearly, $x < y$

Then, loss per cent $= \frac{11 - 9}{11} \times 100$

$= \frac{2}{11} \times 100 = 18\frac{2}{11}\%$

EXAMPLE 4 A man sold two radios for ₹ 2000 each. On one he gains 16% and on the other he losses 16%. Find his gain or loss per cent in the whole transaction.

(a) 2.56% (b) 7.5% (c) 2.50% (d) 3%

Sol. (a) Here, $a = 16\%$

According to the formula,

Loss % $= \left(\frac{a}{10}\right)^2 \% = \left(\frac{16}{10}\right)^2 \% = \frac{256}{100}\% = 2.56\%$

Discount

Discount is defined as the amount of rebate given on a fixed price (called as marked price) of an article. It is given by merchants/ shopkeepers to increase their sales by attracting customers.

∴ Discount = Marked Price − Selling Price

and Discount

$\% = \frac{\text{Marked price} - \text{Selling price}}{\text{Marked price}} \times 100$

EXAMPLE 5 An item is sold for ₹ 680 by allowing a discount of 15% on its marked price. The marked price of item is

(a) ₹ 700 (b) ₹ 800

(c) ₹ 900 (d) ₹ 1000

Sol. (b) Selling price of an item = ₹ 680

and rate of discount, $r = 15\%$

Let marked price is x.

∴ SP = MP − Discount

$\Rightarrow \quad 680 = x - x \times \frac{15}{100} \Rightarrow \frac{85x}{100} = 680$

$\Rightarrow \quad x = \frac{680 \times 100}{85} = ₹\ 800$

Successive Discount

When two or more discount to given continuous any item. If r_1, r_2, r_3 … are successive discounts then, Equivalent single discount

$$= 100 - 100 \times \frac{(100 - r_1)}{100} \times \frac{100 - r_2}{100} \times \ldots$$

If only two discount r_1, r_2 then,

Equivalent single discount

$$= r_1 + r_2 - \frac{r_1 r_2}{100}$$

EXAMPLE 6 A shopkeeper on the eve of Diwali allowed a series of discount on television sets. Find the selling price of a television set, if the marked price of television is ₹ 1000 and successive discounts are 10% and 20%.

(a) ₹ 800 (b) ₹ 850 (c) ₹ 720 (d) ₹ 830

Sol. (c) Single discount

$$= 10 + 20 - \frac{10 \times 20}{100} = 30 - 2 = 28\%$$

$$\therefore \text{SP} = \text{MP} \times \frac{100 - \text{discount}\,\%}{100} = 1000 \times \frac{100 - 28}{100}$$

$$= 1000 \times \frac{72}{100} = ₹\ 720$$

Exam Pattern Questions

1. A person buys a book for ₹ 200 and sells it for ₹ 225. What will be his gain percent?
(a) 13% (b) 14% (c) 18.4% (d) 12.5%

2. Anand buys an old scooter for ₹ 4700 and spends ₹ 800 on its repairs. If he sells the scooter for ₹ 5800, his gain per cent is
(a) $4\frac{4}{7}\%$ (b) $5\frac{5}{11}\%$ (c) 10% (d) 12%

3. If the cost price is 95% of the selling price, what is the profit per cent?
(a) 4 (b) 4.75 (c) 5 (d) 5.26

4. A gold bracelet is sold for ₹ 14500 at a loss of 20%. What is the cost price of the gold bracelet?
(a) ₹ 18125 (b) ₹ 17400 (c) ₹ 15225 (d) ₹ 16800

5. By selling a cycle for ₹ 2345, a student loses 19%. His cost price is nearly
(a) ₹ 4000 (b) ₹ 5000
(c) ₹ 3000 (d) ₹ 3500

6. If the selling price of a commodity is ₹ 440 with a profit of 10%. The cost price of the commodity is
(a) ₹ 400 (b) ₹ 405
(c) ₹ 410 (d) ₹ 415

7. By selling an article for ₹ 720, a man loses 10%. At what price should he sell it to gain 5%?
(a) ₹ 840 (b) ₹ 890
(c) ₹ 1000 (d) ₹ 995

8. If selling price is doubled, the profit triples. Find the profit per cent.
(a) $66\frac{2}{3}\%$ (b) 100% (c) $105\frac{1}{2}\%$ (d) 120%

9. Sam purchased 20 dozens of toys at the rate of ₹ 375 per dozen. He sold each one of them at the rate of ₹ 33. What was his percentage profit?
(a) 3.5 (b) 4.5 (c) 5.6 (d) 6.5

10. By selling a watch for ₹ 480, a man gains 25%. How much per cent would he gain by selling it for ₹ 432?
(a) 15% (b) $6\frac{1}{4}\%$ (c) $12\frac{1}{2}\%$ (d) 25%

11. A vendor bought toffees at 6 for a rupee. How many for a rupee must he sell to gain 20%?
(a) 3 (b) 4 (c) 5 (d) 6

12. A person buys some pencils at 5 for a rupee and sells them at 3 for a rupee. His gain per cent will be
(a) $66\frac{2}{3}\%$ (b) $76\frac{2}{3}\%$ (c) $56\frac{2}{3}\%$ (d) $46\frac{2}{3}\%$

13. The cost price of 20 articles is the same as the selling price of x articles. If the profit is 25%, then the value of
(a) 15 (b) 16 (c) 10 (d) 25

14. If the cost price of 20 articles is equal to the selling price of 15 articles, find the profit per cent.
(a) $33\frac{1}{2}\%$ (b) $33\frac{1}{3}\%$ (c) $33\frac{1}{5}\%$ (d) $33\frac{1}{7}\%$

15. A furniture seller sells two tables at ₹ 1500 each. He earned a profit of 20% on one table and suffered a loss of 20% on the another table. Net profit or loss in this deal is
(a) 4% loss (b) 4% profit
(c) Neither profit nor loss (d) 10% loss

16. On selling 17 balls at ₹ 720, there is a loss equal to the cost price of 5 balls. The cost price of a ball is
(a) ₹ 45 (b) ₹ 50
(c) ₹ 55 (d) ₹ 60

17. A man sold two horses for ₹ 29700 each. On one he loss 10% while he gained 10% on the other. The transaction gives
(a) profit (b) neither profit
(c) loss (d) insufficient data

18. A farmer bought a cow for a certain sum and sold it at a loss of 15% at cost price. If he had received 90 more, he would have gained $7\frac{1}{2}\%$ cost price. How much did the cow cost him?
(a) ₹ 440 (b) ₹ 400
(c) ₹ 1200 (d) ₹ 600

19. Profit by selling a toy for ₹ 450 is ₹ 30 more than the loss by selling in for ₹ 320, find the cost price of the toy.
(a) ₹350 (b) ₹370
(c) ₹400 (d) ₹420

20. On selling an article for ₹ 240/ a trader loses 4%. In order to gain 10%, he must sell that article for
(a) ₹264 (b) ₹273.20
(c) ₹275 (d) ₹280

21. By selling lemon of 20 for ₹ 5, a man losses 40%. How many ₹ 5 must be he sell to gain 20%?
(a) 10 (b) 5
(c) 12 (d) 4

22. A trader mixes 26 kg of rice at ₹20 per kg with 30 kg of rice of other variety at ₹36 per kg and sells the mixture at ₹30 per kg. His profit per cent is
(a) No profit/loss (b) 5%
(c) 8% (d) 10%

23. Sneh gains 10% on selling a pen. If she sells it at double the price, the profit per cent is
(a) 120% (b) 60%
(c) 100% (d) 200%

24. Ajay bought 15 kg of dal at the rate of ₹ 14.50 per kg and 10 kg at the rate of ₹13 per kg. He mixed the both and sold the mixture at the rate of ₹15 per kg. What was his total gain in this transaction?
(a) ₹1.10 (b) ₹11 (c) ₹16.50 (d) ₹27.50

25. One-fourth of the total number of shoes in a shop was on discount sale. What per cent of the shoes were there on normal price?
(a) 25% (b) 50%
(c) 35% (d) 75%

26. If a shirt cost ₹ 64 after a 20% discount, then its original price was
(a) ₹ 76.80 (b) ₹ 80
(c) ₹ 88 (d) ₹ 86.80

27. The difference between a discount of 40% on ₹ 500 and two successive discounts of 36% and 4% on the same amount is
(a) 0 (b) ₹ 2
(c) ₹ 1.93 (d) ₹ 7.20

28. After two successive discount of 35% and 10% a man purchased a sari for ₹ 1170. What was the price of the sari before discounts.
(a) ₹1800 (b) ₹1700
(c) ₹2000 (d) ₹1900

29. A shopkeeper marks his goods at 40% above the cost price and allows a discount of 40% on the marked price. His loss or gain is
(a) no loss no gain (b) 16% loss
(c) 16% gain (d) 20% gain

30. A wholesaler's list price of a fan is ₹1250 and is available to a retailer at a discount of 20%. For how much should the retailer sell it, to earn a profit of 15%?
(a) ₹1050 (b) ₹1205
(c) ₹1150 (d) ₹1000

Answers

1. (d)	2. (b)	3. (d)	4. (a)	5. (c)	6. (a)	7. (a)	8. (b)	9. (c)	10. (c)
11. (c)	12. (a)	13. (b)	14. (b)	15. (a)	16. (d)	17. (c)	18. (b)	19. (b)	20. (c)
21. (a)	22. (b)	23. (a)	24. (d)	25. (d)	26. (b)	27. (d)	28. (c)	29. (b)	30. (c)

Solutions

1. (d) Given that CP = ₹ 200

SP = ₹ 225

Profit = SP – CP

= ₹ (225 – 200) = ₹ 25

$\therefore$ Gain % $= \frac{\text{Profit}}{\text{CP}} \times 100\%$

$= \frac{25}{200} \times 100\% = 12.5\%$

2. (b) Anand's investment

= 4700 + 800 = 5500

SP = 5800

$\therefore$ Gain% $= \frac{300}{5500} \times 100 = 5\frac{5}{11}\%$

3. (d) Let SP = ₹ 100 $\therefore$ CP = ₹ 95

Profit = ₹ 100 – ₹95 = ₹ 5

$\therefore$ Profit % $= \frac{\text{Profit}}{\text{CP}} \times 100\%$

$= \frac{5}{95} \times 100\% = \frac{100}{19}\% = 5.26\%$

4. (a) CP of bracelet

$= \left(\frac{100}{100 - \text{Loss}\%}\right) \times \text{SP}$

$= \frac{100}{80} \times 14500 =$ ₹ 18125

6. (a) Cost price of commodity

$= ₹\left[\frac{440}{100 + 10} \times 100\right] =$ ₹ 400

7. (a) SP = ₹ 720 and loss = 10%

$\therefore \text{CP} = \frac{100}{90} \times 720 =$ ₹ 800

Now, CP = ₹ 800 and

gain = 5%

$\therefore$ SP $= \frac{100 + \text{Profit}\%}{100} \times \text{CP}$

$= \frac{105}{100} \times 800 =$ ₹ 840

9. (c) CP = 375×20=7500

SP = 33×12×20

= 396×20 = ₹7920

Profit = 7920−7500=₹420

Profit % $= \frac{420}{7500} \times 100 = 5.6\%$

11. (c) CP of a toffee = ₹ 1/6

$\therefore$ SP of a toffee

$= \frac{1}{6} \times \frac{120}{100} = ₹\frac{1}{5}$

So, 5 toffees must be sold at ₹1.

12. (a) CP $= \frac{1}{5}$, SP $= \frac{1}{3}$

Gain percentage

$= \frac{\text{SP} - \text{CP}}{\text{CP}} \times 100$

$= \left(\frac{1}{3} - \frac{1}{5}\right) \times \frac{100}{1/5} = \frac{2}{3} \times 100$

$= 66\frac{2}{3}\%$

15. (a) Required loss

$= \left(\frac{a}{10}\right)^2\% = \left(\frac{20}{10}\right)^2\% = 4\%$

Thus, seller gets 4% loss in the deal.

16. (d) After selling 17 balls, loss equal to cost of 5 ball.

Let the cost price of one ball be x.

and loss = CP – SP

SP = ₹ 720 (given)

$5x = 17x - 720$

$\Rightarrow \quad 720 = 17x - 5x$

$\Rightarrow \quad 12x \Rightarrow 720$

$\Rightarrow \quad x =$ ₹ 60

19. (b) CP

$= \frac{\text{Ist SP} + \text{IInd SP} \pm \text{dif. of profit and loss}}{2}$

$= \frac{450 + 320 - 30}{2} = \frac{740}{2} =$ ₹370

20. (c) Selling price = ₹ 240

Loss = 4%

Cost price $= 240 \times \frac{100}{96} =$ ₹ 250

Profit = 10%

Selling price $= \frac{250 \times 110}{100}$

= ₹ 275

22. (b) CP = 26 × 20 + 30 × 36

= 520 + 1080

= ₹ 1600

SP = 56 × 30 = ₹ 1680

Profit = 1680 – 1600 = ₹ 80

$\therefore$ Profit % $= \frac{80}{1600} \times 100 = 5\%$

24. (d) Total CP

= 14.50 × 15 + 13 × 10

= ₹ 347.5

Total SP = 15 × (15 + 10)

= 15 × 25 = 375

Profit = 375 – 347.5 = ₹ 27.5

25. (d) Normal price %

$= \frac{3}{4} \times 100\% = 75\%$

26. (b) Let the original cost of shirt be ₹ x.

$\therefore \quad x - x \times \frac{20}{100} = 64$

$\Rightarrow \quad \frac{x}{5} = 16 \Rightarrow x =$ ₹ 80

27. (d) SP at 40% discount = 60% of ₹500 = ₹300

SP after two successive discount of 36% and 4%

= 96% of (64% of 500)

$= \frac{96}{100} \times \frac{64}{100} \times 500 =$ ₹307.20

$\therefore$ Required difference = ₹7.20

28. (c) The price of sari before discounts

$= 1170 \times \frac{100}{65} \times \frac{100}{90}$

= ₹2000

30. (c) SP $= 1250 \times \frac{80}{100} \times \frac{115}{100} =$ ₹1150

Chapter 10 Simple and Compound Interest

Simple Interest

When the interest is calculated uniformly on the amount throughout the loan period, then that is simple interest.

$$\text{SI} = \frac{PTR}{100}$$

where SI $\rightarrow$ Simple Interest

$T \rightarrow$ Time

$P \rightarrow$ Principal on which interest is calculated

$R \rightarrow$ Rate

Amount $(A) = P + \text{SI}$

EXAMPLE 1 Find simple interest on ₹ 4800 at 8% per annum for 10 months.

(a) ₹ 400 (b) ₹ 420 (c) ₹ 320 (d) ₹ 510

Sol. (c) $P =$ ₹ 4800 , $R = 8\%$ per annum,

$$T = \frac{10}{12} \text{ yr} = \frac{5}{6} \text{ yr}$$

$$\therefore \quad \text{SI} = \frac{P \times R \times T}{100} = \frac{4800 \times 8 \times 5}{6 \times 100} = ₹\ 320$$

EXAMPLE 2 A sum doubles in 20 yr at simple interest. How much is the rate?

(a) 5% per annum (b) 8% per annum

(c) 5.5% per annum (d) 8.5% per annum

Sol. (a) Let sum $= P$

Then, amount $= 2P$, $\text{SI} = 2P - P = P$

$$\therefore \quad R = \frac{\text{SI} \times 100}{P \times T} = \frac{P \times 100}{P \times 20}$$

$R = 5\%$ per annum

Compound Interest

When the interest calculated on a sum of money which includes principal and interest calculated for previous year, then that is compound interest.

Let principal = ₹ P, Rate $= R\%$ per annum,

Time $= n$ yr, then Amount $(A) = P\left(1 + \frac{R}{100}\right)^n$

$\text{CI} = A - P$

EXAMPLE 3 The population of a city increases at the rate of 15% per annum. If its population was 4000 at the end of year 2012, what will be its population at the end of year 2014?

(a) 5530 (b) 4680 (c) 4560 (d) 5290

Sol. (d) Here, $R = 15\%$, $n = 2$, $P = 4000$

According to the formula,

$$\text{Population after } n \text{ yr} = P\left(1 + \frac{R}{100}\right)^n$$

$$\therefore \text{ Population after 2 yr} = 4000\left(1 + \frac{15}{100}\right)^2$$

$$= 4000 \times \frac{23}{20} \times \frac{23}{20} = 10 \times 529$$

$$= 5290$$

EXAMPLE 4 In what time will ₹ 1000 become ₹ 1331 at 10% per annum compounded annually?

(a) 4 yr (b) 3 yr

(c) 6 yr (d) 8 yr

Sol. (b) Principal = ₹ 1000, Amount = ₹ 1331

Rate = 10% per annum

Let the time be n yr.

$$\text{Then, } \left[1000 \times \left(1 + \frac{10}{100}\right)^n\right] = 1331$$

$$\Rightarrow \quad \left(\frac{11}{10}\right)^n = \frac{1331}{1000} = \left(\frac{11}{10}\right)^3$$

$$\Rightarrow \quad n = 3 \text{ yr}$$

Important Formulae

- When interest is compounded annually and rate of interest be R_1% during 1st year and R_2% during 2nd year and R_3% during 3rd year, then,

$$\text{Amount} = P\left(1+\frac{R_1}{100}\right)\left(1+\frac{R_2}{100}\right)\left(1+\frac{R_3}{100}\right)$$

- When interest is compounded half-yearly then,

$$\text{Amount} = P\times\left(1+\frac{R}{2\times 100}\right)^{2n}$$

- When interest is compounded quarterly, then

$$\text{Amount} = P\times\left(1+\frac{R}{4\times 100}\right)^{4n}$$

EXAMPLE 5 What sum of money at compound interest will amount to ₹ 4499.04 in 3 yr, if the rate of interest is 3% for the 1st yr, 4% for the 2nd yr and 5% for the 3rd yr?

(a) ₹ 3000 (b) ₹ 2198 (c) ₹ 4000 (d) ₹ 3300

Sol. (c) Given that, A = ₹ 4499.04, R_1 = 3%, R_2 = 4%, R_3 = 5% and P = ?

Now, according to the formula,

$$\text{Amount} = P\left(1+\frac{R_1}{100}\right)\left(1+\frac{R_2}{100}\right)\left(1+\frac{R_3}{100}\right)$$

$$\Rightarrow 4499.04 = P\left(1+\frac{3}{100}\right)\left(1+\frac{4}{100}\right)\left(1+\frac{5}{100}\right)$$

$$\Rightarrow 4499.04 = P(1.03)(1.04)(1.05)$$

$$\therefore \quad P = \frac{4499.04}{1.03\times 1.04\times 1.05} = \frac{4499.04}{1.12476} = ₹\ 4000$$

EXAMPLE 6 Find the compound interest on ₹ 10000 in 2 yr at 4% per annum the interest being compounded half-yearly.

(a) ₹ 836 (b) ₹ 824.32 (c) ₹ 324 (d) ₹ 868

Sol. (b) Principal = ₹ 10000,

Rate = 2% per half-year

Time = 2 yr = 4 half-year

$$\therefore \text{ Amount} = \left[10000\times\left(1+\frac{2}{100}\right)^4\right]$$

$$= 10000\times\frac{51}{50}\times\frac{51}{50}\times\frac{51}{50}\times\frac{51}{50} = ₹\ 10824.32$$

$$\therefore \quad \text{CI} = ₹\ 10824.32 - 10000 = ₹\ 824.32$$

EXAMPLE 7 Find the compound interest on ₹ 8000 at 20% per annum for 9 months, compounded quarterly.

(a) ₹ 1300 (b) ₹ 1261 (c) ₹ 1330 (d) ₹ 1260

Sol. (b) Given that, P = ₹ 8000, n = 9 months = 3/4 yr and R = 20% per annum

According to the formula,

$$\text{Amount} = P\left(1+\frac{R}{4\times 100}\right)^{4n}$$

$$= 8000\left(1+\frac{20}{400}\right)^{3/4\times 4}$$

$$= 8000\left(1+\frac{5}{100}\right)^{3}$$

$$= 8000\times\frac{21}{20}\times\frac{21}{20}\times\frac{21}{20} = ₹\ 9261$$

$$\therefore \quad \text{CI} = 9261 - 8000 = ₹\ 1261$$

Exam Pattern Questions

1. Find the simple interest due after 120 days for ₹ 4800 at 10%.
(a) ₹157.80 (b) ₹157 (c) ₹156.01 (d) ₹124.93

2. Find the rate of interest at which ₹ 100 becomes ₹ 200 in 10 yr.
(a) 10% (b) 15% (c) 8% (d) 17%

3. Rina borrows a loan of ₹ 1200 at simple interest and the number of years is equal to the rate per cent per annum and she give ₹ 432 as interest. Find the rate of interest.
(a) 3.6% (b) 6%
(c) 18% (d) Cannot be determined

4. A man took loan from a bank at the rate of 12% per annum simple interest. After 3yr he had to pay ₹5400 interest only for the period. The principal amount borrowed by him was
(a) ₹ 2000 (b) ₹ 10000 (c) ₹ 15000 (d) ₹ 20000

5. A sum of money at simple interest amount to ₹ 815 in 3 yr and to ₹ 854 in 4 yr. The sum is
(a) ₹ 650 (b) ₹ 690 (c) ₹ 698 (d) ₹ 700

6. The rate of interest is 6% per annum in a bank. If an interest of ₹ 1350 is to be earned in 5yr, then the amount of money deposited is
(a) ₹ 13500 (b) ₹ 4500
(c) ₹ 5400 (d) ₹ 4800

7. Sudha borrowed ₹ 400 from her friend at the rate of 12% per annum for $2\frac{1}{2}$ yr. The interest and the amount paid by her were
(a) ₹ 140, ₹ 540 (b) ₹ 130, ₹ 530
(c) ₹ 125, ₹ 525 (d) ₹ 120, ₹ 520

8. *A* borrowed ₹ 5000 from *B* at simple interest. After 4 yr, *B* received ₹ 1000 more than the amount given to *B* on loan. The rate of interest was
(a) 5% (b) 25% (c) 20% (d) 4%

9. In what time does a sum of money becomes four times at the simple interest rate of 10% per annum?
(a) 30 yr (b) 25 yr (c) 35 yr (d) 40 yr

10. Find the simple interest on ₹ 1600 at 6% per annum for 146 days.
(a) ₹ 42.50 (b) ₹ 30.60 (c) ₹ 38.40 (d) ₹ 40

11. Arun invests ₹ 10250 at 4% per annum simple interest to obtain a total amount of ₹ 12710. For how many years did he invest the sum?
(a) 6 (b) 8 (c) 5 (d) 4

12. A certain sum is invested at simple interest. If it triples in 10 yr, what is the rate of interest?
(a) 18% per annum (b) 20% per annum
(c) 22% per annum (d) 25% per annum

13. A certain sum of money at simple interest amounts to ₹ 4320 in $2\frac{1}{2}$ yr and to ₹ 4752 in 4 yr. The rate of interest per annum is
(a) 8% (b) $8\frac{1}{2}$% (c) $7\frac{1}{2}$% (d) 9%

14. *A* lent be ₹ 5000 to *B* for 2 yr and ₹ 3000 to *C* for 4 yr on simple interest at the same rate of interest and received ₹ 2200 in all from both as interest. The rate of interest per annum is
(a) 8% (b) 9% (c) 10% (d) 12%

15. The simple interest on ₹ 7380 from 11 May, 1987 to 11 September, 1987 at 5% per annum.
(a) ₹ 123 (b) ₹ 103 (c) ₹ 200 (d) ₹ 223

16. A man borrows ₹ 50000 at 4% compound interest per annum. Then, the total amount of money he has to pay after 2 yr is
(a) ₹ 54080 (b) ₹ 50480
(c) ₹ 54000 (d) ₹ 54800

17. A sum of money doubles itself at compound interest in 15 yr. In how many years will it become eight times?
(a) 20 yr (b) 40 yr (c) 35 yr (d) 45 yr

18. Richa invested an amount of ₹ 10000 at compound interest rate of 10% per annum. How much will she get after 3 yr?
(a) ₹ 12340 (b) ₹ 13210 (c) ₹ 13320 (d) ₹ 13310

19. The compound interest on a sum at the rate of 5% for 2 yr is ₹ 512.50. The sum is
(a) ₹ 5200 (b) ₹ 4800 (c) ₹ 5000 (d) ₹ 5500

20. At what rate per cent compound interest, will ₹ 400 amount to ₹ 441 in 2 yr?
(a) 4% (b) 5% (c) 6% (d) 3%

21. In how many years will ₹ 2000 amount to ₹ 2420 at 10% per annum compound interest?
(a) 3 (b) $2\frac{1}{2}$ (c) 2 (d) $1\frac{1}{2}$

22. How much will ₹ 25000 amount in 2 yr at compound interest, if the rates for the successive years be 4 and 5% per year?
(a) ₹ 26600 (b) ₹ 27300 (c) ₹ 27100 (d) ₹ 28050

23. A sum of money becomes ₹ 13380 after 3 yr and ₹ 20070 after 6 yr on compound interest. The sum is
(a) ₹ 8800 (b) ₹ 8890 (c) ₹ 8920 (d) ₹ 9040

24. What is the principal amount which earns ₹ 132 as compound interest for the second year at 10% per annum?
(a) ₹ 1000 (b) ₹ 1200 (c) ₹ 1320 (d) ₹ 1188

25. The population of a town increases at the rate of 10% per annum. If its population is 5000 at today. What will be its population after 2 yr.
(a) 5050 (b) 5500 (c) 6050 (d) 6200

26. After what time will them sum of ₹ 4000 becomes ₹ 4640 at 4% per annum simple interest?
(a) 3 yr (b) 4 yr (c) 2 yr (d) 6 yr

27. What will be the amount if a sum of ₹ 2500 is invested for 1 yr at 4% per annum compound interest, interest being compounded half-yearly?
(a) ₹ 2525 (b) ₹ 2601 (c) ₹ 2600 (d) ₹ 2709

28. The compound interest on a certain sum of money for 2 yr at 10% per annum is ₹ 4200. The simple interest on the same sum at the same rate and for the same time will be
(a) ₹ 4000 (b) ₹ 3500
(c) ₹ 3000 (d) ₹ 3750

29. A certain sum of money placed as compound interest amounts to ₹ 2200 in 1 yr and to ₹ 2420 in 2 yr. The rate of interest per annum is
(a) 5% (b) 15%
(c) 10% (d) 20%

Answers

1 *(a)*	2 *(a)*	3 *(b)*	4 *(c)*	5 *(c)*	6 *(b)*	7 *(d)*	8 *(a)*	9 *(a)*	10 *(c)*
11 *(a)*	12 *(b)*	13 *(a)*	14 *(c)*	15 *(a)*	16 *(a)*	17 *(d)*	18 *(d)*	19 *(c)*	20 *(b)*
21 *(c)*	22 *(b)*	23 *(c)*	24 *(b)*	25 *(c)*	26 *(b)*	27 *(b)*	28 *(a)*	29 *(c)*	

Solutions

1. (a) Given, principal = ₹ 4800

Rate = 10%, Time = 120 days

$$SI = \frac{P \times R \times T}{100} = \frac{4800 \times 10 \times 120}{100 \times 365}$$

= ₹ 157.80

2. (a) Principal = ₹ 100, Time = 10 yr

Amount = ₹ 200,

Simple interest

= 200 – 100 = ₹ 100

$$\text{Rate} = \frac{SI \times 100}{P \times T}$$

$$= \frac{100 \times 100}{100 \times 10} = 10\%$$

3. (b) Given, time = rate of interest = r

Then, $432 = \frac{1200 \times r \times r}{100}$

$\Rightarrow \quad r^2 = \frac{432 \times 100}{1200}$

$\Rightarrow \quad r^2 = 36 \Rightarrow r = \sqrt{36}$

$\therefore \quad r = 6\%$

4. (c) Let amount of loan = ₹ x

$$SI = \frac{\text{Amount} \times \text{Rate} \times \text{Time}}{100}$$

$$5400 = \frac{x \times 12 \times 3}{100}$$

$$x = \frac{5400 \times 100}{36} = ₹15000$$

6. (b) Given, Rate = 6% per annum,

Time = 5 yr,

Interest = ₹ 1350

Let amount = ₹ x

Then, Simple Interest

$$= \frac{\text{Amount} \times \text{Rate} \times \text{Time}}{100}$$

$$\Rightarrow 1350 = \frac{x \times 6 \times 5}{100}$$

$$\Rightarrow \frac{1350 \times 100}{30} = x$$

$$\Rightarrow \quad x = 45 \times 100 = ₹\ 4500$$

7. (d) $SI = \frac{400 \times 5 \times 12}{2 \times 100} = ₹120$

$A = P + SI = (400 + 120) = ₹\ 520$

8. (a) $SI = \frac{P \times R \times T}{100}$

$$1000 = \frac{5000 \times R \times 4}{100}$$

$$\therefore \quad R = \frac{1000 \times 100}{5000 \times 4} = 5\%$$

9. (a) Let principal amount is ` P.

$\therefore \quad A = 4P$

and $SI = 4P - P = 3P$

$$\therefore \quad 3P = \frac{P \times 10 \times t}{100}$$

$\Rightarrow \quad t = 30$ yr

10. (c) Here, P = ₹ 1600, R = 6% per annum and $T = \frac{146}{365}$ yr

$$\therefore SI = \frac{P \times R \times T}{100}$$

$$= \left(1600 \times \frac{6}{100} \times \frac{146}{365}\right)$$

$$= \frac{192}{5} = ₹\ 38.40$$

11. (a) P = ₹ 10250, R = 4% per annum,

SI = ₹ (12710 – 10250) = ₹ 2460

Now, $T = \frac{100 \times SI}{P \times R}$

$$= \frac{100 \times 2460}{10250 \times 4} = 6 \text{ yr}$$

12. (b) Let the sum be ₹ x.

Then, SI = ₹ $(3x - x)$ = ₹ $2x$

$$\therefore \quad 2x = \frac{x \times R \times 10}{100}$$

$\therefore \quad R = 20\%$ per annum

14. (c) Suppose rate of interest per annum = r%

According to the question,

$$\frac{5000 \times 2 \times r}{100} + \frac{3000 \times 4 \times r}{100} = 2200$$

$\Rightarrow 100\,r + 120\,r = 2200$

$\Rightarrow \quad 220\,r = 2200$

$$\Rightarrow \quad r = \frac{2200}{220} = 10\%$$

15. (a) $SI = \frac{P \times R \times T}{100}$

$$= \frac{7380 \times 5 \times 1}{100 \times 3} = ₹\ 123$$

$$\left(T = 4 \text{ months} = \frac{4}{12} = \frac{1}{3} \text{yr}\right)$$

16. (a) Given, Rate = 4%

Amount = ₹ 50000, Time = 2 yr

Then, the total amount of money

$$= 50000\left(1 + \frac{4}{100}\right)^2$$

$$= 50000 \times \frac{26}{25} \times \frac{26}{25}$$

$= 80 \times 676$

= ₹ 54080

18. (d) $A = P\left(1 + \frac{r}{100}\right)^3$

$$A = 10000\left(1 + \frac{10}{100}\right)^3$$

$$= 10000 \times \frac{11}{10} \times \frac{11}{10} \times \frac{11}{10}$$

= ₹ 13310

19. (c) $CI = P\left[\left(1 + \frac{R}{100}\right)^2 - 1\right]$

$$\Rightarrow 512.50 = P\left[\left(1 + \frac{5}{100}\right)^2 - 1\right]$$

$$\therefore P = \frac{512.50 \times 400}{41}$$

= ₹ 5000

21. (c) $A = P\left(1 + \frac{r}{100}\right)^n$

$$\Rightarrow \quad 2420 = 2000\left(1 + \frac{r}{100}\right)^n$$

$$\Rightarrow \quad \frac{2420}{2000} = \left(1 + \frac{10}{100}\right)^n = \left(\frac{11}{10}\right)^n$$

$$\Rightarrow \quad \frac{121}{100} = \left(\frac{11}{10}\right)^n$$

$$\Rightarrow \left(\frac{11}{10}\right)^2 = \left(\frac{11}{10}\right)^n \Rightarrow n = 2 \text{ yr}$$

22. (b) $A = P\left(1+\frac{r_1}{100}\right)\left(1+\frac{r_2}{100}\right)$

$\Rightarrow A = 25000\left(1+\frac{4}{100}\right)\left(1+\frac{5}{100}\right)$

$\Rightarrow \quad = 25000\left(\frac{104}{100}\right)\times\left(\frac{105}{100}\right);$

$\therefore \quad A = ₹\ 27300$

25. (c) $P = 5000$, $r = 10\%$, $n = 2$ yr

$\therefore \quad A = P\left(1+\frac{r}{100}\right)^n$

$= 5000\left(1+\frac{10}{100}\right)^2$

$= 5000 \times \frac{11}{10} \times \frac{11}{10}$

$= 6050$

26. (b) $P = ₹\ 4000$, $A = ₹\ 4640$,

$R = 4\%$, $T = ?$

$\therefore \quad SI = A - P$

$= 4640 - 4000$

$= ₹\ 640$

$SI = \frac{PRT}{100}$

$640 = \frac{4000 \times 4 \times T}{100}$

$T = \frac{640 \times 100}{4000 \times 4} = 4$ yr

27. (b) $P = ₹\ 2500$, $R = 4\%$ per annum

$\Rightarrow \frac{4}{2} = 2\%$ half yearly

$T = 1$ yr $= 2$ half year

$\Rightarrow \quad A = P\left(1+\frac{r}{100}\right)^T$

$\Rightarrow \quad A = 2500\left(1+\frac{2}{100}\right)^2$

$\Rightarrow \quad A = 2500 \times \frac{51}{50} \times \frac{51}{50}$

$A = ₹\ 2601$

29. (c) For 2nd yr,

$P = ₹\ 2200$,

Interest $= 2420 - 2200 = ₹\ 220$

Time $= 1$ yr

$\therefore SI = \frac{PRT}{100}$

$220 = \frac{2200 \times R \times 1}{100}$

$\Rightarrow R = \frac{220 \times 100}{2200} = 10\%$

Chapter 11 Ratio and Proportion

Ratio

The number of times one quantity contains another quantity of the same kind is called ratio of two unit.

Thus, the ratio a to b is the fraction $\frac{a}{b}$ written as $a : b$.

EXAMPLE 1 What is the ratio of 80 paise and ₹ 5?

(a) 2 : 25 (b) 4 : 35

(c) 4 : 25 (d) 6 : 35

Sol. (c) Here, we have 80 paise and ₹ $5 = 5 \times 100$

$= 500$ paise

$\therefore$ Their ratio $= \frac{80}{500} = 4 : 25$

Properties of Ratio

Some properties of ratio are as follows

- $a : b$ is the equivalent ratio $na : nb$, where n is any natural number.
- $a^2 : b^2$ is the duplicate ratio of $a : b$.
- $\sqrt{a} : \sqrt{b}$ is the sub-duplicate ratio of $a : b$.
- $a^3 : b^3$ is the triplicate ratio of $a : b$.
- $\sqrt[3]{a} : \sqrt[3]{b}$ is the sub-triplicate ratio of $a : b$.

EXAMPLE 2 The equivalent ratio of 5 : 7 is

(a) 7 : 5 (b) 25 : 49 (c) 25 : 35 (d) 49 : 25

Sol. (c) $5 : 7 = 5 \times 5 : 7 \times 5 = 25 : 35$

Proportion

The equality of two ratios is called proportion.

Let a, b, c and d are four quantities, then the proportion are $a : b :: c : d$.

Properties of Proportion

- In the proportion $a : b :: c : d$; a and d are extreme values and b and c are mean values.
  i.e. Product of extreme = Product of means
  $\Rightarrow \quad a \times d = b \times c$
- If x is the third proportional to a, b, then $a : b :: b : x$.
- The fourth proportional to a, b and c will be,
  i.e. $a : b :: c : d \Rightarrow a \times d = b \times c \Rightarrow d = \frac{bc}{a}$
- Mean proportional between a and b is $\sqrt{ab}$.
- If $\frac{a}{b} = \frac{c}{d}$, then $\frac{a+b}{a-b} = \frac{c+d}{c-d}$ and $\frac{a-b}{a+b} = \frac{c-d}{c+d}$
  [componendo and dividendo]

EXAMPLE 3 If 10, 20, x and 40 are in a proportion, the value of x will be

(a) 5 (b) 20 (c) 30 (d) 80

Sol. (b) 10, 20, x and 40 are in proportion

$\therefore \quad \frac{10}{20} = \frac{x}{40} \Rightarrow x = \frac{10 \times 40}{20} = 20$

EXAMPLE 4 The ratio of third proportional to 12 and 30 and the mean proportional between 9 and 25 is

(a) 2 : 1 (b) 5 : 1 (c) 7 : 15 (d) 9 : 14

Sol. (b) Third proportional of 12 and 30

$= \frac{30 \times 30}{12} = 75$

Mean proportional of 9 and 25 = $\sqrt{9 \times 25} = 3 \times 5 = 15$

$\therefore$ Required ratio = $\frac{75}{15} = 5 : 1$.

Exam Pattern Questions

1. The ratio of 40 m and 2 km is
(a) 1 : 50 (b) 2 : 35 (c) 1 : 40 (d) 3 : 25

2. The simplest ratio of 125 : 100 is equal to
(a) 2 : 1 (b) 1 : 2 (c) 5 : 4 (d) 4 : 5

3. If two numbers are in the ratio of 5 : 8 and if 9 be added to each, the ratio becomes 8 : 11. The lower number is
(a) 10 (b) 13 (c) 12 (d) 15

4. If $x : y = 3 : 4$, then the value of $\frac{5x - 2y}{7x + 2y}$ is
(a) $\frac{7}{25}$ (b) $\frac{7}{23}$ (c) $\frac{7}{29}$ (d) $\frac{7}{17}$

5. Ratio of boys to the girls in a class is 5 : 4. Which of the following cannot be the number of students in the class?
(a) 45 (b) 72 (c) 108 (d) 98

6. The two numbers are in the ratio 2 : 3 and their product is 96. The sum of the numbers is
(a) 5 (b) 20 (c) 101 (d) 102

7. The ratio of three numbers is $\frac{1}{2} : \frac{1}{3} : \frac{1}{4}$.
If the difference between the greatest and the least is 48, then the middle number is
(a) 24 (b) 32 (c) 52 (d) 64

8. ₹700 is divided among A, B and C in such a way that the ratio of the amounts of A and B is 2 : 3 and that of B and C is 4 : 5. Find the amounts (in ₹) each received, in the order A, B and C.
(a) ₹ 150, ₹ 250, ₹ 300 (b) ₹ 160, ₹ 240, ₹ 300
(c) ₹ 150, ₹ 250, ₹ 290 (d) ₹ 150, ₹ 240, ₹ 310

9. In a bag of ₹ 20 the coins of 50 paise and 25 paise are in the ratio of 1 : 3. Then, find the number of coins of 50 paise and 25 paise each.
(a) 12, 36 (b) 16, 48 (c) 15, 45 (d) 14, 42

10. If $p : q = 3 : 4$ and $q : r = 8 : 9$. Then, $p : r$ is equal to
(a) 1 : 3 (b) 3 : 2
(c) 2 : 3 (d) 1 : 2

11. Ratio between the monthly incomes of A and B is 9 : 8 and the ratio between their expenditures is 8 : 7. If they save ₹ 500 each, then A's monthly income is
(a) ₹ 3500 (b) ₹ 4000
(c) ₹ 4500 (d) ₹ 5000

12. In a mixture of 50 L of milk and 5 L water, how much water must be added so that the ratio of milk and water may be 5 : 1?
(a) 10 L (b) 5 L (c) 3 L (d) 2 L

13. The value of x in $2 : x :: x : 32$ is
(a) 64 (b) 34 (c) 30 (d) 8

14. Third proportional of 10 and 30 is
(a) 40 (b) 30 (c) 90 (d) 33

15. The ratio of fourth proportion 10, 20, 30 and the mean proportion between 40 and 90 is
(a) 1 : 2 (b) 2 : 1
(c) 1 : 1 (d) 1 : 3

Answers

1 (a)	2 (c)	3 (d)	4 (c)	5 (d)	6 (b)	7 (d)	8 (b)	9 (b)	10 (c)
11 (c)	12 (b)	13 (d)	14 (c)	15 (c)					

Solutions

1. (a) Here, we have 40 m
and 2 km = 2 × 1000 = 2000 m
So that, ratio of 40 m and 2000 m
= 40 : 2000 = 1 : 50

2. (c) $125 : 100 = 25 \times 5 : 25 \times 4$
$= 5 : 4$ [divide by 25]

3. (d) Let the numbers be $5x$ and $8x$.
By given condition, $\frac{5x+9}{8x+9} = \frac{8}{11}$
$\Rightarrow 55x + 99 = 64x + 72$
$\Rightarrow 9x = 27 \Rightarrow x = 3$
Hence, lower number $= 5x$
$= 5 \times 3 = 15$

4. (c) $\because \frac{x}{y} = \frac{3}{4} = k$ (let)
$\Rightarrow x = 3k, y = 4k$
Now, $\frac{5x-2y}{7x+2y} = \frac{5(3k)-2(4k)}{7(3k)+2(4k)}$
$= \frac{15k-8k}{21k+8k} = \frac{7k}{29k} = \frac{7}{29}$

5. (d) The total number of students should be divisible by $(5 + 4) = 9$,
i.e. 98 is the only number, which is not divisible by 9.

6. (b) Let numbers are $2x$ and $3x$.
$\therefore 2x \times 3x = 96$
$\Rightarrow x^2 = \frac{96}{6} = 16 \Rightarrow x = 4$
Hence, required sum
$= (2x + 3x) = 5x = 5 \times 4 = 20$

7. (d) Ratio of the numbers
$= \frac{1}{2} : \frac{1}{3} : \frac{1}{4} = 6 : 4 : 3$
Let the numbers are $6x$, $4x$ and $3x$.
According to the question,
$6x - 3x = 48 \Rightarrow 3x = 48$
$\Rightarrow x = \frac{48}{3} = 16$
$\therefore$ The middle number
$= 4x = 4 \times 16 = 64$

8. (b) $A : B = 2 : 3$; $B : C = 4 : 5$
$A : B : C = 8 : 12 : 15$
A's share $= \frac{700 \times 8}{35} =$ ₹ 160
B's share $= \frac{700 \times 12}{35} =$ ₹ 240
C's share $= \frac{700 \times 15}{35} =$ ₹ 300

9. (b) Let the number of coins of 50 paise and 25 paise are x and $3x$ respectively.
$\therefore$ Amount $= x \times \frac{50}{100} + 3x \times \frac{25}{100}$
$\Rightarrow 20 = \frac{x}{2} + \frac{3x}{4} \Rightarrow 20 = \frac{2x + 3x}{4}$
$\Rightarrow 5x = 20 \times 4 \Rightarrow x = \frac{20 \times 4}{5} = 16$
$\therefore$ Number of coins of 50 paise and 25 paise are 16 and 48.

10. (c) $\because p : q = 3 : 4$
and $q : r = 8 : 9$
$\therefore p : r = \frac{p}{q} \times \frac{q}{r} = \frac{3}{4} \times \frac{8}{9} = \frac{2}{3}$
$= 2 : 3$

11. (c) Let A's monthly income = ₹ $9x$ and
B's monthly income = ₹ $8x$
According to the question,
Ratio between their expenditures = 8 : 7
$\Rightarrow \frac{9x - 500}{8x - 500} = \frac{8}{7}$
$\Rightarrow 63x - 3500 = 64x - 4000$
$\Rightarrow x = 500$
$\therefore$ A's monthly income
$= 9 \times 500 =$ ₹ 4500

12. (b) Let x L water may be mixed.
$\therefore \frac{50}{5 + x} = \frac{5}{1}$
$\Rightarrow 25 + 5x = 50 \Rightarrow 5x = 50 - 25$
$\Rightarrow x = \frac{25}{5} = 5$L

13. (d) $\because 2 : x :: x : 32$
$\Rightarrow (x)^2 = 2 \times 32 = 64$
$\therefore x = 8$

14. (c) Let third proportional of 10 and 30 is b, then
$(30)^2 = 10 \times b$
$\Rightarrow b = \frac{30 \times 30}{10} = 90$

15. (c) Fourth proportion of 10, 20, 30
$= \frac{20 \times 30}{10} = 60$
Mean proportion between 40 and 90
$= \sqrt{40 \times 90} = 60$
Required ratio $= \frac{60}{60} = 1 : 1$

Chapter 12 Partnership

An association of two or more persons, who put their money together in order to carry on a certain business is known as partnership and the persons are called partners. There are many types of partnership simple partnership, compound partnership, sleeping partnership and working partnership. In all partnership after a certain time period, partners distribute the profit of the business in the ratio of their investments.

i.e., Ratio of profit = Ratio of investments

Here, investments = Their money × Time period

EXAMPLE 1 Seema, Sonia and Akshita opened shop in partnership with their investment ₹ 27000, ₹ 81000 and ₹ 72000 respectively. Profit was distributed between them at the end of the years. If share of Sonia is ₹ 36000 in profit, then total profit was

(a) ₹ 80000 (b) ₹ 98000
(c) ₹ 108000 (d) ₹ 116000

Sol. (a) Let total profit was ₹ x.

Ratio of their investment = 27000 : 81000 : 72000

= 3 : 9 : 8

Also, share of Sonia = ₹ 36000 (given)

$$\therefore \frac{9}{3+9+8} \times x = 36000 \Rightarrow x = \frac{36000 \times 20}{9} = ₹\ 80000$$

EXAMPLE 2 A and B started a business by investing ₹ 10400 and ₹ 14300 in partnership. After 4 months C had joined them by investing ₹ 9100. If total profit in the end of year was ₹ 11360, then share of C in profit was

(a) ₹ 2520 (b) ₹ 2240 (c) ₹ 2660 (d) ₹ 2100

Sol. (b) Ratio of their investment

$$= 10400 \times 12 : 14300 \times 12 : 9100 \times 8$$
$$= 1248 : 1716 : 728 = 24 : 33 : 14$$

and total profit = ₹ 11360

$$\therefore \text{Share of } C = \frac{14}{24+33+14} \times 11360 = \frac{14 \times 11360}{71}$$

= ₹ 2240

Exam Pattern Questions

1. Ramesh started a business investing ₹ 30000. 6 months later, Yogesh joined by investing ₹ 15000. If they make a profit of ₹ 10000 at the end of the year, how much is the share of Ramesh?

(a) ₹ 8000 (b) ₹ 7500 (c) ₹ 6000 (d) ₹ 2000

2. A, B and C invested ₹ 26000, ₹ 34000 and ₹ 10000 respectively in a business. At the end of the year, they earn a profit of ₹ 3500. B's share of profit is

(a) ₹ 1200 (b) ₹ 1500 (c) ₹ 1700 (d) ₹ 1900

3. Amit started a business investing ₹ 25000. After 3 months, Vinay joined him with a capital of ₹ 30000. At the end of the year, they make a profit of ₹ 19000. What will be Amit's share in the profit?

(a) ₹ 9423 (b) ₹ 10250
(c) ₹ 12500 (d) None of these

4. Gopal started a business with ₹3000. After six months, Dinesh invested ₹ 2000. If at the end of the year, they gained ₹ 2000, then Dinesh's share in the profit was

(a) ₹ 1773 (b) ₹ 1950 (c) ₹ 866 (d) ₹ 500

5. *A*'s share in a business is 3/4th of *B*'s share. *B* got a profit of ₹ 1200 by investing ₹ 40000 in the business. What will be the ratio of *A*'s profit to his investment in the business?
(a) 100 : 3 (b) 3 : 100
(c) 3 : 10 (d) None of these

6. Ranjan invests ₹ 15000 and starts a business. After 3 months, Ajay invests ₹ 45000 and joins the business. At the end of a year, total profit is ₹ 5850. Then, what is the difference between Ranjan's and Ajay's share in profit?
(a) ₹ 2250 (b) ₹ 1800
(c) ₹ 83572 (d) ₹ 4050

7. *A* and *B* started a business by investing ₹ 50000 and ₹ 60000 in partnership. *A* is a active partner in business, for it to give each month ₹ 1000 extra *A*' *s*. If total profit in the end of year was ₹ 34000, then share of *B* in profit was
(a) ₹ 22000 (b) ₹ 12000
(c) ₹ 18000 (d) ₹ 10000

8. *A, B, C* started a shop by investing ₹ 36000, ₹ 81000 and ₹ 63000, respectively. At the end of one year, *B*'s share of total profit was ₹ 36000. What was the total profit?
(a) ₹ 108000 (b) ₹ 116000
(c) ₹ 80000 (d) ₹ 92000

9. An amount of ₹ 900 is to be distributed among *A*, *B* and *C* in the proportion 4 : 5 : 6, respectively. What will be the difference between *A*'s share and *C*'s share, respectively?
(a) ₹ 60 (b) ₹ 100
(c) ₹ 90 (d) None of these

10. *A* and *B* started a business with initial investments in the ratio 12 : 11 and their annual profits were in the ratio 4 : 1. If *A* invested the money for 11 months, *B* invested the money for
(a) 3 months (b) 4 months
(c) 5 months (d) 7 months

11. *A* started a business with ₹ 4500 and was joined afterwards by *B* with ₹ 5400. If the profits at the end of the year were divided in the ratio 2 : 1, *B* joined the business after
(a) 4 months (b) 5 months
(c) 6 months (d) 7 months

12. *A*, *B*, *C* subscribe ₹ 50000 for a business. *A* subscribes ₹ 4000 more than *B* and *B* ₹ 5000 more than *C*. Out of a total profit of ₹ 35000, *A* receives
(a) ₹ 8400 (b) ₹ 11900
(c) ₹ 13600 (d) ₹ 14700

13. *A* and *B* invest in the ratio 3 : 5. After 6 months, *C* joins the business investing an amount equal to *B*'s. At the end of the year what will be the ratio of their profits?
(a) 6 : 10 : 5 (b) 3 : 5 : 2
(c) 8 : 10 : 5 (d) 3 : 5 : 5

Answers

1 *(a)*	2 *(c)*	3 *(d)*	4 *(d)*	5 *(b)*	6 *(a)*	7 *(b)*	8 *(c)*	9 *(d)*	10 *(a)*
11 *(d)*	12 *(d)*	13 *(a)*							

Solutions

1 (a) ∵ Ratio of their investments
$= 30000 \times 12 : 15000 \times 6 = 4 : 1$
and total profit = ₹ 10000
∴ Ramesh's share
$= \frac{10000 \times 4}{5} =$ ₹ 8000

2 (c) $A : B : C = 26000 : 34000 : 10000 = 13 : 17 : 5$
B's share = ₹ $\left(3500 \times \frac{17}{35}\right)$
= ₹ 1700

3 (d) Amit : Vinay
$= (25000 \times 12 : 30000 \times 9)$
$= 300000 : 270000 = 10 : 9$
Amit's share
= ₹ $\left(19000 \times \frac{10}{19}\right)$ = ₹ 10000

4 (d) ∵ Ratio of investments of Gopal and Dinesh
$= 3000 \times 12 : 2000 \times 6$
$= 3 : 1$
and total profit = ₹ 2000
∴ Dinesh's share $= \frac{2000 \times 1}{4}$
= ₹ 500

5 (b) ∵ *B*'s share in investment
= ₹ 40000
and *A*'s share in investment
$= \frac{3}{4} \times 40000$
= ₹ 30000
∴ Ratio of their investments
$= 30000 : 40000 = 3 : 4$

Let A's share in profit $= x$

$\therefore \quad \frac{x}{1200} = \frac{3}{4}$

$\Rightarrow \quad x = \frac{3 \times 1200}{4} = ₹\ 900$

Hence, required ratio

$= 900 : 30000 = 3 : 100$

6 (a) $\because$ Ratio of their investments

$= 15000 \times 12 : 45000 \times 9$

$= 180 : 405 = 4 : 9$

and total profit = ₹ 5850

$\therefore$ Required difference

$= \frac{9-4}{9+4} \times 5850 = \frac{5 \times 5850}{13}$

$=$ ₹ 2250

7 (b) To give extra money A's for active partnership

$= 1000 \times 12 =$ ₹ 12000

$\therefore$ Real profit $= 34000 - 12000$

$=$ ₹ 22000

Ratio of profit A's and B's

$= 50000 : 60000 = 5 : 6$

$\therefore$ Profit B's $= \frac{6}{5+6} \times 22000$

$= 6 \times 2000 =$ ₹ 12000

8 (c) $A : B : C$

$= 36000 : 81000 : 63000$

$= 4 : 9 : 7$

Let the total profit be ₹ x.

Then, B's share $= ₹\left(x \times \frac{9}{20}\right)$

$\therefore \quad 36000 = \frac{9x}{20}$

$\Rightarrow \quad x = \frac{36000 \times 20}{9} =$ ₹ 80000

9 (d) Let shares of A, B and C are $4x$, $5x$ and $6x$, respectively.

$4x + 5x + 6x = 900$

$\Rightarrow \quad x = \frac{900}{15} =$ ₹ 60

Hence, required difference

$= 6x - 4x = 2x = 2 \times 60 =$ ₹ 120

10 (a) Let the investments of A and B be ₹ $12x$ and ₹ $11x$, respectively.

Suppose B invested the money for y months. Then,

$A : B = (12x \times 11) : (11x \times y)$

$= (132x : 11xy) = (12 : y)$

$\therefore \frac{12}{y} = \frac{4}{1} \Rightarrow 4y = 12 \Rightarrow y = 3$

Hence, B invested the money for 3 months.

11 (d) Suppose B remained in the business for x months.

Then,

$A : B = (4500 \times 12) : (5400 \times x)$

$= (54000 : 5400x) = (10 : x)$

$\therefore \quad \frac{10}{x} = \frac{2}{1}$

$\Rightarrow 2x = 10 \Rightarrow x = 5$

Thus, B remained in the business for 5 months. So, B joined the business after 7 months.

12 (d) Let the investments of C, B and A be ₹ x, ₹ $(x + 5000)$ and ₹ $(x + 9000)$, respectively. Then,

$x + (x + 5000) + (x + 9000)$

$= 50000$

$\Rightarrow 3x = 36000 \Rightarrow x = 12000$

$\therefore \quad C =$ ₹ 12000, $B =$ ₹ 17000

and $A =$ ₹ 21000.

$A : B : C = 21000 : 17000 : 12000$

$= 21 : 17 : 12$

A's share $= \left(35000 \times \frac{21}{50}\right)$

$=$ ₹ 14700

13 (a) $\because$ Investment of A for 1 yr

$= 3x \times 12 =$ ₹ $36x$

Investment of B for 1 yr

$= 5x \times 12 =$ ₹ $60x$

and investment of C for 1 yr

$= 5x \times 6 =$ ₹ $30x$

$\therefore$ Ratio of their profits

$= 36x : 60x : 30x = 6 : 10 : 5$

Chapter 13 Time, Work and Unitary Method

In this chapter conceptual clarity of relationship between working efficiency and time is very important to understand.

Working efficiency is the work done by an individual in one day and this efficiency is inversely proportional to the number of days to complete a work.

Some Rules

- If a person can do a piece of work in 'n' days, he will do $1/n$ of the work in one day.
- If M_1 persons can do W_1 work in D_1 days T_1 hours per day and M_2 persons can do W_2 work in D_2 days T_2 hours per day then, $\frac{M_1 D_1 T_1}{W_1} = \frac{M_2 D_2 T_2}{W_2}$

EXAMPLE 1 Vandana complete a work in 35 days. What work will she do in 1 day?

(a) $\frac{1}{35}$ (b) $\frac{2}{5}$

(c) $\frac{3}{7}$ (d) None of these

Sol. (a) We know that, if a person can do a piece of work in n days, then person's 1 day's work $= \frac{1}{n}$

Here, $n = 35$

$\therefore$ Required work done $= \frac{1}{35}$

EXAMPLE 2 Raj can do a piece of work in 20 days and Rohan can do it in 12 days. How long will they take, if both work together?

(a) $7\frac{1}{2}$ days (b) 7 days

(c) $8\frac{2}{3}$ days (d) 8 days

Sol. (a) Raj's one day's work $= \frac{1}{20}$

Rohan's one day's work $= \frac{1}{12}$

$\therefore$ One day's work of Raj and Rohan

$$= \frac{1}{20} + \frac{1}{12} = \frac{3+5}{60} = \frac{8}{60}$$

$\therefore$ Number of days taken by Raj and Rohan together to complete the work $= \frac{60}{8}$ days or $7\frac{1}{2}$ days

EXAMPLE 3 If a pipe can fill a tank in 2 h and another pipe can fill the same tank in 6 h, then what part of a tank will be filled by both the pipes in 1 h, if they are opened simultaneously?

(a) $\frac{2}{3}$ part (b) $\frac{3}{5}$ part (c) $\frac{4}{7}$ part (d) $\frac{1}{3}$ part

Sol. (a) In 1 h, part filled by 1st pipe $= \frac{1}{2}$

In 1 h, part filled by 2nd pipe $= \frac{1}{6}$

$\therefore$ In 1 h, part filled by both the pipes together

$$= \left(\frac{1}{2} + \frac{1}{6}\right) = \frac{3+1}{6} = \frac{4}{6} = \frac{2}{3} \text{ part}$$

Unitary Method

Unitary method is a fundamental tool to find the unit value of any item. If the quantities in direct proportion, then the unit value decreasing and if in indirect proportion, then the unit value increasing.

EXAMPLE 4 If 36 men can do a piece of work in 25 h, in how many hours will 15 men do it.

(a) 60 h (b) 55 h (c) 62 h (d) 58 h

Sol. (a) $\because$ 36 men can do a piece of work = 25 h

$\therefore$ 1 man can do a piece of work $= 25 \times 36$ h

15 men can do a piece of work $= \frac{25 \times 36}{15}$ h = 60 h

Exam Pattern Questions

1. Sonu can complete a work in 10 days. How much work can he do in 1 day?

(a) $\frac{1}{20}$ (b) $\frac{1}{10}$ (c) $\frac{1}{5}$ (d) $\frac{1}{40}$

2. P and Q can do a piece of work in 10 and 12 days, respectively. How many days will they take to complete the work together?

(a) $5\frac{5}{11}$ days (b) $5\frac{6}{11}$ days

(c) $6\frac{5}{11}$ days (d) $6\frac{6}{11}$ days

3. P, Q and R can do a work in 10, 5 and 4 days, respectively. Find the time taken by Q and R to do the work together.

(a) 1 day (b) 2 days

(c) 3 days (d) None of these

4. X and Y can do a piece of work in 9 days, Y and Z can do the same in 12 days. X and Z can do it in 18 days. In how many days, will X, Y and Z finish it working together?

(a) 10 days (b) 9 days

(c) 6 days (d) None of these

5. The cost of 18 bananas at the rate of ₹ 4 per dozen will be
(a) ₹ 5 (b) ₹ 8 (c) ₹ 10 (d) ₹ 6

6. A can complete 1/3 of a work in 5 days and B can complete 2/5 of the work in 10 days. In how many days, both A and B together can complete the work?
(a) $8\frac{3}{8}$ days (b) $8\frac{5}{8}$ days (c) $9\frac{3}{8}$ days (d) $9\frac{5}{8}$ days

7. 7 men can earn ₹ 175 in 15 days. How much money will be earned by 9 men in 10 days?
(a) ₹ 125 (b) ₹ 135 (c) ₹ 150 (d) ₹ 195

8. M can do a piece of work in 15 days which N can do in 10 days. N worked for 8 days. In how many days can M finish the remaining work?
(a) 2 days (b) 4 days (c) 3 days (d) 5 days

9. P and Q can do a piece of work in 15 and 20 h, respectively. If they work together for 4 h, then what part of the work would be left?
(a) $\frac{7}{15}$ (b) $\frac{8}{15}$ (c) $\frac{11}{15}$ (d) $\frac{4}{15}$

10. X and Y can do a piece of work in 10 and 20 days, respectively. They work together but 2 days before the completion of the work, X leaves. In how many days, was the work completed?
(a) 8 days (b) 9 days (c) 7 days (d) 6 days

11. A is twice as good a workman as B and together they finish a piece of work in 18 days. In how many days, A alone can finish the work?
(a) 27 days (b) 30 days (c) 32 days (d) 36 days

12. Pipes A and B can fill a tank in 45 and 30 h, respectively. If both the pipes are opened in an empty tank,then how much time will they take to fill the tank?
(a) 20 h (b) 24 h (c) 18 h (d) 15 h

13. Pipe P_1 can fill a cistern in 10 h and Pipe P_2 can empty it in 20 h. If both the pipes are opened simultaneously, then how long will it take to fill the cistern?
(a) 5 h (b) 20 h (c) 8 h (d) 12 h

14. In a fort 1200 soldiers have provision of ration for 44 days. After 17 days some new soldiers have come and the ration was finished in 12 days. How many numbers of new soldiers have come?
(a) 1000 (b) 1200 (c) 1500 (d) 1600

15. Some men do a work in 45 days. If 9 more do this work and complete before 5 days. The number of men in started were
(a) 72 (b) 43 (c) 67 (d) 50

16. An electric pump can fill a tank in 3 h. Because of a leak in the tank, it took $3\frac{1}{2}$ h to fill the tank. If the tank is full, then how much time will the leak take to empty it?
(a) 21 h (b) 20 h (c) 19 h (d) 22 h

17. 20 men can build a 56 m long wall in 6 days. What length of similar wall can be built by 35 men in 3 days?
(a) 45 m (b) 46 m
(c) 48 m (d) 49 m

18. 12 men or 18 women can do a piece of work in 14 days. In how many days, can 8 men and 16 women do the same work?
(a) 9 (b) 10 (c) 8 (d) 12

19. If 1 man or 2 women or 3 boys can do a piece of work in 44 days, then the same piece of work will be done by 1 man, 1 woman and 1 boy in
(a) 21 days (b) 24 days (c) 26 days (d) 25 days

20. A can do 3/4 of a work in 12 days. In how many days can he finish 1/8 of the work?
(a) 1 day (b) 2 days (c) 3 days (d) 4 days

Answers

1 *(b)*	2 *(a)*	3 *(d)*	4 *(d)*	5 *(d)*	6 *(c)*	7 *(c)*	8 *(c)*	9 *(b)*	10 *(a)*
11 *(a)*	12 *(c)*	13 *(b)*	14 *(c)*	15 *(a)*	16 *(a)*	17 *(d)*	18 *(a)*	19 *(b)*	20 *(b)*

Solutions

1. (b) Work done by Sonu in 10 days = 1

$\therefore$ Work done by Sonu in 1 day

$$= \frac{1}{10}$$

2. (a) $(P + Q)$'s 1 day work

$$= \frac{1}{10} + \frac{1}{12} = \frac{6+5}{60} = \frac{11}{60}$$

$\therefore$ P and Q together can complete the work in $\frac{60}{11}$

$$= 5\frac{5}{11} \text{ days.}$$

3. (d) $(P + Q + R)$'s 1 day's work

$$= \frac{1}{10} + \frac{1}{5} + \frac{1}{4} = \frac{2+4+5}{20} = \frac{11}{20}$$

$\therefore P, Q$ and R together can complete the work in $\frac{20}{11}$

$$= 1\frac{9}{11} \text{ days.}$$

4. (d) $(X + Y)$'s 1 day's work

$$= \frac{1}{9} \quad \ldots(i)$$

$(Y + Z)$'s 1 day's work

$$= \frac{1}{12} \quad \ldots(ii)$$

$(X + Z)$'s 1 day's work

$$= \frac{1}{18} \quad \ldots(iii)$$

On adding Eqs.(i), (ii) and (iii), we get

$2(X + Y + Z)$'s 1 day's work

$$= \frac{1}{9} + \frac{1}{12} + \frac{1}{18} = \frac{4+3+2}{36}$$

$$= \frac{9}{36} = \frac{1}{4}$$

$\therefore$ 1 day's work of $(X + Y + Z)$

$$= \frac{1}{8} \quad \ldots(iv)$$

Thus, X, Y and Z together can complete the work in 8 days.

5. (d) Cost of 12 bananas (or 1 dozen) = ₹ 4

$\therefore$ Cost of 1 banana $= \frac{4}{12}$

$\therefore$ Cost of 18 bananas

$$= \frac{4}{12} \times 18 = ₹\ 6.$$

6. (c) $\because$ A complete $\frac{1}{3}$ of the work in 5 days

$\therefore A$'s 1 day's work $= \frac{1}{15}$

Similarly, B's 1 day's work $= \frac{1}{25}$

$\therefore (A + B)$'s 1 day's work

$$= \frac{1}{15} + \frac{1}{25} = \frac{5+3}{75} = \frac{8}{75}$$

Hence, A and B together can complete the work in $\frac{75}{8}$ i.e. $9\frac{3}{8}$ days.

7. (c) 7 men earn in 15 days = ₹ 175

$\therefore$ 1 man earn in 1 day $= \frac{175}{7 \times 15}$

$\therefore$ 9 men earn in 10 days

$$= \frac{175 \times 9 \times 10}{7 \times 15} = ₹\ 150$$

8. (c) $\because$ N's 1 day work $= \frac{1}{10}$

$\therefore$ N's 8 day's work $= \frac{8}{10} = \frac{4}{5}$

Now, remaining work

$$= 1 - \frac{4}{5} = \frac{1}{5}$$

Thus, days taken by M to complete this remaining work

$$= \frac{1}{5} \times 15 = 3 \text{ days}$$

9. (b) $(P + Q)$'s 1 h's work

$$= \frac{1}{15} + \frac{1}{20} = \frac{4+3}{60} = \frac{7}{60}$$

$\therefore$ $(P + Q)$'s 4 h's work

$$= 4 \times \frac{7}{60} = \frac{7}{15}$$

Thus, part of the work that would be left $= 1 - \frac{7}{15} = \frac{8}{15}$

10. (a) Let the work was completed in x days then, according to the question,

$$\frac{x-2}{10} + \frac{x}{20} = 1$$

$$\Rightarrow \frac{2(x-2)+x}{20} = 1$$

$$\Rightarrow \frac{2x-4+x}{20} = 1 \Rightarrow 3x - 4 = 20$$

$$\Rightarrow \quad 3x = 24 \Rightarrow x = 8 \text{ days}$$

11. (a) Let A can complete the work in x days.

Then, B can complete the work in $2x$ days.

According to the question,

$$\frac{1}{x} + \frac{1}{2x} = \frac{1}{18}$$

$$\Rightarrow \quad \frac{2+1}{2x} = \frac{1}{18}$$

$$\Rightarrow 2x = 3 \times 18 \Rightarrow x = 27 \text{ days}$$

12. (c) Part of tank that $(A + B)$ can fill in 1 h

$$= \frac{1}{45} + \frac{1}{30} = \frac{2+3}{90}$$

$$= \frac{5}{90} = \frac{1}{18}$$

Thus, tank will be filled in 18 h.

13. (b) Part of cistern filled by P_1 in 1 h $= \frac{1}{10}$

Part of cistern emptied by P_2 in 1 h $= \frac{1}{20}$

Part of cistern filled by $(P_1 + P_2)$ in 1 h

$$= \frac{1}{10} - \frac{1}{20} = \frac{2-1}{20} = \frac{1}{20}$$

Thus, the cistern will be filled in 20 h.

14. (c) Total days = 44

Remaining days = 44 – 17 = 27

For 27 days ration is sufficient for = 1200 soldiers.

For 1 day ration is sufficient for = 1200×27 soldiers

For 12 days ration is sufficient for = $\frac{1200 \times 27}{12} = 2700$ soldiers

$\therefore$ New soldiers come = 2700 – 1200 = 1500 soldiers.

15. (a) Let number of men in started is = x

$\therefore x$ men complete the work = 45 days

1 man complete the work = 45 x days

$\therefore x + 7$ men complete the work = $\frac{45x}{x+9}$ days.

According to the question,

$$\frac{45x}{x+9} = 45 - 5$$

$$\Rightarrow \quad 45x = 40x + 360$$

$$\Rightarrow \quad 5x = 360 \Rightarrow x = \frac{360}{5} = 72$$

16. (a) Let the leak takes x h to empty the tank.

Then, according to the question,

$$\frac{1}{3} - \frac{1}{x} = \frac{1}{3\frac{1}{2}}$$

$$\Rightarrow \quad \frac{1}{x} = \frac{1}{3} - \frac{2}{7} = \frac{7-6}{21} = \frac{1}{21}$$

$$\Rightarrow \quad x = 21\text{ h}$$

17. (d) $m_1 = 20, w_1 = 56, d_1 = 6,$ $m_2 = 35,\ d_2 = 3, w_2 = ?$

Using $m_1d_1w_2 = m_2d_2w_1$

$20 \times 6 \times w_2 = 35 \times 3 \times 56$

$$\Rightarrow \quad w_2 = \frac{35 \times 3 \times 56}{20 \times 6} = 49$$

Thus, the required length of wall is 49 m.

18. (a) $\because$ 12 men = 18 women

$\therefore$ 1 man = $\frac{18}{12} = \frac{3}{2}$ women

8 men + 16 women

$= \left(8 \times \frac{3}{2} + 16\right) = 28$ women

Now, $m_1 = 18, d_1 = 14\ m_2 = 28,$ $d_2 = ?$

$\Rightarrow \ m_1d_1 = m_2d_2$

$\Rightarrow 18 \times 14 = 28 \times d_2$

$$\Rightarrow \quad d_2 = \frac{18 \times 14}{28} = 9$$

Thus, required number of days is 9.

19. (b) Given that,

1 man ≡ 3 boys and 1 woman ≡ $\frac{3}{2}$ boys

$\therefore$ (1 man + 1 woman + 1 boy)

$\equiv \left(3 + \frac{3}{2} + 1\right)$ boys = $\frac{11}{2}$ boys

Here, more boys, less number of days

$\therefore \ \frac{11}{2} : 3 :: 44 : x$

$\Rightarrow \ x = 3 \times 44 \times \frac{2}{11} = 24$ days

20. (b) Using formula,

$$\frac{M_1D_1H_1}{W_1} = \frac{M_2D_2H_2}{W_2}$$

$$\Rightarrow \quad \frac{12}{\frac{3}{4}} = \frac{D_2}{\frac{1}{8}}$$

$$\Rightarrow \ D_2 = 12 \times \frac{1}{8} \times \frac{4}{3} \Rightarrow \ D_2 = 2$$

He can finish in 2 days.

Chapter 14 Time, Speed and Distance

Relationship between Time, Distance and Speed

Relationship between time, distance and speed is expressed by

$$\text{Speed} = \frac{\text{Distance}}{\text{Time}}$$

or $\quad$ Distance = Speed × Time

Note (i) x km/h $= x \times \frac{5}{18}$ m/s (ii) x m/s $= x \times \frac{18}{5}$ km/h

EXAMPLE 1 The speed of a bus is 72 km/h. The distance covered by the bus in 5 s is

(a) 50 m (b) 74.5 m

(c) 100 m (d) 60 m

Sol. (c) Speed of bus in m/s = $72 \times \frac{5}{18} = 20$ m/s

$\therefore$ Distance travelled in 5s

= Speed × Time

= 20 × 5

= 100 m

Some Important Points and Formulae

- When a certain distance is covered at speed A and the same distance is covered at speed B, then the average speed during the whole journey is given by $\frac{2AB}{A+B}$.
- If two moving things which are going in the same direction, then their relative speed is equal to the difference of their speed.
- If two moving things which are going in the opposite direction, then their relative speed is equal to the sum of their speed.
- If a train cross any point shape's item, (pole, man, etc.) then cover distance by train is equal to length of train.
- If a train cross any platform, other train, etc then cover distance by train is equal to sum of length of train and platform.

EXAMPLE 2 If a train 110 m long passes a telegraph pole in 3 s, then the time taken by it to cross a railway platform 165 m long will be

(a) 6.50 (b) 8.5
(c) 7.5 (d) 6.55

Sol. (c) Speed $= \frac{\text{Distance}}{\text{Time}} = \frac{110}{3}$ m/s

Time taken to cross the platform

$$= \frac{110 + 165}{110/3}$$

$$= \frac{275 \times 3}{110} = 7.5 \text{ s}$$

EXAMPLE 3 A train takes 18 s to pass completely through a platform 162 m long and 15 s through another platform 120 m long. Find the length of the train.

(a) 80 m (b) 90 m
(c) 85 m (d) 95 m

Sol. (b) Let length of the train be l and speed be s m/s.

$\Rightarrow$ $18 = \frac{162 + l}{s}$ and $15 = \frac{120 + l}{s}$

$\therefore$ $l - 18s + 162 = 0$ and $l - 15s + 120 = 0$

On solving the above two equations, we have

$l = 90$ m

Boats and Streams

- If the boat which is going in the same direction, then relative speed of the boat
  = speed of boat + speed of current.
- If the boat which is going in the opposite direction, then relative speed of the boat
  = speed of boat – speed of current.
- If the speed of a boat in still water is x km/h and the speed of the stream is y km/h, then
  Downstream speed $= (x + y)$ km/h
  Upstream speed $= (x - y)$ km/h
- If the downstream speed is u km/h and upstream speed v km/h then,

  Speed of boat in still water $= \left(\frac{u+v}{2}\right)$ km/h

  Speed of stream $= \left(\frac{u-v}{2}\right)$ km/h

EXAMPLE 4 A boat goes 36 km in 4 h along the river and come back at the starting place in 6 h. What is the speed of the boat in still water?

(a) 5 km/h (b) 7.5 km/h
(c) 5.5 km/h (d) 6 km/h

Sol. (b) Speed of the boat along the

river $(x) = \frac{36}{4} = 9$ km/h

Speed of the boat opposite direction of the

river $(y) = \frac{36}{6} = 6$ km/h

$\therefore$ Speed of boat in still water $= \frac{1}{2}(x + y)$

$$= \frac{1}{2}(9 + 6) = 7.5 \text{ km/h}$$

Exam Pattern Questions

1. Speed of 1 km/h is equal to
(a) 60/1000 m/s (b) 3600/1000 m/s
(c) 1000/3600 m/s (d) 1000/60 m/s

2. A cyclist covers 12 km in an hour. What is his speed in meters per minute
(a) 100 m/min (b) 220 m/min
(c) 200 m/min (d) 300 m/min

3. A car is running at a speed of 108 km/h. What distance will it cover in 15 sec.
(a) 45 m (b) 55 m
(c) 450 m (d) 455 m

4. A train is going at a speed of 180 km/h. Its speed is
(a) 15 m/s (b) 30 m/s
(c) 40 m/s (d) 50 m/s

5. A 160 m long train pass a pole in 12 sec. Then, the speed of the train is
(a) 32 km/h (b) 48 km/h
(c) 36 km/h (d) 30 km/h

6. A 60 m long train passes a 140 m long plat form in 20 sec. Find the speed of train in km/h.
(a) 54 km/h (b) 36 km/h
(c) 72 km/h (d) 20 km/h

7. A man completes 30 km of a journey at 6 km/h and the remaining 40 km in 5 h. His average speed for whole journey is
(a) $6\frac{4}{11}$ km/h (b) 7 km/h
(c) $7\frac{1}{2}$ km/h (d) 8 km/h

8. A man covers half of his journey at 6 km/h and the remaining half at 3 km/h. His average speed is
(a) 4.5 km/h (b) 3 km/h
(c) 4 km/h (d) 9 km/h

9. Two buses, one of them takes $7\frac{1}{2}$ h to travel 300 km and another takes 9 h to travel 450 km. Find the ratio of speed of two buses.
(a) 2 : 3 (b) 4 : 3
(c) 4 : 5 (d) 8 : 9

10. A constable is 114 m behind a thief. The constable runs 21 m and the thief runs 15 m in a minute. In what time will the constable catch the thief?
(a) 17 min (b) 19 min
(c) 16 min (d) 18 min

11. A train crossed a pole in 12 sec at the speed of 72 km/h. Find the length of train.
(a) 156 m (b) 240 m
(c) 260 m (d) 300 m

12. A car covers a certain distance in 8 h. If the speed is increased by 4 km/h. This distance could be covered in $7\frac{1}{2}$ h. This distance is
(a) 420 km (b) 480 km
(c) 640 km (d) 700 km

13. If a person crosses a bridge in 10 min with the speed of 24 km/h, then the length of bridge is
(a) 1 km (b) 2 km (c) 3 km (d) 4 km

14. A train 200 m long is running at 72 km/h. In how much time will it pass a platform 200 m long?
(a) 10 s (b) 20 s (c) 400 s (d) 17 s

15. A railway officer standing on a railway bridge which is 200 m long finds that the train crosses the bridge in 19 s but himself in 9 s. Find the length of the train.
(a) 135 m (b) 180 m (c) 72 m (d) 90 m

16. A train 110 m long is running at the speed of 72 km/h to pass a 132 m long platform in how many times?
(a) 9.8 s (b) 12.1 s
(c) 12.42 s (d) 14.3 s

17. A train 700 m long is running at the speed of 72 km/h. If it crosses a tunnel in 1 min, then the length of the tunnel is
(a) 650 m (b) 500 m
(c) 550 m (d) 700 m

18. Two trains of length 120 m and 80 m are running in the same direction with velocities of 40 km/h and 50 km/h respectively. The time taken by them to cross each other is
(a) 60 s (b) 75 s (c) 72 s (d) 80 s

19. A 180 m long train is running at the speed of 60 km/h will cross a pole in
(a) 10.0 sec (b) 10.8 sec
(c) 11.0 sec (d) 9.5 sec

20. An aeroplane covers a certain distance at a speed of 400 km/h in 6 h. To cover the same distance in 5 h, it must travel at a speed of
(a) 500 km/h (b) 600 km/h
(c) 420 km/h (d) 480 km/h

21. If a train runs at 40 km/h, it reaches its destination late by 11 min. But, if it runs at 50 km/h, it is late by 5 min only. The correct time for the train to complete its journey is
(a) 15 min (b) 21 min
(c) 13 min (d) 19 min

22. If the speed of a train is increased by 5 km/h from its normal speed it would have taken 2 h less to cover 300 km. What is its normal speed?
(a) 20 km/h (b) 25 km/h
(c) 30 km/h (d) 45 km/h

23. A 200 m long train crosses a platform of double its length in 36 s. The speed of the train is
(a) 60 km/h (b) 48 km/h
(c) 64 km/h (d) 66 km/h

24. A train 270 m long is moving at a speed of 25 km/h. It will cross a man coming from the opposite direction at 2 km/h in
(a) 36 s (b) 32 s (c) 28 s (d) 24 s

25. A train running at 36 km/h takes 10 s to pass a telegraph pole. How long would it take to cross a platform 110 m long?
(a) 24 s (b) 31 s (c) 21 s (d) 33 s

26. A train running at a uniform speed crosses a 122 m long platform in 17 s and a 210 m long bridge in 25 s. The speed of the train is
(a) 46.5 km/h (b) 37.5 km/h
(c) 37.6 km/h (d) 39.6 km/h

27. A train is moving at a speed of 132 km/h. If the length of the train is 110 m, how long will it take to cross a railway platform 165 m long?
(a) 7.5 s (b) 15 s (c) 10 s (d) 5 s

28. A train crosses a platform 100 m long in 60 s at a speed of 45 km/h. The time taken by the train to cross an electric pole is
(a) 8 s (b) 52 s (c) 1 min (d) 40 s

29. Two trains 105 m and 90 m long run at the speeds of 45 km/h and 72 km/h respectively in opposite directions on parallel tracks. How much time do they take to cross each other?
(a) 5 s (b) 6 s (c) 7 s (d) 8 s

30. A boatman can row his boat at a speed of 8 km/h in still water. If a river flows at a speed of 2 km/h, then how long will the boatman take to row his boat 1200 m with the direction of the current?
(a) 7.2 min (b) 7.4 min (c) 7.6 min (d) 7.8 min

31. A motor boat takes 2 h to travel a distance of 9 km down the current and it takes 6 h to travel the same distance against the current. The speed of the boat in still water and that of the current (in km/h) respectively are
(a) 3, 2 (b) 3.5, 2.5
(c) 3, 1.5 (d) 3, 1

32. A boatman takes twice a long to row a distance against the stream as to row the same distance with the stream. Find the ratio of speed of the boat in still water and the stream.
(a) 2 : 1 (b) 3 : 1 (c) 1 : 2 (d) 1 : 3

33. A person can row $7\frac{1}{2}$ km/h in still water and he finds that it takes him twice as long to row up as to row down the river. The speed of the stream is
(a) 2 km/h (b) 3 km/h
(c) $2\frac{1}{2}$ km/h (d) $3\frac{1}{2}$ km/h

34. A boat travels 24 km upstream is 6 h and 20 km downstream in 4 h. Then, the speed of boat in still water and the speed of water current are respectively
(a) 4 km/h and 3 km/h
(b) 4.5 km/h and 0.5 km/h
(c) 4 km/h and 2 km/h
(d) 5 km/h and 2 km/h

Answers

1 *(c)*	2 *(c)*	3 *(c)*	4 *(d)*	5 *(b)*	6 *(b)*	7 *(b)*	8 *(c)*	9 *(c)*	10 *(b)*
11 *(b)*	12 *(b)*	13 *(d)*	14 *(b)*	15 *(b)*	16 *(b)*	17 *(b)*	18 *(c)*	19 *(b)*	20 *(d)*
21 *(d)*	22 *(b)*	23 *(a)*	24 *(a)*	25 *(c)*	26 *(d)*	27 *(a)*	28 *(b)*	29 *(b)*	30 *(a)*
31 *(c)*	32 *(b)*	33 *(c)*	34 *(b)*						

Solutions

1. (c) 1 km/h $= \frac{1 \times 1000}{60 \times 60}$ m/s

[$\because$ 1 km = 1000 m and 1h = 60 × 60sec]

$= \frac{1000}{3600}$ m/s

2. (c) Speed $= \frac{\text{Distance}}{\text{Time}} = \frac{12}{1}$ km/h

$= \frac{12 \times 1000}{60}$ m/min

[$\because$ 1 km = 1000 m, 1 h = 60 min]

= 200 m/min

3. (c) Speed of car = 108 km/h

$= 108 \times \frac{5}{18}$ m/s = 30 m/s

$\therefore$ Distance = Speed × time

= 30 × 15 = 450 m.

4. (c) 180 km/h

$= \left(180 \times \frac{5}{18}\right)$ m/s = 50 m/s

5. (b) Speed of train $= \frac{\text{Distance}}{\text{Time}}$

$= \frac{160}{12}$ m/s

[$\because$ distance = length of train]

$= \frac{160}{12} \times \frac{18}{5}$ km/h = 48 km/h

6. (b) Speed of train $= \frac{\text{Distance}}{\text{Time}}$

$= \frac{\text{Length of train} + \text{Length of platform}}{\text{Time}}$

$= \frac{60 + 140}{20}$ m/s $= \frac{200}{20} \times \frac{18}{5} = 36$ km/h

10. (b) (21 – 15) = 6 m is covered in 1 min.

114 m will be covered in

$\left(\frac{1}{6} \times 114\right)$ min = 19 min

11. (b) Speed of train

= 72 km/h $= 72 \times \frac{5}{18}$ m/s

= 20 m/s

$\because$ Time $= \frac{\text{Distance}}{\text{Speed}}$

$\Rightarrow 12 = \frac{\text{Length of train}}{20}$

$\Rightarrow$ Length of train = 240 m

12. (b) Let the required distance be x km.

Then, $\frac{x}{15/2} - \frac{x}{8} = 4$

$\Rightarrow \frac{2x}{15} - \frac{x}{8} = 4$

$\Rightarrow 16x - 15x = 480$

$\Rightarrow x = 480$

13. (d) Let length of bridge

$= x$ km

Time = 10 min $= \frac{10}{60}$ h

$\therefore$ Speed $= \frac{\text{Distance}}{\text{Time}}$

$\Rightarrow 24 = \frac{x}{10/60}$

$\Rightarrow x = 24 \times \frac{10}{60} = 4$ km

15. (b) Let length of train $= x$ m

According to the question,

Speed $= \frac{x + 200}{19}$ ...(i)

and Speed $= \frac{x}{9}$ ...(ii)

From Eqs. (i) and (ii), we get

$\frac{x}{9} = \frac{x + 200}{19}$

$\Rightarrow 19x - 9x = 1800$

$\Rightarrow 10x = 1800$

$\Rightarrow x = 180$ m

Hence, length of train is 180 m.

16. (b) Speed of the train

= 72 km/h

$= 72 \times \frac{5}{18}$ m/s = 20 m/s

$\therefore$ Required time $= \frac{110 + 132}{20}$

$= \frac{242}{20} = 12.1$ s

17. (b) Speed = $72 \times \frac{5}{18} = 20$ m/s

Let the length of tunnel be x m.

Then, $\frac{700 + x}{20} = 60$

$700 + x = 1200 \Rightarrow x = 500$ m

19. (b) Time $= \frac{\text{Distance}}{\text{Speed}} = \frac{180}{60 \times \frac{5}{18}}$

$= \frac{180 \times 18}{60 \times 5} = 10.8$ s

23. (a) Length of train = 200 m

and length of platform

= 2 × 200 m = 400 m

Speed of the train $= \frac{200 + 400}{36}$

$= \frac{600}{36}$ m/s $= \frac{600}{36} \times \frac{18}{5} = 60$ km/h

27. (a) Speed of train

$= \left(132 \times \frac{5}{18}\right) = \frac{110}{3}$ m/s

Time taken to cross the platform

$= \frac{110 + 165}{110/3} = \left(\frac{275 \times 3}{110}\right)$

$= \frac{15}{2}$ s = 7.5 s

32. (b) Let boatman's upstream speed = x

Then, his speed downstream

$= 2x$

$\therefore$ (Speed in still water) : (Speed of stream)

$= \left(\frac{2x + x}{2}\right) : \left(\frac{2x - x}{2}\right)$

$= \frac{3x}{2} : \frac{x}{2} = 3 : 1$

34. (b) Boat's upstream speed

$= \frac{24}{6} = 4$ km/h

Boat's downstream speed

$= \frac{20}{4} = 5$ km/h

$\therefore$ Boat's speed in still water

$= \frac{5 + 4}{2} = 4.5$ km/h

$\therefore$ Speed of the current

$= \frac{5 - 4}{2} = 0.5$ km/h

Chapter 15 Problems Based on Ages

Age is defined as a period of time that a person has lived or a thing has existed. Age is measured in **months**, **years**, **decades** and so on.

EXAMPLE 1 A father is 30 yr older than his son. After 5 yr father will be 4 times his son then present age of father is

(a) 30 yr (b) 35 yr

(c) 40 yr (d) 45 yr

Sol. (b) Let present age son's = x

$\therefore$ Present age father's = $x + 30$

According to the question,

$$x + 30 + 5 = 4(x + 5)$$
$$x + 35 = 4x + 20$$
$$\Rightarrow \quad 3x = 15$$
$$\Rightarrow \quad x = 5$$

$\therefore$ Present age father's = $5 + 30 = 35$ yr.

EXAMPLE 2 The ratio of the ages of A and B at present is 3 : 1. Four years earlier, the ratio was 4 : 1. Find the present age of A.

(a) 36 yr (b) 40 yr

(c) 38 yr (d) 42 yr

Sol. (a) Let the present ages of A and B be $3x$ yr and x yr, respectively.

Now, 4 yr ago, age of $A = (3x - 4)$ yr

and age of $B = (x - 4)$ yr

According to the question,

$$\frac{3x-4}{x-4} = \frac{4}{1} \Rightarrow 3x - 4 = 4x - 16$$
$$\Rightarrow \quad 4x - 3x = -4 + 16$$
$$\Rightarrow \quad x = 12$$

$\therefore$ Present age of $A = 3x = 3 \times 12 = 36$ yr

EXAMPLE 3 There is a difference of 30 yr between the ages of two persons. Five years ago the age of older person was seven times that of the younger person. The present age of older person is

(a) 40 yr (b) 35 yr

(c) 55 yr (d) 30 yr

Sol. (a) Let age of older person = x

$\therefore$ Age of younger person = $x - 30$

According to the question,

$$x - 5 = 7(x - 30 - 5)$$
$$\Rightarrow \quad x - 5 = 7(x - 35)$$
$$\Rightarrow \quad x - 5 = 7x - 245$$
$$\Rightarrow \quad 6x = 240$$
$$\Rightarrow \quad x = \frac{240}{6}$$
$$= 40 \text{ yr.}$$

EXAMPLE 4 At present, the ratio of the ages of Maya and Chhaya is 6 : 5 and fifteen years from now, the ratio will get changed to 9 : 8. Find the present age of Maya.

(a) 25 yr (b) 30 yr (c) 32 yr (d) 28 yr

Sol. (b) Let the present ages of Maya and Chhaya be $6x$ yr and $5x$ yr, respectively.

According to the question,

After 15 yr, $\frac{6x+15}{5x+15} = \frac{9}{8}$

$$\Rightarrow \quad 48x + 120 = 45x + 135$$
$$\Rightarrow \quad 3x = 15$$
$$\Rightarrow \quad x = 5$$

Hence, present age of Maya $= 5 \times 6 = 30$ yr

Exam Pattern Questions

1. A father is nine times as old as his son and the mother is eight times as old as the son. The sum of the father's and the mother's age is 51 yr. What is the age of the son?
(a) 7 yr (b) 5 yr
(c) 4 yr (d) 3 yr

2. A father's age is three times the sum of the ages of his two children, but 20 yr hence his age will be equal to the sum of their ages. Then, the father's age is
(a) 30 yr (b) 40 yr
(c) 35 yr (d) 45 yr

3. The average of the present ages of Sachin and Saurabh is 36 yr. If Sachin is 8 yr older than Saurabh, what is the Saurabh's present age?
(a) 30 yr (b) 34 yr (c) 32 yr (d) 40 yr

4. Sona's mother is 4 times to Sona. She will remain 3 times after 5 yr to her daughter then find the age of Sona's mother.
(a) 35 yr (b) 45 yr
(c) 40 yr (d) 30 yr

5. The ratio of Smita's age to her mother is 3 : 7 respectively and the difference in their ages is 32 yr. What will be the ratio of their ages 4 yr hence?
(a) 4 : 19 (b) 5 : 14
(c) 3 : 20 (d) 7 : 15

6. Raman's age is $\frac{1}{3}$ of his father's age. The sum of their age is 60 yr. What is the age of Raman?
(a) 15 yr (b) 25 yr
(c) 30 yr (d) 35 yr

7. The ratio between the present ages of Indira and Lizzy is 3 : 8, respectively. After 8 yr, Indira's age will be 20 yr. What was Lizzy's age 5 yr ago?
(a) 37 yr (b) 27 yr
(c) 28 yr (d) 38 yr

8. Two years hence, the respective ratio between *A*'s age at that time and *B*'s age at that time will be 6 : 5. *A*'s age thirteen years ago was half of *B*'s present age. What is *A*'s present age?
(a) 16 yr (b) 40 yr
(c) 28 yr (d) 22 yr

9. The ratio between the present ages of *A* and *B* is 2 : 3 respectively. *B*'s age sixteen years hence will be twice of *A*'s age four years hence. What is the difference between the present ages of *A* and *B*?
(a) 6 yr (b) 12 yr
(c) 8 yr (d) 4 yr

10. The sum of ages of a mother and her son is 45 yr. Five year ago the product of their ages was four times the mother age at that time. The present age of mother and son respectively are
(a) 25 yr, 20 yr
(b) 35 yr, 5 yr
(c) 36 yr, 9 yr
(d) 40 yr, 5 yr

11. At present, Ami's age is twice Rio's age and Cami is two years older than Ami. Two years ago, the respective ratio between Rio's age at that time and Cami's age at that time was 4 : 9. What will be Ami's age after four years?
(a) 40 yr (b) 30 yr
(c) 42 yr (d) 36 yr

Answers

1 *(d)*	2 *(a)*	3 *(c)*	4 *(c)*	5 *(d)*	6 *(a)*	7 *(b)*	8 *(d)*	9 *(c)*	10 *(c)*
11 *(a)*									

Solutions

1. (d) Let the present age of the son be x yr.
Then, present age of father
$= 9x$ yr
and present age of mother
$= 8x$ yr
Now, according to the question,
$9x + 8x = 51 \Rightarrow 17x = 51$
$\Rightarrow \quad x = 3$ yr

2. (a) Let the father's present age be x yr and present age of his children be a and b yr.
Then, according to the question,
$\therefore \quad (a + b) = \frac{x}{3}$
and $(a + b) + 20 + 20 = x + 20$
$\Rightarrow \frac{x}{3} + 20 = x \Rightarrow \frac{2x}{3} = 20$
$\Rightarrow \quad x = 10 \times 3 = 30$
Hence, the father's age is 30 yr.

3. (c) $\because$ Total age of Sachin and Saurabh $= 36 \times 2 = 72$ yr
Let age of Saurabh $= x$ yr
Then, age of Sachin $= (x + 8)$ yr
According to the question,
$x + x + 8 = 72$
$\Rightarrow \quad 2x = 64$
$\therefore \quad x = 32$ yr

4. (c) Let present age of Sona's
$= x$ yr
$\therefore$ Age of Sona's mother
$= 4x$ yr
According to the question,
$4x + 5 = 3(x + 5)$
$\Rightarrow 4x + 5 = 3x + 15$
$\Rightarrow \quad x = 10$ yr
$\therefore$ Age of Sona's mother
$= 4 \times 10 = 40$ yr

5. (d) Let Smita's and his mother's ages are $3x$ and $7x$ respectively.
According to the question,
$7x - 3x = 32$
$\Rightarrow \quad 4x = 32 \Rightarrow x = 8$
$\therefore$ Required ratio
$= \frac{3x + 4}{7x + 4} = \frac{3 \times 8 + 4}{7 \times 8 + 4}$
$= \frac{24 + 4}{56 + 4} = \frac{28}{60} = \frac{7}{15} = 7 : 15$

6. (a) Let age father's $= x$ yr
$\therefore$ Raman's age $= \frac{x}{3}$ yr
According to the question,
$x + \frac{R}{3} = 60$
$\Rightarrow \quad \frac{3x + R}{3} = 60$
$\Rightarrow \quad 4x = 60 \times 3$
$\Rightarrow \quad x = \frac{60 \times 3}{4} = 45$ yr
$\therefore$ Raman's age
$= \frac{45}{3}$ yr $= 15$ yr.

7. (b) Let present ages of Indira and Lizzy be $3x$ yr and $8x$ yr, respectively.
Then, $3x + 8 = 20$
$\Rightarrow \quad 3x = 12$
$\Rightarrow \quad x = 4$
Hence, Lizzy's required age
$= 8x - 5 = 32 - 5 = 27$ yr

8. (d) Let the present ages of A and B be x yr and y yr, respectively.
According to the question,
$\frac{x + 2}{y + 2} = \frac{6}{5} \Rightarrow 5x + 10 = 6y + 12$
$\Rightarrow \quad 5x - 6y = 12 - 10$
$\Rightarrow \quad 5x - 6y = 2$
$\Rightarrow \quad 5x - 2 = 6y$
$\Rightarrow \quad y = \frac{5x - 2}{6} \quad \ldots(i)$
$x - 13 = \frac{1}{2}y$
$\Rightarrow \quad x = \frac{1}{2}y + 13$
$\Rightarrow \quad 2x = y + 26$
$\Rightarrow \quad 2x = \frac{5x - 2}{6} + 26$
$\left[\because y = \frac{5x - 2}{6}\right]$
$\Rightarrow \quad 12x = 5x - 2 + 156$
$\Rightarrow \quad 12x - 5x = 154$
$\Rightarrow \quad 7x = 154$
$\Rightarrow \quad x = 22$
Thus, the present age of A is 22 yr.

9. (c) Let the present ages of A and B be x yr and y yr.
Then, according to the question,
$\frac{x}{y} = \frac{2}{3} \Rightarrow 3x = 2y$
and $\frac{x + 4}{y + 16} = \frac{1}{2}$
$\Rightarrow \quad 2x + 8 = y + 16$
$\Rightarrow \quad 2x = y + 8$
$\Rightarrow \quad 2x = \frac{3x}{2} + 8$
$\Rightarrow \quad 4x - 3x = 16 \Rightarrow x = 16$
$\therefore$ A's present age $= 16$ yr
and B's present age
$y = \frac{3x}{2} = \frac{3 \times 16}{2} = 24$ yr
$\therefore$ Difference of present ages of A and $B = 24 - 16 = 8$ yr

10. (c) Let age of mother and her son are x and y yr respectively.
Ist condition, $x + y = 45 \ldots$ (i)
IInd condition,
$(x - 5)(y - 5) = 4(x - 5)$
$\Rightarrow \quad y - 5 = 4$
$\Rightarrow \quad y = 4 + 5 = 9$
From Eq. (i) $x + 9 = 45$
$\Rightarrow x + 45 - 9 = 36$ yr
Hence, age of mother and her son are 36 yr and 9 yr.

11. (a) Let Ami's present age $= x$ yr
Rio's present age $= y$ yr
and Cami's present age $= z$ yr
According to the question,
$x = 2y$ and $z = (x + 2)$
Also, $\frac{y - 2}{z - 2} = \frac{4}{9}$
$\Rightarrow \quad \frac{\left(\frac{x}{2} - 2\right)}{(x + 2) - 2} = \frac{4}{9}$
$\Rightarrow \quad \frac{x - 4}{2x} = \frac{4}{9}$
$\Rightarrow \quad 9x - 36 = 8x$
$\Rightarrow \quad 9x - 8x = 36$
$\Rightarrow \quad x = 36$
$\therefore$ Ami's present age $= 36$ yr
and Ami's age after 4 yr
$= 36 + 4 = 40$ yr

Chapter 16 Mensuration

Plane figure A plane figure is a two dimensional space, in which we find out the length, breadth of different figure such as triangle, rectangle, square etc.

Area Area is the total space covered by the boundary of a two dimensional figure. It always measure in square units.

Perimeter The sum of sides of any enclosed figure is called the perimeter of the figure.

Area and Perimeter of plane figures

S.No.	Name of Plane Figure	Figure	Perimeter	Area (A)
1.	Triangle	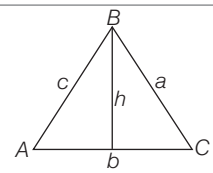	$P = a + b + c$	$A = \frac{1}{2} \times$ base $\times$ height perpendicular on that side) $= \sqrt{s(s-a)(s-b)(s-c)}$ This is called Heron's formula, where $s = \frac{a+b+c}{2}$
2.	Right Angled Triangle	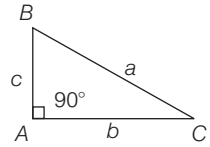	$P = a + b + c$	$A = \frac{1}{2}$ product of two perpendicular sides $= \frac{1}{2} \times b \times c$
3.	Isosceles Triangle	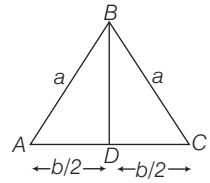	$P = 2a + b$	$A = \frac{b}{4}\sqrt{4a^2 - b^2}$
4.	Equilateral Triangle	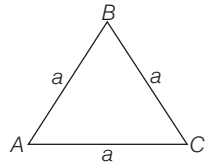 a is length of each side	$P = 3a$	$A = \frac{\sqrt{3}}{4}(\text{side})^2 = \frac{\sqrt{3}}{4}a^2$
5.	Any Quadrilateral	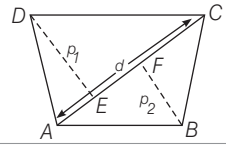	$P = AB + BC + CD + DA$	$A = \frac{1}{2} \times d \times (p_1 + p_2)$

S.No.	Name of Plane Figure	Figure	Perimeter	Area (A)
6.	Parallelogram	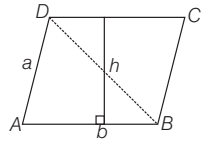	$P = 2(a + b)$	$A = b \times h$
7.	Rectangle	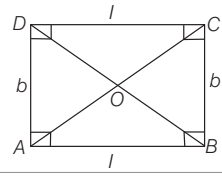	$P = 2(l + b)$	$A = l \times b$
8.	Square	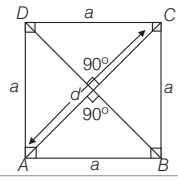	$P = 4a = 2d\sqrt{2}$	$A = a^2$
9.	Rhombus	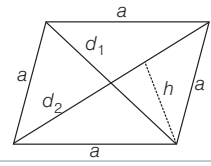	$P = 4a = 2\sqrt{d_1^2 + d_2^2}$	$A = \frac{1}{2} \times d_1 \times d_2$
10.	Trapezium	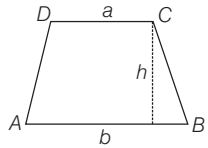	$P = a + b + AD + BC$	$A = \frac{1}{2}(a + b) \times h$
11.	Regular Polygon	That figure which is covered by more than two equal sides.	Sum of all sides.	$\frac{na^2}{4}\cot\frac{\pi}{n}$, where n is the numbers of sides and a is the length of side.
12.	Circle	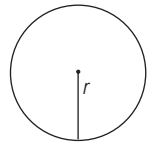	Perimeter/ Circumference $P = 2\pi r$	$A = \pi r^2$
13.	Semi-circle	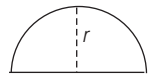	$P = \pi r + 2r$	$A = \frac{\pi r^2}{2}$
14.	Sector of circle	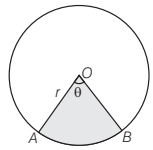	$P = AO + \overline{AB} + BO$	$A = \frac{1}{2} \times r \times$ arc of $AB = \frac{\pi r^2 \theta}{360°}$

S.No.	Name of Plane Figure	Figure	Perimeter	Area (A)
15.	Segment of circle	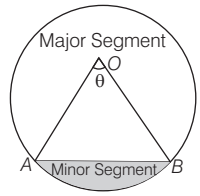		Area of minor segment, $A_1 = \frac{r^2}{2}\left[\frac{\theta\pi}{180°} - \sin\theta\right]$ Area of major segment, $A_2 = \frac{r^2}{2}\left[\frac{(360° - \theta)n}{180°} + \sin\theta\right]$

Note Sum of inner angles of a polygon $= (2n - 4) \times 90$, where n are the number of sides of polygon.

EXAMPLE 1 Find the area of a triangle whose sides are 9 cm, 12 cm and 15 cm.

(a) 52 cm^2 (b) 54 cm^2
(c) 56 cm^2 (d) None of these

Sol. (b) Here, $s = \frac{9 + 12 + 15}{2} = 18$ cm

$$\text{Area} = \sqrt{s(s-a)(s-b)(s-c)}$$
$$= \sqrt{18(18-9)(18-12)(18-15)}$$
$$= \sqrt{18 \times 9 \times 6 \times 3} = 54 \text{ cm}^2$$

EXAMPLE 2 Find the perimeter of an equilateral triangle whose area is $4\sqrt{3}$ cm^2.

(a) 12 cm (b) 13 cm (c) 15 cm (d) 18 cm

Sol. (a) Now, area $= \frac{\sqrt{3}}{4}(\text{side})^2$

$\therefore \quad \frac{\sqrt{3}}{4}(\text{side})^2 = 4\sqrt{3} \Rightarrow (\text{side})^2 = 16$

$\Rightarrow \quad$ side $= 4$ cm

$\therefore$ Perimeter of equilateral triangle

$= 3 \times \text{side} = 3 \times 4 = 12$ cm

EXAMPLE 3 Area of a rectangular ground is 12500 m^2. Its length is 125 m. Its perimeter is

(a) 450 m (b) 100 m (c) 900 m (d) 1250 m

Sol. (a) Area of rectangular ground

$= \text{length} \times \text{breadth}$

$\Rightarrow \quad 12500 = 125 \times \text{breadth}$

$\Rightarrow \quad \text{breadth} = \frac{12500}{125} = 100$ m

$\therefore$ Perimeter of rectangular ground

$= 2$ (length + breadth)

$= 2(125 + 100) = 2 \times 225 = 450$ m

EXAMPLE 4 The perimeter of a rhombus is 146 cm and one of its diagonal is 55 cm. Find the other diagonal and the area of the rhombus.

(a) 46 cm (b) 47 cm
(c) 48 cm (d) None of these

Sol. (c) $\because$ Perimeter of a rhombus,

$$P = 2\sqrt{d_1^2 + d_2^2}$$

$\Rightarrow \quad 146 = 2\sqrt{(55)^2 + (d_2)^2}$

$\Rightarrow \quad (73)^2 = 3025 + d_2^2$

$\Rightarrow \quad d_2 = \sqrt{5329 - 3025} = \sqrt{2304} = 48$ cm

Solid Figure A solid figure is a three dimensional space, in which we find out the length, breadth and height of different figures such as cuboid, cylinder, cone etc.

Volume The amount of space occupied by the three dimensional figure (object) is called volume. It is always measure in cubic unit.

Surface Area The sum of the areas of all the surfaces of the figure (object) is called surface area. It is always measure in square unit.

Volume and Surface Area of Solid Figures

Name of Solid Figure	Figure	Area Curved (C)/Lateral	Base area (B)	Total Surface Area	Volume (V)
1. Cuboid (rectangular solid)	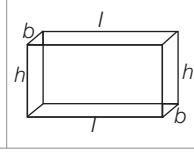	$2(bh + lh)$	lb	$2(bh + lh + lb)$	$l \times b \times h$

	Name of Solid Figure	Figure	Area Curved (C)/Lateral	Base area (B)	Total Surface Area	Volume (V)
2.	Cube	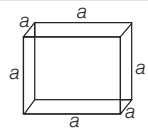	$4a^2$	a^2	$6a^2$	a^3
3.	Cylinder	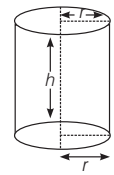	$2\pi rh$	πr^2	$2\pi r(h + r)$	$\pi r^2 h$
4.	Hollow Cylinder	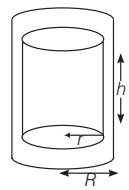	$2\pi(R + r)h$	$\pi(R^2 - r^2)$	$\pi(R^2 - r^2)h$	$\pi h(R_1^2 - r_2^2)$
5.	Cone (Right Circular)	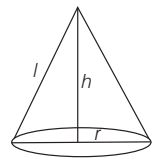	πrl where, $l = \sqrt{h^2 + r^2}$	πr^2	$\pi r(l + r)$	$\frac{1}{3}$(base area) × altitude or $\frac{1}{3}\pi r^2 \times h$
6.	Frustum of cone	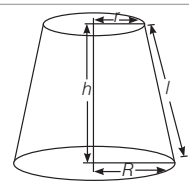	$\pi(R + r)l$	$\pi(R)^2$	$\pi[(r + R)l + r^2 + R^2]$	$\frac{\pi h}{3}(r^2 + R^2 + rR)$
7.	Sphere	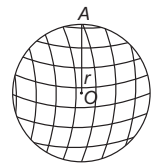	$4\pi r^2$	–	$4\pi r^2$	$\frac{4}{3}\pi r^3$
8.	Hollow Sphere (Shell)	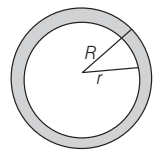	$4\pi(r^2 + R^2)$	–	$4\pi(r^2 + R)$	$\frac{4}{3}\pi(R^3 - r^3)$
9.	Hemisphere	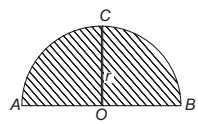	$2\pi r^2$	πr^2	$3\pi r^2$	$\frac{2}{3}\pi r^3$

EXAMPLE 5 How many 6 m cubes can be cut from a cuboid measuring 36 m× 15 m× 8 m ?

(a) 20 cubes (b) 18 cubes
(c) 17 cubes (d) 15 cubes

Sol. (*a*) Volume of given cuboid = $36 \times 15 \times 8$ m^3

Volume of the cube = $6 \times 6 \times 6$ m^3

$\therefore$ Number of cubes that can be cut from the cuboid

$$= \frac{\text{Volume of the cuboid}}{\text{Volume of the cube}}$$

$$= \frac{36 \times 15 \times 8}{6 \times 6 \times 6} = 20 \text{ cubes}$$

EXAMPLE 6 The volume of a cylinder is 448 π cm^3 and height 7 cm. Find its lateral surface area and total surface area.

(a) 352 cm^2, 754.286 cm^2 (b) 353 cm^2, 758.30 cm^2
(c) 352 cm^2, 756 cm^2 (d) None of these

Sol. (*a*) Volume of the cylinder = 448 π cm^3

Height of the cylinder = 7 cm

Let radius of cylinder be '*r*'.

Since, volume of cylinder = 448 π

$\therefore \quad \pi r^2 h = 448\,\pi$

$\Rightarrow \quad r^2 = \dfrac{448\,\pi}{h\pi} = \dfrac{448}{7} = 64 \Rightarrow r = 8$ cm

$\therefore$ Curved surface area of the cylinder

$$= 2\pi rh = 2 \times \frac{22}{7} \times 8 \times 7 = 352 \text{ cm}^2$$

Total surface area of the cylinder

$$= 2\pi r\,(h + r)$$

$$= 2 \times \frac{22}{7} \times 8 \times (7 + 8)$$

$$= 2 \times \frac{22}{7} \times 8 \times 15 = 754.286 \text{ cm}^2$$

EXAMPLE 7 A hollow cylindrical pipe is made of iron. Its external and internal radii are 8 cm and 7 cm respectively and it is 35 cm long. If 1 cm^3 iron weight 8 g, then the weight of the pipe is

(a) 13.25 kg (b) 13.2 kg
(c) 13.26 kg (d) 13.21 kg

Sol. (*b*) Here, $r = 7$ cm, $R = 8$ cm, $h = 35$ cm

$\therefore$ Volume of material = $\pi(R^2 - r^2)h$

$$= \frac{22}{7}(8 + 7)(8 - 7) \times 35 \text{ cm}^3$$

$$= 1650 \text{ cm}^3$$

$\therefore$ Weight of material = 1650×8 g

$= 13200$ g $= 13.2$ kg

EXAMPLE 8 The radius and vertical height of a cone are 5 cm and 12 cm, respectively. Find its lateral surface area.

(a) 204.3 cm^2 (b) 205.56 cm^2
(c) 203.56 cm^2 (d) None of these

Sol. (*a*) Radius of cone (r) = 5 cm

Height of cone (h) = 12 cm

Slant height (l) $= \sqrt{r^2 + h^2}$

$$= \sqrt{5^2 + 12^2}$$

$$= \sqrt{169} = 13 \text{ cm}$$

$\therefore$ Lateral surface area = $\pi r l$

$$= \frac{22}{7} \times 5 \times 13$$

$$= \frac{1430}{7} = 204.3 \text{ cm}^2$$

EXAMPLE 9 How many balls each of radius 2 cm can be made by melting a big ball whose radius is 8 cm?

(a) 62 (b) 63 (c) 64 (d) 61

Sol. (*c*) Radius of big ball (R) = 8 cm

$\therefore$ Volume of big ball $= \dfrac{4}{3}\pi R^3 = \dfrac{4}{3}\,\pi\,(8)^3$

Radius of small ball (r) = 2 cm

$\therefore$ Volume of small ball $= \dfrac{4}{3}\,\pi\,(2)^3$

$\therefore$ Required number of balls

$$= \frac{\text{Volume of big ball}}{\text{Volume of small ball}} = \frac{\frac{4}{3}\,\pi\,(8)^3}{\frac{4}{3}\,\pi\,(2)^3} = \frac{8 \times 8 \times 8}{2 \times 2 \times 2}$$

$= 64$

Exam Pattern Questions

Area and Perimeter

1. The length of the sides of a triangle are in the ratio 3 : 4 : 5 and its perimeter is 144 cm. The area of the triangle is
(a) 684 cm^2 (b) 664 cm^2
(c) 764 cm^2 (d) 864 cm^2

2. The area of an isosceles triangle, each of whose equal sides is 13 cm and base 24 cm, is
(a) 60 cm^2 (b) 55 cm^2 (c) 50 cm^2 (d) 40 cm^2

3. The difference between the sides at right angle in a right angled triangle is 14 cm. The area of the triangle is 120 cm^2. The perimeter of the triangle is
(a) 68 cm (b) 64 cm (c) 60 cm (d) 58 cm

4. The fencing required to fence two sides of a square field of area 4.84 m^2 is
(a) 4.6 m (b) 4.5 m (c) 4.4 m (d) 4.3 m

5. The difference between the length and breadth of a rectangle is 23 m. If its perimeter is 206 m, then its area is
(a) 1520 m^2 (b) 2420 m^2
(c) 2480 m^2 (d) 2520 m^2

6. The cost of levelling a rectangular ground at ₹ 1.25 per m^2 is ₹ 900. If the length of the ground is 30 m, then the width is
(a) 6 m (b) 18 m (c) 24 m (d) 36 m

7. The length of a rectangle is 4 cm more than the breadth, should the length and breadth be increased by 3 cm, the area increase by 81 square cm. What is the length and breadth of the rectangle?
(a) 15, 10 cm (b) 14, 10 cm
(c) 10, 5 cm (d) None of these

8. Find the area of a play ground of 300 m length and 200 m breadth.
(a) 5000 m (b) 60000 m^2
(c) 10000 m^2 (d) 60000 m^3

9. The area of a rhombus whose one side and one diagonal measure 20 cm and 24 cm respectively is
(a) 364 cm^2 (b) 374 cm^2 (c) 384 cm^2 (d) 394 cm^2

10. The perimeter of a rectangular field is 480 m. The ratio between its length and breadth is 5 : 3. What is the area of the field?
(a) 7200 m^2 (b) 13500 m^2
(c) 15000 m^2 (d) 54000 m^2

11. If the perimeter of a square 16 cm, then the area of the square is
(a) 8 cm^2 (b) 16 cm^2 (c) 32 cm^2 (d) 64 cm^2

12. If the diagonal of a rectangle 13 cm and its perimeter 34 cm, then its area will be
(a) 442 cm^2 (b) 260 cm^2
(c) 60 cm^2 (d) 20 cm^2

13. The diagonal of a square is 6 cm. Its area (in cm^2) is
(a) 18 (b) 15 (c) 9 (d) 12

14. If the diameter of a semi-circular protactor is 14 cm, then find its perimeter (take $\pi = \frac{22}{7}$)
(a) 28 (b) 30 (c) 32 (d) 36

15. The area of the sector of a circle of radius 6 cm and length of the arc of the sector as 22 cm is
(a) 36 cm^2 (b) 66 cm^2
(c) 60 cm^2 (d) 18 cm^2

16. The area of the circle whose circumference is equal to the perimeter of a square of side 11 cm is
(a) 154 cm^2 (b) 144 cm^2
(c) 134 cm^2 (d) 124 cm^2

17. A field is in the form of a circle. The cost of plough the field at ₹ 1.50 per m^2 is ₹ 5775. The cost of fencing the field at ₹ 8.50 per m is
(a) ₹ 1870 (b) ₹ 2870
(c) ₹ 1970 (d) ₹ 2970

18. A bicycle wheel makes 5000 revolutions in moving 11 km. The diameter of the wheel is
(a) 50 cm (b) 60 cm (c) 70 cm (d) 80 cm

19. The ratio of radii of two circles is 3 : 5, then the ratio of their area will be
(a) 5 : 3 (b) 9 : 25
(c) 25 : 9 (d) None of these

20. A chord of a circle of radius 6 cm subtends an angle of 60° at the centre of the circle. The area of the minor segment is (use $\pi = 3.14$)
(a) 6.54 cm^2 (b) 0.327 cm^2
(c) 7.25 cm^2 (d) 3.27 cm^2

21. Find the area of regular hexagon whose each side is 6 m.
(a) $27\sqrt{3} m^2$ (b) $54\sqrt{3}\ m^2$
(c) $108\sqrt{3}\ m^2$ (d) $124\sqrt{3}\ m^2$

Volume and Surface Area

22. The surface area of a cube is 486 sq m, then its volume is
(a) 729 m^3 (b) 781 m^3 (c) 625 m^3 (d) 879 m^3

23. The length of the diagonal of a cube of side length 2 cm is
(a) $2\sqrt{3}$ cm (b) $2\sqrt{2}$ cm
(c) $3\sqrt{2}$ cm (d) $\sqrt{2}$ cm

24. Find the volume of a cube whose surface area is 726 m^2.
(a) 1300 m^3 (b) 1452 m^3
(c) 1542 m^3 (d) 1331 m^3

25. A water reservoir 13 m long, 9.5 wide and 8.2 m deep. Find the cost of plastering its walls and bottom at ₹ 2.75 per sq metre.
(a) ₹ 1250.32 (b) ₹ 1307.48
(c) ₹ 1475.07 (d) ₹ 1354.38

26. The volume of a rectangular box whose area of three adjacent faces are 50 cm^2, 30 cm^2 and 20 cm^2 is
(a) 600 cm^3 (b) 1500 cm^3 (c) 173 cm^3 (d) 371 cm^3

27. The sum of the length, breadth and depth of a cuboid is 20 cm and its diagonal is $4\sqrt{5}$ cm, then its surface area is
(a) 400 cm^2 (b) 420 cm^2 (c) 300 cm^2 (d) 320 cm^2

28. Three cubes each of side 5 cm are joined end to end. What is the surface area of the resulting cuboid?
(a) 300 cm^2 (b) 350 cm^2 (c) 375 cm^2 (d) 400 cm^2

29. The perimeter of one face of a cube is 20 cm. Its volume must be
(a) 8000 cm^3 (b) 1000 cm^3 (c) 125 cm^3 (d) 400 cm^3

30. The length of the longest rod that can be placed in a room 30 m long, 24 m broad and 18 m high, is
(a) 30 m (b) $15\sqrt{2}$ m (c) $30\sqrt{2}$ m (d) 60 m

31. The maximum length of a rod, that can be kept in a rectangular box of dimension 8 cm × 6 cm × 2 cm is
(a) $2\sqrt{13}$ cm (b) $2\sqrt{14}$ cm (c) $2\sqrt{26}$ cm (d) $10\sqrt{2}$ cm

32. A rectangular block 6 cm × 12 cm × 15 cm is cut up into exact number of equal cubes. The least possible number of cubes will be
(a) 6 (b) 11 (c) 33 (d) 40

33. Three cubes of iron whose edge are 6 cm, 8 cm and 10 cm respectively are melted and formed into a single cube. The edge of new cube formed is
(a) 12 cm (b) 14 cm (c) 16 cm (d) 18 cm

34. The volume of a cube is 2744 cm^3. Its surface area is
(a) 196 cm^2 (b) 1176 cm^2 (c) 784 cm^2 (d) 588 cm^2

35. If the areas of three adjacent faces of a cuboid are x, y, z respectively, then the volume of the cuboid is
(a) xyz (b) $2xyz$ (c) $\sqrt{xyz}$ (d) $3\sqrt{xyz}$

36. The volume of the cylinder whose height is 14 cm and diameter of base 4 cm, is
(a) 167 cm^3 (b) 176 cm^3 (c) 186 cm^3 (d) 216 cm^3

37. The curved surface area of a cylinder is 1320 cm^2 and its base has diameter 21 cm, then the height of the cylinder is
(a) 10 cm (b) 20 cm (c) 22 cm (d) 25 cm

38. The curved surface area of a right circular cylinder of base radius r is obtained by multiplying its volume by
(a) $\frac{2}{r^2}$ (b) $2r^2$ (c) $\frac{2}{r}$ (d) $2r$

39. A conical tent of a diameter 24 m at the base and its height 16 m. The canvas required to make it is
(a) $\frac{5280}{7} m^2$ (b) $\frac{5180}{7} m^2$
(c) $\frac{4180}{7} m^2$ (d) $\frac{3480}{7} m^2$

40. The slant height of a right circular cone is 10 m and its height is 8 m. Find the area of its curved surface.
(a) $30\pi\ m^2$ (b) $40\pi\ m^2$ (c) $60\pi\ m^2$ (d) $80\pi\ m^2$

41. The cost of canvas required for a conical tent of height 8 m and diameter of base 12 m. At the rate of ₹ 3.50 per m^2 is
(a) ₹ 620 (b) ₹ 600 (c) ₹ 640 (d) ₹ 660

42. The radius and height of a right circular cone are in the ratio of 5 : 12 and its volume is 2512 cm^3. The slant height of the cone is
(a) 24 cm (b) 25 cm (c) 26 cm (d) 27 cm

43. A right triangle with sides 3 cm, 4 cm and 5 cm is rotated the side of 3 cm to form a cone. The volume of the cone so formed is
(a) $12\ \pi\ cm^3$ (b) $15\ \pi\ cm^3$ (c) $16\ \pi\ cm^3$ (d) $20\ \pi\ cm^3$

44. If the heights of two cones are equal and the perimeters of their bases are in the ratio 3 : 4, then the ratio of their volumes is
(a) 3 : 4 (b) 9 : 16
(c) 4 : 3 (d) 16 : 9

45. The curved surface area of a right circular cone of height 15 m and base diameter 16 m is
(a) $120\pi\ m^2$ (b) $60\pi\ m^2$ (c) $136\pi\ m^2$ (d) $68\pi\ m^2$

46. The volume of a sphere of diameter 21 cm is
(a) 4847 cm^3 (b) 4851 cm^3
(c) 1617 cm^3 (d) 5000 cm^3

47. If the volume and the surface area of a sphere are numerically equal, then its radius is
(a) 1 unit (b) 2 units
(c) 3 units (d) 4 units

48. A copper sphere of radius 3 cm is beaten and drawn into a wire of diameter 0.2 cm. The length of the wire is
(a) 9 m (b) 18 m (c) 27 m (d) 36 m

49. The surface area of two spheres are in the ratio 1 : 16. Their radii are in the ratio
(a) 16 : 1 (b) 4 : 1 (c) 1 : 4 (d) 1 : 16

50. How many spherical bullets can be made out of a cube whose edge measures 22 cm, each bullet being 1 cm in diameter.
(a) 20328 (b) 20028 (c) 30238 (d) 33028

Answers

1 (d)	2 (a)	3 (c)	4 (c)	5 (d)	6 (c)	7 (b)	8 (b)	9 (c)	10 (b)
11 (b)	12 (c)	13 (a)	14 (d)	15 (b)	16 (a)	17 (a)	18 (c)	19 (b)	20 (d)
21 (b)	22 (a)	23 (a)	24 (d)	25 (d)	26 (c)	27 (d)	28 (b)	29 (c)	30 (c)
31 (c)	32 (d)	33 (a)	34 (b)	35 (c)	36 (b)	37 (b)	38 (c)	39 (a)	40 (c)
41 (d)	42 (c)	43 (a)	44 (b)	45 (c)	46 (b)	47 (c)	48 (d)	49 (c)	50 (a)

Solutions

1.(d) Let the sides of triangle a, b and c are $3x$, $4x$ and $5x$ respectively. Then,
Perimeter of triangle = 144
$\Rightarrow \quad 3x + 4x + 5x = 144$
$\Rightarrow \quad x = 12$
$\therefore \quad a = 36\,cm,\ b = 48\,cm,$
$c = 60\,cm,$
$\therefore \quad s = \dfrac{a+b+c}{2}$
$= \dfrac{36+48+60}{2} = 72\ cm$

So, area of triangle
$= \sqrt{s(s-a)(s-b)(s-c)}$
$= \sqrt{72 \times 36 \times 24 \times 12}$
$= 72 \times 12 = 864\,cm^2$

2.(a) Let equal side of a triangle be $a = 13\,cm$ and base $b = 24\,cm$.
$\therefore$ Area of triangle
$= \dfrac{1}{4} b \sqrt{4a^2 - b^2}$
$= \dfrac{1}{4} \times 24 \times \sqrt{4 \times 169 - 24 \times 24}$
$= 60\,cm^2$

4.(c) Area of square field = a^2
$\Rightarrow a^2 = 4.8\,m^2$
$\Rightarrow a = \sqrt{4.84}$
$\Rightarrow a = 2.2\,m$
$\therefore$ Fencing of two sides of a square $= 2a = 2 \times 2.2 = 4.4\,m$

6.(c) Area of ground
$= \dfrac{\text{Total cost of levelling}}{\text{Rate}}$
$= \left(\dfrac{900}{1.25}\right) = 720\,m^2$

$\therefore$ Breadth of ground

$= \dfrac{\text{Area of ground}}{\text{Length of ground}}$

$= \dfrac{720}{30}\text{m} = 24$ m

9.

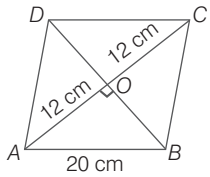

(c) In $\Delta\ AOB, OB^2 + OA^2 = AB^2$

$\Rightarrow OB^2 = 20^2 - 12^2$

$= 400 - 144 = 256$

$\Rightarrow OB = 16$ cm

$\therefore BD = 2 \times OB = 2 \times 16 = 32$ cm

$\therefore$ Area of rhombus

$= \dfrac{1}{2} \times 24 \times 32 = 384\ \text{cm}^2$

10. (b) Let the length and breadth of rectangular field $5x$ and $3x$.

$\therefore$ Perimeter of rectangular field $= 2(l + b)$

$\Rightarrow 480 = 2(5x + 3x)$

$\Rightarrow 480 = 16x$

$\Rightarrow x = 30$

$\therefore$ Area of rectangular field

$= 5x \times 3x = 5 \times 30 \times 3 \times 30$

$= 13500\ \text{m}^2$.

11. (b) Perimeter of square $= 4a$

$4a = 16$

$a = 4$ cm

$\therefore \quad a^2 = (4)^2 = 16\text{cm}^2$

$\therefore$ Area of the square $= 16\ \text{cm}^2$.

13.

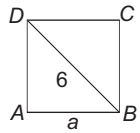

(a) Let the side of square $= a$

In square $ABCD$,

$BD = \sqrt{2} \times AB$

$\Rightarrow \quad 6 = AB\sqrt{2}$

$\Rightarrow \quad 6 = a\sqrt{2} \Rightarrow \quad a = \dfrac{6}{\sqrt{2}}$

Area $= a^2$

$\therefore \quad = \left(\dfrac{6}{\sqrt{2}}\right)^2 = \dfrac{36}{2} = 18\ \text{cm}^2$

14. (d) Radius $= \dfrac{14}{2} = 7$ cm

$\therefore$ Perimeter of semi-circular protactor

$= \pi r + 2r = \dfrac{22}{7} \times 7 + 2 \times 7$

$= 22 + 14 = 36$

15. (b)

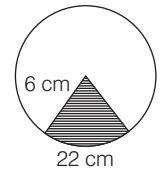

Here, radius $r = 6$ cm

$\therefore$ Area of the sector of circle

$= \dfrac{1}{2} \times r \times \text{arc} = \dfrac{1}{2} \times 6 \times 22$

$= 66\ \text{cm}^2$

16. (a) Circumference of circle

$= 4 \times 11 = 44$ cm

$\therefore \quad 2\pi r = 44$ cm

$\Rightarrow \quad r = \dfrac{44}{2\pi} = 7$ cm

$\therefore$ Area of circle

$= \pi r^2 = \dfrac{22}{7} \times 7 \times 7$

$= 154\ \text{cm}^2$

18. (c) Distance covered in one revolution

$= \dfrac{11 \times 1000 \times 100}{5000} = 220$ cm

$\therefore$ The circumference of the wheel $= 220$ cm

Let the diameter be 'd'.

Then, $\quad \pi d = 220$

$\Rightarrow \quad \dfrac{22}{7} \times d = 220$

$d = \dfrac{220 \times 7}{22} = 70$ cm

19. (b) Let the radii of two circles are r_1 and r_2

$\therefore \dfrac{r_1}{r_2} = \dfrac{3}{5}$

$\therefore \dfrac{\text{Area of Ist circle}}{\text{Area of IInd circle}} = \dfrac{\pi r_1^2}{\pi r_2^2}$

$= \left(\dfrac{r_1}{r_2}\right)^2 = \left(\dfrac{3}{5}\right)^2 = 9 : 25$

22. (a) Let side of a cube be 'a'.

Surface area of the cube $= 6a^2$

$\therefore \quad 6a^2 = 486$

$\Rightarrow \quad a^2 = \dfrac{486}{6} = 81$

$\Rightarrow \quad a = \sqrt{81} = 9$

$\therefore$ Volume of the cube $= (\text{Side})^3$

$= 9^3 = 729\ \text{m}^3$.

23. (a) $\because$ Length of diagonal of a cube $= a\sqrt{3}$

$\therefore$ Length of diagonal of cube of side 2 cm $= 2\sqrt{3}$ cm

25. (d) $l = 13$ m, $b = 9.5$ m, $h = 8.2$ m

Area of 4 walls and bottom of water reservoir

$= 2(l + b)h + lb$

$= 2(13 + 9.5) \times 8.2 + 13 \times 9.5$

$= 369 + 123.5 = 492.5\ \text{m}^2$

Cost of plaster

$= 492.5 \times 2.75 =$ ₹ 1354.38.

27. (d) Here, $l + b + h = 20$ cm

Also, $\sqrt{l^2 + b^2 + h^2} = 4\sqrt{5}$

Since, $(l + b + h)^2$

$= l^2 + b^2 + h^2 + 2\,(lb + bh + hl)$

$\therefore$ Surface area

$= 2\,(lb + bh + hl)$

$= (l + b + h)^2 - (l^2 + b^2 + h^2)$

$= (20)^2 - (4\sqrt{5})^2$

$= 400 - 80 = 320\ \text{cm}^2$

28. (b)

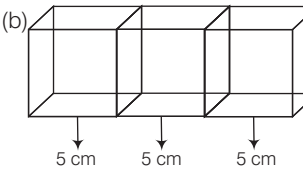

$\because$ Side of cube $a = 5$ cm (given) and length of cuboid

$l = (5 + 5 + 5) = 15$ cm,

$b = 5$ cm, $h = 5$ cm

$\therefore$ Surface area of cuboid

$= 2\,(l \times b + b \times h + l \times h)$

$= 2 \times (15 \times 5 + 5 \times 5 + 15 \times 5)$

$= 2 \times (75 + 25 + 75)$

$= 2 \times 175 = 350\ \text{cm}^2$

29. (c) Perimeter of one face of a cube = 4 × side

$= 4 \times a$ [let side = a]

$\Rightarrow$ $4a = 20$

$a = 5$ cm

Its volume = $a^3 = (5)^3 = 125\,\text{cm}^3$

30. (c) The length of longest rod = Diagonal of a room

$= \sqrt{l^2 + b^2 + h^2}$

$= \sqrt{(18)^2 + (24)^2 + (30)^2}$

$= \sqrt{324 + 576 + 900}$

$= \sqrt{1800} = 30\sqrt{2}$ m

31. (c) Maximum length of rod

$= \sqrt{l^2 + b^2 + h^2}$

$= \sqrt{64 + 36 + 4}$

$= \sqrt{104} = \sqrt{4 \times 26} = 2\sqrt{26}$ cm

33. (a) Volume of new cube

$= 6^3 + 8^3 + 10^3$

$= 216 + 512 + 1000 = 1728\,\text{cm}^3$

So, the edge of new cube

$= \sqrt[3]{1728} = 12$ cm

34. (b) $\because a^3 = 2744$ $\therefore a = 14$

$\therefore$ Surface area

$= 6a^2 = 6 \times (14)^2$

$= 1176\,\text{cm}^2$

35. (c) $\because$ Volume of cuboid is

$= l \times b \times h$

Given, $l \times b = x$, $b \times h = y$,

$l \times h = z$

$\therefore$ $xyz = (l \times b \times h)^2$;

So $l \times b \times h = \sqrt{xyz}$

36. (b) Volume of right circular cylinder = $\pi r^2 h$

$= \frac{22}{7} \times 2 \times 2 \times 14 = 176\,\text{cm}^3$

37. (b) Diameter of the base of the cylinder = 21 cm

$\therefore$ Radius of the base = $\frac{21}{2}$ cm

$\because$ Curved surface area

$= 2\pi rh = 1320$

$\Rightarrow$ $2 \times \frac{22}{7} \times \frac{21}{2} \times h = 1320$

$\Rightarrow$ $h = \frac{1320}{22 \times 3} = 20$ cm

38. (c) Volume of circular cylinder $= \pi r^2 h$

Curved surface area

$= 2\pi rh = \frac{2\pi r^2 h}{r} = \frac{2}{r} V$

So, answer is $\frac{2}{r}$.

39. (a) Slant height = $\sqrt{12^2 + 16^2}$

$= \sqrt{400} = 20$ m

Canvas required = Curved surface area of conical tent

$= \pi rl = \frac{22}{7} \times 12 \times 20 = \frac{5280}{7}\text{m}^2$

40. (c)

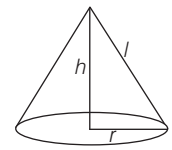

Now, $r = \sqrt{l^2 - h^2}$

$= \sqrt{100 - 64}$

$= \sqrt{36} = 6$

$\therefore$ Area of curved surface area of cone = $\pi rl = 60\,\pi\,\text{m}^2$

43. (a)

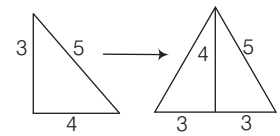

Here, radius of cone $r = 3$ cm and height $h = 4$ cm

$\therefore$ Volume of cone = $\frac{1}{3}\pi r^2 h$

$= \frac{1}{3} \times \pi \times (3)^2 \times 4$

$= 12\,\pi\,\text{cm}^3$

44. (b) Now, ratio of volumes of cones,

$\frac{V_1}{V_2} = \frac{r_1^2 h_1}{r_2^2 h_2}$

$\Rightarrow$ $\frac{V_1}{V_2} = \left(\frac{3}{4}\right)^2 \times \frac{h}{h}$

$\Rightarrow$ $\frac{V_1}{V_2} = \frac{9}{16}$

$\Rightarrow$ $V_1 : V_2 = 9 : 16$

45. (c) Curved surface area of a cone = πrl

Here, $r = 8$ m, $l = \sqrt{h^2 + r^2}$

$= \sqrt{(15)^2 + (8)^2}$

$= \sqrt{225 + 64} = 289 = 17$ m

$\therefore$ $\pi rl = \pi \times 8 \times 17$

$= 136\,\pi\,\text{m}^2$

46. (b) Volume of a sphere = $\frac{4}{3}\pi r^3$

$= \frac{4}{3} \times \frac{22}{7} \times \frac{21}{2} \times \frac{21}{2} \times \frac{21}{2}$

$= 4851\,\text{cm}^3$.

[$\because$ radius of sphere, $r = \frac{21}{2}$]

47. (c) $\because$ Volume of sphere = Surface area of sphere

$\Rightarrow$ $\frac{4}{3}\pi r^3 = 4\pi r^2$

$\Rightarrow$ $r = 3$ units

48. (d) Here, the volume of sphere = The volume of wire

$\therefore$ $\frac{4}{3}\pi \times 3^3 = \pi \times (0.1)^2 \times h$

$\Rightarrow$ $h = \frac{36}{0.01}$

$= 3600$ cm

$= 36$ m

50. (a) Radius of spherical bullet

$= 1/2$ cm

$\therefore$ Volume of one bullet

$= \frac{4}{3}\pi r^3 = \frac{4}{3} \times \frac{22}{7} \times \left(\frac{1}{2}\right)^3$

$= \frac{4}{3} \times \frac{22}{7} \times \frac{1}{8} = \frac{11}{21}\,\text{cm}^3$

Edge of cube = 22 cm

$\therefore$ Volume of cube

$= (\text{edge})^3 = (22)^3\ \text{cm}^3$

$\therefore$ Required number of bullets

$= \frac{\text{volume of cube}}{\text{volume of one bullet}}$

$= \frac{22 \times 22 \times 22}{11/21}$

$= \frac{22 \times 22 \times 22 \times 21}{11} = 20328$

Chapter 17 Algebra

Polynomial

$f(x) = a_0x^n + a_1x^{n-1} + \ldots + a_n$ $(a_0 \neq 0)$ is called a polynomial in variable x, where $a_0, a_1, \ldots, a_n$ are real numbers. A polynomial having only one term is called **monomial**, having two term is called a **binomial** and having three terms is called a **trinomial** e.g., $2x$, $3x - 2$, and $3x^2 - 5x + 3$ are the monomial, binomial and trinomial polynomials respectively. The exponent in the term with the highest power is the degree of polynomial.
e.g. Polynomial $(x - a)$ is a degree of 1 and polynomial $x^2 - 7x + 12$ is a degree of 2.

Factor and Factorisation

To express polynomial as the product of polynomials of degree less than that of the given polynomial is called as factorisation and each term in product is called the factor of polynomials.
e.g., $x^2 - y^2 = (x + y)(x - y)$ Here, $(x + y)$ and $(x - y)$ are the factor of polynomial $x^2 - y^2$.

Methods of Factorization

There are many types of factorization

(i) **Taking out the common factors** In this method, we take the common factors from two or more terms e.g., factorize of $x^2 - 2x$.
$x^2 - 2x = x(x - 2)$, because x is the common factor in both terms.

(ii) **Grouping of terms** First we make the groups of two or more terms and we take common factor from these groups.
e.g., factorize of $ax + cy + cx + ay$.
$ax + cy + cx + ay = ax + cx + cy + ay$
$= x(a + c) + y(c + a) = (a + c)(x + y)$

(iii) **Splitting middle term** This method use in quadratic trinomials. i.e., form $ax^2 + bx + c$, where $a, b, c \in R$ and $a, b, c \neq 0$. In this method we change the middle term b, for it if ac is positive then $b = p + q$ where p, q are the factors of ac and if ac is negative then $b = p - q$. Where p, q are the factors of ac and $p > q$. e.g., factorize of $2x^2 - x - 6$.
$2x^2 - x - 6 = 2x^2 - (4 - 3)x - 6$
$[\because ac = 2 \times (-6) = -12$ and $12 = 4 \times 3$, $4 - 3 = 1]$
$= 2x^2 - 4x + 3x - 6$
$= 2x(x - 2) + 3(x - 2) = (x - 2)(2x + 3)$.

Factorisation by Algebraic Identities

- $(a^2 - b^2) = (a + b)(a - b)$
- $(a + b)^2 = a^2 + b^2 + 2ab$ and
  $(a - b)^2 = a^2 + b^2 - 2ab$
- $(a + b)^2 - (a - b)^2 = 4ab$ and
  $(a + b)^2 + (a - b)^2 = 2(a^2 + b^2)$
- $(a + b + c)^2 = a^2 + b^2 + c^2 + 2(ab + bc + ca)$
- $(a + b)^3 = a^3 + b^3 + 3ab(a + b)$
- $(a - b)^3 = a^3 - b^3 - 3ab(a - b)$
- $(a^3 + b^3) = (a + b)(a^2 + b^2 - ab)$
- $(a^3 - b^3) = (a - b)(a^2 + b^2 + ab)$
- $a^3 + b^3 + c^3 - 3abc$
  $= (a + b + c)(a^2 + b^2 + c^2 - ab - bc - ac)$
- If $a + b + c = 0$, then $a^3 + b^3 + c^3 = 3abc$

Factor Theorem

- Let $p(x)$ be a polynomial in x of degree not less than one and α be a real number.
- If $p(\alpha) = 0$, then $(x - \alpha)$ is factor of $p(x)$.

Other factor find the divided of $p(x)$ by $(x - \alpha)$.

Example 1 Subtract $5x^2 - 7x - 8$ from $9x^2 + 3xy + 6x - 9$

(a) $4x^2 + 3xy + 13x - 1$ (b) $3x^2 - 3xy - x + 1$
(c) $4x^2 + 3y - x + 1$ (d) $14x^2 + 3xy + 13x - 1$

Sol. (a) $9x^2 + 3xy + 6x - 9 - (5x^2 - 7x - 8)$
$= 9x^2 + 3xy + 6x - 9 - 5x^2 + 7x + 8$
$= 4x^2 + 3xy + 13x - 1$

Example 2 Factor of $x^2 - 5x + 6$ are
(a) $(x-2)(x-3)$ (b) $(x-2)(x+3)$
(c) $(x+2)(x-3)$ (d) $(x+2)(x+3)$

Sol. (a) $x^2 - 5x + 6 = x^2 - (2+3)x + 6$
$= x^2 - 2x - 3x + 6 = x(x-2) - 3(x-2)$
$= (x-2)(x-3)$

Example 3 Factors of $63a^2 - 112b^2$ are
(a) $63(a-2b)(a+2b)$ (b) $7(3a+2b)(3a-2b)$
(c) $7(3a+4b)(a+2b)$ (d) $7(3a-4b)(3a+4b)$

Sol. (d) $63a^2 - 112b^2 = 7(9a^2 - 16b^2)$
$= 7\{(3a)^2 - (4b)^2\} = 7(3a-4b)(3a+4b)$

Example 4 Factors of $x^4 - 2x^2y^2 + y^2$ are
(a) $(x+y)(x-y)$ (b) $(x+y)^2(x-y)^2$
(c) $(x+y)(x-y)^2$ (d) $(x+y)^2(x-y)$

Sol. (b) $x^4 - 2x^2y^2 + y^4 = (x^2)^2 - 2x^2y^2 + (y^2)^2$
$= (x^2 - y^2)^2 = \{(x)^2 - (y)^2\}^2$
$= \{(x+y)(x-y)\}^2$
$= (x+y)^2(x-y)^2$

Remainder Theorem

- Let $p(x)$ be the polynomial in x of degree not less than one and α be a real number.
- If $p(x)$ is divided by $(x-\alpha)$, then remainder is $f(\alpha)$.

Note Remainder can be evaluated by substituting, $x = \alpha$ in $p(x)$.

EXAMPLE 5 If $p(x) = x^3 - 5x^2 + x - 5$, then the remainder, when $p(x)$ is divided by $(x+1)$, is
(a) –12 (b) 12 (c) 13 (d) –3

Sol. (a) Given that,
$p(x) = x^3 - 5x^2 + x - 5$
$\therefore \quad p(-1) = (-1)^3 - 5(-1)^2 + (-1) - 5$
$= -1 - 5 - 1 - 5 = -12$

EXAMPLE 6 Find the HCF of
$p(x) = 24(6x^4 - x^3 - 2x^2)$ and
$q(x) = 20(2x^6 + 3x^5 + x^4)$.
(a) $4x(2x^2+1)$ (b) $4x^2(2x+1)$
(c) $4x^2(2x-1)$ (d) None of these

Sol. (b) Now, $p(x) = 24(6x^4 - x^3 - 2x^2)$
$= 6 \times 4 \times x^2(6x^2 - x - 2)$
$= 6 \times 4 \times x^2(6x^2 - 4x + 3x - 2)$
$= 6 \times 4 \times x^2[2x(3x-2) + 1(3x-2)]$
$= 6 \times 4 \times x^2(2x+1)(3x-2)$
and $q(x) = 20(2x^6 + 3x^5 + x^4)$
$= 5 \times 4 \times x^4(2x^2 + 3x + 1)$
$= 5 \times 4 \times x^4(2x^2 + 2x + x + 1)$
$= 5 \times 4 \times x^4[2x(x+1) + 1(x+1)]$
$= 5 \times 4 \times x^4(2x+1)(x+1)$
$\therefore$ HCF of $p(x)$ and $q(x)$ is $4 \times x^2(2x+1)$.

EXAMPLE 7 Find the LCM of $x^3 - 2x^2 - x + 2$ and $x^3 - x^2 - 4x + 4$.
(a) $(x-1)(x^2-4)$ (b) $(x^2-1)(x^2-4)$
(c) $(x-1)(x+1)(x^2+4)$ (d) None of these

Sol. (b) Now, $x^3 - 2x^2 - x + 2 = x^2(x-2) - 1(x-2)$
$= (x-2)(x^2-1) = (x-2)(x-1)(x+1)$
and $x^3 - x^2 - 4x + 4 = x^2(x-1) - 4(x-1)$
$= (x-1)(x^2-4) = (x-1)(x-2)(x+2)$
$\therefore$ Required LCM $= (x-1)(x+1)(x-2)(x+2)$
$= (x^2-1^2)(x^2-2^2) = (x^2-1)(x^2-4)$

Linear Equations

If P is one degree polynomial, the $P = 0$ is a linear equation. Linear equation involving one, two or more variable, is called one variable, two variable linear equation. e.g., $ax + b = 0$, $ax + by + c = 0$ are one, two variable equation respectively.

Consistency of the System of Linear Equations

Let us consider a system of two linear equations as shown.

$a_1x + b_1y + c_1 = 0$ and $a_2x + b_2y + c_2 = 0$.

- If $\frac{a_1}{a_2} \neq \frac{b_1}{b_2}$, then system has unique solution, represents a pair of intersecting lines and system consistent.
- If $\frac{a_1}{a_2} = \frac{b_1}{b_2} = \frac{c_1}{c_2}$, then system has infinite solutions, represents overlapping lines and system consistent.
- If $\frac{a_1}{a_2} = \frac{b_1}{b_2} \neq \frac{c_1}{c_2}$, then system has not any solution, represent a pair of parallel lines and system inconsistent.

Example 8 If $(0.4x - 3) = -7/5$. Find the value of $x(1.5x + 9)$.

(a) 98/25 (b) 26/35
(c) – 96 / 25 (d) None of these

Sol. (d) $(0.4x - 3) = \frac{-7}{5} \Rightarrow 2x - 15 = -7$

$\Rightarrow 2x = -7 + 15 \Rightarrow x = \frac{8}{2} = 4$

Now, $x(1.5x + 9) = 4(1.5 \times 4 + 9)$
$= 4(6 + 9) = 4 \times 15 = 60$

EXAMPLE 9 Solve the following systems of equations $\frac{2}{x} + \frac{3}{y} = 4$ and $\frac{6}{x} + \frac{5}{y} = 13$.

(a) $x = 2/19, y = -1/5$ (b) $x = 1/19, y = -\frac{1}{5}$
(c) $x = -1/5, y = 1/19$ (d) $x = -1/5, y = 2/19$

Sol. (a) $\frac{2}{x} + \frac{3}{y} = 4$ ... (i)

$\frac{4}{x} + \frac{5}{y} = 13$ ... (ii)

From, Eq. (i) $\frac{2}{x} = 4 - \frac{3}{y} \Rightarrow \frac{4}{x} = -\frac{6}{y}$

Putting in Eq. (ii), $8 - \frac{6}{y} + \frac{5}{y} = 13$

$\Rightarrow -\frac{1}{y} = 13 - 8 \Rightarrow \frac{-1}{y} = 5 \Rightarrow y = -\frac{1}{5}$

Putting in Eq. (i), $\frac{2}{x} - \frac{3}{1/5} = 4 \Rightarrow \frac{2}{x} - 15 = 4$

$\Rightarrow \frac{2}{x} = 4 + 15 \Rightarrow x = \frac{2}{19}$

$\therefore x = 2/19$ and $y = -1/5$

Quadratic Equation

The second degree equation of polynomial is called quadratic equation. The general quadratic equation is given by $ax^2 + bx + c = 0$, where a, b, c are real numbers and $a \neq 0$.

Roots of a Quadratic Equation

A value of a variable which satisfies the particular quadratic equation is called root of that equation or solution of the equation.

e.g. Let the equation is $x^2 - 6x + 8 = 0$.

Here, we take $x = 2$, then $2^2 - 6(2) + 8 = 0$

So, $x = 2$ is a root of the quadratic equation.

Solution of a Quadratic Equation

The solution of a quadratic equation can be find by two methods.

(i) By Factorisation Method

Let the quadratic equation be $ax^2 + bx + c = 0$. If the factors of $ax^2 + bx + c$ are $(x + \alpha)(x + \beta)$, then the solution is $x = -\alpha, -\beta$.

(ii) By Quadratic Formula

If given equation is $ax^2 + bx + c = 0$, then roots of a quadratic equation can be determined by the formula

$$x = \frac{-b \pm \sqrt{b^2 - 4ac}}{2a}$$

This formula is known as Sridharacharya Formula, where $(b^2 - 4ac)$ is the discriminant (D) of the equation.

Nature of Roots of a Quadratic Equation

Let $D = b^2 - 4ac$ be the discriminant of the quadratic equation $ax^2 + bx + c = 0$.

- If $D > 0$, then the two roots are real and unequal.
- If $D = 0$, then the two roots are real and equal.
- If $D < 0$, then there are no real roots.
- If $D > 0$ and D is perfect square, then roots are rational.
- If $D > 0$ and D is not a perfect square, then roots are irrational.

Note If one of the roots of the quadratic equation is $a + \sqrt{b}$, then its another root will be $a - \sqrt{b}$.

Sum and Products of the Roots

Let α, β be the roots of the equation

$$ax^2 + bx + c = 0$$

(i) $\alpha + \beta = -\frac{b}{a}$ (ii) $\alpha \cdot \beta = \frac{c}{a}$

Formation of a Quadratic Equation

If the roots of equation are given to us say α and β, then

S = Sum of roots $= \alpha + \beta$

and P = Product of roots $= \alpha\beta$

$\therefore$ The quadratic equation will be

$$x^2 - (\alpha + \beta)x + \alpha\beta = 0$$

or $$x^2 - Sx + P = 0$$

EXAMPLE 10 Solve $5x^2 - 18x + 9 = 0$

(a) 3, 5 (b) 3, – 5

(c) 3, $\frac{3}{5}$ (d) 5, – 3

Sol. (c) $5x^2 - 18x + 9 = 0$

$\Rightarrow$ $5x^2 - (15 + 3)x + 9 = 0$

$\Rightarrow$ $5x^2 - 15x - 3x + 9 = 0$

$\Rightarrow$ $5x(x - 3) - 3(x - 3) = 0$

$\Rightarrow$ $(x - 3)(5x - 3) = 0$

or $x - 3 = 0$

$\Rightarrow$ $x = 3$

and $5x - 3 = 0 \Rightarrow x = \frac{3}{5}$

EXAMPLE 11 The value of $\sqrt{3 + \sqrt{3 + \sqrt{3 + \ldots \infty}}}$

(a) $\frac{1 - \sqrt{13}}{2}$ (b) $\frac{1 + \sqrt{13}}{2}$

(c) 3 (d) ∞

Sol. (b) Let $x = \sqrt{3 + \sqrt{3 + \sqrt{3 + \ldots \infty}}}$

$\Rightarrow$ $x = \sqrt{3 + x}$

Squaring both sides,

$x^2 = 3 + x \Rightarrow x^2 - x - 3 = 0$

Comparing this equation from $ax^2 + bx + c = 0$

$a = 1,\ b = -1,\ c = -3$

$$\therefore \quad x = \frac{-b \pm \sqrt{b^2 - 4ac}}{2a}$$

$$= \frac{1 \pm \sqrt{1 - 4 \times 1 \times -3}}{2 \times 1} = \frac{1 \pm \sqrt{13}}{2}$$

$\therefore x = \frac{1 + \sqrt{13}}{2}$, because $\frac{1 - \sqrt{13}}{2}$ is not possible.

Logarithms

If a is positive real number other than 1 and $a^x = m$, then x is called logarithm of m to the base a, written as $x = \log_a m$.

Properties of Logarithm

- $a^{\log_a x} = x,\ a \neq 0,\ a \neq 1,\ x > 0$
- $a^{\log_b x} = x^{\log_b a};\ a > 0, b > 0, b \neq 1, x > 0$
- $\log_a a = 1,\ \log_a 1 = 0;\ a > 0, a \neq 1$
- $\log_a x = \frac{1}{\log_x a};\ x, a > 0, a \neq 1$
- $\log_a x = \log_b x \cdot \log_a b = \frac{\log_b x}{\log_b a};\ a, b > 0,$ $a, b \neq 1, x > 0$
- For $m, n > 0$ for $a > 0$ and $a \neq 1$
  (a) $\log_a (m \cdot n) = \log_a m + \log_a n$
  (b) $\log_a \left(\frac{m}{n}\right) = \log_a m - \log_a n$
  (c) $\log_a (m^n) = n \log_a (m)$

EXAMPLE 12 What is the value of $\log 17 + \log \frac{1}{17}$

(a) 17 (b) 0 (c) 1 (d) $\frac{1}{17}$

Sol. (b) $\log 17 + \log \frac{1}{17} = \log 17 + \log(17)^{-1}$

$= \log 17 - \log 17 = 0$

EXAMPLE 13 If $\log_3 x = -2$, then what is the value of x?

(a) – 6 (b) $\frac{1}{9}$ (c) – 9 (d) – 5

Sol. (b) $\log_3 x = -2 \Rightarrow (3)^{-2} = x \Rightarrow x = \frac{1}{3^2} = \frac{1}{9}$

Sets

A set is a well-defined collection of objects. When we say well-defined, we mean that the objects follow a given rule or rules. The members of a set are called, elements of the set.

Representation of set The set is two methods.

(i) **Roster form** (Tabular form) In this form the elements of a set write in middle bracket e.g., $A = \{1, 2, 3, 4, 5 \ldots\}$

(ii) **Set builder form** In this form the elements of a set represents in variable form by any relation. e.g., $A = \{x : x$ is even natural number$\}$

Some mathematical set

Set of natural number $N = \{1, 2, 3 \ldots\}$

Set of whole number $W = \{0, 1, 2, 3 \ldots\}$

Set of integers I or $Z = \{\ldots -3, -2, -1, 0, 1, 2, 3 \ldots\}$

Set of rational number

$$Q = \left\{ x : \frac{P}{q}, P, q \in I \text{ and } q \neq 0 \right\}$$

Set of real number $R = \{x : x \text{ is a real number}\}$

Types of Sets

1. Empty/Null Set

A set which does not contain any element is called an empty set, null set or void set.

e.g. If $A = \{x : 1 < x < 2, x \text{ is a natural number}\}$, then A is the empty set, because there is no natural number between 1 and 2.

2. Singleton Set

A set containing only one element is called a singleton set. e.g. The set {0} is a singleton since, it has only one element 0.

3. Finite and Infinite Sets

A set which is empty or consists of a definite number of elements is called finite set, otherwise the set is called infinite. e.g.

(i) Let W be the set of the days of the week, then W is the finite set.

(ii) Let S be the set of squares of natural numbers, then S is the infinite set.

Subset

Let A and B be two non-empty sets. If every element in set A is an element of another set B, then A is called a subset of B.

We write as $A \subseteq B$, e.g. $A = \{2, 4, 7\}$, $B = \{1, 2, 3, 4, 7\}$. Then, $A \subseteq B$, since every element of A is in B.

Total number of subset of a set $= 2^n$, where n is the number of elements of a set.

Union of sets Union of two set A and B is the set of all elements of A and B without reapting elements. It is denoted $A \cup B$. e.g., $A = \{2, 4, 6, 8\}$, $B = \{6, 8, 10, 12\}$

$\therefore A \cup B = \{2, 4, 6, 8, 10, 12\}$

Intersection of sets Intersection of two set A and B is the set of common elements of A and B. It is denoted by $A \cap B$.

e.g., $A = \{1, 3, 5, 7\}$ $B = \{2, 3, 5, 11\}$

$\therefore A \cap B = \{3, 5\}$

EXAMPLE 14 What is the Roster form of the set $A = \{2, 4, 6, 8, 10\}$

(a) $A = \{x : x \text{ is an even number}\}$

(b) $A = \{x : x \text{ is an even number and } 2 \leq x \leq 10\}$

(c) $A = \{x : x \text{ is a natural number}\}$

(d) None of the above

Sol. *(b)* $A = \{2, 4, 6, 8, 10\}$

$= \{x : x \text{ is an even number and } 2 \leq x \leq 10\}$

Exam Pattern Questions

Polynomial

1. What is the degree of $(x + 4)(x + 5)$

(a) 0 (b) 1 (c) 9 (d) 2

2. What is the sum of $x^4 + 7x + 3$ and $2x - 5x^2 - 2x^4$.

(a) $-x^4 - 5x^2 + 9x + 3$ (b) $3x^4 - 5x^2 + 9x + 3$

(c) $-3x^4 + 5x^2 - 9x + 3$ (d) $-3x^4 - 5x^2 + 9x - 3$

3. The factorised values of the $12x^2 - 7x + 1$ are

(a) $(3x + 1)(4x + 1)$ (b) $(x - 1)(7x - 1)$

(c) $(3x + 1)(4x - 1)$ (d) $(3x - 1)(4x - 1)$

4. Factorise $x^8 - y^8$

(a) $(x - y)(x + y)(x^2 + y^2)(x^4 + y^4)$

(b) $(x - y)(x^2 + y^2)(x^4 + y^4)$

(c) $(x + y)(x^2 - y^2)(x^4 + y^4)$

(d) $(x - y)(x^2 - y^2)(x^4 + y^4)$

Factorisation

5. The factor form of $5x(y + z) - 7y(y + z)$ is

(a) $(5x - 7y)(y - z)$ (b) $(5x - 7y)(y + z)$

(c) $(5x + 7y)(y + z)$ (d) $(5x + 7y)(y - z)$

6. Factorise $x^6 + y^6$,

(a) $(x^2 - y^2)(x^4 - x^2y^2 + y^4)$

(b) $(x^2 + y^2)(x^4 - x^2y^2 + y^4)$

(c) $(x^2 + y^2)(x^4 + x^2y^2 + y^4)$

(d) $(x^2 - y^2)(x^4 + x^2y^2 + y^4)$

7. Factorise $27x^3 + y^3 + z^3 - 9xyz$
(a) $(3x + y + z)(9x^2 + y^2 + z^2 + 3xy + yz - 3xy)$
(b) $(3x + y + z)(9x^2 + y^2 + z^2 - 3xy - yz - 3xz)$
(c) $(3x + y + z)(9x^2 + y^2 + z^2 - 3xy + yz - 3xy)$
(d) None of the above

8. If $\left(x + \frac{1}{x}\right) = 6$, then $\left(x^2 + \frac{1}{x^2}\right)$ is equal to
(a) 32 (b) 38 (c) 34 (d) 44

9. If $\left(x + \frac{1}{x}\right) = \sqrt{3}$, then the value of $\left(x^3 + \frac{1}{x^3}\right)$ will be
(a) $3\sqrt{3}$ (b) $3(\sqrt{3} - 1)$ (c) 0 (d) $3(\sqrt{3} + 1)$

10. For what value of k, the polynomial $x^3 - 3x^2 + kx - 6$ is divisible by $x - 3$?
(a) 2 (b) 9 (c) 8 (d) 12

11. Simplify $\left(\frac{1}{4}a - \frac{1}{2}b + 1\right)^2$
(a) $\frac{a^3}{16} + \frac{b^2}{4} + 1 + \frac{1}{4}ab + b - \frac{1}{2}a$
(b) $\frac{a^2}{16} + \frac{b^2}{4} + 1 + \frac{1}{4}ab - b + \frac{1}{2}a$
(c) $\frac{a^2}{16} + \frac{b^2}{4} + 1 - \frac{1}{4}ab - b + \frac{1}{2}a$
(d) None of the above

12. If $a/b + b/a = 1$, then the value of $a^3 + b^3$ is
(a) 1 (b) 0 (c) –1 (d) –2

13. If $ax + by = 6$; $bx - ay = 8$ and $x^2 + y^2 = 1$, find $a^2 + b^2$.
(a) 100 (b) 105 (c) 110 (d) 120

HCF and LCM

14. The LCM of $(x - 1)(x - 2)$ and $x^2(x - 2)(x + 3)$ is
(a) $(x - 1)$ (b) $(x - 1)(x - 2)(x + 3)$
(c) $x^2(x - 1)(x - 2)(x + 3)$ (d) None of these

15. The HCF of $x^2 - xy - 2y^2$ and $2x^2 - xy - y^2$ is
(a) $(x - y)$ (b) $(x + y)$
(c) $(2x - 3y)$ (d) None of these

16. If $(x + k)$ is the HCF of $(x^2 + ax + b)$ and $(x^2 + cx + d)$, then the value of k is
(a) $\left(\frac{b + d}{a + c}\right)$ (b) $\left(\frac{a + b}{c + d}\right)$ (c) $\left(\frac{a - b}{c - d}\right)$ (d) $\left(\frac{b - d}{a - c}\right)$

17. The HCF of $(4x^3 + 3x^2y - 9xy^2 + 2y^3)$ and $(x^2 + xy - 2y^2)$ is
(a) $(x - 2y)$ (b) $(x - y)$
(c) $(x + 2y)(x - y)$ (d) $(x - 2y)(x - y)$

Linear Equation

18. If $y = -1$, then the value of $1 + (1/y) + (1/y^2) + (1/y^3) + (1/y^4) + (1/y^5)$ is
(a) –1 (b) 0 (c) 1 (d) 2

19. If x and y are positive with $x - y = 2$ and $xy = 24$, then $\frac{1}{x} + \frac{1}{y}$ is equal to
(a) $\frac{5}{12}$ (b) $\frac{1}{12}$ (c) $\frac{1}{6}$ (d) $\frac{25}{6}$

20. If $ax + by = 3$, $bx - ay = 4$ and $x^2 + y^2 = 1$, then the value of $a^2 + b^2$ is
(a) 25 (b) 26 (c) 27 (d) 28

21. If $\frac{3x + 6}{8} - \frac{11x - 8}{24} + \frac{x}{3} = \frac{3x}{4} - \frac{x + 7}{24}$, then the value of x is
(a) – 3 (b) 3/2 (c) 3 (d) 1/3

22. The value of y in the solution of the equation $2^{x+y} = 2^{x-y} = \sqrt{8}$ is
(a) 0 (b) $\frac{1}{4}$ (c) $\frac{1}{2}$ (d) $\frac{3}{7}$

23. If 5 is added to twice of a number it becomes 6, then the number is
(a) 0.5 (b) 5
(c) 0.25 (d) None of these

24. The sum of the two numbers is 11 and their product is 30, then the numbers are
(a) 8, 3 (b) 9, 2 (c) 7, 4 (d) 6, 5

25. If one number is thrice the other and their sum is 20, then the numbers are
(a) 5, 15 (b) 4, 12
(c) 3, 9 (d) None of these

26. The solution of the system of linear equations $0.4x + 0.3y = 1.7$ and $0.7x - 0.2y = 0.8$ is
(a) $x = 3, y = 2$ (b) $x = 2, y = -3$
(c) $x = 2, y = 3$ (d) None of these

27. If $\left(x + \frac{1}{x}\right) : \left(x - \frac{1}{x}\right) = 5 : 4$, then the value of x is
(a) 0 (b) ± 1 (c) ± 2 (d) ± 3

28. The linear equation $3x - y = x - 1$ has
(a) a unique solution (b) two solutions
(c) infinitely many solutions (d) no solution

29. The cost of 21 pencils and 9 clippers is ₹819. What is the total cost of 7 pencils and 3 clippers together?
(a) ₹204 (b) ₹409 (c) ₹273 (d) ₹208

30. The value of k for which $kx + 3y - k + 3 = 0$ and $12x + ky = k$, have infinite solutions, is
(a) 0 (b) 3 (c) 6 (d) 1

31. The system of equations $3x + y - 4 = 0$ and $6x + 2y - 8 = 0$ has
(a) a unique solution $x = 1, y = 1$
(b) a unique solution $x = 0, y = 4$
(c) no solution
(d) infinite solutions

32. 2 tables and 3 chairs together cost ₹ 2000 whereas 3 tables and 2 chairs together cost ₹ 2500. The total cost of 1 table and 5 chairs is
(a) ₹ 1500 (b) ₹ 800
(c) ₹ 1700 (d) ₹ 1900

33. I am three times as old as my son. Five years later, I will be two and a half times as old as my son. Then, age of father and son will be
(a) 42 yr and 14 yr (b) 48 yr and 16 yr
(c) 57 yr and 19 yr (d) 45 yr and 15 yr

34. The sum of the squares of three consecutive natural numbers is 149. Then, the numbers be
(a) 5, 6, 7 (b) 8, 9, 10 (c) 6, 7, 8 (d) 4, 5, 6

35. The sum of a number and its square is $\frac{63}{4}$, then the number will be
(a) $\frac{5}{2}$ (b) $\frac{13}{2}$ (c) $\frac{7}{2}$ (d) $\frac{-1}{2}$

36. The product of Anil's age 5 yr ago with his age 9 yr later is 15. The present age of Anil is
(a) 9 yr (b) 7 yr (c) 18 yr (d) 6 yr

Quadratic Equation

37. What is the sum of two consecutive even numbers when difference of their squares is 84 ?
(a) 30 (b) 39 (c) 42 (d) 48

38. The quadratic equation whose roots are -5 and -3, is
(a) $x^2 + 8x + 15 = 0$ (b) $x^2 + 8x - 15 = 0$
(c) $x^2 - 8x + 15 = 0$ (d) None of these

39. The value of a for which the equation $ax^2 - 2\sqrt{5}x + 4 = 0$ has equal roots, is
(a) $\frac{5}{4}$ (b) $\frac{4}{5}$ (c) $-\frac{5}{4}$ (d) $-\frac{5}{3}$

40. If one of the roots of the equation $5x^2 + 13x + k = 0$ is the reciprocal of the second. What is the value of k?
(a) 0 (b) 13 (c) 9 (d) 5

41. If $x = \sqrt{2 + \sqrt{2 + \sqrt{2 + \ldots \infty}}}$, then the value of x
(a) – 1 (b) 2
(c) 2, – 1 (d) None of these

42. What is the condition is one root of the equation $ax^2 + bx + c = 0$ is double the other?
(a) $b^2 = \frac{9ac}{2}$ (b) $b^2 = 2ac$ (c) $b^2 = 8ac$ (d) $b^2 = ac$

43. If α and β are the roots of the equation $x^2 - 8x + p = 0$ and $\alpha^2 + \beta^2 = 40$, then p is equal to
(a) 12 (b) 10 (c) 9 (d) 11

44. If α, β are the roots of a quadratic equation such that $\alpha + \beta = 24$ and $\alpha - \beta = 8$, then the equation is
(a) $x^2 - 24x - 128 = 0$ (b) $x^2 + 24x + 128 = 0$
(c) $x^2 + 24x - 128 = 0$ (d) None of these

Logarithms

45. $\log_2 3 \times \log_3 4 \times \log_4 5 \times \log_5 6 \times \log_6 7 \times \log_7 8$ is equal to
(a) 8 (b) 3 (c) 2 (d) 1

46. If $\log 2 = 0.30103$, then the number of digits in 2^{32} is
(a) 8 (b) 10 (c) 12 (d) 32

47. If $\log_{10} 2 = 0.30103$, then the number of digits in 2^{30} is
(a) 30 (b) 31
(c) 9 (d) 10

48. If $\log 2 = x$, $\log 3 = y$ and $\log 5 = z$, then the value of $\log 270$ is
(a) $2x + 2y + z$ (b) $x + 3y + z$
(c) $2x + y + z$ (d) $x + y + 2z$

49. If $\log x = a$ and $\log y = b$, then the value of $\log xy$ is
(a) $\frac{a + b}{2}$ (b) $a + b$
(c) ab (d) None of these

50. If $\log_{10}(x+1) - \log_{10}(x-1) = 1$, then the value of x is
(a) $\frac{1}{2}$ (b) ± 3 (c) $\frac{9}{11}$ (d) $\frac{11}{9}$

Set Theory

51. If $A \equiv \{x \mid x$ is a prime number $\leq 100\}$ and $B \equiv \{x \mid x$ is an odd number $\leq 100\}$.
Then, what is the ratio of the number of subsets of set A to set B?
(a) 2^{25} (b) 2^{-25} (c) 2 (d) $\frac{50^2}{25^2}$

52. If N is the set of all positive integers, then $\{n \in N : |n-4| \leq 2\}$ is equal to
(a) {3, 4, 5} (b) {2, 3, 4, 5, 6}
(c) {2, 3, 4, 5} (d) {3, 4, 5, 6}

53. How many subsets of {1, 2, 3, ... , 11} contain at least one even integer?
(a) 1900 (b) 1964 (c) 1984 (d) 2048

54. Let $A = \{x : x$ is an odd integer$\}$ and $B = \{x : x^2 - 8x + 15 = 0\}$. Then,which one of the following is correct?
(a) $A = B$ (b) $A \subseteq B$
(c) $B \subseteq A$ (d) $A \subseteq B^c$

55. If set $A = \{4, 5, 6, 7\}$ and $B = \{8, 9, 10, 11\}$, then $A \cap B$ is
(a) {4, 5, 6, 7, 8, 9, 10, 11}
(b) ϕ
(c) {4, 5, 6, 7}
(d) {8, 9, 10, 11}

56. In an examination out of 100 students, 75 passed in English, 60 passed in Mathematics and 45 passed in both English and Mathematics. What is the number of students passed in exactly one of the two subjects?
(a) 45 (b) 60
(c) 75 (d) 90

Answers

1 (d)	2 (a)	3 (d)	4 (a)	5 (b)	6 (b)	7 (b)	8 (c)	9 (c)	10 (a)
11 (c)	12 (b)	13 (a)	14 (c)	15 (d)	16 (d)	17 (c)	18 (b)	19 (a)	20 (a)
21 (c)	22 (a)	23 (a)	24 (d)	25 (a)	26 (c)	27 (d)	28 (c)	29 (c)	30 (c)
31 (d)	32 (c)	33 (d)	34 (c)	35 (c)	36 (d)	37 (c)	38 (a)	39 (a)	40 (d)
41 (b)	42 (a)	43 (a)	44 (d)	45 (b)	46 (b)	47 (d)	48 (b)	49 (b)	50 (d)
51 (b)	52 (b)	53 (c)	54 (c)	55 (b)	56 (a)				

Solutions

1. (d) $(x+4)(x+5)$
$= x^2 + 4x + 5x + 20$
$= x^2 + 9x + 20$
$\therefore$ Degree of given product is 2.

2. (a) Required Sum
$= x^4 + 7x + 3 + 2x - 5x^2 - 2x^4$
$= -x^4 - 5x^2 + 9x + 3.$

3. (d) $12x^2 - 7x + 1$
$= 12x^2 - 4x - 3x + 1$
$= 4x(3x-1) - 1(3x-1)$
$= (4x-1)(3x-1)$

4. (a) $x^8 - y^8 = (x^4)^2 - (y^4)^2$
$= (x^4 - y^4)(x^4 + y^4)$
$= \{(x^2) - (y^2)^2\}(x^4 + y^4)$
$= (x^2 - y^2)(x^2 + y^2)(x^4 + y^4)$
$= (x - y)(x + y)(x^2 + y^2)(x^4 + y^4)$

5. (b) $5x(y+z) - 7y(y+z)$
$= (y+z)(5x - 7y)$

6. (b) $x^6 + y^6 = (x^2)^3 + (y^2)^3$
$= (x^2 + y^2)(x^4 - x^2y^2 + y^4)$

7. (b) $27x^3 + y^3 + z^3 - 9xyz$
$= (3x)^3 + (y)^3 + (z)^3 - 3(3x)(y)(z)$
$= (3x + y + z)((3x)^2 + (y^2) + z^2 - 3x \times y - y \times z - z \times 3x)$
$= (3x + y + z)(9x^2 + y^2 + z^2 - 3xy - yz - 3xz)$

9. (c) $x^3 + \frac{1}{x^3} = \left(x + \frac{1}{x}\right)^3 - 3x \cdot \frac{1}{x}\left(x + \frac{1}{x}\right)$
$= (\sqrt{3})^3 - 3\sqrt{3}$
$= 3\sqrt{3} - 3\sqrt{3} = 0$

10. (a) Let $f(x) = x^3 - 3x^2 + kx - 6$
Since, $f(x)$ is divisible by $x - 3$.
$\therefore$ $f(3) = 0$
$\Rightarrow$ $(3)^3 - 3(3)^2 + k(3) - 6 = 0$
$\Rightarrow$ $27 - 27 + 3k - 6 = 0$
$\therefore$ $k = 2$

13. (a) Given, $ax + by = 6$ ...(i)
$x^2 + y^2 = 1$ ...(ii)
and $bx - ay = 8$ ...(iii)
On squaring and adding Eqs. (i) and (iii), we get
$a^2x^2 + b^2y^2 + 2abxy + b^2x^2 + a^2y^2 - 2abxy = 100$
$\Rightarrow a^2(x^2 + y^2) + b^2(x^2 + y^2) = 100$
$\therefore$ $a^2 + b^2 = 100$

14. (c) The LCM of $(x-1)(x-2)$ and $x^2(x-2)(x+3)$
$= x^2(x-1)(x-2)(x+3)$

15. (d) Let $p(x) = x^2 - xy - 2y^2$ and $q(x) = 2x^2 - xy - y^2$
$\therefore$ HCF of $p(x)$ and $q(x) = 1$

17. (c) Now, $x^2 + xy - 2y^2$
$= x^2 - y^2 + xy - y^2$
$= (x-y)(x+2y)$
and $4x^3 + 3x^2y - 9xy^2 + 2y^3$
$= (x-y)(x+2y)(4x-y)$
$\therefore$ HCF $= (x-y)(x+2y)$

18. (b) Now,
$$1+\left(\frac{1}{y}\right)+\left(\frac{1}{y^2}\right)+\left(\frac{1}{y^3}\right)+\left(\frac{1}{y^4}\right)+\left(\frac{1}{y^5}\right)$$
$$= 1+\left(\frac{1}{(-1)}\right)+\left(\frac{1}{(-1)^2}\right)+\left(\frac{1}{(-1)^3}\right)+\left(\frac{1}{(-1)^4}\right)+\left(\frac{1}{(-1)^5}\right)$$
[$\because$ put $y = -1$]
$= 1-1+1-1+1-1 = 0$

21. (c) Given that,
$$\frac{3x+6}{8} - \frac{11x-8}{24} + \frac{x}{3} = \frac{3x}{4} - \frac{x+7}{24}$$
$$\therefore \frac{9x+18-11x+8+8x}{24} = \frac{18x-x-7}{24}$$
$\Rightarrow 6x + 26 = 17x - 7$
$\Rightarrow 11x = 33$
$\Rightarrow x = 3$

22. (a) Since, $2^{x+y} = \sqrt{8}$ and $2^{x-y} = \sqrt{8}$
$\Rightarrow x + y = \frac{3}{2}$ and $x - y = \frac{3}{2}$
$\Rightarrow 2x + 2y = 3$ and $2x - 2y = 3$
On solving, we get $x = \frac{3}{2}$, $y = 0$

23. (a) Let the number be x.
$\therefore 2x + 5 = 6 \Rightarrow x = \frac{1}{2} = 0.5$

28. (c) $3x - y = x - 1$, we have one equation and two variables.
So, infinitely many solutions.

29. (c) Let cost of 1 pencil and 1 clipper be p and c, respectively.
Now, according to the question,
$21p + 9c = ₹819$
$\Rightarrow 3(7p + 3c) = ₹819$
$\Rightarrow 7p + 3c = ₹273$
$\therefore$ Cost of 7 pencils and 3 clippers
$= ₹273$

34. (c) Let the numbers be x, $x+1$, $x+2$.
Then,
$x^2 + (x+1)^2 + (x+2)^2 = 149$
$\Rightarrow 3x^2 + 6x + 5 = 149$
On solving, we get, $x = 6$
$\therefore$ Required numbers are 6, 7 and 8.

36. (d) Let Anil's present age
$= x$ yr
His age 5 yr ago $= (x-5)$ yr
His age 9 yr later $= (x+9)$ yr
Then, $(x-5)(x+9) = 15$
$\Rightarrow x^2 + 4x - 60 = 0$
$\Rightarrow (x+10)(x-6) = 0$
$\therefore x = 6$ yr

38. (a) We know that, $x^2 -$ (sum of roots)x + product of roots $= 0$
$\Rightarrow x^2 - (-5-3)x + 15 = 0$
$\Rightarrow x^2 + 8x + 15 = 0$

39. (a) Since, $ax^2 - 2\sqrt{5}x + 4 = 0$ has equal roots.
$\therefore$ Discriminant
$= (-2\sqrt{5})^2 - 4(a)4 = 0$
$\Rightarrow 20 - 16a = 0 \Rightarrow a = \frac{5}{4}$

47. (d) Let $x = 2^{30}$
Taking log on both sides,
$\log_x = 30 \log 2$
$= 30 \times 0.30103 = 9.0309$
$\therefore$ Number of digits in
$2^{30} = 9 + 1 = 10$

48. (b) $\log 270 = \log(3^3 \times 2 \times 5)$
$= 3\log 3 + \log 2 + \log 5$
$= 3y + x + z$

49. (b) $\log xy = \log x + \log y$
$= a + b$

52. (b) Given,
$A = \{n \in N : |n - 4| \le 2\}$
$= \{n \in N : -2 \le n - 4 \le 2\}$
$= \{n \in N : 2 \le n \le 6\}$
$= \{2, 3, 4, 5, 6\}$

53. (c) Given, set $= \{1, 2, 3, \ldots, 11\}$
Here, $n = 11$
$\therefore$ Total number of subsets
$= 2^n = 2^{11}$
The number of subset which contain odd number $= 2^6$
The number of subsets which contain atleast one even number
$= 2^{11} - 2^6 = 2048 - 64 = 1984$

54. (c) Given that, $A = \{x : x$ is an odd integer$\}$
$\Rightarrow A = \{1, 3, 5, 7, \ldots\}$
and $B = \{x : x^2 - 8x + 15 = 0\}$
$= \{x : x^2 - 5x - 3x + 15 = 0\}$
$= \{x : x(x-5) - 3(x-5) = 0\}$
$= \{x : (x-5)(x-3) = 0\} = \{3, 5\}$
Since, B has two odd elements.
$\therefore B \subseteq A$

56.

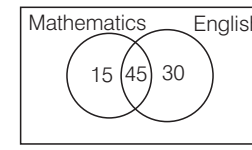

(a) Make Venn diagram for passed students

From diagram, number of students passed in exactly one subject $= 15 + 30 = 45$

Chapter 18 Geometry

Line

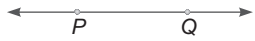

A line segment $\overline{PQ}$, when extended indefinitely in both the direction is called line. A line has no end points. It contains infinitely many point and it has no breadth or thickness.

Types of Lines

1.

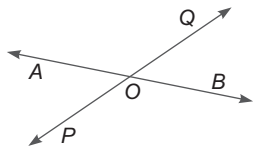

Intersecting Lines Two lines having a common point are called intersecting lines. This common point is called point of intersection.

2. **Concurrent Lines** Three or more lines are said to be concurrent, if they intersect at the same point.
3. **Parallel Lines** Two lines l and m in a plane are said to be parallel, if they have no common point and it can be written as $l \parallel m$.

Angles

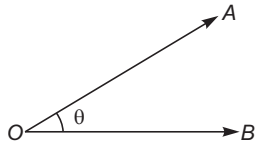

An angle is the union of two non-collinear rays

with a common initial point.

$\therefore \quad \angle AOB = \theta$

Types of Angles

(i) Acute angle, if $0^\circ < \theta < 90^\circ$

(ii) Right angle, if $\theta = 90^\circ$

(iii) Obtuse angle, if $90^\circ < \theta < 180^\circ$

(iv) Straight angle, if $\theta = 180^\circ$

(v) Reflex angle, if $180^\circ < \theta < 360^\circ$

(vi) Complete angle, if $\theta = 360^\circ$

(vii) **Adjacent angles** Two angles are called adjacent, if

(a) they have a common vertex.

(b) they have a common arm.

(c) their non-common arms are on different sides of the common arm.

(viii)

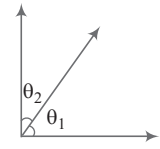

Complementary Angles Two angle are said to be complementary, if their sum of measure is 90°.

$\therefore \quad \theta_1 + \theta_2 = 90^\circ$

(ix)

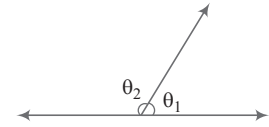

Supplementary Angles Two angles are said to be supplementary, if their sum of measure is 180°.

$\therefore \quad \theta_1 + \theta_2 = 180^\circ$

EXAMPLE 1 An angle which is less than 360° and more than 180°, is called

(a) reflex angle (b) a/an straight angle

(c) acute angle (d) obtuse angle

Sol. (a) An angle which is less than 360° and more than 180°, is called a reflex angle.

EXAMPLE 2 An angle θ° is one-fourth of its supplementary angle. What is the measure of the angle θ°?

(a) 36° (b) 37° (c) 35° (d) 34°

Sol. (a) If the sum of two angles is 180°, the angles are said to be supplementary.

∴ The supplementary angle of θ is (180° – θ).

Given that, $\theta = \frac{1}{4}(180° - \theta)$

$\Rightarrow \quad 4\theta = 180° - \theta \Rightarrow 5\theta = 180°$

$\therefore \quad \theta = \frac{180°}{5} = 36°$

Properties of Parallel Lines

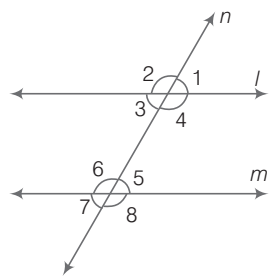

Let l and m are parallel lines and n is the transversal which cuts these parallel lines. The different angles formed are as follows

1. **Corresponding Angles** Corresponding angle pairs are ∠1 and ∠5, ∠2 and ∠6, ∠4 and ∠8, ∠3 and ∠7 and all the corresponding pair are equal
   i.e. ∠1 = ∠5, ∠2 = ∠6, ∠4 = ∠8 and ∠3 = ∠7.
2. **Vertically Opposite Angles** Vertically opposite angles pairs are ∠1 and ∠3, ∠4 and ∠2, ∠8 and ∠6, ∠5 and ∠7 and all vertically opposite angles are equal, i.e. ∠1 = ∠3, ∠4 = ∠2, ∠8 = ∠6 and ∠5 = ∠7.
3. **Alternate Angles** Alternate angles pairs are ∠3 and ∠5, ∠4 and ∠6 and they are equal i.e. ∠3 = ∠5 and ∠4 = ∠6.
4. The sum of interior angles on the same side of transversal is equal to 180°.
   i.e. ∠3 + ∠6 = 180° and ∠4 + ∠5 = 180°
5. The sum of exterior angles on the same side of transversal is equal to 180°.
   i.e. ∠2 + ∠7 = 180° and ∠1 + ∠8 = 180°

EXAMPLE 3

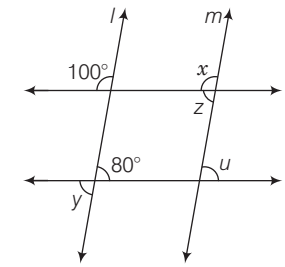

Find the values of x, y, z and u in the following figure, if $l \| m$.

(a) 100°, 80°, 80°, 80° (b) 100°, 80°, 90°, 90°

(c) 100°, 80°, 80°, 100° (d) None of these

Sol. (a) Since, $l \| m$.

∴ $x = 100°$ [corresponding angles]

$y = 80°$ [vertically opposite angles]

$z = 180° - x$ [straight line]

$= 180° - 100° = 80°$

and $u = z = 80°$ [alternate angles]

Triangle

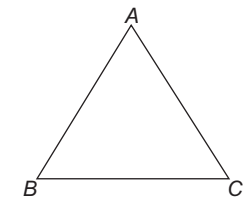

A plane figure closed by three line segments is called a triangle. The sum of all angles of a triangle is 180°.

i.e. $\angle A + \angle B + \angle C = 180°$

EXAMPLE 4 In a ΔABC, $\angle A : \angle B : \angle C = 2 : 4 : 3$. Find the smallest angle.

(a) 50° (b) 30° (c) 40° (d) 20°

Sol. (c) According to the question,

$2x + 4x + 3x = 180°$

$9x = 180°$

$x = 20°$

$\therefore$ Smallest angle $= 2 \times 20 = 40°$

Types of Triangles

On the Basis of Sides

1. **Scalene Triangle** A triangle in which all sides are unequal in length, is called a scalene triangle.
2. **Isosceles Triangle** A triangle in which two sides are unequal in length, is called an isosceles triangle.
3. **Equilateral Triangle** A triangle in which all sides are equal in length, is called an equilateral triangle. Also, in which all angles measure 60°.

On the Basis of Angles

1. **Acute Angled Triangle** A triangle having each angle is acute, is called an acute angle triangle.
2. **Right Angled Triangle** A triangle with one angled is right angled, is called a right angled triangle.
3. **Obtuse Angled Triangle** A triangle having one angle is an obtuse angle, is called obtuse angle triangle.

Important Points Related to Triangles

1. Sum of two sides is always more than third side.
2. Opposite angles of equal sides are equal and *vice-versa*.
3.

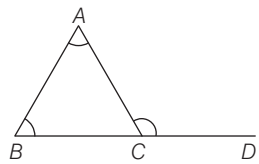

The exterior angle of a triangle is equal to the sum of their interior opposite angles.

i.e. $\angle ACD = \angle A + \angle B$

4.

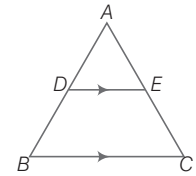

Any line parallel to one side of a triangle divides the other two sides proportionally.

If DE is drawn parallel to BC, then

$$\frac{AD}{DB} = \frac{AE}{EC}$$

5.

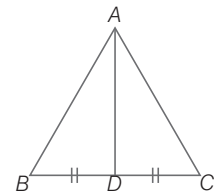

Apollonius Theorem

In ΔABC, AD is median, then

$$AB^2 + AC^2 = 2(AD^2 + BD^2)$$

EXAMPLE 5

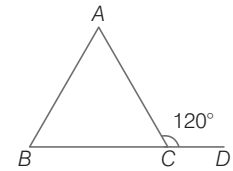

In the figure given, $\angle BAC : \angle ABC = 2 : 3$. Find the measure of $\angle ABC$.

(a) 75° (b) 72° (c) 77° (d) 79°

Sol. (b) Let $\angle A = 2x$ and $\angle B = 3x$

Then, $2x + 3x = 120°$

[exterior angle is equal to the sum of the interior opposite angles]

$\Rightarrow \quad 5x = 120° \Rightarrow x = 24°$

$\therefore \angle ABC = 3x = 3 \times 24° = 72°$

Quadrilateral

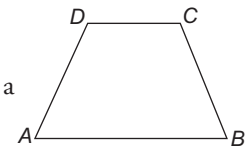

A plane figure closed by four lines is called quadrilateral. The sum of interior angles of a quadrilateral is equal to 360°. In the figure,

$\angle A + \angle B + \angle C + \angle D = 360°$

Parallelogram

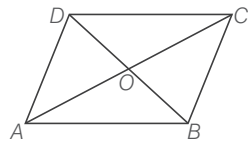

A quadrilateral in which the opposite sides are equal and parallel, is called a parallelogram.

i.e. $AB = CD$ and $AD = BC$,

Also, $AB \parallel CD$ and $AD \parallel BC$

In a parallelogram,

(i) The sum of any two adjacent interior angles is equal to 180°.

$$\angle A + \angle B = \angle B + \angle C = \angle C + \angle D = \angle D + \angle A = 180°$$

(ii) The opposite angles are equal in magnitudes $\angle A = \angle C$ and $\angle B = \angle D$.

Rectangle

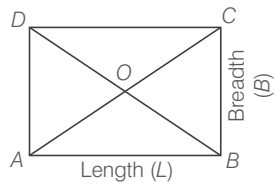

A parallelogram in which the adjacent sides are perpendicular to each other and opposite side are equal, is called a rectangle.

i.e. $AB = CD$ and $AD = BC$

Also, $\angle A = \angle B = \angle C = \angle D = 90°$

Rhombus

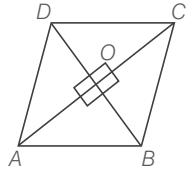

A parallelogram in which all the sides are equal, is called a rhombus.

i.e. $AB = BC = CD = DA$
and $AB \parallel DC$ and $BC \parallel DA$

In a rhombus,

The diagonals bisect each other at right angles and form four right angled triangles.

Square

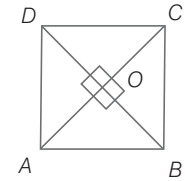

A parallelogram in which all the sides are equal and perpendicular to each other, is called a square.

i.e. $AB = BC = CD = DA$

Also, $\angle A = \angle B = \angle C = \angle D = 90°$

In a square

The diagonals bisect each other at right angles.

Trapezium

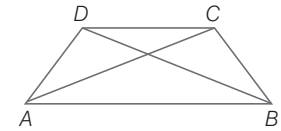

A quadrilateral where only one pair of opposite sides are parallel and another pair of opposite sides are non-parallel.

i.e. $AB \parallel DC$ and $AD \neq BC$.

EXAMPLE 7 The angles of a quadrilateral are in the ratios 3 : 4 : 5 : 6. The smallest of these angles is

(a) 60° (b) 50° (c) 40° (d) 30°

Sol. (a) Let the angles of the quadrilateral be $(3x)°$, $(4x)°$, $(5x)°$ and $(6x)°$.

Then, $3x + 4x + 5x + 6x = 360°$

$\Rightarrow \quad 18x = 360° \Rightarrow x = 20°$

$\therefore$ Smallest angle $= (3 \times 20)° = 60°$

EXAMPLE 8

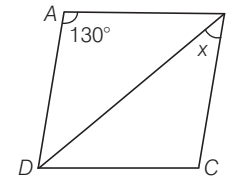

In the given figure, $ABCD$ is a rhombus, then the value of x is

(a) 24° (b) 25°

(c) 26° (d) 28°

Sol. (b) Given, $ABCD$ is a rhombus in which $\angle BAD = 130°$ and $\angle DBC = x$.

$\therefore \angle ABC = 2\angle DBC = 2x$

[since, diagonals bisect the angles in rhombus]

Now, we have $\angle DAB + \angle ABC = 180°$

[co-interior angles of a parallelogram]

$\Rightarrow 130° + 2x = 180°$ [from figure]

$\Rightarrow 2x = 180° - 130° = 50°$

$\therefore x = 25°$ [dividing by 2 on both sides]

EXAMPLE 9 $ABCD$ is a trapezium, in which $AB || DC$ and $\angle A = \angle B = 45°$. Then, $\angle C$ and $\angle D$ of a trapezium are

(a) 135°, 135° (b) 140°, 140°

(c) 120°, 120° (d) None of these

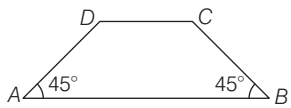

Sol. (a) $\angle B + \angle C = 180°$

[sum of co-interior angles is 180°]

$\Rightarrow \angle C = 180° - 45° = 135°$

Also, $\angle A + \angle D = 180°$

$\Rightarrow \angle D = 180° - 45° = 135°$

Polygons

A polygon is a closed plane figure bounded by straight lines.

(i) Each exterior angle of a regular polygon

$$= \frac{360°}{\text{Number of sides}}$$

(ii) Each interior angle = 180°– Exterior angle.

(iii) Sum of all interior angles $= (2n - 4) \times 90°$

(iv) Sum of all exterior angles $= 360°$

(v) Number of diagonals of polygon on n sides

$$= \frac{n(n-3)}{2}$$

EXAMPLE 10 Each interior angle of a regular hexagon is

(a) 120° (b) 125° (c) 130° (d) 140°

Sol. (a) Each exterior angle of a regular hexagon

$$= \frac{360°}{6°} = 60°$$

Each interior angle of a regular hexagon

$= (180° - 60°) = 120°$

Circle

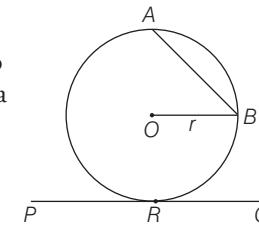

A circle is a set of points which lie in a plane and also at a constant distance from a fixed point in the plane. Here, the fixed point 'O' is called the **centre** and the constant distance is called **radius** of circle, which is denoted by 'r'.

(i) **Chord** A line segment whose draw to meet of two point on the circle AB is chord.

(ii) **Tangent** A line segment which has one common point with circumference of a circle. PQ is a tangent.

Some Important Points Related to Circles

1. The line joining the centre of a circle to the mid point of a chord is perpendicular to the chord.
2. Equal chords subtends equals angles at the centre and *vice-versa*.
3. Equal chords of a circle are equidistant from the centre and *vice-versa*.
4.

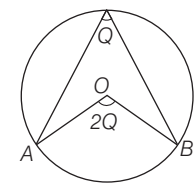

The angle subtended by an arc at the centre of the circle is twice the angle subtended by an arc at any point on the remaining part of the circle.

5. The angle subtended in semi-circle is equal to 90°.
6. The angle subtended in same section of circle are equal.
7.

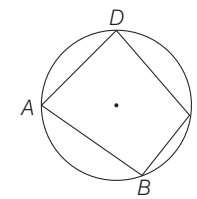

The sum of opposite angle of a quadrilateral is equal to 180°

i.e., $\angle A + \angle C = 180° = \angle B + \angle D$

8. If two chords AB and CD of a circle intersect at any point P, then $PA \times PB = PC \times PD$
9. If a chord and a tangent of circles intersects at any point P then $PT^2 = PA \times PB$
10. Two tangent draw on a circle from any external point. These are equal

Length of tangent

$$= \sqrt{(\text{Distance between centre and external point})^2 - (\text{radius of circle})^2}$$

EXAMPLE 11 A chord AB is drawn in a circle with centre O and radius 5 cm. If the shortest distance between centre and chord is 4 cm, find the length of chord AB.

(a) 6 cm (b) 5 cm (c) 4 cm (d) 3 cm

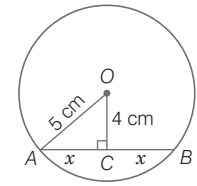

Sol. (a) In the adjoining figure

$AO = 5$ cm [radius]

$OC = 4$ cm

[shortest distance between centre and chord]

Let length of chord AB be $2x$, then $AC = x$.

In ΔAOB, $AO^2 = AC^2 + OC^2$

$\Rightarrow$ $(5)^2 = x^2 + (4)^2$

$\Rightarrow$ $25 = x^2 + 16$

$\therefore$ $x = \sqrt{25 - 16} = \sqrt{9} = 3$ cm

$\therefore$ Length of chord $AB = 2x = 2 \times 3 = 6$ cm

Exam Pattern Questions

1. The complementary angle of 30°
(a) 60° (b) 45° (c) 30° (d) 90°

2. The supplement of 80° is
(a) 10 (b) 100° (c) 280° (d) 120°

3. How many right angles are in square
(a) Three (b) Five (c) Four (d) Two

4. How much is each angle of an equilateral triangle?
(a) 30° (b) 90° (c) 45° (d) 60°

5. The sum of the angles of a pentagon is
(a) 720° (b) 540° (c) 360° (d) 840°

6. What is a point called, where all the three medians of a triangle meet?
(a) Orthocentre (b) Circumcentre
(c) Centroid (d) None of these

7.

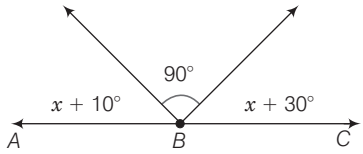

Three angles have been formed on a straight line as shown in figure. Find the value of x.

(a) 20° (b) 30°
(c) 60° (d) 25°

8.

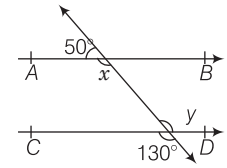

In the following figure, if $AB \parallel CD$, then the values of x and y are

(a) 50°, 130° (b) 130°, 130°
(c) 50°, 50° (d) 130°, 50°

9.

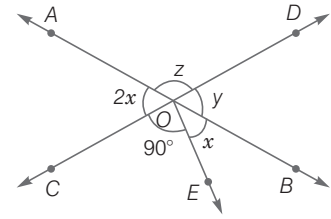

In the given figure, $\angle COE = 90°$. The value of x is

(a) 120° (b) 60°
(c) 45° (d) 30°

10. If two angles of a triangles are 40° and 105°, then the third angle will be
(a) 75° (b) 45°
(c) 65° (d) 60°

11.

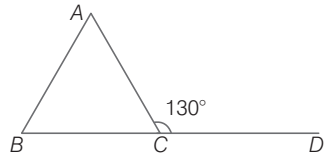

ABC is a triangle in which $AB = AC$ as shown in figure. The base BC is produced to D and $\angle ACD = 130^o$. Then find the angle A.

(a) 90° (b) 60° (c) 80° (d) 160°

12.

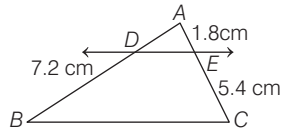

In the given figure, if $DE \parallel BC$ then the value of AD is

(a) 2 cm (b) 2.4 cm (c) 3 cm (d) 1.2 cm

13. If the exterior angles of a triangles are in the ratio 1 : 2 : 6, then these angles are

(a) $20^o, 40^o, 120^o$ (b) $30^o, 50^o, 100^o$
(c) $40^o, 50^o, 90^o$ (d) None of these

14.

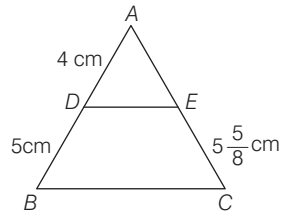

In ΔABC, $DE \parallel BC$, then $AE =$

(a) 4.5 cm (b) 45 cm (c) 7/2 cm (d) 8 cm

15. ABC is a triangle, where $BC = 2AB$, $\angle B = 30°$ and $\angle A = 90°$. The magnitude of the side AC is

(a) $\frac{2}{3}BC$ (b) $\frac{3}{4}BC$ (c) $\frac{BC}{\sqrt{3}}$ (d) $\frac{\sqrt{3}}{2}BC$

16.

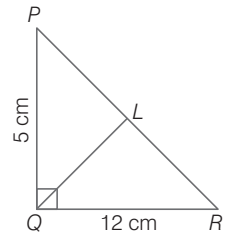

In the figure given below, $\angle PQR = 90°$ and QL is a median, $PQ = 5$ cm and $QR = 12$ cm. Then, QL is equal to

(a) 5 cm (b) 5.5 cm (c) 6 cm (d) 6.5 cm

17. ABC is a triangle right angled at A and a perpendicular AD is drawn on the hypotenuse BC. What is $BC \cdot AD$ equal to?

(a) $AB \cdot AC$ (b) $AB \cdot AD$
(c) $CA \cdot CD$ (d) $AD \cdot DB$

18. The side AC of a ΔABC is extended to D such that $BC = CD$. If $\angle ACB$ is 70°, then what is $\angle ADB$?

(a) 35° (b) 45° (c) 70° (d) 110°

19. A man goes 10 m to east and then 24 m due north. Find his shortest distance from the starting point.

(a) 20 m (b) 26 m (c) 32 m (d) 36 m

20. A right angled isosceles triangle is inscribed in a circle of radius 5 cm. The length of the equal sides is

(a) $5\sqrt{2}$ cm (b) $2\sqrt{5}$ cm (c) $\sqrt{2}$ cm (d) $\sqrt{5}$ cm

21. If ABC is triangle right angled at B and M, N are the mid-points of AB and BC respectively, then $4(AN^2 + CM^2)$ is equal to

(a) $4AC^2$ (b) $5AC^2$ (c) $\frac{3}{4}AC^2$ (d) $6AC^2$

22. In a ΔABC, $AB = AC$ and D is a point on AB, such that $AD = DC = BC$. Then, $\angle BAC$ is

(a) 40° (b) 45° (c) 30° (d) 36°

23. In a ΔABC, $\angle A : \angle B : \angle C = 2 : 3 : 4$. A line CD drawn parallel to AB, then $\angle ACD$ is

(a) 80° (b) 20° (c) 40° (d) 60°

24. The mid-points of AB and AC of a ΔABC are respectively X and Y. If $BC + XY = 12$ units, then the value of $BC - XY$ is

(a) 6 (b) 8 (c) 4 (d) 12

25. In a ΔABC, XY is drawn parallel to BC, cutting sides at X and Y, where $AB = 4.8$ cm, $BC = 7.2$ cm and $BX = 2$ cm. What is the length of XY?

(a) 4 cm (b) 4.1 cm (c) 4.2 cm (d) 4.3 cm

26. Sum of the interior angles of a decagon is

(a) 1040° (b) 1400°
(c) 1440° (d) 1800°

27. If one angle of a parallelogram is 24° less than twice the smallest angle, then the largest angle of the parallelogram is

(a) 68° (b) 102° (c) 112° (d) 136°

28. If difference between exterior and interior angles of a polygon is 60°, then the number of sides in the polygon is
(a) 4 (b) 5 (c) 6 (d) 7

29.

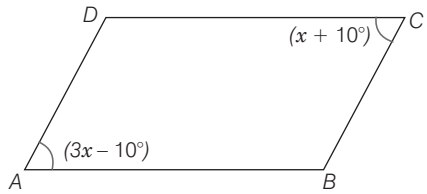

$ABCD$ is the parallelogram in the given figure. Find the value of x

(a) 25° (b) 10° (c) 75° (d) 45°

30. A quadrilateral $ABCD$ is inscribed in a circle. If AB is parallel to CD and $AC = BD$, then the quadrilateral must be a
(a) parallelogram (b) rhombus
(c) trapezium (d) None of these

31. Let X be any point within a square $ABCD$. On AX, a square $AXYZ$ is described such that D is within it. Which one of the following is correct?
(a) $AX = DZ$ (b) $\angle ADZ = \angle BAX$
(c) $AD = DZ$ (d) $BX = DZ$

32. How many circles can be drawn passing through any three non-collinear points?
(a) 2 (b) 1
(c) 3 (d) Many

33.

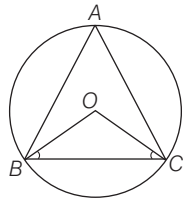

In a given figure O is the orthocentre and $\angle OBC = 25°$, then find the value of $\angle BAC$

(a) 85° (b) 35°
(c) 65° (d) 45°

34. The statement 'If a pair of opposite angles of a quadrilateral is supplementary, then the quadrilateral is cyclic' is
(a) False
(b) True
(c) Neither true nor false
(d) Insufficient data

35. AB is the diameter of a circle with centre O and P is a point on it. If $\angle POA = 120°$, then the value of $\angle PBO$ is
(a) 30° (b) 50° (c) 60° (d) 40°

36. Two circles of same radius 5 cm, intersect each other at A and B. If $AB = 8$ cm, then the distance between the centres is
(a) 10 cm (b) 4 cm (c) 6 cm (d) 8 cm

37. P is a point outside a circle and is 13 cm away from its centre. A secant drawn from the point P intersects the circle at points A and B in such a way that $PA = 9$ cm and $AB = 7$ cm. The radius of the circle is
(a) 5.5 cm (b) 5 cm (c) 4 cm (d) 4.5 cm

38.

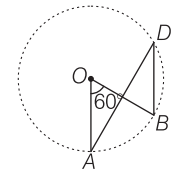

O is centre of a circle. Find $\angle ADB$.

(a) 120° (b) 60° (c) 15° (d) 30°

39.

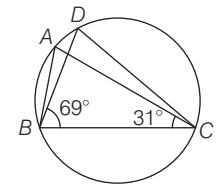

In figure, $\angle ABC = 69°$, $\angle ACB = 31°$, then the value of $\angle BDC$ is

(a) 80° (b) 40° (c) 51° (d) 69°

40. Two concentric circles are of radii 5 cm and 3 cm. Then the length of the chord of the larger circle which touches the smaller circle is
(a) 7 cm (b) 6 cm (c) 5 cm (d) 8 cm

41. From the circumcentre I of the ΔABC, perpendicular ID is drawn on BC. If $\angle BAC = 60°$, then the value of $\angle BID$ is
(a) 75° (b) 60° (c) 45° (d) 80°

42. A, B, C and D are four points on a circle. AC and BD intersect at a point E such that $\angle BEC = 130°$ and $\angle ECD = 20°$. Then, $\angle BAC$ is equal to
(a) 90° (b) 100°
(c) 110° (d) 120°

43.

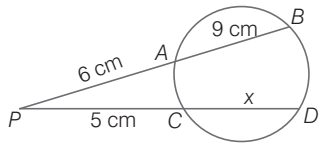

Find x in the given figure.

(a) 13 cm (b) 12 cm (c) 16 cm (d) 15 cm

44. If the sides of a quadrilateral $ABCD$ touch a circle and $AB = 6$ cm, $CD = 5$ cm $BC = 7$ cm, then the length of AD (in cm) is

(a) 4 (b) 6 (c) 8 (d) 9

45.

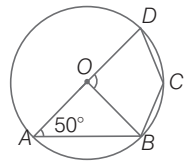

In the given figure, O is the centre of a circle and $\angle OAB = 50°$. Then, $\angle BOD$ is equal to

(a) 130° (b) 50°
(c) 100° (d) 80°

Answers

1 *(a)*	2 *(b)*	3 *(c)*	4 *(d)*	5 *(b)*	6 *(c)*	7 *(d)*	8 *(b)*	9 *(d)*	10 *(b)*
11 *(c)*	12 *(b)*	13 *(a)*	14 *(a)*	15 *(d)*	16 *(d)*	17 *(a)*	18 *(a)*	19 *(b)*	20 *(a)*
21 *(b)*	22 *(d)*	23 *(c)*	24 *(c)*	25 *(c)*	26 *(c)*	27 *(c)*	28 *(c)*	29 *(d)*	30 *(c)*
31 *(d)*	32 *(b)*	33 *(c)*	34 *(b)*	35 *(c)*	36 *(c)*	37 *(b)*	38 *(d)*	39 *(b)*	40 *(d)*
41 *(b)*	42 *(c)*	43 *(b)*	44 *(a)*	45 *(c)*					

Solutions

1. (a) Complementary angle of
$30° = 90° - 30° = 60°$

2. (b) Supplement of
$80° = 180° - 80° = 100°$

7. (d) $\because$ AC is straight line.
$\therefore x + 10° + 90° + x + 30° = 180°$
$\Rightarrow \quad 2x = 180° - 130° = 50°$
$\Rightarrow \quad x = \frac{50°}{2} = 25°$

9. (d) Here, $\angle BOD = \angle AOC$
[Vertically opposite angles]
$\Rightarrow \quad 2x = y$
Now, $\angle COE + \angle EOB + \angle BOD = 180°$
[$\because CD$ is a line]
$90° + x + 2x = 180°$
$\Rightarrow \quad 3x = 90°$
$\therefore \quad x = \frac{90°}{3} = 30°$

10. (b) Third angle
$= 180° - (40° + 105°)$
$= 180° - 145° = 45°$

11. (c) In figure
$= A \angle C = 180° - 130° = 50°$
and $AB = AC$
$\therefore \angle B = \angle C = 50°$
Now, $\angle A = 180° - (\angle B + \angle C)$
$= 180° - (50° + 50°)$
$= 180° - 100° = 80°$

12. (b)

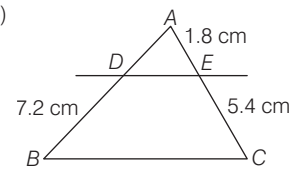

Since, $DE \parallel BC$
then $\frac{AD}{DB} = \frac{AE}{EC} \Rightarrow \frac{AD}{7.2} = \frac{1.8}{5.4}$
$\Rightarrow \quad AD = 2.4$ cm

14. (a)

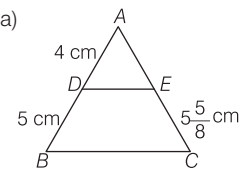

Since, $DE \parallel BC$
$\therefore \frac{AD}{BD} = \frac{AE}{EC} \Rightarrow \frac{4}{5} = \frac{AE}{45} \times 8$
$\Rightarrow \quad AE = \frac{4 \times 45}{5 \times 8} = 4.5$ cm

19.

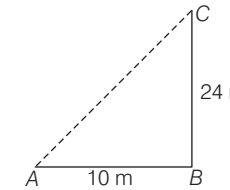

(b) According to the question, make figure.

$\therefore$ Shortest distance
$= \sqrt{(AB)^2 + (BC)^2}$
$= \sqrt{(10)^2 + (24)^2} = \sqrt{100 + 576}$
$= \sqrt{676} = 26$ m

20.

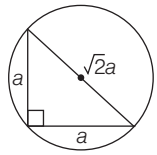

(a) Let ABC is a triangle and its two equal side a, then
$AC = \sqrt{a^2 + a^2}$
$= \sqrt{2a}$
Now, AC is a diameter of circle.
[$\angle B = 90°$, in a semi-circle]

So, $\sqrt{2}a = 10$

$\therefore \quad a = \frac{10}{\sqrt{2}} \times \frac{\sqrt{2}}{\sqrt{2}}$

$= \frac{10\sqrt{2}}{2}$

$= 5\sqrt{2}$ cm

23.

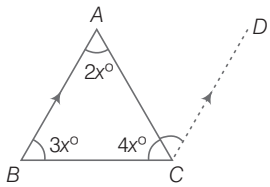

(c) Let the angles be $2x$, $3x$ and $4x$.

Then, $2x + 3x + 4x = 180°$

$\Rightarrow \quad 9x = 180° \Rightarrow x = 20°$

$\therefore \quad \angle A = 2x = 2 \times 20 = 40°$

$\angle B = 3x = 3 \times 20 = 60°$

and $\angle C = 4x = 4 \times 20 = 80°$

Now, $AB \parallel CD$ and AC is the transversal.

Then, $\angle BAC = \angle ACD$

[alternate interior angles]

$\therefore \quad \angle ACD = 40°$

25.

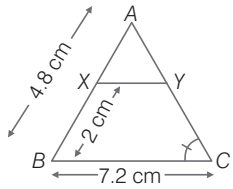

(c) Given that,

$AB = 4.8$ cm, $BC = 7.2$ cm

and $BX = 2$ cm

$\therefore \quad AX = AB - BX$

$= 4.8 - 2 = 2.8$ cm

From figure, $\Delta AXY \approx \Delta ABC$

$\therefore \quad \frac{XY}{BC} = \frac{AX}{AB}$

$\Rightarrow \quad XY = \frac{AX}{AB} \cdot BC$

$= \frac{2.8}{4.8} \times 7.2$

$\therefore \quad XY = 4.2$ cm

26. (c) Decagon = 10 sided polygon.

$\therefore$ Sum of n sides interior angles

$= (n - 2) \times 180°$

$= (10 - 2) \times 180°$

$= 180 \times 8 = 1440°$

27. (c) Let the smallest angle be $x°$.

Then, its adjacent angle

$= (2x - 24)°$

$\therefore \quad x + 2x - 24 = 180$

$\Rightarrow \quad 3x = 204$

$\Rightarrow \quad x = 68$

$\therefore$ Largest angle $= (2 \times 68 - 24)°$

$= (136 - 24)° = 112°$

31. (d) In ΔABX and ΔACZ, $AB = AD$

[side of square $ABCD$]

and $AX = AZ$

[side of a square $AXYZ$]

Let $\angle BAX = \theta$

$\therefore \quad \angle XAD = 90° - \theta$

Also, $AXYZ$ is a square.

$\therefore \quad \angle ZAX = 90°$

$\Rightarrow \quad \angle ZAD + \angle XAD = 90°$

$\Rightarrow \quad ZAD = 90° - (90° - \theta) = \theta$

i.e. $\angle BAX = \angle ZAD$

$\therefore \quad \Delta ABX \cong \Delta ADZ$

$\therefore \quad BX = DZ$ [by CPCT]

32. (b) Only one circle can be passing through any three non-collinear points.

33. (c) In figure, $\angle OBC = 25°$

In ΔOBC, $OB = OC$

$\therefore \angle OCB = \angle OBC = 25°$

$\therefore \angle BOC = 180° - (25° + 25°)$

$= 130°$

Now, $\angle BAC = \frac{\angle BOC}{2}$

$= \frac{130°}{2} = 65°$

34. (b)

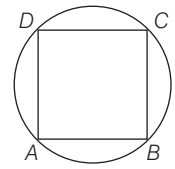

$\because$ Sum of opposite angles of a cyclic quadrilateral is 180°.

$\therefore \angle A + \angle C = 180°$,

$\angle B + \angle C = 180°$

So, it is true because it forms supplementary.

38. (d) $\because O$ is the centre of the circle so, angle subtended by two vertices at the centre is twice the angle subtended at the arc.

$\therefore \quad \angle AOB = 2\angle ADB$

$\Rightarrow \quad 60° = 2 \times x$

$\Rightarrow \quad x = \frac{60°}{2}$

$= 30°$

40. (d)

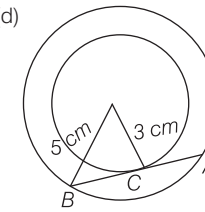

Here, AB is the larger chord, which touches the smaller circle.

Now, $BC = \sqrt{5^2 - 3^2} = 4$

$\therefore \quad AB = 2CB = 2 \times 4 = 8$ cm

43.

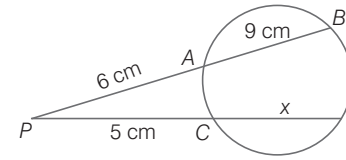

(b) If two chord of a circle, intersect inside a circle (outside a circle) at any point. Then,

$PA \times PB = PC \times PD$

$\Rightarrow \quad 6 \times 15 = 5 \times (x + 5)$

$\Rightarrow \quad x + 5 = 18 \Rightarrow x = 13$ cm

44.

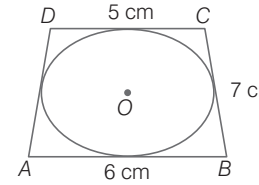

(a) From figure,

$\Rightarrow \quad AB + CD = BC + AD$

[since, sides of quadrilateral touches the circle]

$\Rightarrow \quad 6 + 5 = 7 + AD$

$\therefore \quad AD = 11 - 7 = 4$ cm

Chapter 19 Measurement

Measurement

Measured of different quantities in different units, is called measurement.

These units convert in different units.

Conversion of Length's Units

- 1 kilometre (km) = 10 hectometre (hm)
- 1 hectometre (hm) = 10 decametre (dam)
- 1 decametre (dm) = 10 metre (m)
- 1 metre (m) = 10 decimetre (dm)
- 1 decimetre (dm) = 10 centimetre (cm)
- 1 centimetre (cm) = 10 millimetre (mm)

EXAMPLE 1 How many metres are there in 2 km 7 hm 5 dam?

(a) 2760 m (b) 2750 m (c) 2780 m (d) 2820 m

Sol. (b) $\because$ 2 km = 2 × 1000 m = 2000 m

7 hm = 7 × 100 m = 700 m

and 5 dam = 5 × 10 m = 50 m

$\therefore$ 2 km 7 hm 5 dam = (2000 + 700 + 50) m = 2750 m

Conversion of Weight's Units

- 1 metric tonne = 10 quintal
- 1 quintal = 100 kilogram (kg)
- 1 kilogram (kg) = 10 hectogram (hg)
- 1 hectogram (hg) = 10 decagram (dag)
- 1 decagram (dag) = 10 gram (gm)
- 1 gram (gm) = 10 decigram (dg)
- 1 decigram (dg) = 10 centigram (cg)
- 1 centigram (cg) = 10 milligram (mg)
- 1 kilogram (kg) = 1000 gram (gm)

EXAMPLE 2 Convert 3 gm 2 dg 5 cg in mg.

(a) 3570 mg (b) 3100 mg

(c) 3250 mg (d) 3450 mg

Sol. (c) $\because$ 3 gm = 3 × 1000 mg = 3000 mg

2 dg = 2 × 100 mg = 200 mg

5 cg = 5 × 10 mg = 50 mg

$\therefore$ 3 gm 2 dg 5 cg = (3000 + 200 + 50) mg

= 3250 mg

Conversion of Capacity's Units

- 1 kilolitre (kL) = 10 hectolitre (hL)
- 1 hectolitre (hL) = 10 decalitre (daL)
- 1 decalitre (daL) = 10 litre (L)
- 1 litre (L) = 10 decilitre (dL)
- 1 decilitre (dL) = 10 centilitre (cL)
- 1 centilitre (cL) = 10 millilitre (mL)

EXAMPLE 3 Convert 4 L into millilitres?

(a) 4000 mL (b) 2000 mL

(c) 1000 mL (d) 400 mL

Sol. (a) $\because$ 1 L = 1000 mL

$\therefore$ 4 L = 1000 × 4 mL = 4000 mL

Conversion of Time's Units

- 60 s = 1 min
- 60 min = 1 h
- 24 h = 1 day
- 7 day = 1 week
- 30 / 31 days = 1 month
- 365 days = 1 yr
- 366 days = 1 leap yr
- 12 months = 1 yr
- 100 yr = 1 centuary

EXAMPLE 4 3 h and 45 min = ... sec

(a) 13500 (b) 18000 (c) 10800 (d) 10500

Sol. (a) 3h and 45 min

= (3 × 60 + 45) min [$\because$ 1 hr = 60 min]

= (180 + 45) × 60 sec [$\because$ 1 min = 60 sec]

= 13500

Conversion on Indian Currency

₹1 = 100 paise

EXAMPLE 5 Convert ₹ 25 into paise.

(a) 2450 paise (b) 2300 paise
(c) 2500 paise (d) 2400 paise

Sol. (c) ₹ 25 = 25 × 100 paise = 2500 paise

Conversion of Counting's units

- 2 units = 1 pair
- 12 units = 1 dozen
- 20 sheets = 1 score
- 24 sheets = 1 quire
- 20 quires = 1 ream

EXAMPLE 6 Ram has bought 12 dozen banana. How many numbers of banana has bought him?

(a) 144 (b) 120
(c) 24 (d) 240

Sol. (a) Ram has bought the banana = 12 dozen

= 12 × 12 [∵ 1 dozen = 12]

= 144

Exam Pattern Questions

1. 107 cm is equivalent to
(a) 10.7 m (b) 1.07 m (c) 0.107 m (d) 1070 m

2. 1 km is equivalent to
(a) 1000 mm (b) 100000 mm
(c) 10000 mm (d) 1000000 mm

3. If a bag weighs 0.78 kg, then find the weight of bag in gram.
(a) 780 gm (b) 777 gm (c) 781 gm (d) 790 gm

4. 4 L is equal to
(a) 4000 mL (b) 400 mL
(c) 40000 mL (d) 400000 mL

5. The weight of a basket is 3 kg 550 gm. What is its weight in gram?
(a) 3549 gm (b) 3550 gm
(c) 3556 gm (d) 3554 gm

6. What time is 3 h 40 min before 2 : 30 pm?
(a) 11 : 00 am (b) 10 : 50 am
(c) 11 : 30 am (d) 11 : 55 am

7. The number of hours and minutes from 6 : 19 am to 8 : 19 pm on same day is
(a) 14 h (b) 12 h (c) 11 h (d) 13 h

8. If an apple costs ₹ 8, then how much will two and a half dozen apples cost?
(a) ₹ 120 (b) ₹ 230
(c) ₹ 240 (d) ₹ 235

9. 250 mL juice is filled in one bottle and eight such bottles are packed in one carton. The number of cartons needed for 2000 L of juice is
(a) 7500 (b) 1000
(c) 8500 (d) 9000

10. Rahul bought 2 kg 500 gm apples from market. If he gives 1 kg 250 gm apples to his sister, how much is he left with?
(a) 1250 gm (b) 12500 mg
(c) 12500 mg (d) 12500 gm

11. The number of seconds in 5 h equals to the number of minutes in
(a) 11 days (b) $11\frac{1}{2}$ days (c) 12 days (d) $12\frac{1}{2}$ days

12. A train leaves station *A* at 9 : 20 am and reaches the station *B* at 1 : 30 pm. The time taken by the train is
(a) 4 h 10 min (b) 4 h 35 min
(c) 3 h 59 min (d) 4 h 30 min

13. If 1 table costs ₹ 5 and 1 chair cost ₹ 3, then the total cost of $1\frac{1}{2}$ dozen of tables and $1\frac{3}{4}$ dozen of chair is
(a) ₹ 154 (b) ₹ 152 (c) ₹ 153 (d) ₹ 156

14. A tank contains 120 L 280 mL of milk, which can be filled completely in 12 jars of the same size. How much milk will be there in one jar?
(a) 1 L 24 mL (b) 1 L 25 mL
(c) 1 L 23 mL (d) 1 L 30 mL

15. A train leaves the station at 12 : 00 noon and reaches its destination after 13 h 20 min. The time at the destination is
(a) 1 : 25 am (b) 1 : 22 pm
(c) 1 : 20 am (d) 1 : 15 pm

16. On a map $\frac{1}{2}$ cm shows 150 km on the ground. If two cities are 450 km apart on the ground, then the distance between them on the map is
(a) 6 cm (b) 1.5 cm (c) 2 cm (d) 2.5 cm

17. 1200 books are to be packed in wooden boxes. If 12 books can be packed in one box and cost of one box is ₹ 150, then the total cost of boxes needed for this purpose is
(a) ₹ 15000 (b) ₹ 14000
(c) ₹ 15500 (d) ₹ 14500

18. 50 L 250 mL milk is in 25 bottles. The quantity of milk in 45 bottles is
(a) 90 L 450 mL (b) 90 L 250 mL
(c) 90 L 455 mL (d) 90 L 500 mL

19. When fresh fish is dried, it becomes two-third of its weight. Rahul bought 309 kg of fresh fish at the rate of ₹ 21 per kg and when dried, he sold them at ₹ 90 per kg. He earned in all.
(a) ₹ 18443 (b) ₹ 18334 (c) ₹ 18343 (d) ₹ 18433

20. The value of expression (40 m 95 cm) ÷ 5 is
(a) 8 m 19 cm (b) 8.19 cm
(c) 819 m (d) 81.9 m

21. Rahul divides the length 7 m 8 cm into 3 equal parts. What is the length of each part?
(a) 236 cm (b) 235 cm
(c) 237 cm (d) 238 cm

22. Ritika covers equal distance everyday. If she covers a distance of 8 km 1m in a week, how much does she cover in one day?
(a) 1143 m (b) 114.3 m
(c) 11.43 m (d) 11143 km

23. Suraj cuts a rope of length 15 m 25 cm into 5 equal pieces. What is the length of each piece?
(a) 3005 cm (b) 305 cm
(c) 30.5 cm (d) 300.5 cm

24. How many kilometres will a car cover in 6 h when it is moving 50 mile/h?
(a) 498 km (b) 438 km
(c) 489 km (d) 483 km

25. A shopkeeper sells 45 kg of salt everyday. What is the weight of the salt sold in one week?
(a) 311 kg (b) 3115 kg
(c) 315 kg (d) 513 kg

26. From a thread of length 2.824 m, two pieces each of length 45 cm are cut out. What is the measure of the remaining rope?
(a) 192.4 m (b) 1924 cm
(c) 1.924 m (d) 19400 mm

27. On a map 1 cm represents 1250 km on ground. For 500 km on ground, what is the distance on map?
(a) 0.5 cm (b) 4 mm
(c) 2.5 mm (d) 12.5 mm

28. Shalu bought 7 chairs of weight 7 kg 700 gm. What will be the weight of 3 such chairs?
(a) 3 kg 300 gm (b) 3 kg 700 gm
(c) 31000 gm (d) 3.010 gm

29. Which of the following relation is correct?
(a) 1 h = 3600 s (b) 1 year = 876 days
(c) 1 day = 144000 s (d) 1 h = 360 s

30. If 10th January, 2004 is Tuesday. What will be the day on 10th January 2005?
(a) Wednesday (b) Thursday
(c) Tuesday (d) Friday

31. Shami drinks 12 glasses of water everyday. If the capacity of 1 glass is 250 mL, then how many litres of water he drinks in 30 days?
(a) 90 L (b) 70 L (c) 65 L (d) 75 L

Answers

1 *(b)*	2 *(d)*	3 *(a)*	4 *(a)*	5 *(b)*	6 *(b)*	7 *(a)*	8 *(c)*	9 *(b)*	10 *(a)*
11 *(d)*	12 *(a)*	13 *(c)*	14 *(c)*	15 *(c)*	16 *(b)*	17 *(a)*	18 *(a)*	19 *(b)*	20 *(a)*
21 *(a)*	22 *(a)*	23 *(b)*	24 *(d)*	25 *(c)*	26 *(c)*	27 *(b)*	28 *(a)*	29 *(a)*	30 *(b)*
31 *(a)*									

Solutions

1 (b) ∵ 1 m = 100 cm

$1 \text{ cm} = \frac{1}{100} \text{ m}$

$\therefore\ 107 \text{ cm} = \frac{107}{100} \text{ m} = 1.07 \text{ m}$

2 (d) ∵ 1 km = 1000 m

1 m = 1000 mm

∴ 1 km = 1000 × 1000

= 1000000 mm

3 (a) ∵ 1 kg = 1000 gm

∴ 0.78 kg = 1000 × 0.78 gm

= 780 gm

4 (a) ∵ 1 L = 1000 mL

∴ 4 L = 4 × 1000 = 4000 mL

5 (b) ∵ 1 kg = 1000 gm

Now, 3 kg = (3 × 1000) gm

= 3000 gm

∴ 3 kg 550 gm = (3000) + 550

= 3550 gm

6. (b) Required time

= 2 : 30 pm – 3 h 40 min

= 10 : 50 am

7 (a) ∵ Total hours from 6 : 19 am to

6 : 19 pm = 12 h

and total hours from 6 : 19 pm to

8 : 19 pm = 2 h

∴ Total hours = (12 + 2) h = 14 h

8 (c) Total apples $= 2\frac{1}{2}$ dozen

$= \frac{5}{2} \times 12$

$= 30$ apples

$\therefore$ Total cost = ₹ (30×8) = ₹ 240

9 (b) $\because$ 250 mL juice is filled in 1 bottle.

$\therefore$ 1 mL juice is filled in $\frac{1}{250}$ bottle.

$\therefore$ 1000 mL juice is filled in $\frac{1}{250} \times 1000$ i.e. 4 bottles.

Now, 2000 L juice is filled in 4×2000 i.e. 8000 bottles.

$\therefore$ Number of cartons needed

$= \frac{8000}{8} = 1000$

10 (a) Remaining weight of apples

= (2 kg 500 gm – 1 kg 250 gm)

= 1 kg 250 gm = 1250 gm

11 (d) Number of seconds

$= 5 \times 60 \times 60 = 18000$s

Let 18000 min in x days.

Then, $x \times 24 \times 60 = 18000$

$\therefore$ $x = \frac{18000}{24 \times 60}$

$= 12\frac{1}{2}$ days

12 (a) Number of hours from 9:20 am to 12 noon = 2 h 40 min

Number of hours from 12 : 00 noon to 1 : 30 pm = 1 h 30 min

$\therefore$ Total time taken

= 2 h 40 min + 1 h 30 min

= 4 h 10 min

13 (c) $\because$ Cost of tables $= \frac{3}{2} \times 12$

= ₹ 18

and cost of chairs $= \frac{7}{4} \times 12$ = ₹ 21

$\therefore$ Total cost

= (₹18 × 5) + (₹21 × 3)

= ₹ 90 + ₹ 63 = ₹ 153

14 (c) $\because$ 1000 mL = 1 L

$\therefore$ 120 L + 280 mL

= (120000 + 280) mL

= 120280 mL

Now, milk in each jar $= \frac{120280}{12}$

= 1 L 23 mL

15 (c) $\because$ Departure time = 12 : 00 noon

$\therefore$ Time at the destination

= 12 : 00 + 13 h 20 min

= 1 : 20 am

16 (b) $\because \frac{1}{2}$ cm on map = 150 km on ground

or 150 km $= \frac{1}{2}$ cm

$\because$ 1 km $= \frac{1}{2 \times 150}$ cm

$\therefore$ 450 km $= \frac{1}{2 \times 150} \times 450$

= 1.5 cm

17 (a) $\because$ Total boxes required

$= \frac{1200}{12} = 100$

$\therefore$ Total cost = ₹(100×150)

= ₹ 15000

18 (a) Quantity of milk in 1 bottle

$= \frac{50 \text{ L} 250 \text{ mL}}{25}$

= 2 L 10 mL

Quantity of milk in 45 bottles

= (45 × 2 L + 45 × 10 mL)

= 90 L 450 mL

20 (a) $\frac{40 \text{ m } 95 \text{ cm}}{5}$ = 8 m 19 cm

21 (a) Total length = 7 m 8 cm

= 7 × 100 cm + 8 cm

= 708 cm

$\therefore$ Length of each part

$= \frac{708}{3} = 236$ cm

22 (a) Distance covered in a week= 8 km 1 m = 8001 m

Distance covered in a day

$= \frac{8001}{7} = 1143$ m

23 (b) Length of each piece

$= \frac{15 \text{ m } 25 \text{ cm}}{5}$

= 3 m 5m

= 3 × 100 cm + 5 cm

= 300 cm + 5 cm

= 305 cm

24 (d) $\because$ 1 mile = 1.61 km

$\therefore$ 50 mile = 50 × 1.61 km

= 80.5 km

$\therefore$ Distance covered in 6 h

= 80.5 × 6

= 483 km

25 (c) $\because$ Salt sold in one day

= 45 kg

$\therefore$ Salt sold in one week

= 45 × 7

= 315 kg

26 (c) Total length = 2.824 m

Length of two pieces

= 2 × 0.45 m = 0.9 m

$\therefore$ Remaining thread

= 2.824 – 0.9

= 1.924 m

27 (b) For 500 km on ground, map represents $= \frac{500}{1250} = 0.4$ cm

= 4 mm

28 (a) $\because$ Weight of 1 chair

$= \frac{7700}{7}$ gm

= 1100 gm

$\therefore$ Weight of 3 chairs = 1100 × 3

= 3300 gm

= 3 kg 300 gm

29 (a) 1 h = 60 min

= 60 × 60 = 3600 s

30 (b) 2004 is a leap year

$\therefore$ Day on 10th January,

2005 = Tuesday+ 2 Next day

= Thursday.

31 (a) In 1 day, Shami drinks

= 12 × 250 mL

$\therefore$ In 30 days, Shami will drink

= 30 × 12 × 250 mL

$= \frac{30 \times 12 \times 250}{1000}$ L

= 90 L

Chapter 20 Trigonometry

Trigonometry is the study of the relations between the sides and angles of triangles.

Degree and Radian Measures

Degree and radian are the unit for measuring an angle.

$$\text{Radian measure} = \frac{\pi}{180^\circ} \times \text{Degree measure}$$

$$\text{Degree measure} = \frac{180^\circ}{\pi} \times \text{Radian measure}$$

Trigonometric Ratios

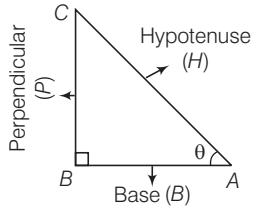

Let us consider $\angle\theta$ of ΔABC to represent trigonometric ratios.

$$\sin\theta = \frac{BC}{AC} = \frac{P}{H}, \operatorname{cosec}\theta = \frac{AC}{BC} = \frac{H}{P},$$

$$\cos\theta = \frac{AB}{AC} = \frac{B}{H}, \sec\theta = \frac{AC}{AB} = \frac{H}{B},$$

$$\tan\theta = \frac{BC}{AB} = \frac{P}{B}, \cot\theta = \frac{AB}{BC} = \frac{B}{P}$$

Relation Between Trigonometric Ratios

$$\sin\theta = \frac{1}{\operatorname{cosec}\theta}, \operatorname{cosec}\theta = \frac{1}{\sin\theta}, \cos\theta = \frac{1}{\sec\theta},$$

$$\sec\theta = \frac{1}{\cos\theta}, \tan\theta = \frac{\sin\theta}{\cos\theta} = \frac{1}{\cot\theta},$$

$$\cot\theta = \frac{\cos\theta}{\sin\theta} = \frac{1}{\tan\theta}$$

EXAMPLE 1 If $\cos\theta \operatorname{cosec} 23^\circ = 1$, the value of θ is

(a) 23° (b) 37° (c) 63° (d) 67°

Sol. (d) $\cos\theta \operatorname{cosec} 23^\circ = 1$

$$\cos\theta = \frac{1}{\operatorname{cosec} 23^\circ} \Rightarrow \cos\theta = \sin 23^\circ$$

$$\sin(90^\circ - \theta) = \sin 23^\circ \quad \{\because \sin(90^\circ - \theta) = \cos\theta\}$$

$$90^\circ - \theta = 23^\circ \Rightarrow \theta = 67^\circ$$

Trigonometric Ratios of Some Specific Angles

Trigonometric Ratios\Angles	$\theta = 0^\circ$	$\theta = 30^\circ$	$\theta = 45^\circ$	$\theta = 60^\circ$	$\theta = 90^\circ$
$\sin\theta$	0	$\frac{1}{2}$	$\frac{1}{\sqrt{2}}$	$\frac{\sqrt{3}}{2}$	1
$\cos\theta$	1	$\frac{\sqrt{3}}{2}$	$\frac{1}{\sqrt{2}}$	$\frac{1}{2}$	0
$\tan\theta$	0	$\frac{1}{\sqrt{3}}$	1	$\sqrt{3}$	∞ (not defined)
$\cot\theta$	∞ (not defined)	$\sqrt{3}$	1	$\frac{1}{\sqrt{3}}$	0
$\sec\theta$	1	$\frac{2}{\sqrt{3}}$	$\sqrt{2}$	2	∞ (not defined)
$\operatorname{cosec}\theta$	∞ (not defined)	2	$\sqrt{2}$	$\frac{2}{\sqrt{3}}$	1

EXAMPLE 2 What is the value of $\sin^2 30° + \cos^2 60° - \tan^2 45°$?

(a) $\frac{1}{2}$ (b) $-\frac{1}{2}$ (c) 1 (d) 0

Sol. (b) $\sin^2 30° + \cos^2 60° - \tan^2 45°$

$$= \left(\frac{1}{2}\right)^2 + \left(\frac{1}{2}\right)^2 - (1)^2 = \frac{1}{4} + \frac{1}{4} - 1 = \frac{1}{2} - 1 = -\frac{1}{2}$$

Standard Identities of Trigonometry

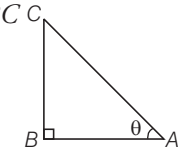

Standard identities involving a right angled triangles are given below for ΔABC

$$\sin^2\theta + \cos^2\theta = 1$$

$$\sec^2\theta - \tan^2\theta = 1$$

$$\text{cosec}^2\theta - \cot^2\theta = 1$$

Complementary Angles

$$\sin\left(\frac{\pi}{2} - \theta\right) = \cos\theta \quad , \quad \sin\left(\frac{\pi}{2} + \theta\right) = \cos\theta$$

$$\cos\left(\frac{\pi}{2} - \theta\right) = \sin\theta \quad , \quad \cos\left(\frac{\pi}{2} + \theta\right) = -\sin\theta$$

$$\tan\left(\frac{\pi}{2} - \theta\right) = \cot\theta \quad , \quad \tan\left(\frac{\pi}{2} + \theta\right) = -\cot\theta$$

$$\cot\left(\frac{\pi}{2} - \theta\right) = \tan\theta \quad , \quad \cot\left(\frac{\pi}{2} + \theta\right) = -\tan\theta$$

$$\sec\left(\frac{\pi}{2} - \theta\right) = \text{cosec}\,\theta \quad , \quad \sec\left(\frac{\pi}{2} + \theta\right) = -\text{cosec}\,\theta$$

$$\text{cosec}\left(\frac{\pi}{2} - \theta\right) = \sec\theta \quad , \quad \text{cosec}\left(\frac{\pi}{2} + \theta\right) = \sec\theta$$

Note $\sin(-\theta) = -\sin\theta$, $\cos(-\theta) = \cos\theta$,
$\tan(-\theta) = -\tan\theta$, $\cot(-\theta) = -\cot\theta$,
$\sec(-\theta) = \sec\theta$, $\text{cosec}(-\theta) = -\text{cosec}\,\theta$

EXAMPLE 3 The simplest value of $\frac{\sin\theta}{1+\cos\theta} + \frac{1+\cos\theta}{\sin\theta}$ is

(a) $2\sin\theta$ (b) $2\text{cosec}\theta$
(c) $2\cos\theta$ (d) $2\tan\theta$

Sol. (b) $\frac{\sin\theta}{1+\cos\theta} + \frac{1+\cos\theta}{\sin\theta}$

$$= \frac{\sin^2\theta + (1+\cos\theta)^2}{\sin\theta\,(1+\cos\theta)} = \frac{\sin^2\theta + 1 + \cos^2\theta + 2\cos\theta}{\sin\theta(1+\cos\theta)}$$

$$= \frac{(\sin^2\theta + \cos^2\theta) + 1 + 2\cos\theta}{\sin\theta(1+\cos\theta)} = \frac{1+1+2\cos\theta}{\sin\theta(1+\cos\theta)}$$

$$= \frac{2+2\cos\theta}{\sin\theta(1+\cos\theta)} = \frac{2(1+\cos\theta)}{\sin\theta(1+\cos\theta)} = \frac{2}{\sin\theta} = 2\,\text{cosec}\,\theta$$

EXAMPLE 4 $\frac{\sin 43°}{\cos 47°} + \frac{\text{cosec}\,33°}{\sec 57°}$ is equal

(a) 2 (b) 1 (c) 0 (d) ∞

Sol. (a) $\frac{\sin 43°}{\cos 47°} + \frac{\text{cosec}\,33°}{\sec 57°}$

$$= \frac{\sin 43°}{\cos(90° - 43°)} + \frac{\text{cosec}\,33°}{\sec(90° - 33°)}$$

$$= \frac{\sin 43°}{\sin 43°} + \frac{\text{cosec}\,33°}{\text{cosec}\,33°} = 1 + 1 = 2$$

Exam Pattern Questions

1 $\left(\frac{3\pi}{5}\right)$ radian is equal to

(a) 54° (b) 81° (c) 100° (d) 108°

2 If $\cot\theta = \frac{1}{\sqrt{3}}$ what is the value of $\cos\theta$?

(a) 0 (b) 1 (c) $\frac{1}{2}$ (d) $\frac{\sqrt{3}}{2}$

3 $\frac{\sin A + \sin B}{\cos A - \cos B} + \frac{\cos A + \cos B}{\sin A - \sin B}$ is

(a) 0 (b) $\sin A \cdot \cos B$
(c) $\cos A \cdot \cos B$ (d) $\tan A \cdot \tan B$

4 $\sin^4\theta + \sin^2\theta\cos^2\theta$ is equal to

(a) 0 (b) 1 (c) 2 (d) $\sin^2\theta$

5 $\sin^2 A \cot^2 A + \cos^2 A \tan^2 A$ is equal to

(a) -1 (b) 0 (c) 3 (d) 1

6 $\frac{3 - 4\sin^2\theta}{\cos^2\theta} + \tan^2\theta$ is equal to

(a) 1 (b) 2 (c) 3 (d) 7

7 If $\sin\theta = \frac{21}{29}$, find the value of $\sec\theta + \tan\theta$, if θ lies between θ and $\frac{\pi}{2}$.

(a) 1 (b) $\frac{\pi}{2}$ (c) $\frac{5}{2}$ (d) $\frac{1}{3}$

8 If $\sin\theta + \cos\theta = 1$, what is the value of $\sin\theta \cdot \cos\theta$?

(a) 2 (b) 0 (c) 1 (d) $\frac{1}{2}$

9 $\dfrac{\sin 30° \cdot \cos 45°}{\tan 60°}$ is equal to

(a) $\dfrac{2}{\sqrt{3}}$ (b) $2\sqrt{3}$ (c) $\sqrt{\dfrac{2}{3}}$ (d) $\dfrac{\sqrt{6}}{12}$

10 The value of $\sin^2 30° + \cos^2 60° + \tan^2 45° + \sec^2 60° - \text{cosec}^2 30°$

(a) $\dfrac{1}{2}$ (b) $-\dfrac{1}{2}$ (c) $\dfrac{3}{2}$ (d) $-\dfrac{3}{2}$

11 The value of $\cos^2 27° - \sin^2 63°$ is

(a) 0 (b) 1 (c) $\dfrac{1}{2}$ (d) -1

12 If θ lies in Ist quadrant, then find $2\sin^2\theta + 4\cos^2\theta = 3$.

(a) 30° (b) 60°
(c) 45° (d) 35°

13 If A is in the fourth quadrant and $\cos A = \dfrac{5}{13}$, find the value of $\dfrac{13\sin A + 5\sec A}{5\tan A + 6\,\text{cosec}\, A}$.

(a) $-2/37$ (b) $-3/27$
(c) $2/37$ (d) Cannot be determined

14 The highest value of $\sin\theta + \cos\theta$ will be

(a) 0 (b) 1 (c) -1 (d) $\sqrt{2}$

15 The value of $\sqrt{\dfrac{1+\sin A}{1-\sin A}}$ is

(a) $\cos A - \sin A$ (b) $\tan A - \cot A$
(c) $\sec A + \tan A$ (d) None of these

16 The value of $(\text{cosec}\,\theta - \cot\theta)^2$ is

(a) $\dfrac{1+\cos\theta}{1-\cos\theta}$ (b) $\dfrac{1-\sin\theta}{1+\sin\theta}$ (c) $\dfrac{1-\sin\theta}{1+\sin\theta}$ (d) $\dfrac{1-\cos\theta}{1+\cos\theta}$

Answers

1 (d)	2 (c)	3 (a)	4 (d)	5 (d)	6 (c)	7 (c)	8 (b)	9 (d)	10 (c)
11 (a)	12 (c)	13 (d)	14 (c)	15 (a)	16 (d)				

Solutions

1. (d) $\dfrac{3\pi}{5}$ radian $= \left(\dfrac{3\times 180°}{5}\right) = 108°$

2. (c) $\cot\theta = \dfrac{1}{\sqrt{3}}$

$\cot\theta = \cot 60° \Rightarrow \theta = 60°$

Now, $\cos\theta = \cos 60° = \dfrac{1}{2}$

3. (a) $\dfrac{\sin A + \sin B}{\cos A - \cos B} + \dfrac{\cos A + \cos B}{\sin A - \sin B}$

$= \dfrac{\sin^2 A - \sin^2 B + \cos^2 A - \cos^2 B}{(\cos A - \cos B)(\sin A - \sin B)}$

$= \dfrac{(\sin^2 A + \cos^2 A) - (\sin^2 B + \cos^2 B)}{(\cos A - \cos B)(\sin A - \sin B)}$

$= \dfrac{1-1}{(\cos A - \cos B)(\sin A - \sin B)} = 0$

4. (d) $\sin^4\theta + \sin^2\theta \cdot \cos^2\theta$

$= \sin^2\theta(\sin^2\theta + \cos^2\theta)$

$= \sin^2\theta$

5. (d) $\sin^2 A \cot^2 A + \cos^2 A \tan^2 A$

$= \sin^2 A \cdot \dfrac{\cos^2 A}{\sin^2 A} + \cos^2 A \dfrac{\sin^2 A}{\cos^2 A}$

$= \cos^2 A + \sin^2 A = 1$

6. (c) $\dfrac{3 - 4\sin^2\theta}{\cos^2\theta} + \tan^2\theta$

$= 3\sec^2\theta - 4\tan^2\theta + \tan^2\theta$

$= 3\sec^2\theta - 3\tan^2\theta$

$= 3(\sec^2\theta - \tan^2\theta) = 3$

8. (b) $\sin\theta + \cos\theta = 1$

On squaring both sides, we get

$(\sin\theta + \cos\theta)^2 = 1$

$\sin^2\theta + \cos^2\theta + 2\sin\theta \cdot \cos\theta = 1$

$1 + 2\sin\theta \cdot \cos\theta = 1$

$2\sin\theta \cdot \cos\theta = 0$

$\sin\theta \cdot \cos\theta = 0$

9. (d) $\dfrac{\sin 30° \cdot \cos 45°}{\tan 60°} = ?$

$\Rightarrow \dfrac{\frac{1}{2} \cdot \frac{1}{\sqrt{2}}}{\sqrt{3}} = ? \Rightarrow ? = \dfrac{1}{2\sqrt{2}} \times \dfrac{1}{\sqrt{3}}$

$= \dfrac{1}{2\sqrt{6}} \times \dfrac{\sqrt{6}}{\sqrt{6}} = \dfrac{\sqrt{6}}{12}$

10. (c) $\sin^2 30° + \cos^2 60° + \tan^2 45° + \sec^2 60° - \text{cosec}^2 30°$

$= \left(\dfrac{1}{2}\right)^2 + \left(\dfrac{1}{2}\right)^2 + (1)^2 + (2)^2 - (2)^2$

$= \dfrac{1}{4} + \dfrac{1}{4} + 1 + 4 - 4 = \dfrac{2}{4} + 1$

$= \dfrac{1}{2} + 1 = \dfrac{3}{2}$

11. (a) $\cos^2 27° - \sin^2 63°$

$= \cos^2 27° - \sin^2(90° - 27°)$

$= \cos^2 27° - \cos^2 27° = 0$

16. (d) $(\text{cosec}\,\theta - \cot\theta)^2$

$= \left(\dfrac{1}{\sin\theta} - \dfrac{\cos\theta}{\sin\theta}\right)^2$

$= \dfrac{(1-\cos\theta)^2}{\sin^2\theta} = \dfrac{(1-\cos\theta)^2}{1-\cos^2\theta}$

$= \dfrac{(1-\cos\theta)^2}{(1+\cos\theta)(1-\cos\theta)}$

$= \dfrac{1-\cos\theta}{1+\cos\theta}$

INDIAN ARMY

AGNIVEER

LOGICAL REASONING

Logical Reasoning

Series

Series is a sequential order of letters, numbers or both arranged such a way that each term in the series is obtained according to some specific rules. These rules can be based on mathematical operations, place of letters in alphabetical order etc.

In this type of questions, a series consisting of numbers/alphabets or letters is given. One or two elements of the series are kept hidden and it is denoted by '?'. Candidates have to fill up the appropriate number/alphabets or letters from the options by observing the series carefully.

Example 1 Find the next number in the series.

2, 15, 41, 80, ?

(a) 111 (b) 120 (c) 121 (d) 132

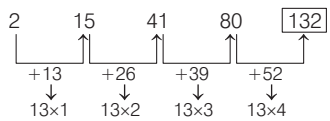

Sol. (*d*) Here, there is an increment of consecutive multiples of 13 in consecutive terms.

Example 2 Find the next term of the given series.

S, O, K, G, ?

(a) C (b) N
(c) O (d) D

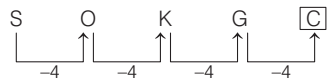

Sol. (*a*) Here, every next term is obtained by subtracting 4 from the corresponding position of its previous term (letter).

Example 3 Which of the alternatives, complete the series _cb_ca_bacb_ca_bac_d.

(a) addddb
(b) addbbb
(c) bddddb
(d) bbbddd

Sol. (*a*) The pattern of the series is

acbd/cadb/acbd/cadb/acbd ⇒ addddb

The sequence is made of repetition of two blocks 'acbd' and 'cadb', alternatively.

Objective Questions

Directions (Q. Nos. 1-6) *In each of the following questions, a number series is given with one term missing. Choose the correct alternative that will continue the same pattern in place of question mark*(?).

1. 10, 100, 200, 310, ?
(a) 400 (b) 410
(c) 420 (d) 430

2. 0, 2, 6, 12, ?, 30
(a) 20 (b) 23
(c) 24 (d) 25

3. 28, 33, 31, 36, ?, 39
(a) 32 (b) 34
(c) 38 (d) 40

4. 125, 80, 45, 20, ?
(a) 5 (b) 8
(c) 10 (d) 12

5. 1, 5, 13, 25, 41, ?
(a) 51 (b) 57 (c) 61 (d) 63

6. 1, 4, 9, 16, 25, ?
(a) 35 (b) 36 (c) 48 (d) 49

Directions (Q. Nos. 7-11) *In each of the following questions, one term in the number series is wrong. Find out the wrong term.*

7. 1, 5, 9, 16, 25, 37, 49
(a) 16 (b) 9
(c) 25 (d) 37

8. 3, 10, 27, 4, 16, 64, 5, 25, 125
(a) 3 (b) 4 (c) 10 (d) 27

9. 1, 3, 7, 15, 27, 63, 127
(a) 7 (b) 15 (c) 27 (d) 63

10. 3, 2, 8, 9, 13, 22, 18, 32, 23, 42
(a) 8 (b) 9 (c) 13 (d) 22

11. 89, 78, 86, 80, 85, 82, 83
(a) 83 (b) 82 (c) 86 (d) 78

Directions (Q.Nos. 12-16) *In each of the following questions, various terms of a letter series are given with one term missing as shown by question mark (?). Choose the missing term out of the given alternatives.*

12. U, O, I, ?, W
(a) E (b) C (c) S (d) G

13. A, B, D, G, ?
(a) M (b) L (c) K (d) H

14. Z, U, Q, ?, L
(a) I (b) K (c) M (d) N

15. B, D, F, I, L, P, ?
(a) R (b) S (c) T (d) U

16. U, B, I, P, W, ?
(a) D (b) F (c) Q (d) Z

Directions (Q.Nos. 17 and 18) *In the following questions, which of the alternatives will complete the series?*

17. _ _ dan_ _ nda_dand_
(a) dnadna (b) ndanda
(c) andana (d) danndn

18. b_y_ _ by_b_yt
(a) bgtbt (b) btbtb (c) atbbt (d) cbbtc

Answers

1 *(d)*	2 *(a)*	3 *(b)*	4 *(a)*	5 *(c)*	6 *(b)*	7 *(a)*	8 *(c)*	9 *(c)*	10 *(b)*
11 *(c)*	12 *(b)*	13 *(c)*	14 *(d)*	15 *(c)*	16 *(a)*	17 *(c)*	18 *(b)*		

Hints & Solutions

1. (d)

10 100 200 310 [430]
+90 +100 +110 +120

2. (a)

0 2 6 12 [20] 30
+2 +4 +6 +8 +10

3. (b)

+3 +3
28 33 31 36 [34] 39
+3 +3

4. (a)

125 80 45 20 [5]
–45 –35 –25 –15

5. (c)

1 5 13 25 41 [61]
+4 +8 +12 +16 +20

6. (b)

1 4 9 16 25 [36]
$1^2 \rightarrow 2^2 \rightarrow 3^2 \rightarrow 4^2 \rightarrow 5^2 \rightarrow 6^2$

7. (a)

1 5 9 [17] 25 37 49
$(1)^2$ (2^2+1) $(3)^2$ (4^2+1) $(5)^2$ (6^2+1) $(7)^2$

Hence, 16 is the wrong term, it should be $4^2 + 1 = 17$

8. (c)

3 [9] 27 | 4 16 64 | 5 25 125
3^1 3^2 3^3 | 4^1 4^2 4^3 | 5^1 5^2 5^3

Hence, 10 is the wrong term and it should have been 9.

9. (c)

1 3 7 15 [31] 63 127
×2+1 ×2+1 ×2+1 ×2+1 ×2+1 ×2+1

Hence, 27 is the wrong term and it should be 31.

10. (b)

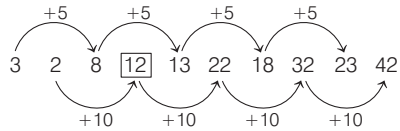

Hence, 9 is the wrong term, it should be 2 + 10 = 12.

11. (c)

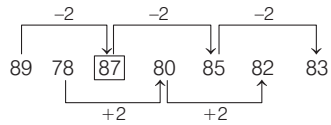

Hence, 86 is the wrong term, it should be 89 – 2 = 87.

12. (b)

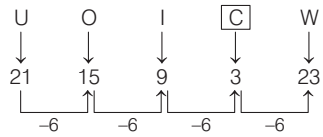

13. (c)

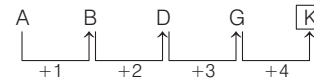

14. (d)

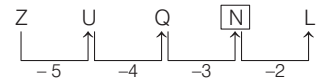

15. (c)

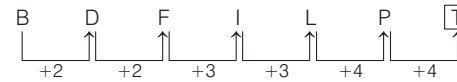

16. (a)

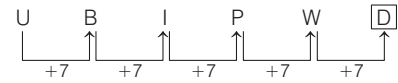

17. (c) a nd/an d/a nd/a n d/and/a ⇒ andana

18. (b) bbyt | bbyt | bbyt ⇒ btbtb

Analogy

Analogy means similarity or correspondence, i.e. having similar features.

In questions based on Analogy, a particular relationship between words/letters/numbers is given and another similar relationship has to be identified from the alternatives provided.

Example 1. Pitch is related to Cricket, in the same way as Arena is related to ..... .

(a) Tennis (b) Gymnastic
(c) Badminton (d) Wrestling

Sol. (*d*) As, Cricket is played on Pitch, similarly, Wrestling is played in Arena.

Example 2. In this question, find out the relationship between the first two words and choose the word from the given alternatives which have the same relationship with the third word, as between the first two.

Reading : Knowledge : : Work : ?

(a) Experience (b) Engagement
(c) Employment (d) Experiment

Sol. (*a*) By Reading we get the Knowledge, similarly by Work we get Experience.

Example 3. Complete the second pair in the same way as first pair.

14 : 9 : : 26 : ?

(a) 12 (b) 13 (c) 15 (d) 31

Sol. (c) As, in first pair,

$$(14 \div 2) + 2 = 7 + 2 = 9$$

Similarly, in second pair,

$$(26 \div 2) + 2 = 13 + 2 = 15$$

Example 4. Complete the second pair in the same way as first pair.

EGIK : LJHF : : SUWY : ?

(a) ZXVT (b) TVXZ (b) LNPR (d) MOQS

Sol. (*a*) Here, in first pair the letters are written in reverse order after moving one step forward according to English alphabetical order.

As,

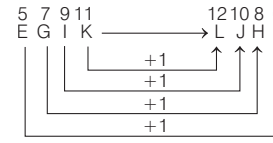

Similarly,

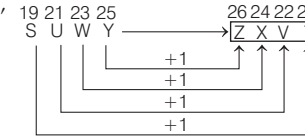

Objective Questions

1. Hare is related to Burrow, in the same way Owl is related to …… .
(a) Hole (b) Hive (c) Nest (d) Barn

2. College is related to Student, in the same way as Hospital is related to …… .
(a) Doctor (b) Nurse
(b) Medicine (d) Patient

3. Smell is to Flower, in the same way as Taste is to …… .
(a) Tongue (b) Water (c) Sweet (d) Food

Directions (Q. Nos. 4-12) *In each of the following questions, select the related word/words pair/number/letters group from the given alternatives.*

4. Son : Nephew : : Daughter : ?
(a) Niece (b) Sister-in-law
(c) Sister (d) Mother

5. Ring : Ear : : ? : Wrist
(a) Pendant (b) Chain
(c) Bangle (d) Ribbon

6. Fragile : Crack
(a) Cemetery : Death (b) Pliable : Bend
(c) Hydro : Water (d) Irreducible : Reduce

7. Border : Country
(a) Pen : Cap (b) Book : Cover
(c) Handle : Space (d) Frame : Picture

8. 7 : 28 : : 2 : ?
(a) 8 (b) 12
(c) 16 (d) 24

9. 5 : 30 : : 7 : ?
(a) 54 (b) 50 (c) 49 (d) 56

10. EFG : IJK : : MNO : ?
(a) PQR (b) OPQ
(c) QRS (d) NOP

11. RAT : TAR : : PIT : ?
(a) BIT (b) CAT
(c) TIP (d) TOP

12. GREAT : 25 : : NUMBER : ?
(a) 36 (b) 38 (c) 27 (d) 24

Answers

1 *(d)*	2 *(d)*	3 *(d)*	4 *(a)*	5 *(c)*	6 *(b)*	7 *(d)*	8 *(a)*	9 *(d)*	10 *(c)*
11 *(c)*	12 *(a)*								

Hints & Solutions

1. (d) Burrow is the dwelling place of Hare. Similarly, Barn is the dwelling place of Owl.

2. (d) In the College, education is given to Students, in the same way, treatment is given to Patient in Hospital.

3. (d) Smell comes from Flower, in the same way, Taste comes from Food.

4. (a) As, Son is related to Nephew. Similarly, Daughter is related to Niece.

5. (c) As, Ring or Earring is worn in the Ear. Similarly, Bangle is put on Wrist.

6. (b) A Fragile things crack easily, in the same way, Pliable articles bend easily.

7. (d) Border makes the boundary of the Country, in the same way, Frame makes the boundary of the Picture.

8. (a) As, 7 and $7 \times 4 = 28$

Similarly, 2 and $2 \times 4 = 8$

$\therefore ? = \boxed{8}$

9. (d) As, $5 \times 5 + 5 = 25 + 5 = 30$

Similarly, $7 \times 7 + 7 = 49 + 7 = \boxed{56}$

10. (c)

As,
$E \xrightarrow{+4} I$
$F \xrightarrow{+4} J$
$G \xrightarrow{+4} K$

Similarly,
$M \xrightarrow{+4} \boxed{Q}$
$N \xrightarrow{+4} \boxed{R}$
$O \xrightarrow{+4} \boxed{S}$

11. (c) As,

R A T $\xrightarrow{\text{Reverse Sequence}}$ T A R

Similarly,

P I T $\xrightarrow{\text{Reverse Sequence}}$ T I P

$\therefore$? = TIP

Coding-Decoding

Coding means to hide the meaning of any message and decoding means to understand the actual meaning of that message.

In questions based on coding-decoding, a word or sentence is coded in a particular way and the candidates are asked to code other word or sentence in the same way or to decode the word or sentence.

Example 1. If EARN is written as GCTP, how NEAR can be written in that code?

(a) CTGP (b) GPTC
(c) PGCT (d) PCGT

Sol. (c) Here, each letter of the word is moved two steps forward to obtain the code

As, E $\xrightarrow{+2}$ G, A $\xrightarrow{+2}$ C, R $\xrightarrow{+2}$ T, N $\xrightarrow{+2}$ P

Similarly, N $\xrightarrow{+2}$ P, E $\xrightarrow{+2}$ G, A $\xrightarrow{+2}$ C, R $\xrightarrow{+2}$ T

Example 2. If CUP = 40, then KITE = ?

(a) 10 (b) 20
(c) 30 (d) 45

Sol. (d) Using forward letter positions

3 21 16
As, C U P = 3 + 21 + 16 = 40
11 9 20 5
Similarly, K I T E = 11 + 9 + 20 + 5 = 45

Example 3. In a certain coded language, STRING is written as '% = * – $ ÷ ' and PRAISE as '? * @ – % ×'. How will the word SPRING is coded?

(a) % ? – * $ ÷ (b) ? % – * ÷ $
(c) % ? * – $ ÷ (d) % % * – ÷ $

Sol. (c) Given codes,

S T R I N G
% = * – $ ÷

and

P R A I S E
? * @ – % ×

Therefore,

S P R I N G
% ? * – $ ÷

Example 4. If 'water' is 'called' 'food', 'food' is called 'tree', 'tree' is called 'sky', 'sky' is called 'well' and 'well' is called 'pond', then which of the following would yield (produce) fruits?

(a) Sky (b) Food (c) Well (d) Tree

Sol. (a) As, we all know that, tree yields fruits and according to the code tree is called sky. So, sky yield fruits.

Example 5. In a certain coded language, 'food is good' is written as 'ho na ta', 'eat food regularly' is written as 'sa ta la', 'keep good health' is written as 'da na ja'. How is 'eat' written in that code?

(a) sa or la
(b) sa
(c) la
(d) ja

Sol. (a) According to the question,

food is good ⟶ ho na ta ...(i)

eat food regularly ⟶ sa ta la ...(ii)

keep good health ⟶ da na ja ...(iii)

From Eqs. (i) and (iii), good → na
From Eqs. (i) and (ii), food → ta
From Eq. (i) is → ho
So, the code for 'eat' must be either 'sa' or 'la'.

Objective Questions

1. If DELHI can be coded as CCIDD, how would you code BOMBAY?
(a) AJMTVT (b) AMJXVS
(c) MJXVSU (d) WXYZAX

2. If TRUTH is coded as SUQSTVSUGI, then the code of FALSE will be
(a) EGZBKMRDE (b) EGZKMRTDF
(c) EGZBKMRTDF (d) FGZBKNRTDF

3. If BOMBAY is written as MYMYMY, how will TAMILNADU be written in that code?
(a) TIATIATIA (b) MNUMNUMNU
(c) IATIATIAT (d) ALDALDALA

4. If MADRAS can be written as ARSMDA, how can ARKONAM be written in the code?
(a) ROAAKNM (b) ROAKANM
(c) ROAKNNM (d) ROAKNAM

5. If HEALTH is written as GSKZDG, then how will NORTH be written in that code?
(a) OPSUI (b) GSQNM
(c) FRPML (d) IUSPO

6. In a certain code BEAN in written as ABNE and SALE is written as LSEA. How in NEWS written in that code?
(a) SNEW (b) SNWE (c) WNES (d) WNSE

7. If the word EARTH be written as QPMZS in coded form, how can HEART be written following the same coding?
(a) SQPZM (b) SQMPZ
(c) SPQZM (d) SQPMZ

8. In a certain code, FIRE is written as QHOE and MOVE as ZMWE. Following same rule of coding, what should be the code for the word OVER?
(a) MWED (b) MWEO (c) MWOE (d) MWZO

9. If BASKET is written as TEKSAB, how can PILLOW be written in that code?
(a) LOWPIL (b) WOLLIP
(c) LOWLIP (d) WOLPIL

10. In a certain code, TOPPER is written as POTREP. In that code, which word will be written as RUBREG?
(a) BURGER (b) BLURBE
(c) BURGET (d) BEURGR

11. If LAME is written as ODPH, how can MALE be written in that code?
(a) PDOH (b) HOPD (c) DOPH (d) OPDH

12. If TALENT is written as LATENT, how EXOTIC can be written in the codes?
(a) OXOTIC (b) TEXTIC
(c) OXETIC (d) EXOTIC

13. In a certain code, the word DEAL is coded as $4-5-1-12$. Following the same rule of coding, what should be the code for the word LADY?
(a) $12-4-1-25$ (b) $12-1-4-25$
(c) $10-1-4-23$ (d) $12-1-4-22$

14. If A = 2, M = 26 , Z = 52, then BET is equal to
(a) 44 (b) 54
(c) 64 (d) 72

15. If A = 26, SUN = 27, then CAT is equal to
(a) 24 (b) 27
(c) 57 (d) 58

16. In a certain code, 'BASKET' is written as '5$3%#1' and 'TRIED' is written as '14H#2'. How is 'SKIRT' written in that code?
(a) 3%H41 (b) 3H%41
(c) 3%#41 (d) 3#4%1

17. If 'oranges' are 'apples', 'bananas' are 'apricots', 'apples' are 'chillies', 'apricots' are 'oranges' and 'chillies' are 'bananas', then which of the following are green in colour?

(a) Apricots (b) Apples (c) Chillies (d) Bananas

18. If 'blue' is called 'black', 'black' is called 'green', 'green' is called 'white', 'white' is called 'red', 'red' is called 'yellow' and 'yellow' is called 'gray', then what is the colour of milk?

(a) White (b) Blue
(c) Red (d) Yellow

19. In a certain code language, 'go for morning walk' is written as '$ * ? #', 'good for health' is written as '£ ? @' and 'good to walk fast' is written as '+ @ ↑ #', then what is the code for 'health' in that code language?

(a) + (b) # (c) £ (d) ?

20. In a certain code, '975' means 'throw away garbage', '528' means 'give away smoking' and '213' means 'smoking is harmful'. Which digit in that code means 'smoking'?

(a) 5 (b) 8 (c) 2 (d) 3

Answers

1 *(b)*	2 *(c)*	3 *(b)*	4 *(a)*	5 *(b)*	6 *(d)*	7 *(d)*	8 *(b)*	9 *(b)*	10 *(a)*
11 *(a)*	12 *(c)*	13 *(b)*	14 *(b)*	15 *(c)*	16 *(a)*	17 *(d)*	18 *(c)*	19 *(c)*	20 *(c)*

Hints & Solutions

1. (b) As,

D E L H I
−1 −2 −3 −4 −5
C C I D D

Similarly,

B O M B A Y
−1 −2 −3 −4 −5 −6
A M J X V S

2. (c) Each letter in the word is replaced by a set of two letters, one preceding it and the other following it in the code.

Thus, T is replaced by SU, R is replaced by QS and so, on.

∴ FALSE = EGZBKMRTDF

3. (b) The letters at the third and sixth places are repeated thrice to code BOMBAY as MYMYMY. Similarly, the letters at the third, sixth and ninth placed are repeated thrice to code TAMILNADU as MNUMNUMNU.

4. (a) As,

1 2 3 4 5 6
M A D R A S

A R S — even position letters
M D A — odd position letters

⇒ ARSMDA

Similarly,

1 2 3 4 5 6 7
A R K O N A M

R O A — even position letters
A K N M — odd position letters

5. (b)

H E A L T H ⟶ G S K Z D G
−1 −1 −1 −1 −1 −1

Similarly,

N O R T H ⟶ G S Q N M
−1 −1 −1 −1 −1

6. (d) That pattern is as follows,

1 2 3 4 3 1 4 2
B E A N ⟶ A B N E

Similarly,

1 2 3 4 3 1 4 2
S A L E ⟶ L S E A

Therefore,

1 2 3 4 3 1 4 2
N E W S ⟶ W N S E

7. (d) According to the question,

Letters	E	A	R	T	H
Code	Q	P	M	Z	S

Therefore,

H	E	A	R	T
S	Q	P	M	Z

8. (b) According to the question,

Letters	F	I	R	E	M	O	V	E
Code	Q	H	O	E	Z	M	W	E

Therefore,

O	V	E	R
M	W	E	O

9. (b) Letters are written in reverse order.

∴ B A S K E T → T E K S A B

Similarly,

P I L L O W → W O L L I P

10. (a) First half letters and second half letters are coded in reverse order.

∴ T O P P E R → P O T R E P

Similarly, R U B R E G → B U R G E R

11. (a) As,

L $\xrightarrow{+3}$ O

A $\xrightarrow{+3}$ D

M $\xrightarrow{+3}$ P

E $\xrightarrow{+3}$ H

Similarly,

M $\xrightarrow{+3}$ P

A $\xrightarrow{+3}$ D

L $\xrightarrow{+3}$ O

E $\xrightarrow{+3}$ H

12. (c) As, TAL ENT $\xrightarrow[\text{sequence}]{\text{Reverse}}$ LAT ENT

Similarly, EXO TIC $\xrightarrow[\text{sequence}]{\text{Reverse}}$ OXE TIC

13. (b) Clearly, each letter is coded by the numeral denoting its position in the English alphabet.

Thus, A is coded as 1, B as 2, C as 3, D as 4, … , L as 12, M as 13, …, Y as 25, Z as 26. So, the code for LADY is 12 – 1 – 4 – 25

14. (b) Clearly, each letter is assigned a numerical value which is twice the numeral denoting its position in the English alphabet.

B, E and T are 2nd, 5th and 20th letters respectively.

So, BET = B + E + T =

$(2 \times 2) + (5 \times 2) + (20 \times 2) = 54$

15. (c) Clearly, each letter is represented by the numeral denoting its position from the end of the English alphabet i.e. Z = 1, Y = 2, … , M = 14, … , B = 25, A = 26

Then, SUN = S + U + N = 8 + 6 + 13 = 27

So, CAT = C + A + T = 24 + 26 + 7 = 57

16. (a) As,

B	A	S	K	E	T
5	$	3	%	#	1

and

T	R	I	E	D
1	4	*	#	2

Similarly,

S	K	I	R	T
3	%	*	4	1

17. (d) 'Green' in colour ⇒ 'Chillies'

But, according to the question,

Chillies are bananas

Therefore, 'Green' in colour ⇒ 'Bananas'

18. (c) The colour of Milk ⇒ 'White'.

But, according to the question,

'White' ⇒ 'Red'

Therefore, the colour of Milk ⇒ Red

19. (c) According to the given information,

go for morning walk ⇒ $*?# …(i)

good for health ⇒ £ ? @ …(ii)

good to walk fast ⇒ + @↑ # …(iii)

From Eqs. (i) and (ii), we get

'for' ⇒ '?'

From Eqs. (ii) and (iii), we get

'good' ⇒ '@'

By elimination in Eq. (ii), we get

'health' ⇒ '£'

20. (c) According to the given information,

9 7 5 → throw away garbage …(i)

5 2 8 → give away smoking …(ii)

2 1 3 → smoking is harmful …(iii)

From Eqs. (ii) and (iii),

smoking → 2

Word, Number & Alphabet Test

As the name says, this test is related to the English alphabets and numbers. Questions asked in this test are based on the alphabetical order of letters, formation of words either meaningful or meaningless various arrangements of letters and numbers etc.

Example 1. Find the 11th letter to the left of 20th letter from left in the English alphabet.

(a) D (b) J
(c) K (d) I

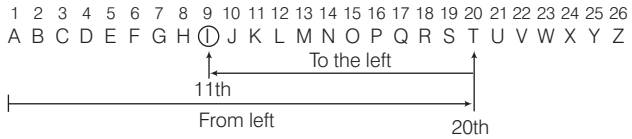

(*d*) Here,

Hence, 11th letter to the left of 20th letter from left is I.

Alternate Method

In English alphabet, 11th letter to the left of 20th letter from left = (20 – 11)th letter from left = 9th letter from left = I

Example 2. If the letters in the word FATHER are written in alphabetical order, then how many letters will not change their position?

(a) None (b) One
(c) Two (d) Three

(*b*)

Word	F	A	T	H	E	R
In alphabetical order	A	E	F	H	R	T

There is only one such alphabet.

Example 3. Choose one word out of the given alternatives, which cannot be formed from the letters of the word 'CONSULTATION'.

(a) CONSTANT (b) NATION
(c) SALUTE (d) STATION

(*c*) Carefully looking at the words, we find that the word 'CONSULTATION' does not contain the letter 'E'.
So, the word 'SALUTE' cannot be formed.

Example 4. How many even numbers are there in the following series of numbers, each of which is preceded by an odd number, but not followed by an even number?

5 3 4 8 9 7 1 6 5 3 2 9 8 7 3 5

(a) 0 (b) 1 (c) 2 (d) 3

(*d*) 5 3 4 8 9 7 1 [6] 5 3 [2] 9 [8] 7 3 5

There are three such even numbers 6, 2 and 8 each of which is preceded by an odd number and not followed by an even number.

Objective Questions

1. Find the 8th letter to the left of 20th letter from left in the English alphabet.
(a) D (b) J (c) K (d) L

2. If 1st half of the English alphabet is written in backward order, then what will be the 7th letter to the left of the 10th letter from your right?
(a) C (b) E (c) D (d) J

3. How many letters are there between 8th letter from left and 7th letter from right in the English alphabet?
(a) 7 (b) 11 (c) 8 (d) 9

4. How many such pairs of letters are there in the word 'CLEARING' each of which has as many letter between them in the word as also in English alphabet?
(a) One (b) Two (c) Three (d) Four

5. If the letters in the word 'UNDERTAKING' are rearranged in the alphabetical order, which one will be in the middle in order after the rearrangement?
(a) G (b) I
(c) K (d) N

6. If first and second letters in the word 'COMMUNICATIONS' were interchanged, also the third and the fourth letters, the fifth and sixth letters, and so on. Which letter would be the tenth letter counting from your right?
(a) U (b) A
(c) T (d) N

7. If every alternate letter in the word 'SOLITARY' starting from the 1st letter is replaced by the previous letter and each of the remaining letters is replaced by the next letter in the English alphabet, which of the following will be the 3rd letter from the right end after the substitution?

(a) B (b) S (c) Z (d) K

8. Select the word from the given alternatives which cannot be formed using the letters of the given word.

KNOWLEDGE

(a) WEDGE (b) GODOWN
(c) KLEEN (d) GOLDEN

9. Select the word from the given alternatives which cannot be formed using the letters of the given word.

Milestone

(a) Lemon (b) Some (c) Mist (d) Million

10. Select the word which can be formed using the letters of the given word.

PRAGMATIC

(a) Guitar (b) Game
(c) Magic (d) Race

11. Select the word which can be formed using the letters of the given word.

EXAMINATION

(a) National
(b) Animal
(c) Animation
(d) Examiner

12. How many '8' are followed by even number and preceded by an odd number?

184381483287848568784186

(a) 3 (b) 4
(c) 9 (d) 5

Answers

1 *(d)*	2 *(c)*	3 *(b)*	4 *(b)*	5 *(c)*	6 *(d)*	7 *(a)*	8 *(b)*	9 *(d)*	10 *(c)*
11 *(c)*	12 *(b)*								

Hints & Solutions

1.

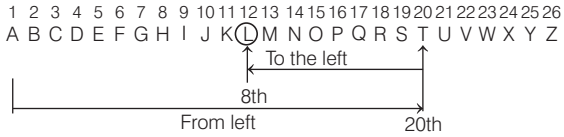

(d) Let us see

Hence, 8th letter to the left of 20th letter from left is L.

Alternate Method

In English alphabet 8th letter to the left of 20th letter of your left = (20 – 8) th letter from left = 12 th letter from left = L

2.

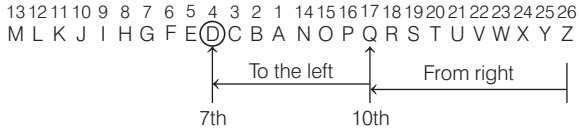

(c) Let us see

∴ The 7th letter to the left of 10th letter from our right is D.

3.

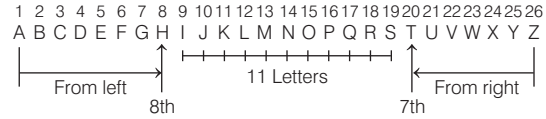

(b) Let us see

∴ There are 11 letters between 8th letter from left and 7th letter from right.

4. (b) C L E A R I N G

Two such pairs are there.

5. (c) UNDERTAKING

Rearranged A D E G I K N N R T U

Clearly, K lies in the middle.

6.

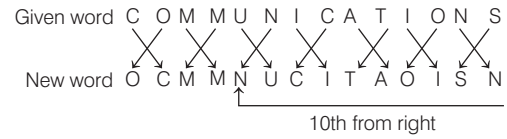

(d) According to the question,

Hence, required letter is N.

7. (a) After making the change as given in the question, we get the following arrangement

S	O	L	I	T	A	R	Y
−1	+1	−1	+1	−1	+1	−1	+1
R	P	K	J	S	B	Q	Z

Hence, the 3rd letter from the right end is 'B'.

8. (b) The word 'Godown' cannot be formed from the letters of the given word as there is only one 'o' in the given word.

9. (d) The word 'Million' cannot be formed from the letters of the given word as there is only one 'i' as well as only one 'l' in the given word.

10. (c) From the letters of the given word, the word 'magic' can be formed.

11. (c) The word 'animation' can be formed by using the letters of the given word.

12. (b) 1 [8] 4381 483287 [8] 485687 [8] 41 [8] 6

There are four such 8's which are followed by even number and preceded by an odd number.

Blood Relations

Blood relation means any relation between two or more persons which is acquired by them by the virtue of their birth. It would be easy to solve these questions through generation flow chart, generation chart between two or more persons clears a picture of the relation that they have.

In order to solve these questions one should have adequate knowledge of 'blood relations'. Different types of relations are given below

1. Relations from Paternal Side

- Father's father → Grandfather
- Father's mother → Grandmother
- Father's brother → Uncle
- Father's sister → Aunt
- Children of uncle or aunt → Cousin
- Wife of uncle → Aunt
- Husband of aunt → Uncle

2. Relations from Maternal Side

- Mother's father → Maternal grandfather
- Mother's mother → Maternal grandmother
- Mother's brother → Maternal uncle
- Mother's sister → Aunt
- Children of maternal uncle or aunt → Cousin
- Wife of maternal uncle → Maternal aunt
- Husband of maternal aunt → Maternal uncle

Example 1. Pointing to a man Deepak said, "His only brother is the father of my daughter's father". How is the man related to Deepak?

(a) Grandfather (b) Father
(c) Uncle (d) Brother-in-law

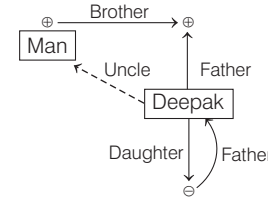

Sol. (c) According to the question,

Deepak's daughter's father will be deepak himself. So, the brother of the Man is the father of Deepak. Hence, we can say that the man is the uncle of Deepak.

Example 2. If A × B means A is the brother of B and A + B means that A is the father of B, then which one means that 'M is the nephew of N'?

(a) N + M × K (b) N × K + M
(c) M × K + N (d) None of these

Sol. (d)

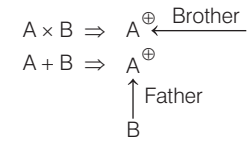

From option (a) N + M × K

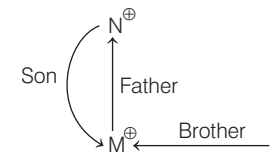

Here, M is the, son of N.

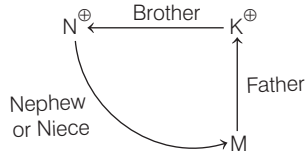

From option (b), N × K + M

Here, the gender of M is not clear, so N is nephew or niece of M.

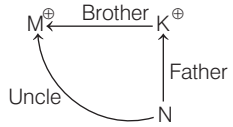

From option (c), M × K + N

Here, M is the uncle of N.

Thus, none of the above is correct option.

Objective Questions

1. Vijay says "Ananda's mother is the only daughter of my mother." How is Ananda related to Vijay?
(a) Brother (b) Father
(c) Nephew (d) Grandfather

2. Showing the lady in the park, Vineet said, "She is the daughter of my grandfather's only son". How is Vineet related to that lady?
(a) Brother (b) Cousin
(c) Father (d) Uncle

3. Pointing to a photograph, Suraj said, "His daughter Shobha is granddaughter of my mother". How is Shobha related to Suraj?
(a) Aunt
(b) Sister
(c) Daughter
(d) Cannot be determined

4. Pointing to Satish, Ashok said, "He is the son of my sister's only brother". How is Satish related to Ashok?
(a) Son (b) Grandson
(c) Nephew (d) None of these

5. Deepak is brother of Ravi. Rekha is sister of Atul. Ravi is son of Rekha. How is Deepak related to Rekha?
(a) Son (b) Brother
(c) Nephew (d) Father

6. A is B's sister. C is B's mother. D is C's father. E is D's mother. Then, how is A related to D?
(a) Grandmother
(b) Grandfather
(c) Daughter
(d) Granddaughter

Directions (Q. Nos. 7 and 8) *Study the following information carefully to answer these questions.*

(i) 'P ★ Q' means 'P is father of Q'.
(ii) 'P # Q' means 'P is sister of Q'.
(iii) 'P + Q' means 'P is brother of Q'.
(iv) 'P – Q' means 'P is mother of Q'.
(v) 'P/Q' means 'P is son of Q'.
(vi) 'P = Q' means 'P is daughter of Q'.

7. Z ★ X – Y is given, then which of the following is true?
(a) Z is maternal uncle of Y
(b) Z is maternal grandfather of Y
(c) X is nephew of Z
(d) Z is grandmother of Y

8. Which of the following means 'Z has two children'?
(a) Z + Y + X (b) Z ★ Y # X
(c) Z # Y – X (d) Z + X/Y

Answers

1 *(c)*	2 *(a)*	3 *(d)*	4 *(a)*	5 *(a)*	6 *(d)*	7 *(b)*	8 *(b)*

Direction Sense Test

Direction is the measurement of position of one object with respect to another object.

In this chapter, we deal with questions in which a successive follow-up of directions is formulated and the candidate is required to ascertain the final direction or the distance between two points.

Main Directions and Cardinal Directions

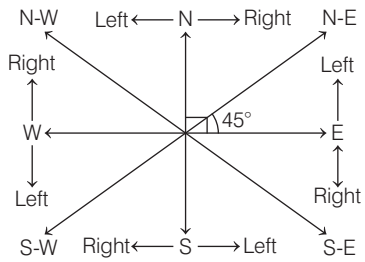

There are four main directions i.e. North (N), South (S), East (E) and West (W) and four cardinal directions (directions between two adjacent main directions) i.e. North-East (N-E), South-East (S-E), South-West (S-W) and North-West (N-W).

Example 1. Ritu is going Northwards. She turns right, moves some distance and again turns to her right. After moving some distance she turns to her left. In which direction now is she going?

(a) East (b) West (c) South (d) North

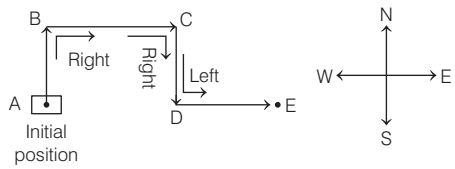

Sol. (*a*) According to the question, the direction diagram can be drawn as,

Clearly, Ritu is going towards East.

Example 2. A man walks 30 m in South direction and then turned towards his right and walks 20 m. Again, he turned towards his right and walks 30 m. How far is he from his starting point?

(a) 30 m (b) 20 m (c) 50 m (d) 10 m

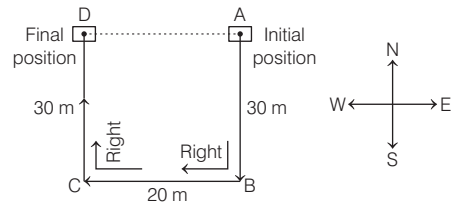

Sol. (*b*) According to the question, the direction diagram can be drawn as

$\therefore$ Required distance, AD = BC [as, AB = CD = 30 m]

$\therefore$ AD = 20 m

Example 3. Point M is 5 m to the West of point D. Point F is 3 m to the South of point D and point J is 4 m to the East of point F. How far and in which direction is point J with respect to point D?

(a) 5 m, South-East (b) 7 m, North-West

(c) 1 m, East (d) 5 m, South

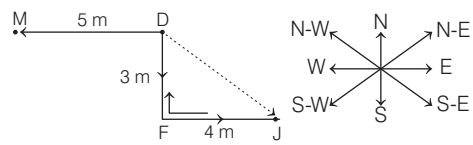

Sol. (a) The direction diagram can be drawn as,

Distance between D and J can be calculated using Pythagoras theorem,

$$DJ = \sqrt{(DF)^2 + (FJ)^2}$$

$$= \sqrt{3^2 + 4^2} = \sqrt{9 + 16} = \sqrt{25} = 5\text{m}$$

Also, J is to the South-East of D.

$\therefore$ J is 5m to the South-East of point D.

Objective Questions

1. A boy goes in South direction, then he turns towards left and travels for some distance. After that he turns right and moves certain distance. At last he turns left and travel again for some distance. Now, in which direction is he moving?
(a) South (b) West
(c) East (d) North

2. I was facing East from where I turned to my left and walked 12 ft, then I turned towards right and walked 6 ft, After that I walked 6 ft in South direction and at last I walked 6 ft in the West. Then, in which direction am I standing from the original point?
(a) West (b) East (c) South (d) North

3. Ram is to the South of Aishwarya and to the West of Rani. If Priyanka is to the South of Ram, then in which direction is Priyanka with respect to Rani?
(a) South (b) North-East
(c) South-West (d) North

4. There are four roads. I have come from the South and want to go the temple. The road to the right leads me towards the coffee house while straight road leads to the college. In which direction is the temple?
(a) North (b) East (c) South (d) West

5. I am facing North. I turn 135° in clockwise direction, then 180° in anti-clockwise direction. What direction am I facing now?
(a) North-East (b) West
(c) South-East (d) North-West

6. Rama is facing East. He turns 90° in clockwise direction, and then 135° in anti-clockwise direction and then again 90° in clockwise direction. Which direction is she facing now?
(a) South-East (b) South
(c) North-East (d) South-West

7. A person walks away from his house at 8:00 am and observes his shadow to his right. Then, he turns towards his left and then again towards his right. Which direction is he facing now?
(a) West (b) South
(c) North (d) East

8. One day, during Sunset, two friends Sudhir and Amit were talking, facing each other. If Amit's shadow was on his right, then in which direction is Aman facing, if Aman faces the direction opposite of what Sudhir is facing?
(a) North (b) West (c) East (d) South

9. The time in a clock is quarter past twelve. If the hour hand points to the East, then towards which direction the minute hand is pointing?
(a) South-West (b) South
(c) West (d) North

10. A house faces North. A man coming out of his house walked straight for 10 m, turned left and walked 25 m. He then turned right and walked 5 m and again turned right and walked 25 m. How far is he from his house?
(a) 15 m (b) 55 m (c) 60 m (d) 65 m

11. A cyclist goes 30 km to North and then turning East he goes 40 km. Again, he turns to his right and goes 20 km. After this, he turns to his right and goes 40 km. How far is he from his starting point?
(a) 6 km (b) 10 km
(c) 25 km (d) 40 km

12. A boat moves from port towards East. After sailing for 9 miles, she turns towards right and covers another 12 miles. If she wants to go back to the port, what is the shortest distance now from her position?
(a) 21 miles (b) 20 miles
(c) 18 miles (d) 15 miles

13. Rohit walked 25 m towards South. Then he turned to his left and walked 20 m. He then turned to his left and walked 25 m. He again turned to his right and walked 15 m. At what distance is he from his starting point and in which direction?
(a) 35 m, East
(b) 35 m, North
(c) 40 m, East
(d) 60 m, East

14. Starting from a point P, Rohan walked 20 m towards South. He turned left and walked 30 m. He then turned left and wallked 20 m. He again turned left and walked 40m and reached point Q. How far and in which direction is the point Q from the point P?

(a) 20 m, West (b) 10 m, East
(c) 10 m, West (d) 10 m, North

15. Mohan left for his office in his car. He drove 15 km towards North and then 10 km towards West. He then turned to the South and covered 5 km. Further he turned to the East and moved 8 km. Finally, he turned right and drove 10 km. How far and in which direction is he from his starting point?

(a) 2 km, West (b) 5 km, East
(c) 3 km, North (d) 6 km, South

Answers

1 *(c)*	2 *(d)*	3 *(c)*	4 *(d)*	5 *(d)*	6 *(a)*	7 *(b)*	8 *(a)*	9 *(b)*	10 *(a)*
11 *(b)*	12 *(d)*	13 *(a)*	14 *(c)*	15 *(a)*					

Hints & Solutions

1.

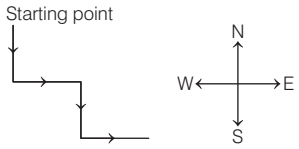

(c) The direction diagram is as follows,

Clearly, he is moving towards East direction.

2.

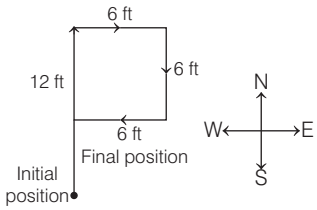

(d) The direction diagram is as follows,

Clearly, the person is towards North from his initial position.

3.

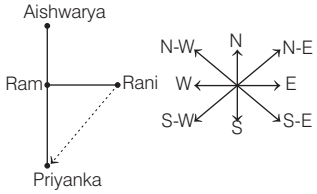

(c) According to the question,

Clearly, Priyanka is towards South-West of Rani.

4.

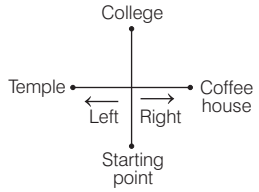

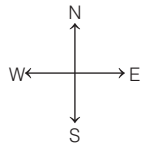

(d) According to the question,

Clearly, temple is towards West.

5.

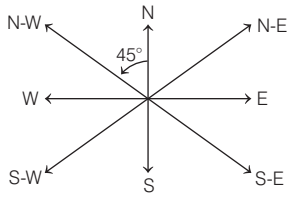

(d) Difference in degrees

$= 180° - 135°$

$= 45°$

anti-clockwise.

Hence, now I am facing in North-West direction.

6.

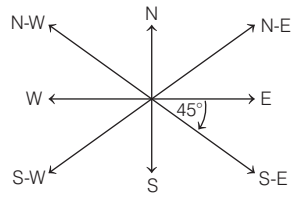

(a) Clockwise turn $= 90^o + 90^o$

$= 180^o$

Anti-clockwise turn

$= 135^o$

Difference $= 180^o - 135^o$

$= 45^o$ clockwise

Hence, now Rama is facing in South-East direction.

7.

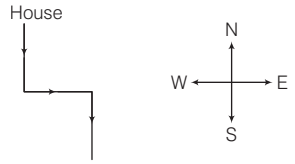

(b) According to the question, the shadow is towards his right at 8:00 am that means the person is walking towards South direction.

Clearly, he is facing South direction.

8. (a) According to the question, at Sunset Amit's shadow is towards his right that means he is facing North.

Now, Sudhir is standing in front of him that means Sudhir is facing South. Now, Aman faces the direction opposite of Sudhir.

∴ Aman is facing North direction.

9. (b) Time quarter past twelve means that the time is 12 : 15.

Original position

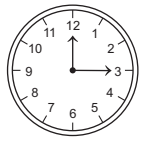

After shifting

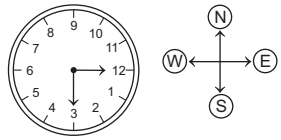

Hence, when hour hand is pointing towards East, then the minute hand is pointing towards South.

10.

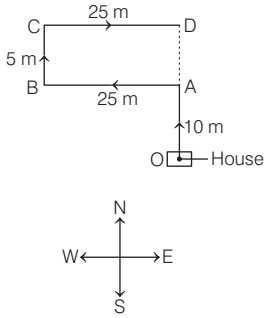

(a) According to the question,

∴ Required distance = OD

= OA + AD

= OA + BC

= 10 + 5

= 15 m

11.

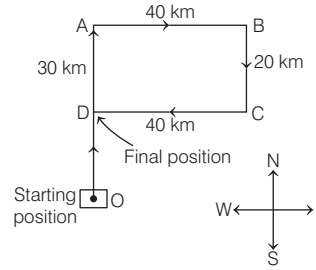

(b) According to the question,

∴ Required distance

= OD = OA – AD = OA – BC

= 30 – 20 = 10 km

12.

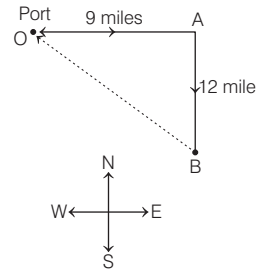

(d) According to the question,

∴ Required distance = OB

$= \sqrt{OA^2 + AB^2}$

[using Pythagoras theorem]

$= \sqrt{9^2 + 12^2} = \sqrt{225} = 15$ miles

13.

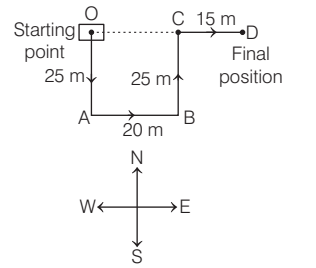

(a) According to the question,

∴ Required distance

= OD = OC + CD

= AB + CD

= 20 + 15 = 35 m

Also, point D is to the East of point O.

∴ He is 35 m towards East from his starting point.

14.

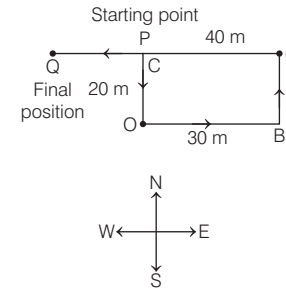

(c) According to the question,

We can see that point 'Q' is to the West of point 'P'.

Now,

Required distance,

PQ = QC – PC

= QC – OB

= 40 – 30

= 10 m

∴ Q is 10 m to the West of P.

15.

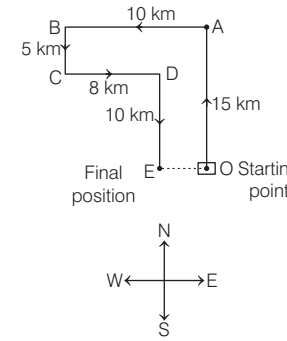

(a) According to the question,

Point E is to the West of point O.

Now, required distance

= EO = AB – CD

= 10 – 8 = 2 km

Hence, he is 2 km towards West from his starting point.

Indian Army

Agniveer General Duty

Practice Set 1

1. Which metal was not known to Indus valley people?
(a) Gold (b) Silver
(c) Bronze (d) Iron

2. Which of the sites of Indus valley civilisation is found near Sutlej river?
(a) Ropar (b) Lothal
(c) Rakhigarhi (d) Banawali

3. 'Gayatri Mantra' is contained in which among the following Vedas?
(a) Rig Veda (b) Atharva Veda
(c) Sam Veda (d) Yajur Veda

4. On which date Vernal Equinox is observed?
(a) 21st March (b) 21st June
(c) 23rd September (d) 22nd December

5. Longest day on Northern hemisphere is observed on
(a) 22nd June (b) 21st June
(c) 24th June (d) 25th June

6. Under which articles of the Constitution are the cultural and educational rights granted?
(a) Article 29 and 30 (b) Article 25 and 26
(c) Article 31 and 32 (d) Article 23 and 24

7. Who was the first person to receive Jnanpith Award?
(a) G. Shankar Kurup (b) Rabindranath Tagore
(c) Munsi Premchand (d) Ashapoorna Devi

8. The first Indian to get Nobel prize
(a) Dr. C.V. Raman (b) Rabindranath Tagore
(c) Amartya Sen (d) Mahatma Gandhi

9. Which is the deepest ocean in the world?
(a) Indian ocean (b) Atlantic ocean
(c) Pacific ocean (d) Arabian sea

10. On which date, National Science Day is celebrated?
(a) 30th January (b) 28th February
(c) 31st May (d) 5th June

11. Largest river of Africa is
(a) Amazon (b) Nile (c) Volga (d) Eyre

12. Currency of Saudi Arabia is
(a) Dinar (b) Lira
(c) Riyal (d) None of these

13. Land of Rising Sun is
(a) Japan (b) China
(c) India (d) Sri Lanka

14. 'Libero' term is used in
(a) Basket ball (b) Rifle Shooting
(c) Baseball (d) Volleyball

15. Bharat Ratna Award was first awarded in
(a) 1920 (b) 1940 (c) 1950 (d) 1954

16. Matter can change from one physical state to another on
(a) heating (b) colouring
(c) swapping (d) crushing

17. Nucleons are
(a) particles found in atom
(b) particles found orbiting around nucleus
(c) nuclei when present outside atoms
(d) particles found in nucleus

18. Vertical rows in periodic table are called
(a) period (b) orbital
(c) orbit (d) group

19. Which of the following represent a chemical change?
(a) Magnetisation of iron (b) Burning of fuel
(c) Rusting of iron (d) Both (b) and (c)

20. The pH of fresh milk is 6, when it turns sour, the pH
(a) becomes <6 (b) remains the same, i.e. 6
(c) becomes >6 (d) becomes neutral, i.e. 7

21. Newton is the unit of
(a) force (b) energy
(c) distance (d) displacement

22. The branch of Physics which deals with the study of motion of an object is called
(a) mechanics (b) electronics
(c) thermodynamics (d) None of these

23. Which of the following is correct?
(a) Work = Force × Displacement
(b) Work = Force / Displacement
(c) Work = Displacement / Force
(d) None of the above

24. The gravitational force for two objects having masses m_1, m_2 respectively and distance r is
(a) $F = \frac{G\, m_1 m_2}{r^2}$ (b) $F = \frac{G\, m_1^2 m_2^2}{r}$
(c) $F = \frac{G\, m_1 m_2}{r}$ (d) $F = \frac{G\, m_1^2 m^2{}_2}{r^2}$

25. Heat is a form of
(a) temperature (b) collision
(c) average velocity (d) energy

26. The branch of science that deals with the study of apes and man is
(a) Anthology (b) Anthropology
(c) Anatomy (d) Palaentology

27. The various laws of inheritance were given by
(a) Darwin (b) Mendel
(c) Lamarck (d) Morgan

28. Nature of the cell membrane is
(a) permeable (b) semi-permeable
(c) selectively permeable (d) impermeable

29. What should be given to an athlete for instant energy?
(a) Protein (b) Vitamin
(c) Carbohydrate (d) None of these

30. Xerophthalmia is caused due to the deficiency of
(a) Vitamin-B (b) Vitamin-C
(c) Biotin (d) Vitamin-A

31. What is the face value of 2 in 93207?
(a) 2 (b) 200
(c) 20 (d) 2000

32. $\sqrt{14161} = ?$
(a) 129 (b) 119
(c) 121 (d) None of these

33. Evaluate $(3)^5$.
(a) 243 (b) 81
(c) 729 (d) 27

34. What is the simplest form of $\frac{98}{238}$?
(a) $\frac{49}{119}$ (b) $\frac{7}{17}$
(c) $\frac{14}{34}$ (d) $\frac{2}{17}$

35. HCF of 221 and 437.
(a) 0 (b) 221
(c) 1 (d) Not find

36. The value of $3-(3)$ is
(a) 0 (b) 6
(c) 9 (d) None of these

37. Find the average of following numbers.
75, 64, 70, 66, 85 and 48
(a) 68 (b) 70
(c) 69 (d) 72

38. If 20% of $x = 90$, find x.
(a) 350 (b) 450
(c) 250 (d) 550

39. A person buys a book for ₹ 200 and sells it for ₹ 225. What will be his gain percent?
(a) 13% (b) 14%
(c) 18.4% (d) 12.5%

40. Find the simple interest due after 120 days for ₹ 4800 at 10%.
(a) ₹157.80 (b) ₹157
(c) ₹156.01 (d) ₹124.93

41. The ratio of 40 m and 2 km is
(a) 1 : 50 (b) 2 : 35 (c) 1 : 40 (d) 3 : 25

42. Ramesh started a business investing ₹ 30000. 6 months later, Yogesh joined by investing ₹ 15000. If they make a profit of ₹ 10000 at the end of the year, how much is the share of Ramesh?
(a) ₹ 8000 (b) ₹ 7500 (c) ₹ 6000 (d) ₹ 2000

43. Sonu can complete a work in 10 days. How much work can he do in 1 day?
(a) $\frac{1}{20}$ (b) $\frac{1}{10}$ (c) $\frac{1}{5}$ (d) $\frac{1}{40}$

44. Speed of 1 km/h is equal to
(a) 60/1000 m/s
(b) 3600/1000 m/s
(c) 1000/3600 m/s
(d) 1000/60 m/s

45. A father is nine times as old as his son and the mother is eight times as old as the son. The sum of the father's and the mother's age is 51 yr. What is the age of the son?
(a) 7 yr (b) 5 yr
(c) 4 yr (d) 3 yr

46. Find the next number in the series.
2, 15, 41, 80, ?
(a) 111 (b) 120
(c) 121 (d) 132

47. Pitch is related to Cricket, in the same way as Arena is related to …… .
(a) Tennis (b) Gymnastic
(c) Badminton (d) Wrestling

48. If EARN is written as GCTP, how NEAR can be written in that code?
(a) CTGP (b) GPTC (c) PGCT (d) PCGT

49. Find the 11th letter to the left of 20th letter from left in the English alphabet.
(a) D (b) J (c) K (d) I

50. Pointing to a man Deepak said, "His only brother is the father of my daughter's father". How is the man related to Deepak?
(a) Grandfather (b) Father
(c) Uncle (d) Brother-in-law

Answers

1 *(d)*	2 *(a)*	3 *(a)*	4 *(a)*	5 *(b)*	6 *(a)*	7 *(a)*	8 *(b)*	9 *(c)*	10 *(b)*
11 *(b)*	12 *(c)*	13 *(a)*	14 *(d)*	15 *(d)*	16 *(d)*	17 *(d)*	18 *(d)*	19 *(d)*	20 *(a)*
21 *(a)*	22 *(a)*	23 *(a)*	24 *(a)*	25 *(d)*	26 *(b)*	27 *(b)*	28 *(b)*	29 *(c)*	30 *(d)*
31 *(a)*	32 *(b)*	33 *(a)*	34 *(b)*	35 *(c)*	36 *(a)*	37 *(a)*	38 *(b)*	39 *(d)*	40 *(a)*
41 *(a)*	42 *(a)*	43 *(b)*	44 *(c)*	45 *(b)*	46 *(d)*	47 *(d)*	48 *(c)*	49 *(d)*	50 *(c)*

Indian Army

Agniveer General Duty

Practice Set 2

1. Who shifted the capital of Magadha from Rajagriha to Pataliputra?
(a) Ajatashatru (b) Dhananand
(c) Bimbisara (d) Udayin

2. Which ruler fought the Kalinga war in year 261 BC?
(a) Chandragupta Maurya (b) Ashoka
(c) Bindusara (d) Brihadratha

3. Which rock edict of king Ashoka contains information about the Kalinga war?
(a) X (b) XIII (c) IX (d) IV

4. Which planet looks reddish in the night sky?
(a) Mercury (b) Mars (c) Jupiter (d) Saturn

5. The first artificial object to reach another celestial body was
(a) Hans 1 (b) Luna 1 (c) Luna 2 (d) East 1

6. The Constitution of India borrowed the procedure of Constitutional Amendment from the Constitution of
(a) South Africa (b) France
(c) Ireland (d) Canada

7. Capital of Mizoram is
(a) Aizawl (b) Shillong
(c) Imphal (d) None of these

8. .....is the outhor of Meghdoot ?
(a) Kalidas (b) Tulsidas
(c) Kautilya (d) Vedvyas

9. 'Nasik' is located on the banks of river
(a) Krishna (b) Bhima
(c) Wainganga (d) Godavari

10. Central command of Indian Air Force is located at
(a) Allahabad (b) Shillong
(c) New Delhi (d) Patna

11. The Headquarters of central command is situated at
(a) Lucknow (b) Kolkata (c) Jaipur (d) Shimla

12. Paris is situated on the bank river of
(a) Seine (b) Thames
(c) Volga (d) None of these

13. The National Police Academy located at
(a) Dehradun (b) Hyderabad
(c) Bengaluru (d) New Delhi

14. When was the first modern Olympic Games held?
(a) 1888 (b) 1896 (c) 1996 (d) 1998

15. Who was not the first awardee of Padma Vibhushan in 1954?
(a) Nandlal Bose (b) Zakir Hussain
(c) VK Krishna Menon (d) Abul Kalam Azad

16. The ability of metals to be drawn into thin wire is known as
(a) ductility (b) malleability
(c) sonorousity (d) conductivity

17. The nature of chemical bonding in diamond is
(a) ionic (b) covalent
(c) coordinate (d) metallic

18. Olefins are
(a) alkene (b) alkyne
(c) alkane (d) None of these

19. In an automobile engine, (at high temperature) when fossil fuel is burnt, N_2 and O_2 combine to yield
(a) NO (b) NO_2
(c) HNO_3 (d) Both (a) and (b)

20. The main constituent(s) of acid rain is/are
(a) H_2SO_4 (b) HNO_3
(c) HCl (d) Both (a) and (b)

21. Which one of the following is/are type/types of wave?
(a) Mechanical wave (b) Electromagnetic wave
(c) Both (a) and (b) (d) None of these

22. The value of speed of light is
(a) 3×10^5 m/s (b) 3×10^8 m/s
(c) 3×10^3 m/s (d) 3×10^6 m/s

23. The rate of flow of electric charge is called
(a) electric current (b) potential
(c) voltage (d) resistance

24. Which of the following is not a permanent magnet?
(a) Magnetic needle (b) Bar magnet
(c) Electromagnet (d) Horse shoe magnet

25. The direction of magnetic field lines in the region outside the bar magnet is
(a) from North pole to South pole
(b) from South pole to North pole
(c) in the direction coming out from both the poles of the magnet
(d) in the direction entering both the poles of the magnet

26. To be proficient in the silk industry, one has to have knowledge of
(a) Sericulture (b) Apiculture
(c) Pisciculture (d) None of these

27. Tuberculosis was caused by a bacteria was discovered by
(a) Robert Koch (b) F Pacini
(c) Louis Pasteur (d) Edward Jenner

28. The basic unit of an organism is
(a) cell (b) nucleus
(c) tissue (d) cytoplasm

29. Which of the following is called the complete food?
(a) Cereal (b) Milk
(c) Vegetables (d) Chapati

30. The vector for malaria is
(a) male *Anopheles* (b) female *Culex*
(c) female *Aedes* (d) female *Anopheles*

31. Simplify $20 - [5 - \{6 + 2(5 - \overline{8 - 5})\}]$.
(a) 20 (b) 18
(c) 15 (d) 25

32. Find the average of first 50 natural numbers.
(a) 50 (b) 25.5
(c) 25 (d) 26

33. What is 5% of 50% of 500?
(a) 12.5 (b) 25 (c) 1.25 (d) 6.25

34. Anand buys an old scooter for ₹ 4700 and spends ₹ 800 on its repairs. If he sells the scooter for ₹ 5800, his gain per cent is
(a) $4\frac{4}{7}\%$ (b) $5\frac{5}{11}\%$
(c) 10% (d) 12%

35. Find the rate of interest at which ₹ 100 becomes ₹ 200 in 10 yr.
(a) 10% (b) 15%
(c) 8% (d) 17%

36. The simplest ratio of 125 : 100 is equal to
(a) 2 : 1 (b) 1 : 2
(c) 5 : 4 (d) 4 : 5

37. A, B and C invested ₹ 26000, ₹ 34000 and ₹ 10000 respectively in a business. At the end of the year, they earn a profit of ₹ 3500. B's share of profit is
(a) ₹ 1200 (b) ₹ 1500
(c) ₹ 1700 (d) ₹ 1900

38. P and Q can do a piece of work in 10 and 12 days, respectively. How many days will they take to complete the work together?
(a) $5\frac{5}{11}$ days (b) $5\frac{6}{11}$ days
(c) $6\frac{5}{11}$ days (d) $6\frac{6}{11}$ days

39. A cyclist covers 12 km in an hour. What is his speed in meters per minute
(a) 100 m/min (b) 220 m/min
(c) 200 m/min (d) 300 m/min

40. A father's age is three times the sum of the ages of his two children, but 20 yr hence his age will be equal to the sum of their ages. Then, the father's age is
(a) 30 yr (b) 40 yr (c) 35 yr (d) 45 yr

41. The area of an isosceles triangle, each of whose equal sides is 13 cm and base 24 cm, is
(a) 60 cm^2 (b) 55 cm^2
(c) 50 cm^2 (d) 40 cm^2

42. What is the sum of $x^4 + 7x + 3$ and $2x - 5x^2 - 2x^4$.
(a) $-x^4 - 5x^2 + 9x + 3$ (b) $3x^4 - 5x^2 + 9x + 3$
(c) $-3x^4 + 5x^2 - 9x + 3$ (d) $-3x^4 - 5x^2 + 9x - 3$

43. The supplement of 80° is
(a) 10 (b) 100° (c) 280° (d) 120°

44. 1 km is equivalent to
(a) 1000 mm (b) 100000 mm
(c) 10000 mm (d) 1000000 mm

45. If $\cot\theta = 1/\sqrt{3}$ what is the value of $\cos\theta$?
(a) 0 (b) 1 (c) 1/2 (d) $\sqrt{3}/2$

46. Which of the alternatives, complete the series _cb_ca_bacb_ca_bac_d.
(a) addddb (b) addbbb
(c) bddddb (d) bbbddd

47. Complete the second pair in the same way as first pair.
EGIK : LJHF : : SUWY : ?
(a) ZXVT (b) TVXZ
(b) LNPR (d) MOQS

48. If 'water' is 'called' 'food', 'food' is called 'tree', 'tree' is called 'sky', 'sky' is called 'well' and 'well' is called 'pond', then which of the following would yield (produce) fruits?
(a) Sky (b) Food
(c) Well (d) Tree

49. How many even numbers are there in the following series of numbers, each of which is preceded by an odd number, but not followed by an even number?
5 3 4 8 9 7 1 6 5 3 2 9 8 7 3 5
(a) 0 (b) 1 (c) 2 (d) 3

50. If A × B means A is the borther of B and A + B means that A is the father of B, then which one means that 'M is the nephew of N'?
(a) N + M × K (b) N × K + M
(c) M × K + N (d) None of these

Answers

1 *(d)*	2 *(b)*	3 *(b)*	4 *(b)*	5 *(c)*	6 *(a)*	7 *(a)*	8 *(a)*	9 *(d)*	10 *(a)*
11 *(a)*	12 *(c)*	13 *(b)*	14 *(b)*	15 *(d)*	16 *(a)*	17 *(b)*	18 *(a)*	19 *(d)*	20 *(d)*
21 *(c)*	22 *(b)*	23 *(a)*	24 *(c)*	25 *(a)*	26 *(a)*	27 *(a)*	28 *(a)*	29 *(b)*	30 *(d)*
31 *(d)*	32 *(b)*	33 *(a)*	34 *(b)*	35 *(a)*	36 *(c)*	37 *(c)*	38 *(a)*	39 *(c)*	40 *(a)*
41 *(a)*	42 *(a)*	43 *(b)*	44 *(d)*	45 *(c)*	46 *(a)*	47 *(a)*	48 *(a)*	49 *(d)*	50 *(d)*

Indian Army

Agniveer General Duty

Practice Set 3

1. Which Indian state shares the longest boundary with China?
(a) Himachal Pradesh (b) Sikkim
(c) Arunachal Pradesh (d) Uttarakhand

2. The famous Dwarkadhish Temple of Gujarat is located on the banks of
(a) Tapti river (b) Gomati river
(c) Luni river (d) Narmada river

3. Which organisation has released the NDC synthesis report?
(a) FAO (b) WHO (c) UNFCCC (d) UNICEF

4. Who became 191st member of the UNO?
(a) East Timor (b) South Sudan
(c) North Macedonia (d) None of these

5. Which act provided for the Public Service Commission in India for the first time?
(a) Government of India Act, 1919
(b) Indian Councils Act, 1909
(c) Government of India Act, 1935
(d) Government of India Act, 1858

6. 'Pusa Sindhu Ganga' is a variety of
(a) wheat (b) lentil
(c) gram (d) paddy

7. Who of the following is a world famous flute player?
(a) Pandit Ravi Shankar
(b) Shivkumar Sharma
(c) Zakir Hussain
(d) Hariprasad Chaurasia

8. How much of Indian population depends directly or indirectly on agriculture?
(a) 25% (b) 36%
(c) 49% (d) 58%

9. Which planet has the highest revolutionary motion?
(a) Mercury (b) Venus
(c) Mars (d) Jupiter

10. Which country's national flag has a Dragon on it?
(a) Nepal (b) Sri Lanka
(c) China (d) Bhutan

11. What is the full form of GNLF?
(a) Gross National Liberation Form
(b) Gorkha National Liberation Front
(c) Both of the above
(d) None of the above

12. ICICI is the name of
(a) chemical industry
(b) bureau
(c) corporation
(d) financial institution

13. Permanent settlement was a feature of
(a) Zamindari System (b) Mahalwari System
(c) Ryotwari System (d) No option is correct

14. The birth place of the tenth and last guru of Sikhs Guru Gobind Singh is
(a) Guwahati (b) Hemkund Sahib
(c) Amritsar (d) Patna Sahib

15. What is India's rank in the World Happiness Report 2021?
(a) 100th (b) 110th (c) 125th (d) 139th

16. Speed of an object can always be
(a) zero (b) negative (c) positive (d) one

17. The unit for measurement of energy is
(a) pascal (b) joule
(c) calorie (d) horse power

18. The work done by gravity on a body falling freely is
(a) positive (b) negative
(c) zero (d) None of these

19. When an incandescent electric bulb glows
(a) the electric energy is completely converted into light
(b) the electric energy is partly converted into light energy and partly into heat energy
(c) the light energy is converted into electric energy
(d) the electric energy is converted into magnetic energy

20. Who defined the law of gravitation?
(a) Newton (b) Archimedes
(c) Galileo (d) Faraday

21. Which one of the following is more elastic?
(a) Rubber (b) Mud (c) Steel (d) Plastic

22. Which of the following devices can be used to detect radiant heat?
(a) Liquid thermometer
(b) Six's maximum and minimum thermometer
(c) Constant volume air thermometer
(d) Thermopile

23. The accidental touch of nettle leaves creates a burning sensation, which is due to inject of
(a) hydrochloric acid
(b) methanoic acid
(c) citric acid
(d) sulphuric acid

24. Which of the following acids does not contain oxygen?
(a) Nitric acid (b) Sulphuric acid
(c) Hydrochloric acid (d) All of these

25. The most abundant non-metal found in the Earth's crust is
(a) carbon (b) hydrogen
(c) nitrogen (d) oxygen

26. On the labels of the bottles, some soft drinks are claimed to be acidity regulators (buffers). They regulate acidity using
(a) cabron dioxide
(b) bicarbonate salts
(c) hydrogen chloride
(d) Carbon dioxide and lime

27. The weight of an object on the Moon is ..... its weight on the Earth.
(a) 6 times (b) equal (c) 1/2 (d) 1/6

28. If an animal cell is kept in a concentrated sugar solution then
(a) cell will be swollen
(b) cell will shrink
(c) cell size will remain the same
(d) cell will first shrink and then swell

29. Name of malaria parasite is
(a) *Plasmodium*
(b) *E. Coli*
(c) *Amoeba*
(d) *Euglena*

30. Inspiraton is initiated by the
(a) extension of diaphragm
(b) contraction of diaphragm
(c) extension of lungs
(d) contraction of lungs

31. If $8\sin x = 4 + \cos x$, then values of $\sin x$ are
(a) $\frac{3}{5}, \frac{-5}{13}$ (b) $\frac{-3}{5}, \frac{-5}{13}$
(c) $\frac{3}{5}, \frac{5}{13}$ (d) $\frac{5}{3}, \frac{5}{13}$

32. A vertical pole of length 6 m casts a shadow 4 m long on the ground and at the same time a tower casts a shadow 28 m long. Then, the height of the tower is
(a) 28 m (b) 40 m
(c) 42 m (d) 50 m

33. x % of y is y % of
(a) x (b) 100x
(c) $\frac{x}{100}$ (d) $\frac{y}{100}$

34. A man sold his watch at a loss of 5%. Had he sold it for 56.25 more, he would have gained 10%. What is the cost price of the watch (in ₹)?
(a) 370 (b) 365
(c) 375 (d) 390

35. Four numbers are in the ratio of 10 : 12 : 15 : 18. If their HCF is 3, find their LCM.
(a) 420 (b) 540 (c) 620 (d) 680

36. The difference between the place and face values of 7 in 487623 is
(a) 623
(b) 7616
(c) 6993
(d) None of the above

37.

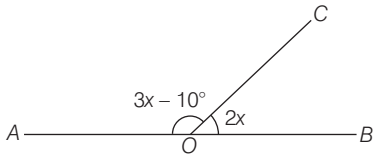

What will be the value of x which makes BOA a straight line in the given figure.

(a) 64° (b) 62° (c) 38° (d) 58°

38. Simplify $27x^3 - (3x - y)^3$

(a) $27x^2y + y^3 - 9xy^2$ (b) $27xy^2 + y^3 - 9xy^2$
(c) $27x^2y + y^3 - 9x^2y$ (d) None of these

39. A boat take 3 h to travel from place M to N downstream and back from N to M upstream. If the speed of the boat in still water is 4 km/h, what is the distance between the two places?

(a) 8 km (b) 12 km
(c) 6 km (d) Can't be determined

40. A wheel makes 10000 revolutions in covering a distance of 88 km. The diameter of the wheel is

(a) 1.4 m (b) 2.4 m (c) 2.8 m (d) 2.2 m

41. Out of total population of 5000 people in a village the men increase 10% and women by 15%. Thus, the total population became 5600 in a year. How many men were there in the village?

(a) 2000 (b) 3000 (c) 4000 (d) 2500

42. The value of x in $2 : x :: x : 32$ is

(a) 64 (b) 34 (c) 30 (d) 8

43. A train 110 m long is running at the speed of 72 km/h to pass a 132m long platform in how many times?

(a) 9.8 sec (b) 12.1 sec
(c) 12.42 sec (d) 14.3 sec

44. A and B together do a job in 12 days and A could do the job in 20 days if he worked alone. How many days would B take to do the job if he worked alone?

(a) 30 days (b) 25 days (c) 24 days (d) 15 dys

45. The cost of levelling a rectangular ground at ₹ $1.25/m^2$ is ₹ 900. If the length of the ground is 30 m, then the width is

(a) 6 m (b) 18 m
(c) 24 m (d) 36 m

46. In a certain code language, 'STRAIN' is written as 'HGIZRM'. How is 'FRONT' written in that code language?

(a) GSIZM (b) GLMIU
(c) UILMG (d) UFDXC

47. A mirror has been placed to the left of figure. Find the appropriate mirror image of given figure.

Question Figure

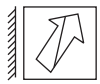

Answer Figures

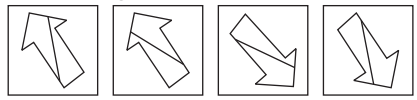

(a) (b) (c) (d)

48. Pointing towards a girl, Anurag says, "This girl is the daughter of the only child of my father". What is the relation of Anurag's wife with the girl?

(a) Sister (b) Aunt
(c) Daughter (d) Mother

49. Select the related word.

Cobbler : Shoe :: Carpenter :?

(a) Wood (b) Furniture
(c) Iron (d) Gold

50. Select the related term from the given alternative.

NEWS : 14 5 23 19 : : P A P E R : ?

(a) 16 5 16 1 18
(b) 18 5 16 1 16
(c) 16 1 16 5 18
(d) 32 2 32 10 36

Answers

1 *(c)*	2 *(b)*	3 *(c)*	4 *(a)*	5 *(a)*	6 *(a)*	7 *(d)*	8 *(d)*	9 *(d)*	10 *(d)*
11 *(b)*	12 *(d)*	13 *(a)*	14 *(d)*	15 *(d)*	16 *(c)*	17 *(b)*	18 *(a)*	19 *(b)*	20 *(a)*
21 *(c)*	22 *(d)*	23 *(b)*	24 *(c)*	25 *(d)*	26 *(b)*	27 *(d)*	28 *(b)*	29 *(a)*	30 *(b)*
31 *(c)*	32 *(c)*	33 *(a)*	34 *(c)*	35 *(b)*	36 *(c)*	37 *(c)*	38 *(a)*	39 *(d)*	40 *(c)*
41 *(b)*	42 *(d)*	43 *(b)*	44 *(a)*	45 *(c)*	46 *(c)*	47 *(a)*	48 *(d)*	49 *(b)*	50 *(c)*

Indian Army

Agniveer General Duty

Practice Set 4

1. Which Indian state has the smallest coastline?
(a) Goa (b) Kerala
(c) Odisha (d) West Bengal

2. Which place is not associated with Gautam Buddha?
(a) Sarnath (b) Bodh Gaya
(c) Kushinagar (d) Pawapuri

3. India changed over to the decimal system of coinage in
(a) April 1995 (b) April 1957
(c) April 1958 (d) April 1959

4. Who was the first Chairman of National Commission for Women (NCW)?
(a) Mohini Giri
(b) Poornima Advani
(c) Girija Vyas
(d) Jayanti Patnaik

5. Which fort is also known as the Golden Fort?
(a) Chittorgarh (b) Kumbhalgarh
(c) Ranthambore (d) Jaisalmer

6. Which Indian lake is renowned as the Lagoon lake of India?
(a) Kanjia lake (b) Agara lake
(c) Mansar lake (d) Chilika lake

7. Which Mughal Emperor fought the Battle of Panipat in 1526?
(a) Babur (b) Humayun
(c) Akbar (d) Aurangzeb

8. Indian Super League (ISL) is associated with which sport?
(a) Horse Race (b) Football
(c) Cycling (d) Golf

9. Chang Lo is a folk dance of
(a) Arunachal Pradesh (b) Punjab
(c) Assam (d) Nagaland

10. Which international organisation releases the 'Global Gender Gap Report?
(a) WEF (b) World Bank
(c) UNDP (d) INF

11. …… are also called monsoon forests.
(a) Tropical Rain Forests
(b) Tropical Deciduous Forests
(c) Mangrove Forests
(d) Thorny Bushes

12. Which sport generally has the shortest match duration?
(a) Kabaddi (b) Hockey
(c) Football (d) Cricket

13. Rock Shelters of Bhimbetka is in
(a) Maharashtra (b) Himachal Pradesh
(c) Karnataka (d) Madhya Pradesh

14. What is the rank of India in the 'Digital News Report 2021?
(a) 11 (b) 21
(c) 31 (d) 41

15. What length of railway section has been electrified by the Indian Railways in 2020-21?
(a) 500 km (b) 700 km
(c) 900 km (d) 6015 km

16. If an object covers equal distance in equal interval of time, then its speed is said to be
(a) zero speed (b) uniform speed
(c) non-uniform speed (d) fix speed

17. The SI unit of force
(a) m/s (b) kg/m-s (c) Newton (d) Joule

18. Electric current is a …… quantity.
(a) vector (b) scalar
(c) tensor (d) None of these

19. A periscope works on the principal of
(a) reflection
(b) refraction
(c) total internal reflection
(d) diffraction

20. A body falls on the Earth due to
(a) gravitation (b) weight
(c) shape (d) force

21. Sound can travel in
(a) air (b) vacuum
(c) both air and vacuum (d) None of these

22. TV remote controls uses
(a) infrared frequency
(b) radio frequency
(c) visible frequency
(d) ultraviolet frequency

23. A ball is projected upwards. As it rises, there is increase in its
(a) momentum (b) retardation
(c) kinetic energy (d) potential energy

24. Cathode rays are streams of
(a) protons (b) positrons
(c) neutrons (d) electrons

25. Pig iron is called
(a) wraught iron (b) cast iron
(c) steel (d) stainless steel

26. The mass of proton is
(a) 1.6726×10^{-27} g (b) 1.6516×10^{-24} g
(c) 1.6749×10^{-24} g (d) 9.1095×10^{-28} g

27. The acid used to preserve pickle and to enhance taste of food is
(a) acetic acid (b) hydrochloric acid
(c) formic acid (d) lactic acid

28. Fish is a first class protein as it contains
(a) essential amino acids
(b) non-essential amino acids
(c) all essential fatty acids
(d) no amino acids

29. Structural element of chromatin is
(a) histone
(b) acid protein and DNA
(c) nuclear matrix
(d) nucleosomes

30. Friction on the lungs surface is reduced by
(a) double layered pleura
(b) single layered pleura
(c) epiglottis upto trachea
(d) mucous membrane surrounding the lungs

31. The fourth proportion of the numbers 12, 16, 18 is
(a) 28 (b) 30
(c) 20 (d) 24

32. The length of rectangle is 1 cm more than its width. Its perimeter is 14 cm. The area of rectangle is
(a) 16 cm^2 (b) 14cm^2
(c) 12 cm^2 (d) 10 cm^2

33. *A* began a business with ₹ 4500 and was joined afterwards by *B* with ₹ 5400. If the profits at the end of the year were divided in the ratio 2 : 1 , *B* joined the business after
(a) 4 months (b)5 months
(c) 6 months (d) 7 months

34. A train is travelling at the rate of 45 km/h. How many seconds it will take to cover a distance of $\frac{4}{5}$ km?
(a) 36 sec (b) 64 sec
(c) 90 sec (d) 120 sec

35. The speeds of a boat in downstream and upstream are 14 km/h and 8 km/h, respectively. What is the speed of current?
(a) 11 km/h (b) 6 km/h
(c) 5.5 km/h (d) 3 km/h

36. The average of nine consecutive odd numbers is 53. The least odd number is
(a) 22 (b) 27 (c) 35 (d) 45

37. Which of the following is divisible by 15?
(a) 30560 (b) 29515
(c) 23755 (d) 17325

38. The value of $(a+1)(a-1)(a^2+1)$ is
(a) $a^4 - 1$ (b) $a^5 - 1$ (c) $a^3 - 1$ (d) $a^6 - 1$

39. If compound interest received on a certain amount in the 3rd year is ₹ 1240, what will be the compound interest for the 4th year on the same amount at 9% rate of interest?
(a) ₹ 1245.6 (b) ₹ 1521.6
(c) ₹ 1351.6 (d) ₹ 1220.6

40. If $9\sqrt{x} = \sqrt{12} + \sqrt{147}$, then the value of x is
(a) 1 (b) 2 (c) 3 (d) 4

41. The volume of a sphere of diameter 21 cm is
(a) 4847 cm^3 (b) 4851 cm^3
(c) 1617 cm^3 (d) 5000 cm^3

42. The average of the present ages of Sachin and Saurabh is 36 yr. If Sachin is 8 yr older than Saurabh, what is the Saurabh's present age?
(a) 30 yr (b) 34 yr
(c) 32 yr (d) 40 yr

43. If an angle is eight times its complementary angle, then the measurement of the angle is
(a) 10° (b) 20°
(c) 80° (d) 100°

44. The difference between a discount of 40% on ₹ 500 and two successive discounts of 36% and 4% on the same amount is
(a) 0 (b) ₹ 2 (c) ₹ 1.93 (d) ₹ 7.20

45. 20 is 0.25% of ?
(a) 10000 (b) 8000
(c) 5000 (d) 2500

46.

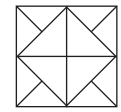

How many triangles are there in the following figure?

(a) 16 (b) 20 (c) 12 (d) 22

47. Find the odd word.
(a) Paris (b) London
(c) Sri Lanka (d) New Delhi

48. Select the next term in the given series.
97, 90, 76, 55, ?
(a) 28 (b) 27 (c) 26 (d) 25

49. Select the next term in the given series.
BMW, DNV, FOU, ?
(a) GHO (b) GPS
(c) HPS (d) HPT

50. Select the related number from the given alternative.
11 : 99 :: 10 : ?
(a) 90 (b) 80 (c) 70 (d) 50

Answers

1 (a)	2 (d)	3 (b)	4 (d)	5 (d)	6 (d)	7 (a)	8 (b)	9 (d)	10 (a)
11 (b)	12 (a)	13 (d)	14 (c)	15 (d)	16 (b)	17 (c)	18 (b)	19 (a)	20 (a)
21 (a)	22 (a)	23 (d)	24 (d)	25 (b)	26 (c)	27 (d)	28 (a)	29 (d)	30 (a)
31 (d)	32 (c)	33 (d)	34 (b)	35 (d)	36 (d)	37 (d)	38 (a)	39 (c)	40 (c)
41 (b)	42 (c)	43 (c)	44 (d)	45 (b)	46 (b)	47 (c)	48 (b)	49 (d)	50 (a)